Striking Unit Written Assessment

Scenario #1

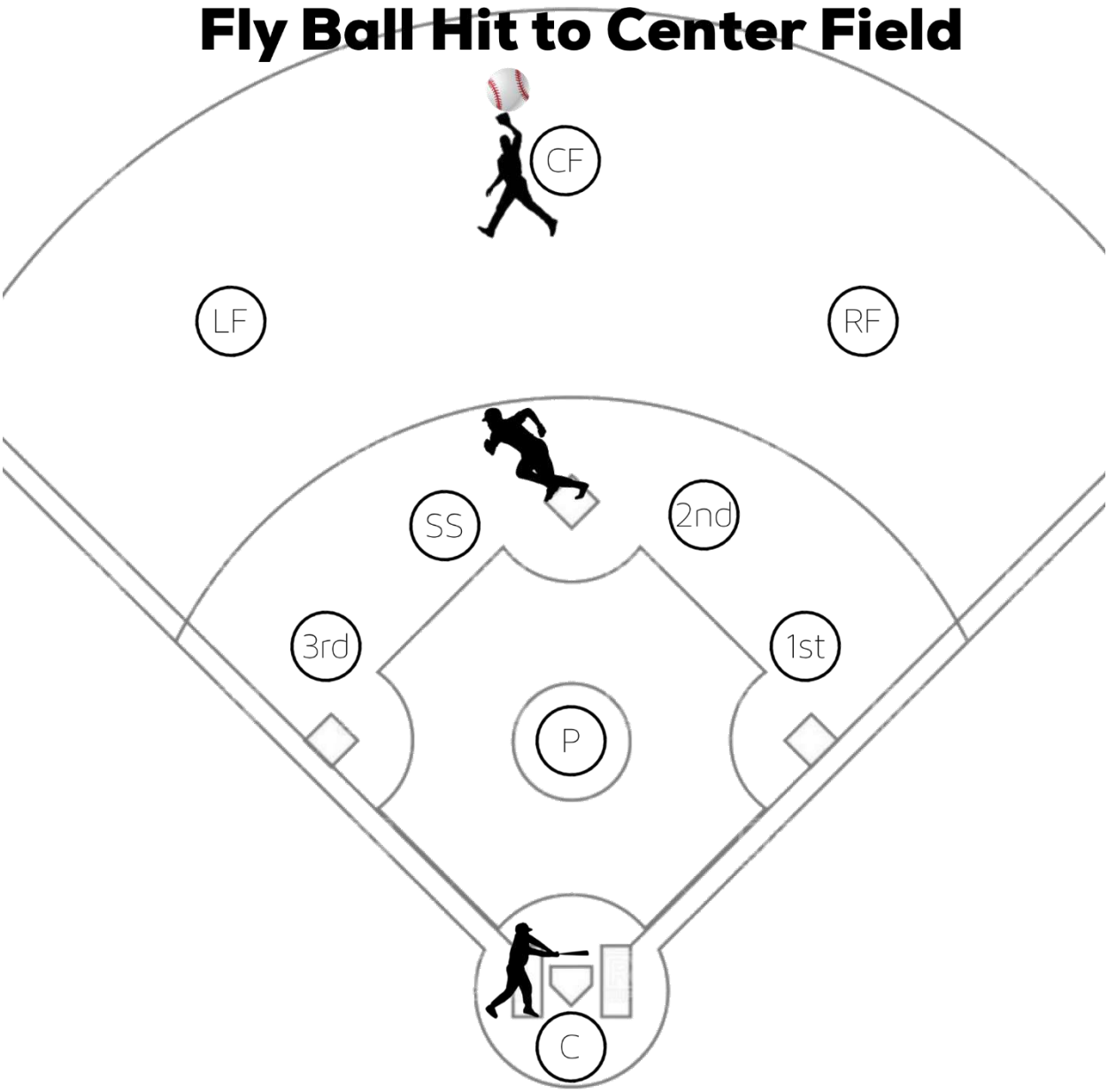

1- Is the runner at 2nd base forced to run to 3rd base?

2- Where should the 2nd base runner position themselves until the ball is caught or missed?

3- Is the batter running to 1st base able to run through 1st base or must they stop on the base?

4- If the ball is not caught by the center fielder (CF), can you get the runner at 2nd base out by just stepping on the base with the ball in your glove/hand?

Scenario #2

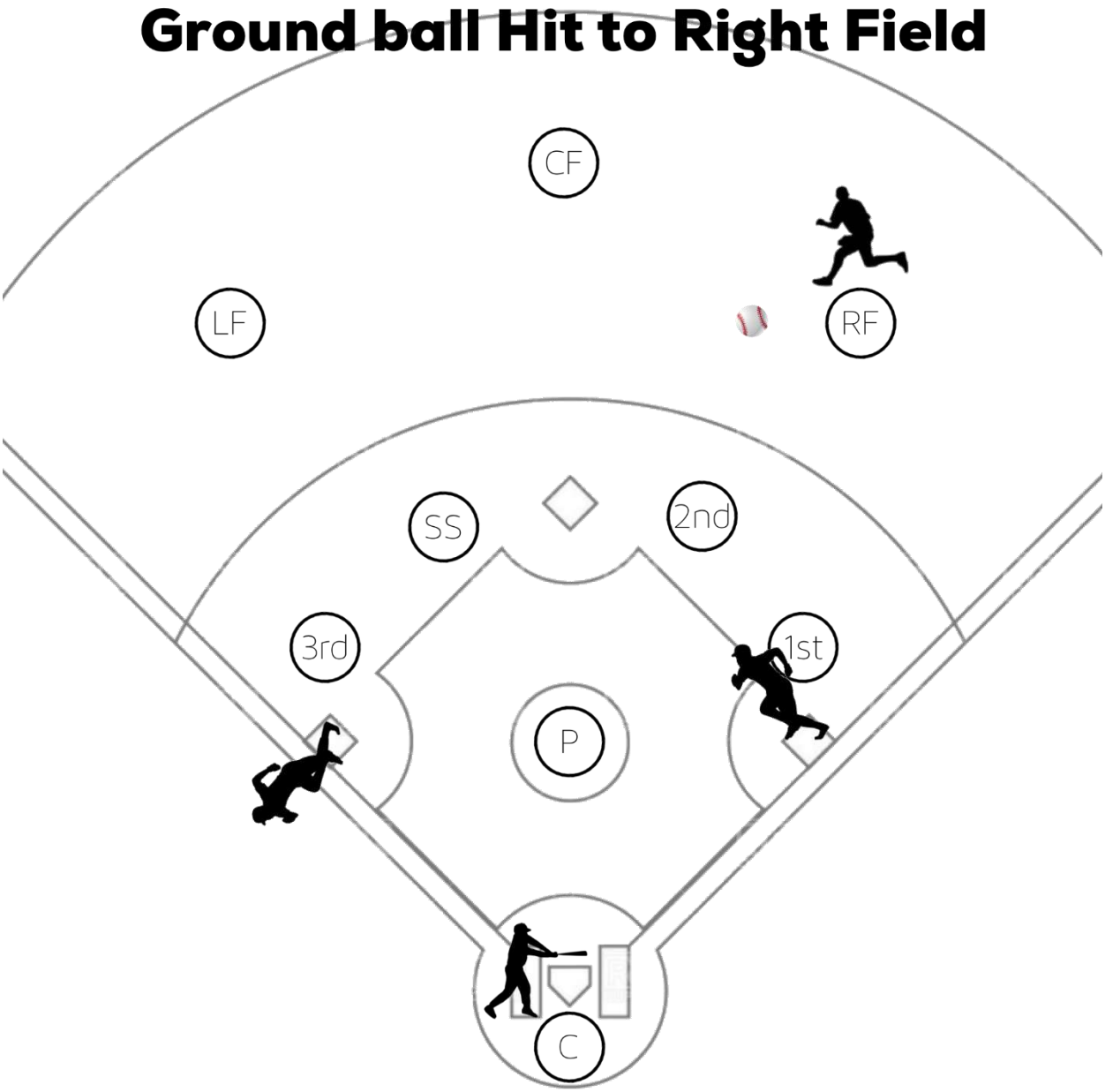

1- Is the runner at 1st base forced to run to 2nd base?

2- Which field player should cover 2nd base?

3- Which field player should run out to be the cutoff for the right fielder (RF)?

4- Is the runner at 3rd base forced to run to home plate?

Scenario #3

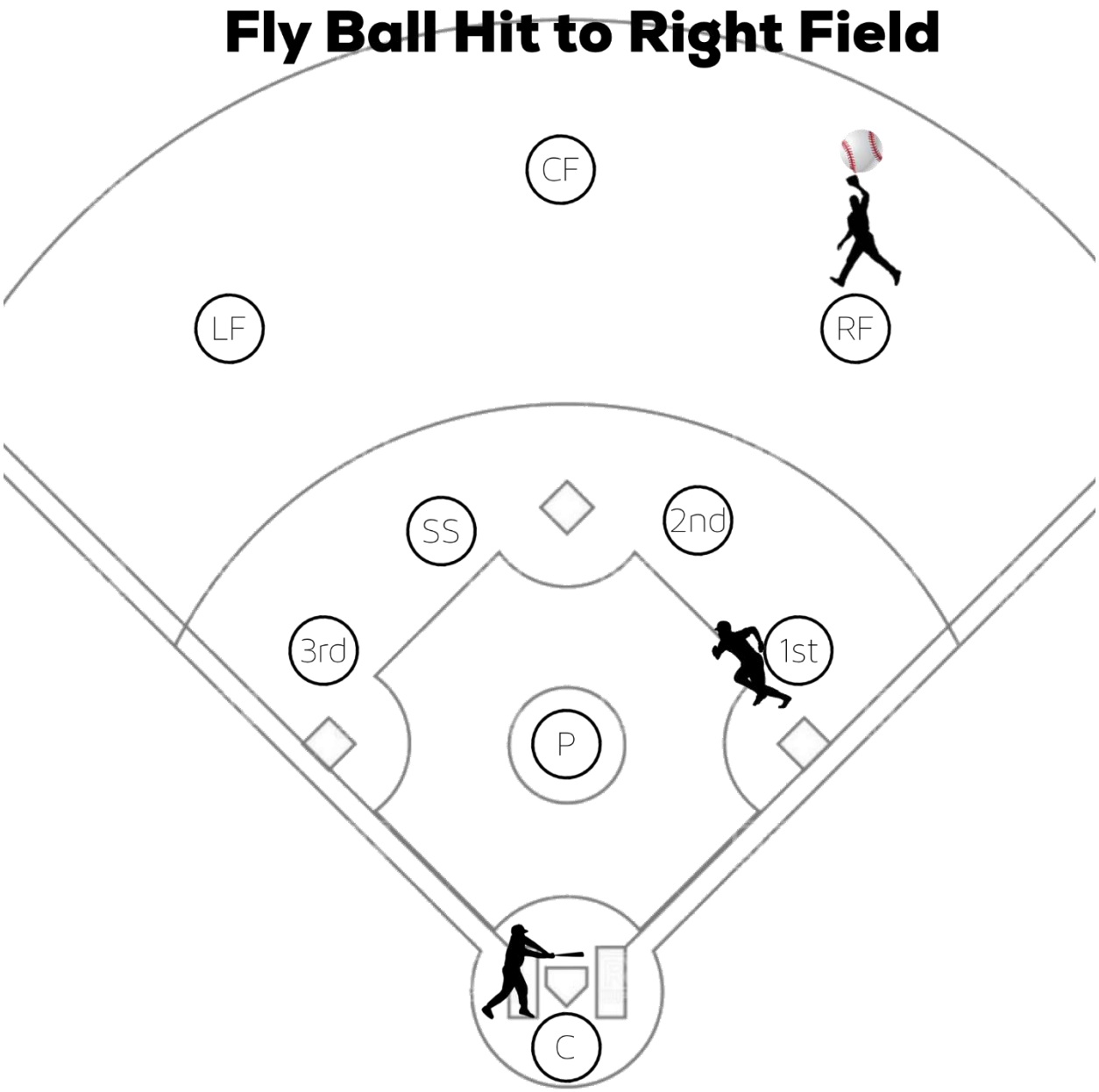

1- Is the runner at 1st base forced to run to 2nd base?

2- Where should the 1st base runner position themselves until the ball is caught or missed?

3- Which field player should run out to be the cutoff for the right fielder (RF)?

4- Which field player should cover 2nd base?

Scenario #4

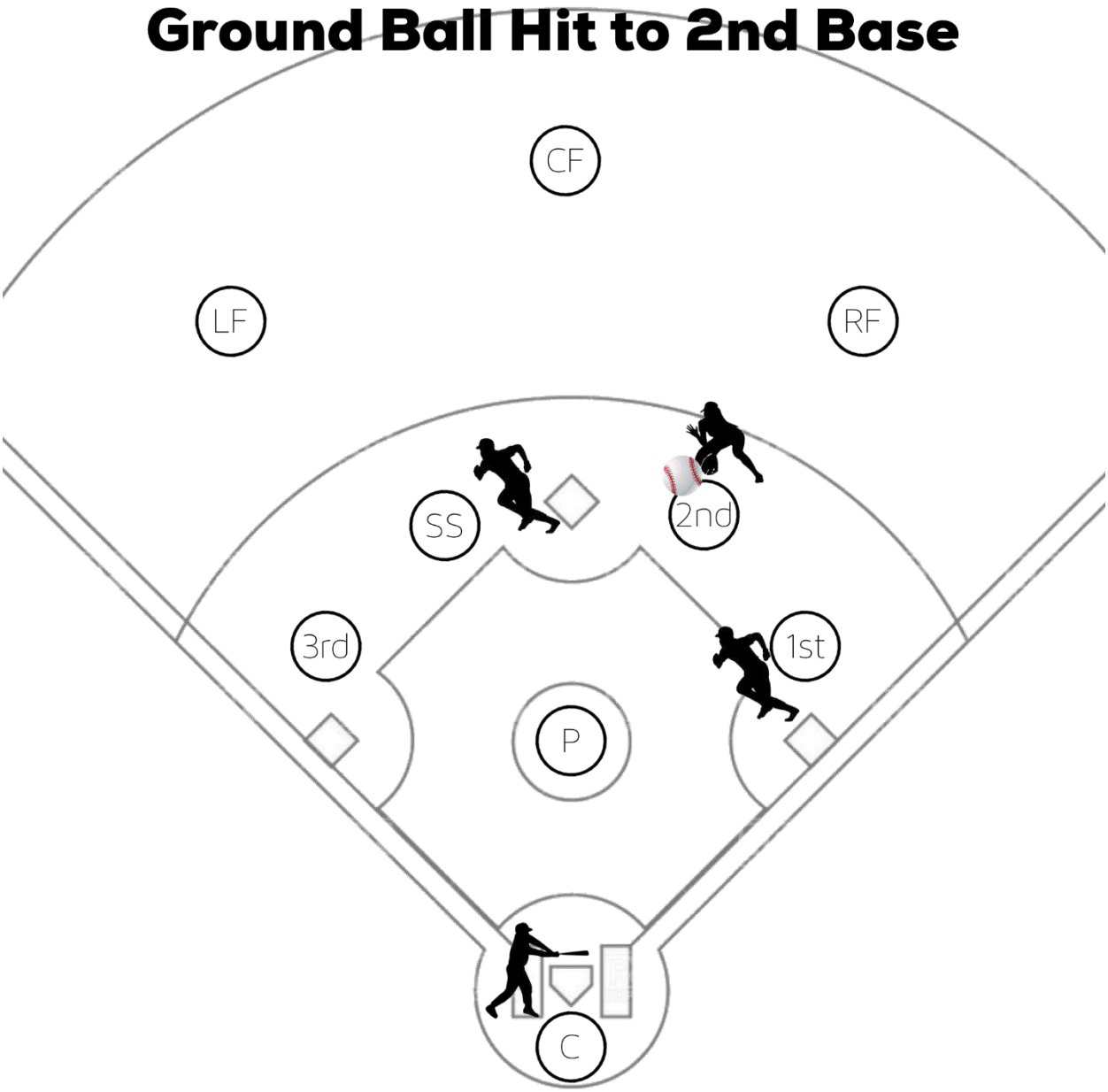

1- Is the runner at 2nd base forced to run to 3rd base?

2- Which field player should cover 2nd base?

3- Which field player should cover 3rd base?

4- Can you get the batter and base runners at 1st and 2nd out by just stepping on the base with the ball in your glove/hand?

Scenario #5

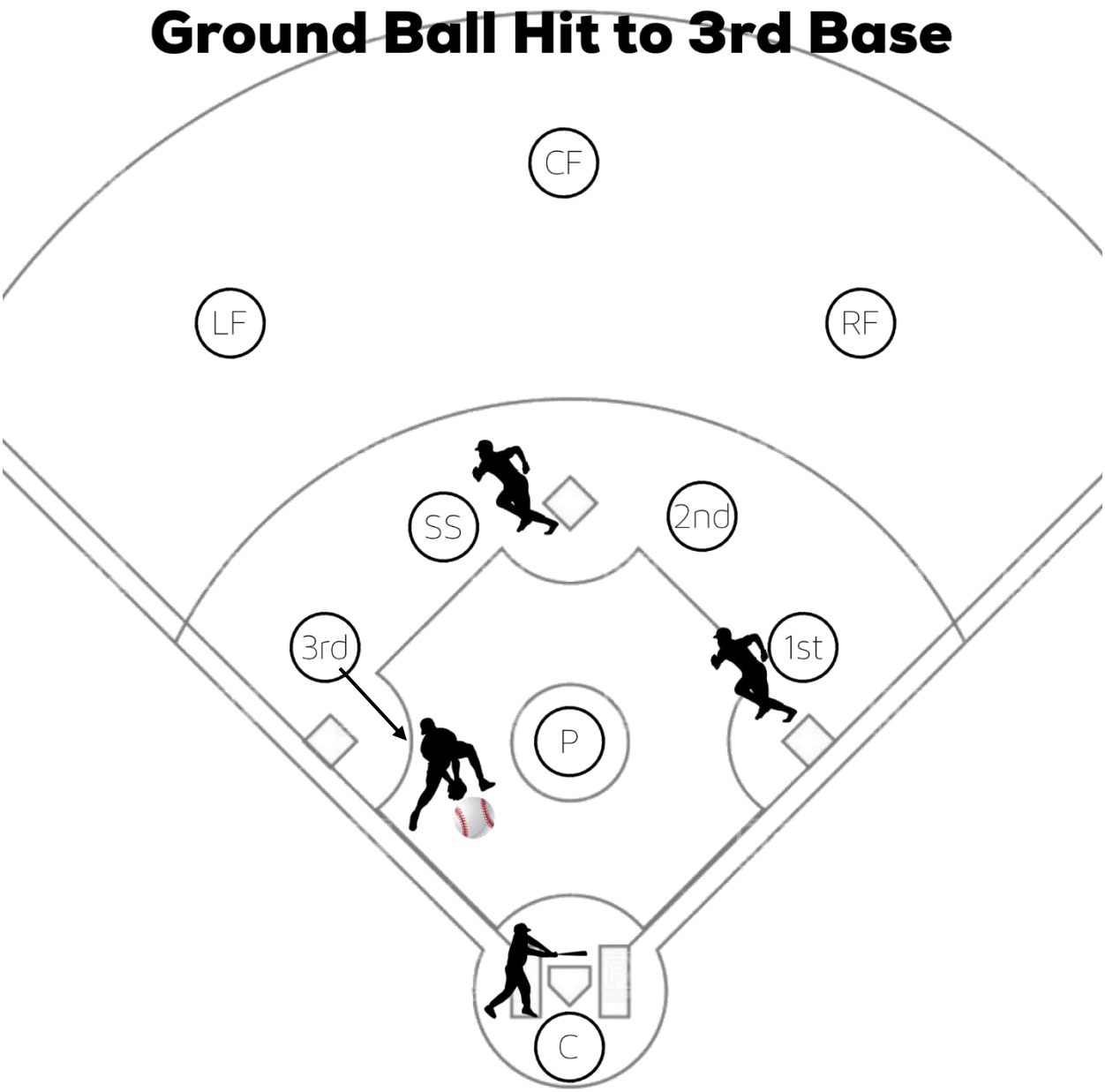

1- Which field player should cover 3rd base since the 3rd baseman is fielding the ground ball?

2- Is the runner at 2nd base forced to run to 3rd base?

3- Which field player should cover 2nd base?

4- Should the fielder playing 1st base stay where they are positioned off the base in this field diagram (1st), or where should they move to during this play? (draw an arrow to position them)

Scenario #6

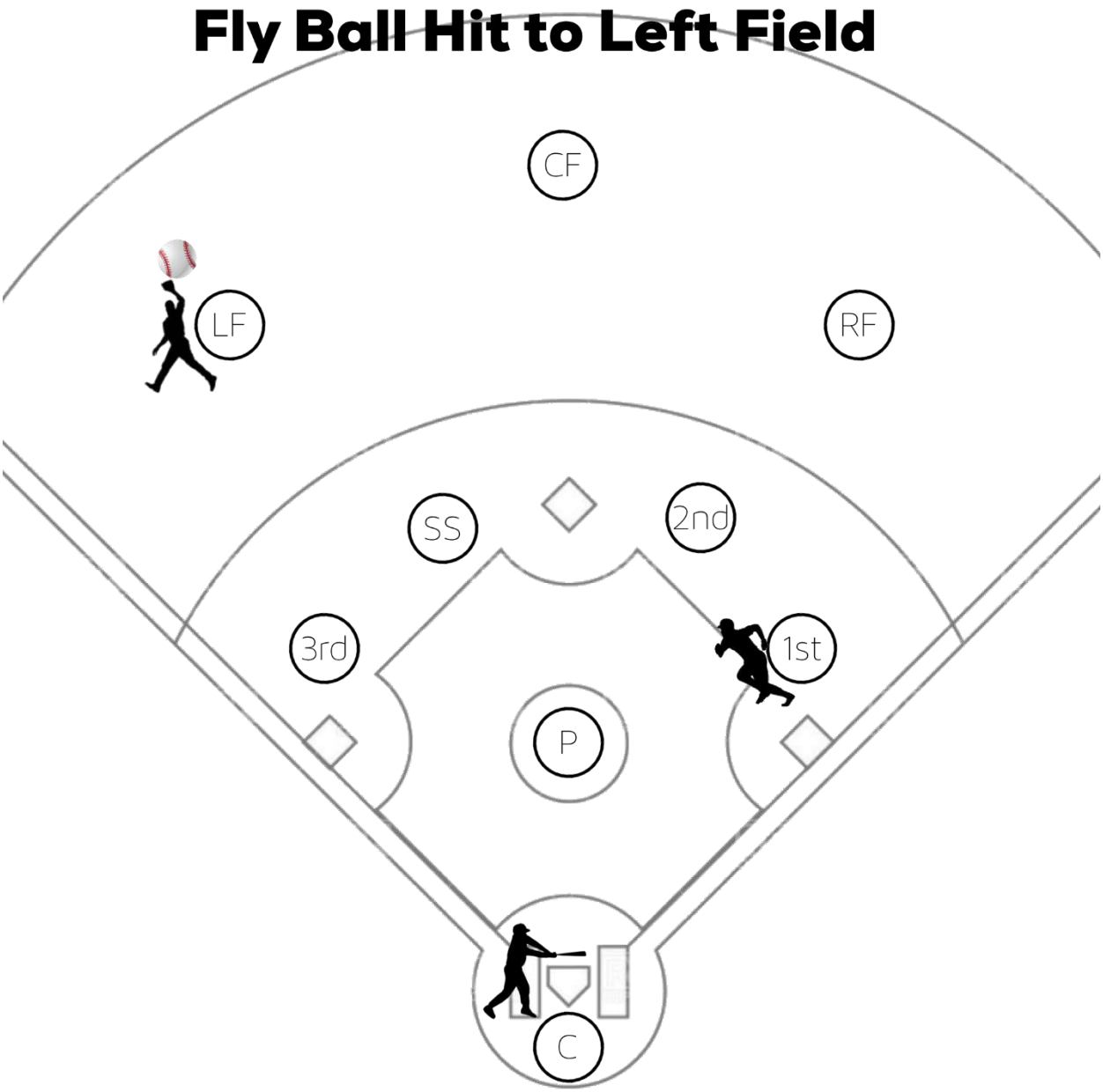

1- Is the runner at 1st base forced to run to 2nd base?

2- Which field player should cover 2nd base?

3- Which field player should run out to be the cutoff for the left fielder (LF)?

4- Where should the 1st base runner position themselves until the ball is caught or missed?