NAME _____ DATE _____ PERIOD _____

Lesson 4 Homework Practice

Shape of Data Distributions

For Exercises 1 and 2, describe the shape of each distribution.

1.

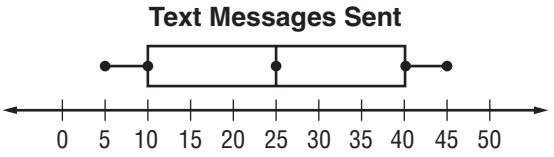

2.

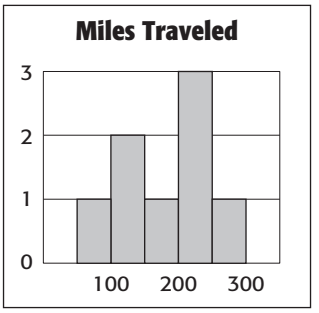

3.

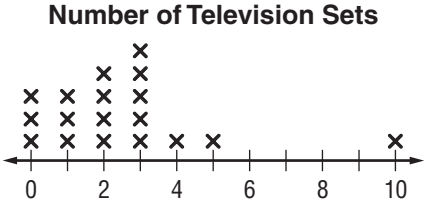

The line plot shows the number of television sets owned by the families of various sixth grade students.

a. Choose the appropriate measures to describe the center and spread of distribution. Justify your response based on the shape of the distribution.

b. Write a few sentences describing the center and spread of the distribution using the appropriate measures.

Copyright © The McGraw-Hill Companies, Inc. Permission is granted to reproduce for classroom use.