Rekenreks with the Number 6

For each slide ask:
How many beads do you see?
How do you see them?

String 1

For each slide ask:
How many beads do you see?
How do you see them?

A

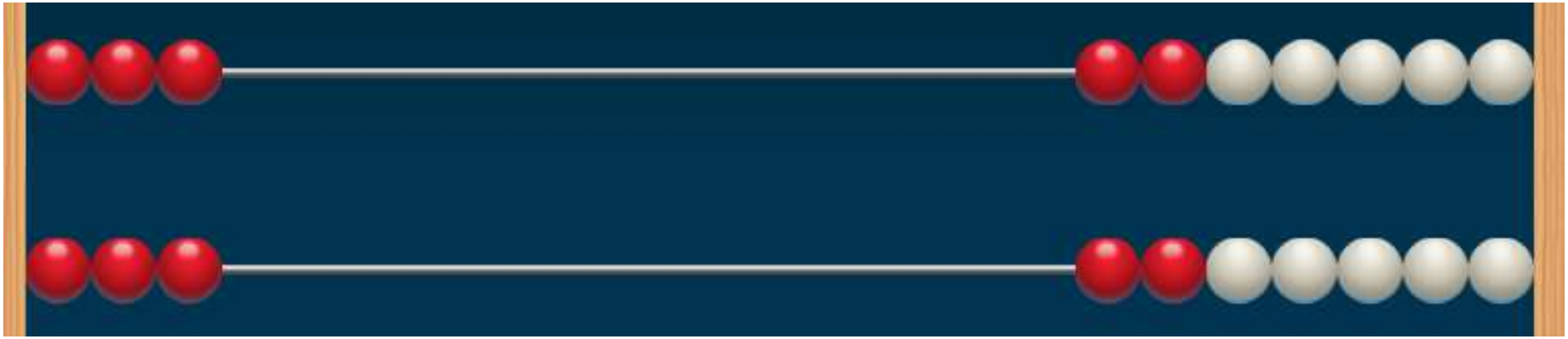

B

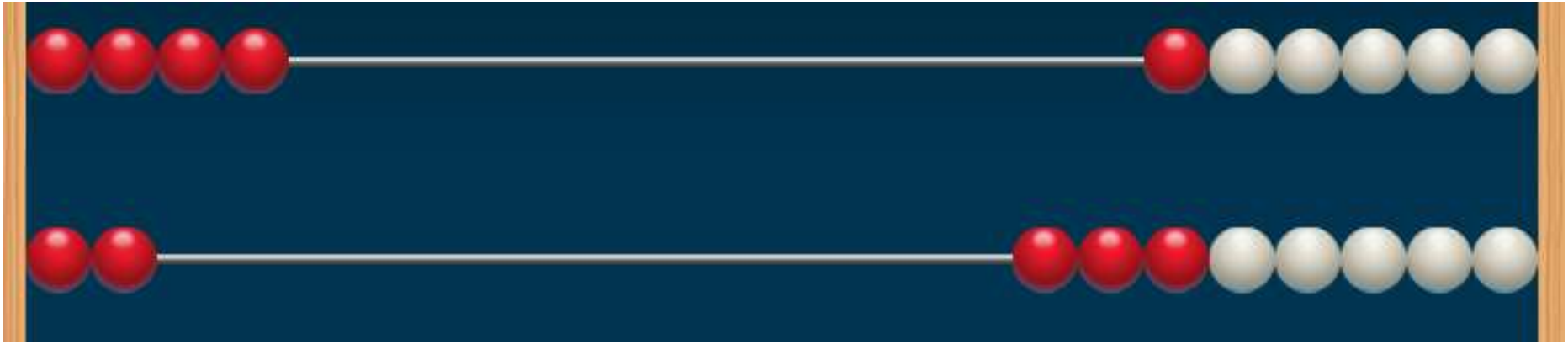

C

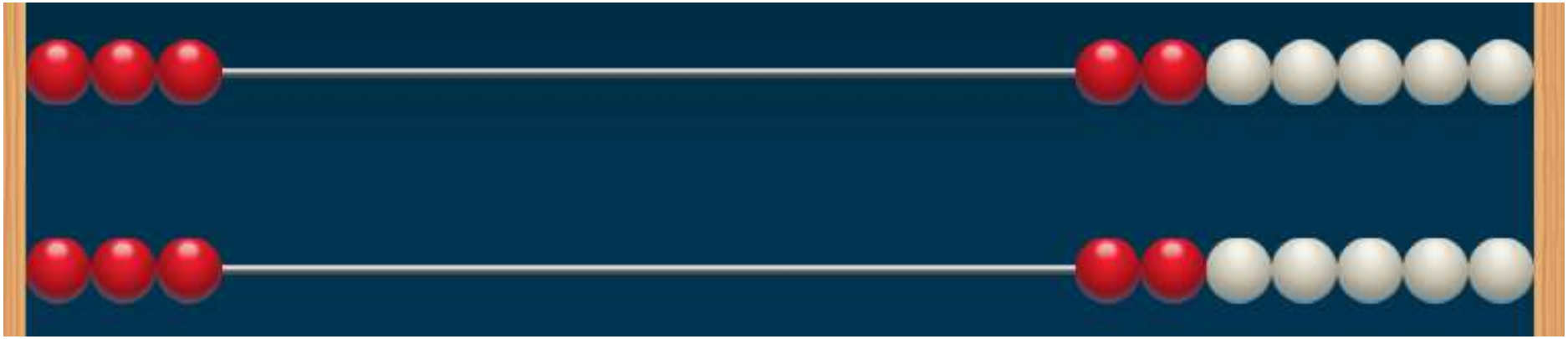

D

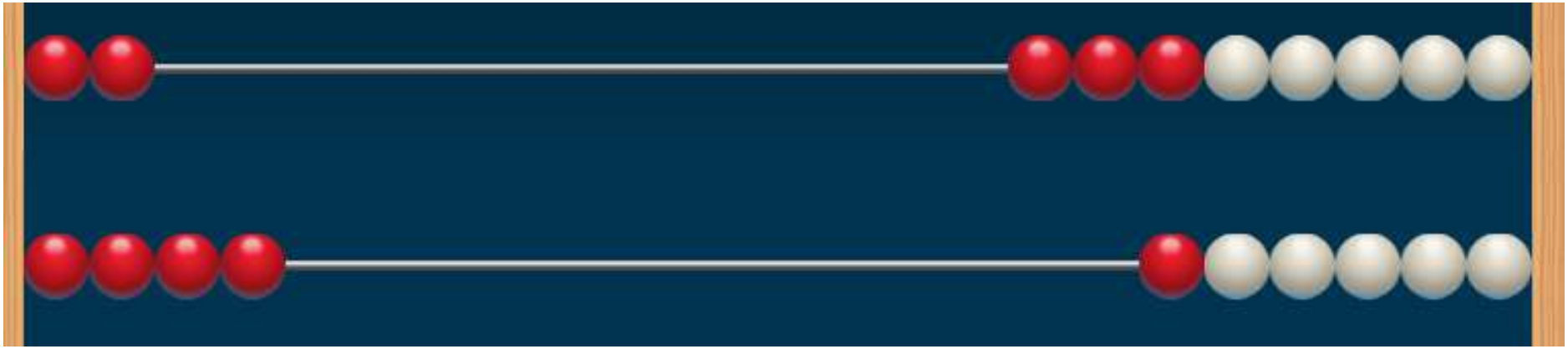

String 2

For each slide ask:
How many beads do you see?
How do you see them?

A

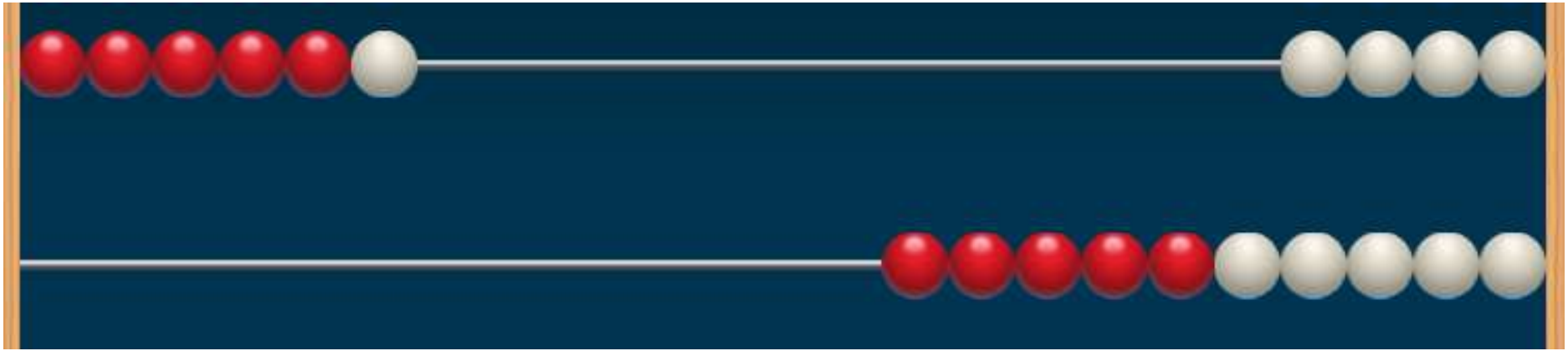

B

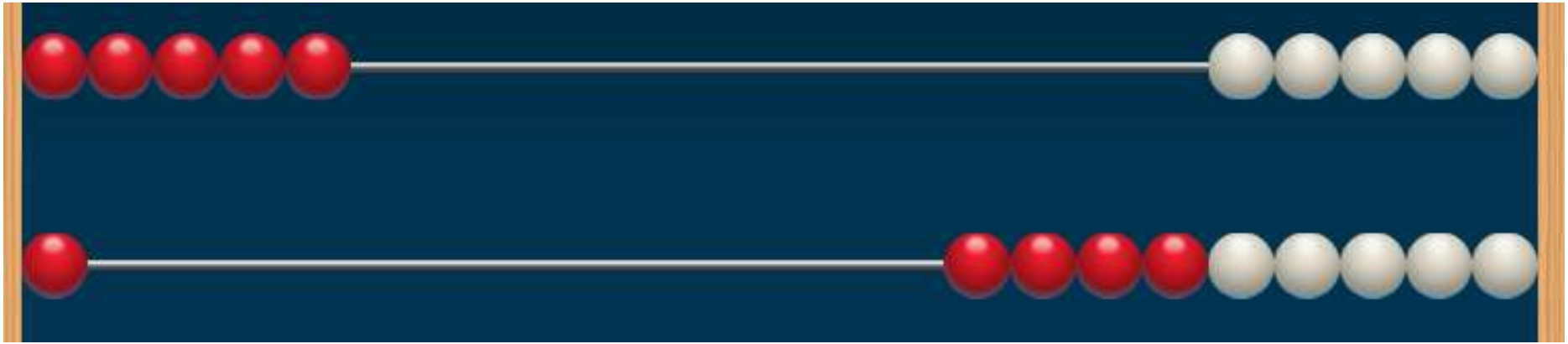

C

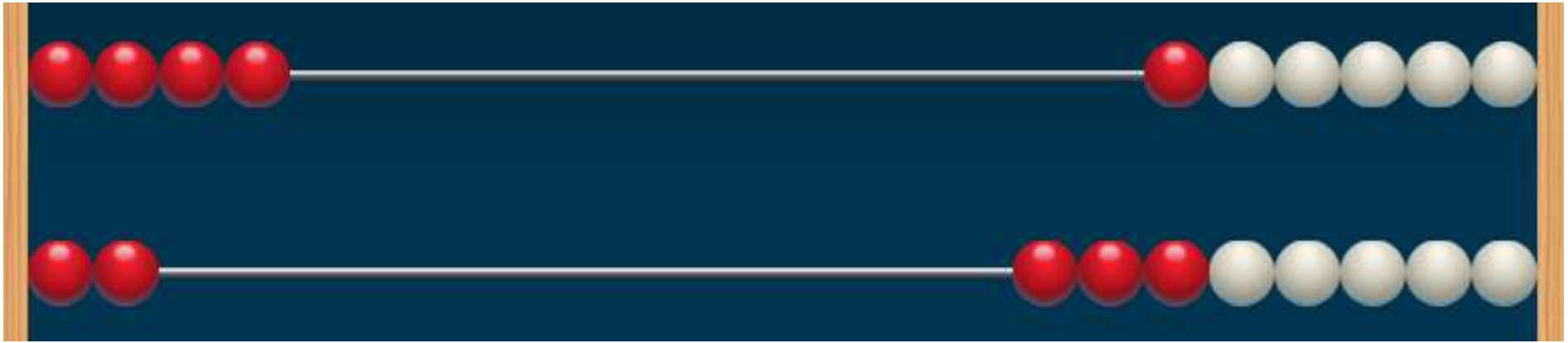

D

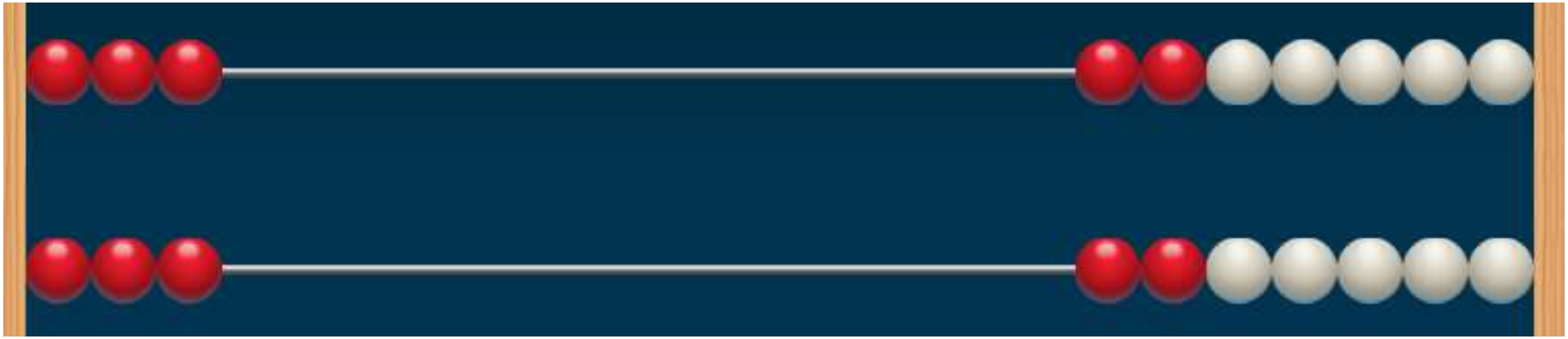

String 3

For each slide ask:
How many beads do you see?
How do you see them?

A

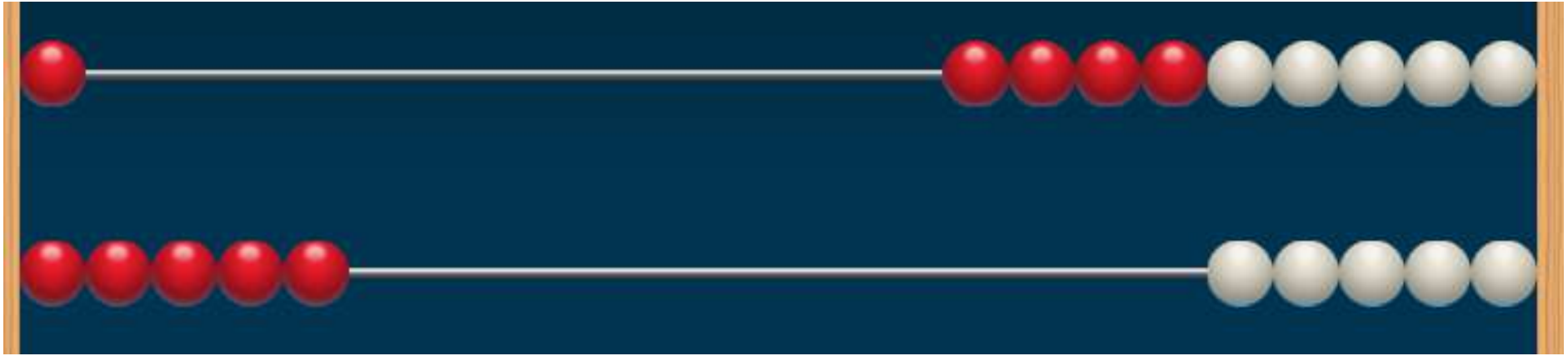

B

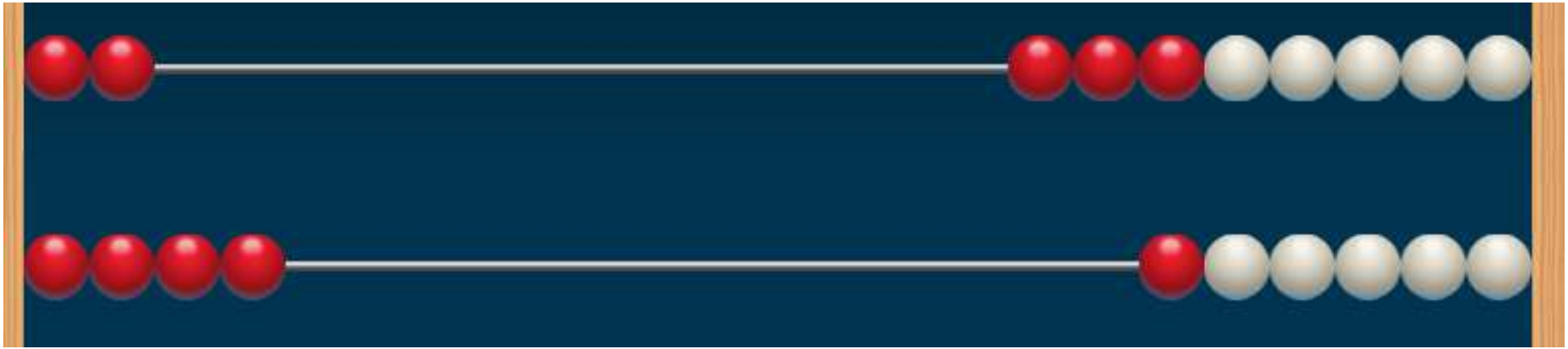

C

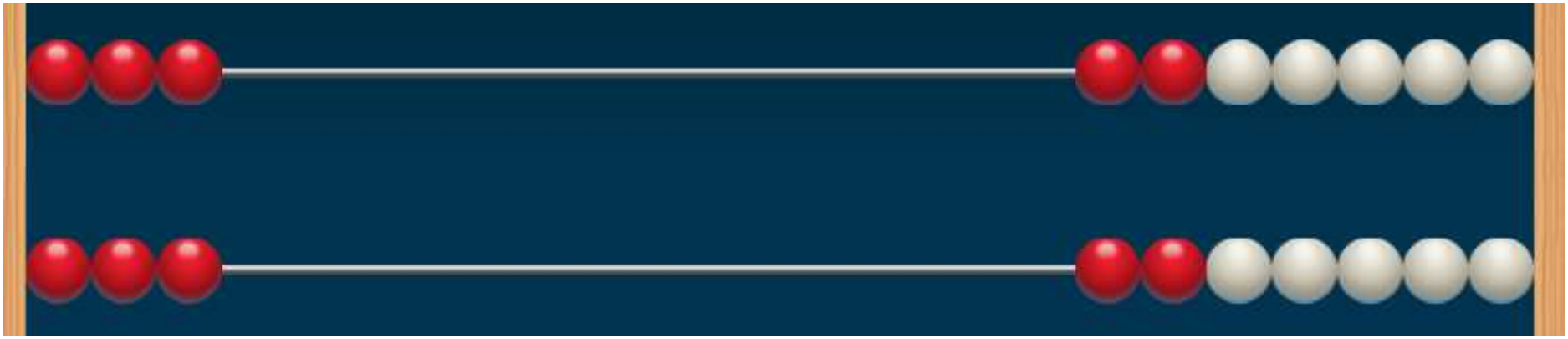

D

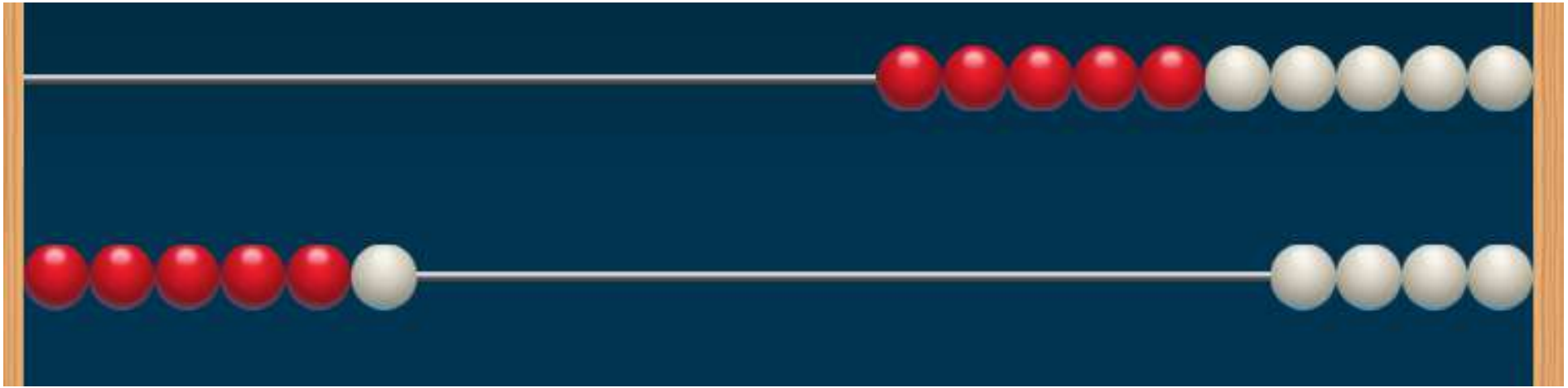