Use What You Know

Compare Numbers

Explore It

Rosa carried 24 books. Ryan carried 37 books.
Who carried more books? Who carried fewer?

Rosa	Ryan

Ryan carried more / fewer books than Rosa.

Rosa carried more / fewer books than Ryan.

©Curriculum Associates, LLC Copying is not permitted.

Use What You Know

Compare Numbers

Try It

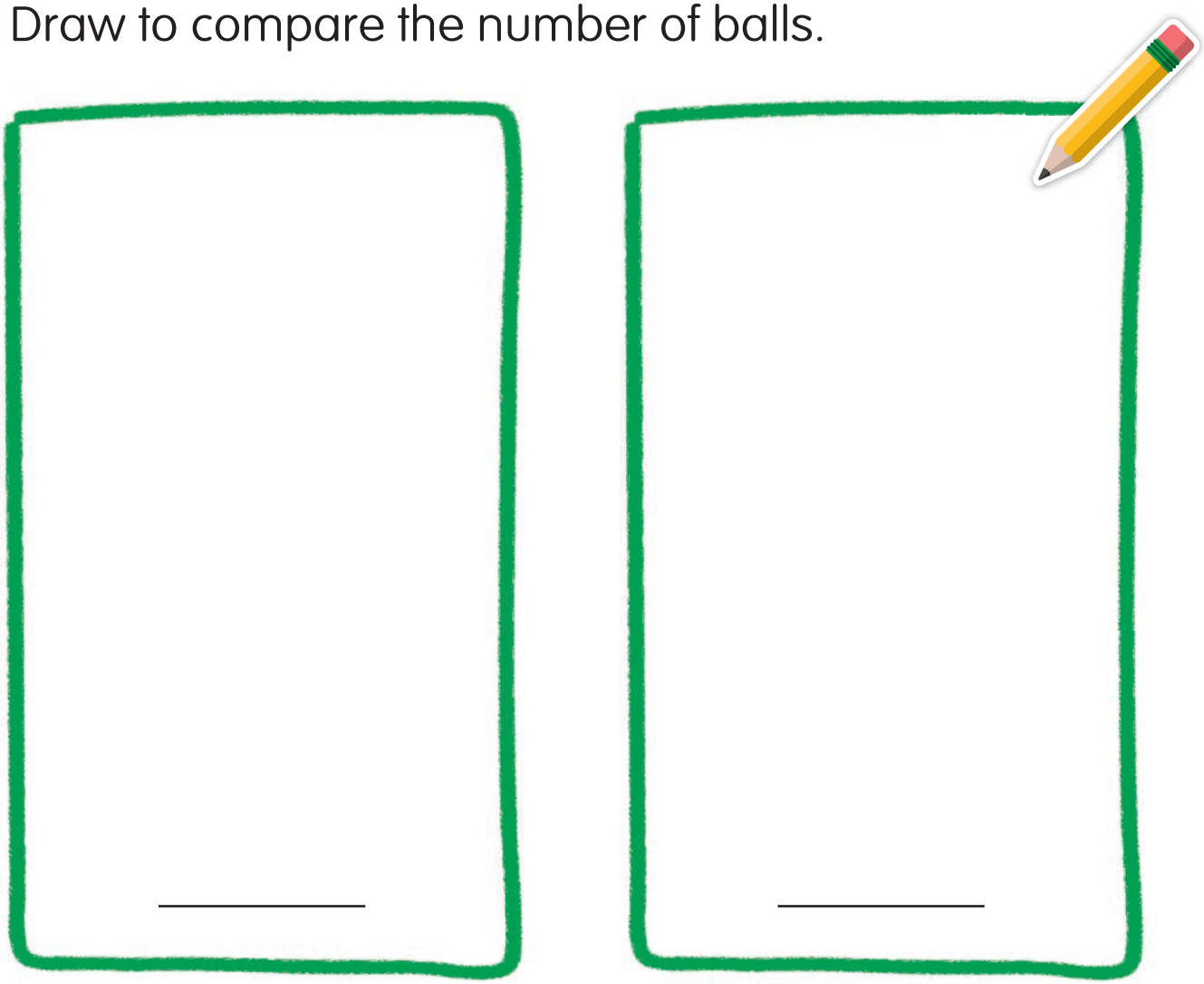

There are 28 soccer balls. There are 31 footballs.
Draw to compare the number of balls.

There are _____ footballs than soccer balls.

There are _____ soccer balls than footballs.

©Curriculum Associates, LLC Copying is not permitted.

Explore Together

Compare Numbers

Nora picks 52 apples. Nick picks 25 apples.
Who picks more apples?

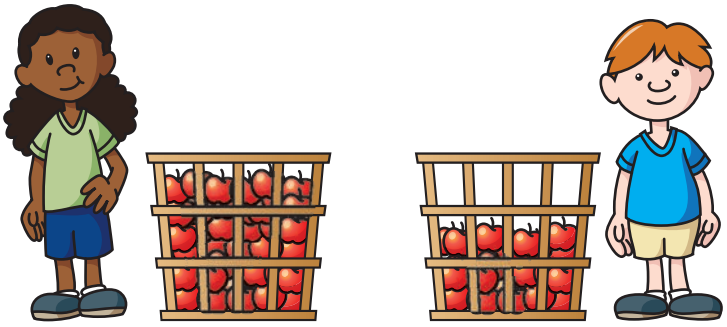

Model It **Find 52 ? 25.**

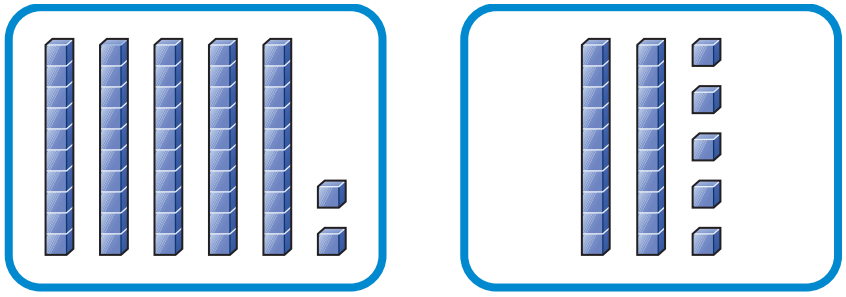

Tens	Ones
5	2

Tens	Ones
2	5

Compare tens.

5 tens **is greater than** 2 tens

5 tens > 2 tens

52 ◯ 25

©Curriculum Associates, LLC Copying is not permitted.

Learn Together

Compare Numbers

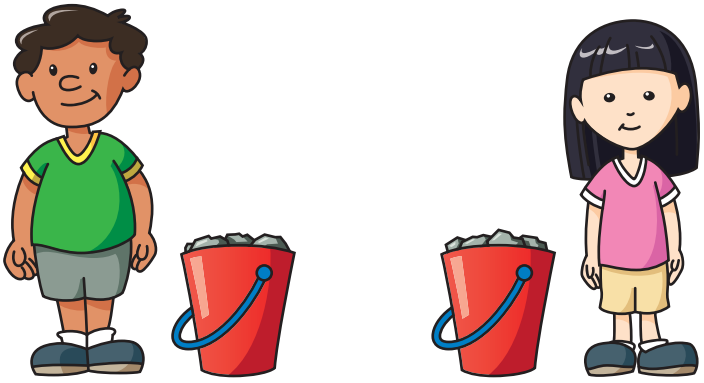

Gabe collects 35 rocks.

Rose collects 39 rocks.

Who collects fewer rocks?

Model It **Find 35 ? 39.**

Compare tens.

Tens are the same.

Compare ones.

Tens	Ones
3	**5**

Tens	Ones
3	**9**

5 ones **is less than** 9 ones

5 ones < 9 ones

5 ◯ 9

35 ◯ 39

Talk About It **Do you agree? Why or why not?**

Fred collects 35 rocks.

Buzz says Fred collects more rocks than Gabe.

©Curriculum Associates, LLC Copying is not permitted.

Practice Together

Compare Numbers

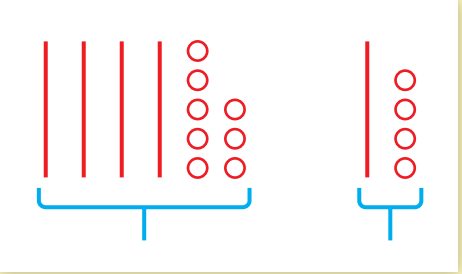

Jen has 48 coins. Kim has 14 coins.
Who has more coins?

48 **14**

4 tens is greater than 1 ten

48 > **14**

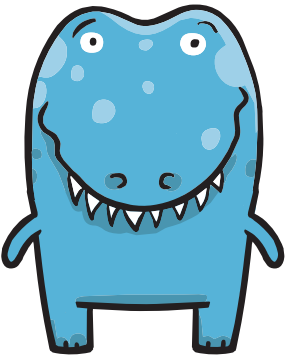

1 Fill in the blanks, then write <, >, or = in the circle.

_____ tens _____ ones _____ tens _____ ones

72 ◯ **72**

2 Write <, >, or = in the circle.

23 ◯ **27**

©Curriculum Associates, LLC Copying is not permitted.

Practice by Myself

Compare Numbers

3

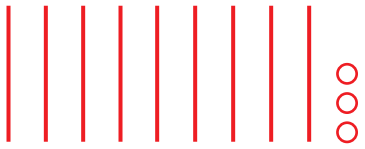

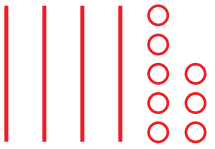

Fill in the blanks, then write <, >, or = in the circle.

_____ tens _____ ones

_____ tens _____ ones

93 ◯ 48

4 Fill in the blanks, then write <, >, or = in the circle.

_____ tens _____ ones

_____ tens _____ ones

16 ◯ 60

5 Write <, >, or = in the circle.

42 ◯ 45

29 ◯ 29

50 ◯ 36

©Curriculum Associates, LLC Copying is not permitted.