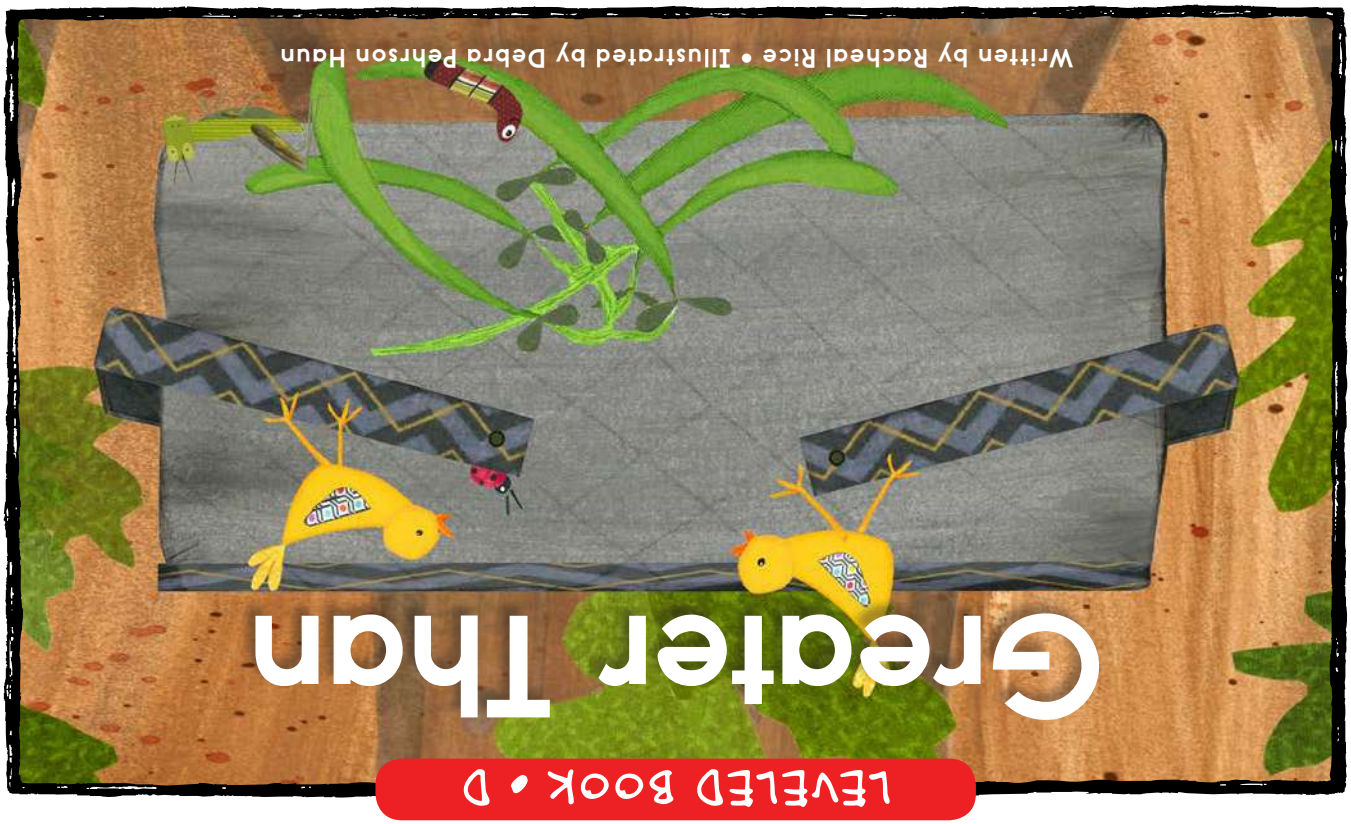

Greater Than

A Reading A–Z Level D Leveled Book • Word Count: 66

Connections

Writing and Art

Draw two plates of vegetables with a different number of vegetables on each plate. Write a sentence about which plate has a greater number of vegetables.

Math

Write two numbers. Have a partner draw the greater-than symbol to compare the numbers. Check your partner's work.

Reading A–Z

Visit **www.readinga-z.com** for thousands of books and materials.

Greater Than

Written by Racheal Rice
Illustrated by Debra Pehrson Haun

www.readinga-z.com

Focus Question

How do you know which number is greater?

Six is greater than one.
Which group of vegetables has more than any other?
Which number is the greatest?

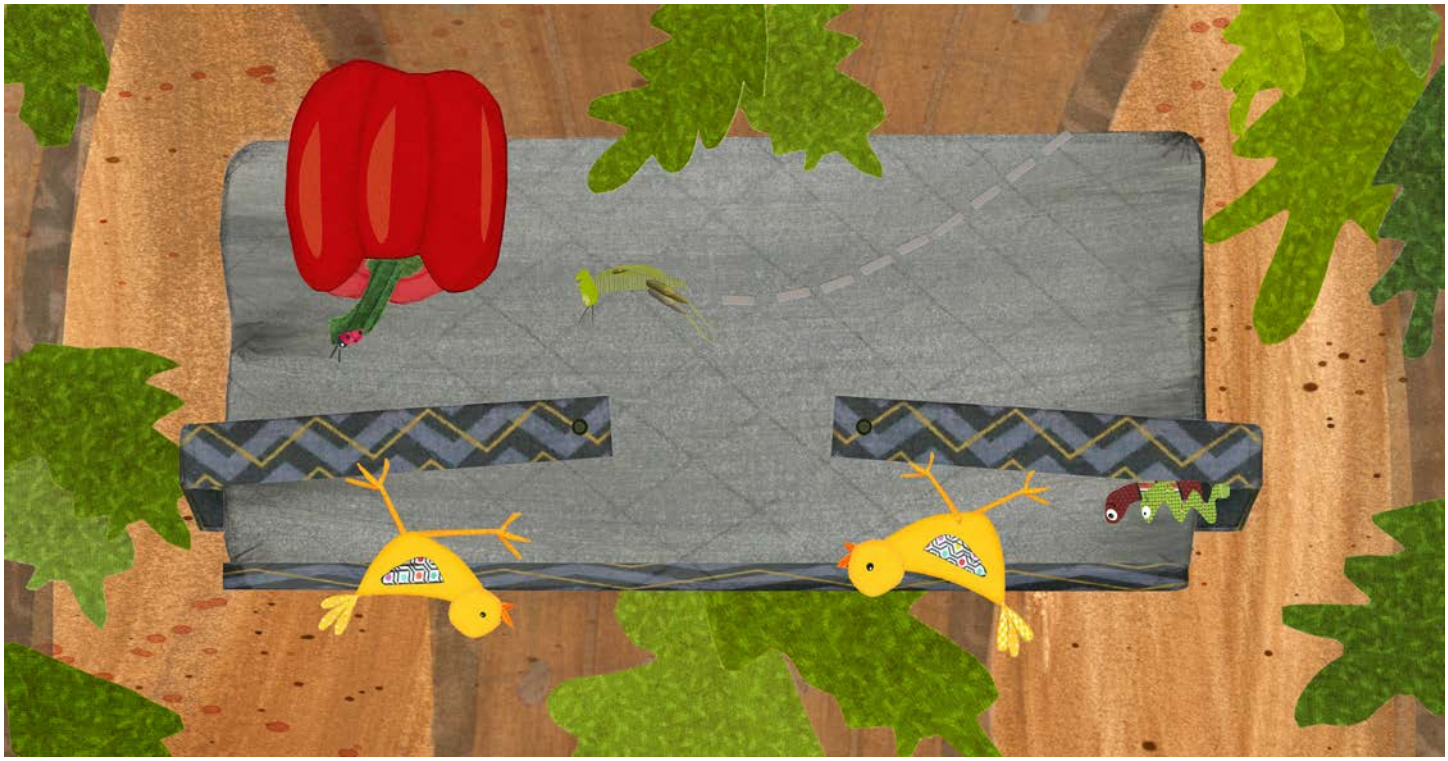

There is one pepper.

Words to Know

compare	more
greater than	numbers
greatest	vegetables

Greater Than
Level D Leveled Book
© Learning A–Z
Written by Racheal Rice
Illustrated by Debra Pehrson Haun

All rights reserved.

www.readinga-z.com

Correlation

LEVEL D	
Fountas & Pinnell	D
Reading Recovery	5–6
DRA	6

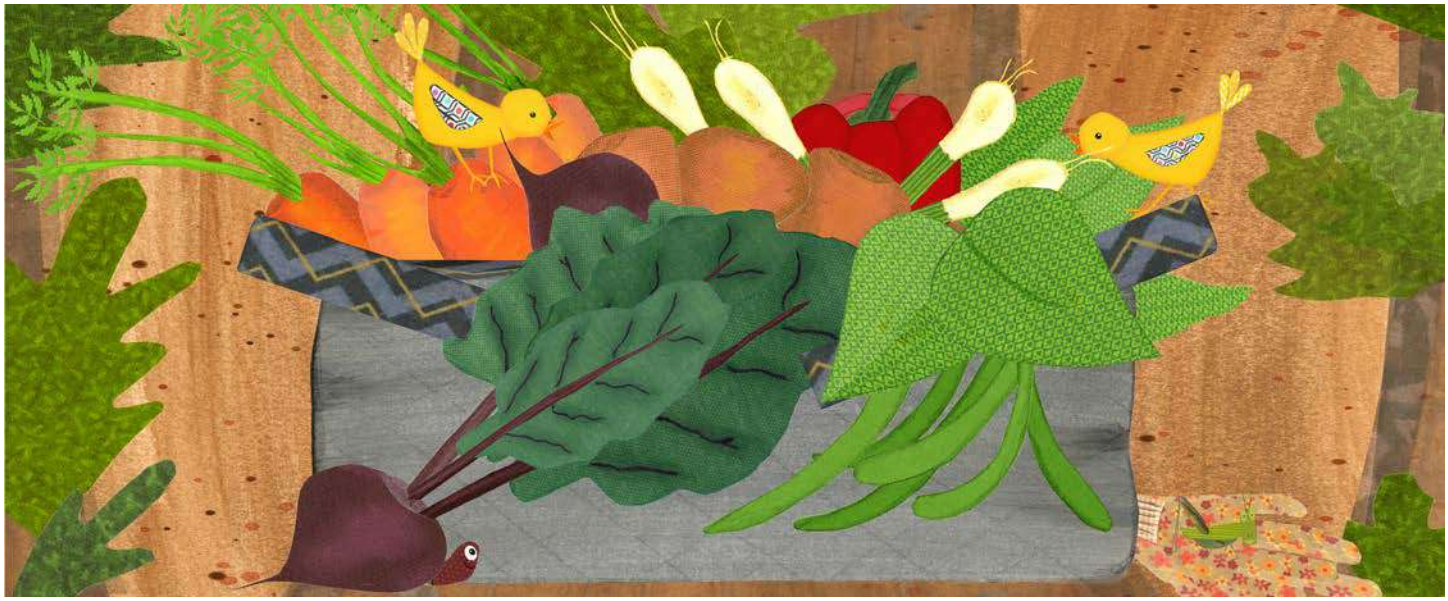

Many vegetables grow in the garden. Compare the numbers to find which one is greater.

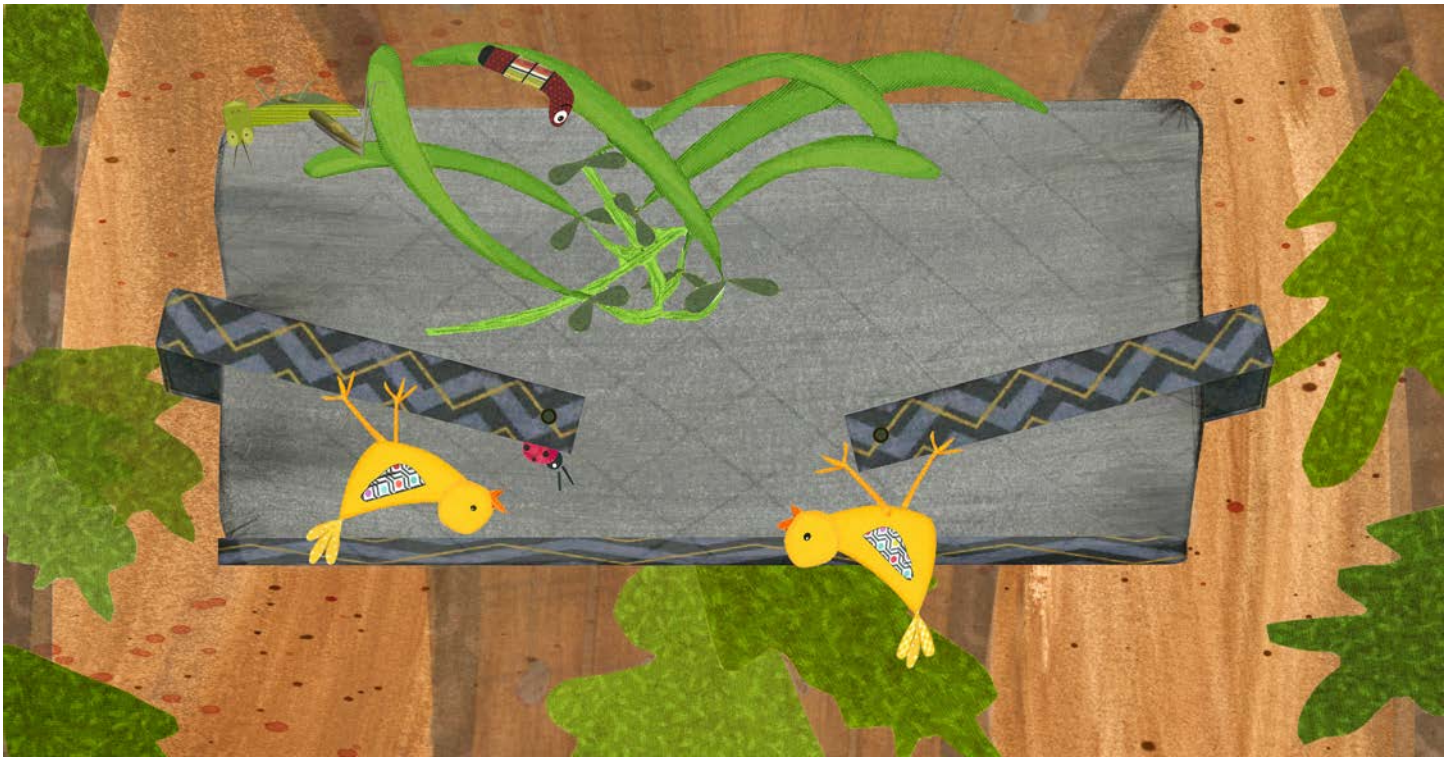

There are six beans.

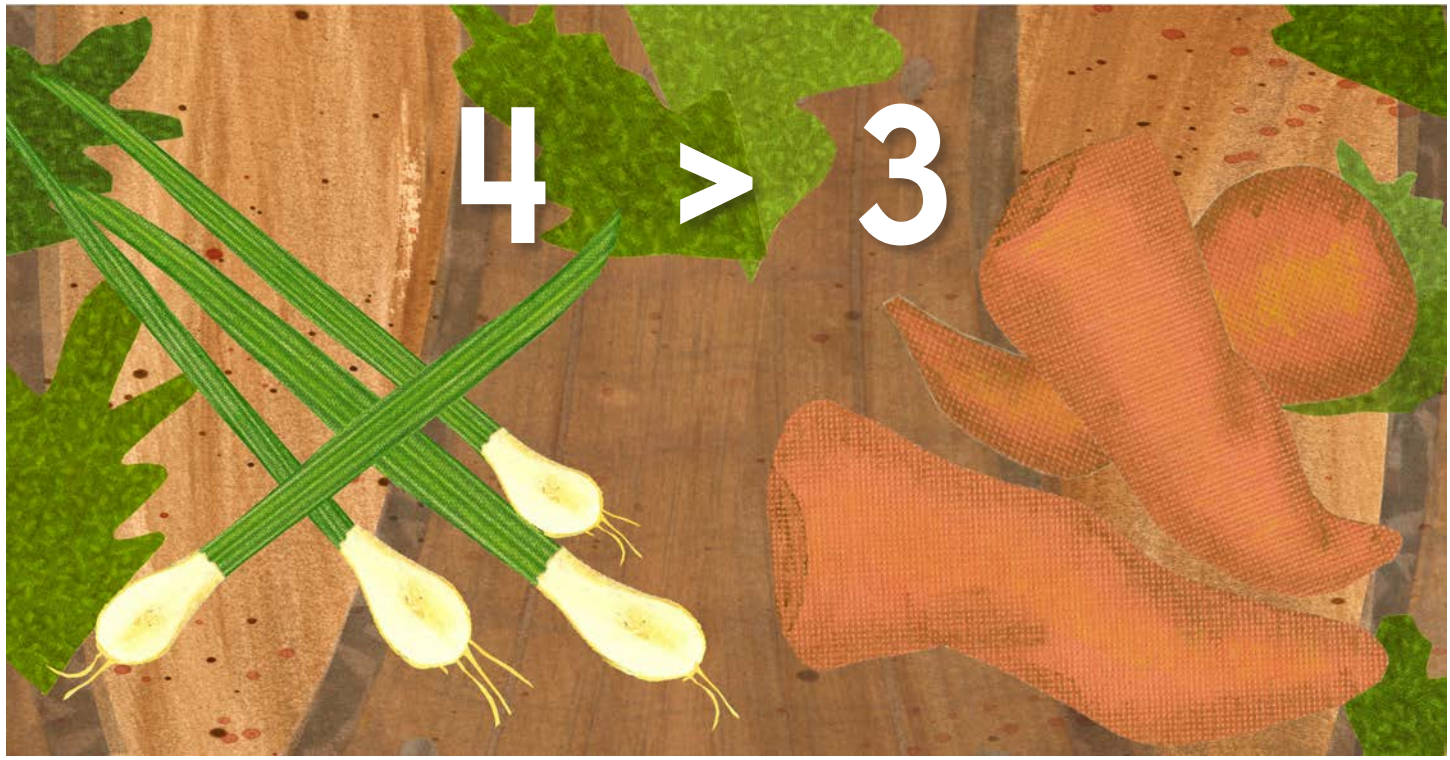

Four is greater than three.

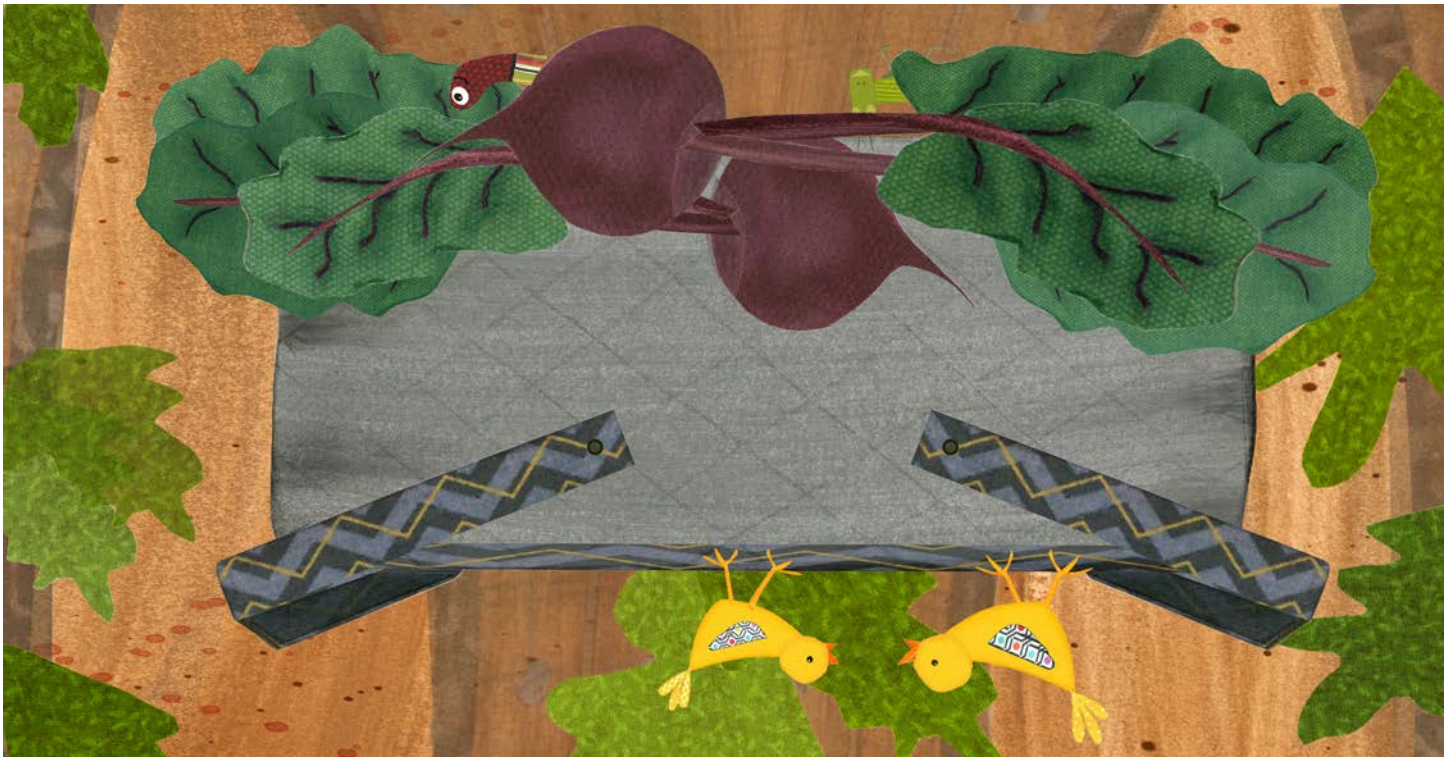

There are two beets.

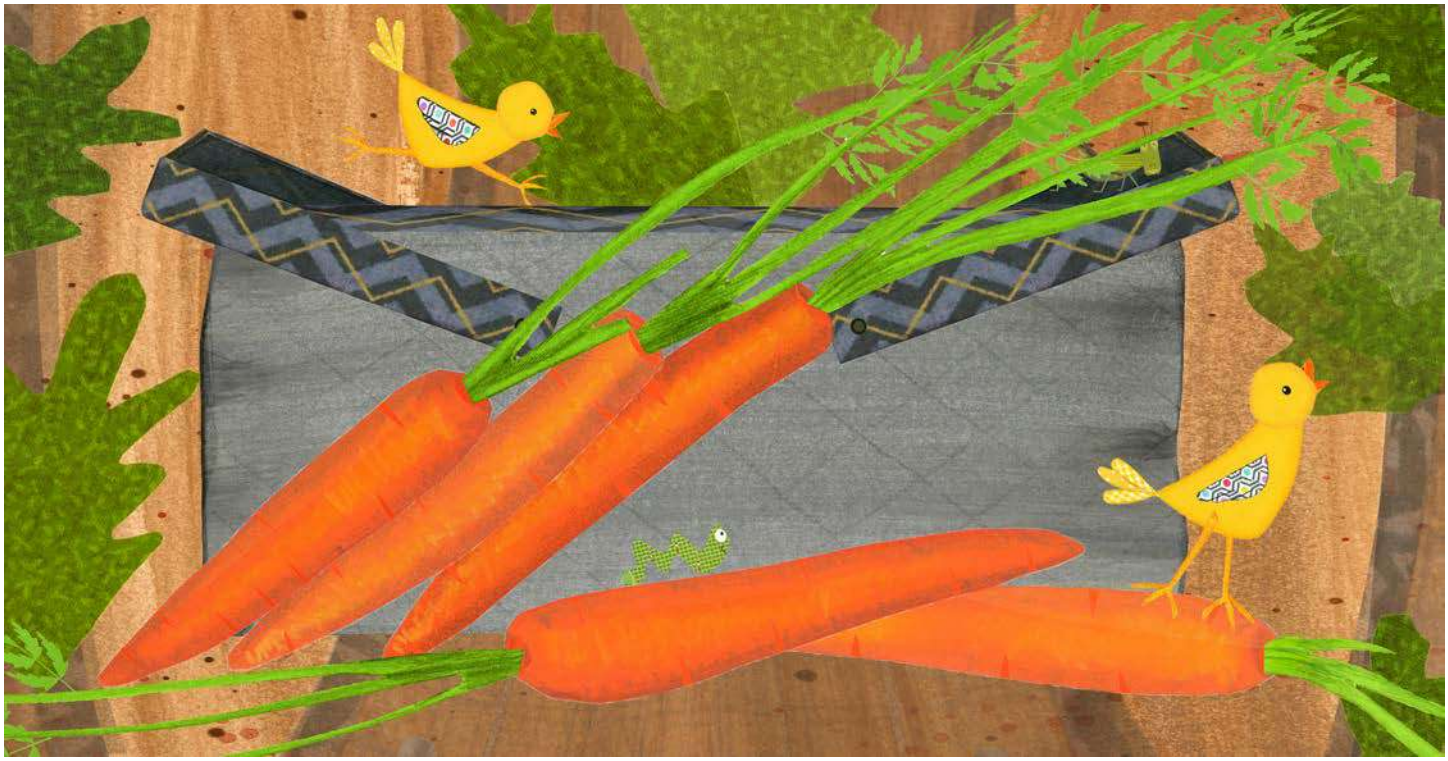

There are five carrots.

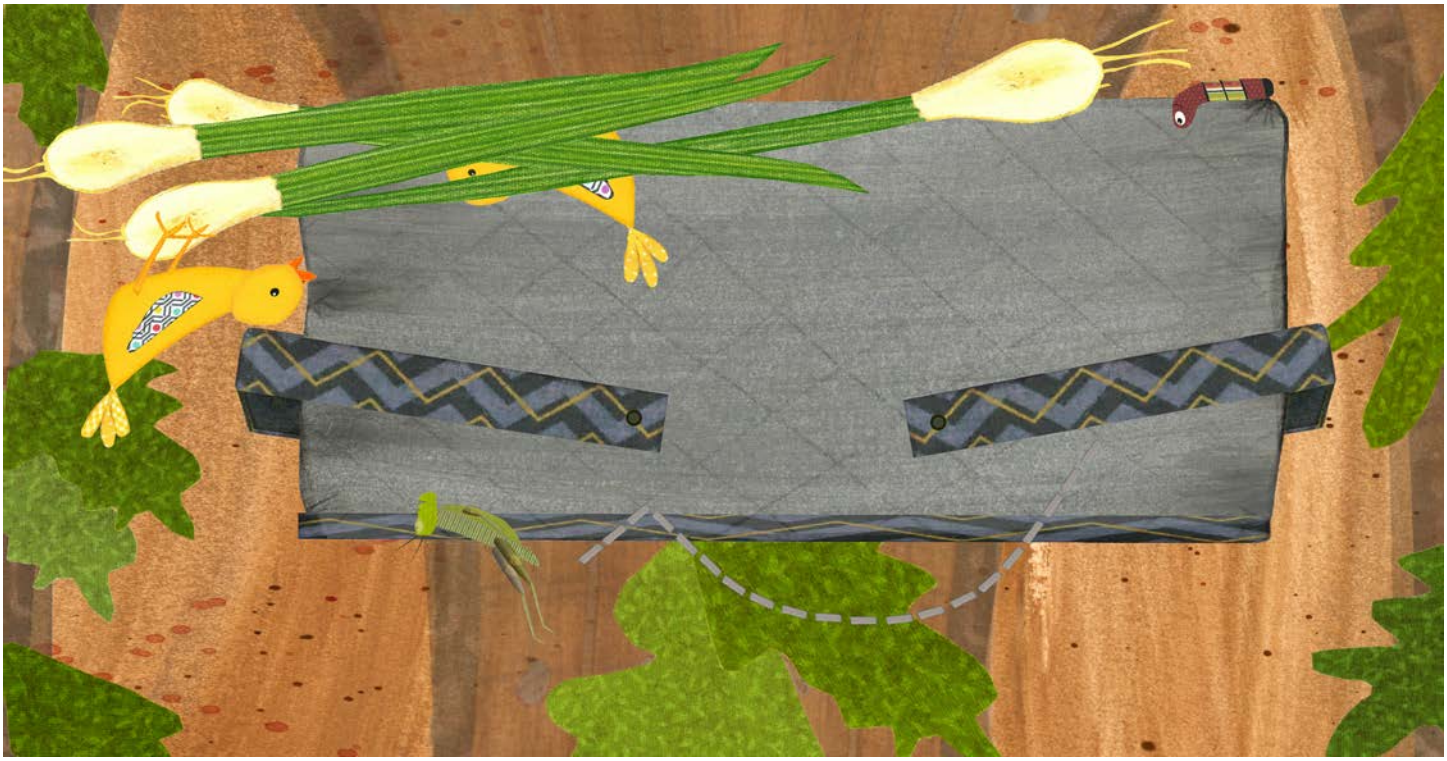

There are four onions.

Five is greater than two.

There are three yams.