Quadrilateral Comic Strip

Name_____

Inside every box draw the corresponding quadrilaterals and their attributes. Get Creative!!

Trapezoid

Parallelogram

Square

Rhombus

Rectangle

Name_____ Triangle Comic Strip

Creatively draw and describe your triangle

Scalene

Equilateral

Right

Isosceles