Name: _____ Pd: _____

POTENTIAL AND KINETIC ENERGY SCIENCE STARTERS

(INSERT DATE)

ALL UNIT SCIENCE STARTERS MUST BE TURNED IN BY THE UNIT TEST TO RECEIVE CREDIT

Date:	Question:	Answer:
Monday ___/2	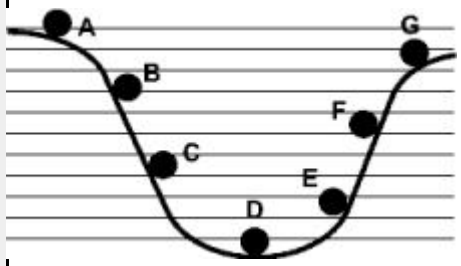	Which letter shows the ball when it has the maximum kinetic energy? A B C D E F G
Tuesday ___/2	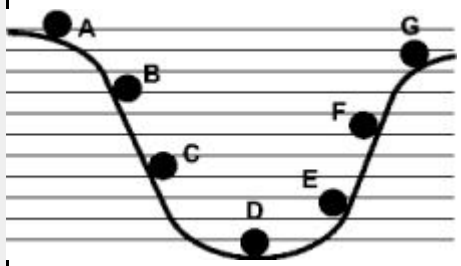	Which letter shows the ball when it has the least potential energy? A B C D E F G
Wednesday ___/2	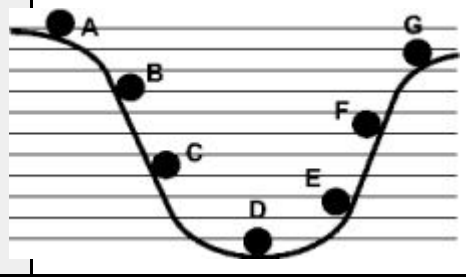	Which sequence correctly shows an decrease in potential energy? A. EFBG B. DEBF C. BFEC D. AGFC

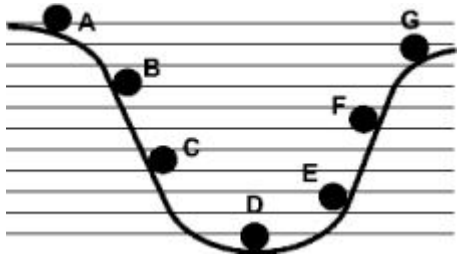

Name: _____ Pd: _____

POTENTIAL AND KINETIC ENERGY SCIENCE STARTERS

(INSERT DATE)

***ALL UNIT D IN BY THE UNIT TEST TO**

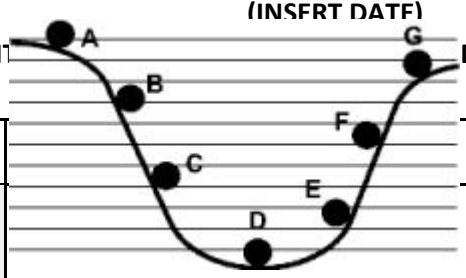

Date:		Answer:
Monday ___/2	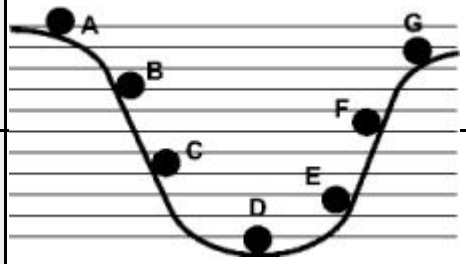	Which letter shows the ball when it has the maximum kinetic energy? A B C D E F G
Tuesday ___/2		Which letter shows the ball when it has the least potential energy? A B C D E F G

Wednesday ___/2		Which sequence correctly shows an decrease in potential energy? A. EFBG B. DEBF C. BFEC D. AGFC
Thursday ___/2	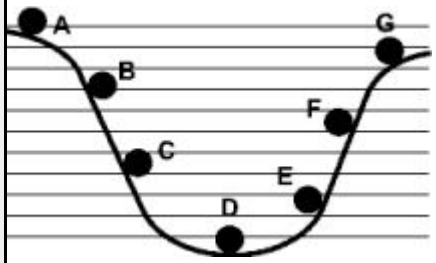	Which sequence correctly shows an decrease in kinetic energy? A. EFBG B. DEBF C. BFEC D. AGFC

Friday ___/2	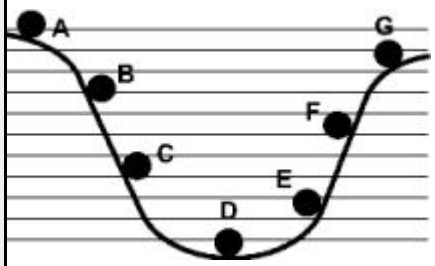	Which sequence correctly shows an increase in potential energy? A. EFBG B. DEBF C. BFEC D. AGFC

CUBE Test-Taking Strategy

C	Circle your vocabulary words
U	Underline important words
B	BOX in the question
e	~~ELIMINATE~~ wrong answers

Thursday ___/2	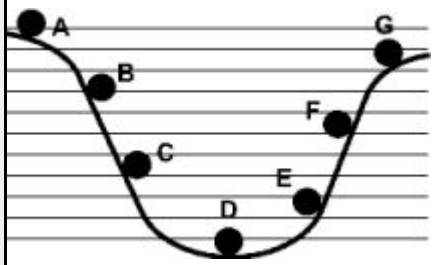	Which sequence correctly shows an decrease in kinetic energy? A. EFBG B. DEBF C. BFEC D. AGFC

Friday ___/2	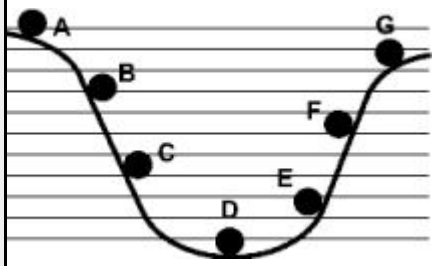	Which sequence correctly shows an increase in potential energy? A. EFBG B. DEBF C. BFEC D. AGFC

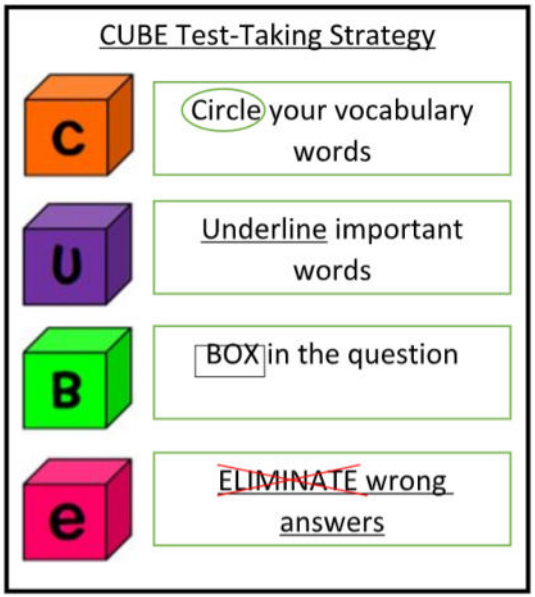