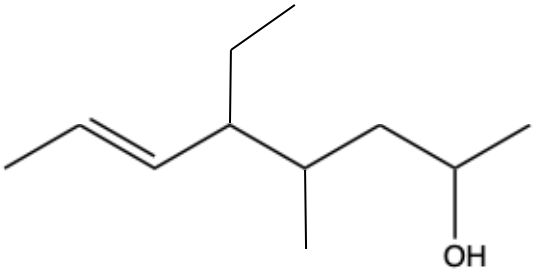

Completely name and number the molecule, using the IUPAC system

Completely name and number the molecule, using the IUPAC system

Hint: 12C's = dodec

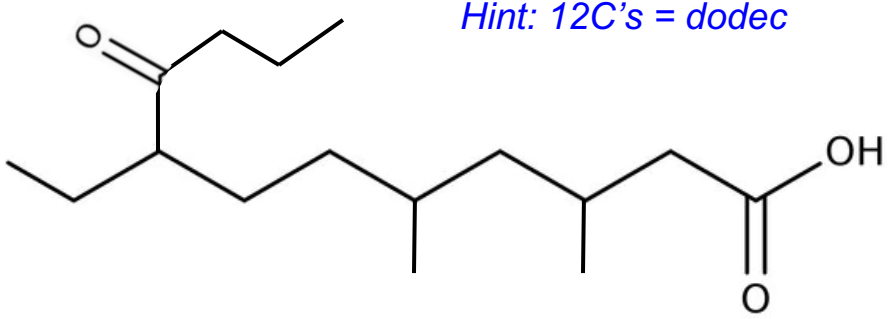

Completely name and number the molecule, using the IUPAC system

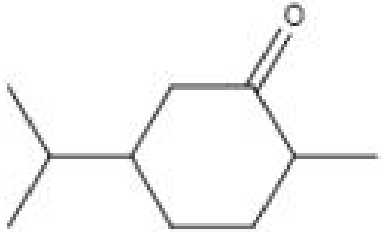

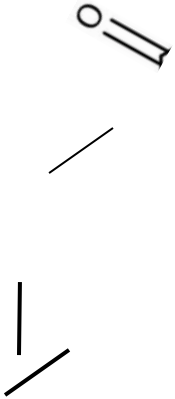

Completely name and number the molecule, using the IUPAC system

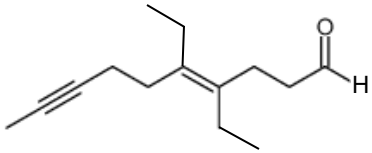

Completely name and number the molecule, using the IUPAC system

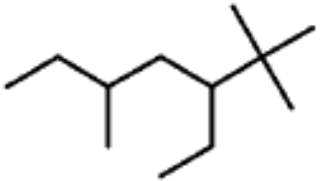

Draw the bond-line structure for the given name:

cis-5-chloro-6-fluoro-5,6-dimethyloct-2-ene

Draw the bond-line structure for the given name:

2-hydroxy-3-isopropyl-4-methylheptan-1-al

Draw the bond-line structure for the given name:

2-amino-3,3,4,5-tetramethylcyclohexan-1-one