Name: _____ 1

Total Points:

_____/25

1. Measure the length of each object with your centimeter cubes. Complete the statements. (2 points)

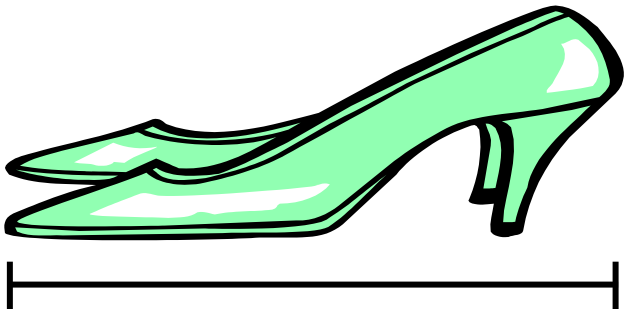

The shoes are _____ centimeter cubes long.

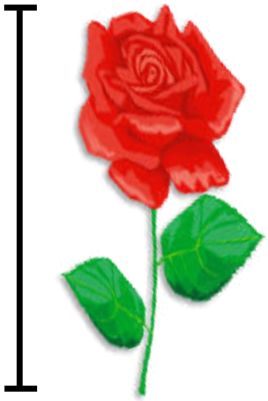

The rose is _____ centimeter cubes long.

2. Use the pictures to answer the questions. (4 points)

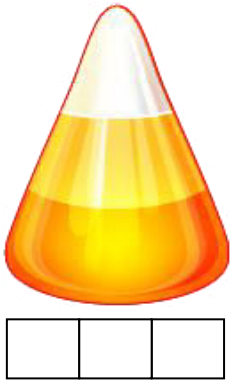

3 centimeter cubes

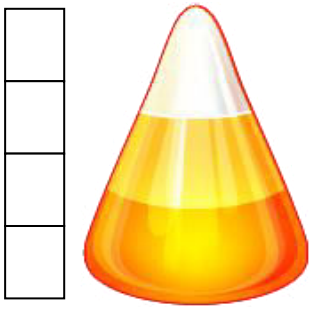

4 centimeter cubes

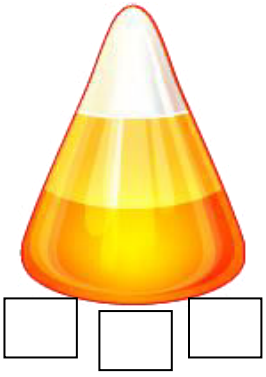

3 centimeter cubes

a. Circle the pictures that are measured correctly.

b. Explain how you would fix the picture that shows an incorrect measurement?

_____

_____

3.

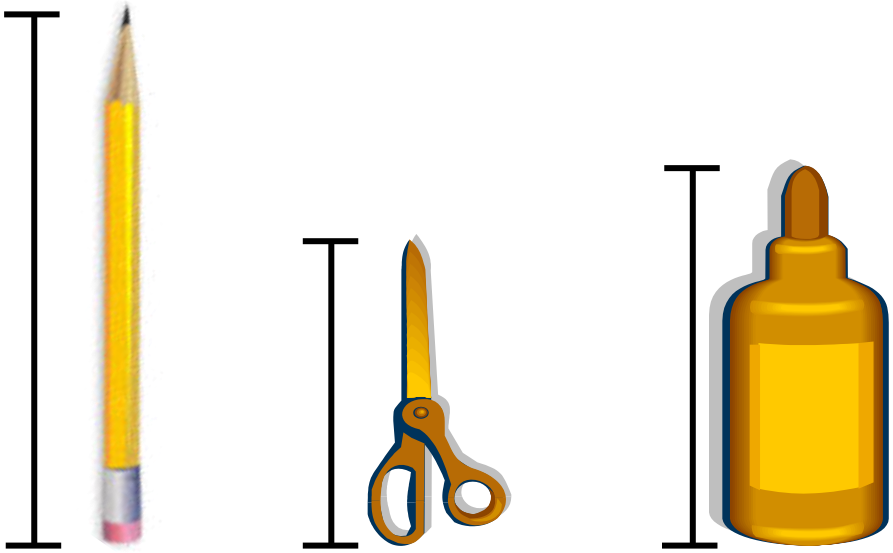

Use centimeter cubes to measure the pictures from top to bottom. Answer the questions about the pictures. (5 points)

a. The pencil is _____ centimeter cubes tall.

b. The scissors are _____ centimeter cubes tall.

c. The glue is _____ centimeter cubes tall.

d. The glue is taller than the _____ and it is

shorter than the _____.

---

4. Use centimeter cubes to measure the insects from left to right. Write the length of each insect in the blanks below. (3 points)

A. 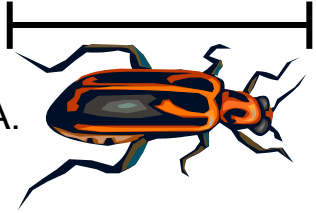

B. 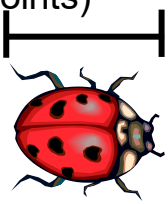

C. 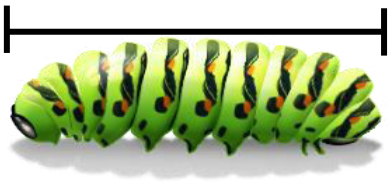

_____ centimeter cubes _____ centimeter cubes _____ centimeter cubes

Order the insects from longest to shortest in the blanks below. (3 points)

_____ _____ _____

Name: _____ 3

Use your centimeter cubes to model each length and answer the question. Write a statement for your answer. (2 points each)

5. Paul's toy truck is 8 centimeters long and his toy car is 5 centimeters long. How much longer is the toy truck than the toy car?

---

6. Tony draws a line that is 4 centimeters taller than Mike's line. If Mike's line is 6 centimeters long, how long is Tony's line?

---

7. Sara's ribbon is 9 centimeters long. Abby's ribbon is 7 centimeters long. How much shorter is Abby's ribbon than Sara's ribbon?

Name: _____ 4

Use the pictures to answer the questions.
(1 point each)

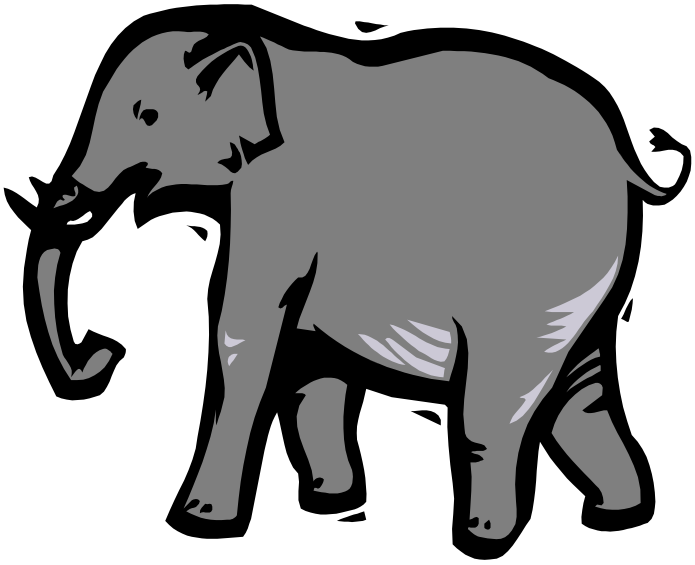

The elephant is 7 centimeters tall.

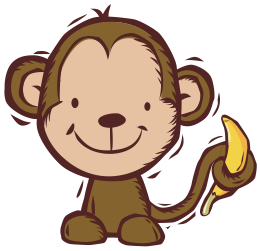

The monkey is 3 centimeters tall.

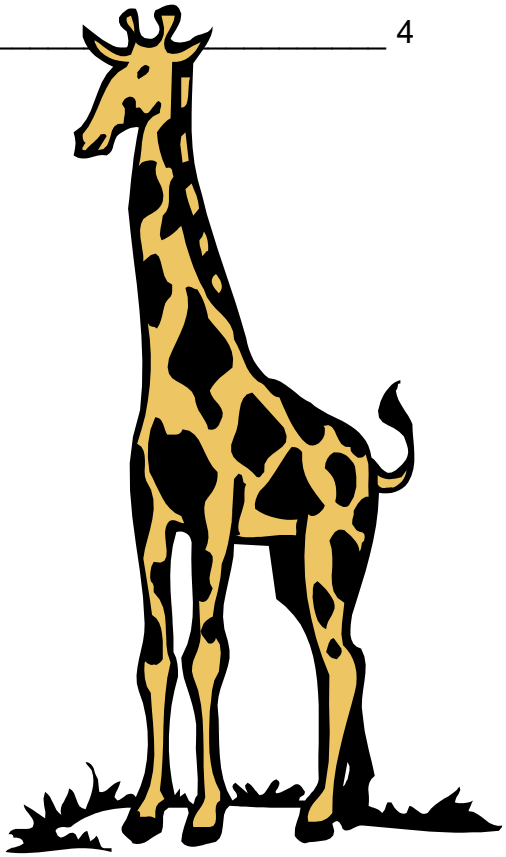

The giraffe is 11 centimeters tall.

8. Circle the choice that orders the animals from shortest to tallest.

   a. monkey, giraffe, elephant

   b. giraffe, elephant, monkey

   c. monkey, elephant, giraffe

   d. elephant, monkey, giraffe

9. The zoo got a tiger that is 3 centimeters taller than the monkey. How tall is the tiger?

   a. 10 centimeters

   b. 6 centimeters

   c. 14 centimeters

   d. 3 centimeters

Teacher Scoring Guide

Teacher Information:

- This evaluation is to be administered after all parts of Lesson 6 have been sufficiently completed and students exhibit understanding through formative assessments.
- All items should be read aloud to students.
- The total point value of this evaluation is 25. On page 1 of the student evaluation, there is a space provided for the total points earned.

Item #	Point Value
1	2 points - 1 point per blank
2	4 points - 1 point per picture, 1 point for explanation
3	5 points - 1 point per blank
4	6 points - 1 point per measurement, 3 points for ordering correctly
5	2 points - 1 point for modeling, 1 point for statement
6	2 points - 1 point for modeling, 1 point for statement
7	2 points - 1 point for modeling, 1 point for statement
8	1 point for correct answer
9	1 point for correct answer