Name _____Date_____

1.

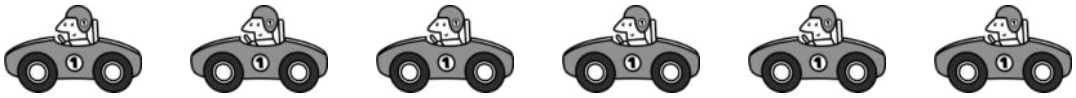

Circle groups of three cars.

There are _____ groups of three cars.

2.

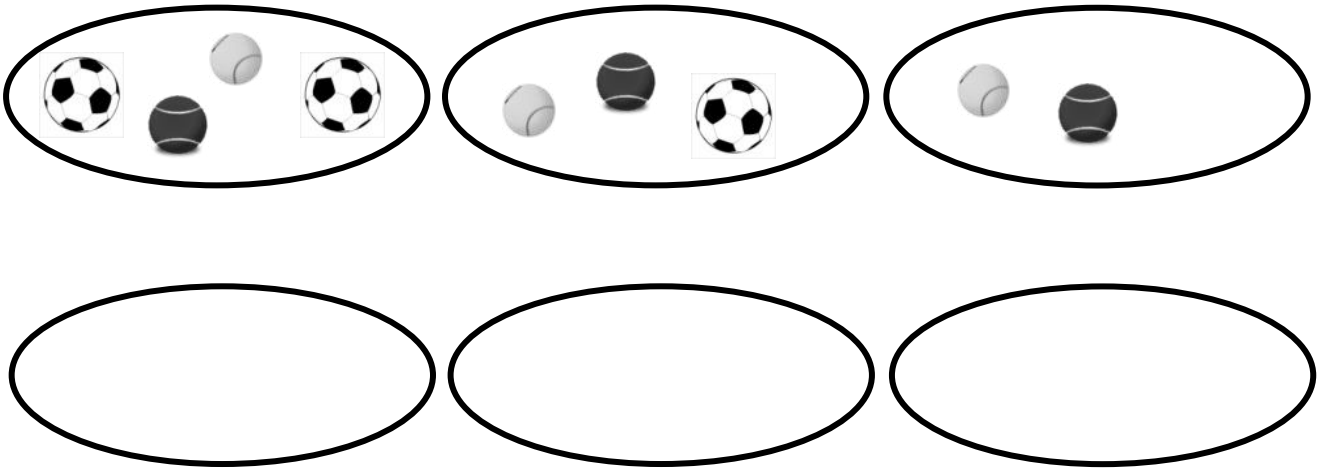

Redraw the balls to make each of the 3 groups have an equal number.

3 groups of _____ balls = _____ balls

Materials on this assessment is correlated to the 2nd Grade Engage NY Module 6 Topic A.

3.

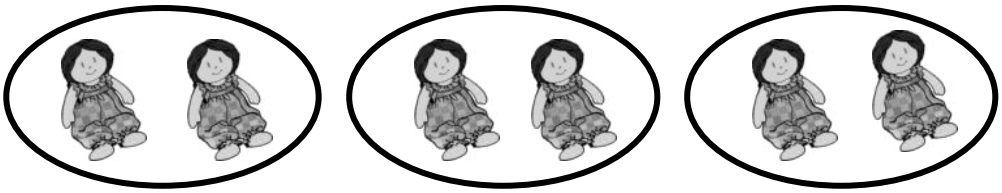

Write an addition sentence to show the number of objects in each group. Then find the total.

a. _____ + _____ + _____ = _____

b. 3 groups of _____ = _____

4.

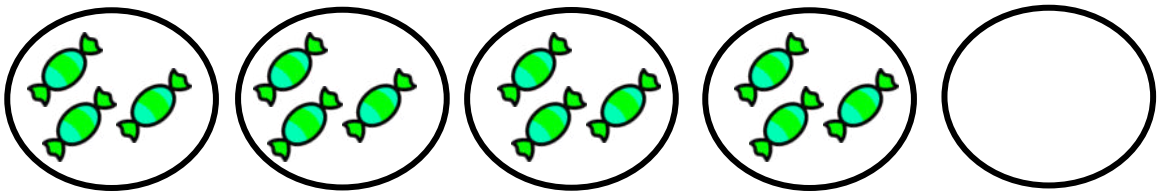

Show three more.

a. _____ + _____ + _____ + _____ + _____

b. 5 groups of _____ = _____

5.

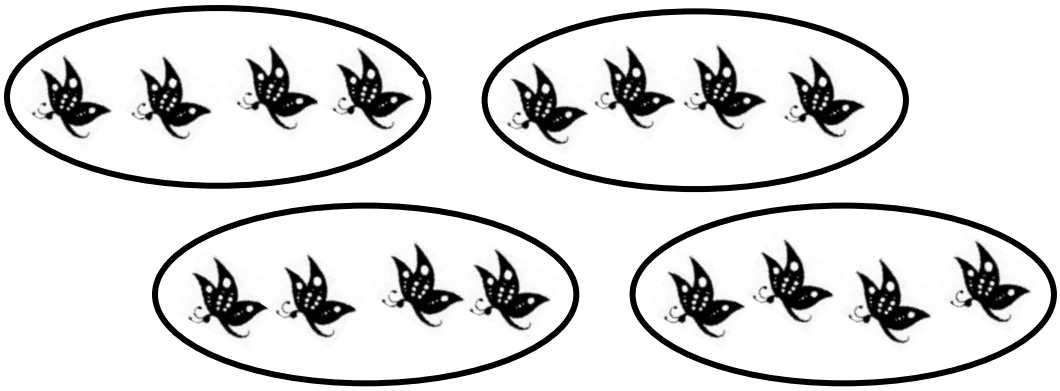

Write an addition sentence to match the picture. Then bundle to show a more efficient way to add.

a. _____ + _____ + _____ + _____ = _____

b. _____ + _____ = _____

c. 4 groups of _____ = 2 groups of _____

6.

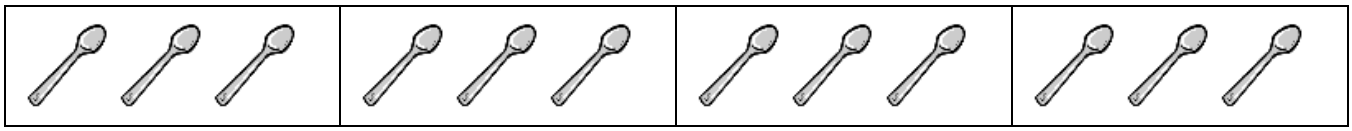

Write a repeated addition sentence to find the total of each tape diagram.

a. _____ + _____ + _____ + _____ = _____

b. 4 groups of _____ = _____

Rubric

1	1 point for each correct group 1 point for correct fill in the blank	3 points
2	1 point for each correct group 1 point for correct fill in the blank	5 points
3a	1 point for addition sentence 1 point for correct sum	2 points
3b	1 point for correct groups 1 point for correct answer	2 points
4a	1 point drawing 1 point for correct sum	2 points
4b	1 point for correct groups 1 point for correct answer	2 points
5a	1 point for addition sentence 1 point for correct sum	2 points
5b	1 point bundle sentence 1 point correct sum	2 points
5c	1 point for correct groups 1 point for correct answer	2 points
6a	1 point for addition sentence 1 point for correct sum	2 points
6b	1 point for correct groups 1 point for correct answer	2 points
	Total Points	26 points