Grade 2 Module 6 Topic A Quiz Name _____

1.

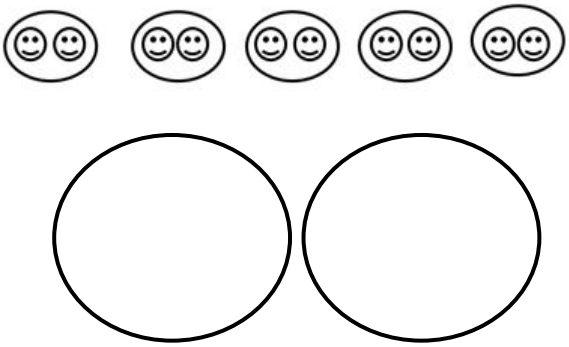

Redraw the smiley faces into 2 equal groups.

2 groups of _____ = _____.

2.

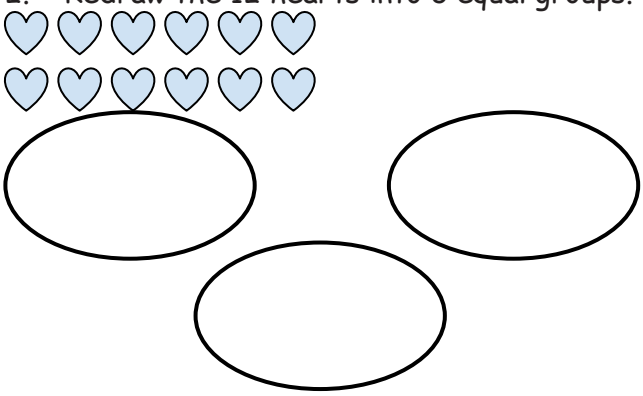

Redraw the 12 hearts into 3 equal groups.

3 groups of _____ hearts

3.

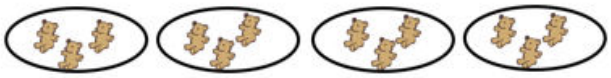

Write a repeated addition equation to show the number of objects in each group. Then, find the total.

_____ + _____ + _____ + _____ = _____

4 groups of _____ = _____

4. Draw 3 groups of 5 stars. Then, write a repeated addition equation to match.

5.

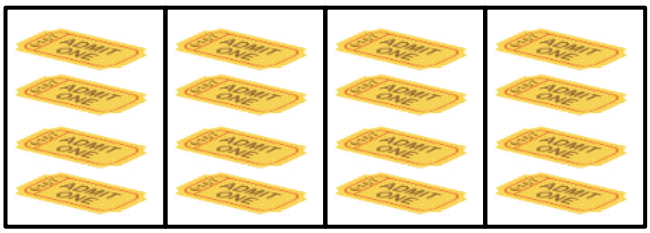

Write a repeated addition equation to find the total of each tape diagram.

_____ + _____ + _____ + _____ = _____

4 groups of _____ = _____

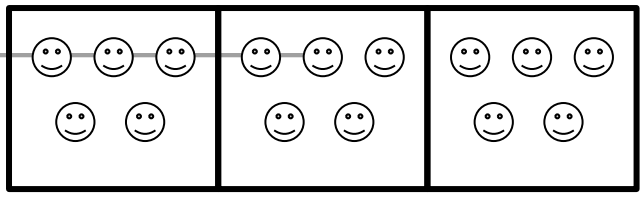

_____ + _____ + _____ = _____

3 groups of _____ = _____

4	4	4	4

_____ + _____ + _____ + _____ = _____

Grade 2 Module 6 Topic A Quiz Name _____

4 groups of _____ = _____