Gr1 Mod6 Topic E Quiz

1. Match the pennies to the coin with the same value.

a.

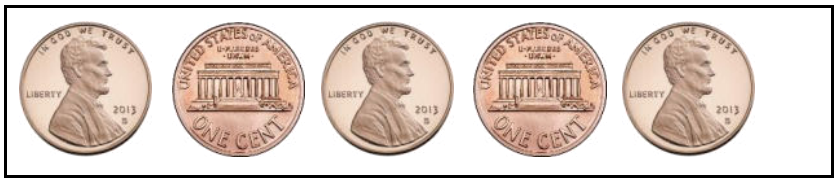

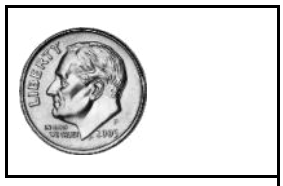

b.

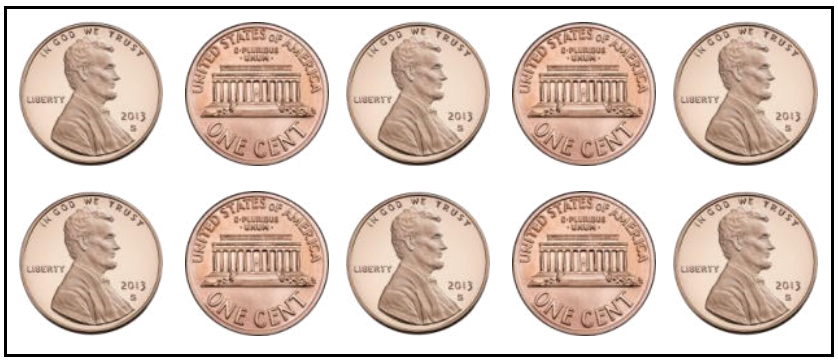

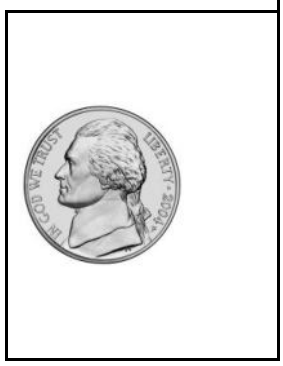

2.

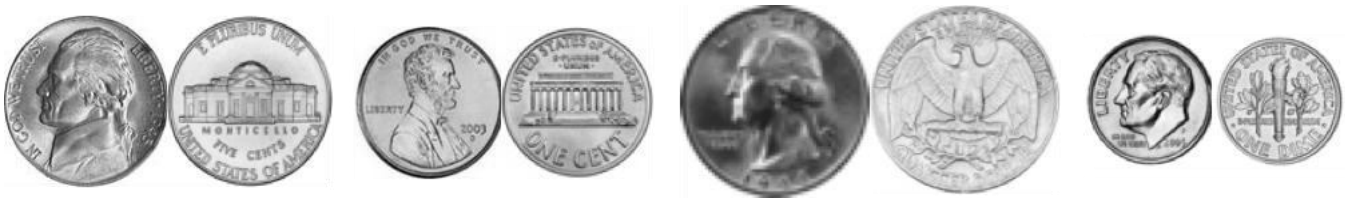

Use the word bank to write the names of the coins.

dimes	**nickels**	**pennies**	**quarters**

a.	b.	c.	d.

3. Add pennies to show the written amount.

a.	9 cents	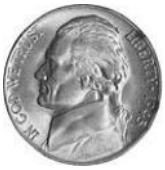
b.	29 cents	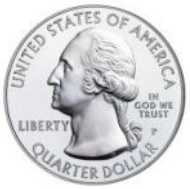

4. Solve. Match each statement to the coin that shows the value of the answer.

a. 5 pennies = _____cents	●	●	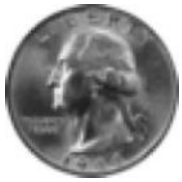
b. 6 cents + 4 cents = _____ cents	●	●	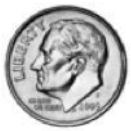
c. 1 quarter = _____cents	●	●	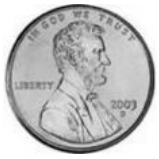
d. 6 cents – 5 cents = _____ cent(s)	●	●	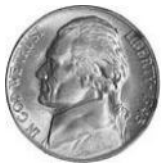

5.

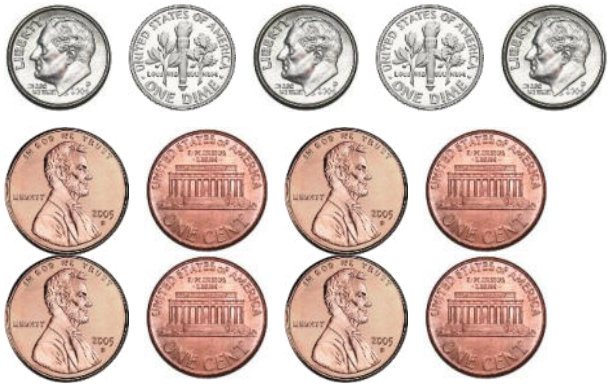

Find the value of the set of coins. Complete the place value chart to match.
Write an addition sentence to add the value of the dimes and the value of the pennies.

tens	ones