Gr1 Mod5 Topic A Quiz

1. How many corners and straight sides does each of the shapes below have?

| a. 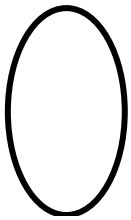 | b. 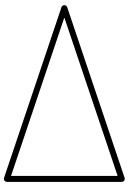 | c. 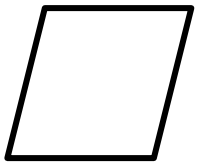 |
|---|---|---|
| _____ corners<br>_____ straight sides | _____ corners<br>_____ straight sides | _____ corners<br>_____ straight sides |

2. Look at the sides and corners of the shapes in each row.

a.

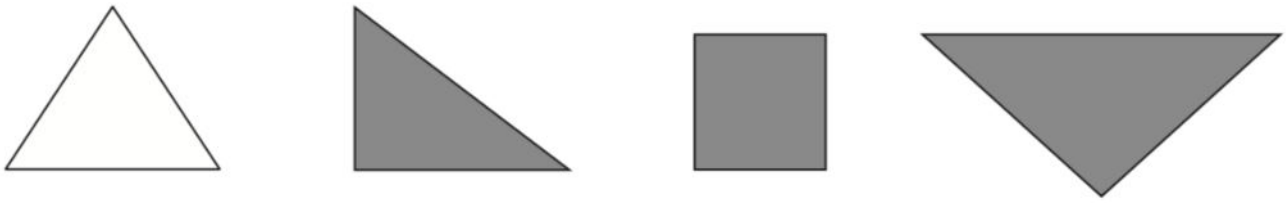

Cross off the shape that does not have the same number of sides and corners.

b.

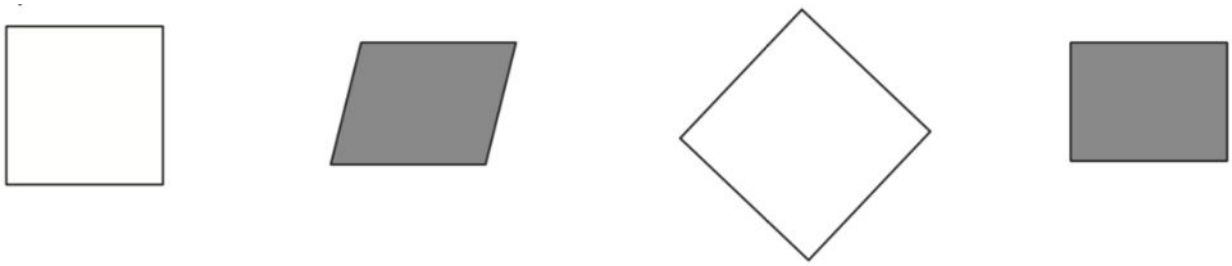

Cross off the shape that does not have the same kind of corners as the other shapes.

3. Write the name of each shape. Choose words from the word bank.

| 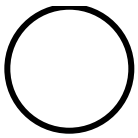 <br>_____ | 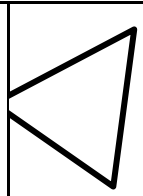 <br>_____ | 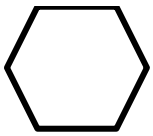 <br>_____ |
|---|---|---|

| Word Bank |
|---|
| Triangle<br>Circle<br>Rectangle<br>Hexagon<br>Rhombus |

4.

a.

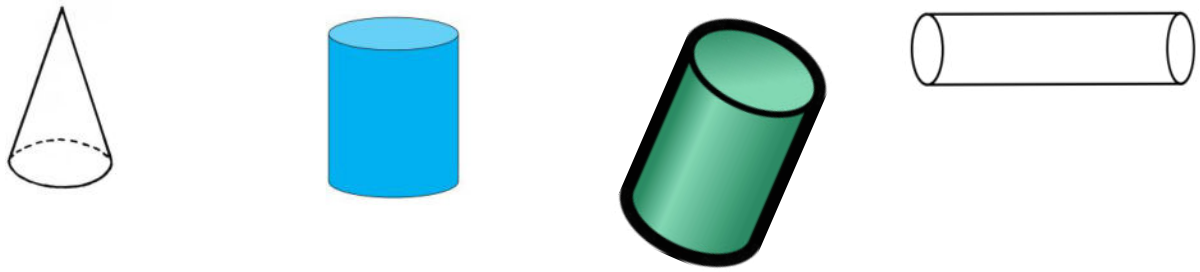

Circle all the cylinders.

b.

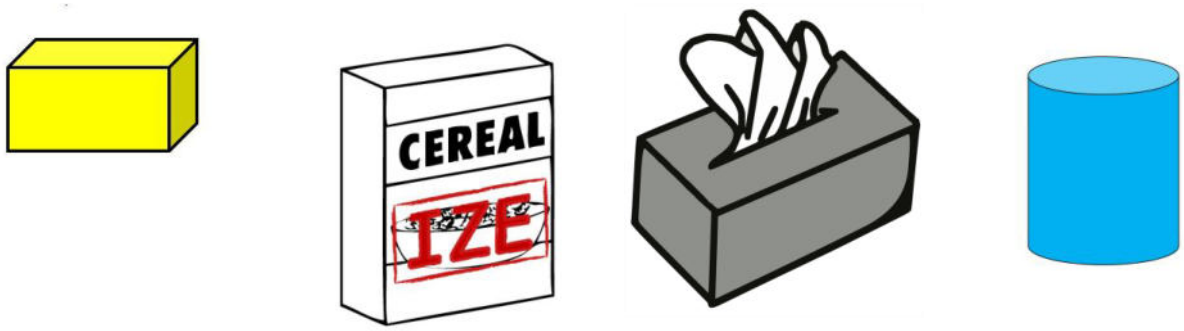

Circle all the rectangular prisms.

c.

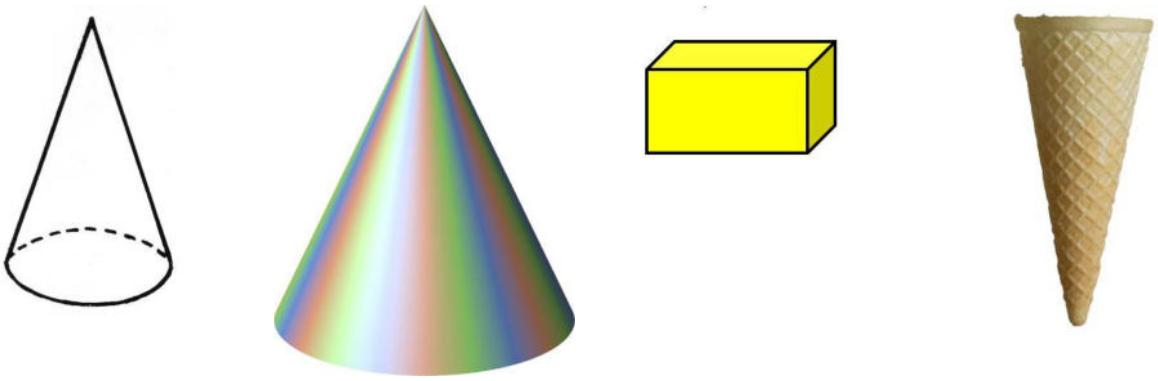

Circle all the cones.