Grade 1 Module 3 Topic C Quiz

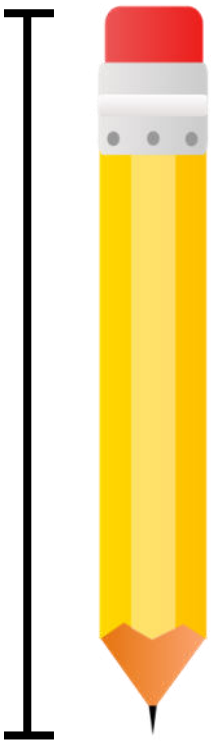

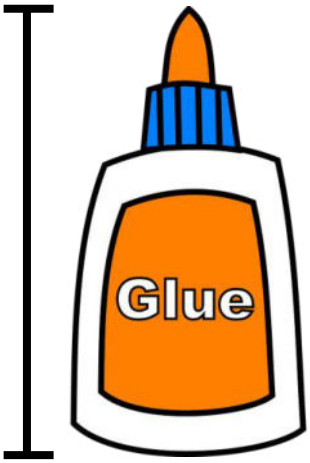

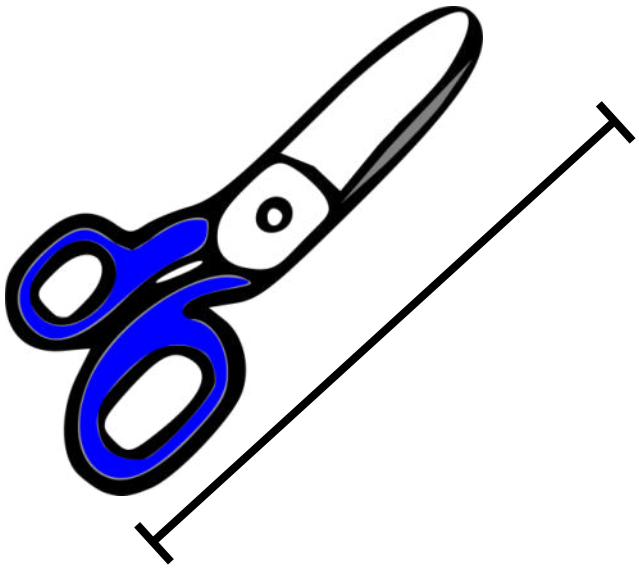

Measure the length of each object with your centimeter cubes.

1. Fill in the chart with your measurements.

Object	**Measurement**
pencil	
glue	
scissors	

2. List your objects from **shortest** to **longest**.

a. _____

b. _____

c. _____

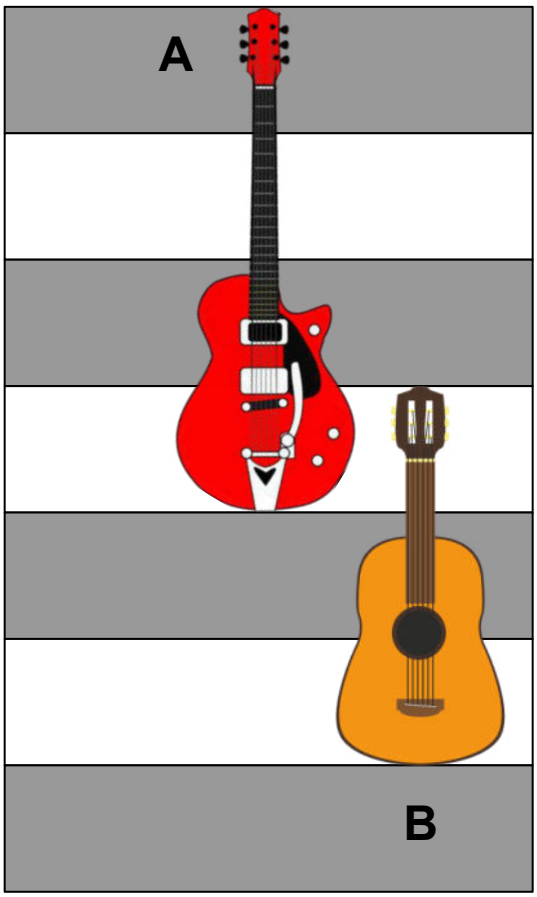

3. Look at the guitars. How much **longer** is Guitar A than Guitar B?

Guitar A is _____ unit(s) longer than Guitar B.

4. How much shorter is Guitar B than Guitar A?

Guitar B is _____ unit(s) shorter than Guitar A.

5. Measure each object with centimeter cubes. Answer the questions that go with the pictures.

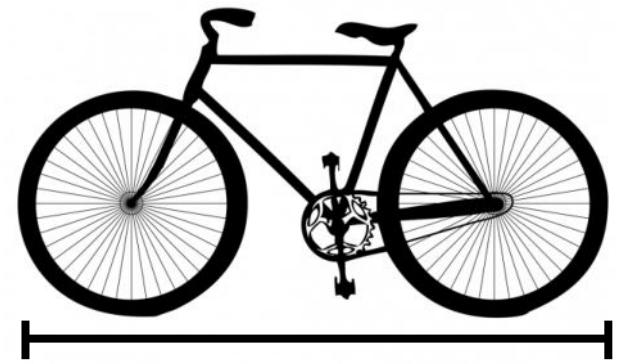

Bike A is _____ centimeters long.

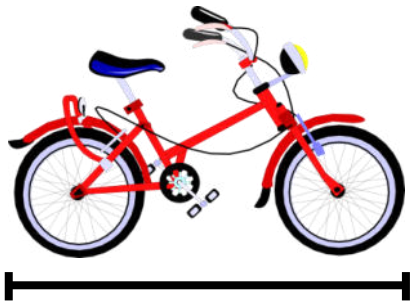

Bike B is _____ centimeters long.

a. How much longer is Bike A than Bike B?

Bike A is _____ centimeters longer than Bike B.

b. How much shorter is Bike B than Bike A?

Bike B is _____ centimeters shorter than Bike A.

Draw a picture to model the problem.

6. Mona's hair grew 7 centimeters. Claire's hair grew 15 centimeters. How much **less** did Mona's hair grow than Claire's hair?

7. Kea's boat is 12 centimeters long, and Megan's boat is 8 centimeters long. How much **shorter** is Megan's boat than Kea's boat?