Grade 1 Module 3 Topic B Quiz

For problems 1 and 2, measure the length of each object with your centimeter cubes. Then complete the statements.

1.

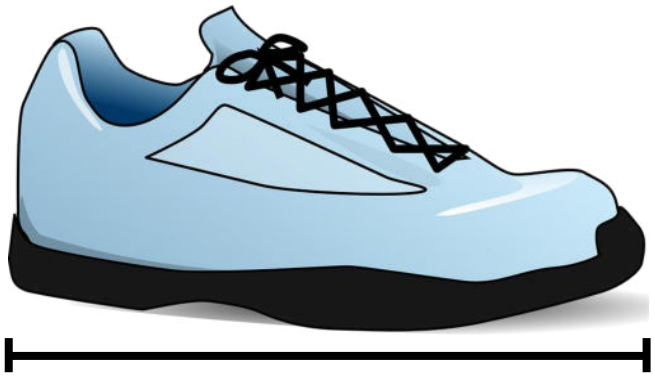

The shoe is _____ centimeter cubes long.

2.

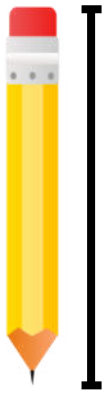

The pencil is _____ centimeter cubes long.

3. Use the pictures to answer the questions.

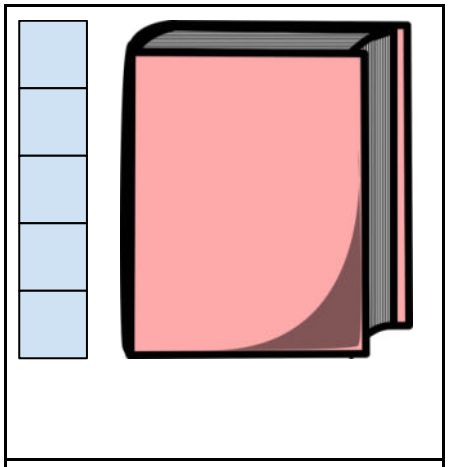

5 centimeter cubes

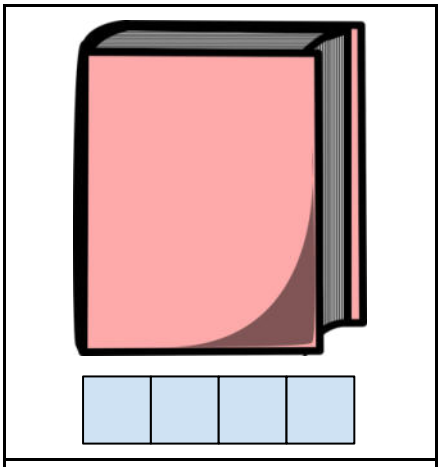

4 centimeter cubes

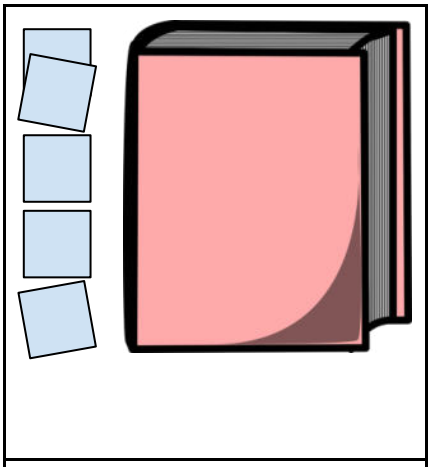

5 centimeter cubes

a. Circle the pictures that are measured correctly.

b. Explain how you would fix the picture that shows an incorrect measurement?

_____

_____

4.

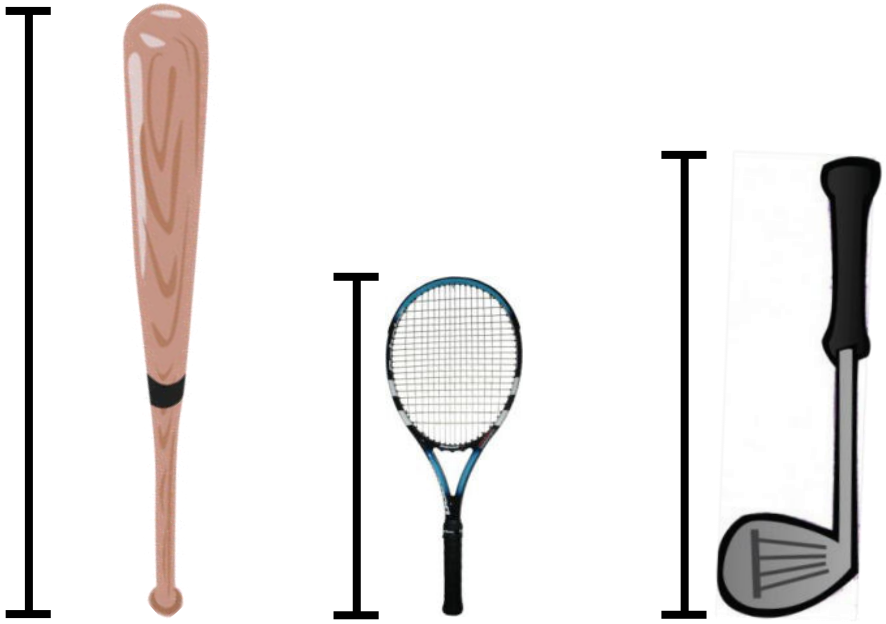

Use centimeter cubes to measure the pictures from top to bottom. Answer the questions about the pictures.

a. The bat is _____ centimeter cubes tall.

b. The tennis racket is _____ centimeter cubes tall.

c. The golf club is _____ centimeter cubes tall.

d. The **golf club** is **taller** than the _____ and it is **shorter** than the

_____.

e. Order the sports equipment from **longest** to **shortest** in the blanks below.

_____ _____ _____

Use centimeter cubes to model each length and answer the question. Write a statement for your answer.

5. Peter's toy T. rex is 11 centimeters tall, and his toy Velociraptor is 6 centimeters tall. How much taller is the T. rex than the Velociraptor?

6. Tania makes a cube tower that is 3 centimeters taller than Vince's tower. If Vince's tower is 9 centimeters tall, how tall is Tania's tower?

7. Malik and Jared each found a stick at the park. Malik found a stick that was 11 centimeters long. Jared found a stick that was 17 centimeters long. How much longer was Jared's stick?