Grade 1 Module 3 Topic B Quiz

For problems 1 and 2, measure the length of each object with your centimeter cubes. Then complete the statements.

1.

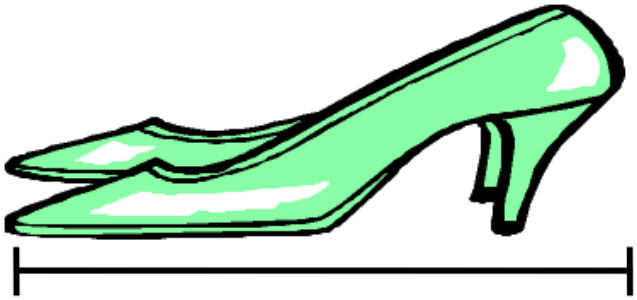

The shoes are _____ centimeter cubes long.

2.

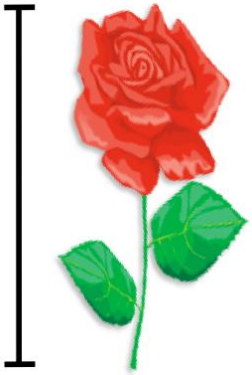

The rose is _____ centimeter cubes long.

3.

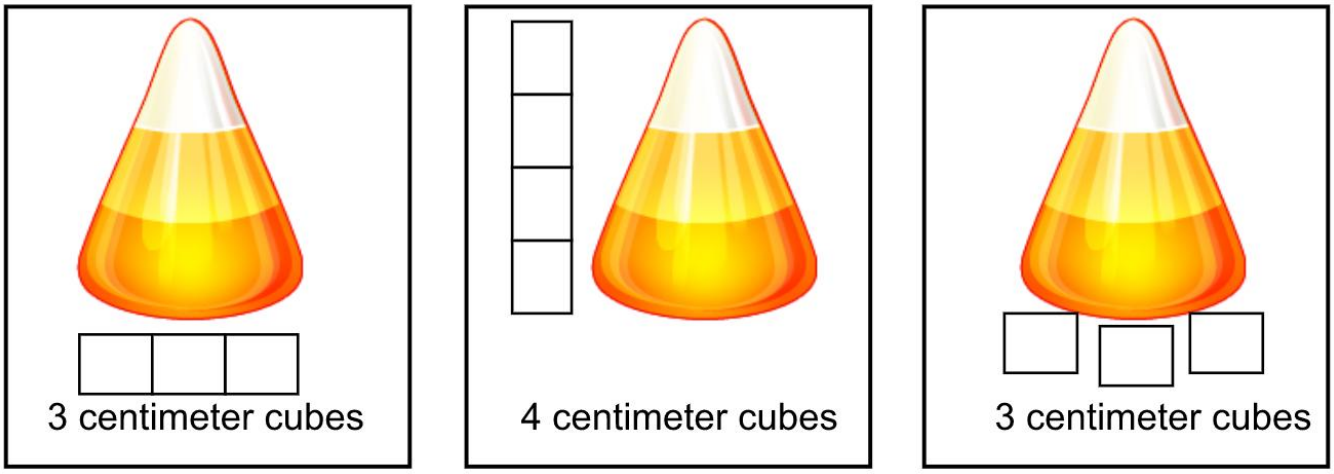

Use the pictures to answer the questions.

a. Circle the pictures that are measured correctly.

b. Explain how you would fix the picture that shows an incorrect measurement?

_____

_____

_____

4.

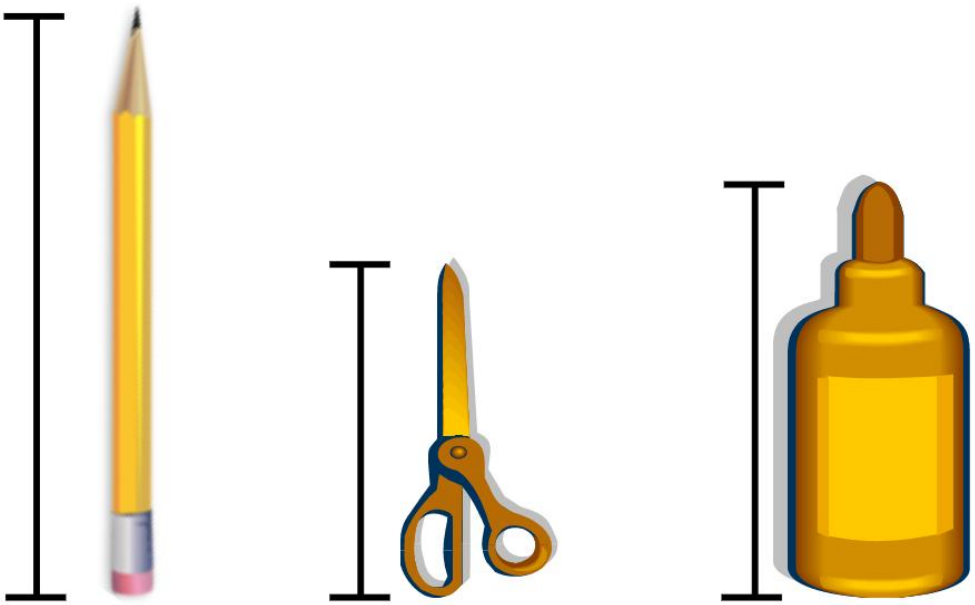

Use centimeter cubes to measure the pictures from top to bottom. Answer the questions about the pictures.

a. The pencil is _____ centimeter cubes tall.

b. The scissors are _____ centimeter cubes tall.

c. The glue is _____ centimeter cubes tall.

d. The **glue** is **taller** than the _____ and it is **shorter** than the _____.

5. Use centimeter cubes to measure the insects from left to right. Write the length of each insect in the blanks below.

A. 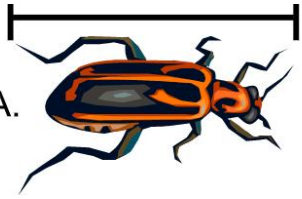

B. 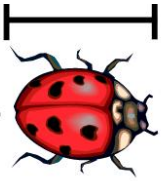

C. 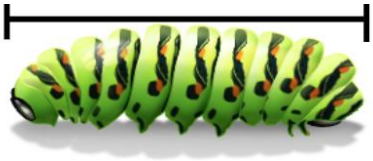

_____ centimeter cubes _____ centimeter cubes _____ centimeter cubes

Order the insects from **longest** to **shortest** in the blanks below.

_____ _____ _____

For problems 6 - 8, use your centimeter cubes to model each length and answer the question. Write a statement for your answer.

6. Paul's toy truck is 8 centimeters long and his toy car is 5 centimeters long. How much longer is the toy truck than the toy car?

7. Tony draws a line that is 4 centimeters taller than Mike's line. If Mike's line is 6 centimeters long, how long is Tony's line?

8. Sara's ribbon is 9 centimeters long. Abby's ribbon is 7 centimeters long. How much shorter is Abby's ribbon than Sara's ribbon?

For problems 9 and 10, use the pictures to answer the questions.

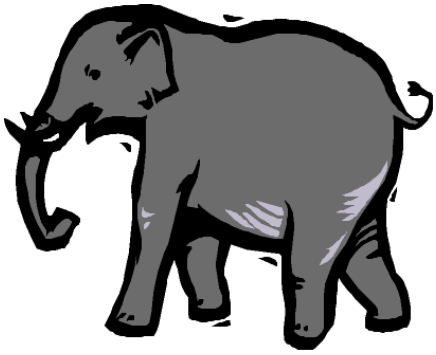

The elephant is 7 centimeters tall.

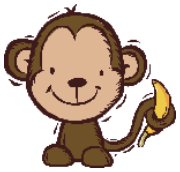

The monkey is 3 centimeters tall.

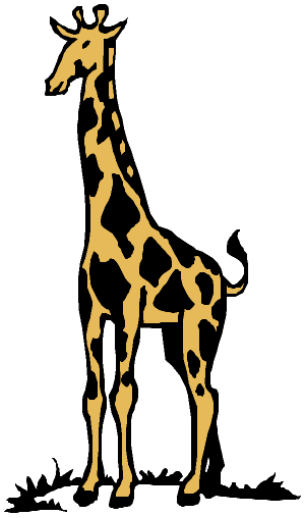

The giraffe is 11 centimeters tall.

9. Circle the choice that orders the animals from **shortest** to **tallest**.

A. monkey, giraffe, elephant

B. giraffe, elephant, monkey

C. monkey, elephant, giraffe

D. elephant, monkey, giraffe

10. The zoo got a tiger that is 3 centimeters taller than the monkey. How tall is the tiger?

A. 10 centimeters

B. 6 centimeters

C. 14 centimeters

D. 3 centimeters