EUREKA MATH PUSD

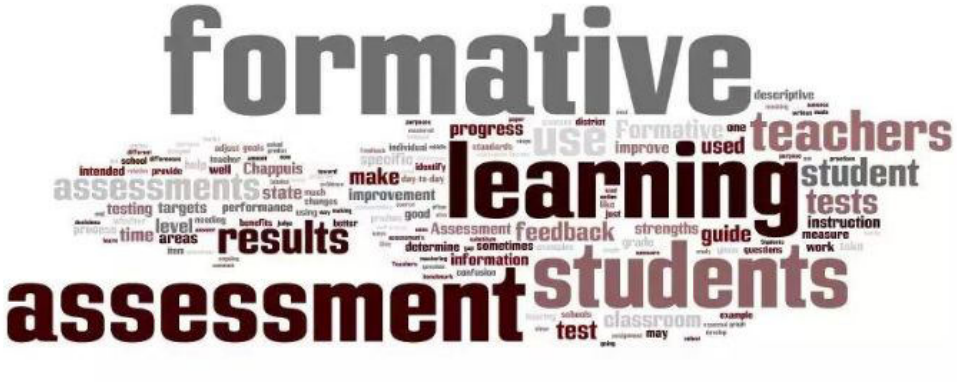

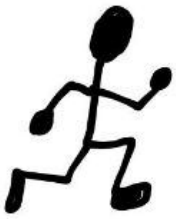

Sprints

GRADE K
MODULE 5

Version 3

Name _____ Date _____

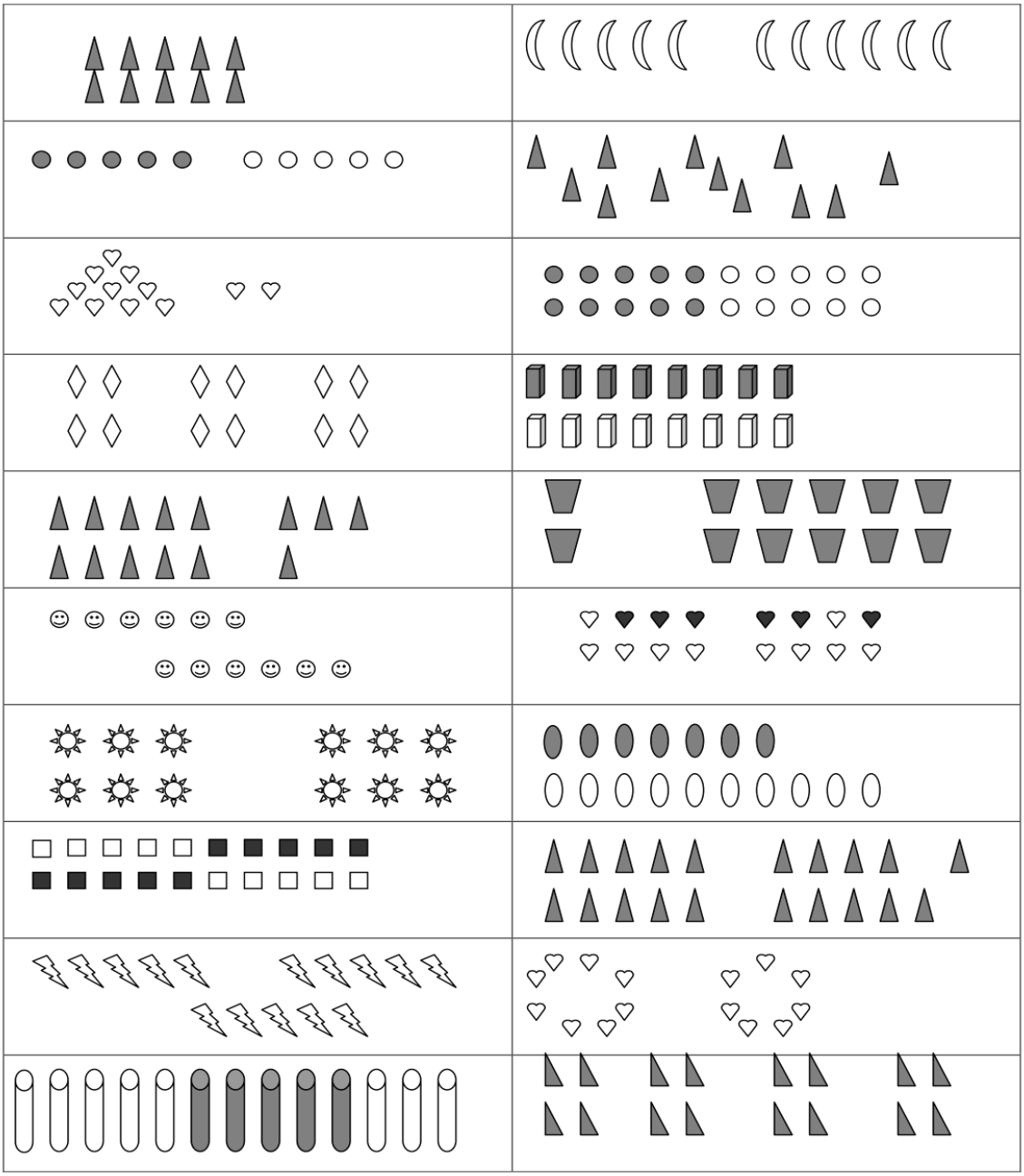

Circle 10.

_____

circle 10

©2015 Great Minds. eureka-math.org
GK-M5-SaFP-1.3.0-06.2015

Name _____ Date _____

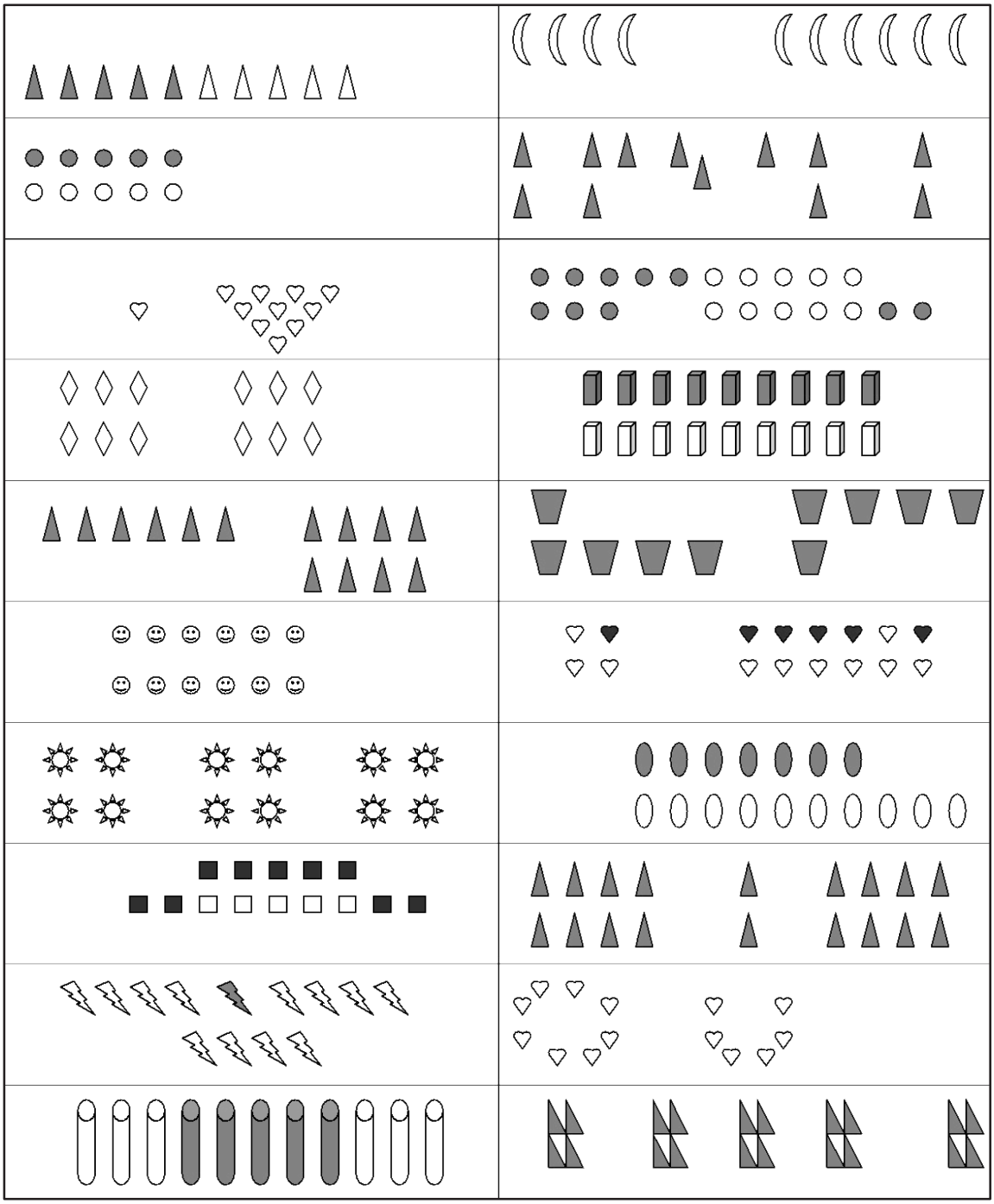

Circle sets of 10, and tell how many.

_____

circle 10 ones

©2015 Great Minds. eureka-math.org
GK-M5-SaFP-1.3.0-06.2015

Name _____ Date _____

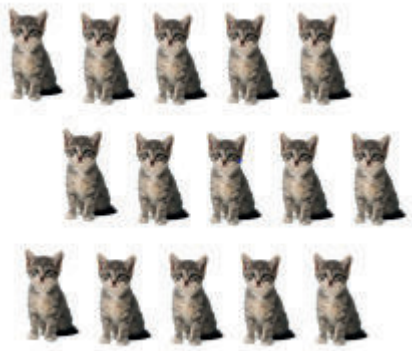

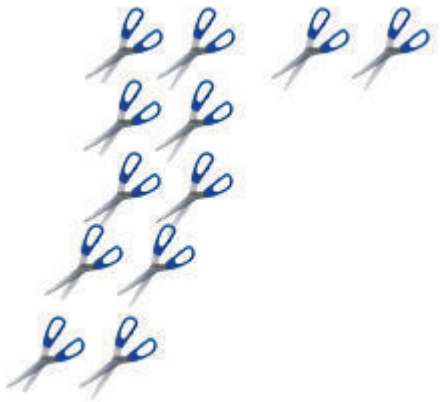

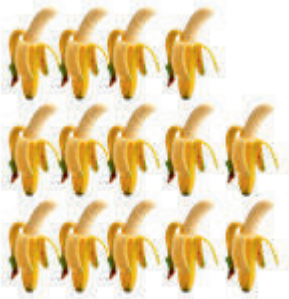

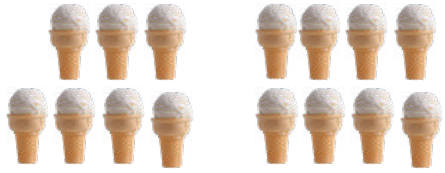

Count the objects in each group and write the number.

teen counting array

©2015 Great Minds. eureka-math.org
GK-M5-SaFP-1.3.0-06.2015

Name _____ Date _____

Whisper count and draw in more shapes to match the number.

14

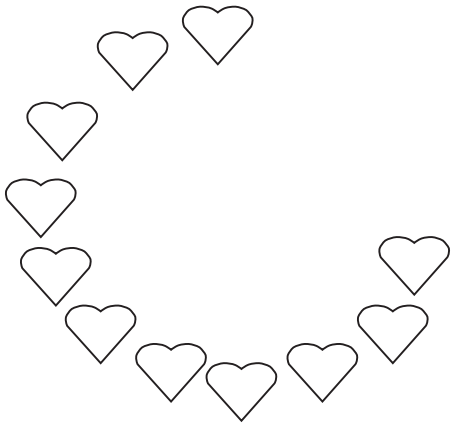

12

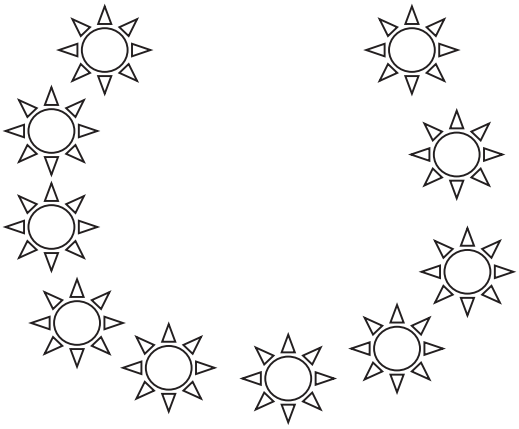

15

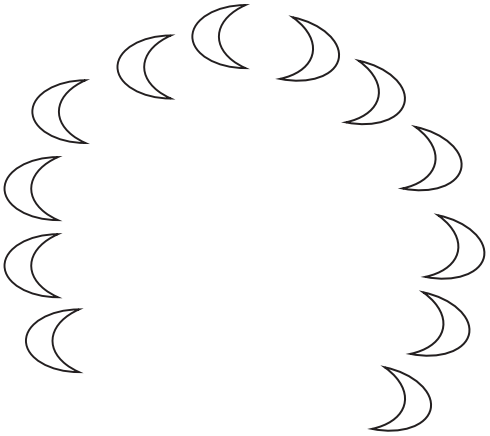

_____

teen circular-counting

17

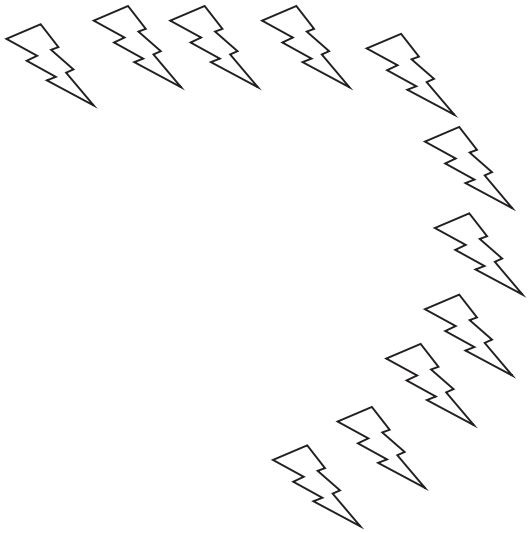

©2015 Great Minds. eureka-math.org
GK-M5-SaFP-1.3.0-06.2015

Whisper count and draw in more shapes to match the number.

16

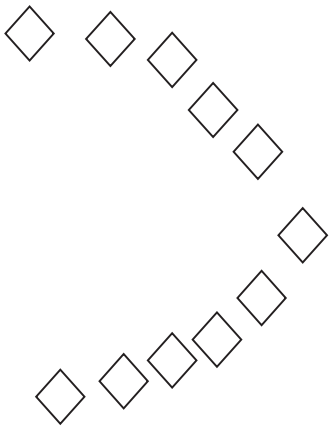

19

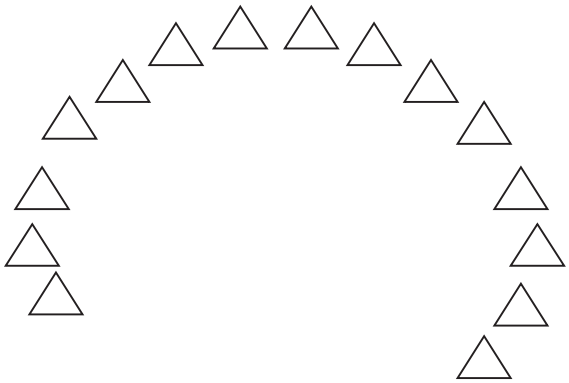

13

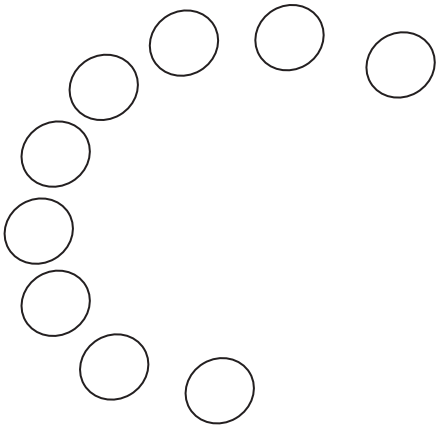

teen circular-counting

20

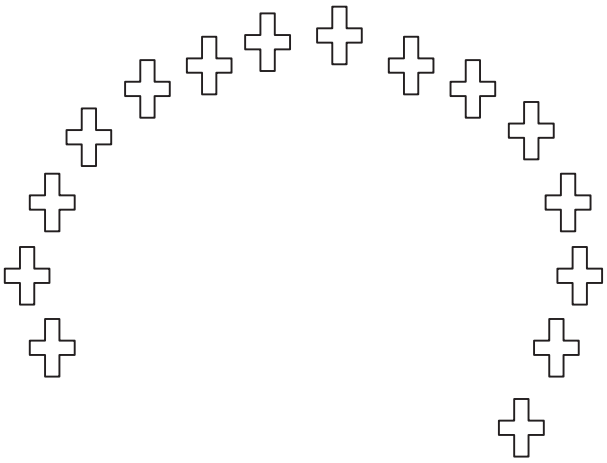

©2015 Great Minds. eureka-math.org
GK-M5-SaFP-1.3.0-06.2015

Name _____ Date _____

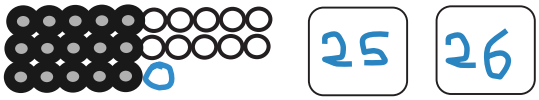

Write the number you see. Now, draw one more, then write the new number.

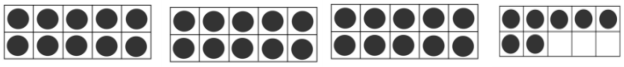

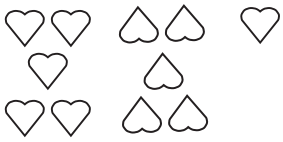

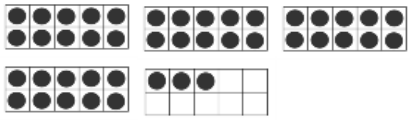

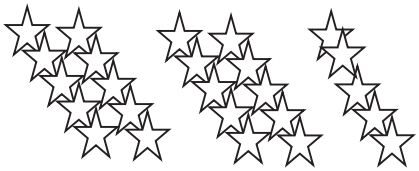

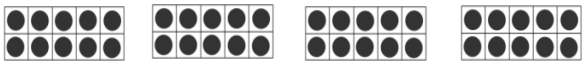

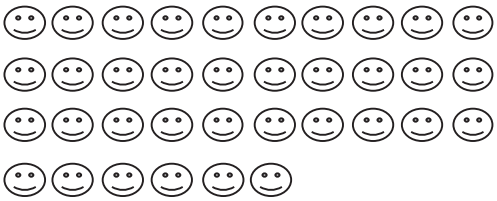

©2015 Great Minds. eureka-math.org
GK-M5-SaFP-1.3.0-06.2015

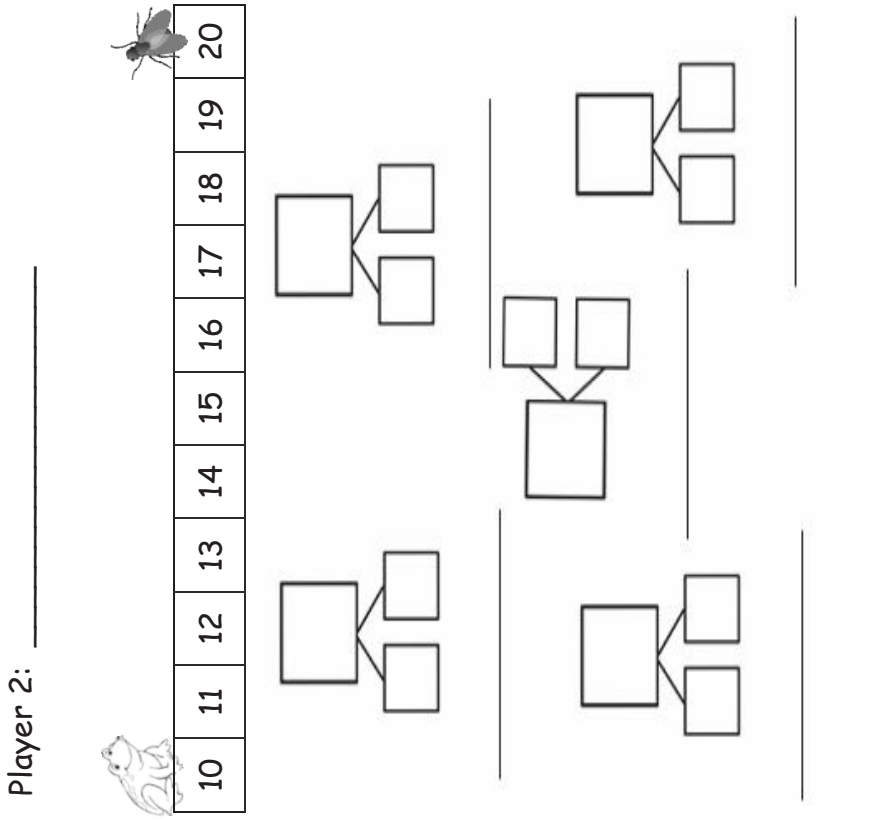

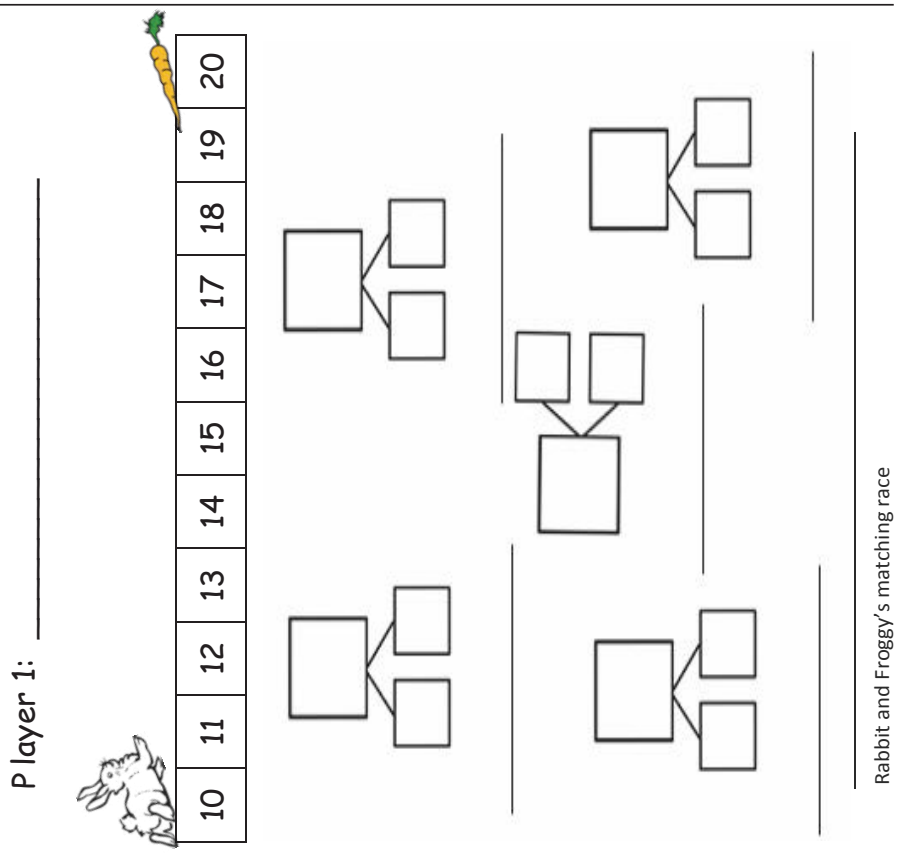

Rabbit and Froggy's matching race

©2015 Great Minds. eureka-math.org
GK-M5-SaFP-1.3.0-06.2015