EUREKA MATH

A STORY OF UNITS

Mathematics Curriculum

Grade K • MODULE 1

Numbers to 10

PROBLEM SETS

Info for parents: http://bit.ly/pusdmath

Video tutorials: http://embarc.online

Version 3

Table of Contents

GRADE K • MODULE 1

Numbers to 10

Module Overview i

Topic A: Attributes of Two Related Objects 1.A.1

Topic B: Classify to Make Categories and Count. 1.B.1

Topic C: Numbers to 5 in Different Configurations, Math Drawings, and Expressions 1.C.1

Topic D: The Concept of Zero and Working with Numbers 0–5 ..... 1.D.1

Topic E: Working with Numbers 6–8 in Different Configurations 1.E.1

Topic F: Working with Numbers 9–10 in Different Configurations 1.F.1

Topic G: *One More Than* with Numbers 0–10 ..... 1.G.1

Topic H: *One Less Than* with Numbers 0–10 ..... 1.H.1

Module Assessments 1.S.1

© 2014 Common Core, Inc. All rights reserved. **commoncore.org**

Name _____ Date _____

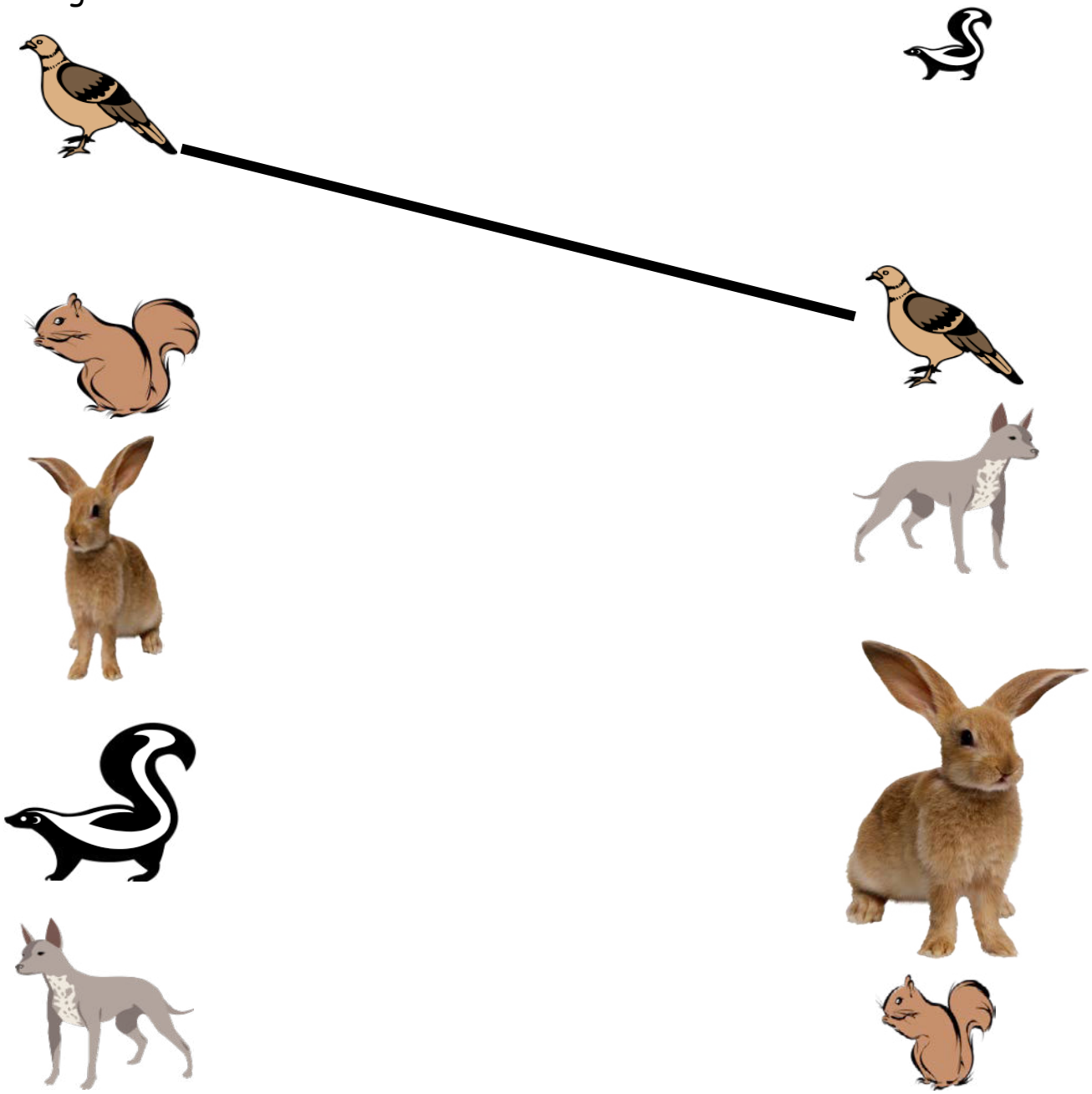

Find animals that are exactly the same. Then, find animals that look like each other but are not exactly the same. Use a ruler to draw a line connecting the animals.

This work is derived from Eureka Math ™ and licensed by Great Minds. ©2015 Great Minds. eureka-math.org
GK-M1-SE-1.3.0-05.2015

Name _____ Date _____

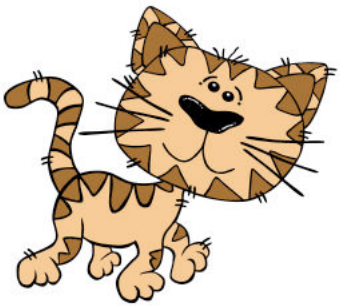

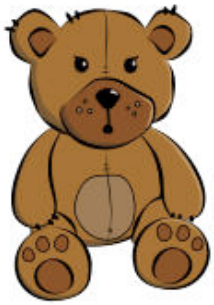

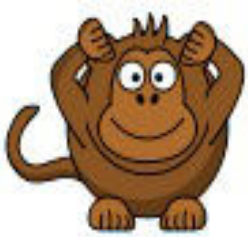

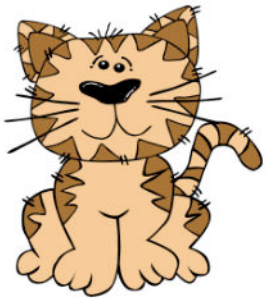

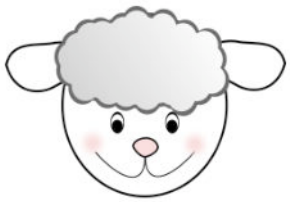

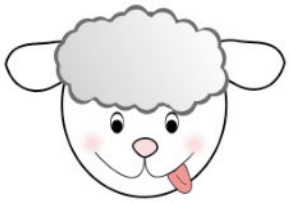

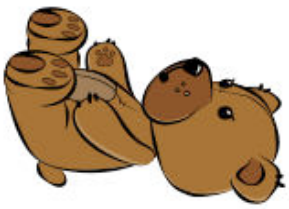

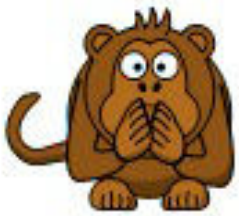

Use your ruler to draw a line between two objects that match.
Use your words. "These are the same, but this one is _____, and this one is _____."

This work is derived from Eureka Math ™ and licensed by Great Minds. ©2015 Great Minds. eureka-math.org
GK-M1-SE-1.3.0-05.2015

Name _____ Date _____

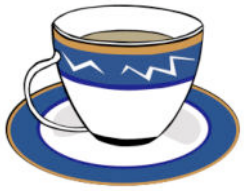

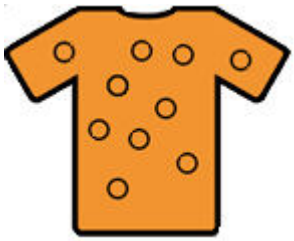

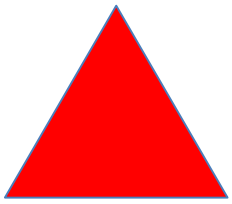

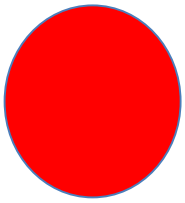

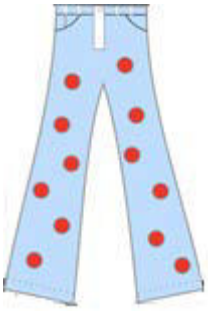

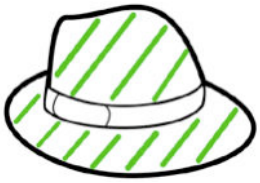

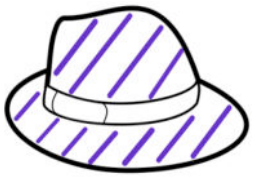

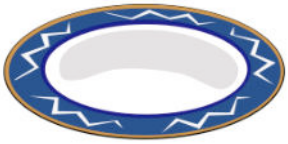

Draw a line between the objects that have the same pattern. Talk with a neighbor about the objects that match.

This work is derived from Eureka Math ™ and licensed by Great Minds. ©2015 Great Minds. eureka-math.org
GK-M1-SE-1.3.0-05.2015

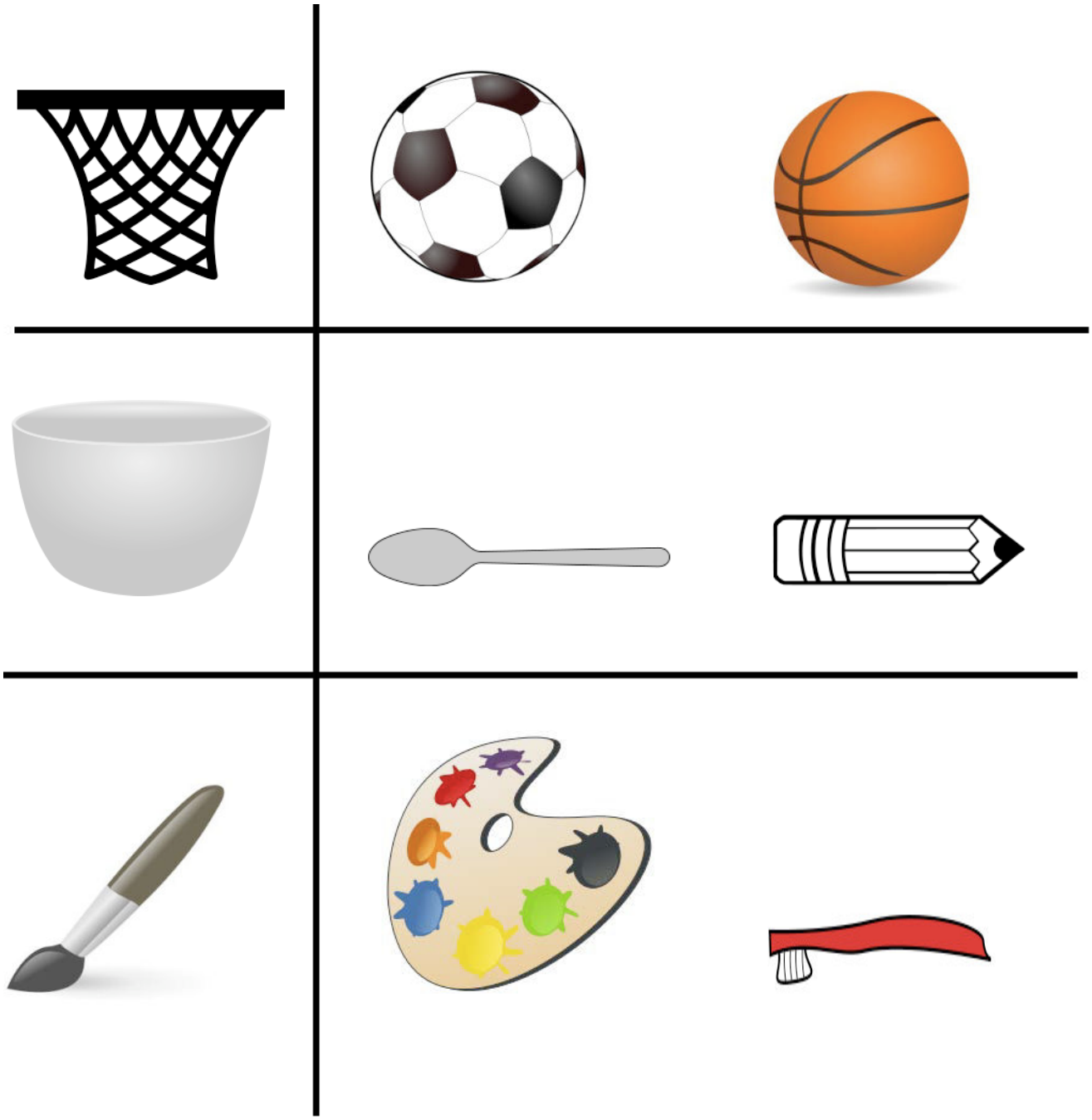

Circle the object that would be used together with the object on the left.

This work is derived from Eureka Math ™ and licensed by Great Minds. ©2015 Great Minds. eureka-math.org
GK-M1-SE-1.3.0-05.2015

Name _____ Date _____

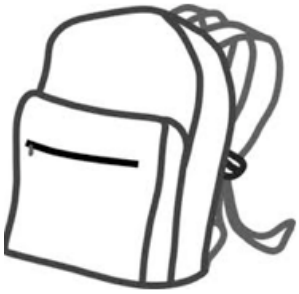

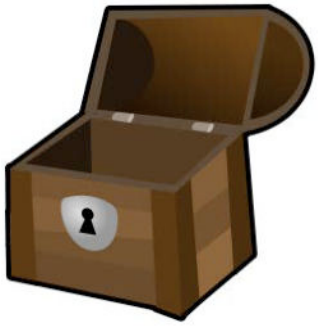

Use the cutouts. Glue the pictures to show where to keep each thing.

This work is derived from Eureka Math ™ and licensed by Great Minds. ©2015 Great Minds. eureka-math.org
GK-M1-SE-1.3.0-05.2015

EUREKA MATH

Name _____ Date _____

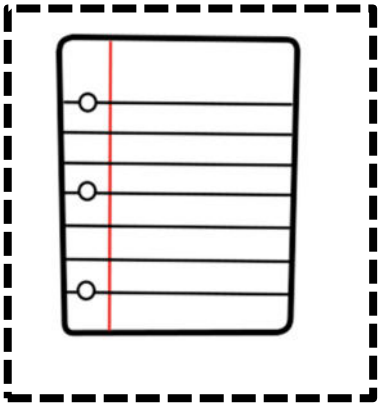

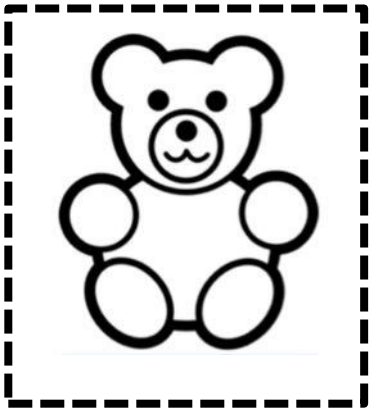

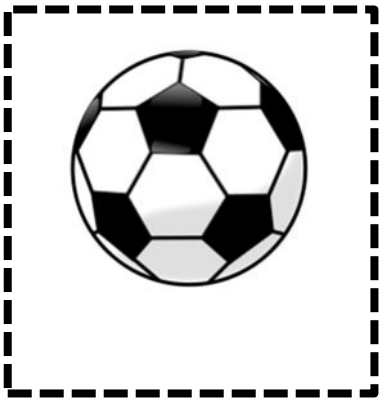

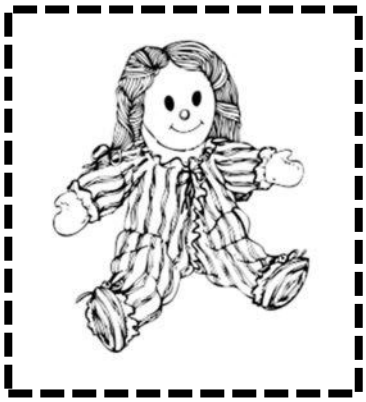

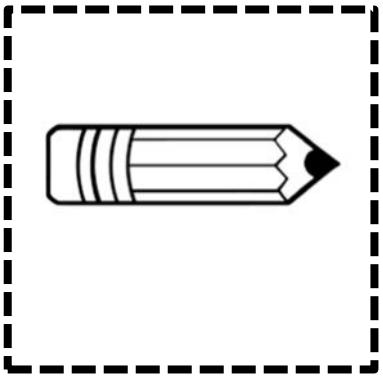

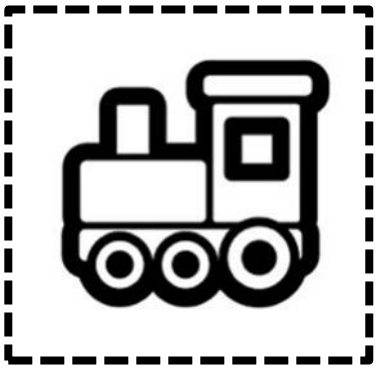

Cutouts for the Problem Set

This work is derived from Eureka Math ™ and licensed by Great Minds. ©2015 Great Minds. eureka-math.org
GK-M1-SE-1.3.0-05.2015

EUREKA MATH

Name _____ Date _____

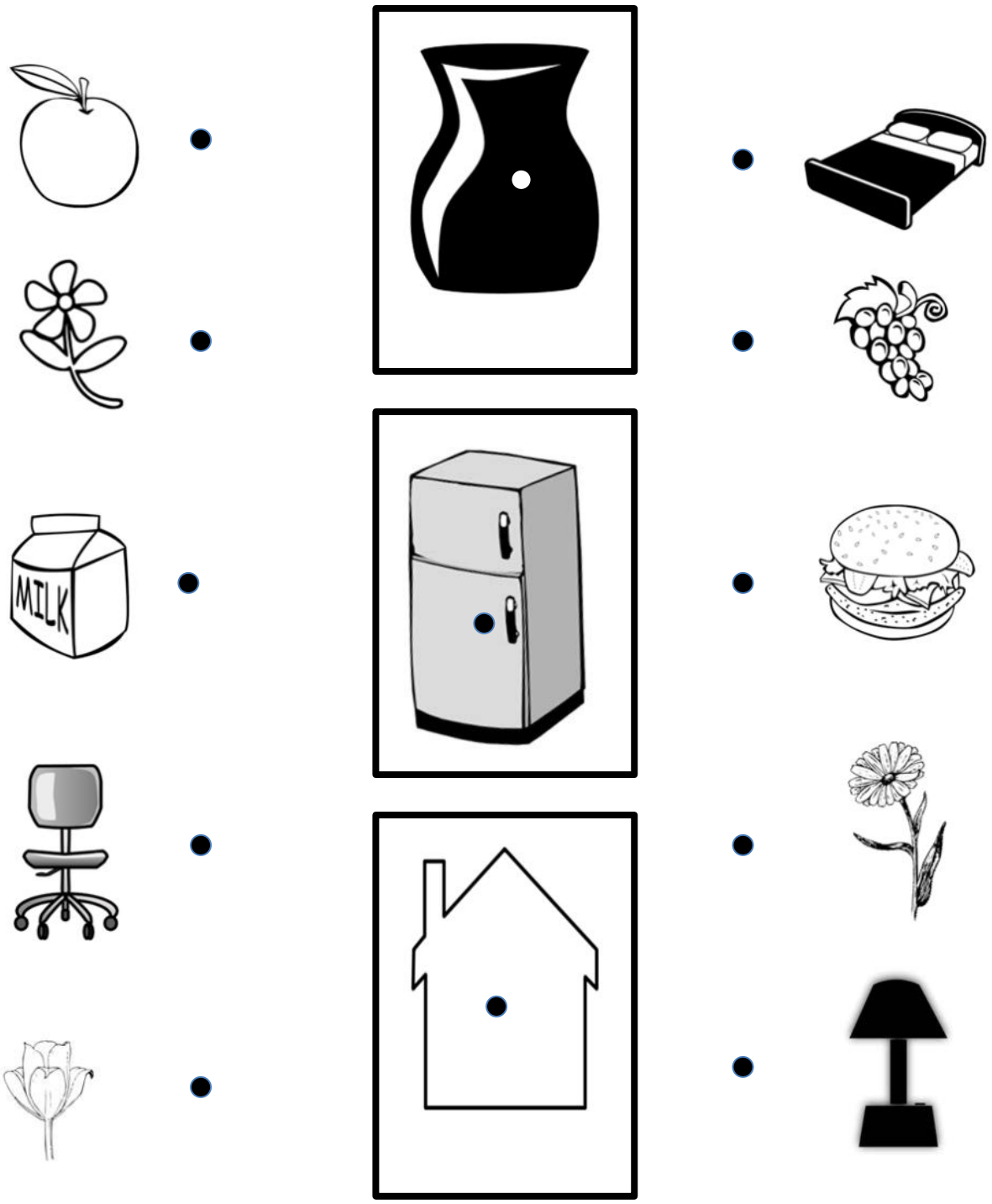

Draw a line with your ruler to show where each thing belongs.

This work is derived from Eureka Math ™ and licensed by Great Minds. ©2015 Great Minds. eureka-math.org
GK-M1-SE-1.3.0-05.2015

Name _____ Date _____

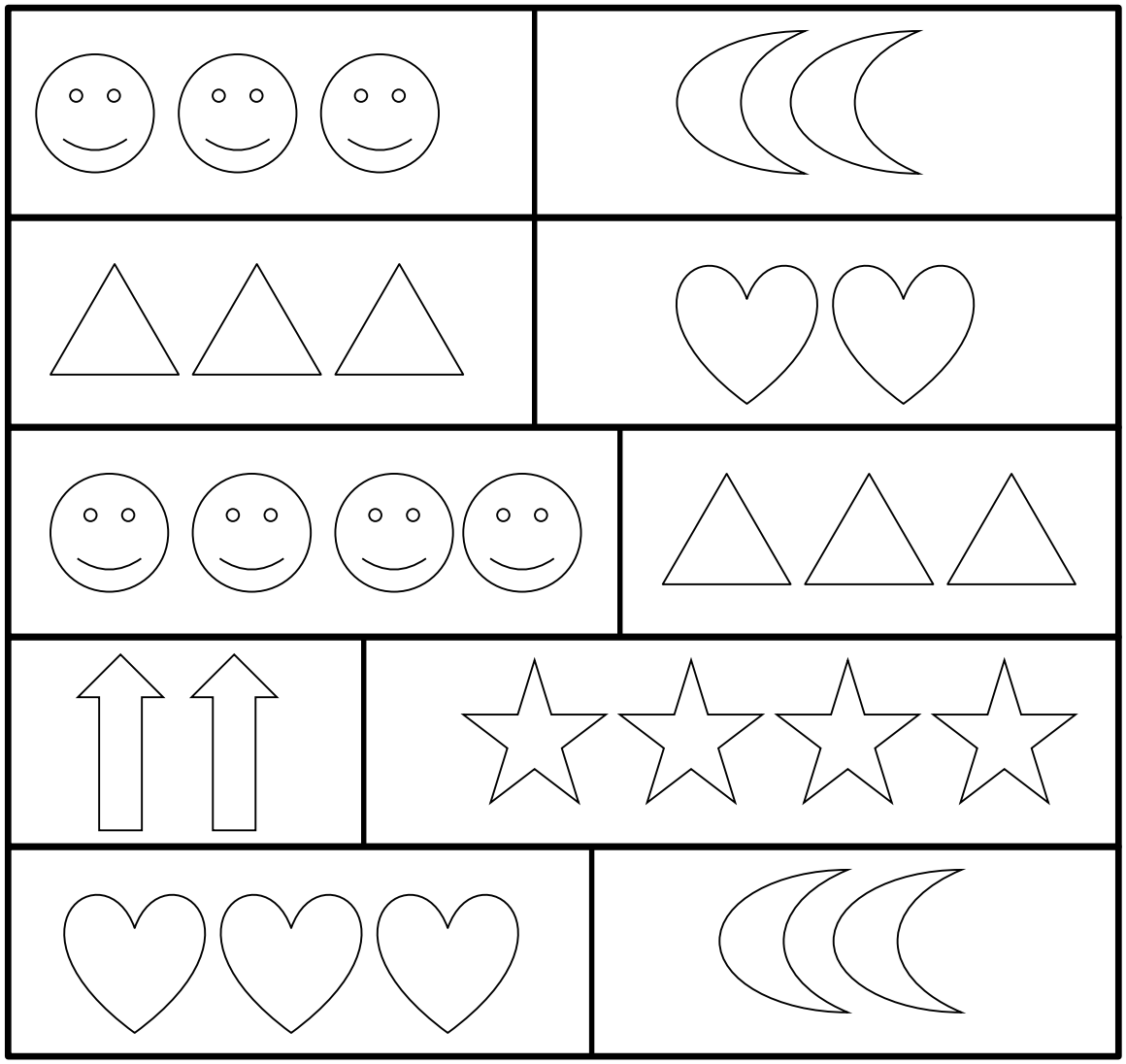

Look at the shelf. Color the things in groups of 2 red. Color the things in groups of 3 blue. Color the things in groups of 4 orange.

2	3	4
Red	Blue	Orange

This work is derived from Eureka Math ™ and licensed by Great Minds. ©2015 Great Minds. eureka-math.org
GK-M1-SE-1.3.0-05.2015

Name _____ Date _____

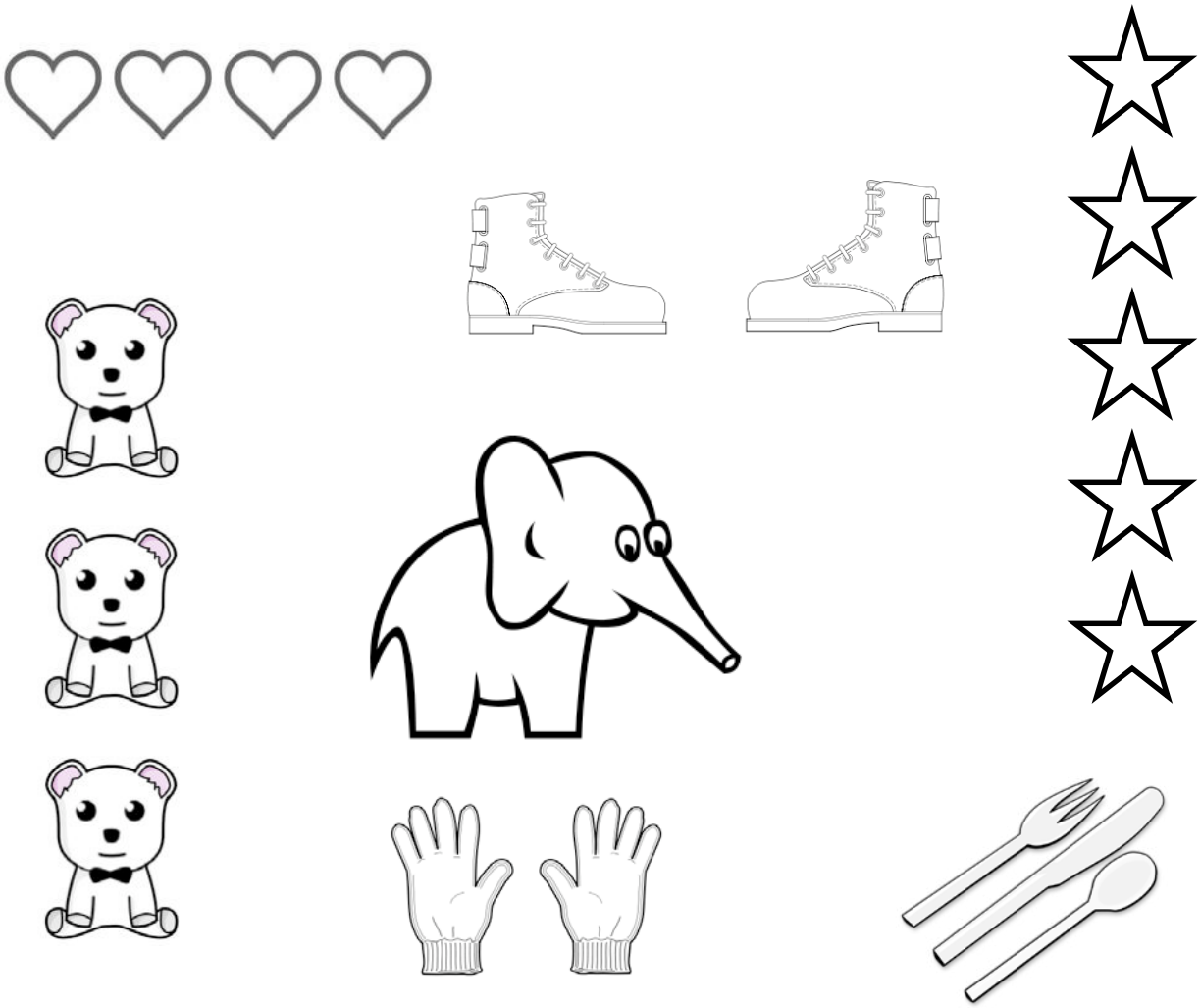

Color each numeral card as directed. Count the objects in each group. Then, color the group of objects the same color as the numeral card that it matches.

1	2	3	4	5
Black	Blue	Brown	Red	Yellow

This work is derived from Eureka Math ™ and licensed by Great Minds. ©2015 Great Minds. eureka-math.org
GK-M1-SE-1.3.0-05.2015

Name _____ Date _____

Count the objects. Circle the correct number.

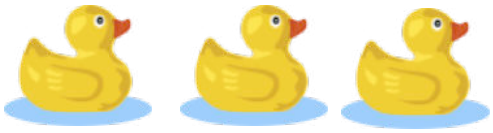

1 2 3

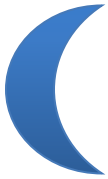

1 2 3

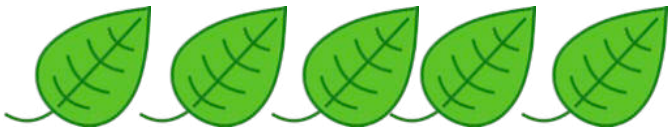

3 4 5

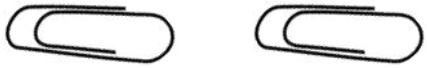

2 3 4

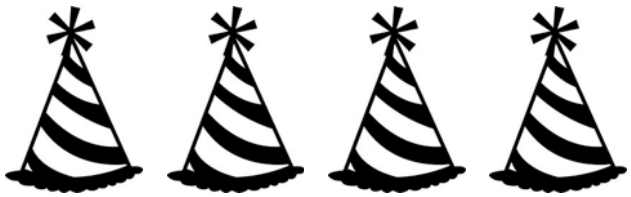

4 3 2

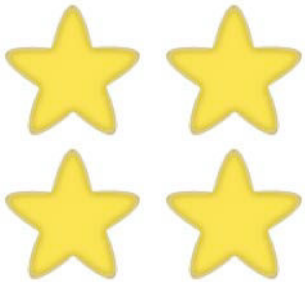

5 4 1

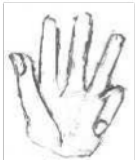

4 3 2

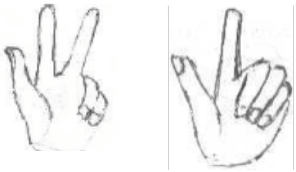

5 4 1

This work is derived from Eureka Math ™ and licensed by Great Minds. ©2015 Great Minds. eureka-math.org
GK-M1-SE-1.3.0-05.2015

Name _____ Date _____

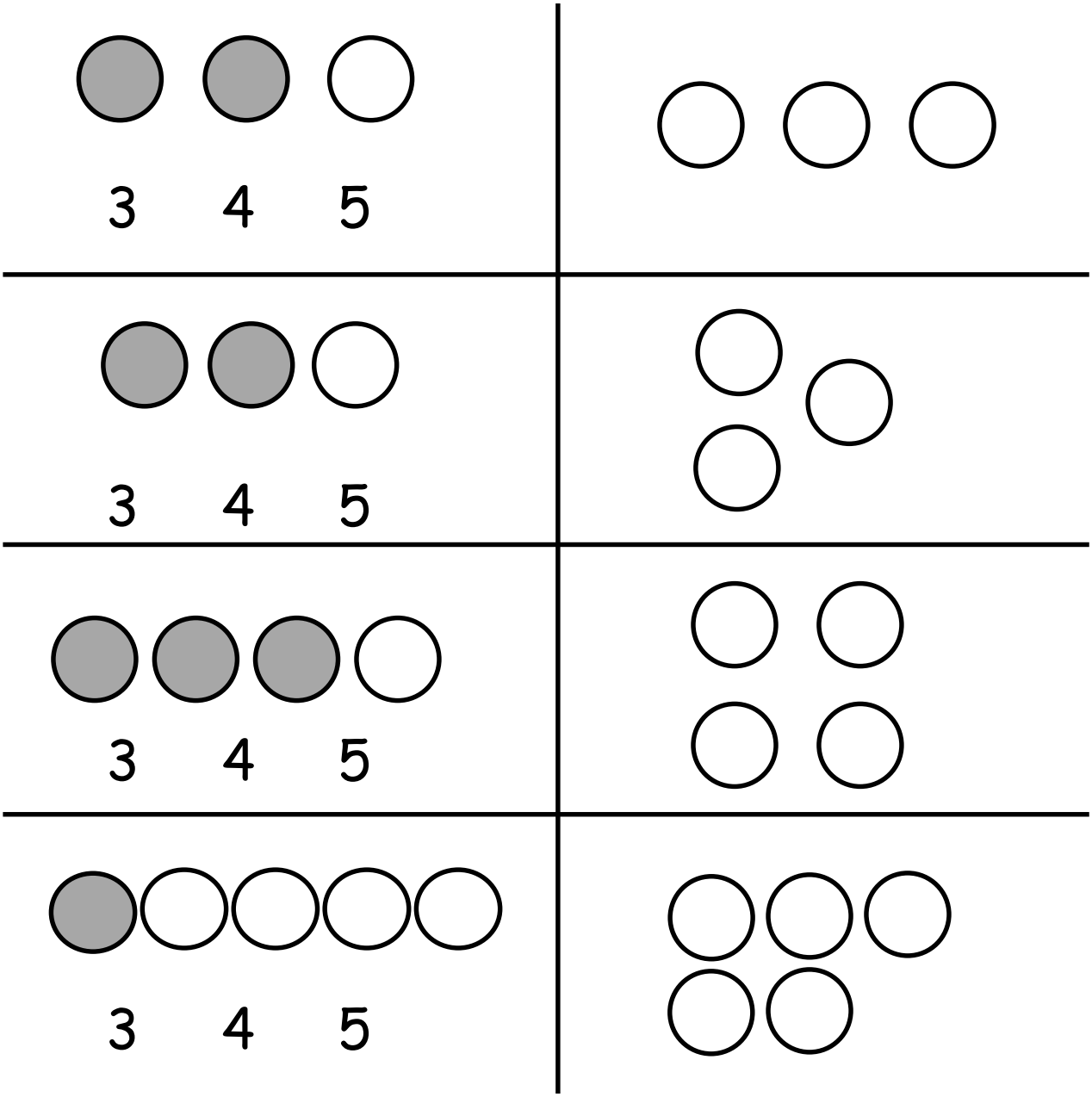

Count the dots, and circle the correct number. Color the same number of dots on the right as the gray ones on the left to show the hidden partners.

This work is derived from Eureka Math ™ and licensed by Great Minds. ©2015 Great Minds. eureka-math.org
GK-M1-SE-1.3.0-05.2015

Name _____ Date _____

Count the objects. Circle the total number of objects.
Color 1, 2, or 3 to see the hidden partners.

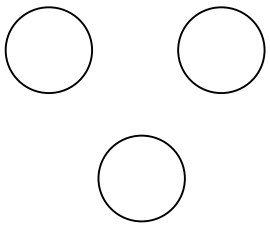

Color 1 circle.

1 2 3

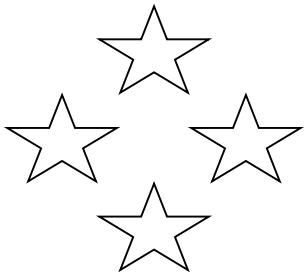

Color 3 stars.

2 3 4

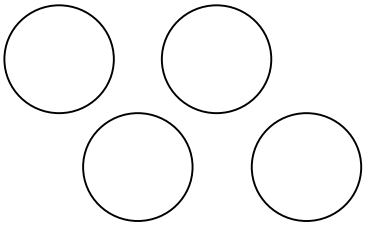

Color 2 circles.

3 4 5

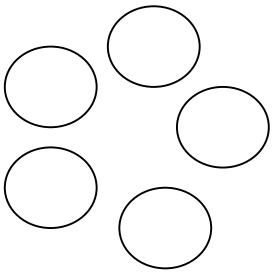

Color 3 circles.

5 4 3

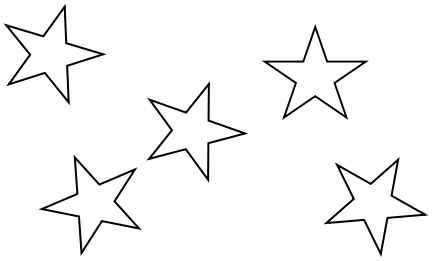

Color 4 stars.

4 5 3

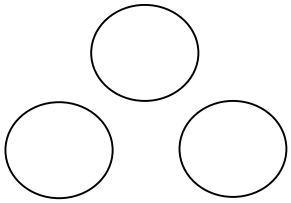

Draw 2 circles and color them. Count all the objects, and circle the number.

5 2 3

This work is derived from Eureka Math ™ and licensed by Great Minds. ©2015 Great Minds. eureka-math.org
GK-M1-SE-1.3.0-05.2015

Name _____ Date _____

These squares represent cubes. Count the squares. Draw a line to break the stick between the gray squares and the white squares. Draw the squares above the numbers.

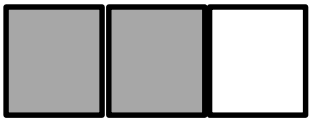

2 + 1

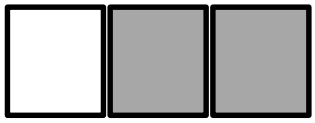

1 + 2

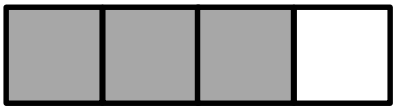

3 + 1

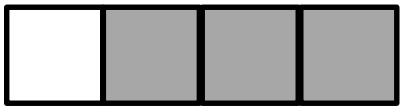

1 + 3

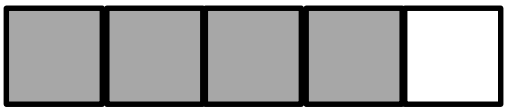

4 + 1

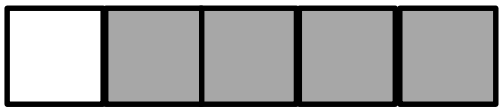

1 + 4

This work is derived from Eureka Math ™ and licensed by Great Minds. ©2015 Great Minds. eureka-math.org
GK-M1-SE-1.3.0-05.2015

Name _____ Date _____

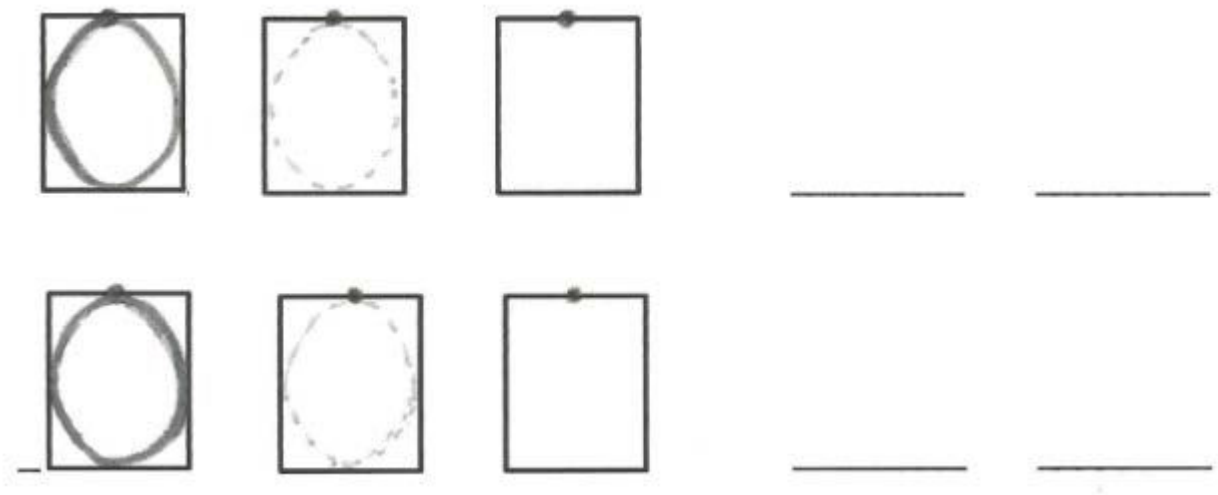

Insert the template into your personal white board. Practice with your dry erase marker. When you are ready, write in pencil on the paper.

numeral formation practice sheet 0

This work is derived from Eureka Math ™ and licensed by Great Minds. ©2015 Great Minds. eureka-math.org
GK-M1-SE-1.3.0-05.2015

Name _____ Date _____

Circle the number that tells how many.

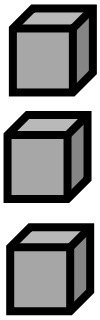	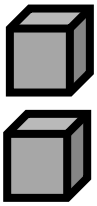	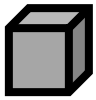	
0 1 2 3	0 1 2 3	0 1 2 3	0 1 2 3

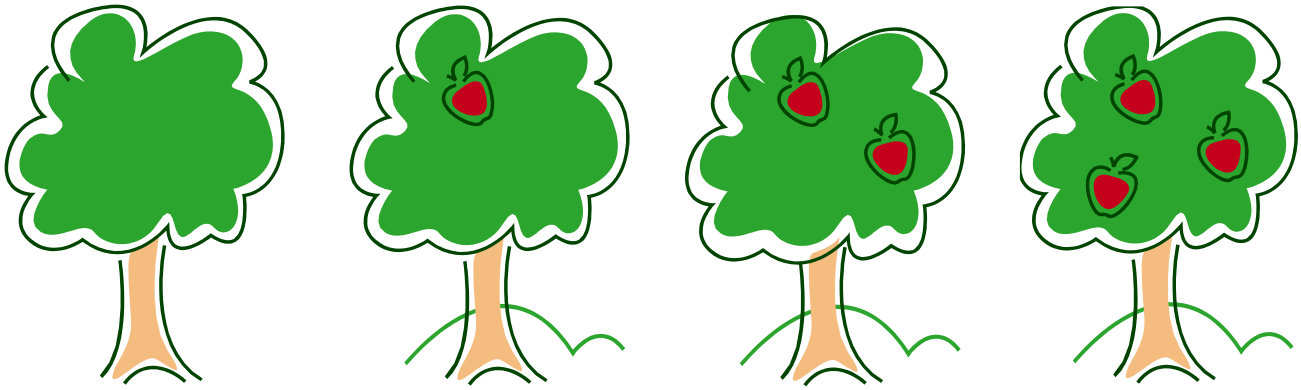

Count the apples in each tree. Circle the number.

0 1 2 3	0 1 2 3	0 1 2 3	0 1 2 3

How many elephants are in the room? _____

This work is derived from Eureka Math ™ and licensed by Great Minds. ©2015 Great Minds. eureka-math.org
GK-M1-SE-1.3.0-05.2015

Name _____ Date _____

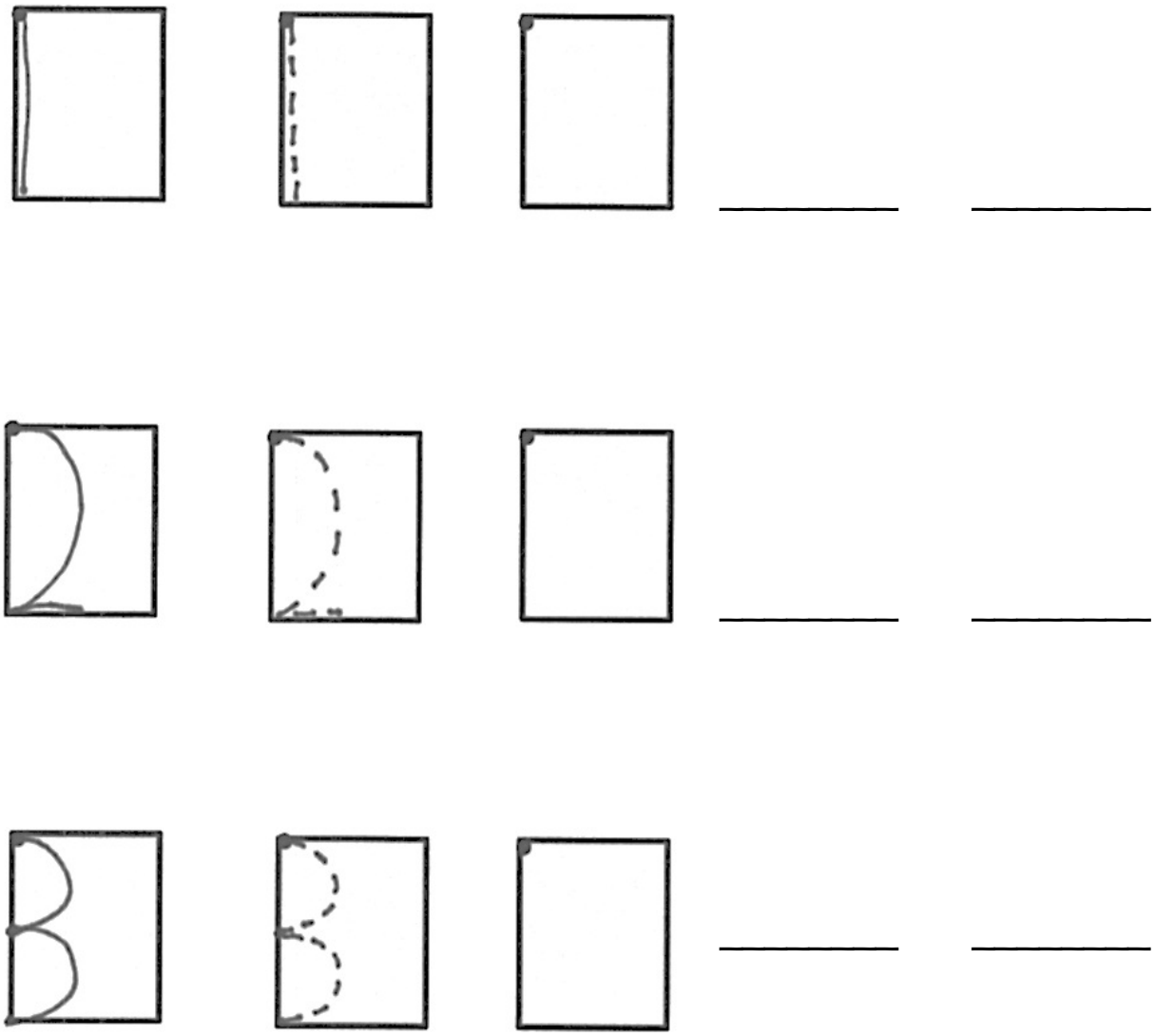

Insert this page into your personal white boards. Practice with your dry erase marker. When you are ready, write your numbers in pencil on the paper.

_____

numeral formation practice sheet 1–3

This work is derived from Eureka Math ™ and licensed by Great Minds. ©2015 Great Minds. eureka-math.org
GK-M1-SE-1.3.0-05.2015

Name _____ Date _____

Write the missing numbers.

1 2 ___	3 2 ___
1 ___ 3	3 ___ 1
0 1 ___	___ 2 1
0 ___ 2	2 1 ___
___ 1 2	2 ___ 0

This work is derived from Eureka Math ™ and licensed by Great Minds. ©2015 Great Minds. eureka-math.org
GK-M1-SE-1.3.0-05.2015

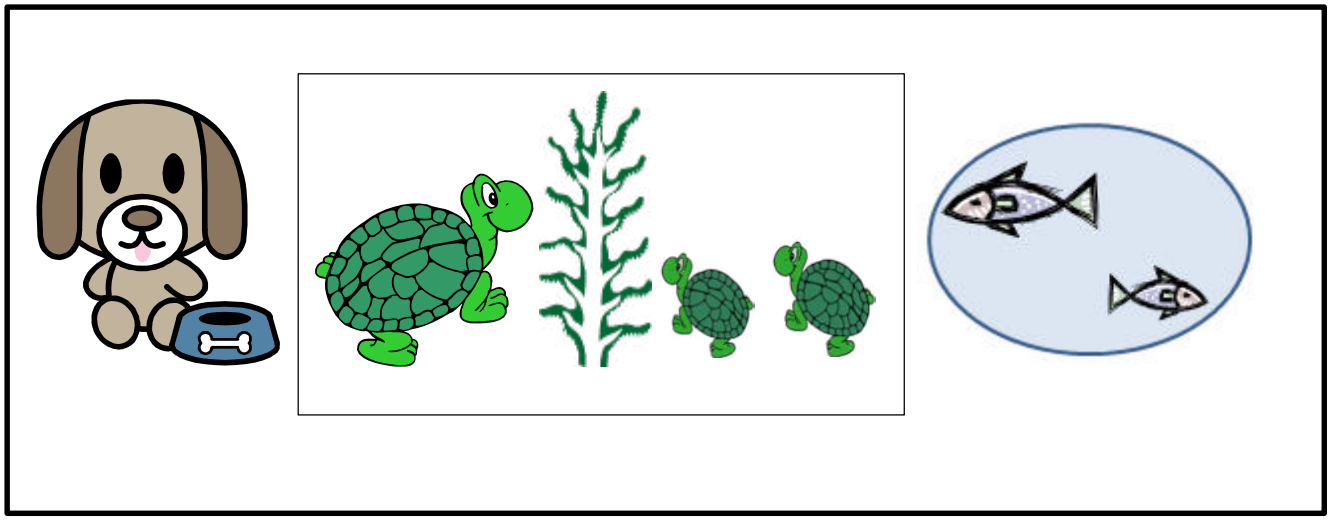

Count and write how many.

_____ 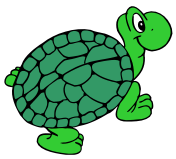

_____ 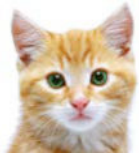

_____ 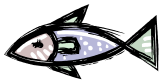

_____ 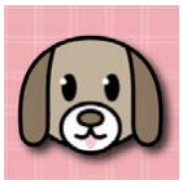

This work is derived from Eureka Math ™ and licensed by Great Minds. ©2015 Great Minds. eureka-math.org
GK-M1-SE-1.3.0-05.2015

Name _____ Date _____

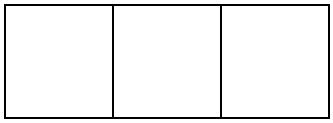

Color the picture to match the number sentence.

3 = 1 + 2

Write the number sentence:

_____

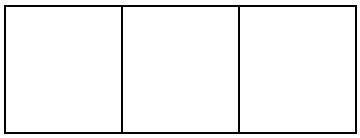

3 = 2 + 1

Write the number sentence:

_____

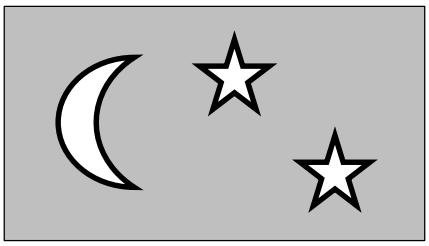

3 = 1 + 2

Write the number sentence:

_____

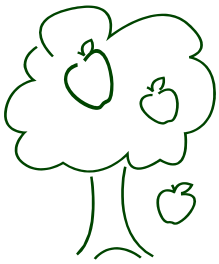

3 = 2 + 1

Write the number sentence:

_____

Look at the pictures above, and write how many.

_____ 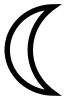 _____ 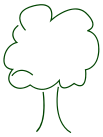 _____ 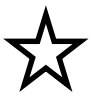 _____ 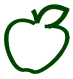

This work is derived from Eureka Math ™ and licensed by Great Minds. ©2015 Great Minds. eureka-math.org
GK-M1-SE-1.3.0-05.2015

Name _____ Date _____

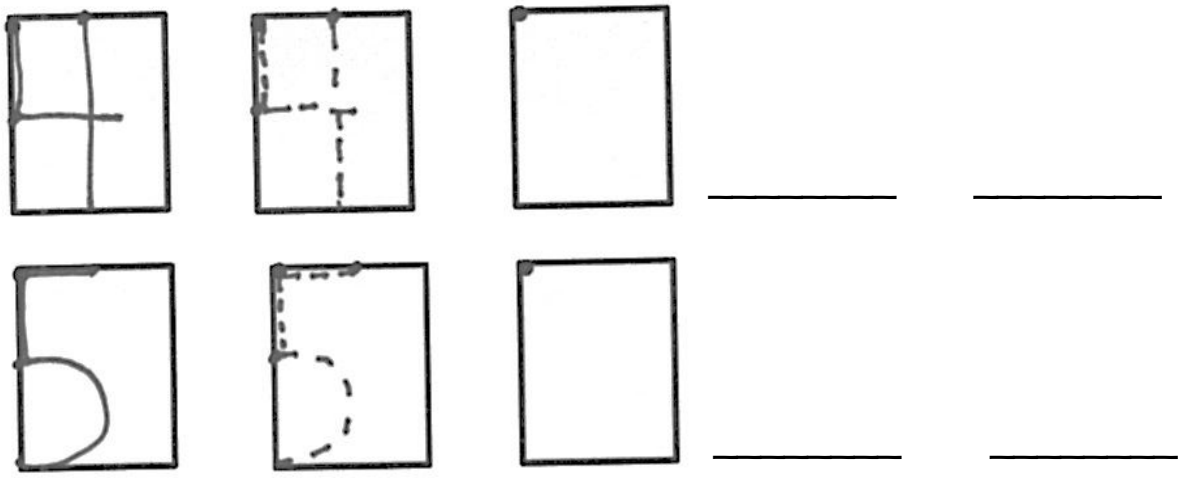

Insert the template into your personal white board. Practice with your dry erase marker. When you are ready, write in pencil on the paper.

Write the missing numbers:

_____, 2, 3, _____, _____

_____, 4, 3, _____, _____

1, 2, _____, _____, _____

numeral formation practice sheet 4–5

This work is derived from Eureka Math ™ and licensed by Great Minds. ©2015 Great Minds. eureka-math.org
GK-M1-SE-1.3.0-05.2015

Name _____ Date _____

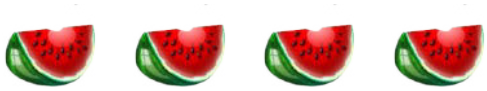

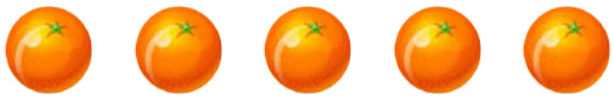

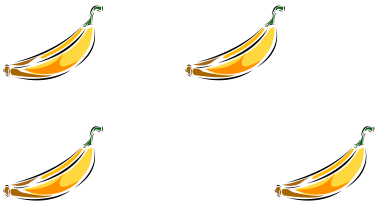

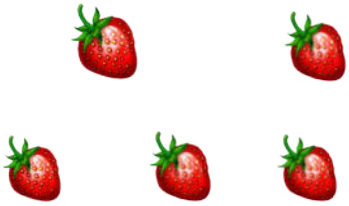

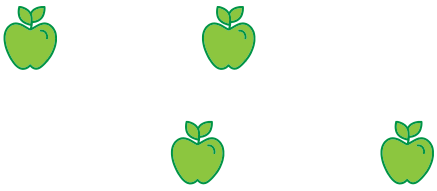

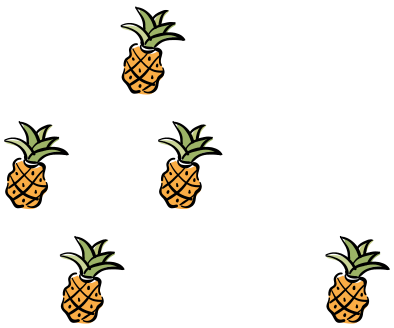

Count and write how many. Circle a group of four of each fruit.

This work is derived from Eureka Math ™ and licensed by Great Minds. ©2015 Great Minds. eureka-math.org
GK-M1-SE-1.3.0-05.2015

Name _____ Date _____

In each picture, color some squares red and some blue. Do it a different way each time.

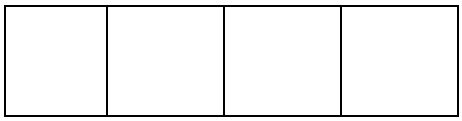 How many squares? _____	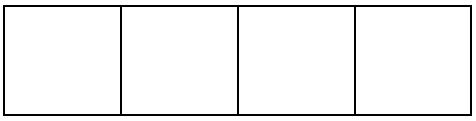 How many squares? _____
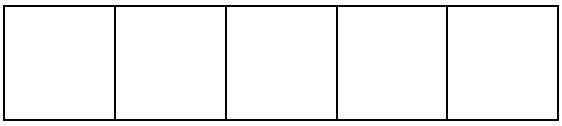 How many squares? _____	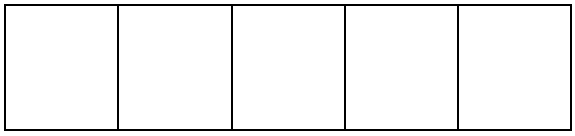 How many squares? _____

Draw more circles to make 4.

OOO	OO	O

Draw more X's to make 5.

XXXX	XXX	XX	X

This work is derived from Eureka Math ™ and licensed by Great Minds. ©2015 Great Minds. eureka-math.org
GK-M1-SE-1.3.0-05.2015

Name _____ Date _____

Draw 1 more. Then, count the objects and write the number in the box.
Use the code to color when you are finished.

3 blue	4 red	5 yellow	6 green

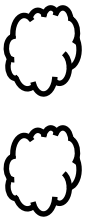

Draw 1 more cloud.

How many? ☐

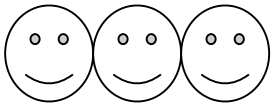

Draw 1 more face.

How many? ☐

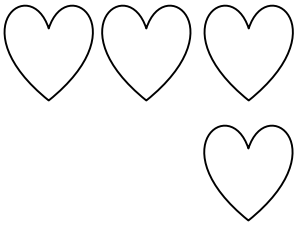

Draw 1 more heart.

How many? ☐

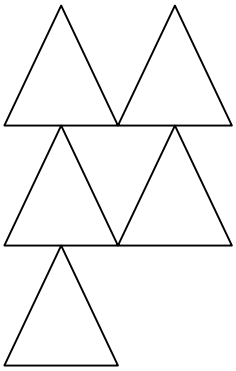

Draw 1 more.
Then, circle the number.

4 5 6

Draw 6 fingers.

Draw 6 beads.

This work is derived from Eureka Math ™ and licensed by Great Minds. ©2015 Great Minds. eureka-math.org
GK-M1-SE-1.3.0-05.2015

Name _____ Date _____

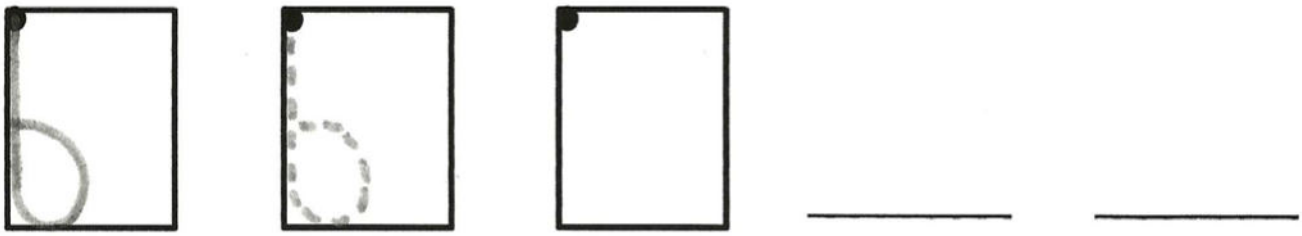

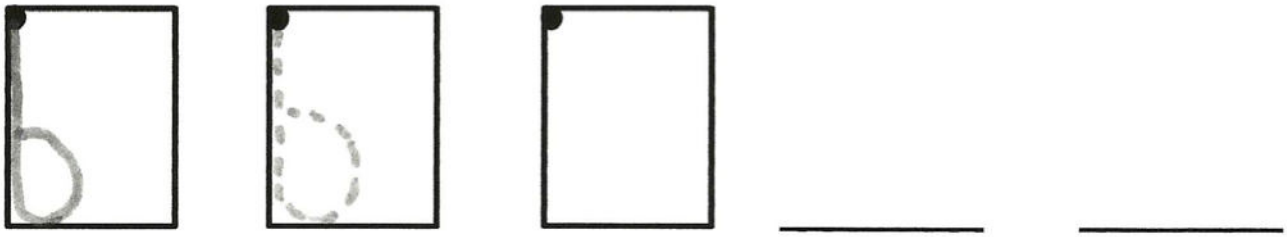

Insert this page into your personal whiteboards. Practice. When you are ready, write your numbers in pencil on the paper.

numeral formation practice sheet 6

This work is derived from Eureka Math ™ and licensed by Great Minds. ©2015 Great Minds. eureka-math.org
GK-M1-SE-1.3.0-05.2015

Name _____ Date _____

Color 6 beans.

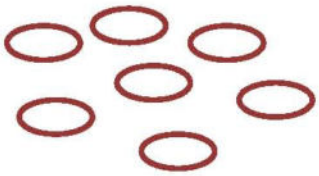

Color 6 beans.

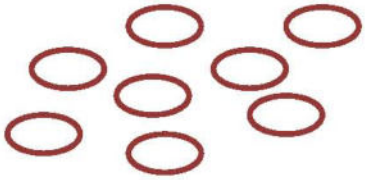

Color 6 beans.

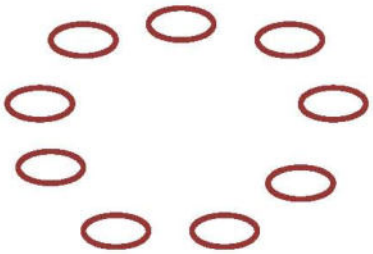

Color 6 beans.

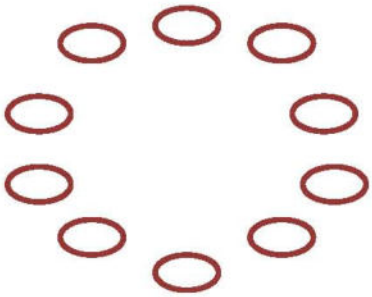

Count the dots in each box. Write the number in the box.

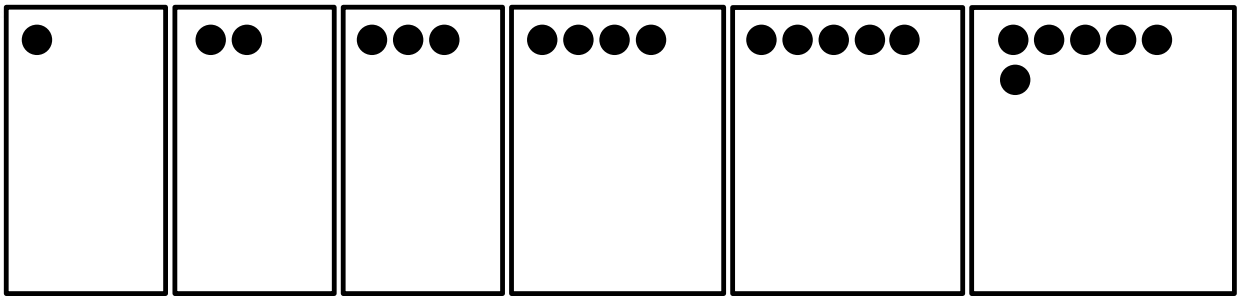

This work is derived from Eureka Math ™ and licensed by Great Minds. ©2015 Great Minds. eureka-math.org
GK-M1-SE-1.3.0-05.2015

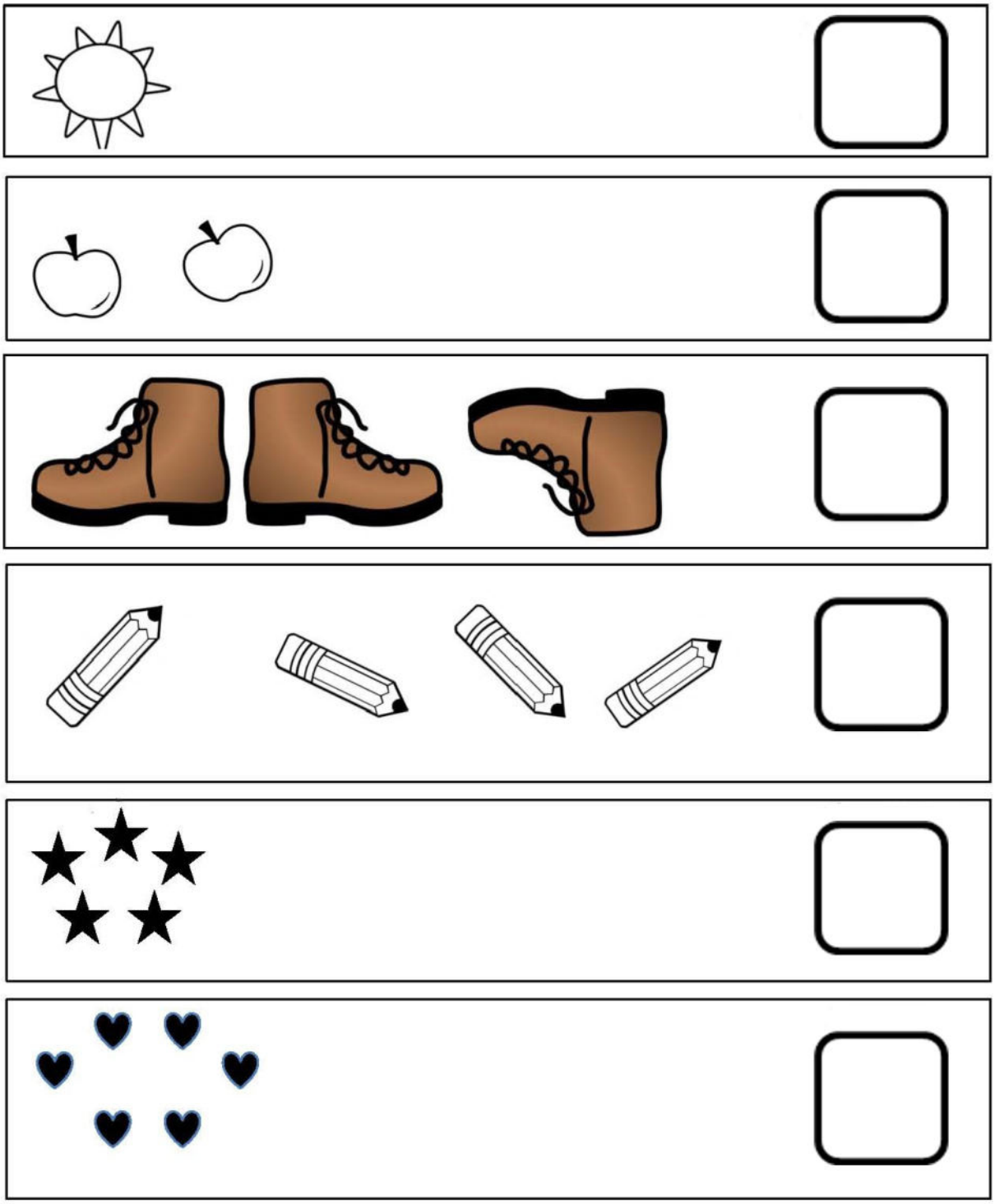

Count the objects. Write the number in the box.

This work is derived from Eureka Math ™ and licensed by Great Minds. ©2015 Great Minds. eureka-math.org
GK-M1-SE-1.3.0-05.2015

Name _____ Date _____

Color 5

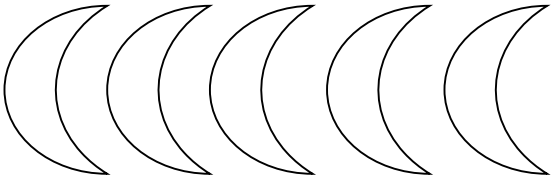

Color 5

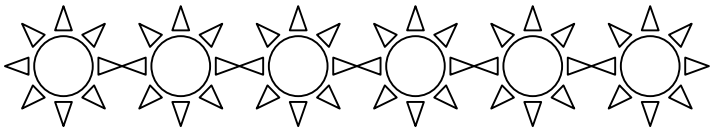

Color 5

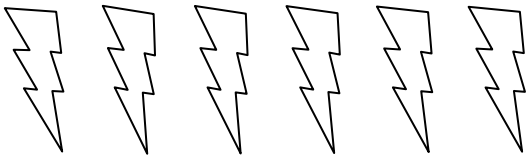

Color 5

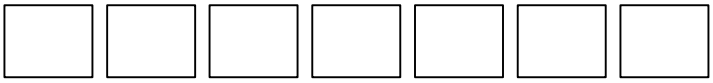

Color 5. Draw 2 circles to the right. Write the total.

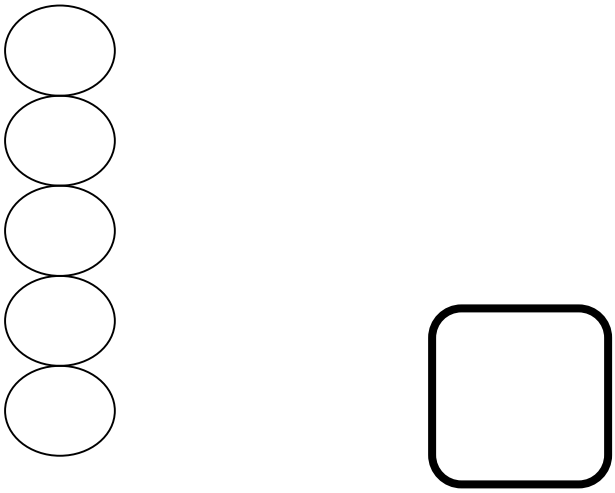

Color 5. Draw 2 circles below. Write the total.

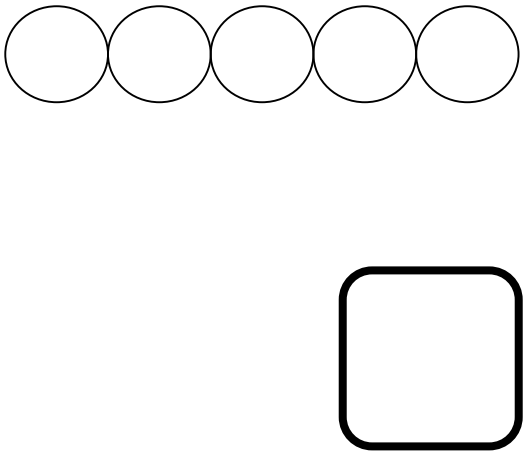

This work is derived from Eureka Math ™ and licensed by Great Minds. ©2015 Great Minds. eureka-math.org
GK-M1-SE-1.3.0-05.2015

Name _____ Date _____

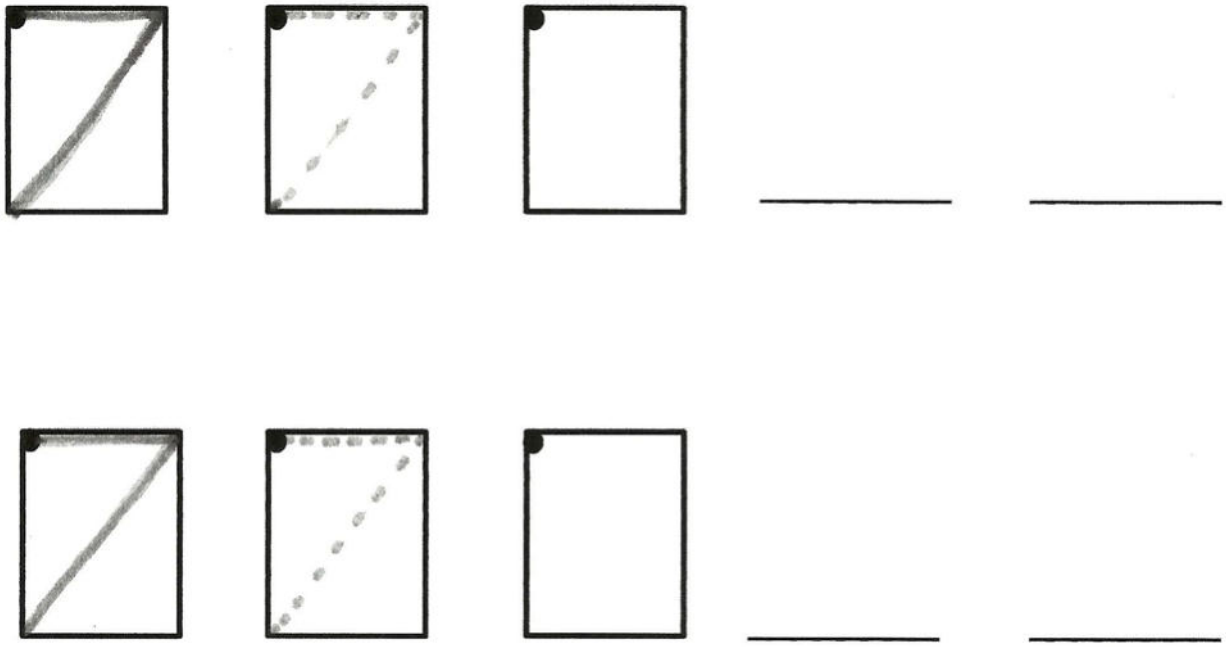

Insert this page into your personal white boards. Practice. When you are ready, write your numbers in pencil on the paper.

numeral formation practice sheet 7

This work is derived from Eureka Math ™ and licensed by Great Minds. ©2015 Great Minds. eureka-math.org
GK-M1-SE-1.3.0-05.2015

Name _____ Date _____

Color 7 beans. Draw a line to connect the dots you colored.

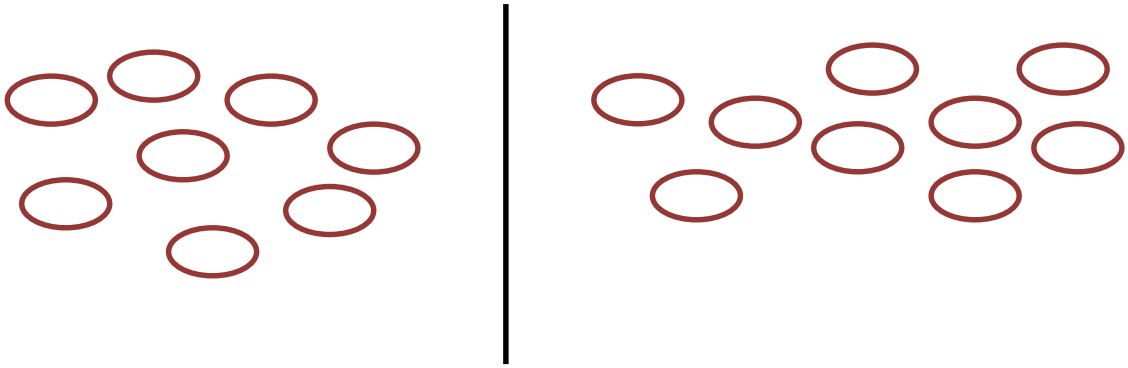

Color 7 beans.

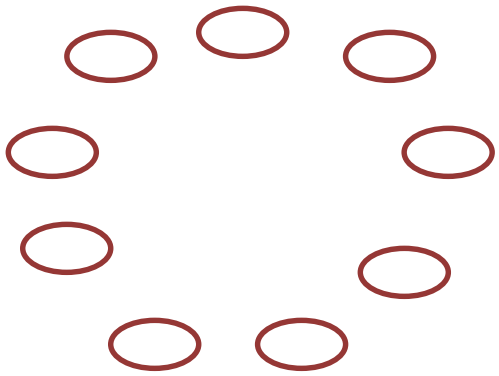

Color 7 beans.

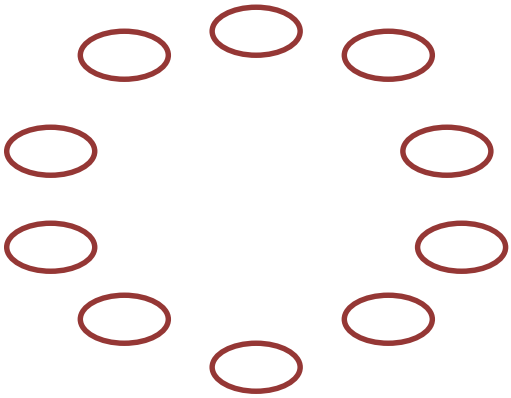

Count the dots in each box. Write the number in the box.

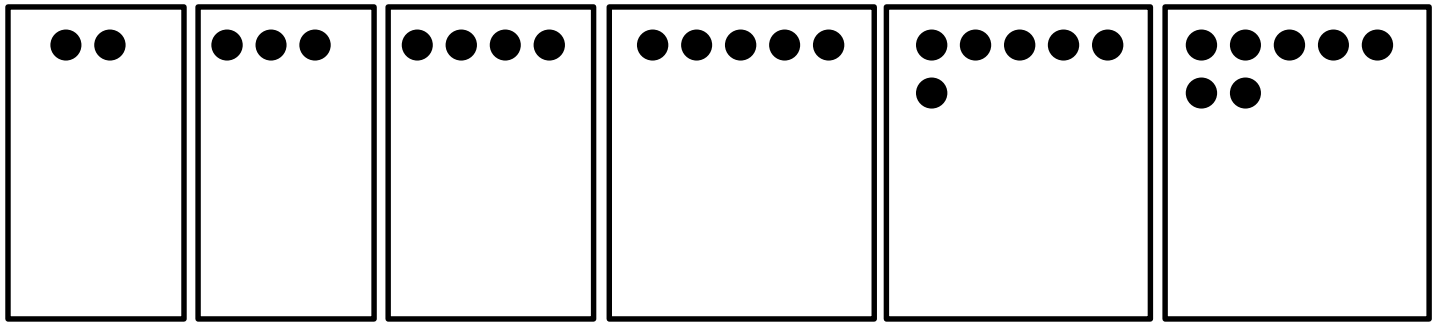

This work is derived from Eureka Math ™ and licensed by Great Minds. ©2015 Great Minds. eureka-math.org
GK-M1-SE-1.3.0-05.2015

Name _____ Date _____

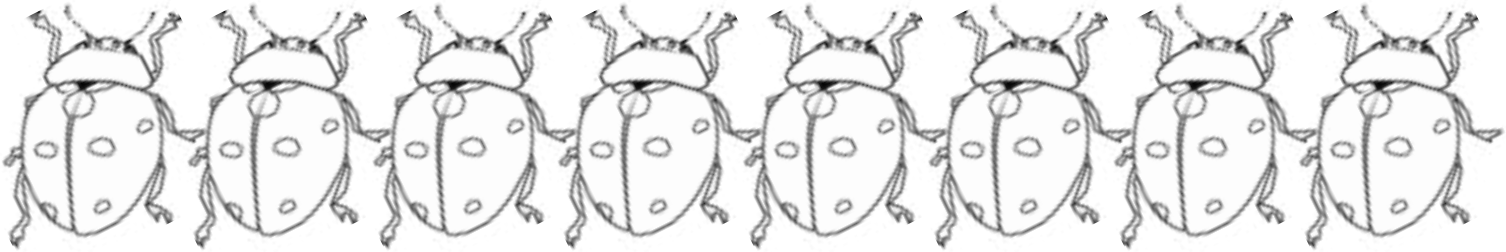

Color 5 ladybugs. Color the remaining ladybugs a different color. Count all the ladybugs, and write how many.

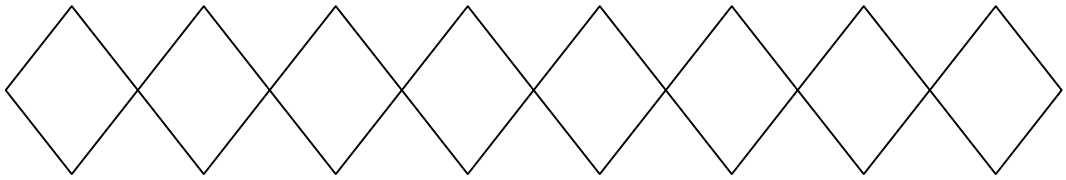

Color 5 diamonds. Color the remaining diamonds a different color. Count all the diamonds, and write how many.

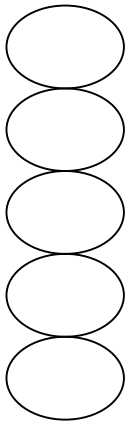

Color 5 circles. Then, draw 3 circles to the right. Count all the circles. Write how many in the box.

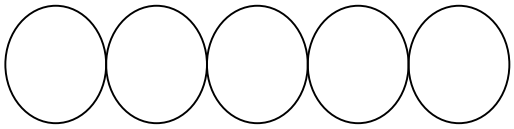

Color 5 circles. Then, draw 3 circles below. Count all the circles. Write how many in the box.

This work is derived from Eureka Math ™ and licensed by Great Minds. ©2015 Great Minds. eureka-math.org
GK-M1-SE-1.3.0-05.2015

Color 4 ladybugs. Count all the ladybugs, and write how many in the box.

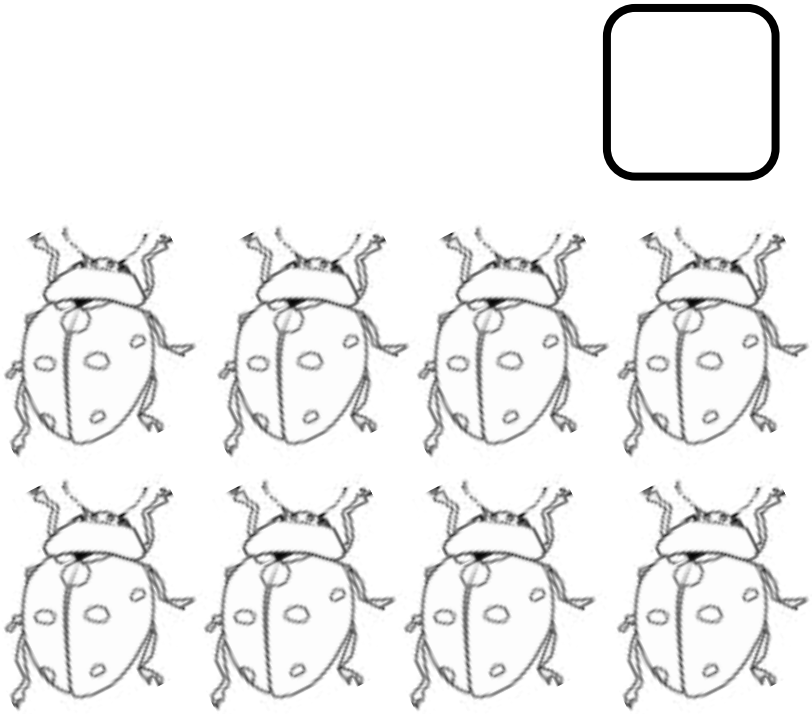

Color 4 rectangles. Count all the rectangles, and write how many in the box.

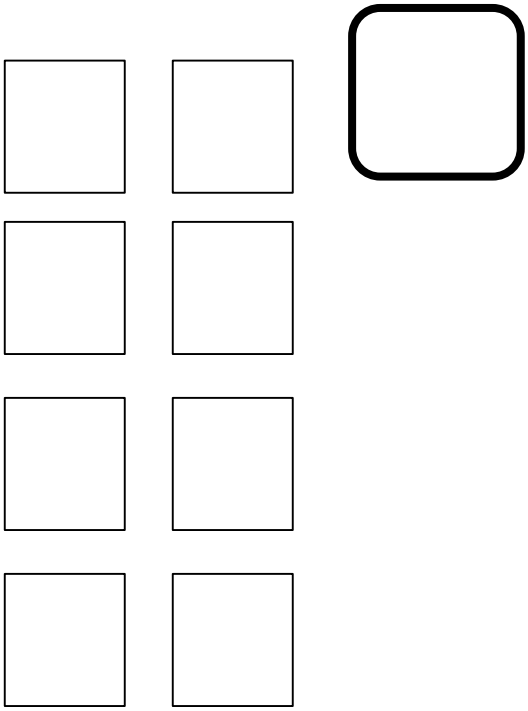

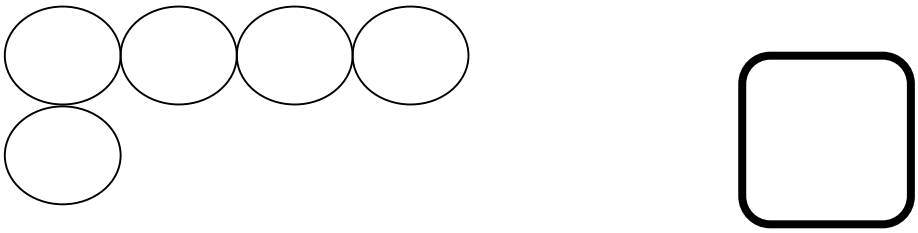

Color 5. Then, draw 3 circles to finish the row. Color the bottom 3 circles you drew a different color. Write the total in the box.

This work is derived from Eureka Math ™ and licensed by Great Minds. ©2015 Great Minds. eureka-math.org
GK-M1-SE-1.3.0-05.2015

Name _____ Date _____

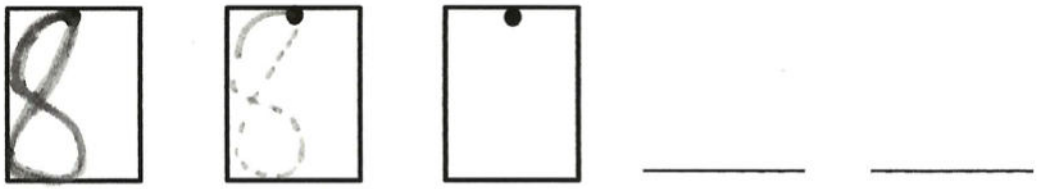

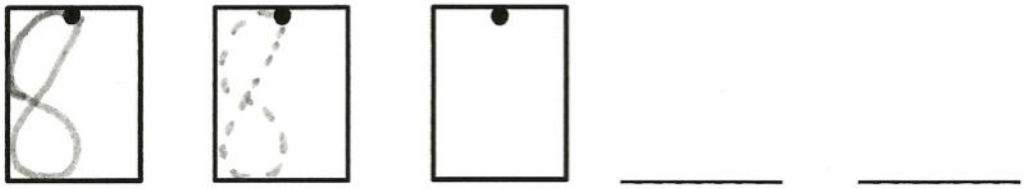

Insert this page into your personal white boards. Practice. When you are ready, write your numbers in pencil on the paper.

Color 8 happy faces.

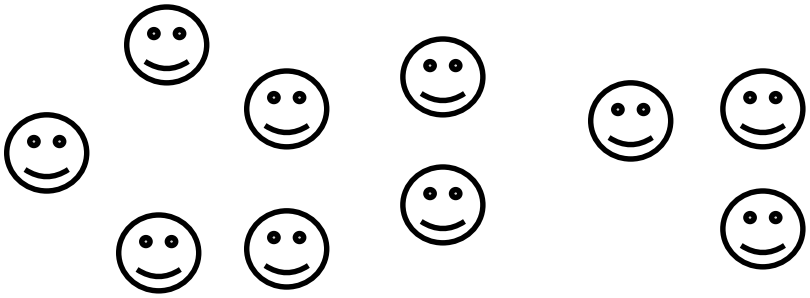

Circle a different group of 8 happy faces.

numeral formation practice sheet 8

This work is derived from Eureka Math ™ and licensed by Great Minds. ©2015 Great Minds. eureka-math.org
GK-M1-SE-1.3.0-05.2015

Name _____ Date _____

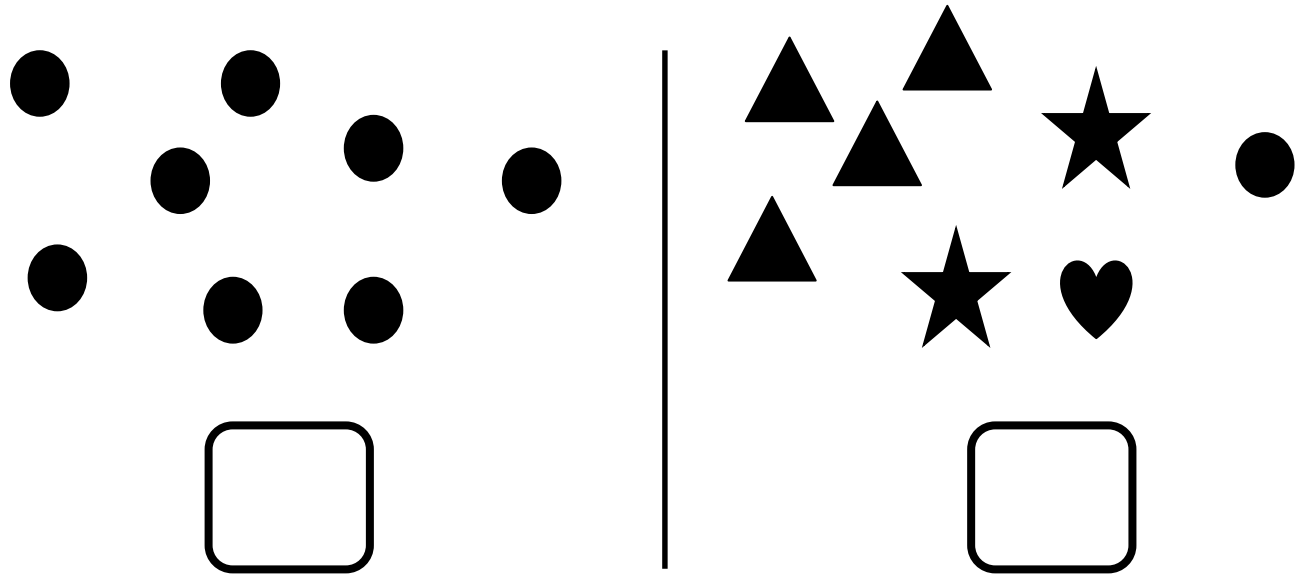

Draw a counting path with a line to show the order in which you counted. Write the total number in the box. Circle a group of 5 in each set.

Number the circles from 1 to 8. Color 8 circles.

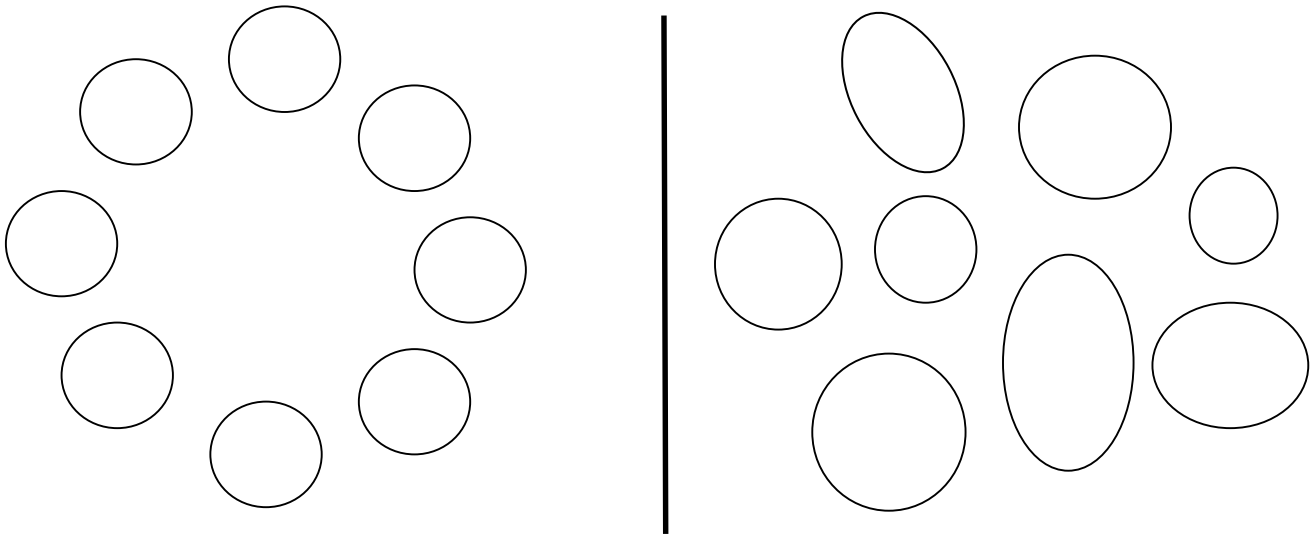

Number the shapes from 1 to 8.

This work is derived from Eureka Math ™ and licensed by Great Minds. ©2015 Great Minds. eureka-math.org
GK-M1-SE-1.3.0-05.2015

Name _____ Date _____

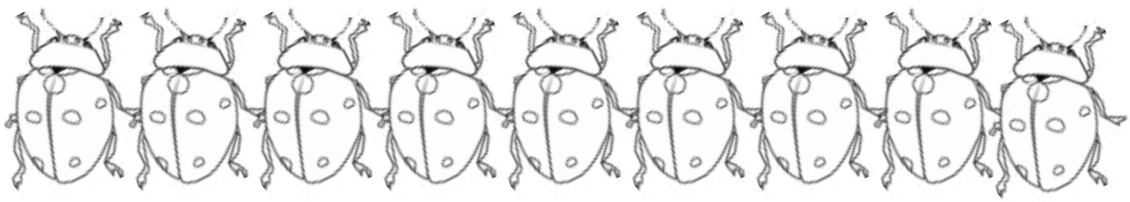

Color 5 ladybugs. Color the remaining ladybugs a different color.
Count all the ladybugs. Write how many in the box.

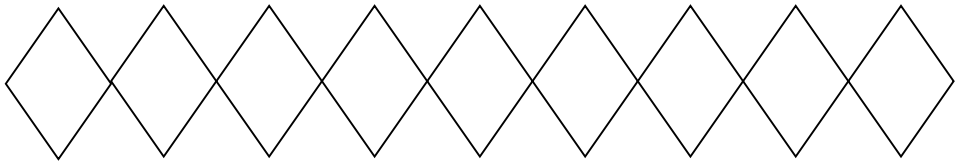

Color 5 diamonds. Color the remaining diamonds a different color.
Count all the diamonds. Write how many in the box.

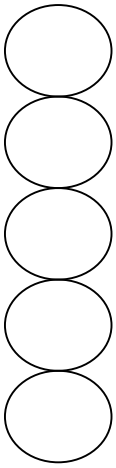

Draw 4 more circles.
Count all the circles.
Write how many in the box.

Make 9 dots. Circle a group of 5 dots.

This work is derived from Eureka Math ™ and licensed by Great Minds. ©2015 Great Minds. eureka-math.org
GK-M1-SE-1.3.0-05.2015

Color 3 ladybugs. Count all the ladybugs. Write how many in the box.

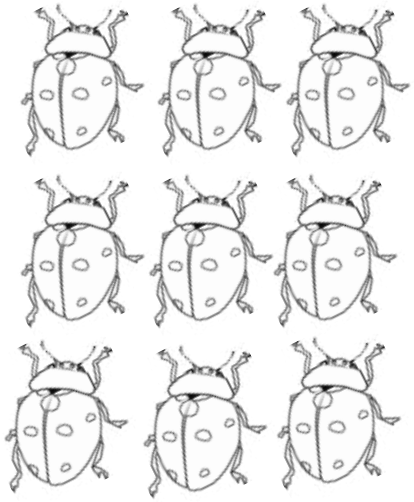

Color 3 rectangles. Count all the rectangles. Write how many in the box.

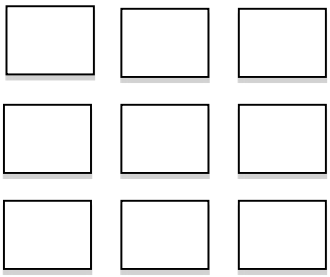

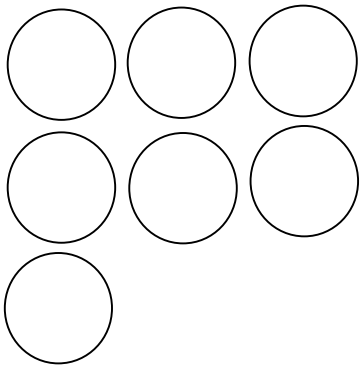

Draw 2 circles to finish the last row to make 9. Color to show the rows. Write how many in the box.

This work is derived from Eureka Math ™ and licensed by Great Minds. ©2015 Great Minds. eureka-math.org
GK-M1-SE-1.3.0-05.2015

Name _____ Date _____

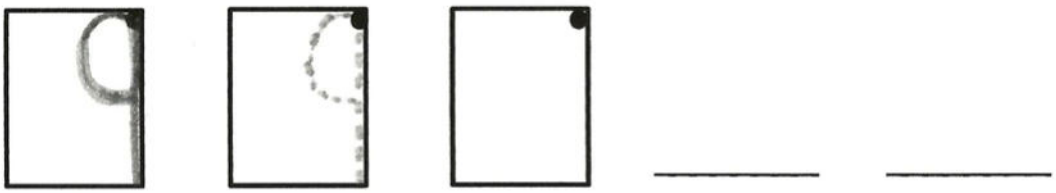

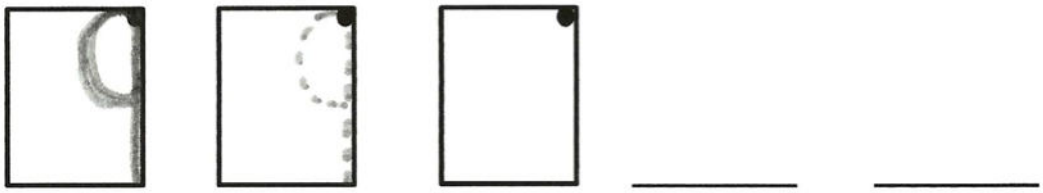

Put this page into your personal white boards. Practice. When you are ready, use your pencil to write the numbers on the paper.

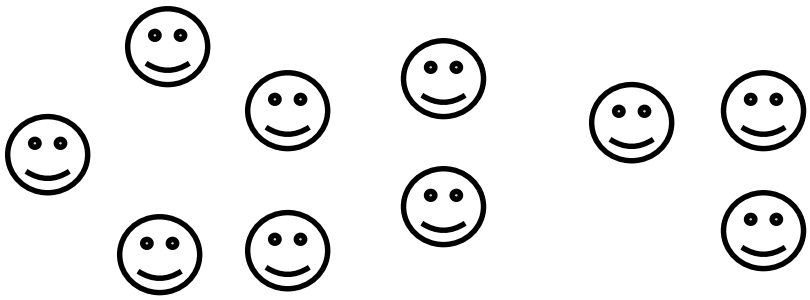

Color 9 happy faces.

Circle a different group of 9 happy faces.

_____

numeral formation practice sheet 9

This work is derived from Eureka Math ™ and licensed by Great Minds. ©2015 Great Minds. eureka-math.org
GK-M1-SE-1.3.0-05.2015

Name _____ Date _____

Draw lines to connect the circles starting at 1.

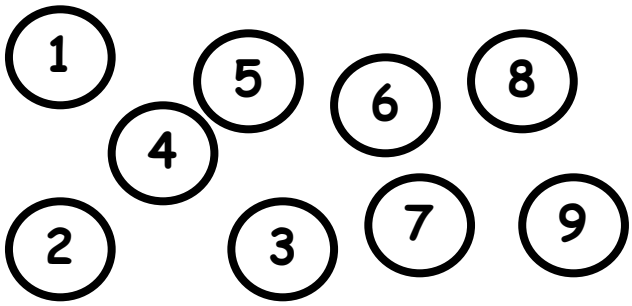

Number the dots 1–9 in a different way. Connect the circles with lines.

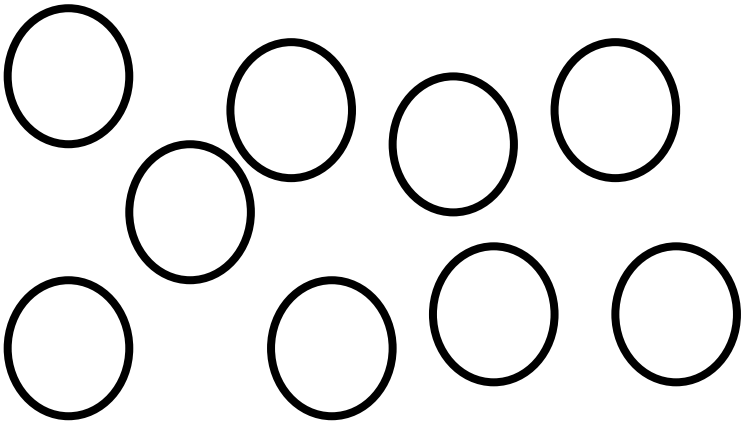

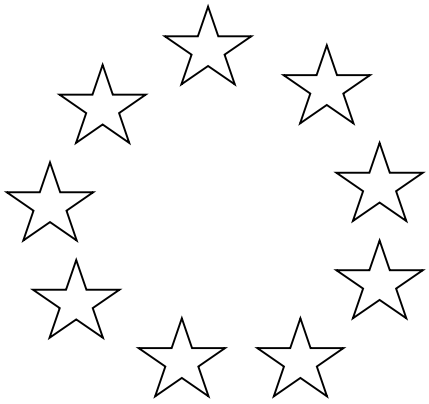

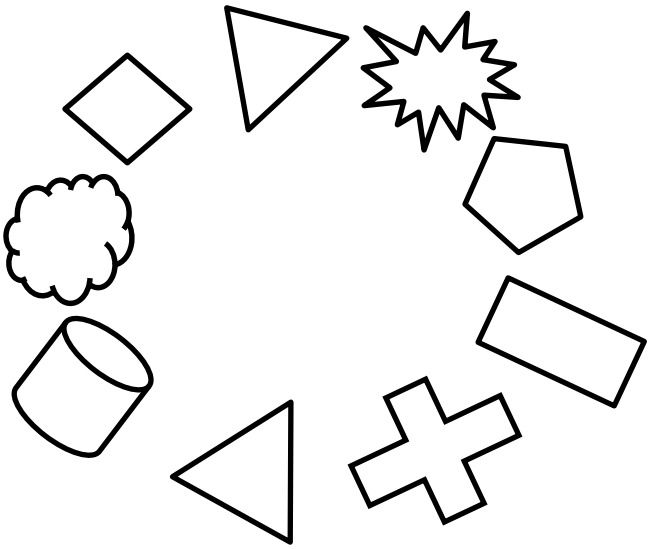

With your pencil, number the objects from 1 to 9 to show how you count the stars and objects. Write the total number of objects in the boxes.

This work is derived from Eureka Math ™ and licensed by Great Minds. ©2015 Great Minds. eureka-math.org
GK-M1-SE-1.3.0-05.2015

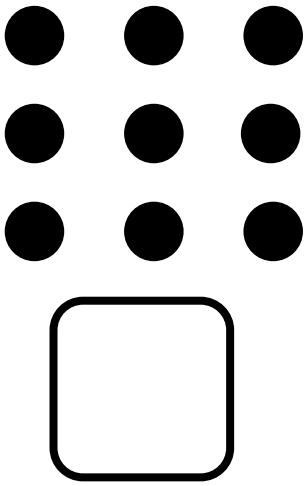

Count the dots.
Write the number.

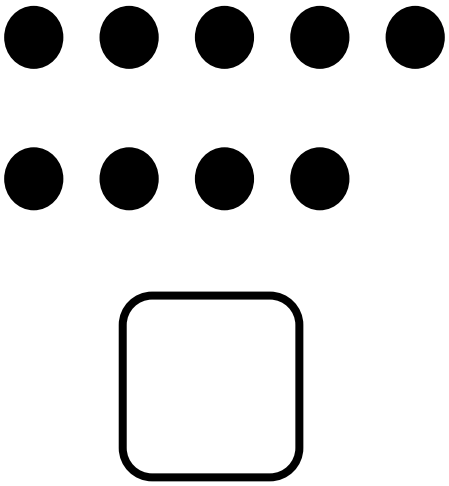

Count the dots. Write the number.
Circle a group of 5.

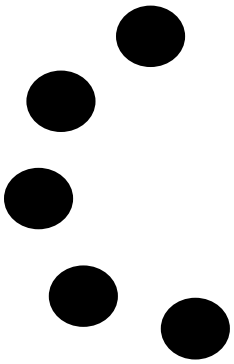

Draw more dots to make 9 in a circle.
Number the dots from 1 to 9.

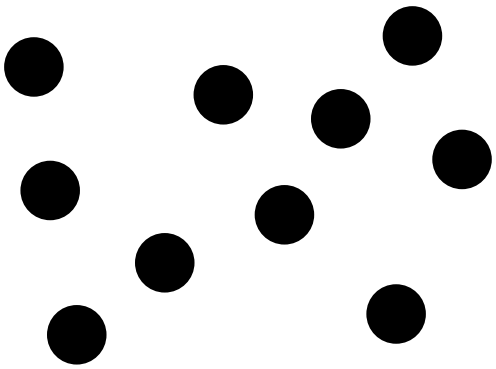

Count the dots. Circle 9 of them.
Within your 9, circle a group of 5.

This work is derived from Eureka Math ™ and licensed by Great Minds. ©2015 Great Minds. eureka-math.org
GK-M1-SE-1.3.0-05.2015

Name _____ Date _____

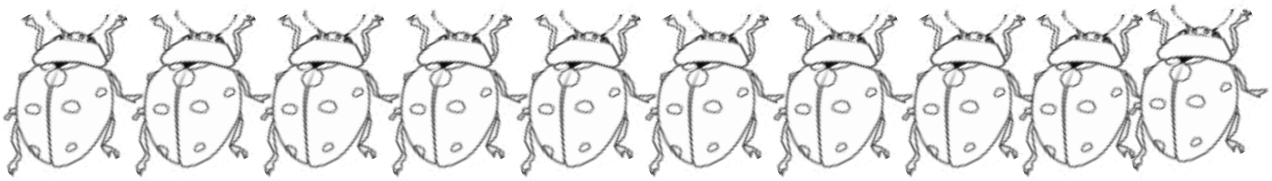

Color 5 ladybugs in a row. Color the remaining ladybugs a different color. Count all the ladybugs. Write how many in the box.

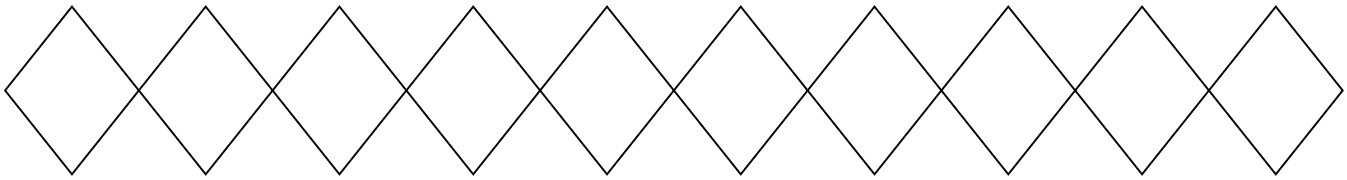

Color 5 diamonds in a row. Color the remaining diamonds a different color. Count all the diamonds. Write how many in the box.

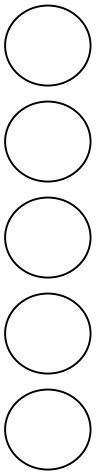

Color 5 circles. Then, draw 5 circles to the right. Count all the circles. Write how many in the box.

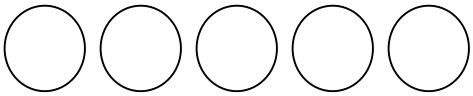

Color 5 circles. Then, draw 5 circles below. Count all the circles. Write how many in the box.

This work is derived from Eureka Math ™ and licensed by Great Minds. ©2015 Great Minds. eureka-math.org
GK-M1-SE-1.3.0-05.2015

Color 5 ladybugs. Count all the ladybugs. Write how many in the box.

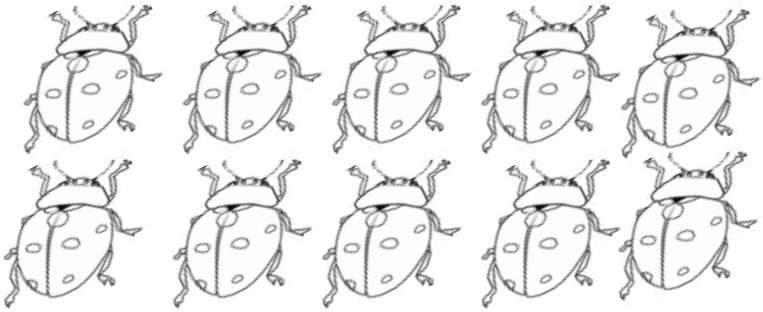

Color 5 squares. Count all the squares. Write how many in the box.

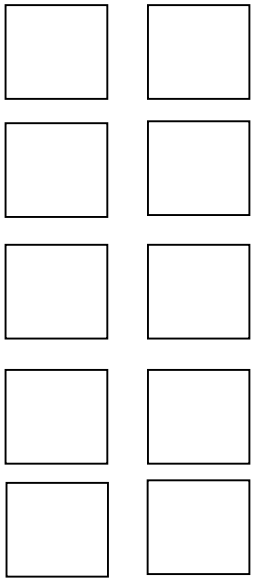

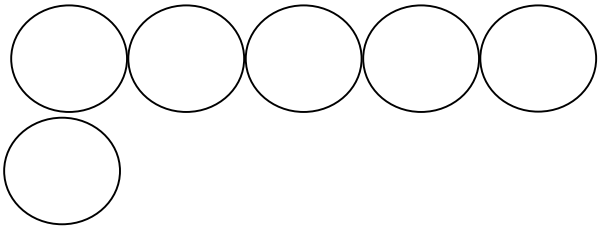

Color 5 circles. Draw 4 circles to finish the row. Color the bottom 5 a different color. Write how many circles in all in the box.

This work is derived from Eureka Math ™ and licensed by Great Minds. ©2015 Great Minds. eureka-math.org
GK-M1-SE-1.3.0-05.2015

Name _____ Date _____

Put this page into your personal white boards. Practice. When you are ready, write your numbers in pencil on the paper.

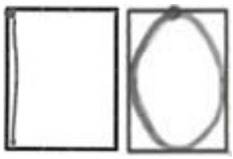

_____

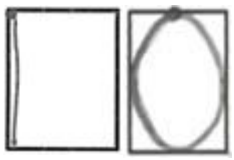

_____

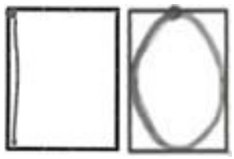

_____

numeral formation practice sheet 10

This work is derived from Eureka Math ™ and licensed by Great Minds. ©2015 Great Minds. eureka-math.org
GK-M1-SE-1.3.0-05.2015

EUREKA MATH

Name _____ Date _____

Draw 10 circles in a row. Color the first 5 yellow and the second 5 blue.
Write how many circles in the box.

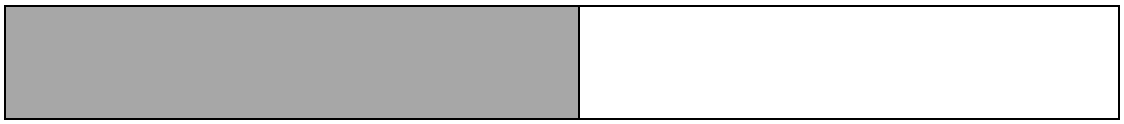

Draw 5 circles in the gray part. Draw 5 circles in the white part.
Write how many circles in the box.

Draw two towers of 5 next to each other. Color 1 tower red and the other tower orange. Circle groups of two.

Draw a row of 5 cubes. Draw another row of 5. Count. Write how many cubes.

Draw a picture of your bracelet on the back of the paper.

This work is derived from Eureka Math ™ and licensed by Great Minds. ©2015 Great Minds. eureka-math.org
GK-M1-SE-1.3.0-05.2015

EUREKA MATH

Name _____ Date _____

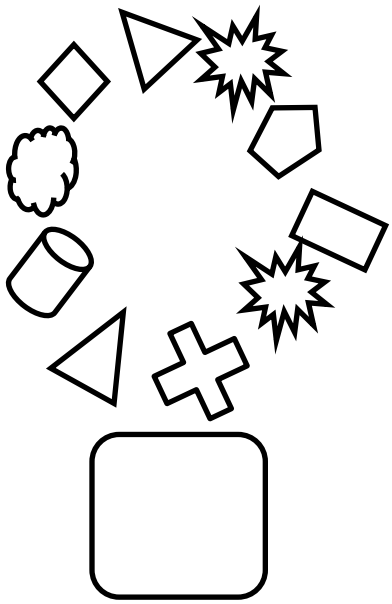

Count the shapes, and write how many. Color the shape you counted first.

Draw 10 things. Color 5 of them. Color 5 things a different color.

Draw 10 circles. Color 5 circles. Color 5 circles a different color.

This work is derived from Eureka Math ™ and licensed by Great Minds. ©2015 Great Minds. eureka-math.org
GK-M1-SE-1.3.0-05.2015

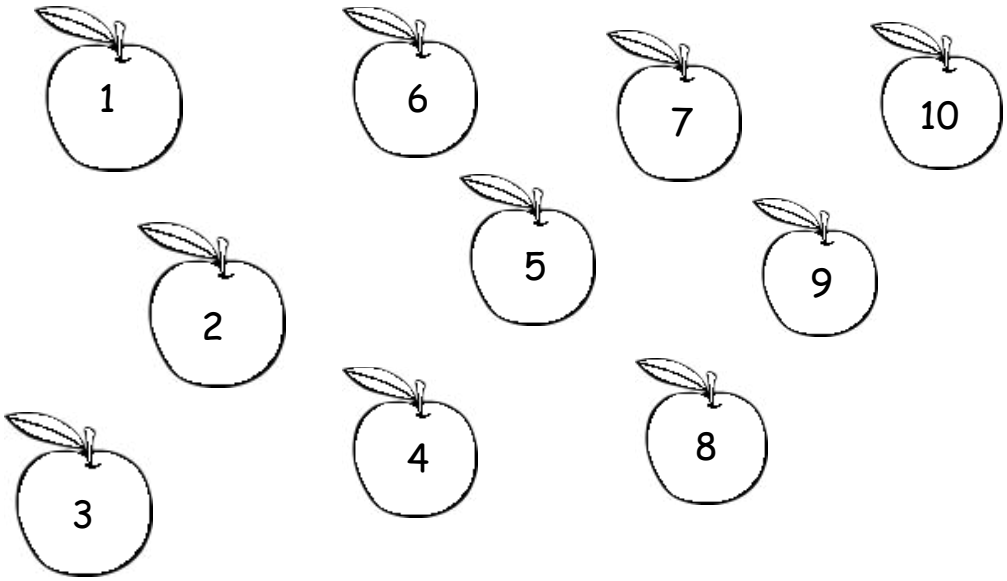

Show how many apples by drawing a path between them as you count.

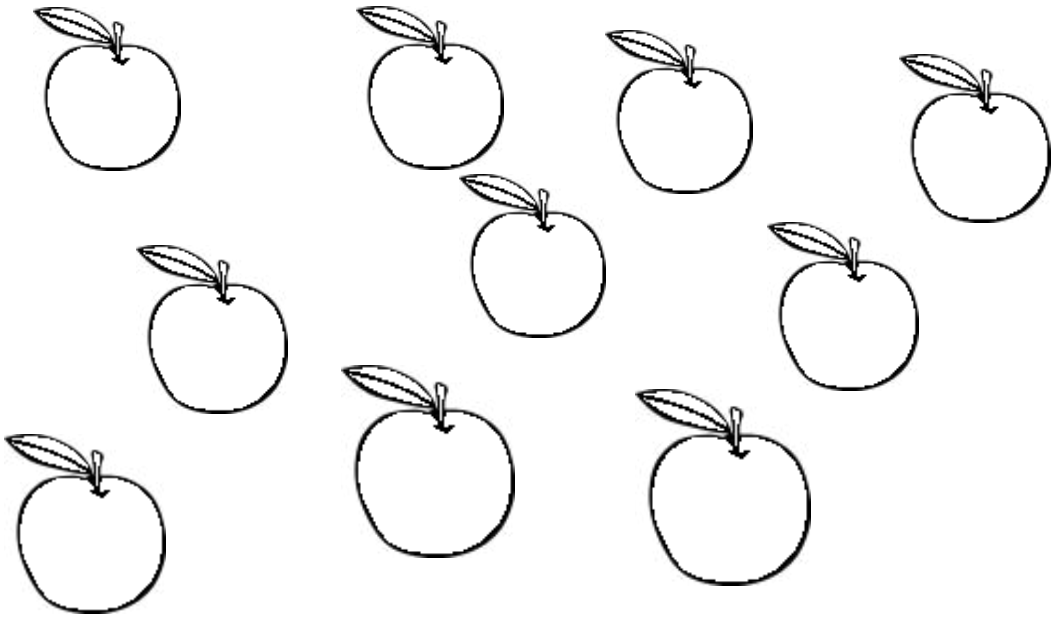

Write the numbers 1 to 10 in the apples a different way. When you count, draw a path connecting the apples.

This work is derived from Eureka Math ™ and licensed by Great Minds. ©2015 Great Minds. eureka-math.org
GK-M1-SE-1.3.0-05.2015

Name _____ Date _____

Listen to my stories. Color the pictures to show what is happening. Write how many in the box.

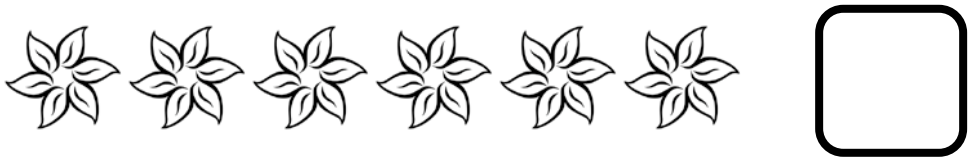

Bobby picked 4 red flowers. Then, he picked 2 purple flowers. How many flowers did Bobby pick?

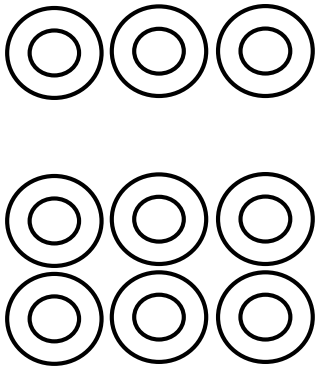

Janet went to the donut store. She bought 6 chocolate donuts and 3 strawberry donuts. How many donuts did she buy?

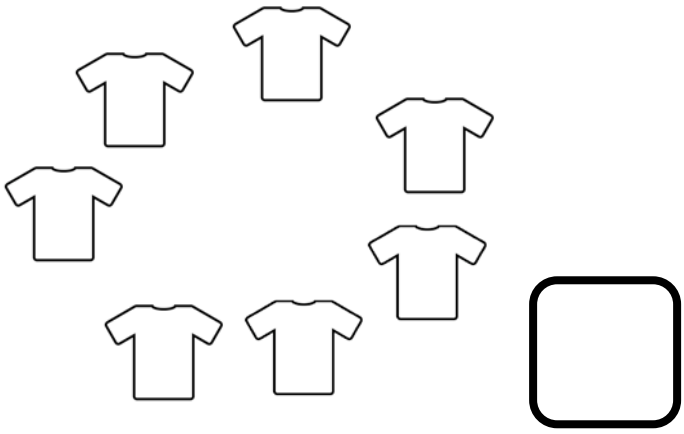

Some children were sitting in a circle. 4 of them were wearing green shirts. The rest were wearing yellow shirts. How many children were in the circle?

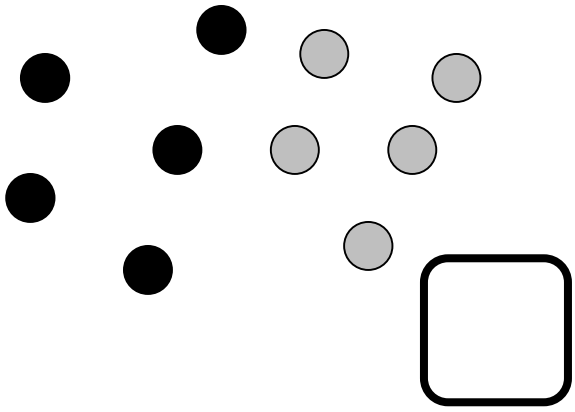

Jerry spilled his bag of marbles. Circle the group of grey marbles. Circle the group of black marbles. How many marbles were spilled?

This work is derived from Eureka Math ™ and licensed by Great Minds. ©2015 Great Minds. eureka-math.org
GK-M1-SE-1.3.0-05.2015

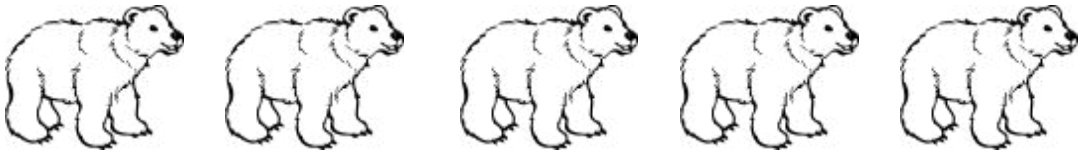

Make up a story about the bears. Color the bears to match the story. Tell your story to a friend.

Make up a new story. Draw a picture to go with your story. Tell your story to a friend.

This work is derived from Eureka Math ™ and licensed by Great Minds. ©2015 Great Minds. eureka-math.org
GK-M1-SE-1.3.0-05.2015

Name _____ Date _____

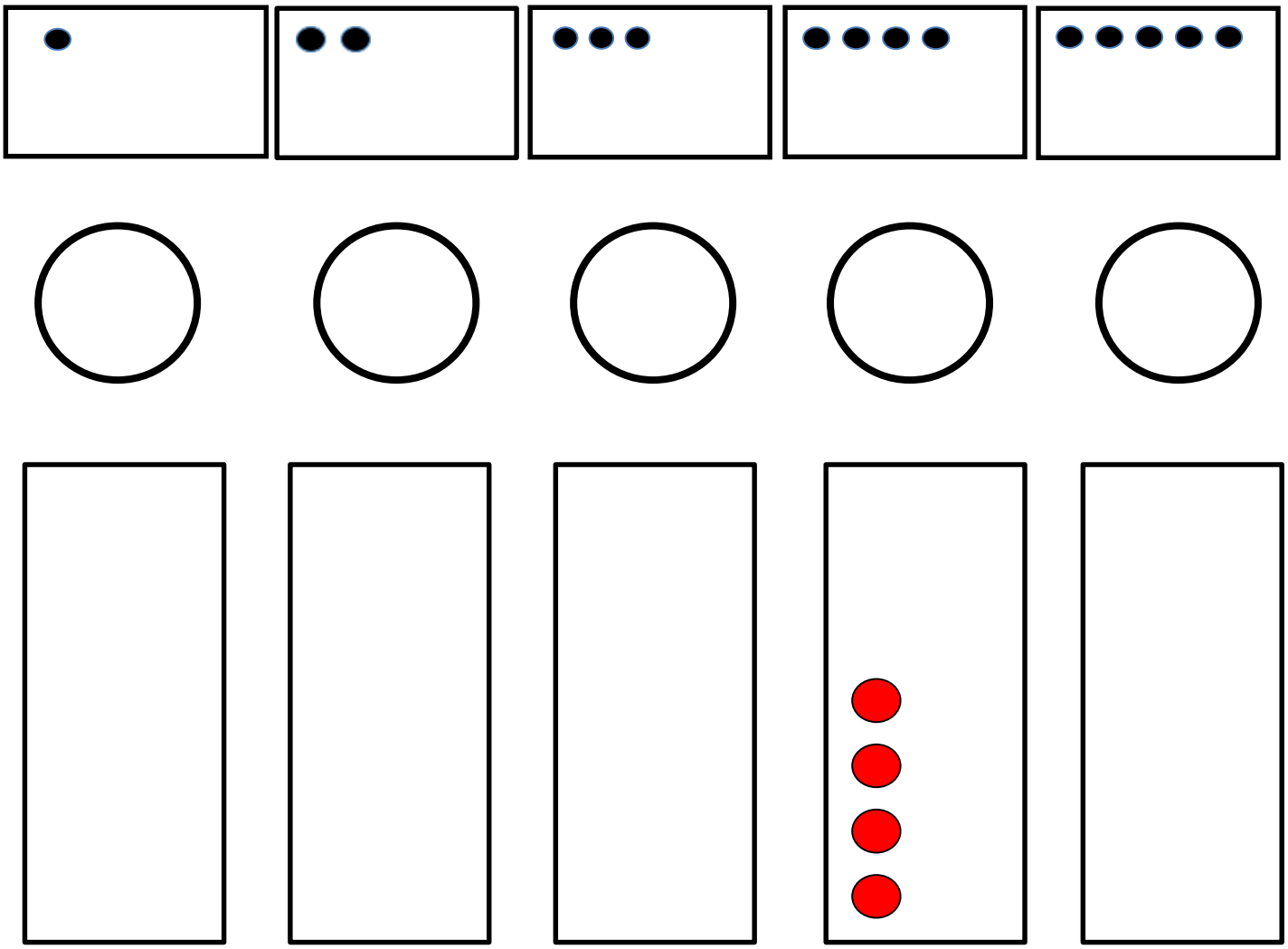

Count the dots. Write how many in the circle. Draw the same number of dots below the circle, but going up and down instead of across. The number 4 has been done for you.

This work is derived from Eureka Math ™ and licensed by Great Minds. ©2015 Great Minds. eureka-math.org
GK-M1-SE-1.3.0-05.2015

Count the balloons. Draw 1 more balloon. Count and write how many balloons.

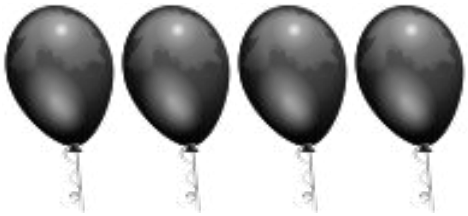

Count the basketballs. Draw 1 more basketball. Count and write how many basketballs.

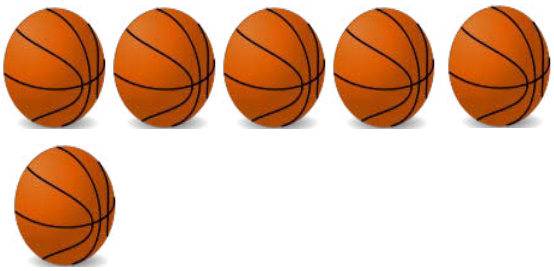

Count the balloons. Draw 1 more balloon. Count and write how many balloons.

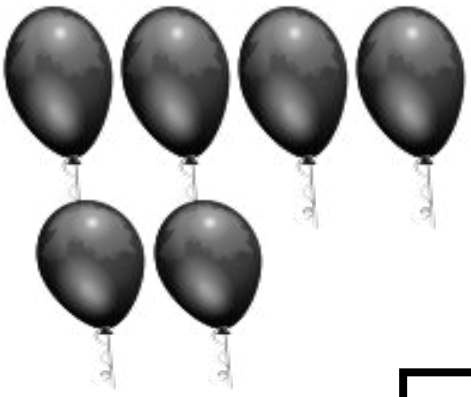

Count the basketballs. Draw 1 more basketball. Count and write how many basketballs.

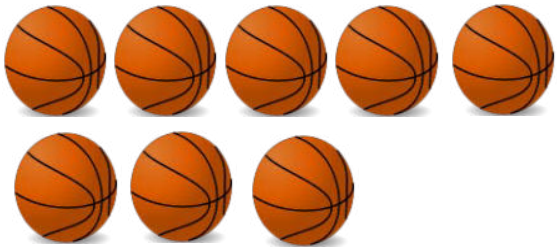

This work is derived from Eureka Math ™ and licensed by Great Minds. ©2015 Great Minds. eureka-math.org
GK-M1-SE-1.3.0-05.2015

Name _____ Date _____

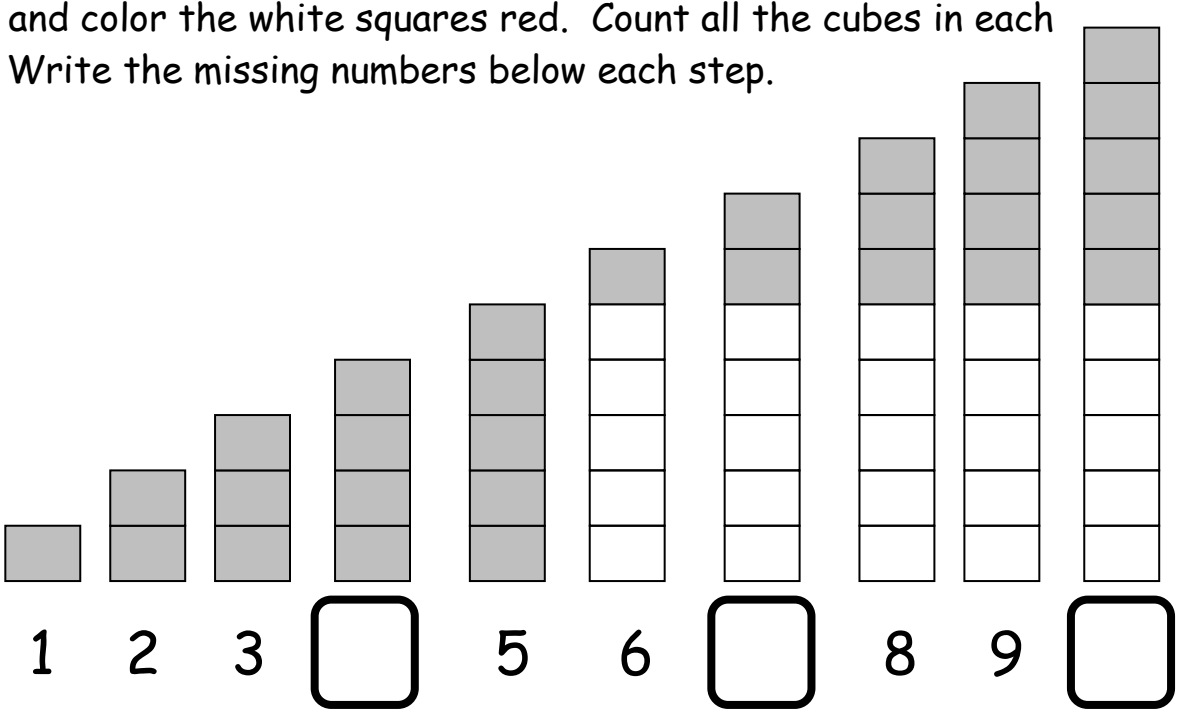

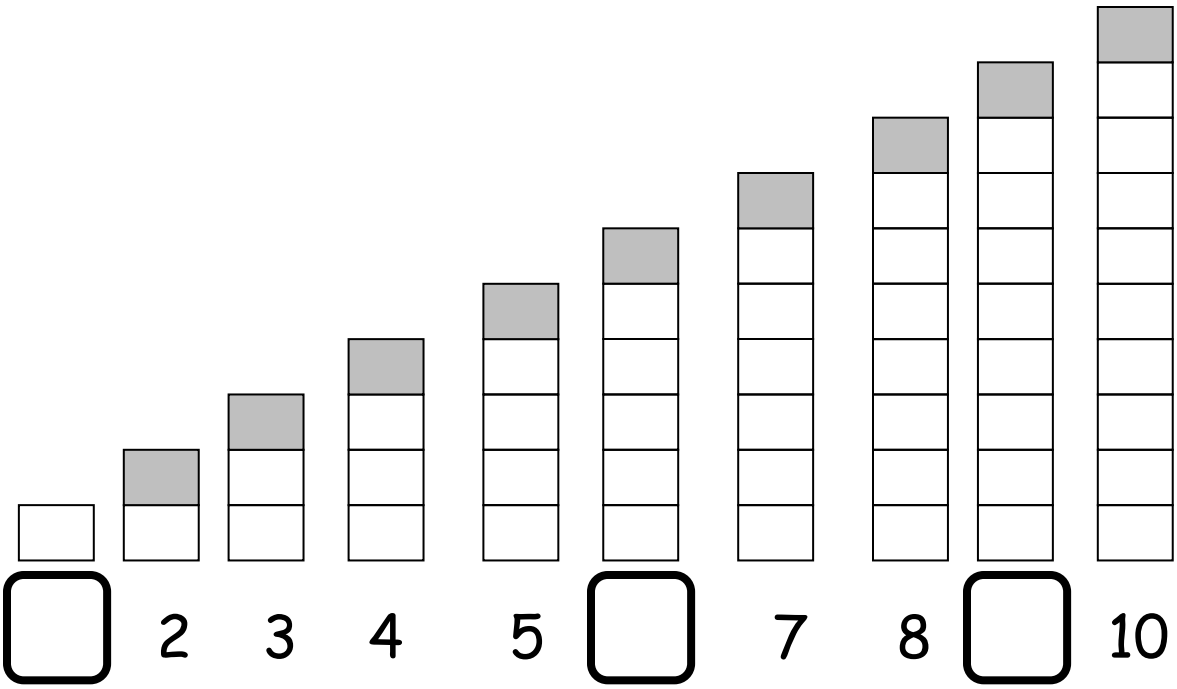

Count and color the white squares red. Count all the cubes in each step. Write the missing numbers below each step.

This work is derived from Eureka Math ™ and licensed by Great Minds. ©2015 Great Minds. eureka-math.org
GK-M1-SE-1.3.0-05.2015

Name _____ Date _____

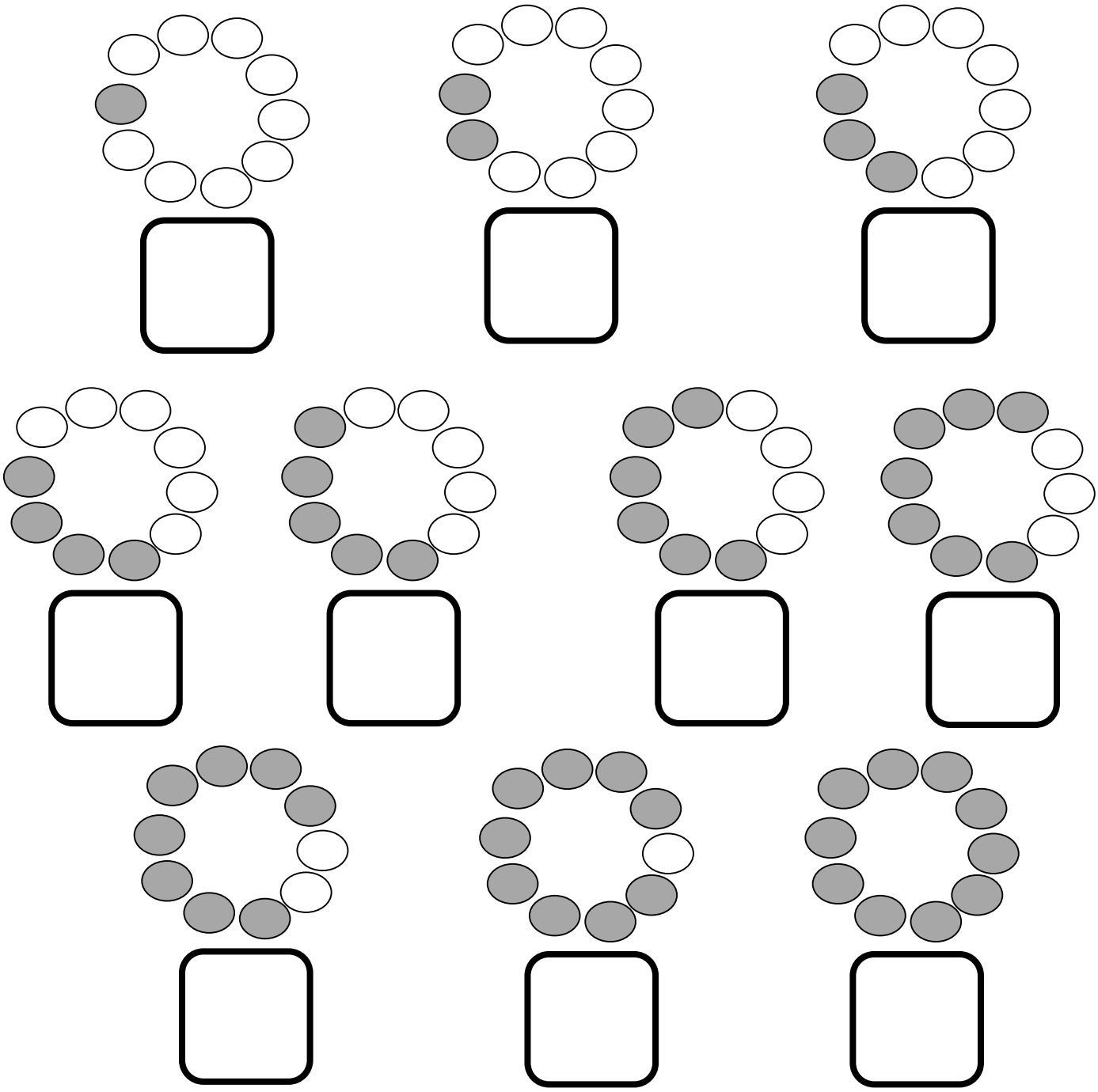

Color the empty circles orange, and count. Count the gray circles, and write how many gray circles in the box.

This work is derived from Eureka Math ™ and licensed by Great Minds. ©2015 Great Minds. eureka-math.org
GK-M1-SE-1.3.0-05.2015

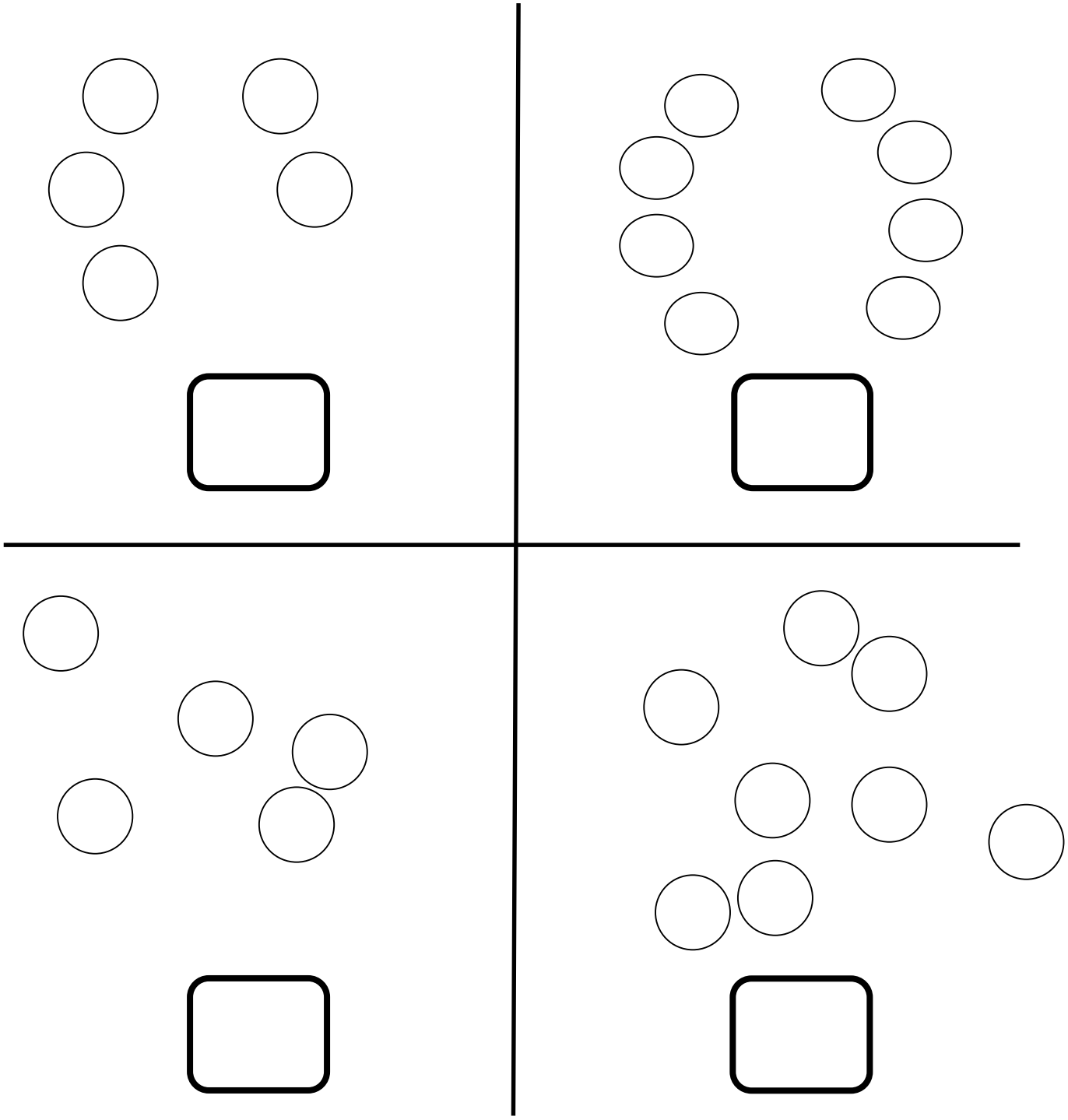

Count the white circles, and color them blue. Draw 1 more, and count all the circles. Write how many.

This work is derived from Eureka Math ™ and licensed by Great Minds. ©2015 Great Minds. eureka-math.org
GK-M1-SE-1.3.0-05.2015

Name _____ Date _____

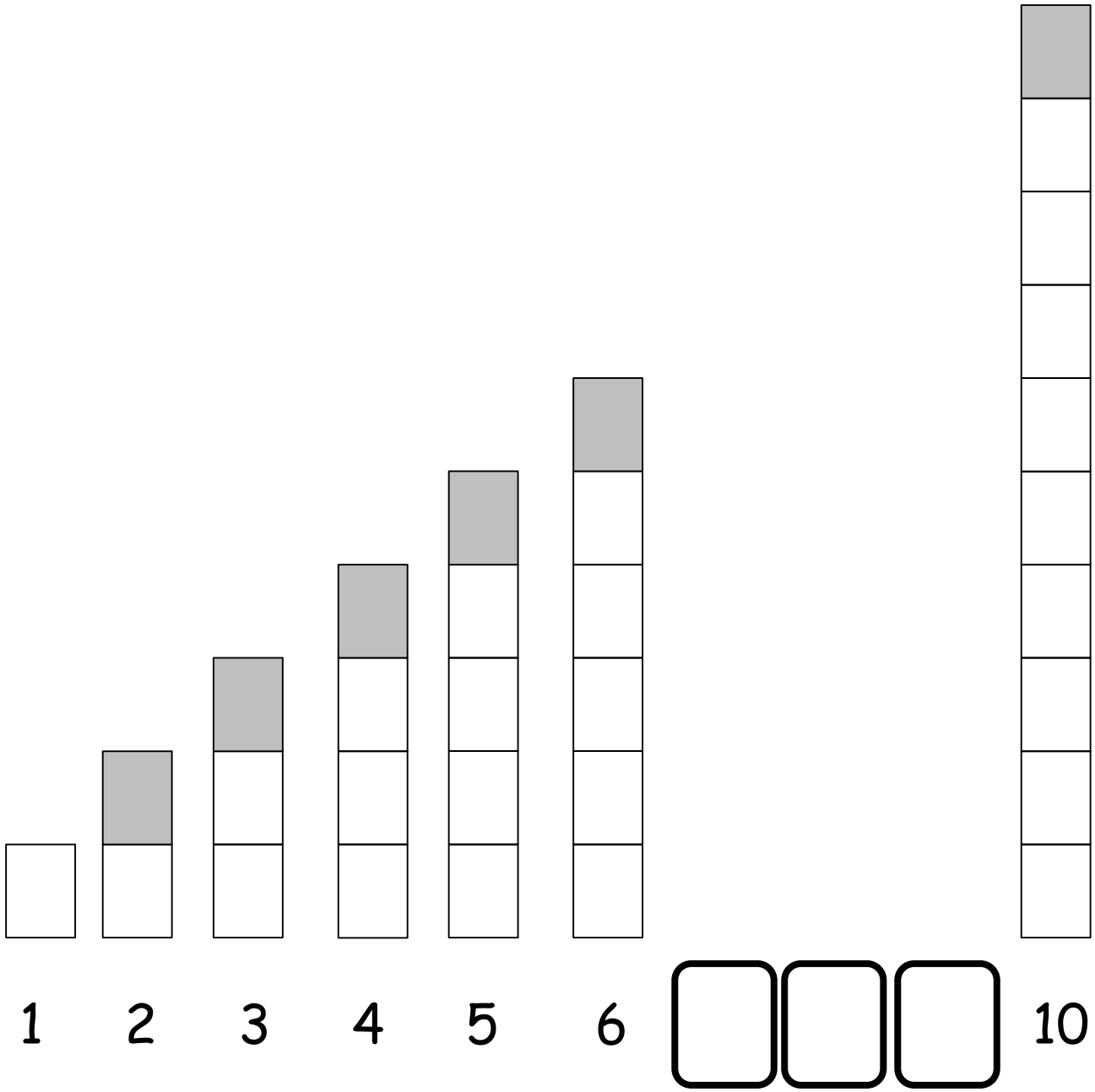

Draw and write the number of the missing steps.

This work is derived from Eureka Math ™ and licensed by Great Minds. ©2015 Great Minds. eureka-math.org
GK-M1-SE-1.3.0-05.2015

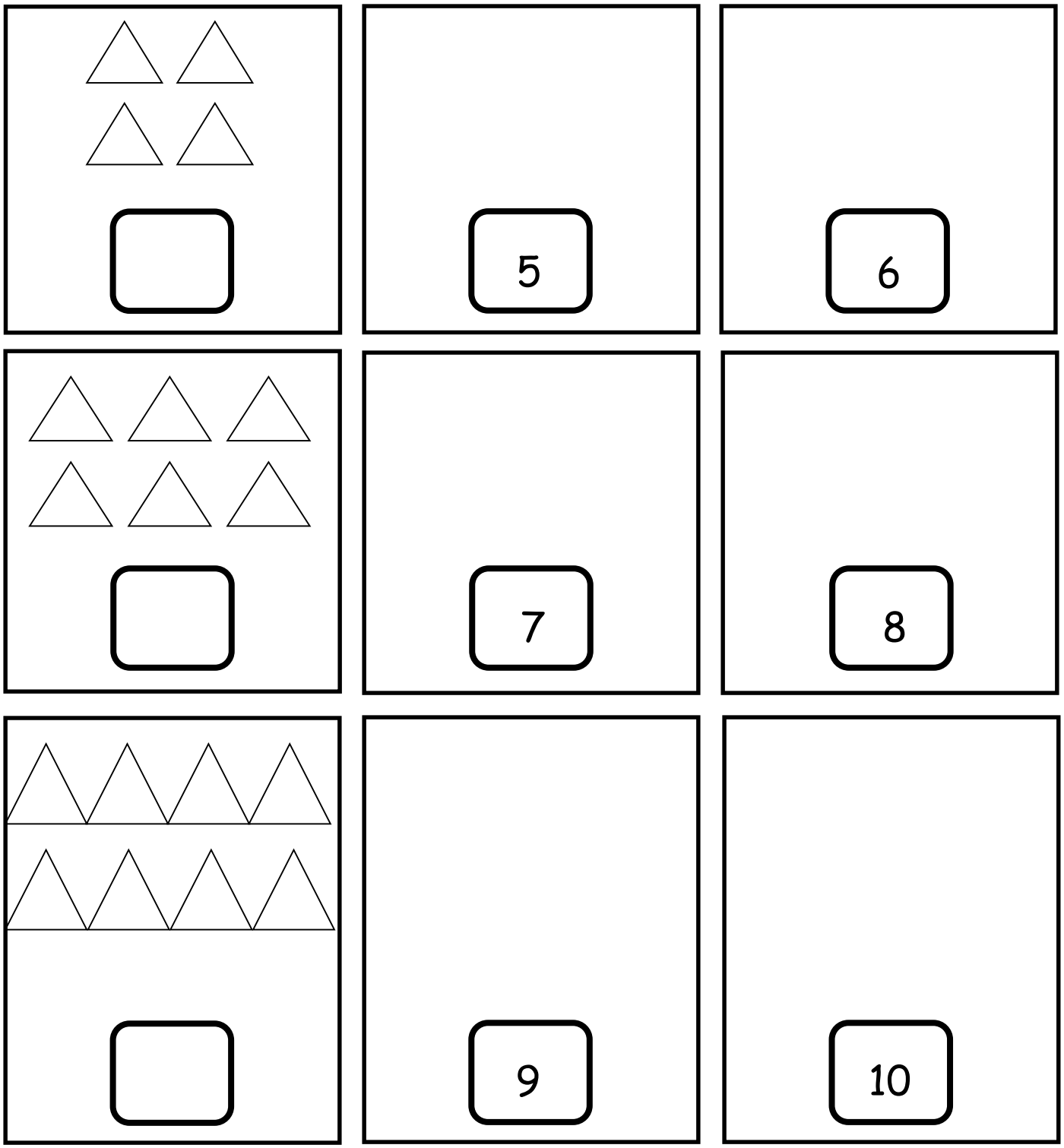

Write the missing number. Draw objects to show the numbers.

This work is derived from Eureka Math ™ and licensed by Great Minds. ©2015 Great Minds. eureka-math.org
GK-M1-SE-1.3.0-05.2015

Name _____ Date _____

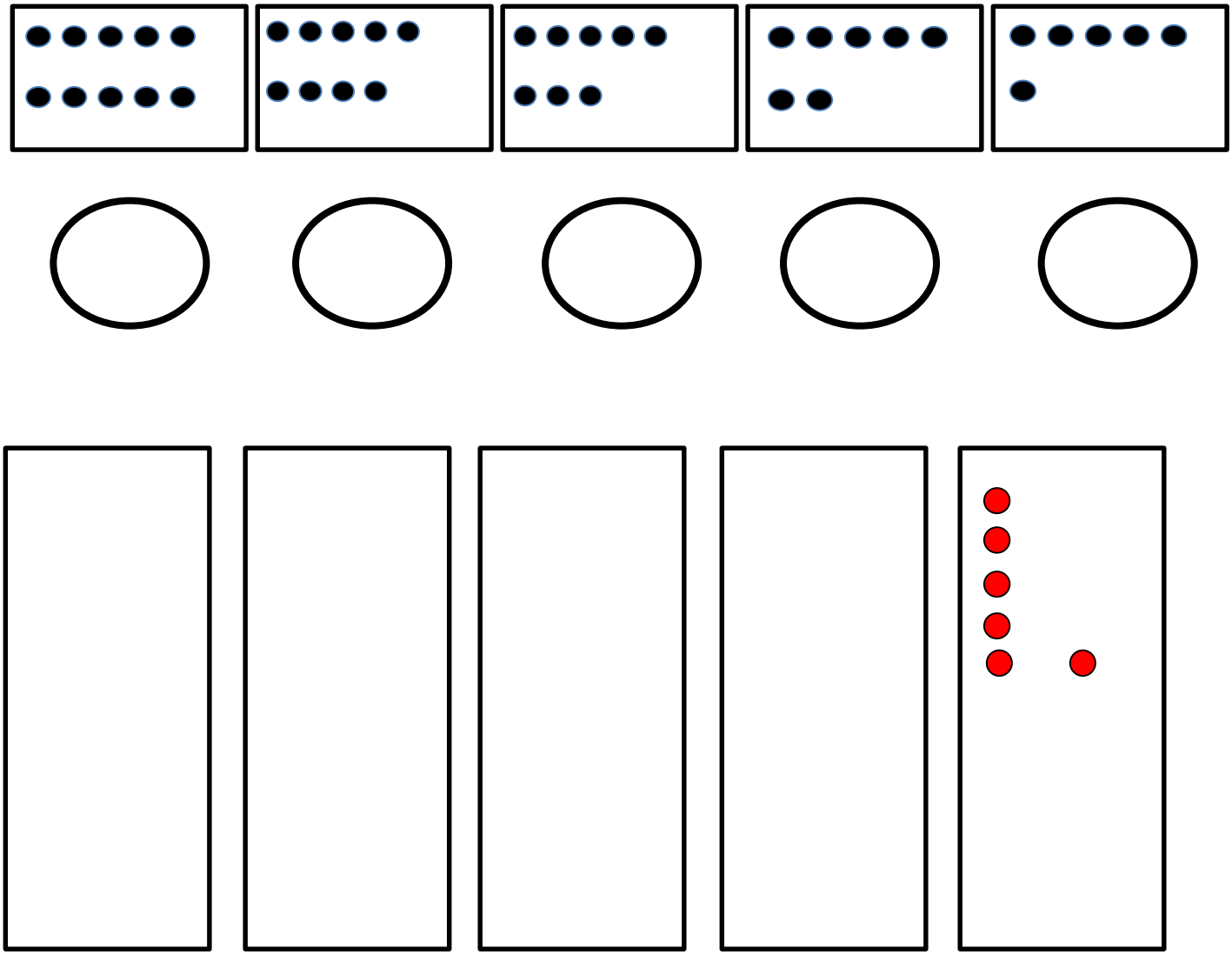

Count the dots. Write how many in the circle. Draw the same number of dots below the circle, but going up and down instead of across. The number 6 is done for you.

This work is derived from Eureka Math ™ and licensed by Great Minds. ©2015 Great Minds. eureka-math.org
GK-M1-SE-1.3.0-05.2015

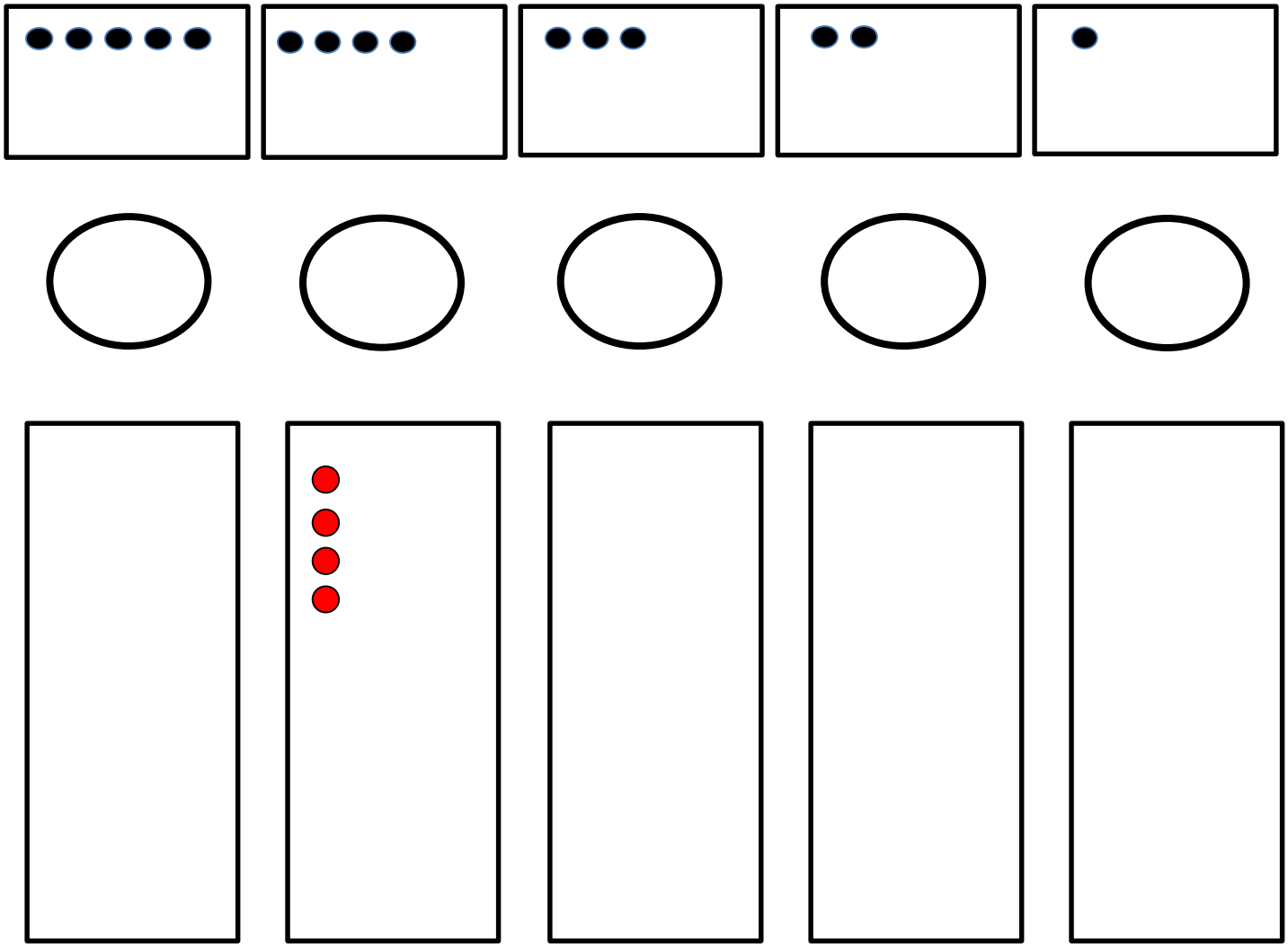

Count the dots. Write how many in the circle. Draw the same number of dots below the circle, but go up and down instead of across. The number 4 is done for you.

This work is derived from Eureka Math ™ and licensed by Great Minds. ©2015 Great Minds. eureka-math.org
GK-M1-SE-1.3.0-05.2015

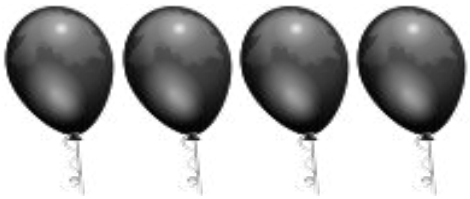

Count the balloons. Cross out 1 balloon. Count and write how many balloons are left in the box.

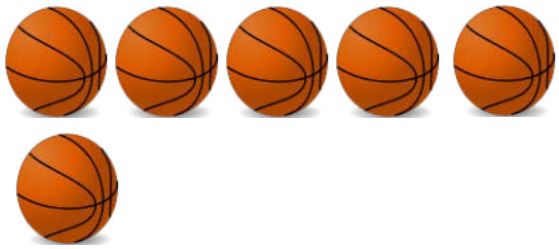

Count the basketballs. Cross out 1 basketball. Count and write how many basketballs are left in the box.

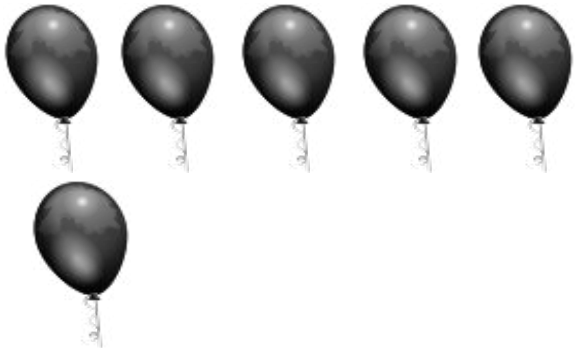

Count the balloons. Cross out 1 balloon. Count and write how many balloons are left in the box.

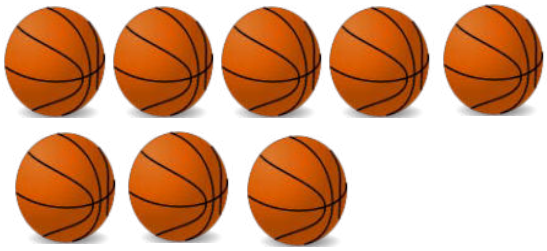

Count the basketballs. Cross out 1 basketball. Count and write how many basketballs are left in the box.

This work is derived from Eureka Math ™ and licensed by Great Minds. ©2015 Great Minds. eureka-math.org
GK-M1-SE-1.3.0-05.2015

Read the story to the students. Have students cut out the robots. Read the story again as the students glue the robots on the 5-group mat.

10 robots were playing in a circle. 1 robot's mom called, and he had to go home. 10. One less is nine. 9 robots were playing in a circle. 1 robot's mom called, and he had to go home. 9. One less is eight. 8 robots were playing in a circle. 1 robot's mom called, and he had to go home. 8. One less is seven. 7 robots were playing in a circle. 1 robot's mom called, and he had to go home. 7. One less is six. 6 robots were playing in a circle. 1 robot's mom called, and he had to go home. 6. One less is five. 5 robots were playing in a circle. 1 robot's mom called, and he had to go home. 5. One less is four. 4 robots were playing in a circle. 1 robot's mom called, and he had to go home. 4. One less is three. 3 robots were playing in a circle. 1 robot's mom called, and he had to go home. 3. One less is two. 2 robots were playing in a circle. 1 robot's mom called, and he had to go home. 2. One less is one. And, he played happily ever after!

1	2	3	4	5
6	7	8	9	10

This work is derived from Eureka Math ™ and licensed by Great Minds. ©2015 Great Minds. eureka-math.org
GK-M1-SE-1.3.0-05.2015

EUREKA MATH

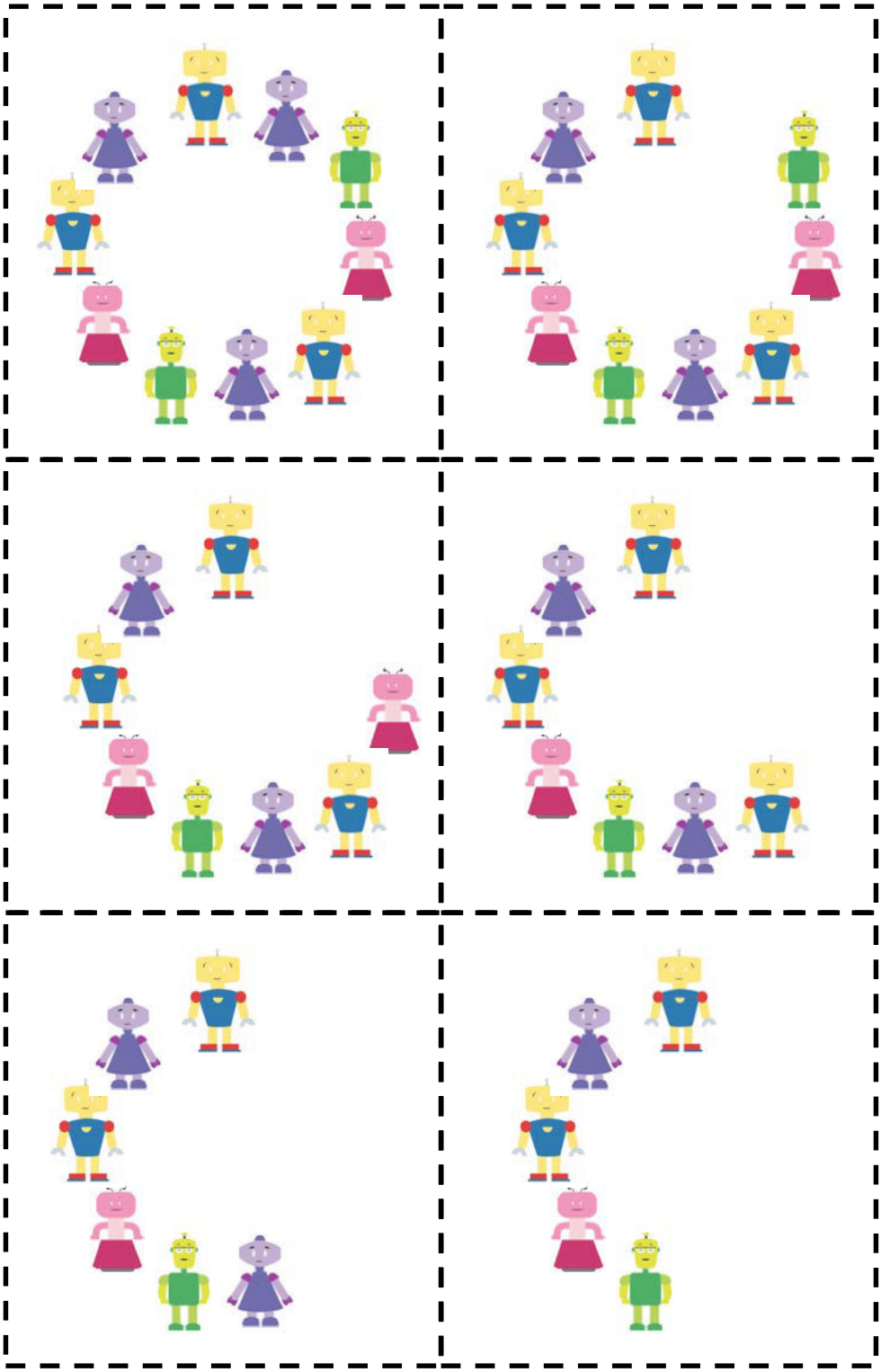

This work is derived from Eureka Math ™ and licensed by Great Minds. ©2015 Great Minds. eureka-math.org
GK-M1-SE-1.3.0-05.2015

EUREKA MATH

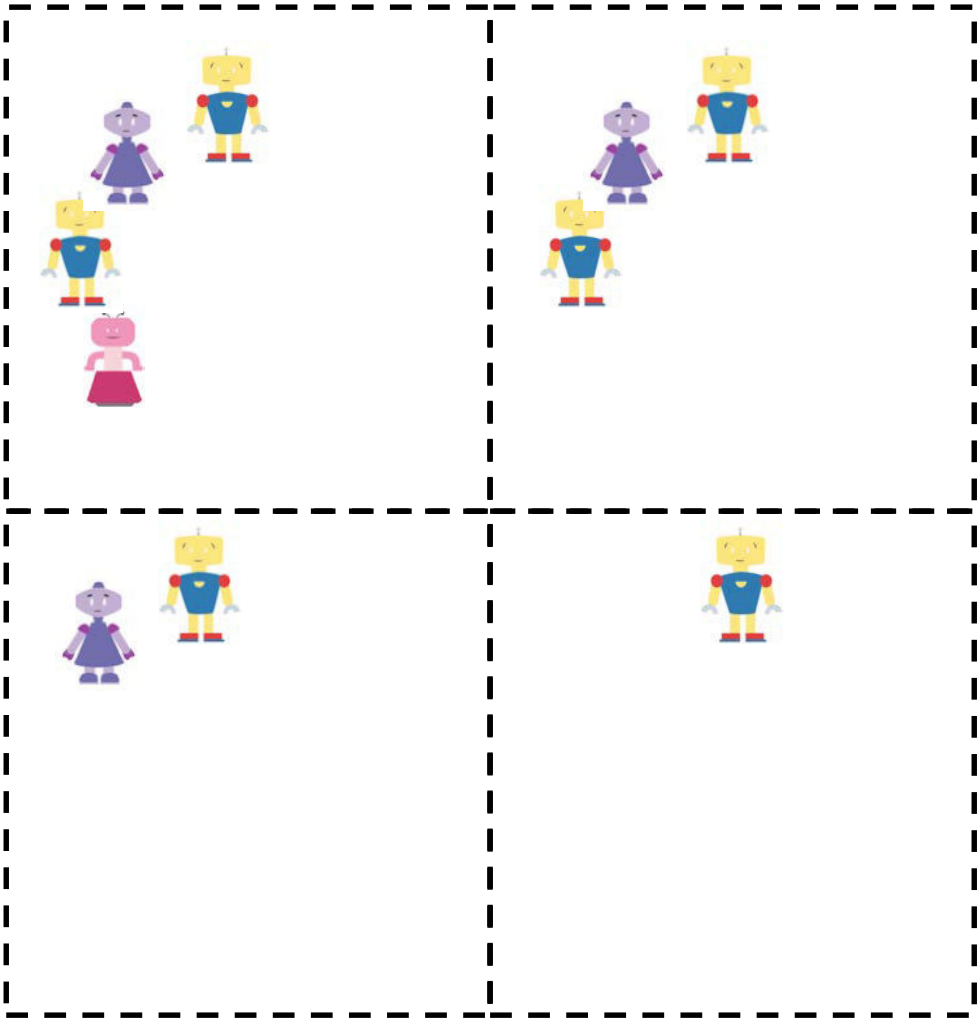

This work is derived from Eureka Math ™ and licensed by Great Minds. ©2015 Great Minds. eureka-math.org
GK-M1-SE-1.3.0-05.2015

EUREKA MATH

Name _____ Date _____

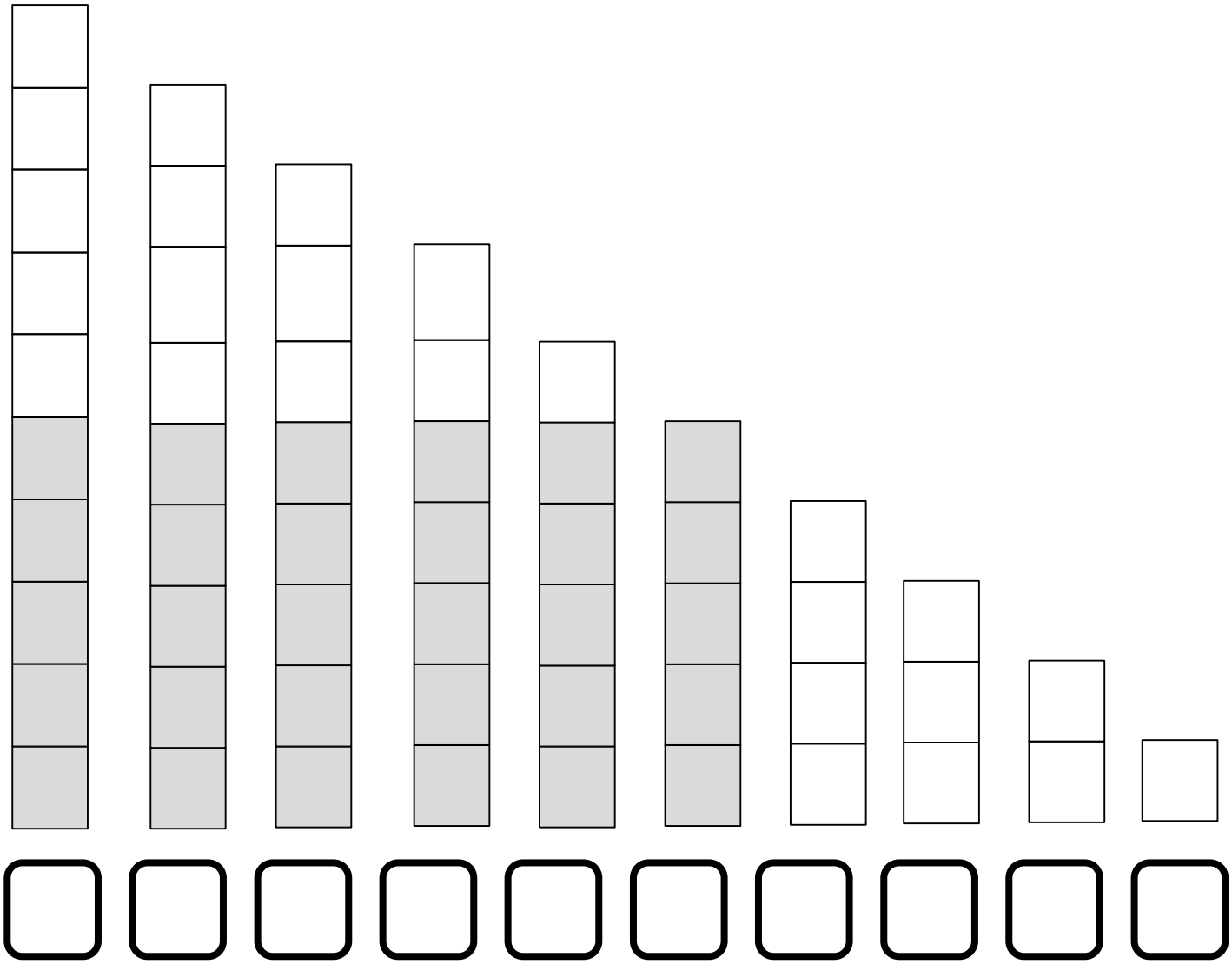

Color the group of 5 gray cubes. Then, count all the cubes in each tower, and write how many. What do you notice?

This work is derived from Eureka Math ™ and licensed by Great Minds. ©2015 Great Minds. eureka-math.org
GK-M1-SE-1.3.0-05.2015

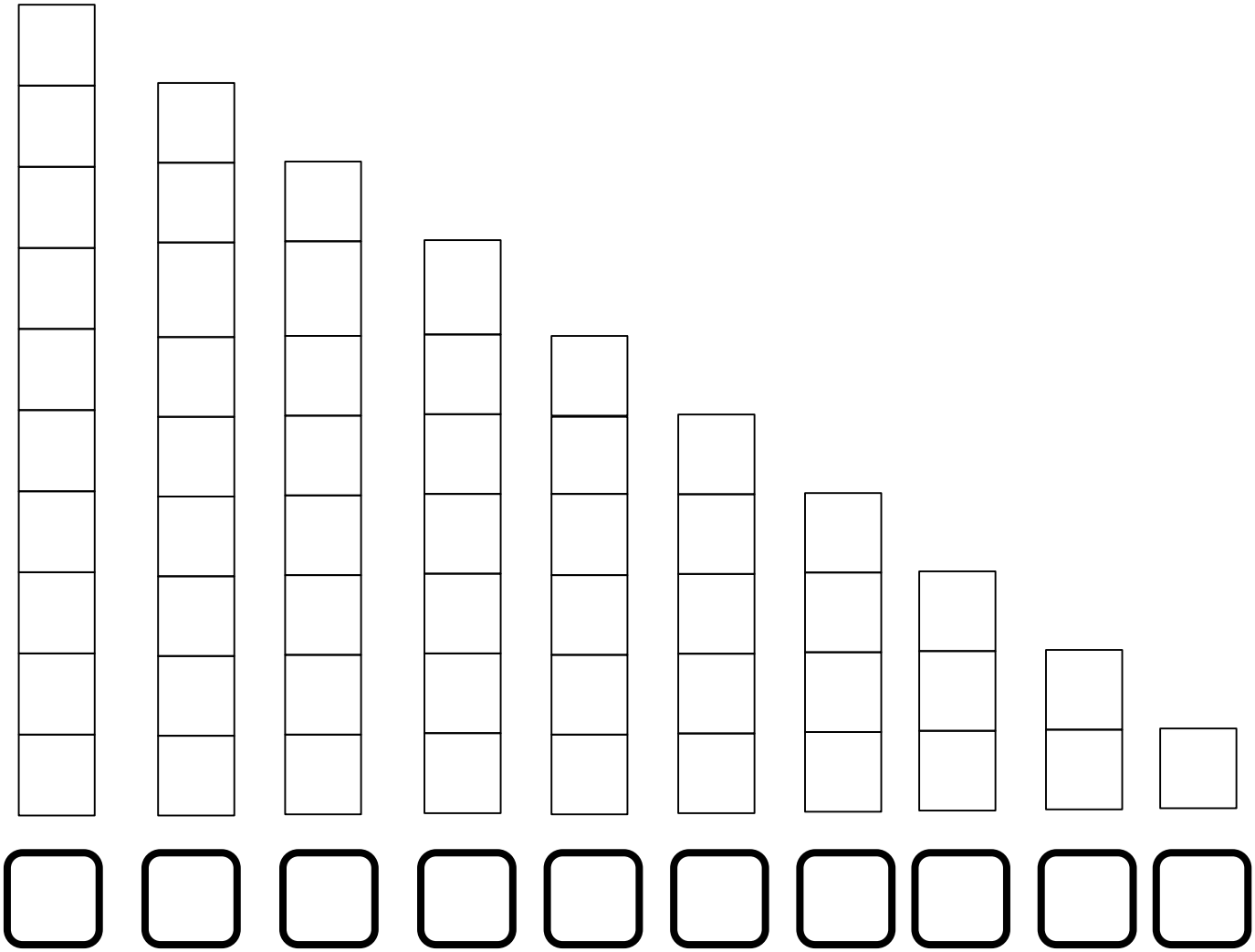

Count the number of cubes in a stair. Cross off the top cube. Use your words to say, "10. One less is nine. 9. One less is eight." Keep going all the way to the bottom of the stairs! Write how many cubes are in the stairs after you cross off the top cube.

This work is derived from Eureka Math ™ and licensed by Great Minds. ©2015 Great Minds. eureka-math.org
GK-M1-SE-1.3.0-05.2015

Name _____ Date _____

Count the objects. Write the number in the first box. Put an X on the shaded object. Count the objects that are left. Write the number that is left in the second box.

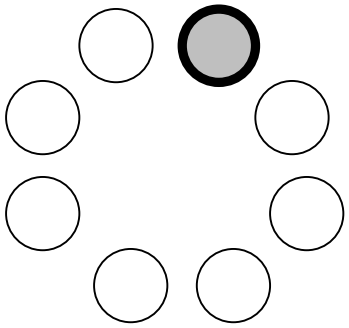

one less is

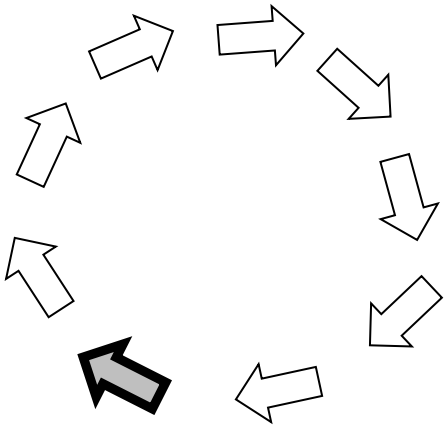

one less is

Count the objects. Write the number. Put an X on one object. Count the objects that are left. Write the number in the second box.

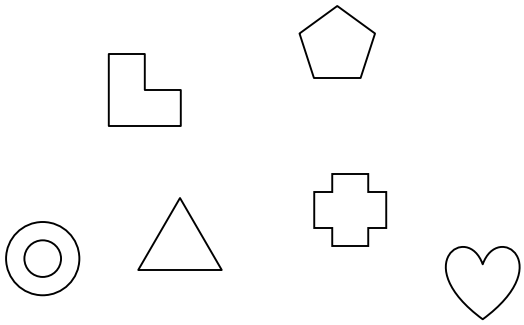

one less is

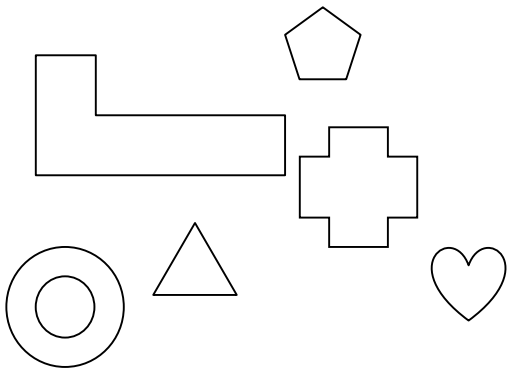

one less is

This work is derived from Eureka Math ™ and licensed by Great Minds. ©2015 Great Minds. eureka-math.org
GK-M1-SE-1.3.0-05.2015

Count and write how many. 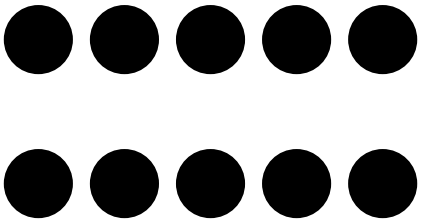	Draw 1 less. Count and write how many.
Count and write how many. 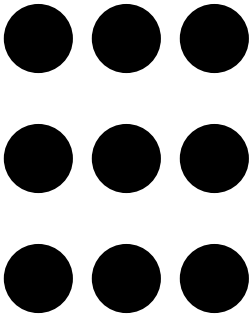	Draw 1 less. Count and write how many.

This work is derived from Eureka Math ™ and licensed by Great Minds. ©2015 Great Minds. eureka-math.org
GK-M1-SE-1.3.0-05.2015

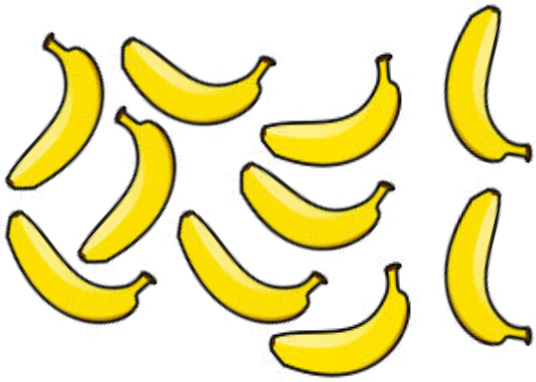

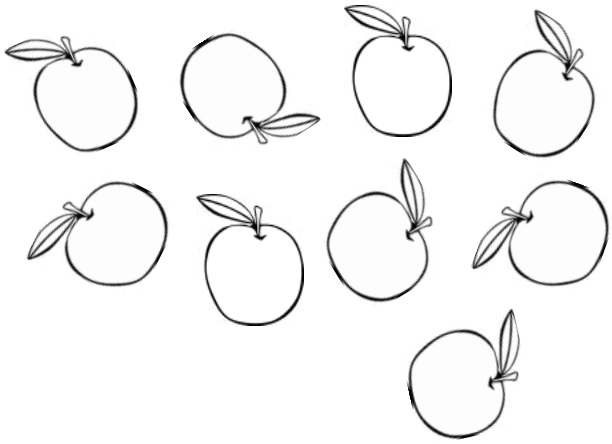

Draw some toys you enjoy.

How many?

Draw some healthy foods.

How many?

This work is derived from Eureka Math ™ and licensed by Great Minds. ©2015 Great Minds. eureka-math.org
GK-M1-SE-1.3.0-05.2015

EUREKA MATH

EUREKA MATH

EUREKA MATH

Video tutorials: http://embarc.online

This work is licensed under a
Creative Commons Attribution-NonCommercial-ShareAlike 3.0 Unported License.