EUREKA MATH PUSD

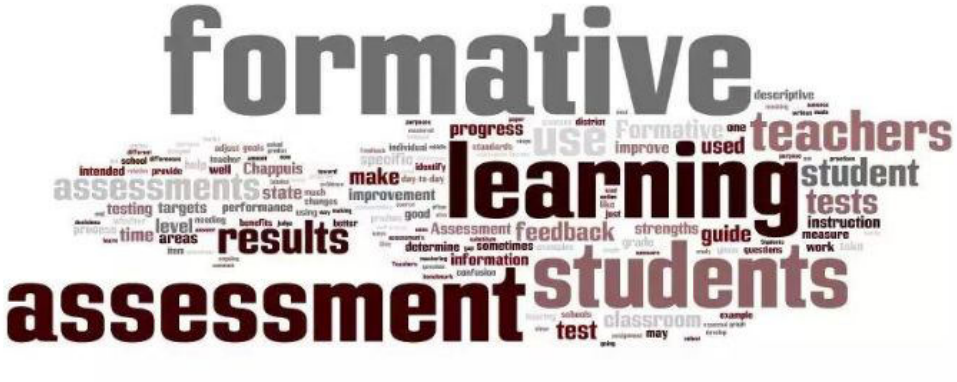

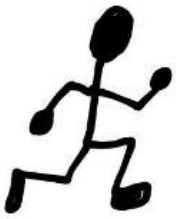

Sprints

GRADE K
MODULE 1

Version 3

Name _____ Date _____

Draw 1 more, and write how many in the box.

	How many?		How many?
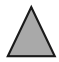		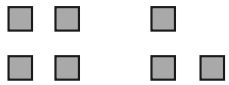	
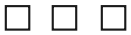		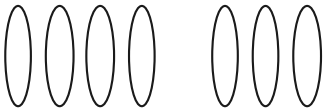	
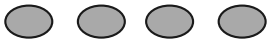		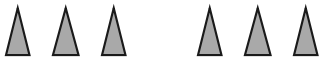	
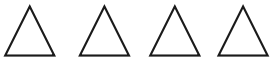		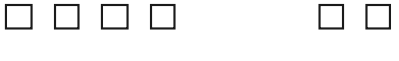	
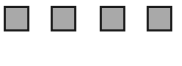		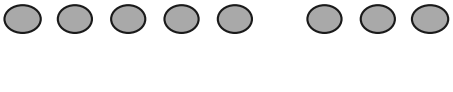	
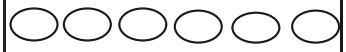		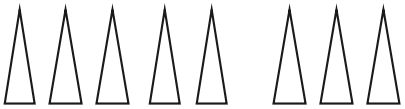	
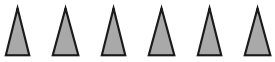		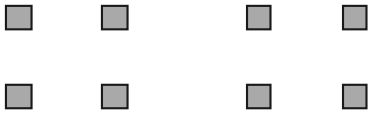	
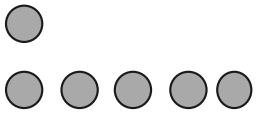		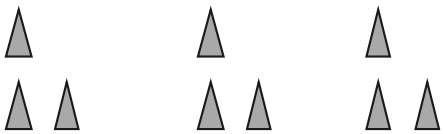	

_____

draw 1 more

©2016 Great Minds. eureka-math.org

Name _____ Date _____

Draw 1 more, and write how many in the box.

	How many?		How many?
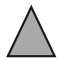		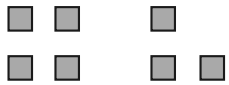	
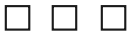		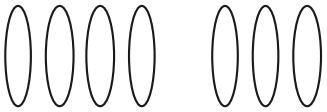	
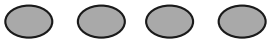		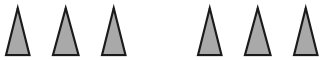	
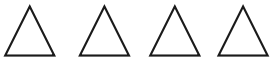		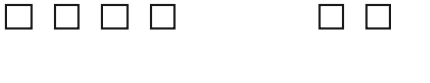	
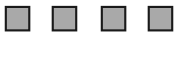		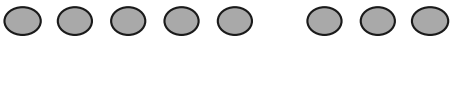	
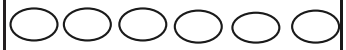		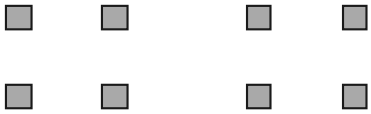	
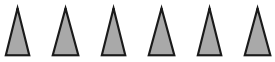		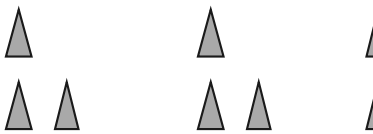	
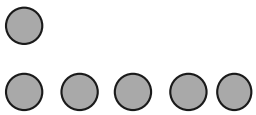			

draw 1 more ; from Lesson 32

©2016 Great Minds. eureka-math.org