engage^ny / Eureka Math

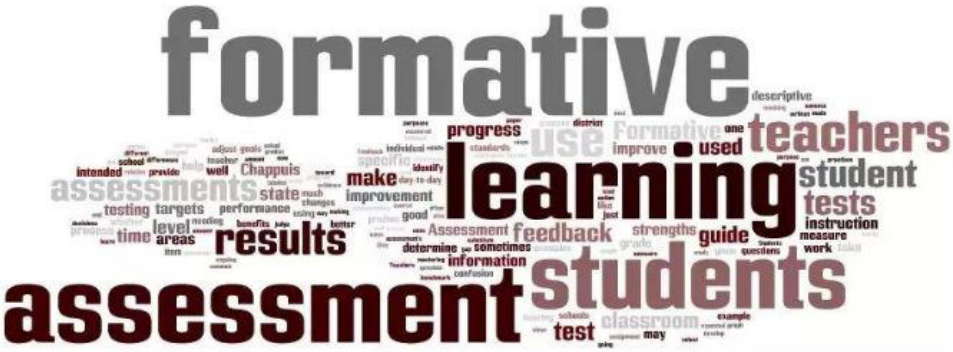

Exit Tickets

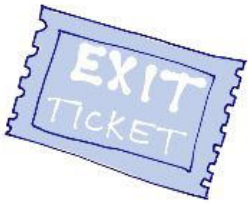

GRADE K
MODULE 1

Version 3

Name _____ Date _____

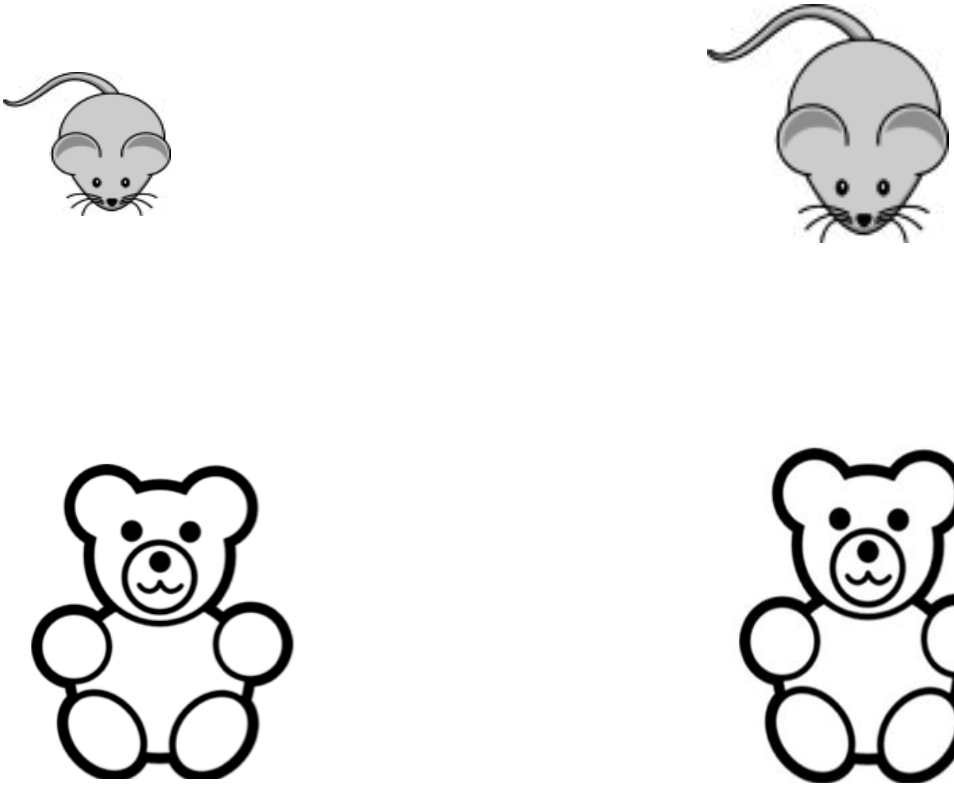

Tell a partner why these are exactly the same or not exactly the same.

This work is derived from Eureka Math ™ and licensed by Great Minds. ©2015 Great Minds. eureka-math.org
GK-M1-TE-B1-1.3.0-05.2015

Name _____ Date _____

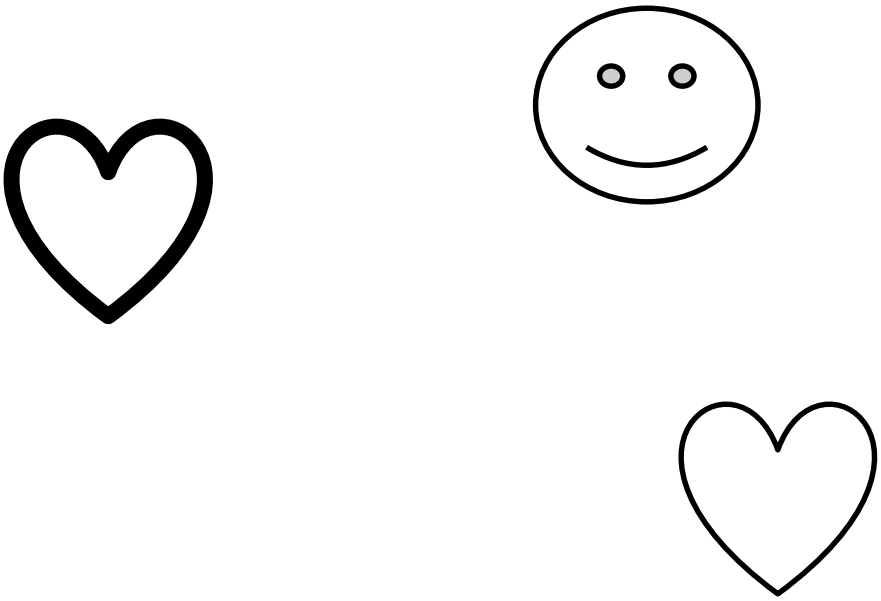

Use your ruler to draw a line between two objects that match.
Use your words. "These are the same, but this one is _____, and this one is _____."

This work is derived from Eureka Math ™ and licensed by Great Minds. ©2015 Great Minds. eureka-math.org
GK-M1-TE-B1-1.3.0-05.2015

Name _____ Date _____

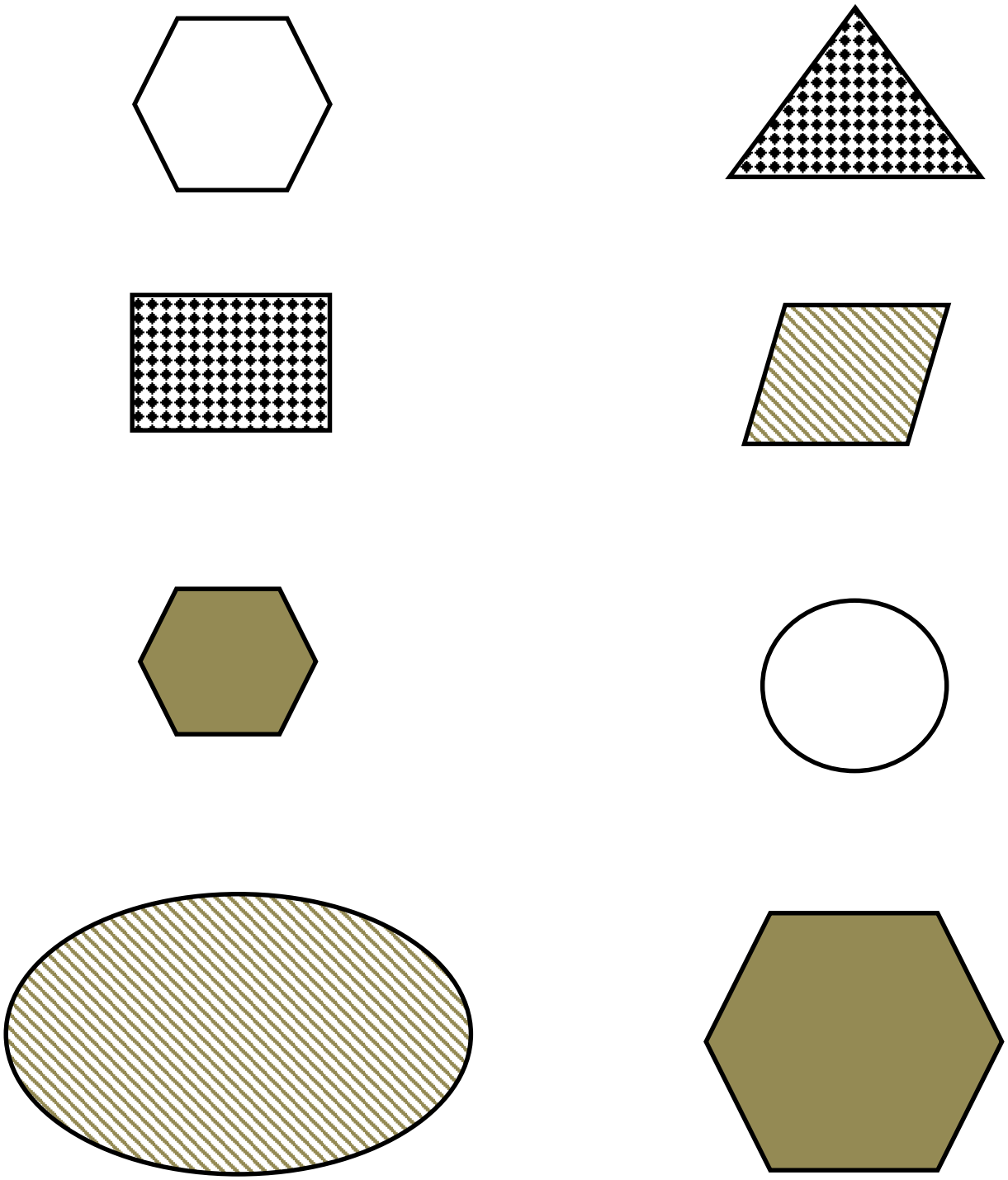

Draw a connecting line between shapes with the same pattern.

This work is derived from Eureka Math ™ and licensed by Great Minds. ©2015 Great Minds. eureka-math.org
GK-M1-TE-B1-1.3.0-05.2015

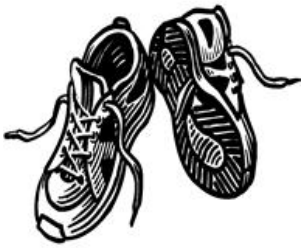

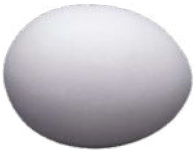

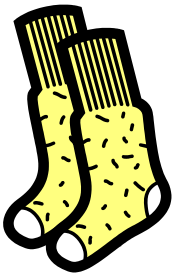

Circle the things that are used together. Explain your choice.

This work is derived from Eureka Math ™ and licensed by Great Minds. ©2015 Great Minds. eureka-math.org
GK-M1-TE-B1-1.3.0-05.2015

Name _____ Date _____

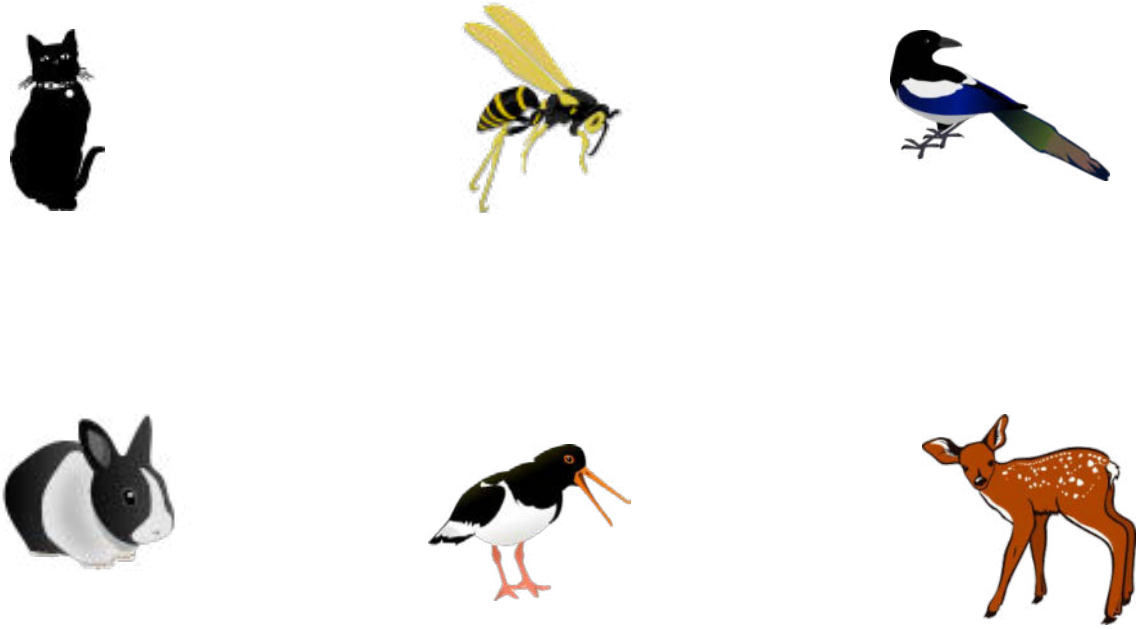

Circle the animals that belong to one group, and underline the animals that belong to the other group.

What is the same about the animals in each group? (Discuss with a friend.)

This work is derived from Eureka Math ™ and licensed by Great Minds. ©2015 Great Minds. eureka-math.org
GK-M1-TE-B1-1.3.0-05.2015

Name _____ Date _____

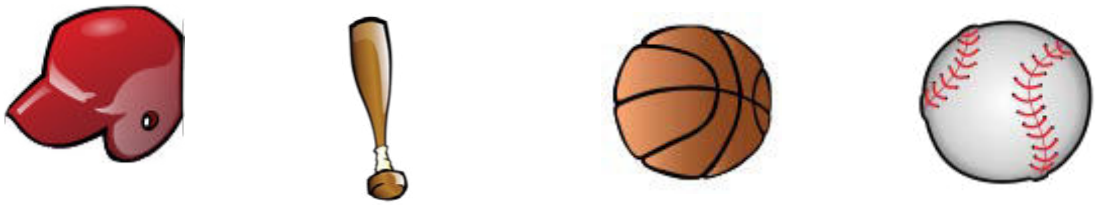

Cross out what doesn't belong. How many are left?

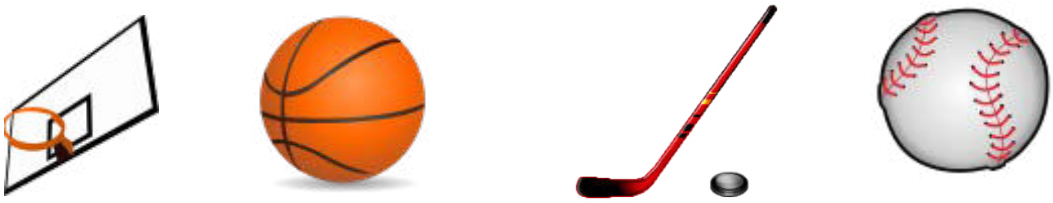

Cross out what doesn't belong. How many are left?

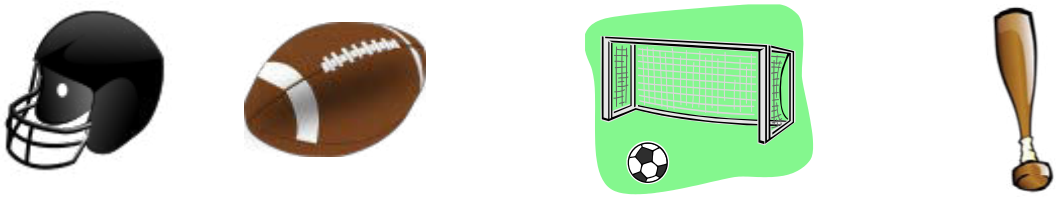

Cross out what doesn't belong. How many are left?

This work is derived from Eureka Math ™ and licensed by Great Minds. ©2015 Great Minds. eureka-math.org
GK-M1-TE-B1-1.3.0-05.2015

Name _____ Date _____

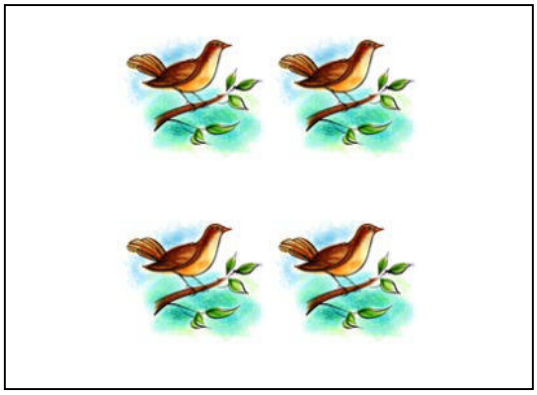

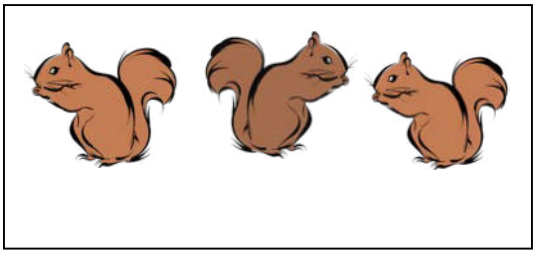

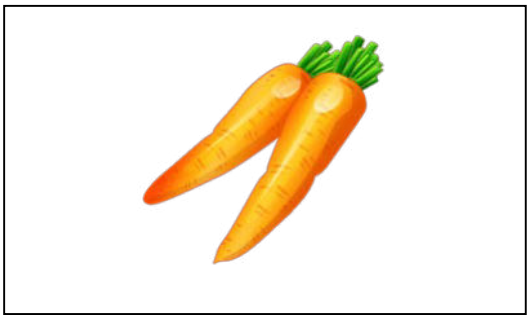

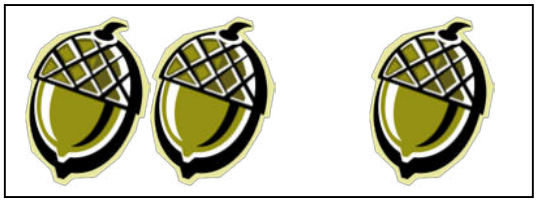

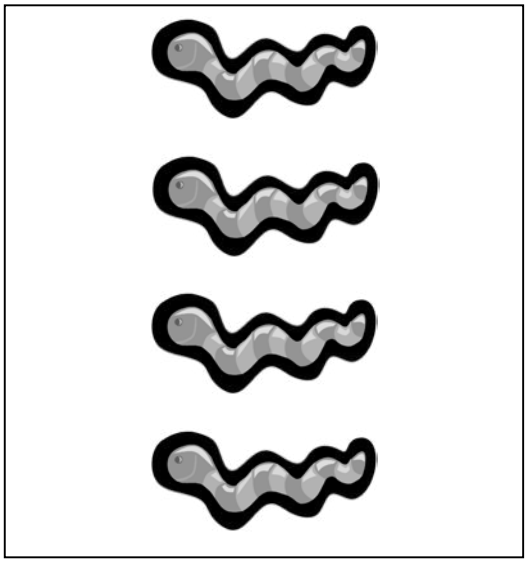

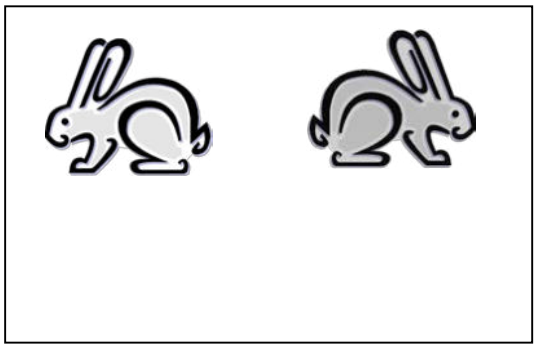

Match the groups that have the same number.

This work is derived from Eureka Math ™ and licensed by Great Minds. ©2015 Great Minds. eureka-math.org
GK-M1-TE-B1-1.3.0-05.2015

Name _____ Date _____

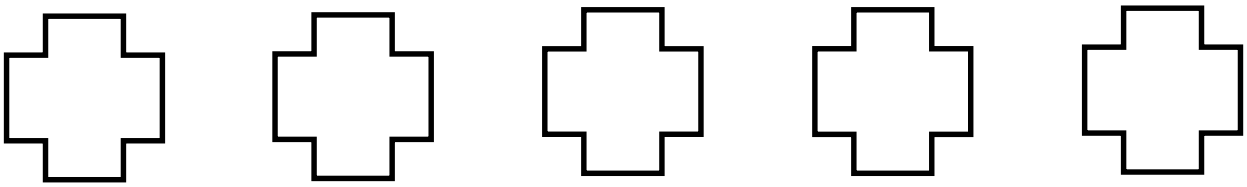

Count the shapes. Color in the box that tells how many there are.

3
4
5

This work is derived from Eureka Math ™ and licensed by Great Minds. ©2015 Great Minds. eureka-math.org
GK-M1-TE-B1-1.3.0-05.2015

Name _____ Date _____

Count. Circle the number that tells how many.

☺ ☺ ☺	1 2 3 4 5
✵ ✵ ✵ ✵	1 2 3 4 5
♡ ♡ ♡ ♡ ♡	1 2 3 4 5
☾ ☾ ☾ ☾	1 2 3 4 5
△ △ △ △ △	1 2 3 4 5
□ □ □ □ □	1 2 3 4 5

This work is derived from Eureka Math ™ and licensed by Great Minds. ©2015 Great Minds. eureka-math.org
GK-M1-TE-B1-1.3.0-05.2015

Name _____ Date _____

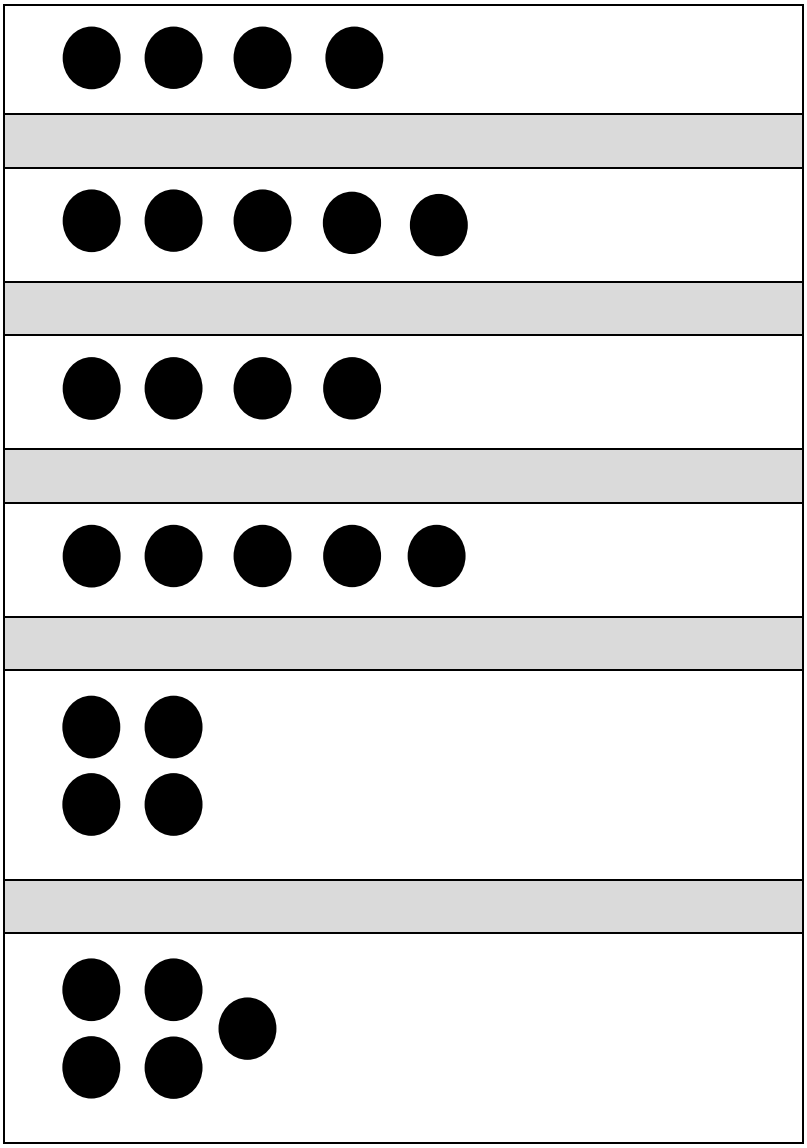

Circle 3 to show the hidden partners.

This work is derived from Eureka Math ™ and licensed by Great Minds. ©2015 Great Minds. eureka-math.org
GK-M1-TE-B1-1.3.0-05.2015

Name _____ Date _____

Count how many. Draw a box around that number. Then, circle a group of 3 dots in each box.

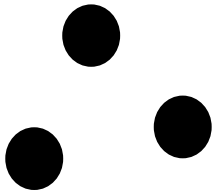 3 4 5	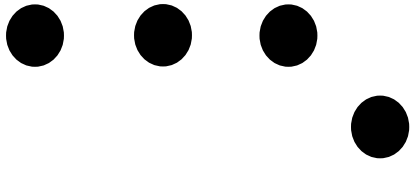 3 4 5
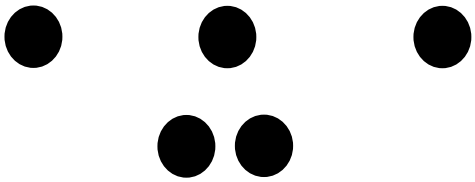 3 4 5	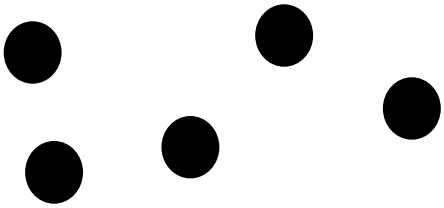 3 4 5
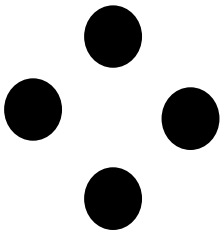 3 4 5	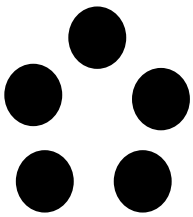 3 4 5

This work is derived from Eureka Math ™ and licensed by Great Minds. ©2015 Great Minds. eureka-math.org
GK-M1-TE-B1-1.3.0-05.2015

Name _____ Date _____

There are 2 green blocks and 1 yellow block. Draw the blocks.

There are 2 + 1 blocks. Count the blocks.

This work is derived from Eureka Math ™ and licensed by Great Minds. ©2015 Great Minds. eureka-math.org
GK-M1-TE-B1-1.3.0-05.2015

Name _____ Date _____

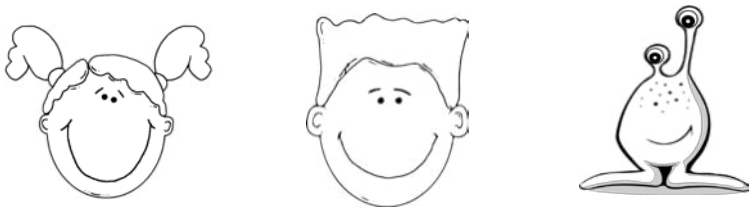

Color in the blocks to show how many girls, boys, and aliens are at your table. Don't forget to count yourself!

This work is derived from Eureka Math ™ and licensed by Great Minds. ©2015 Great Minds. eureka-math.org
GK-M1-TE-B1-1.3.0-05.2015

Name _____ Date _____

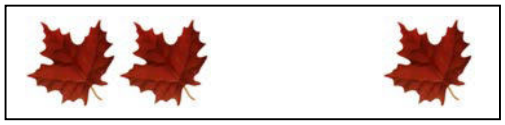

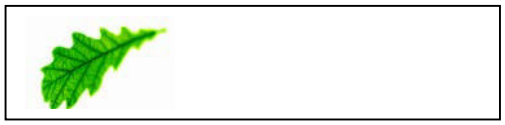

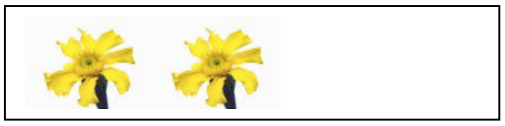

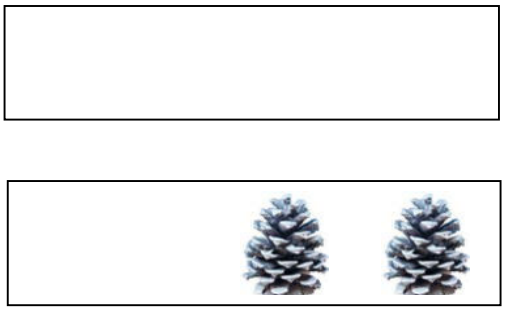

Count the objects. **Write how many.**

Fill in the missing numbers.

1, ____, 3 ____, 1, 2

3, 2, ____ ____, 1, 0

This work is derived from Eureka Math ™ and licensed by Great Minds. ©2015 Great Minds. eureka-math.org
GK-M1-TE-B1-1.3.0-05.2015

Name _____ Date _____

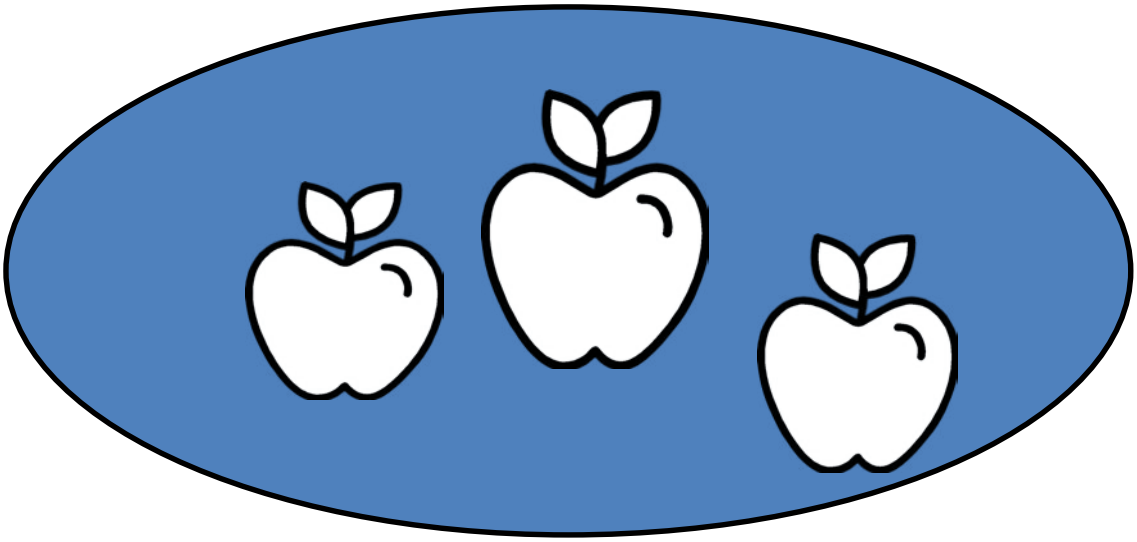

Color the apples to show that 3 = 2 + 1.

How many apples are there altogether? _____

3 is the same as _____ and _____.

3 apples = _____ apples + _____ apple

This work is derived from Eureka Math ™ and licensed by Great Minds. ©2015 Great Minds. eureka-math.org
GK-M1-TE-B1-1.3.0-05.2015

Name _____ Date _____

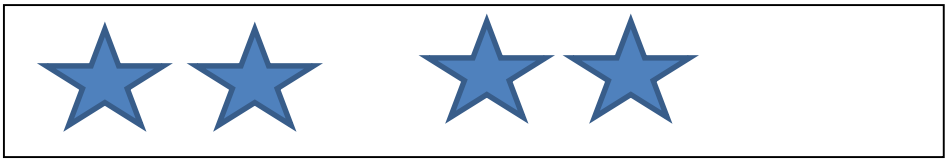

How many?

_____

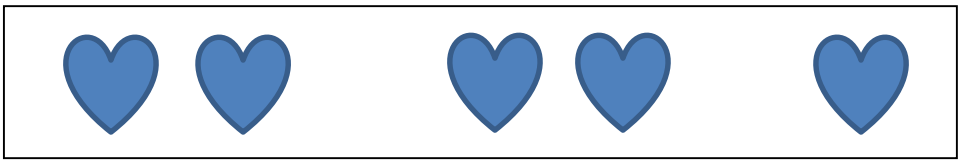

How many?

_____

Are there more 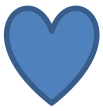 or 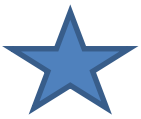 ? Circle the shape that has more.

Write the missing numbers:

1, 2, 3, _____, _____

This work is derived from Eureka Math ™ and licensed by Great Minds. ©2015 Great Minds. eureka-math.org
GK-M1-TE-B1-1.3.0-05.2015

Name _____ Date _____

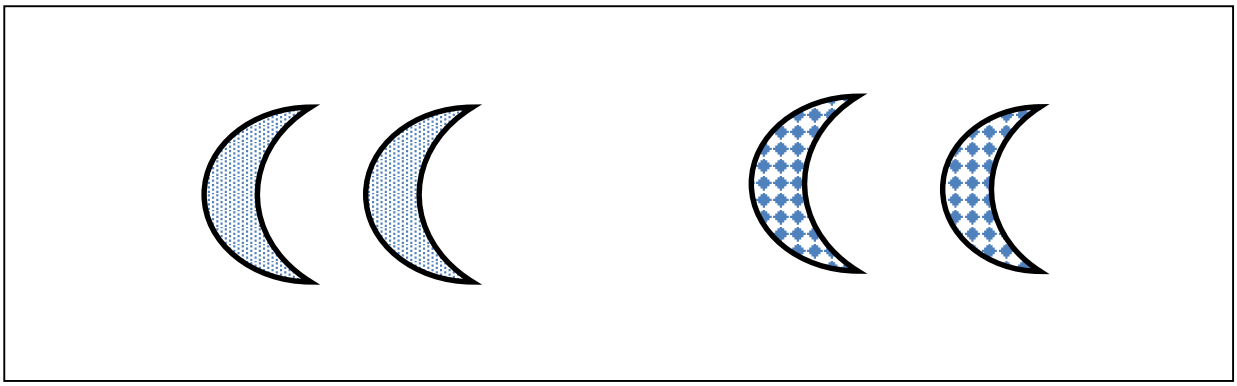

How many 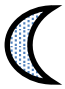 ? _____ How many 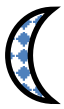 ? _____

How many altogether? _____

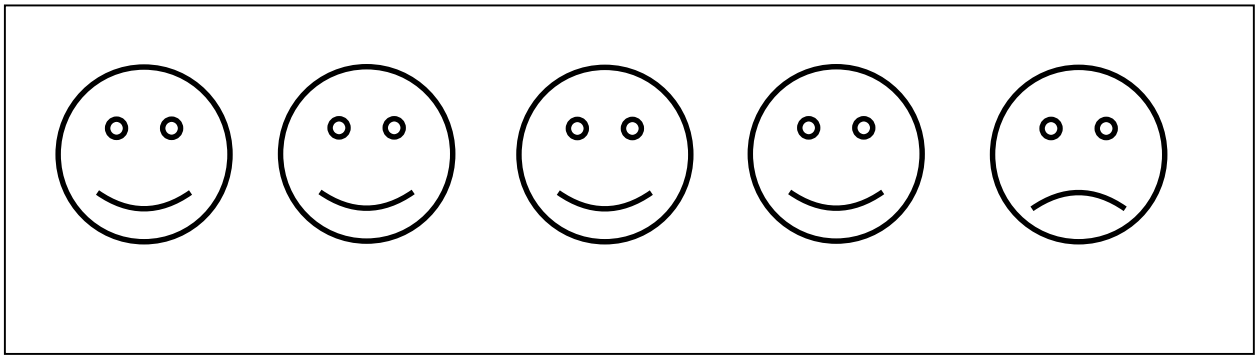

How many 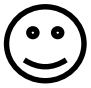 ? _____ How many 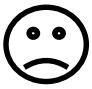 ? _____

How many altogether? _____

This work is derived from Eureka Math ™ and licensed by Great Minds. ©2015 Great Minds. eureka-math.org
GK-M1-TE-B1-1.3.0-05.2015

Name _____ Date _____

Fill in the missing numbers on the cards.

0	1		3		5	6

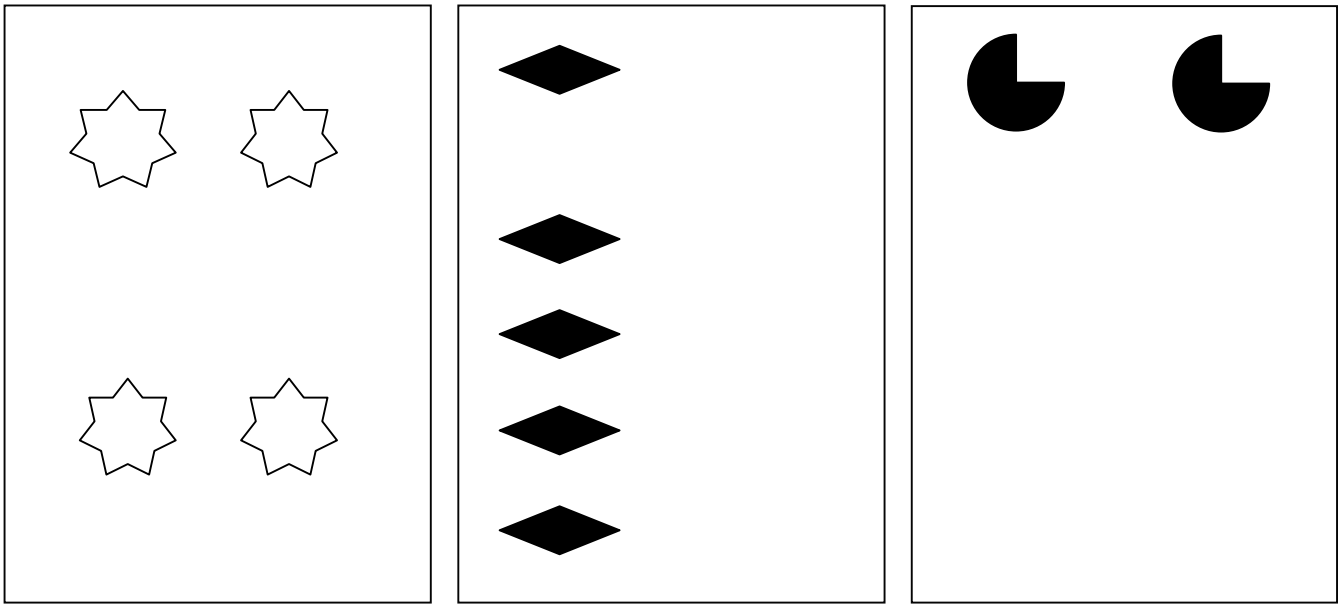

Count. Write how many in the box.

This work is derived from Eureka Math ™ and licensed by Great Minds. ©2015 Great Minds. eureka-math.org
GK-M1-TE-B1-1.3.0-05.2015

Name _____ Date _____

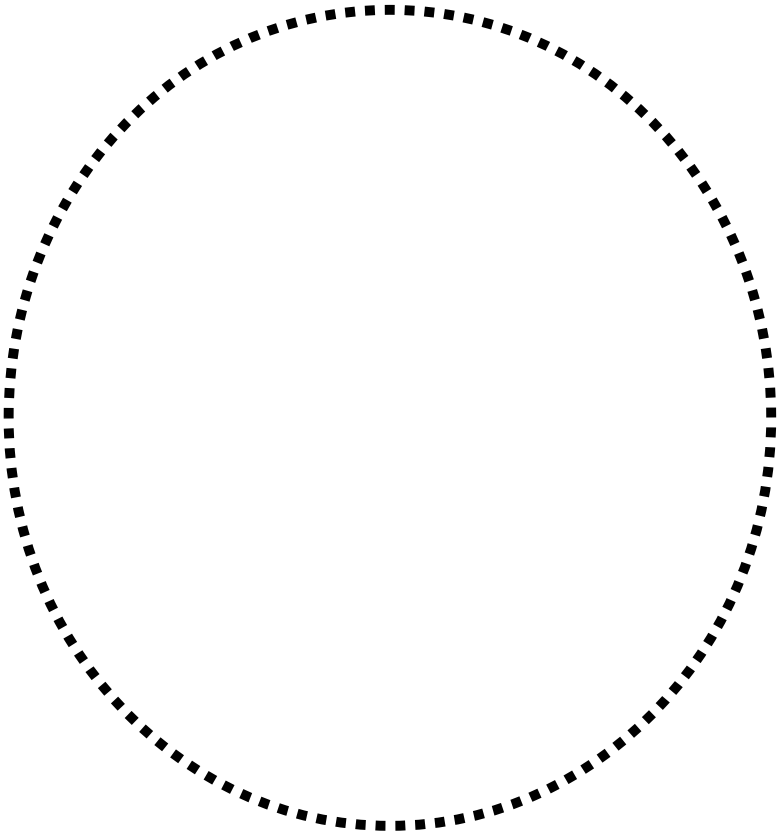

Draw 6 beads on this magic necklace.

Fill in the missing numbers.

_____, 2, _____, _____, 5, _____

This work is derived from Eureka Math ™ and licensed by Great Minds. ©2015 Great Minds. eureka-math.org
GK-M1-TE-B1-1.3.0-05.2015

Name _____ Date _____

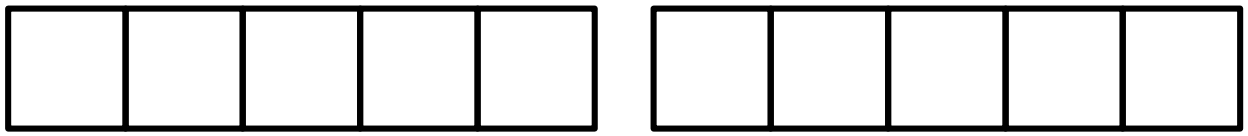

Color 5 squares on the 5-group card. Then, color 2 squares on the other 5-group card.

Count how many squares you colored.

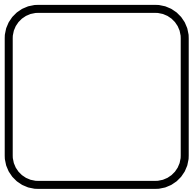

Write the numeral in the box.

Answer my riddle. 7 is 5 and _____ more.

This work is derived from Eureka Math ™ and licensed by Great Minds. ©2015 Great Minds. eureka-math.org
GK-M1-TE-B1-1.3.0-05.2015

Name _____ Date _____

Make a necklace. Draw 7 beads around the circle.

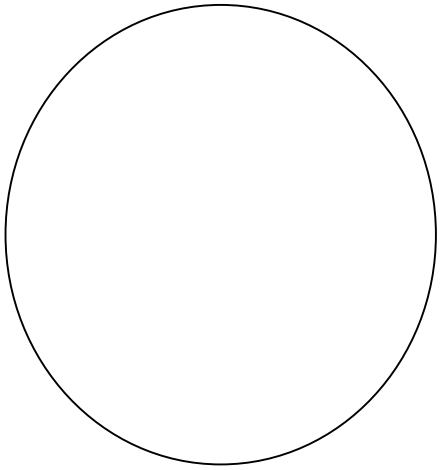

Color 7 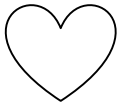 hearts.

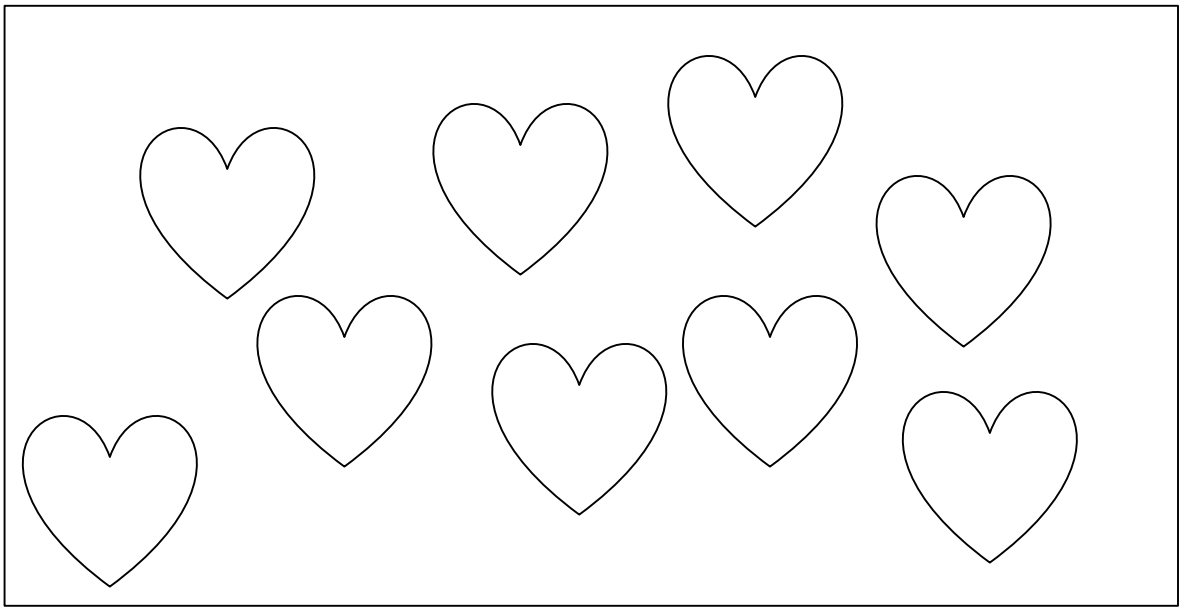

This work is derived from Eureka Math ™ and licensed by Great Minds. ©2015 Great Minds. eureka-math.org
GK-M1-TE-B1-1.3.0-05.2015

Name _____ Date _____

Color 4 squares red and 4 squares blue. Count all the squares. Write how many in the box.

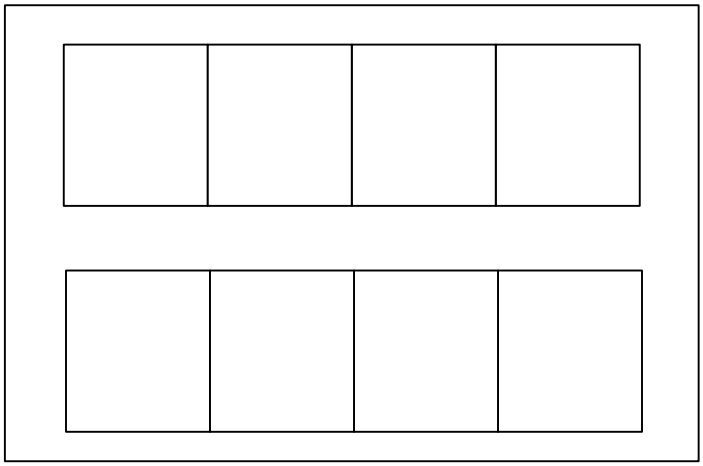

Color 6 squares red and 2 squares blue. Write the number of squares in the box.

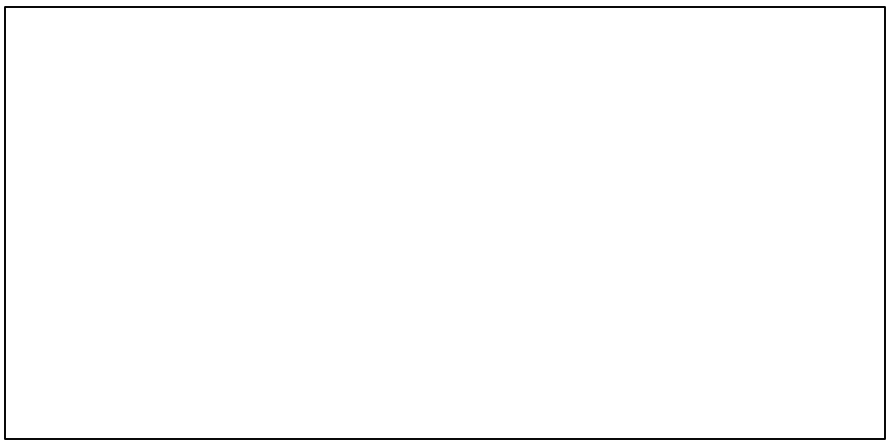

This work is derived from Eureka Math ™ and licensed by Great Minds. ©2015 Great Minds. eureka-math.org
GK-M1-TE-B1-1.3.0-05.2015

Name _____ Date _____

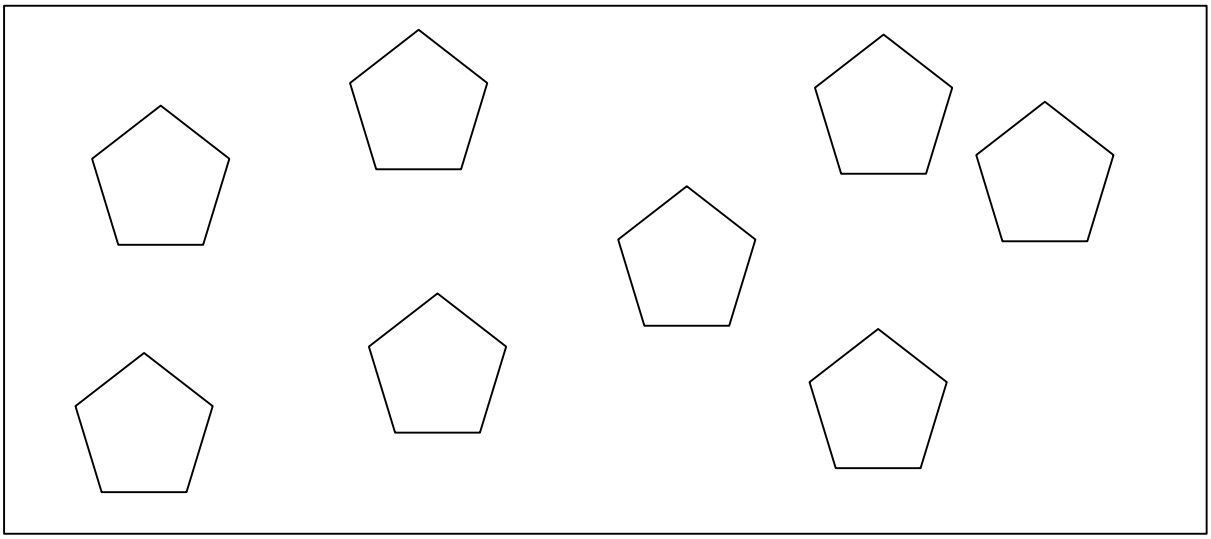

Count. Write the number in the box.
Draw a line to show your counting path.

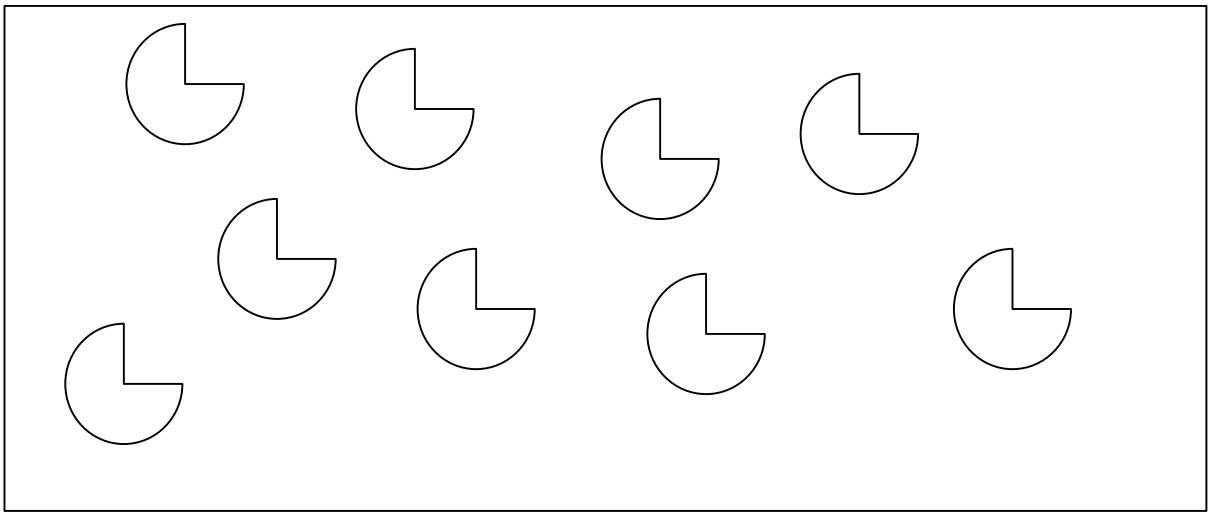

Color 8.

Draw a line to show your counting path.

This work is derived from Eureka Math ™ and licensed by Great Minds. ©2015 Great Minds. eureka-math.org
GK-M1-TE-B1-1.3.0-05.2015

Name _____ Date _____

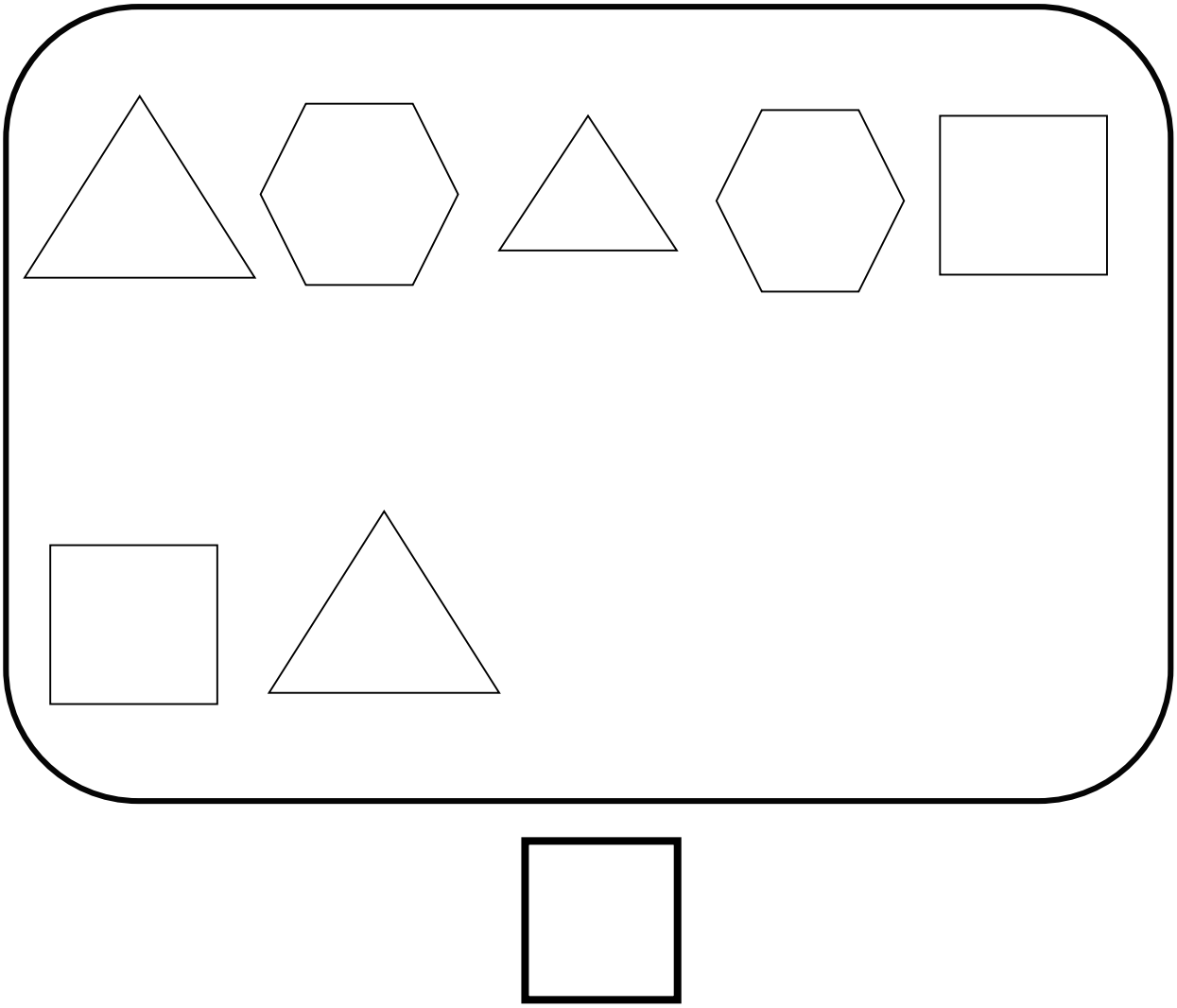

Color 5 shapes. Count how many shapes in all. Write the number in the box.

This work is derived from Eureka Math ™ and licensed by Great Minds. ©2015 Great Minds. eureka-math.org
GK-M1-TE-B1-1.3.0-05.2015

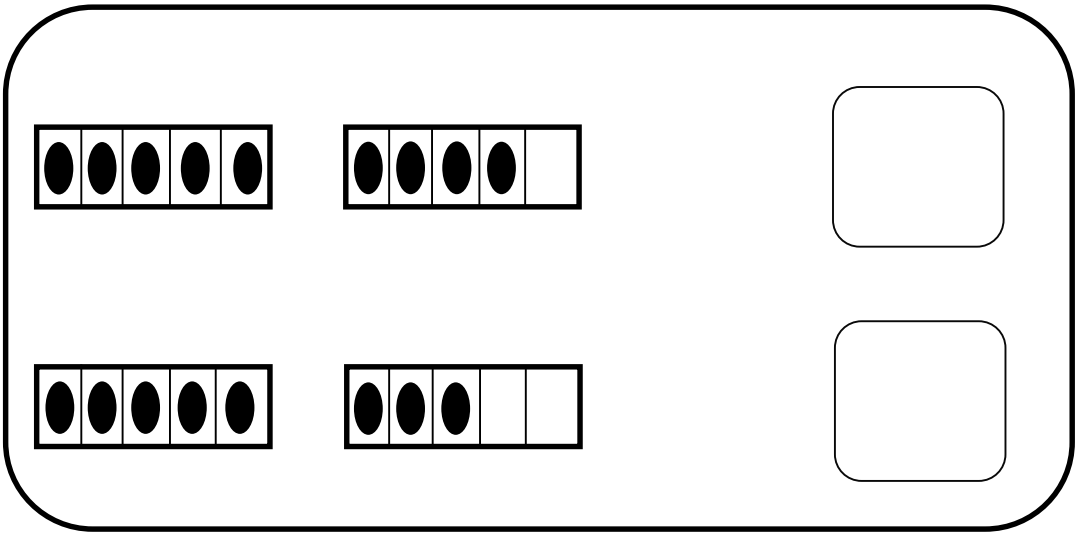

Count how many dots. Write the number in the box.

This work is derived from Eureka Math ™ and licensed by Great Minds. ©2015 Great Minds. eureka-math.org
GK-M1-TE-B1-1.3.0-05.2015

Name _____ Date _____

Color 9 shapes.

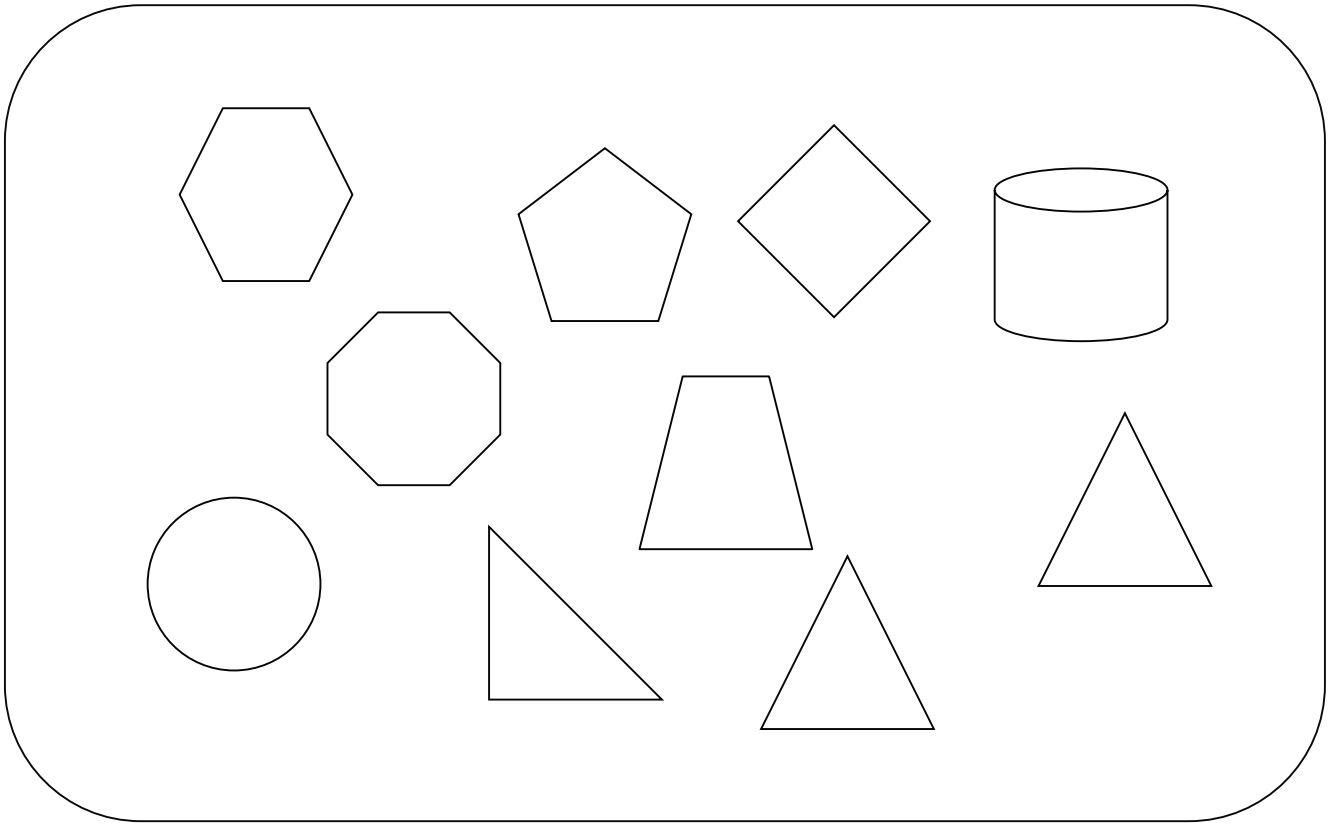

Draw 9 beans on the plate.

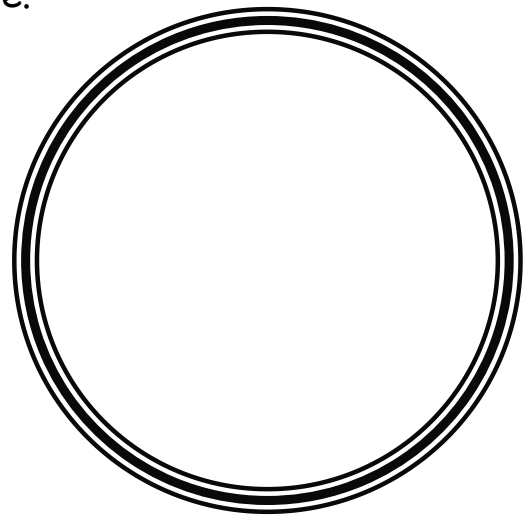

This work is derived from Eureka Math ™ and licensed by Great Minds. ©2015 Great Minds. eureka-math.org
GK-M1-TE-B1-1.3.0-05.2015

Name _____ Date _____

Draw 5 more circles. How many are there now? Write how many in the box.

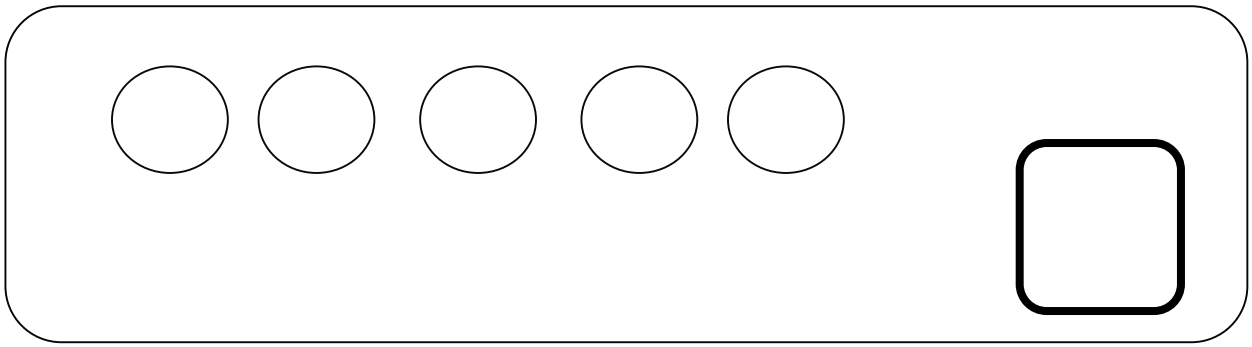

Color 5 blocks blue. Color 5 blocks green. Write how many in the box.

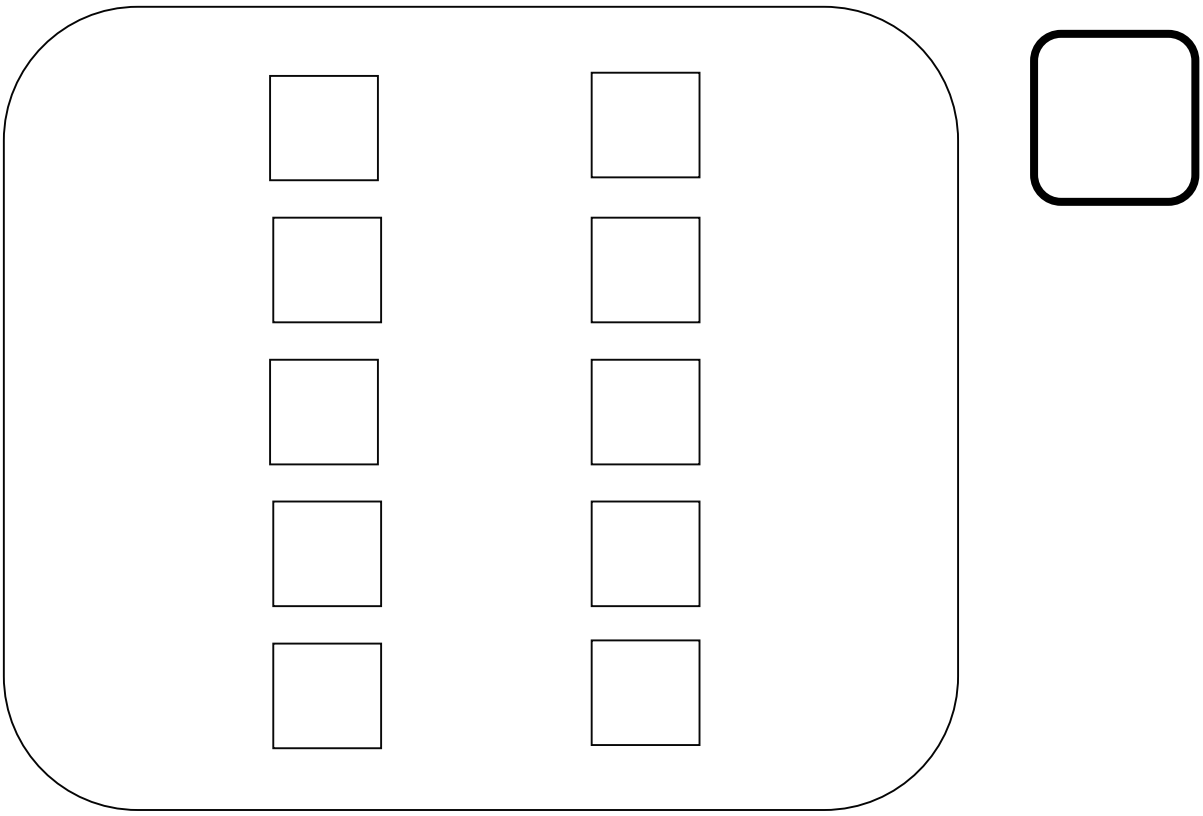

This work is derived from Eureka Math ™ and licensed by Great Minds. ©2015 Great Minds. eureka-math.org
GK-M1-TE-B1-1.3.0-05.2015

Name _____ Date _____

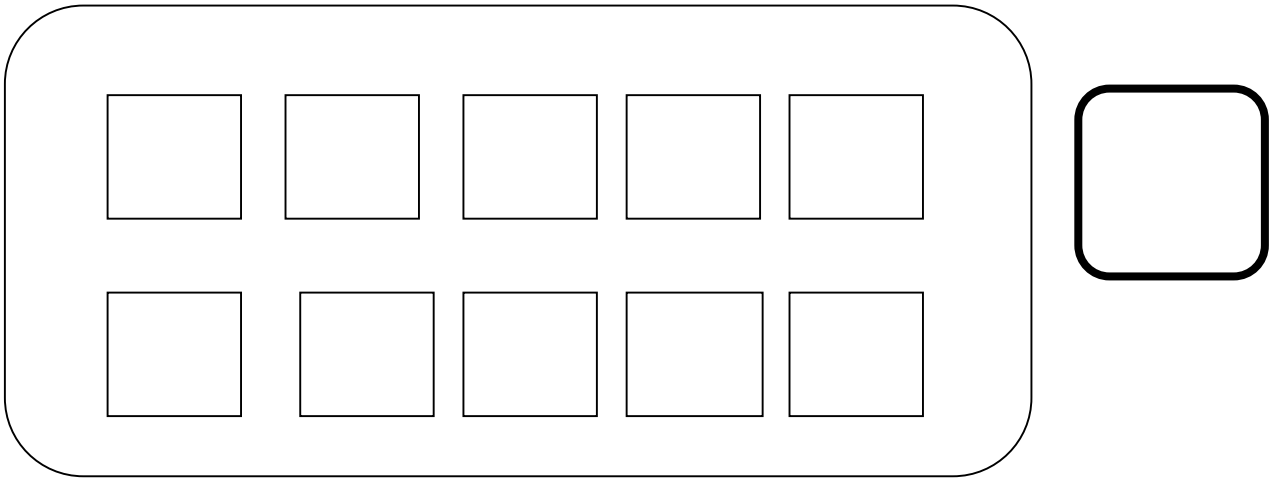

Color 5 blocks red and 5 blocks green. How many blocks? Write how many in the box.

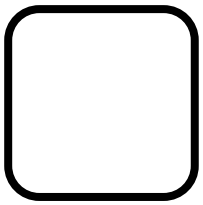

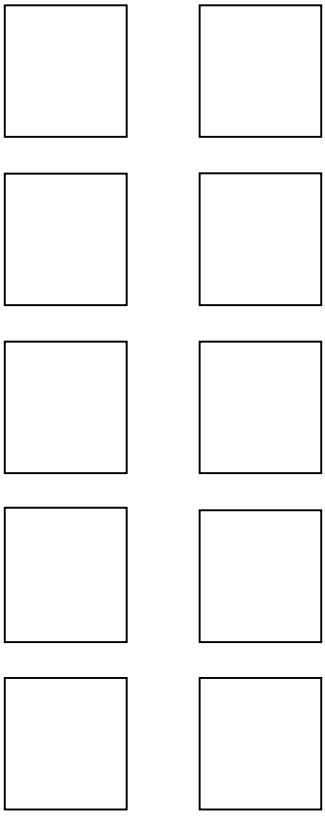

Color 5 blocks brown and 5 blocks yellow.
How many blocks?

Write how many in the box.

This work is derived from Eureka Math ™ and licensed by Great Minds. ©2015 Great Minds. eureka-math.org
GK-M1-TE-B1-1.3.0-05.2015

Name _____ Date _____

Draw 10 beads on the bracelet.

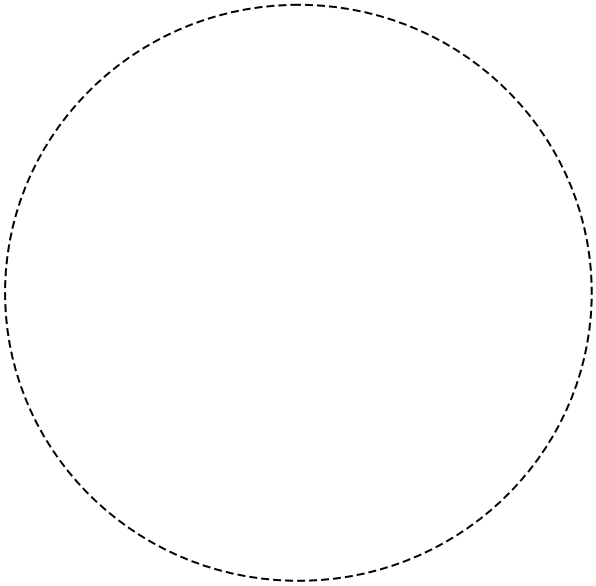

Count and write the numbers 1 to 10 in the 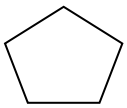 . Write how many in the box.

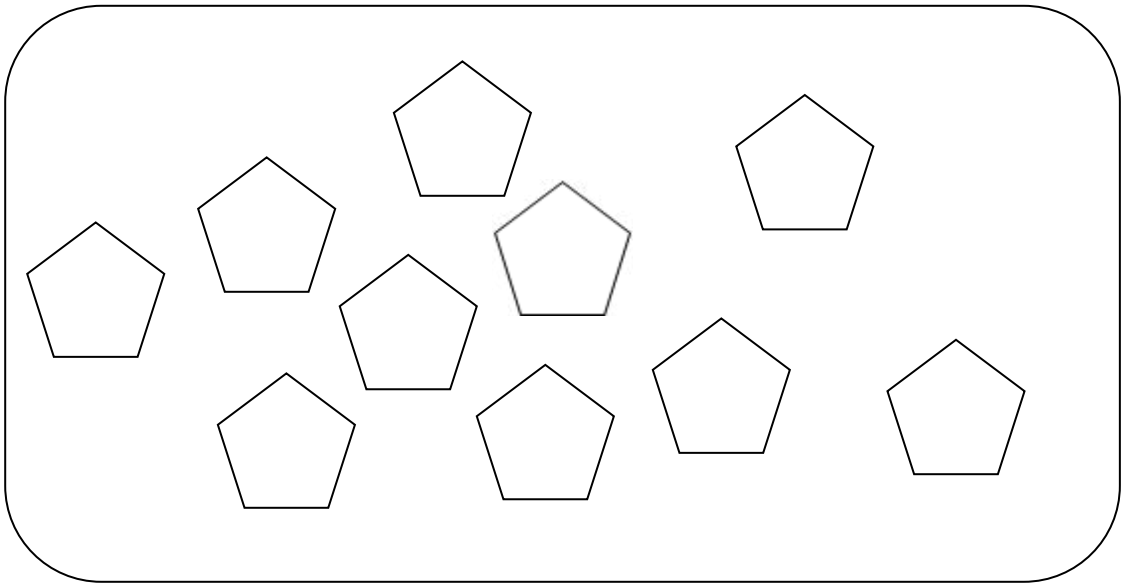

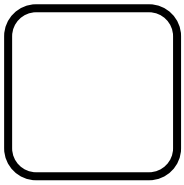

This work is derived from Eureka Math ™ and licensed by Great Minds. ©2015 Great Minds. eureka-math.org
GK-M1-TE-B1-1.3.0-05.2015

Name _____ Date _____

How many 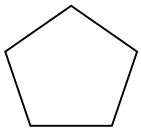 ? Write how many in the box.

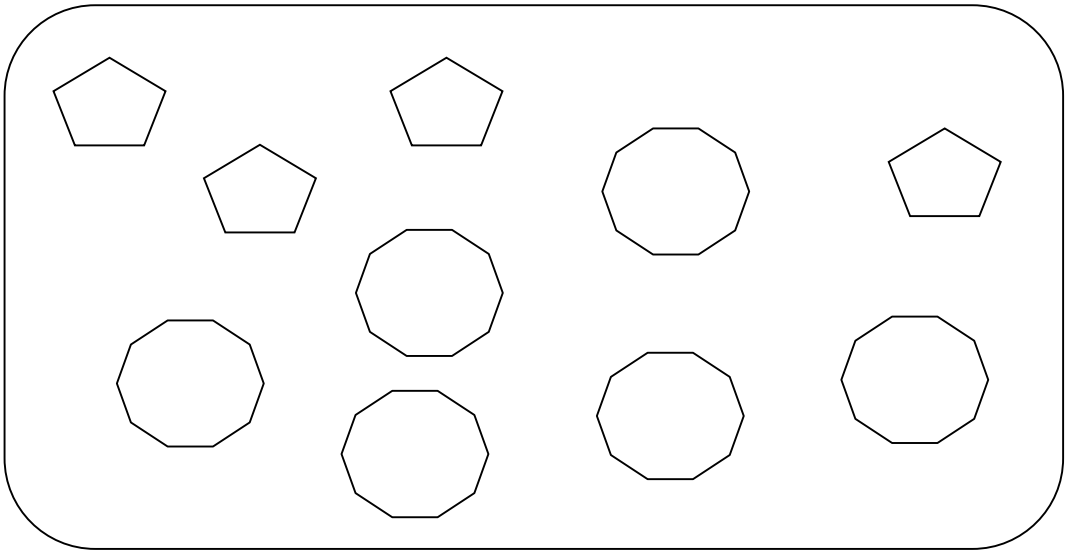

Draw 6 circles. Draw 4 triangles.

How many shapes did you draw? Write how many in the box.

This work is derived from Eureka Math ™ and licensed by Great Minds. ©2015 Great Minds. eureka-math.org
GK-M1-TE-B1-1.3.0-05.2015

Name _____ Date _____

Fill in the missing numbers.

1	2			5

6		8	9	

This work is derived from Eureka Math ™ and licensed by Great Minds. ©2015 Great Minds. eureka-math.org
GK-M1-TE-B1-1.3.0-05.2015

Name _____ Date _____

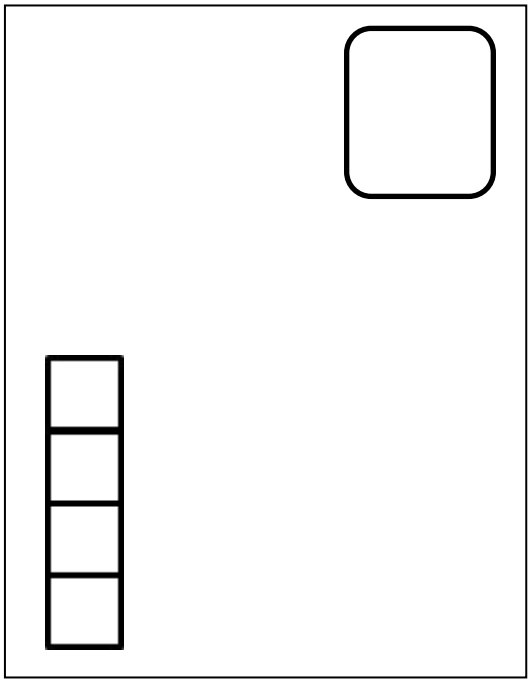

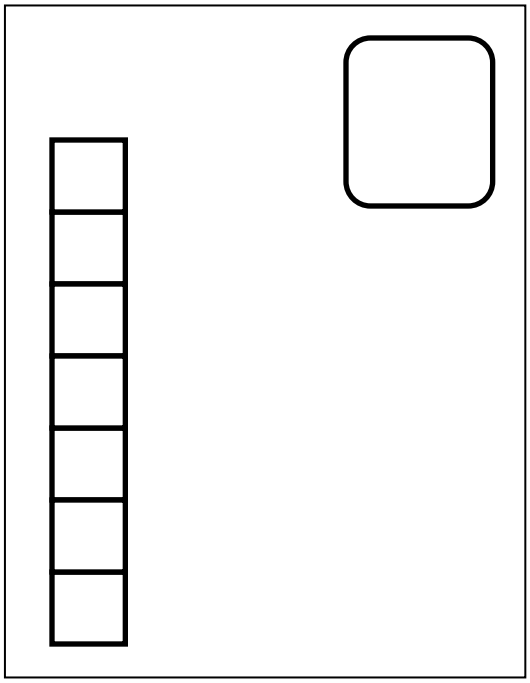

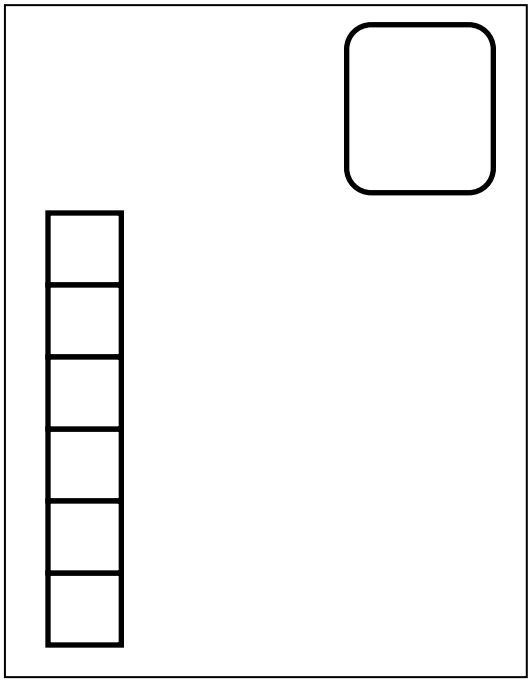

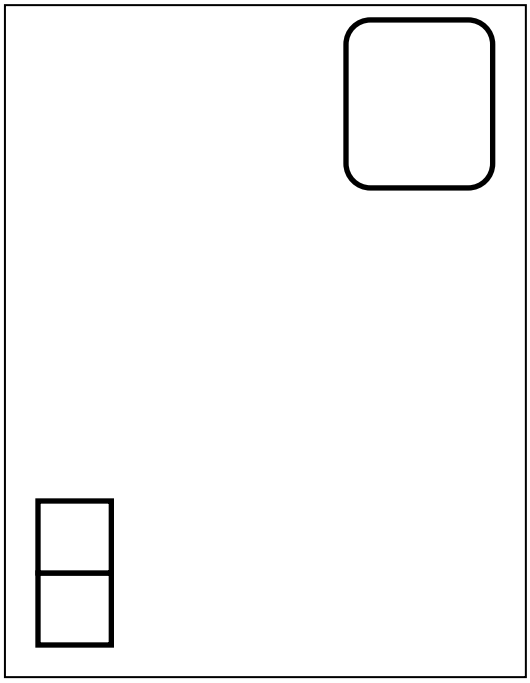

Draw a stair that shows 1 more, and write the new number in the box.

This work is derived from Eureka Math ™ and licensed by Great Minds. ©2015 Great Minds. eureka-math.org
GK-M1-TE-B1-1.3.0-05.2015

Name _____ Date _____

Color the stars blue. Draw 1 more star. Color it blue, and write how many.

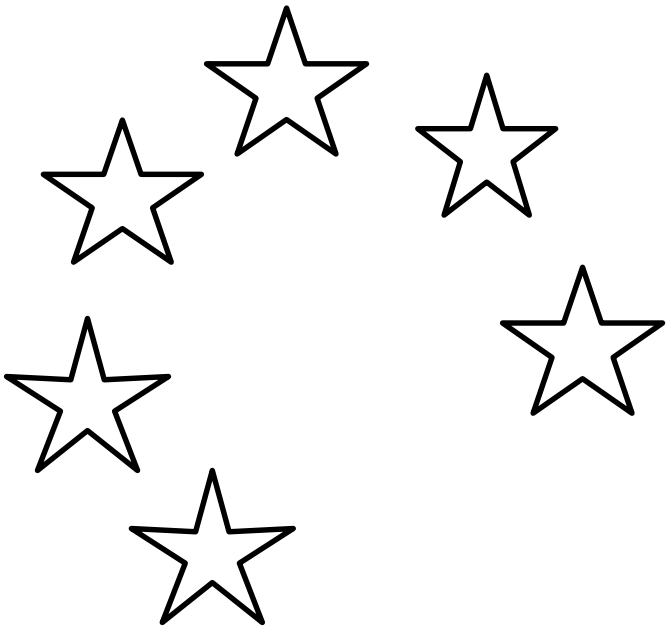

Color the happy faces red. Draw 1 more happy face. Color it red, and write how many.

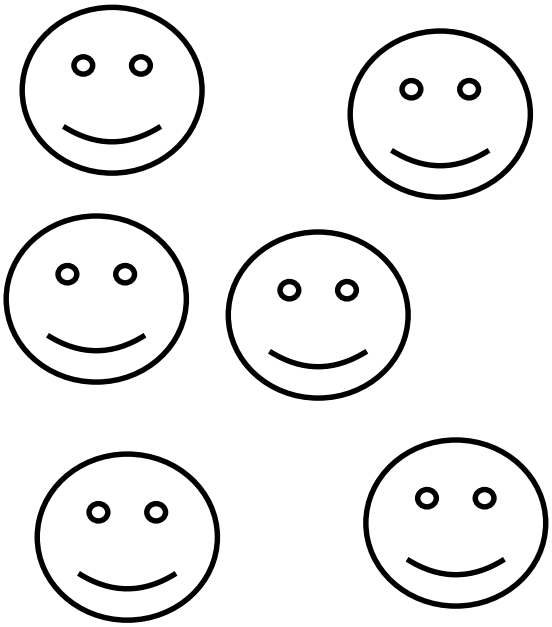

This work is derived from Eureka Math ™ and licensed by Great Minds. ©2015 Great Minds. eureka-math.org
GK-M1-TE-B1-1.3.0-05.2015

Name _____ Date _____

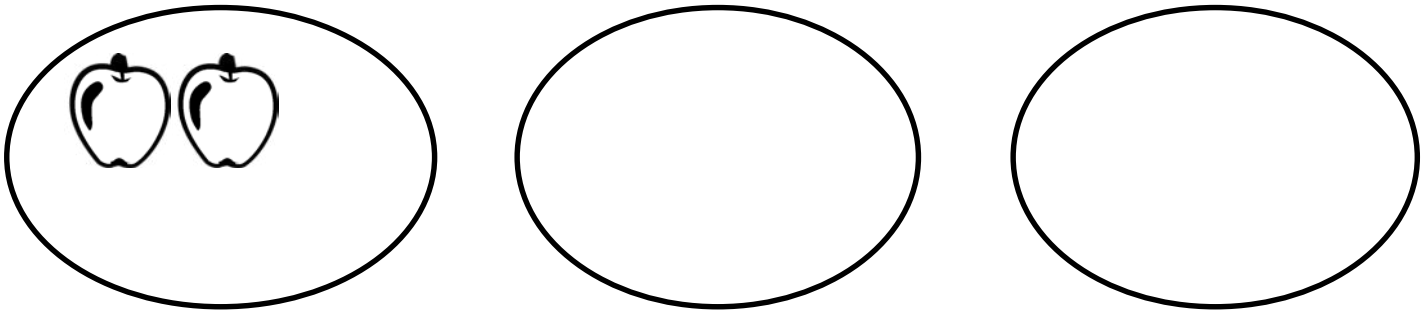

Write the missing numbers.

3, _____, _____, 6, 7, _____, _____, _____

Draw 1 more apple each time.

This work is derived from Eureka Math ™ and licensed by Great Minds. ©2015 Great Minds. eureka-math.org
GK-M1-TE-B1-1.3.0-05.2015

Name _____ Date _____

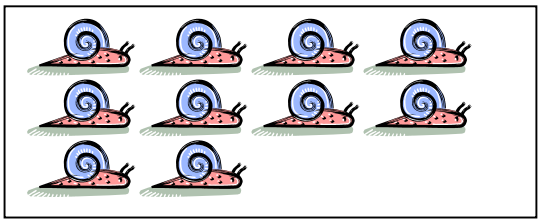

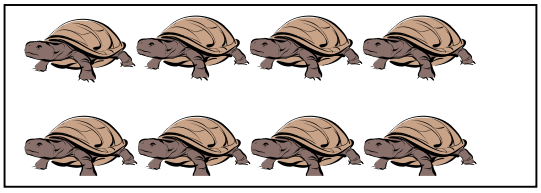

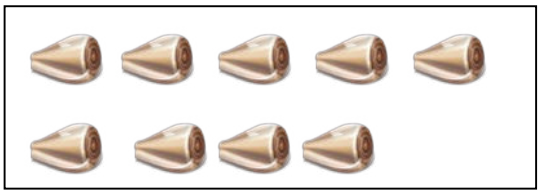

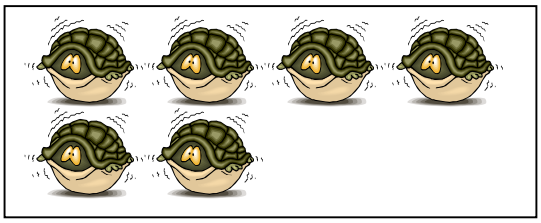

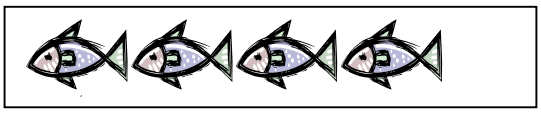

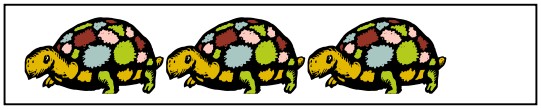

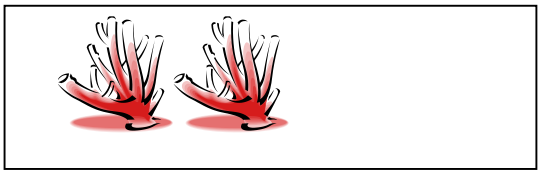

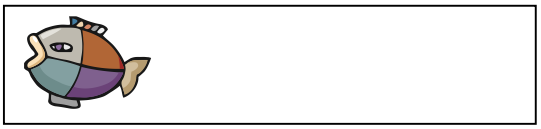

Draw a line to match the picture to its number.

8

6

9

10

7

1

4

2

3

5

This work is derived from Eureka Math ™ and licensed by Great Minds. ©2015 Great Minds. eureka-math.org
GK-M1-TE-B1-1.3.0-05.2015

Name _____ Date _____

Count and write the number of apples. Color only the group of apples that is 1 less.

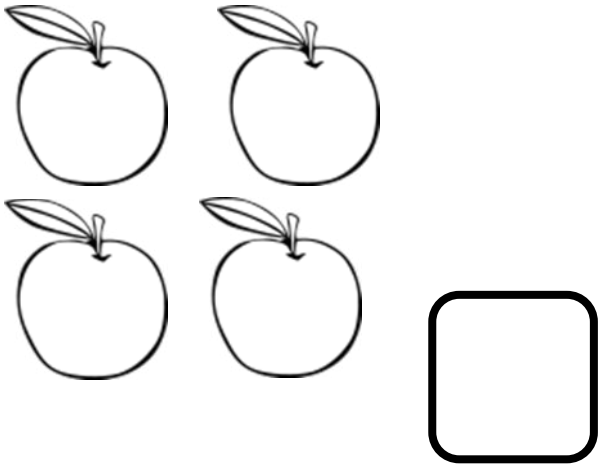

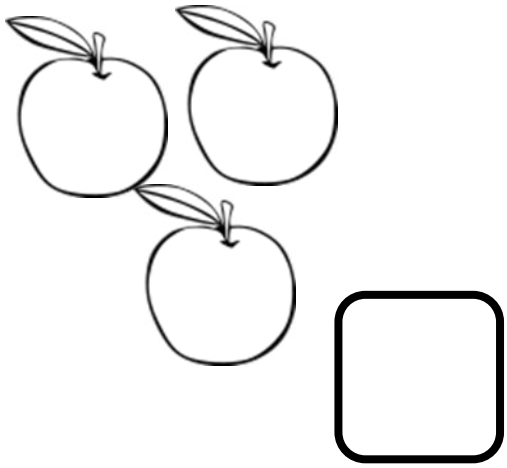

Count and write the number of hearts. Color only the group of hearts that is 1 less.

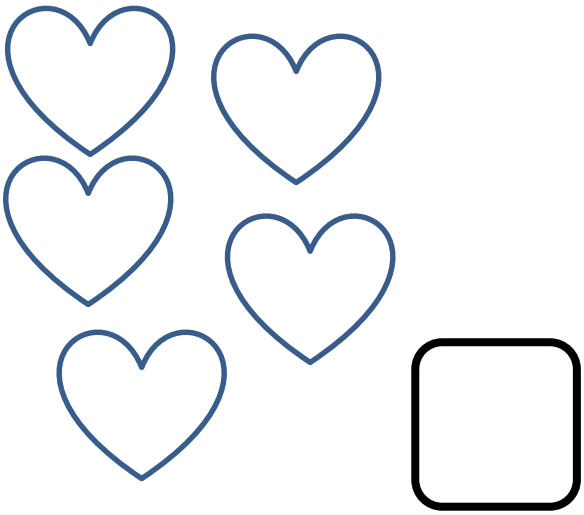

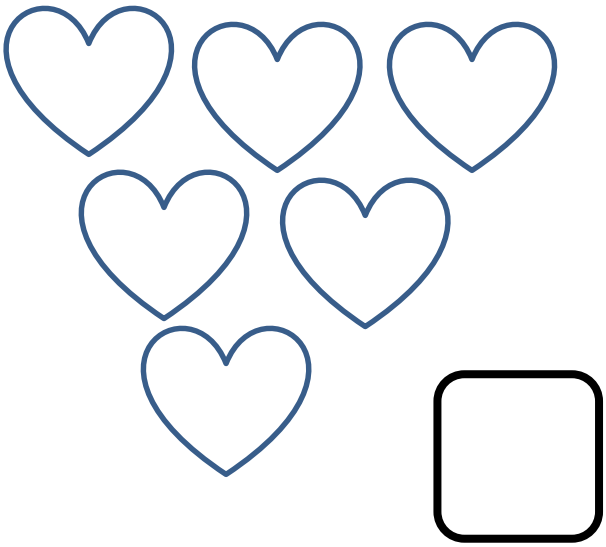

This work is derived from Eureka Math ™ and licensed by Great Minds. ©2015 Great Minds. eureka-math.org
GK-M1-TE-B1-1.3.0-05.2015

Name _____ Date _____

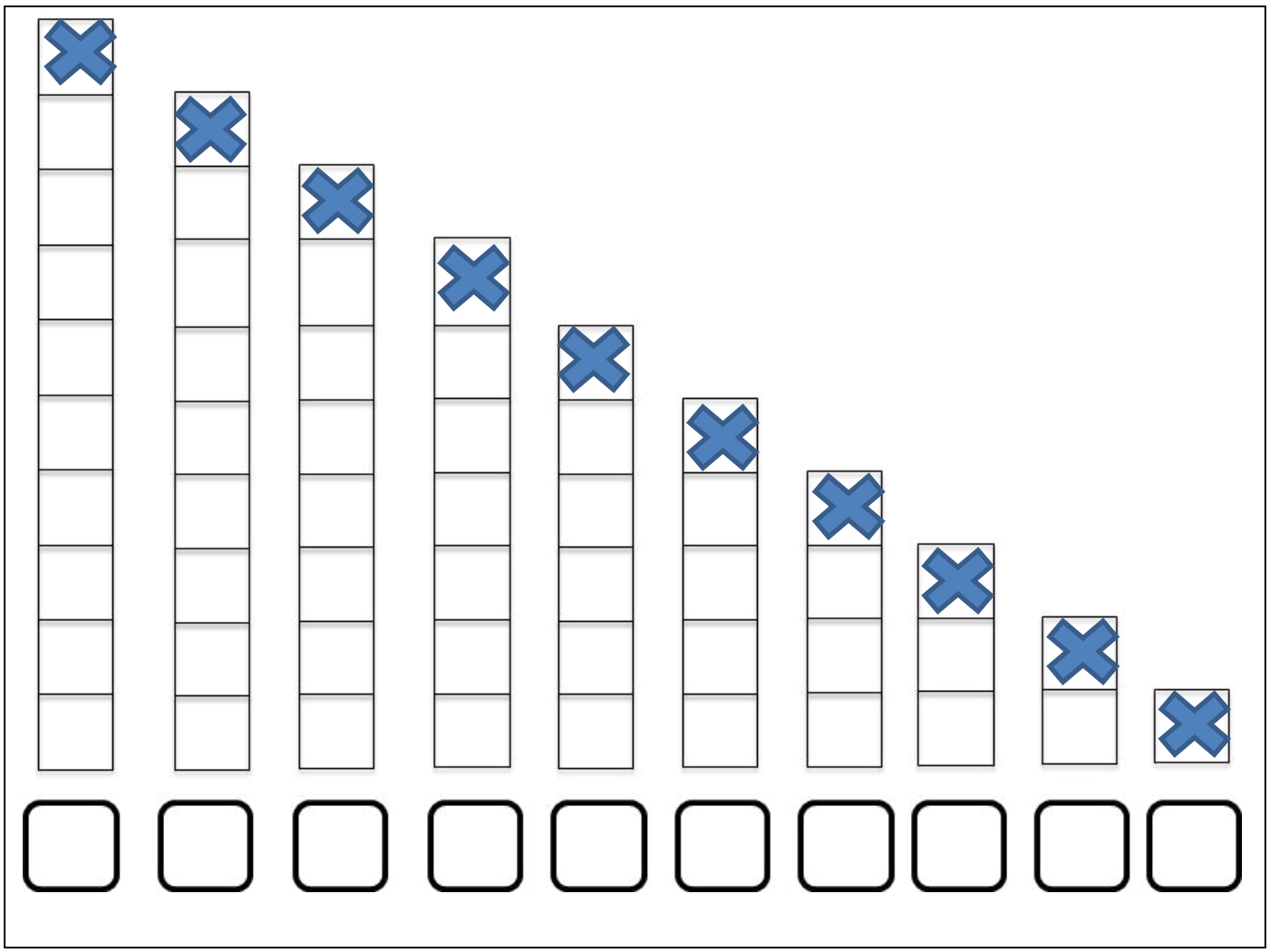

Count and say the number of cubes in the towers. Count the cubes that are crossed out. Say "1 less," and write the number.

This work is derived from Eureka Math ™ and licensed by Great Minds. ©2015 Great Minds. eureka-math.org
GK-M1-TE-B1-1.3.0-05.2015

Name _____ Date _____

Fill in the missing numbers.

10, 9, ___, ___, ___, 5, 4, ___, ____, ____

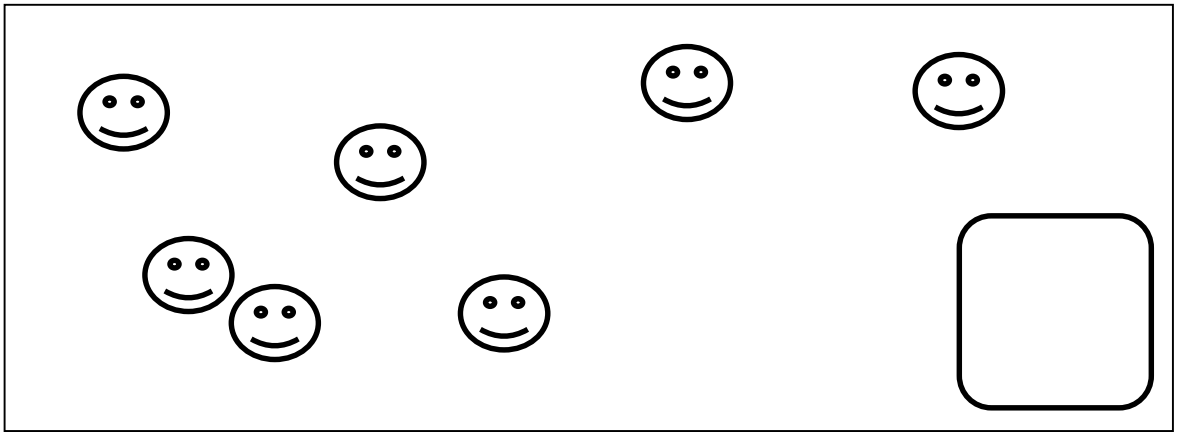

Count and write the number of happy faces in the box. Draw another set below it that has one less, and write the number in your set.

My set:

This work is derived from Eureka Math ™ and licensed by Great Minds. ©2015 Great Minds. eureka-math.org
GK-M1-TE-B1-1.3.0-05.2015