EUREKA MATH PUSD

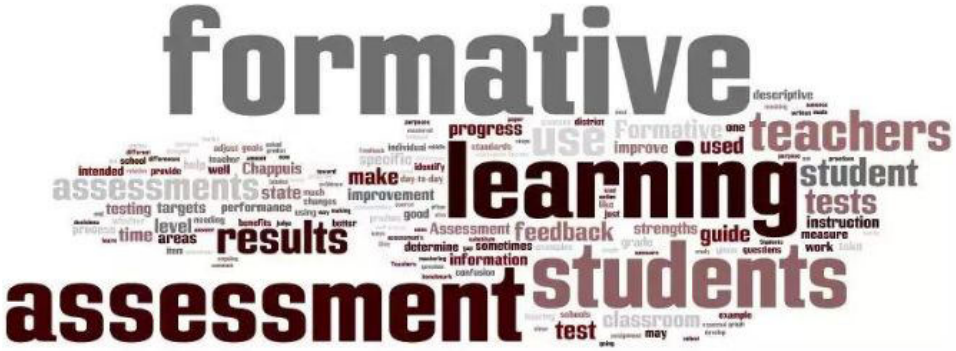

Exit Tickets

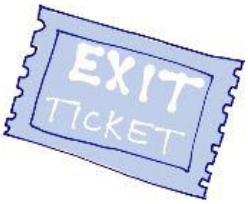

GRADE 2
MODULE 8

Version 3

Name _____ Date _____

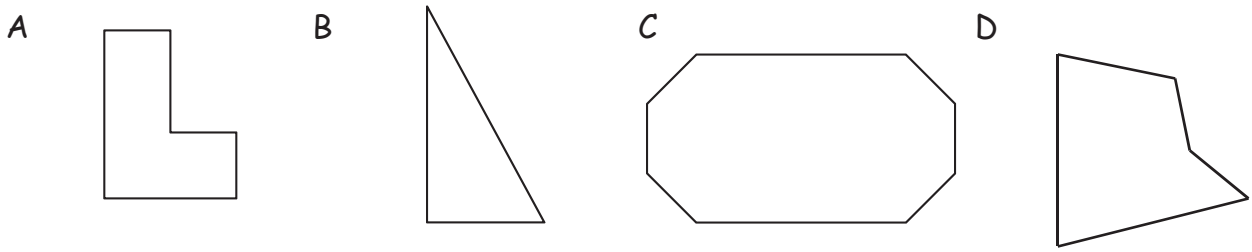

Study the shapes below. Then, answer the questions.

1. Which shape has the most sides? _____

2. Which shape has 3 fewer angles than shape C? _____

3. Which shape has 3 more sides than shape B? _____

4. Which of these shapes have the same number of sides and angles? _____

©2015 Great Minds. eureka-math.org
G2-M8-ETP-1.3.0-09.2015

Name _____ Date _____

Count the number of sides and angles for each shape to identify each polygon.
The polygon names in the word bank may be used more than once.

Hexagon	Quadrilateral	Triangle	Pentagon

1. 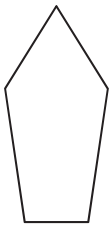

_____

2. 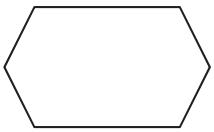

_____

3. 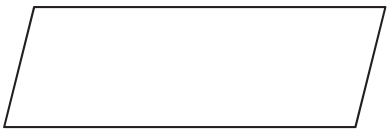

_____

4. 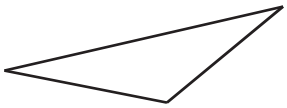

_____

5. 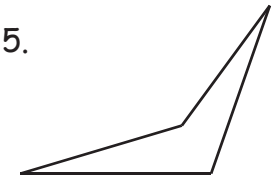

_____

6. 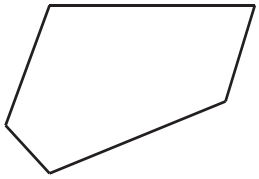

_____

©2015 Great Minds. eureka-math.org
G2-M8-ETP-1.3.0-09.2015

Name _____ Date _____

Use a straightedge to draw the polygon with the given attributes in the space to the right.

Draw a five-sided polygon.

Number of angles: _____

Name of polygon: _____

©2015 Great Minds. eureka-math.org
G2-M8-ETP-1.3.0-09.2015

Name _____ Date _____

Use crayons to trace the parallel sides on each quadrilateral. Use your index card to find each square corner, and box it.

1. 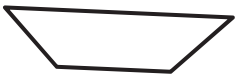

2. 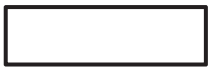

3. 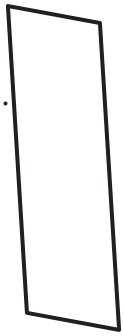

4. 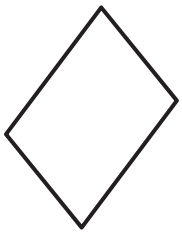

©2015 Great Minds. eureka-math.org
G2-M8-ETP-1.3.0-09.2015

Name _____ Date _____

Draw 3 cubes. Put a star next to your best one.

©2015 Great Minds. eureka-math.org
G2-M8-ETP-1.3.0-09.2015

Name _____ Date _____

Use your tangram pieces to make two new polygons. Draw a picture of each new polygon, and name them.

1.
2.

©2015 Great Minds. eureka-math.org
G2-M8-ETP-1.3.0-09.2015

Name _____ Date _____

1.

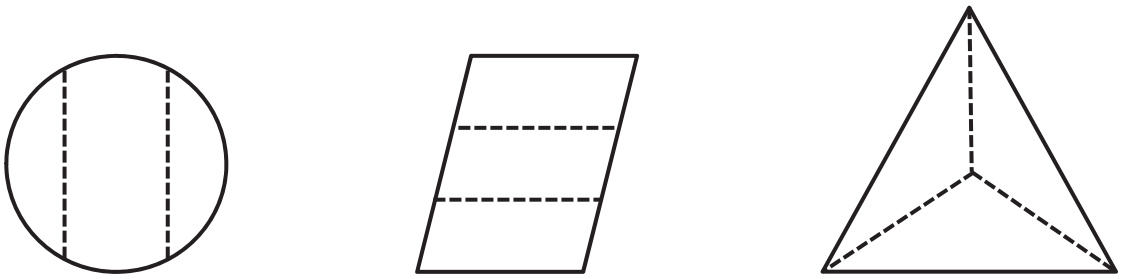

Circle the shapes that show thirds.

2.

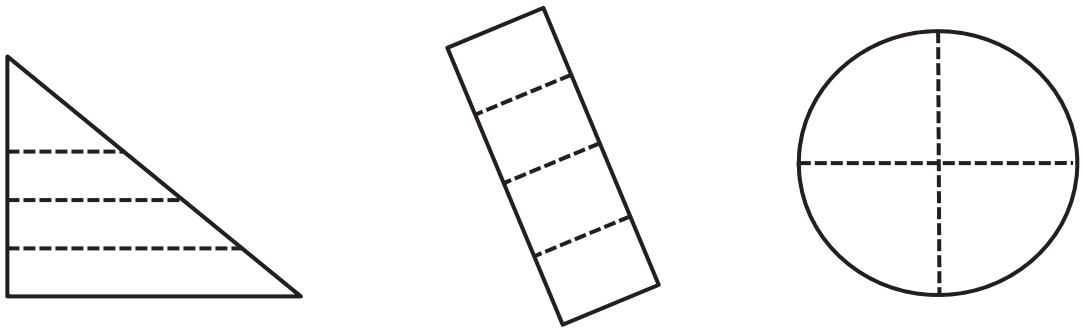

Circle the shapes that show fourths.

©2015 Great Minds. eureka-math.org
G2-M8-ETP-1.3.0-09.2015

Name _____ Date _____

Name the pattern block used to cover half the rectangle. _____

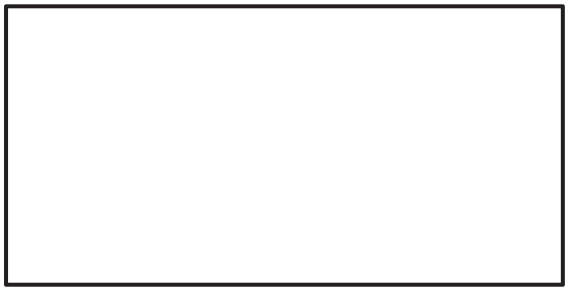

Use the shape below to draw the pattern blocks used to cover 2 halves.

©2015 Great Minds. eureka-math.org
G2-M8-ETP-1.3.0-09.2015

Name _____ Date _____

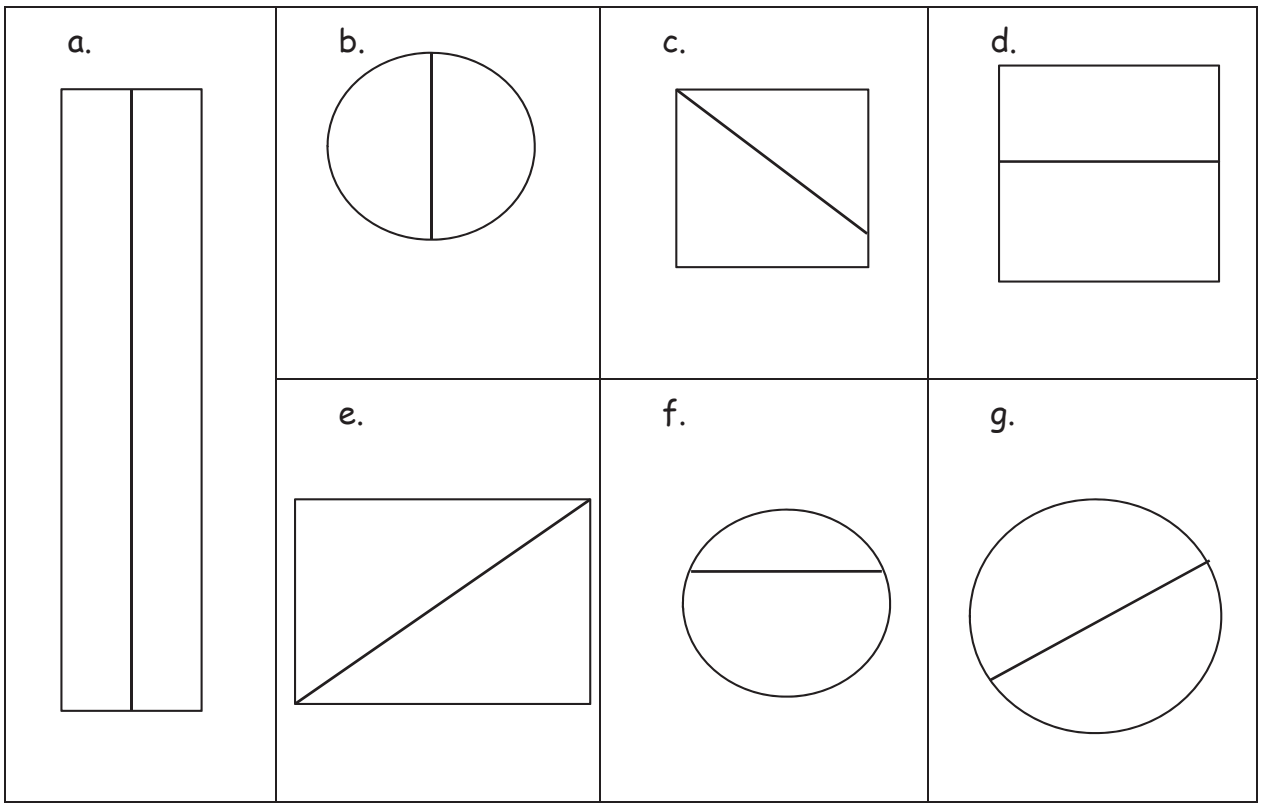

Shade 1 half of the shapes that are split into 2 equal shares.

©2015 Great Minds. eureka-math.org
G2-M8-ETP-1.3.0-09.2015

Name _____ Date _____

Partition and shade the following shapes as indicated. Each rectangle or circle is one whole.

1.

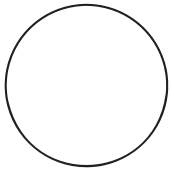

2 halves

2.

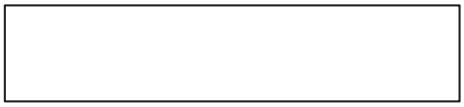

2 thirds

3.

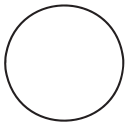

1 third

4.

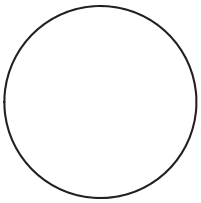

1 half

5.

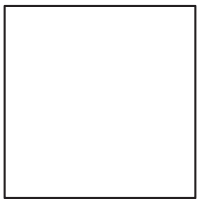

2 fourths

6.

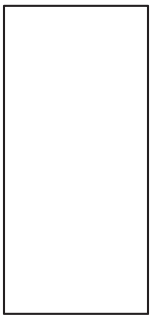

1 fourth

©2015 Great Minds. eureka-math.org
G2-M8-ETP-1.3.0-09.2015

Name _____ Date _____

What fraction do you need to color so that 1 whole is shaded?

1.

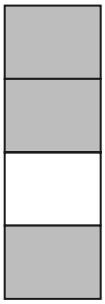

_____

2.

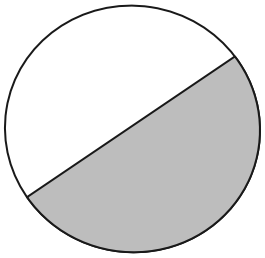

_____

3.

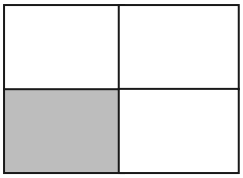

_____

4.

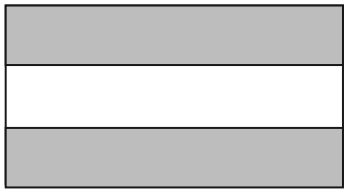

_____

©2015 Great Minds. eureka-math.org
G2-M8-ETP-1.3.0-09.2015

Name _____ Date _____

Partition the rectangles in 2 different ways to show equal shares.

1.

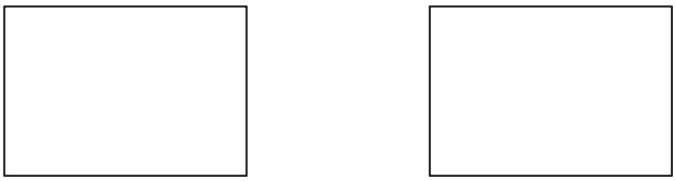

2 halves

2.

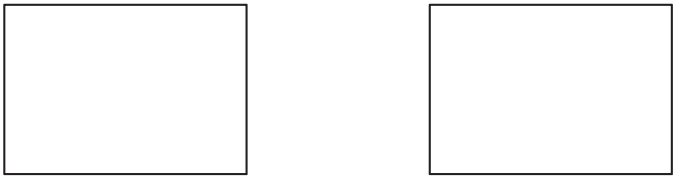

3 thirds

3.

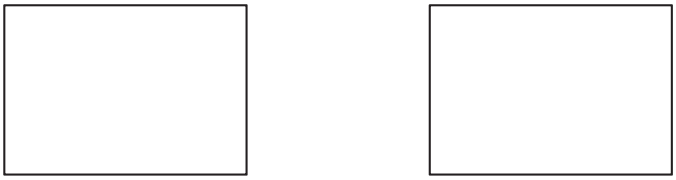

4 fourths

©2015 Great Minds. eureka-math.org
G2-M8-ETP-1.3.0-09.2015

Name _____ Date _____

Draw the minute hand on the clock to show the correct time.

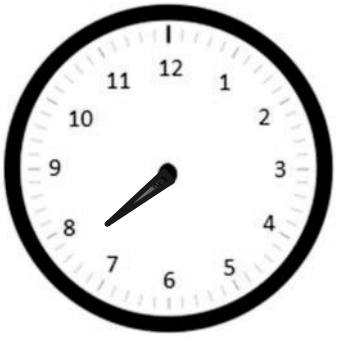

Half past 7

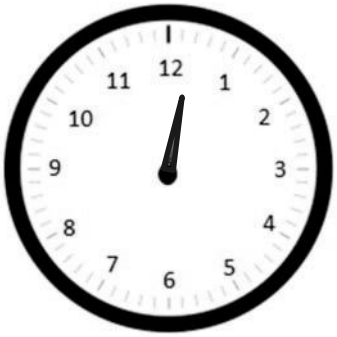

12:15

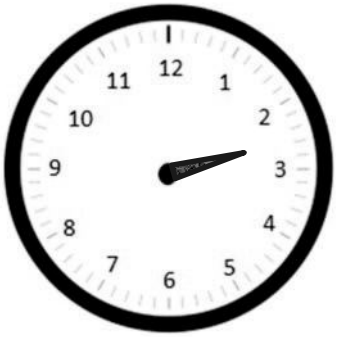

A quarter to 3

©2015 Great Minds. eureka-math.org
G2-M8-ETP-1.3.0-09.2015

Name _____ Date _____

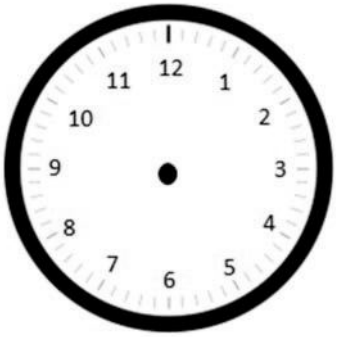

Draw the hour and minute hands on the clocks to match the correct time.

12:55

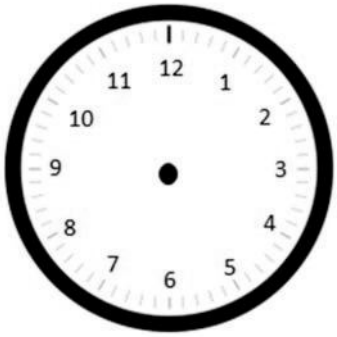

5:25

©2015 Great Minds. eureka-math.org
G2-M8-ETP-1.3.0-09.2015

Name _____ Date _____

Draw the hands on the analog clock to match the time on the digital clock. Then, circle **a.m. or p.m.** based on the description given.

1.

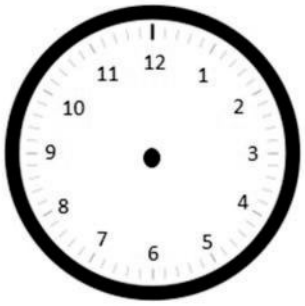

The sun is rising.

6:10	**a.m. or p.m.**

2.

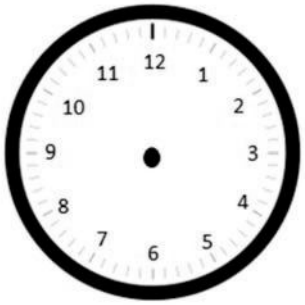

Walking the dog

3:40	**a.m. or p.m.**

©2015 Great Minds. eureka-math.org
G2-M8-ETP-1.3.0-09.2015

Name _____ Date _____

How much time has passed?

1. 3:00 p.m. → 11:00 p.m. _____

2. 5:00 a.m. → 12:00 p.m. (noon) _____

3. 9:30 p.m. → 7:30 a.m. _____

©2015 Great Minds. eureka-math.org
G2-M8-ETP-1.3.0-09.2015