Dot Images with the Number 5

For each slide, ask:
“How many dots do you see?”
“How do you see them?”

String 1

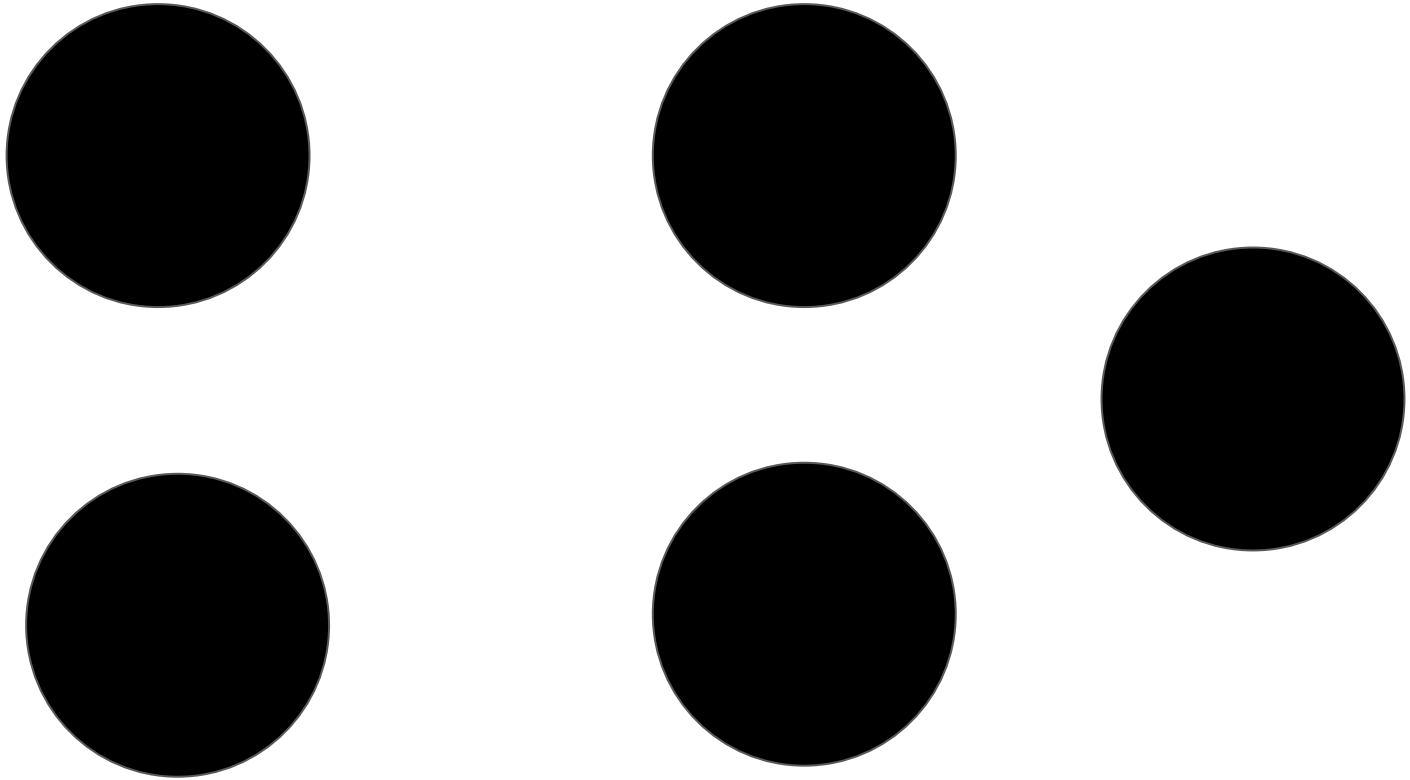

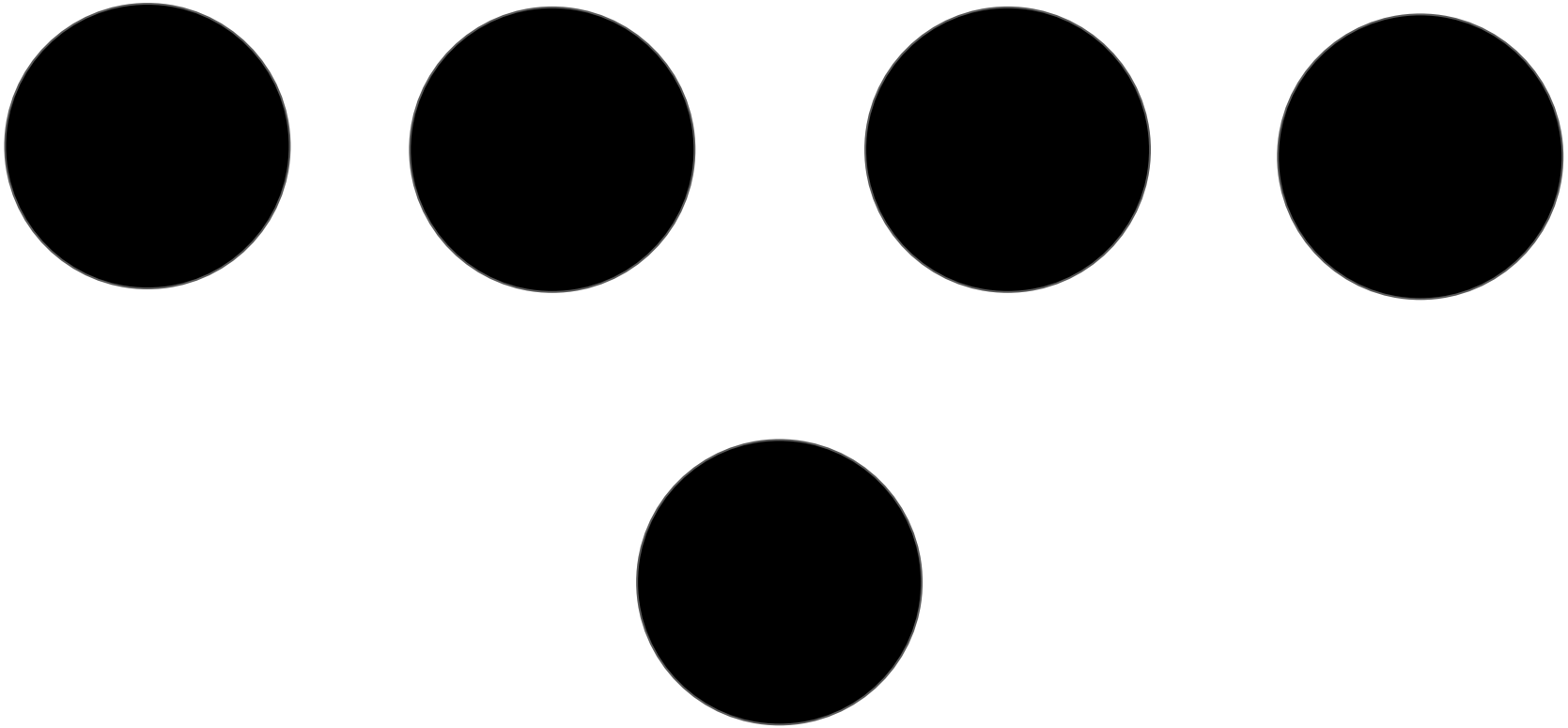

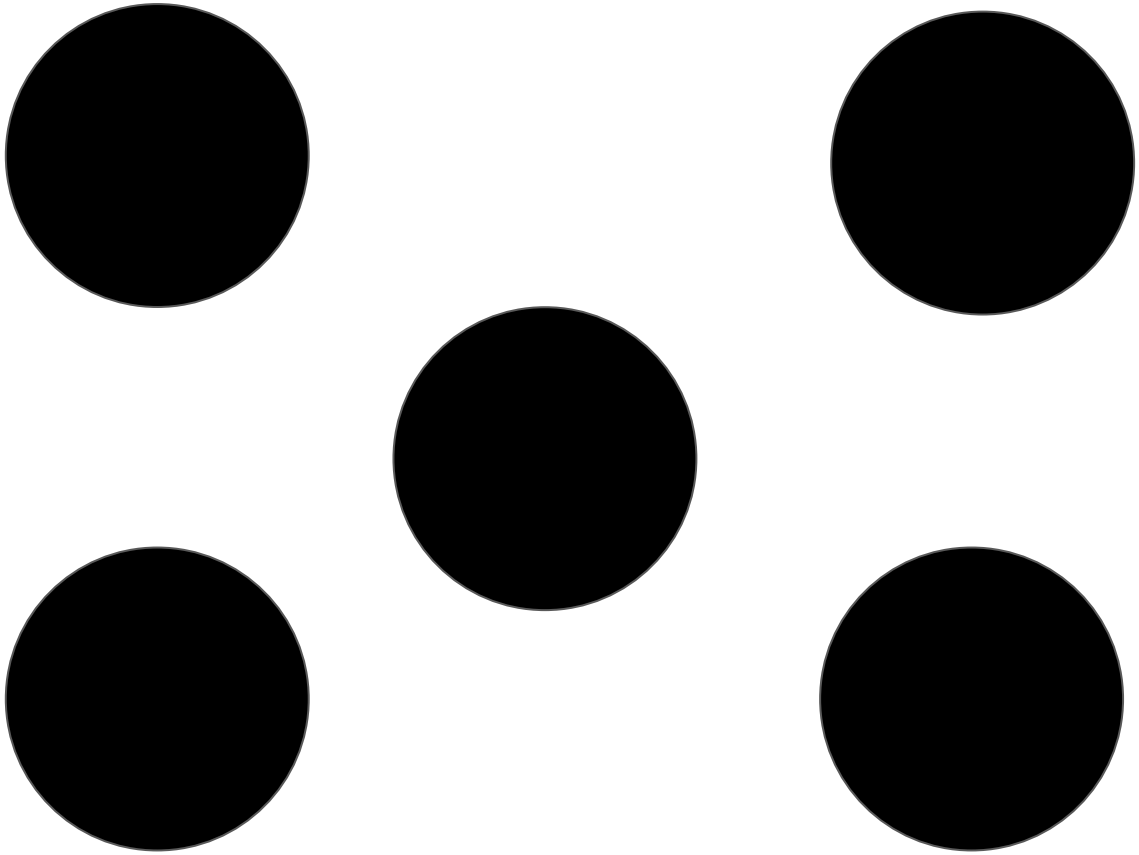

For each slide, ask:

“How many dots do you see?”

“How do you see them?”

String 2

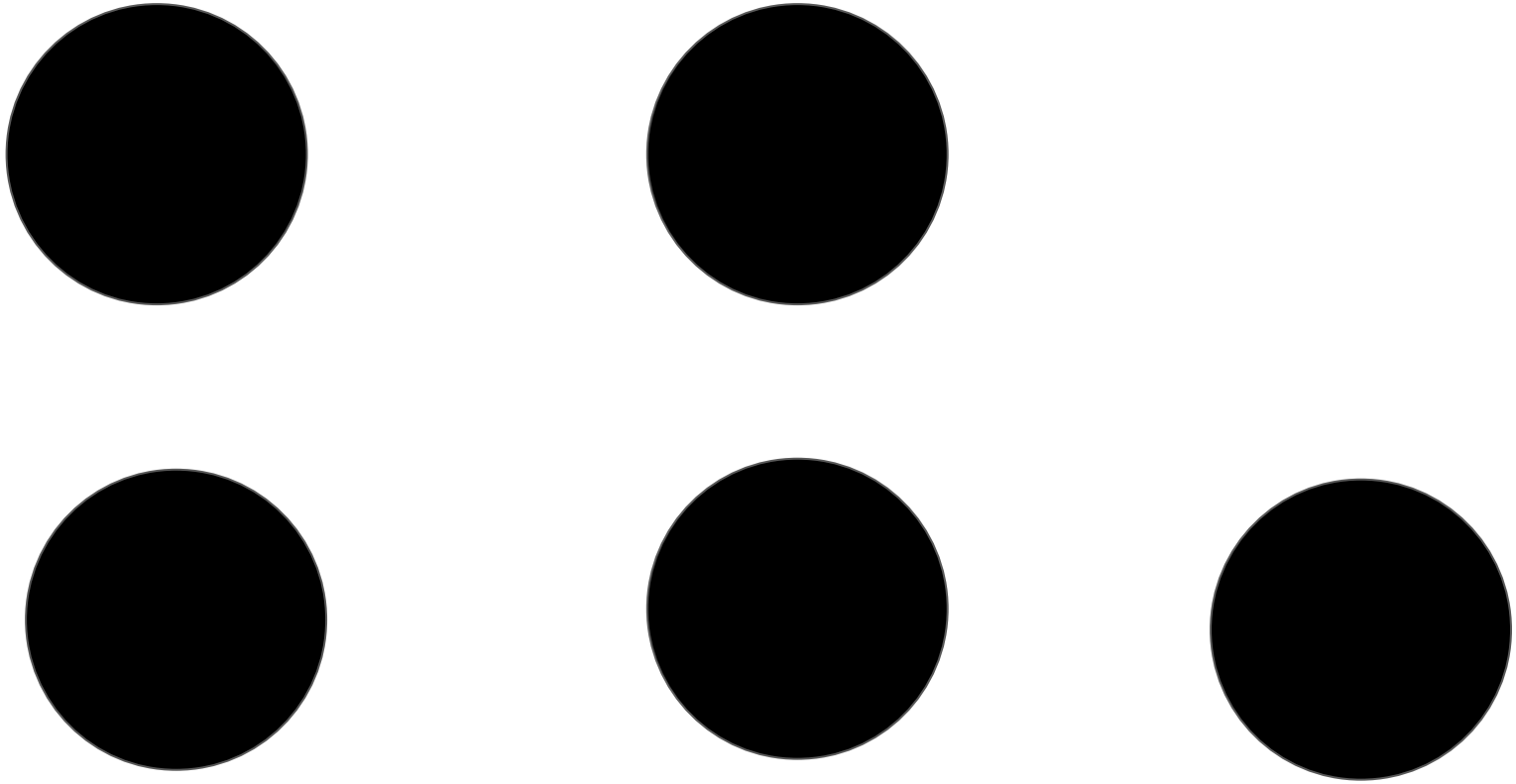

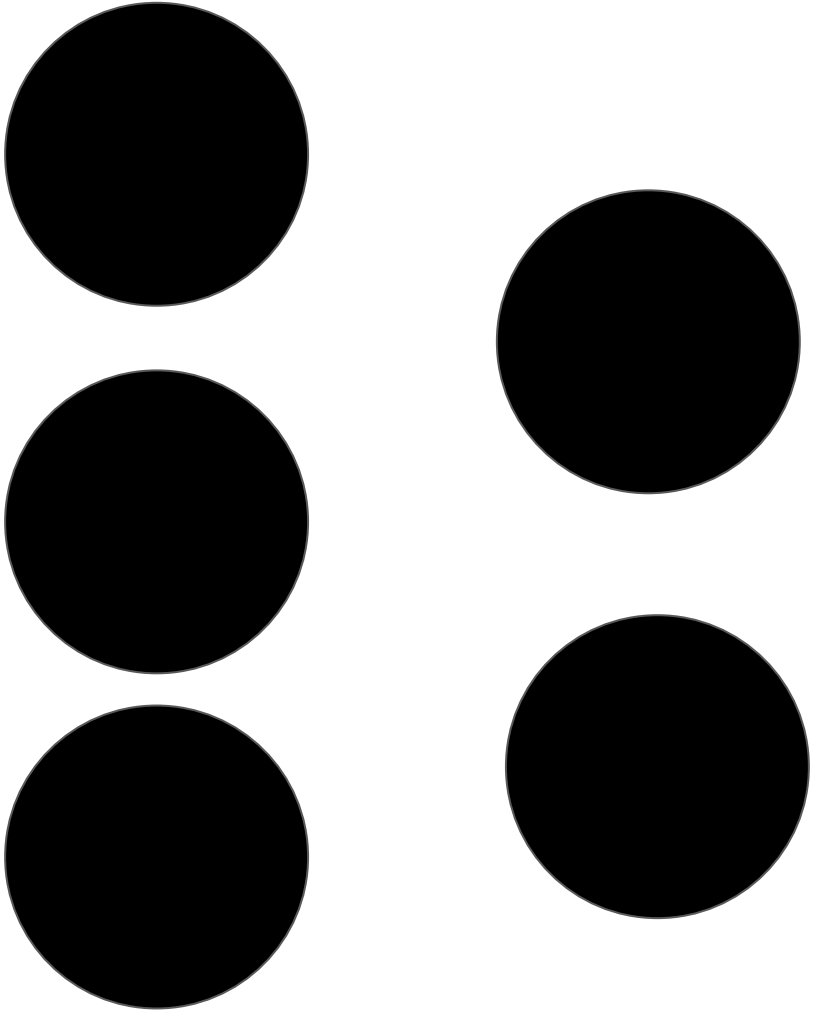

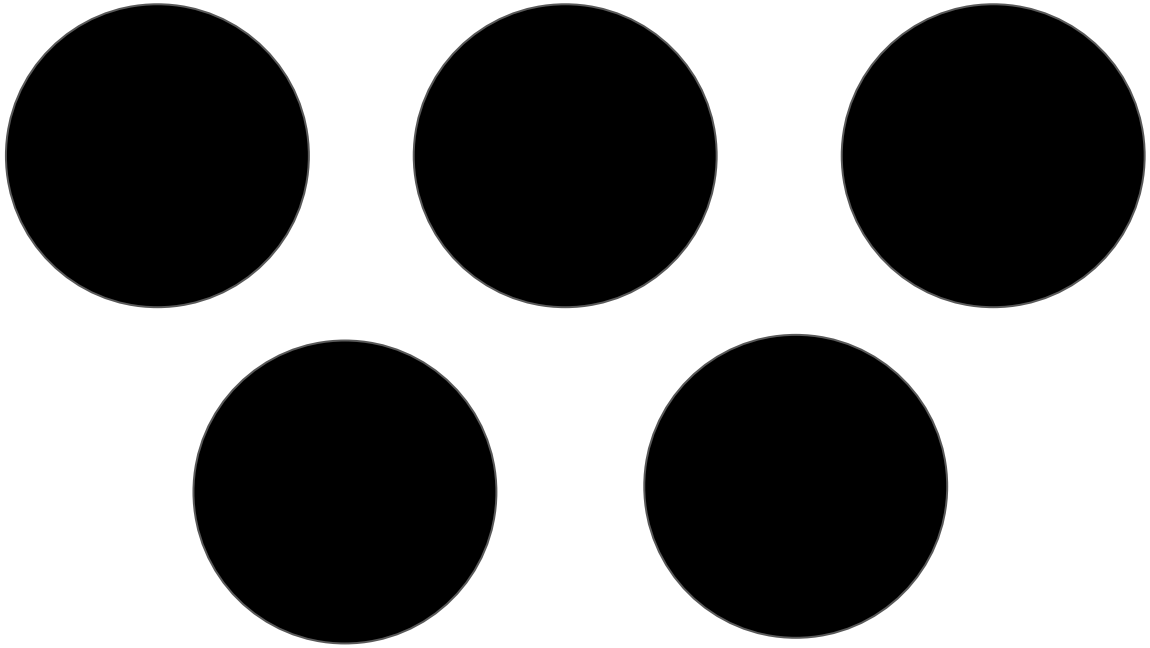

For each slide, ask:

“How many dots do you see?”

“How do you see them?”

String 3

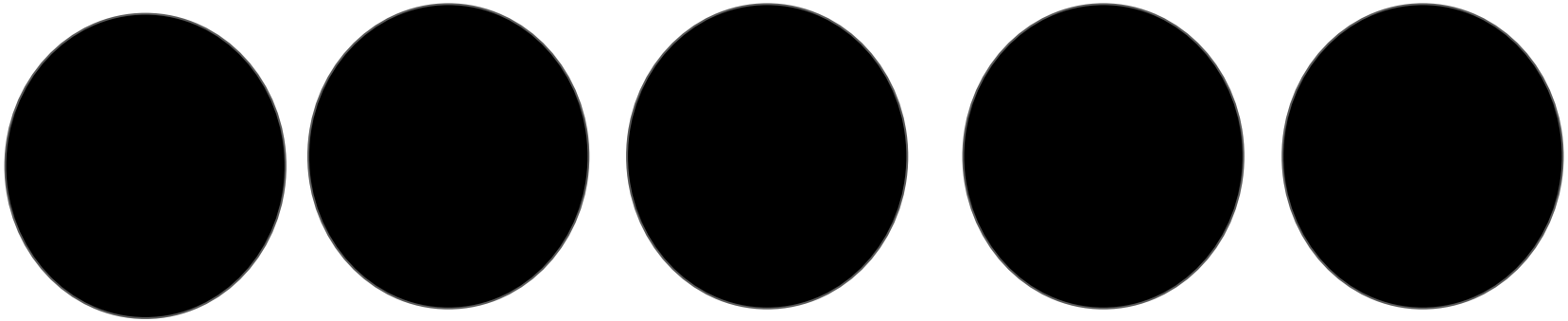

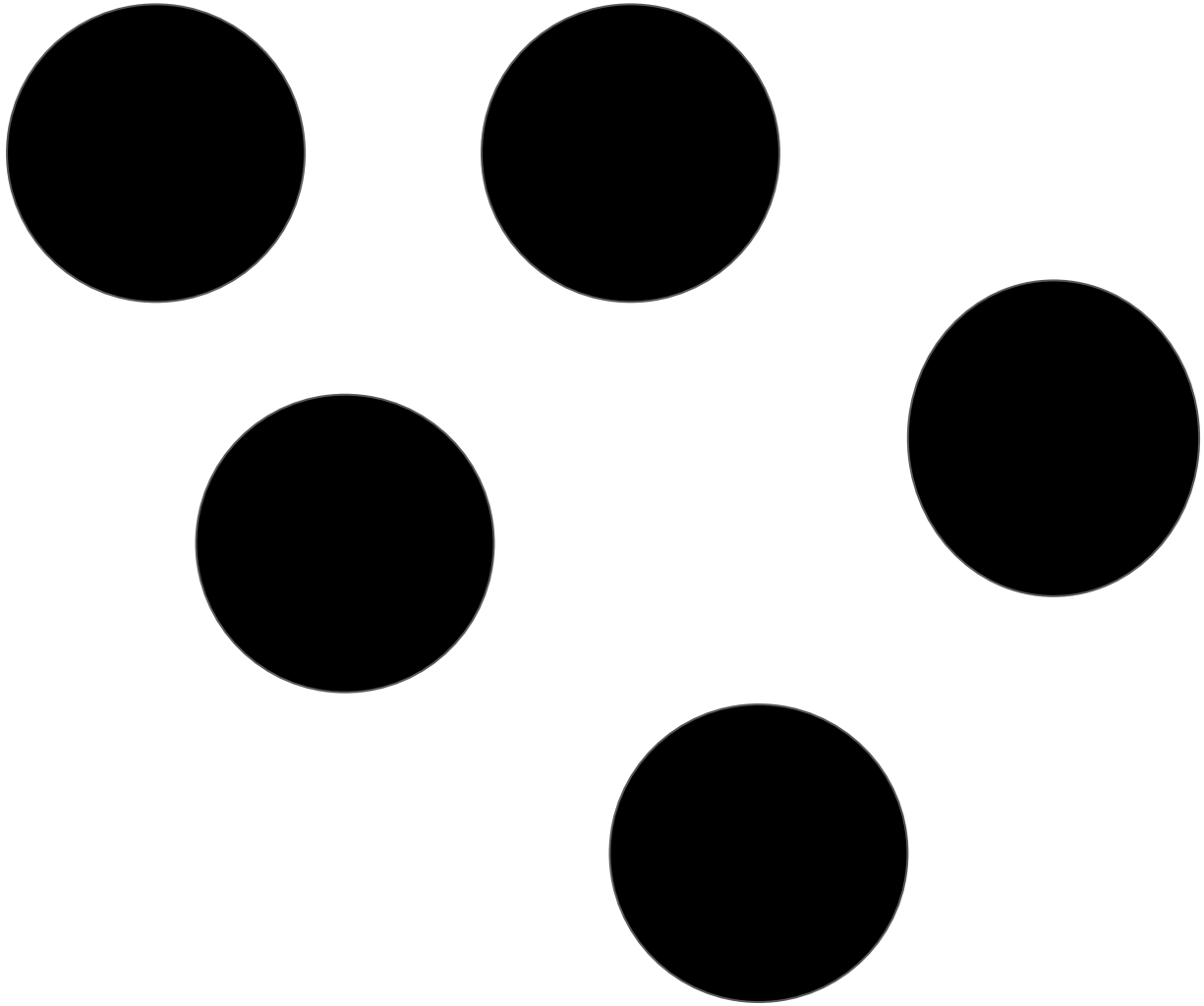

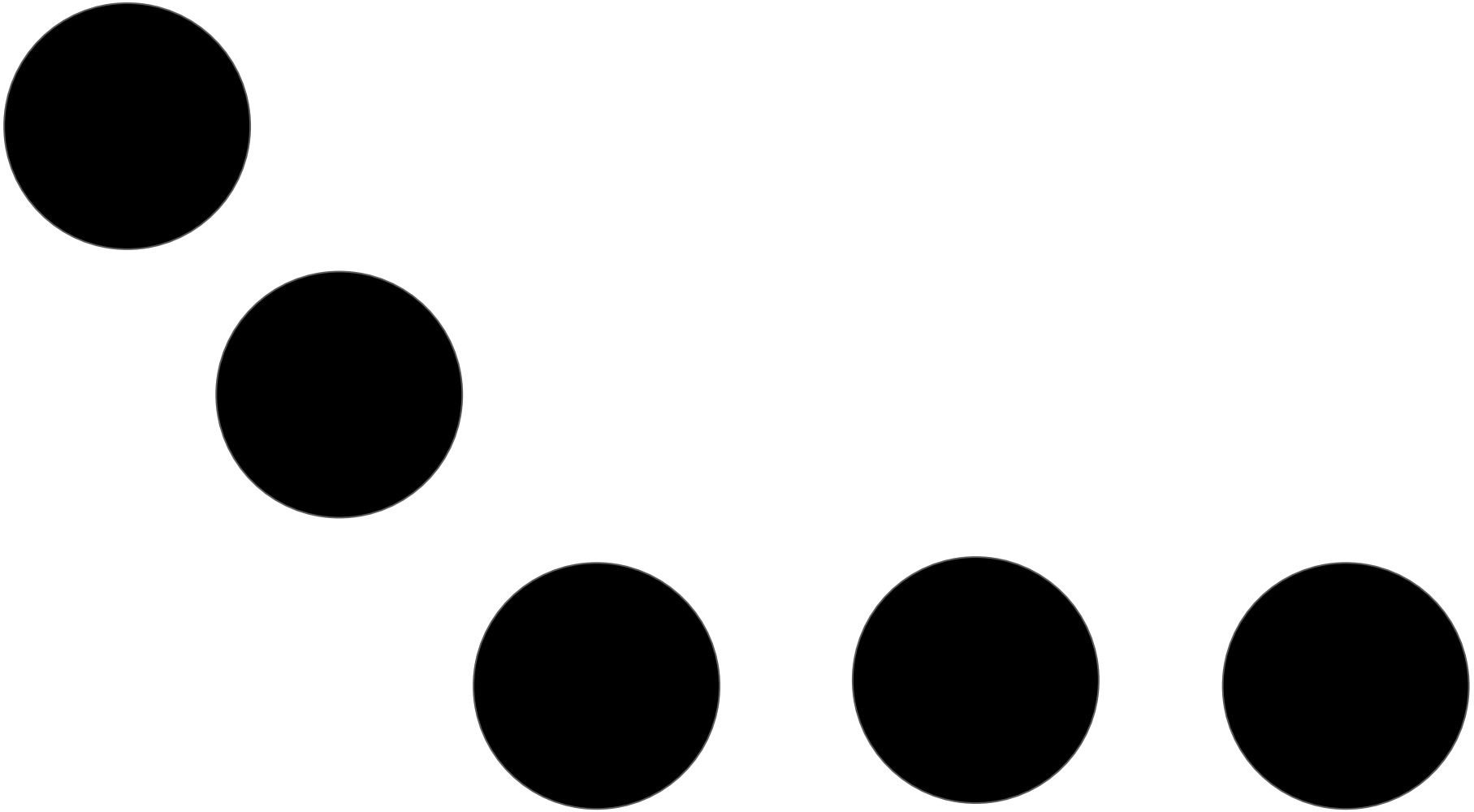

For each slide, ask:

“How many dots do you see?”

“How do you see them?”

String 4

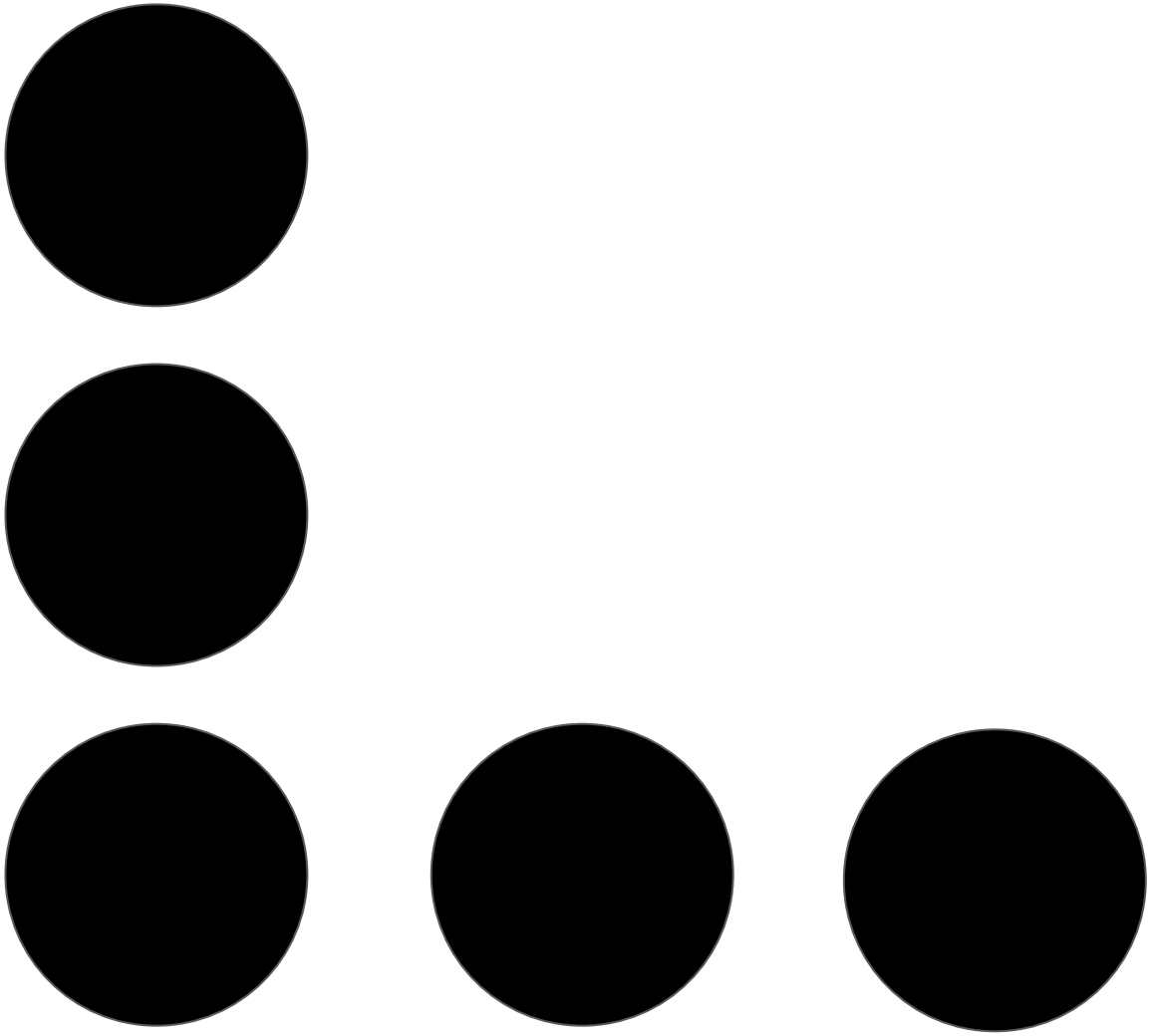

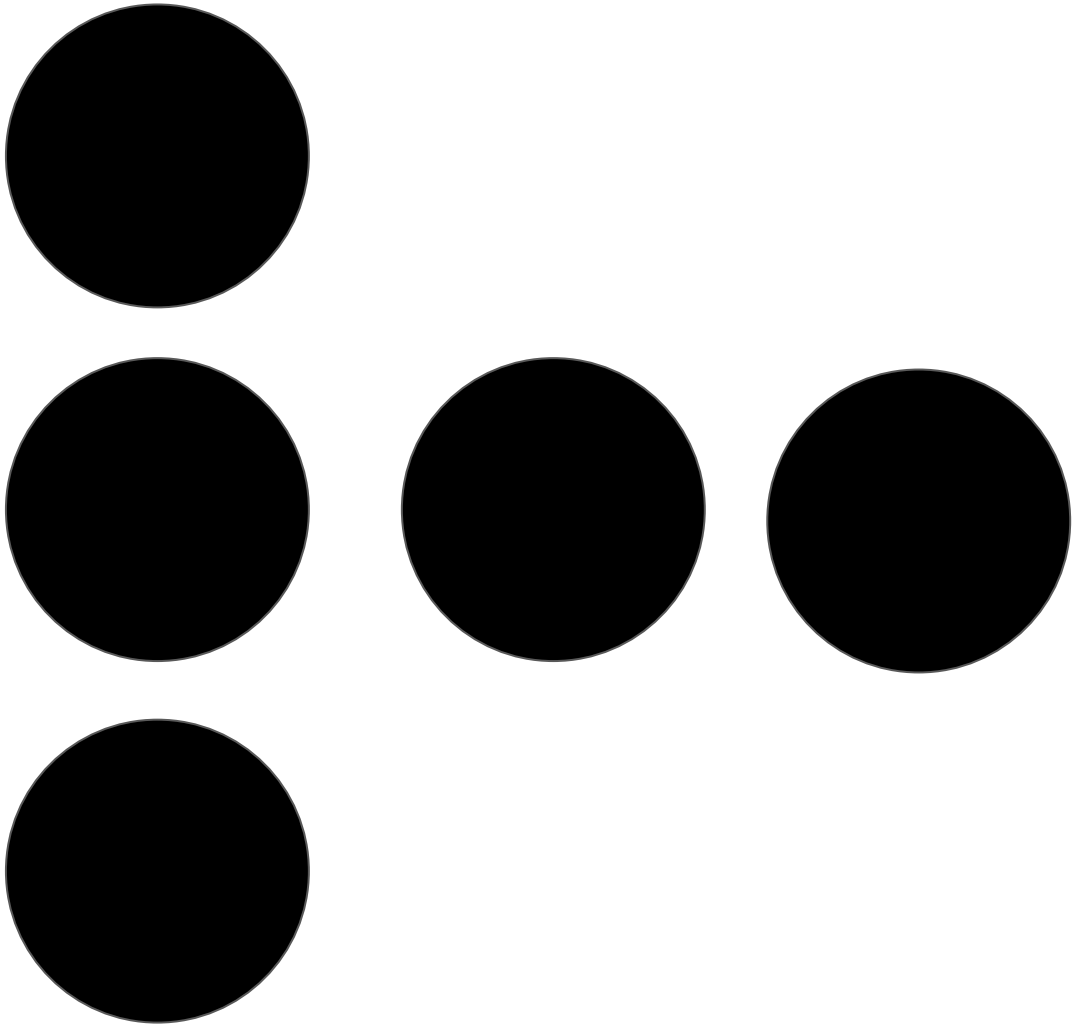

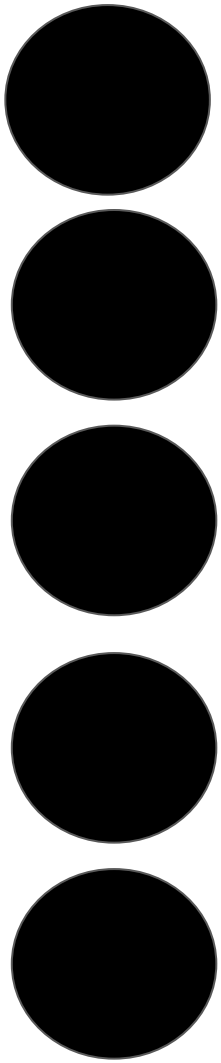

For each slide, ask:

“How many dots do you see?”

“How do you see them?”

String 5

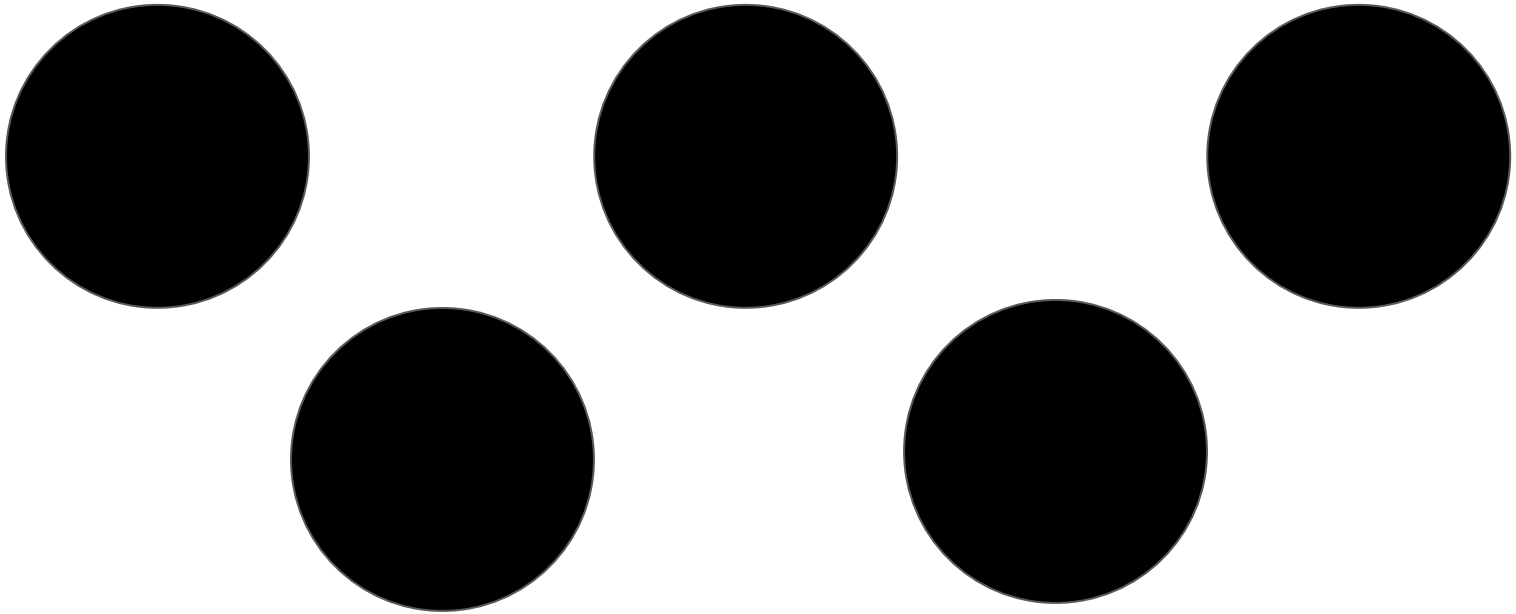

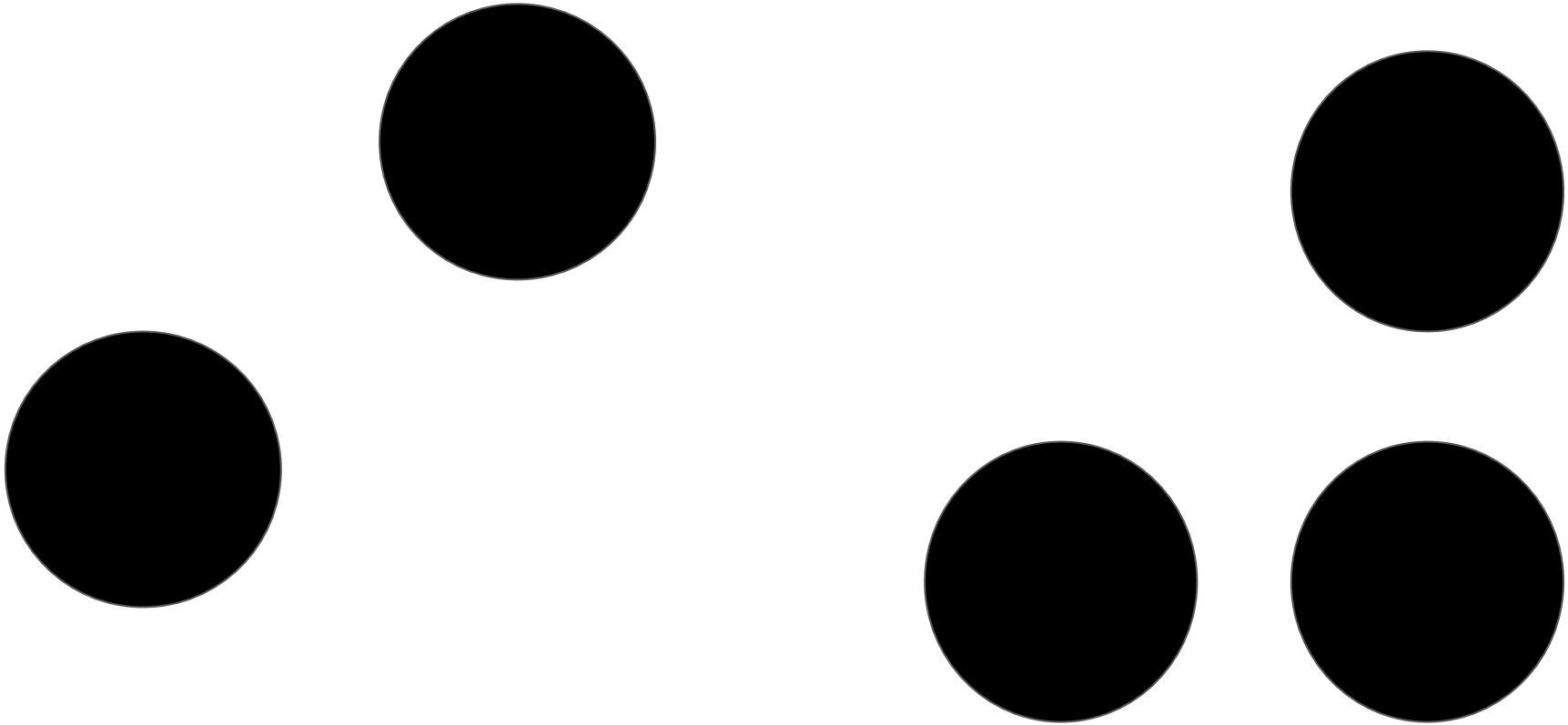

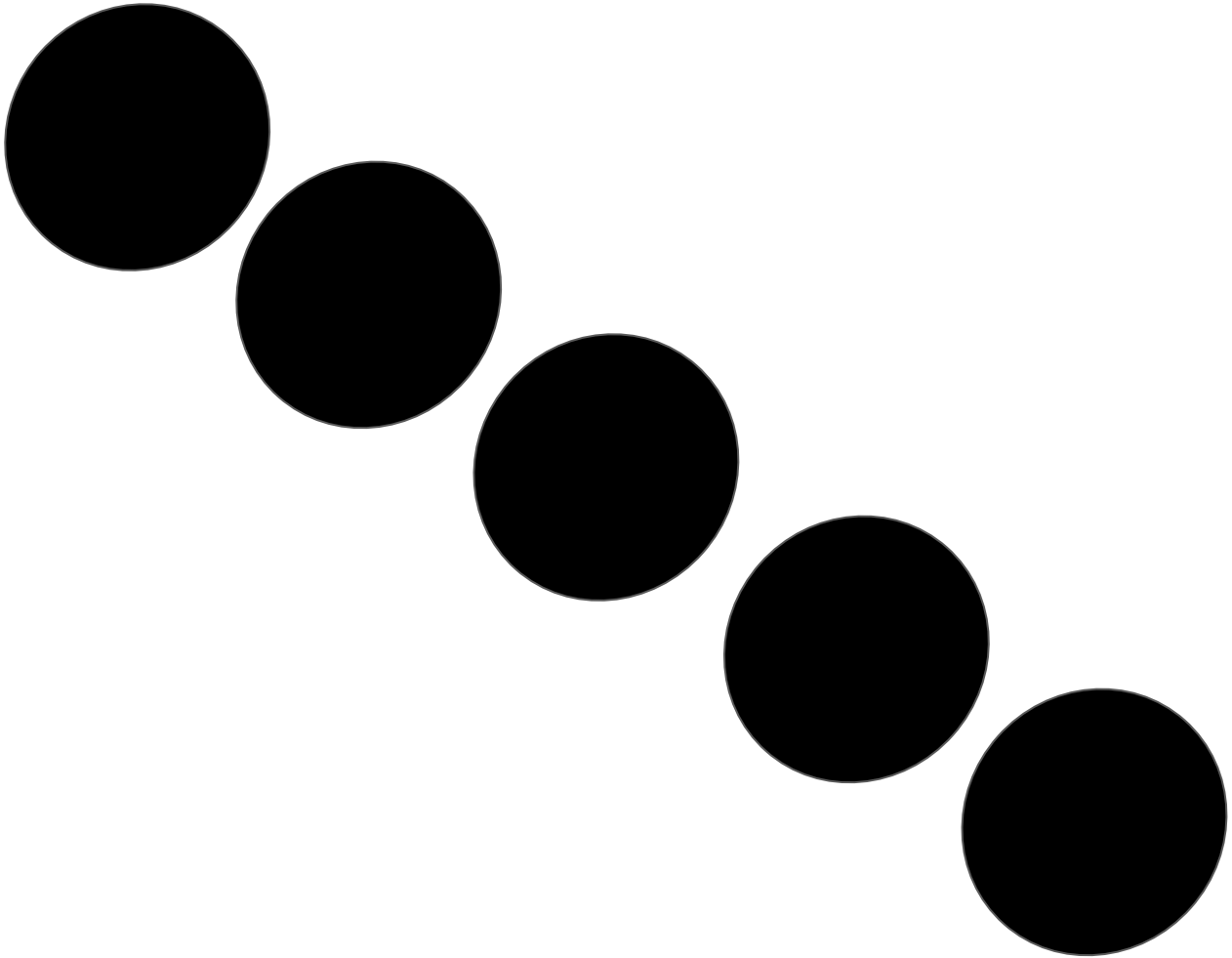

For each slide, ask:

“How many dots do you see?”

“How do you see them?”

String 6

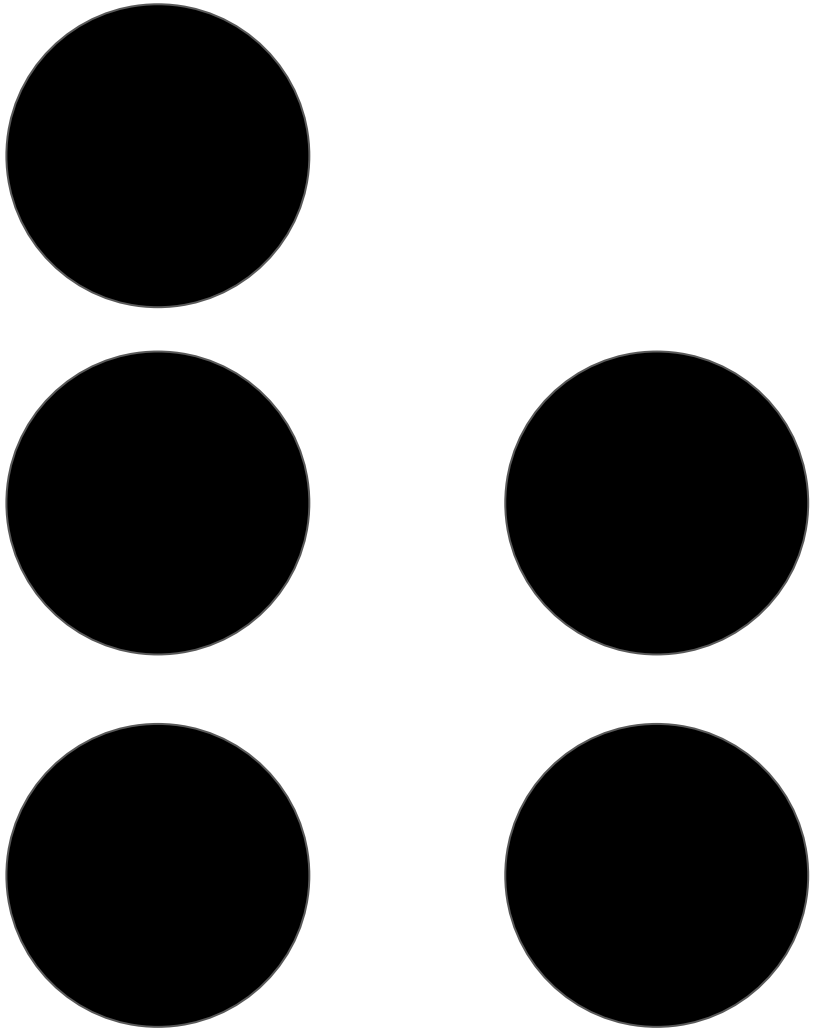

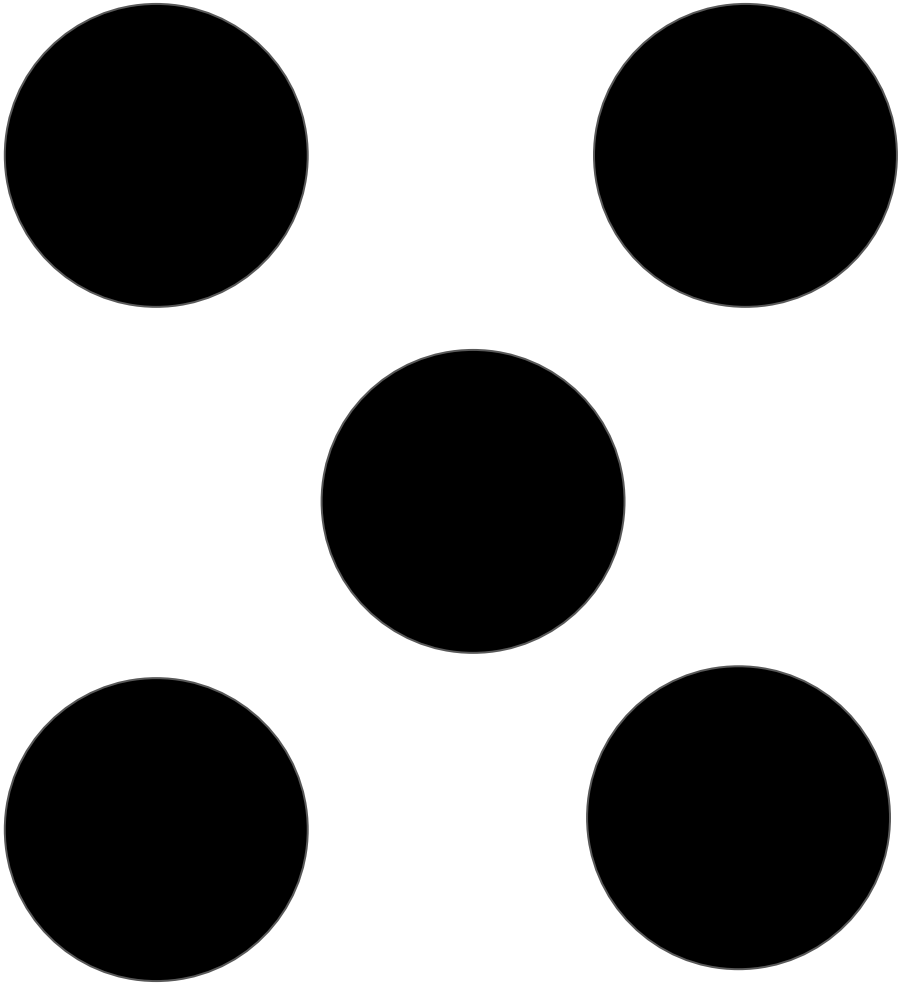

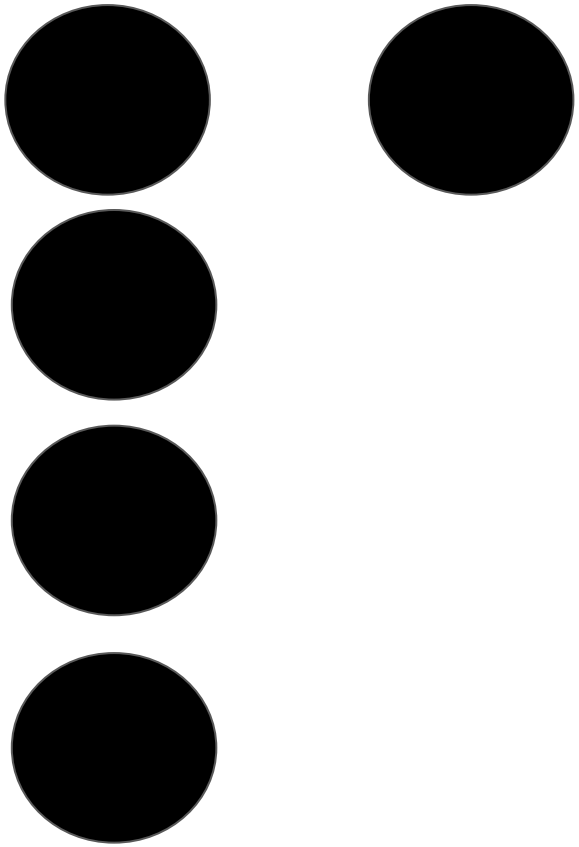

For each slide, ask:

“How many dots do you see?”

“How do you see them?”