NAME _____ DATE _____ PERIOD _____

Lesson 3 Homework Practice

Box Plots

Draw a box plot for each set of data.

1.

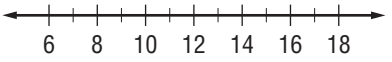

ages of children taking dance classes: 10, 8, 9, 7, 10, 12, 14, 14, 10, 16

2.

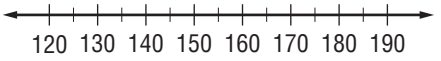

prices, in dollars, of bicycles: 150, 134, 136, 120, 145, 170, 125, 130, 145, 190, 140

3.

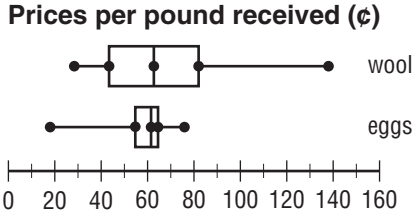

PRODUCTS **Use the box plot that shows the average prices in cents per pound farmers received for eggs and wool.**

a. How do the median egg prices and the median wool prices compare?

b. How do the range in egg prices and the range in wool prices compare?

c. In the wool prices, which quartile shows the greatest spread of data?

d. About what percent of the data for the wool prices is above the third quartile for the egg prices?

e. In general, do farmers get higher prices for eggs or wool? Justify your reasoning.

Copyright © The McGraw-Hill Companies, Inc. Permission is granted to reproduce for classroom use.