Kindergarden math test

Name _____ Date:_____

Solve the following problems

1. Write the missing numbers

2 , ____ , ____ , 5 , ____ , 7 , ____ , 9, ____

2.

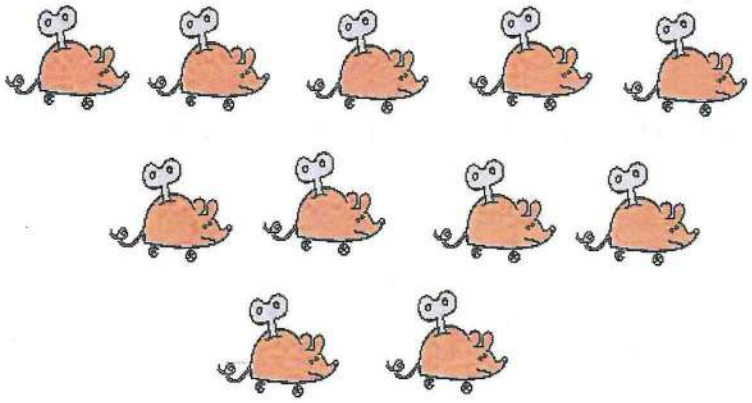

Circle 8 mice

3. Write the missing numbers

12, 10 , ____, 6 , ____ , 2 , 0

4.

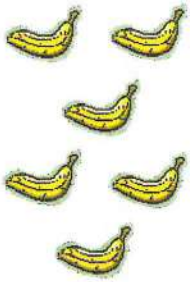

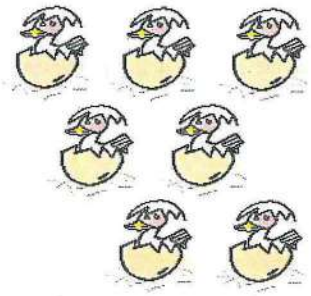

Count the bananas.Count the ducks. Then, write how many

_____ _____

5. Draw a square in the space below:

6. Draw a triangle in the space below:

7.

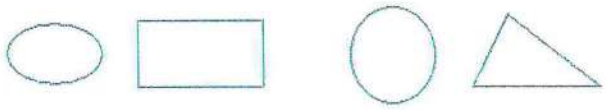

Put an X on the circle. ~~Color the triangle red.~~ Scribble over the rectangle. Shade the triangle

8. Days of the week

How many days are there in a week? _____

If today is Monday, what day will it be in 3 days?_____ How about 6 days_____

9. How many cents are there in one dime?

A. 10 cents **B.** 15 cents **C.** 20 cents **D.** 5

10. Peter gave 3 jelly beans to his friend James and ate 4. How many jelly beans did Peter have? _____

11.

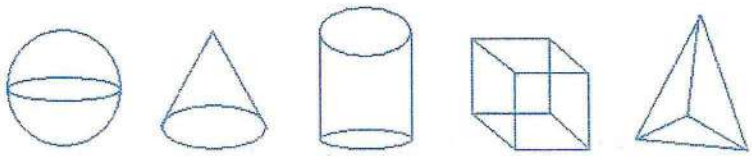

Look at the figure below.

Color the cone green.
Color the sphere black
Color cube yellow
Color the cylinder blue
Color the pyramid a color of your choice

12.

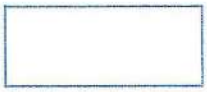

Look at the rectangle below.

Write L on the left side of the rectangle
Write R on the right side of the rectangle
Write an X inside the rectangle

13. Which animal is heavier? Write your answer in the space provided.

A lion or a mouse?_____

14. Which animal is taller? Write your answer in the space provided.

A horse or a giraffe?_____

15.

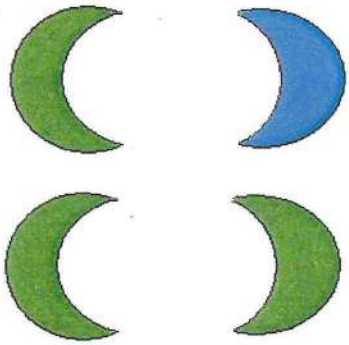

Cross out the moon that does not belong.

16.

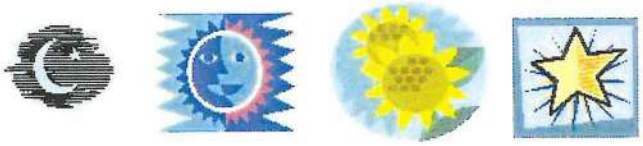

Cross out the shape that does not belong.

17.

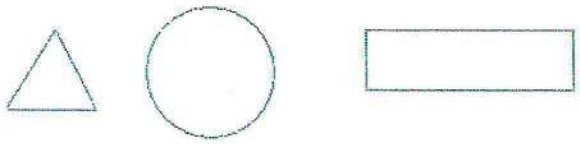

Color half of the shapes below:

18.

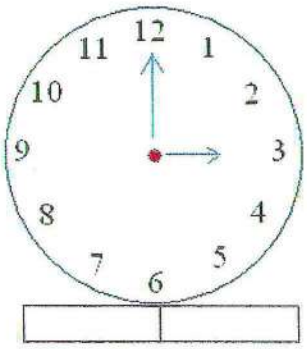

What time is it?

19.

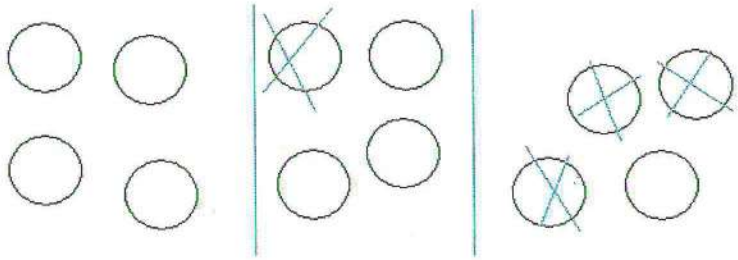

Figure =1 Figure =2 Figure = 3

You have 4 circles and you give away 3 to your best friends. Which figure shows the correct solution

20.

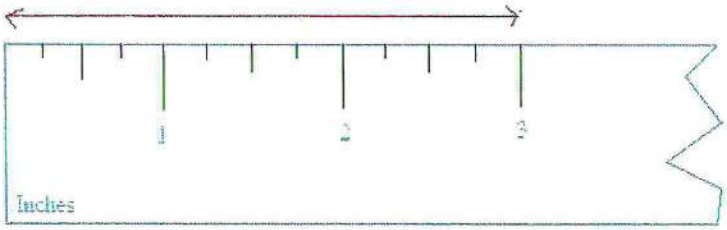

What is the measure of the length shown in red below?

© 2008-2009 Basic math test