Name _____ Date _____

2nd grade – Module 8 – Topic D

1. Write the time shown on each clock.

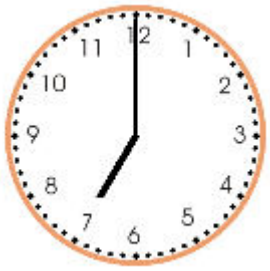 _____	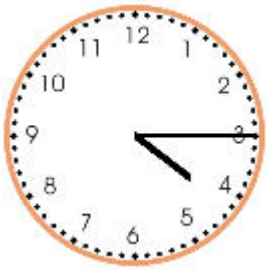 _____
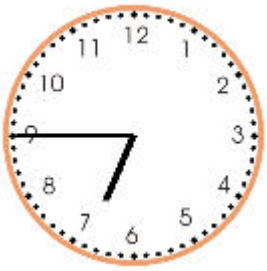 _____	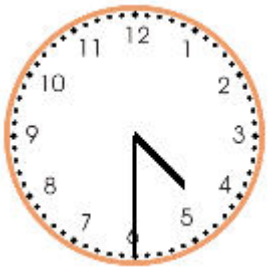 _____

2. Draw the hour and minute hands to show the correct time.

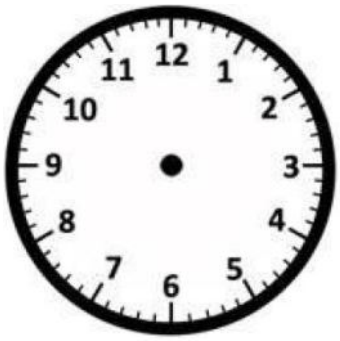 8:20	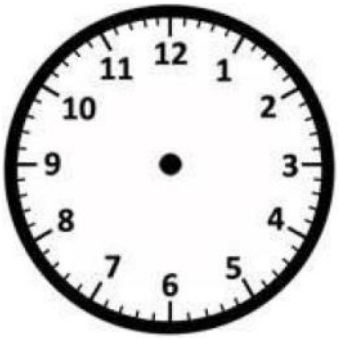 5:55

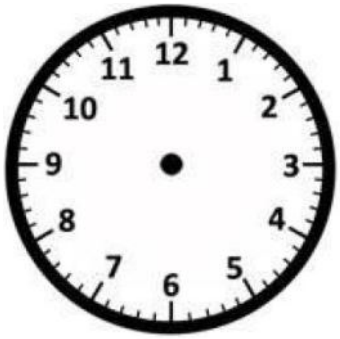 1:50	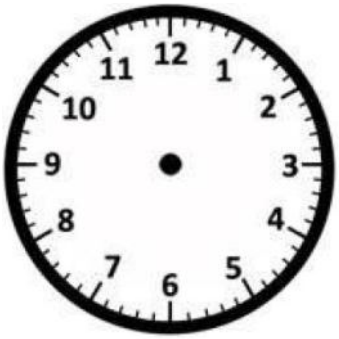 7:35
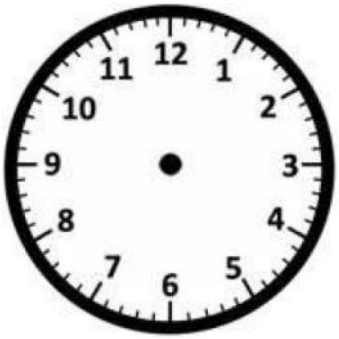 2:15	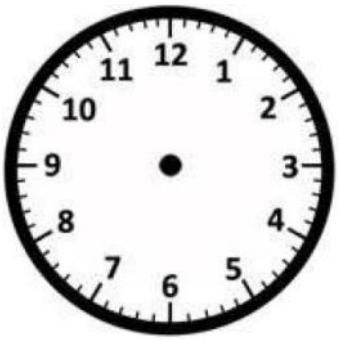 10:30

3. Choose whether the activity below would happen in a.m. or p.m.

a. Arriving at school	a.m. / p.m.
b. Playing outside after school	a.m. / p.m.
c. Doing homework	a.m. / p.m.
d. Eating breakfast	a.m. / p.m.

4. How much time has passed?

   a. 4:00 p.m. to 9:00 p.m. _____

   b. 2:30 a.m. to 4:30 a.m. _____

5. Claire slept from 9 p.m. to 5:30 a.m. How many hours did Claire sleep?