Monday

- Count by
- Quick Pictures

Count by 10's

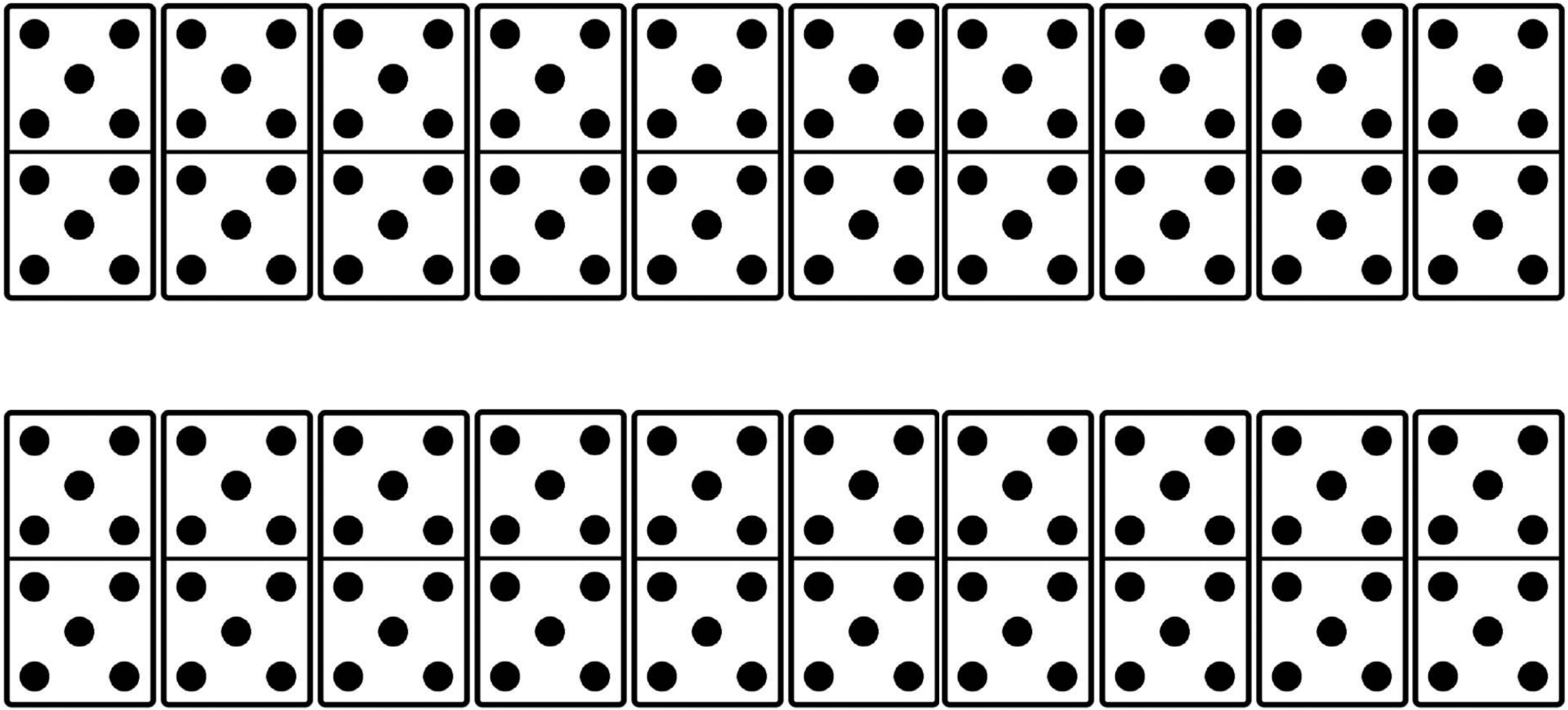

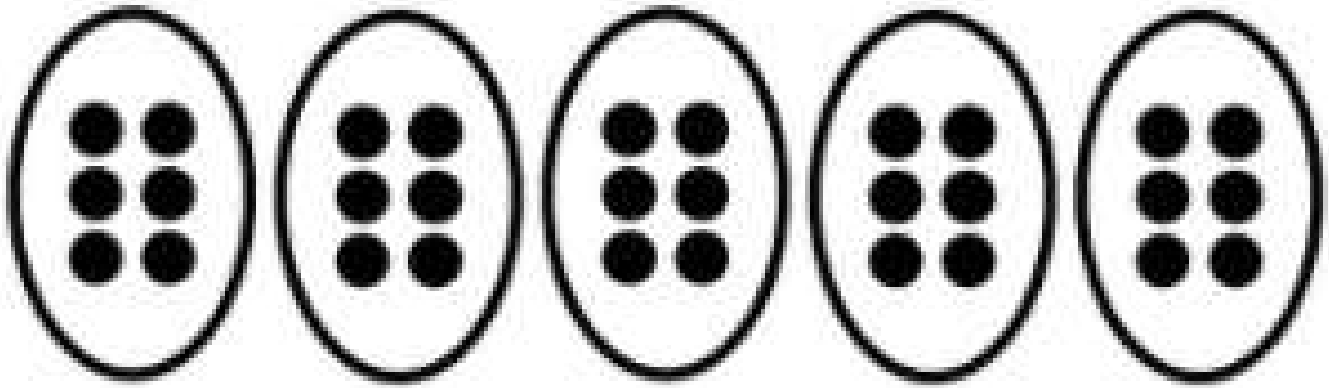

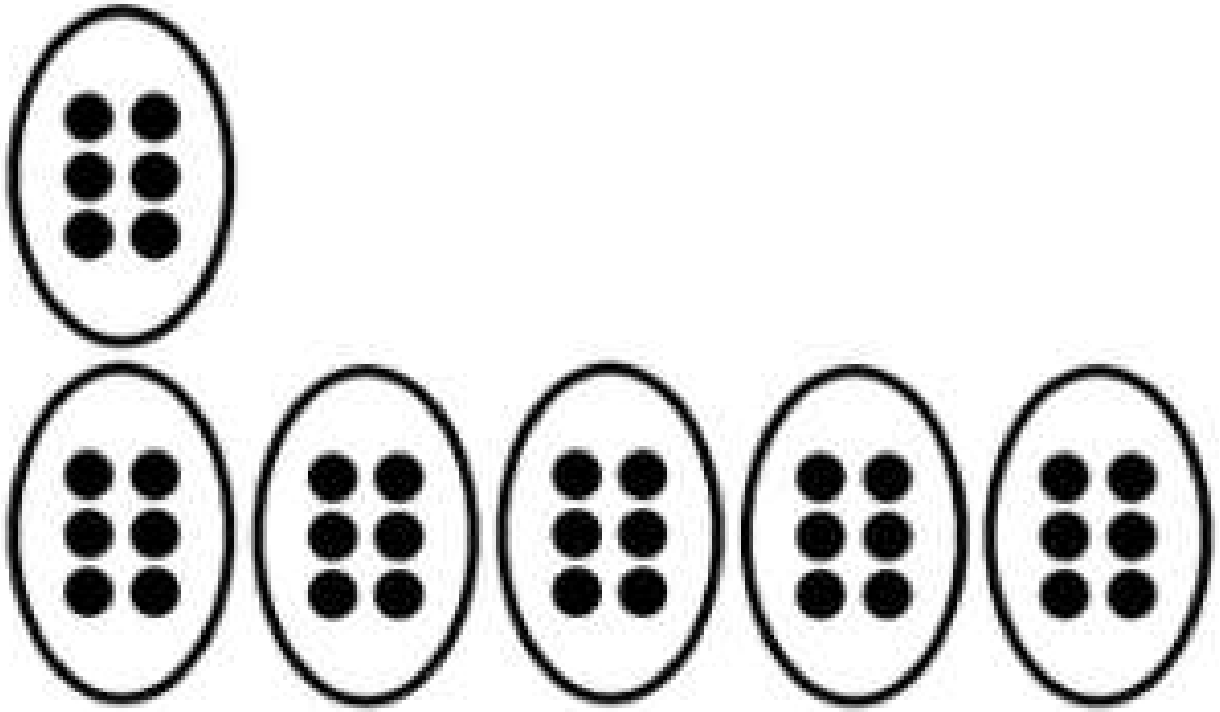

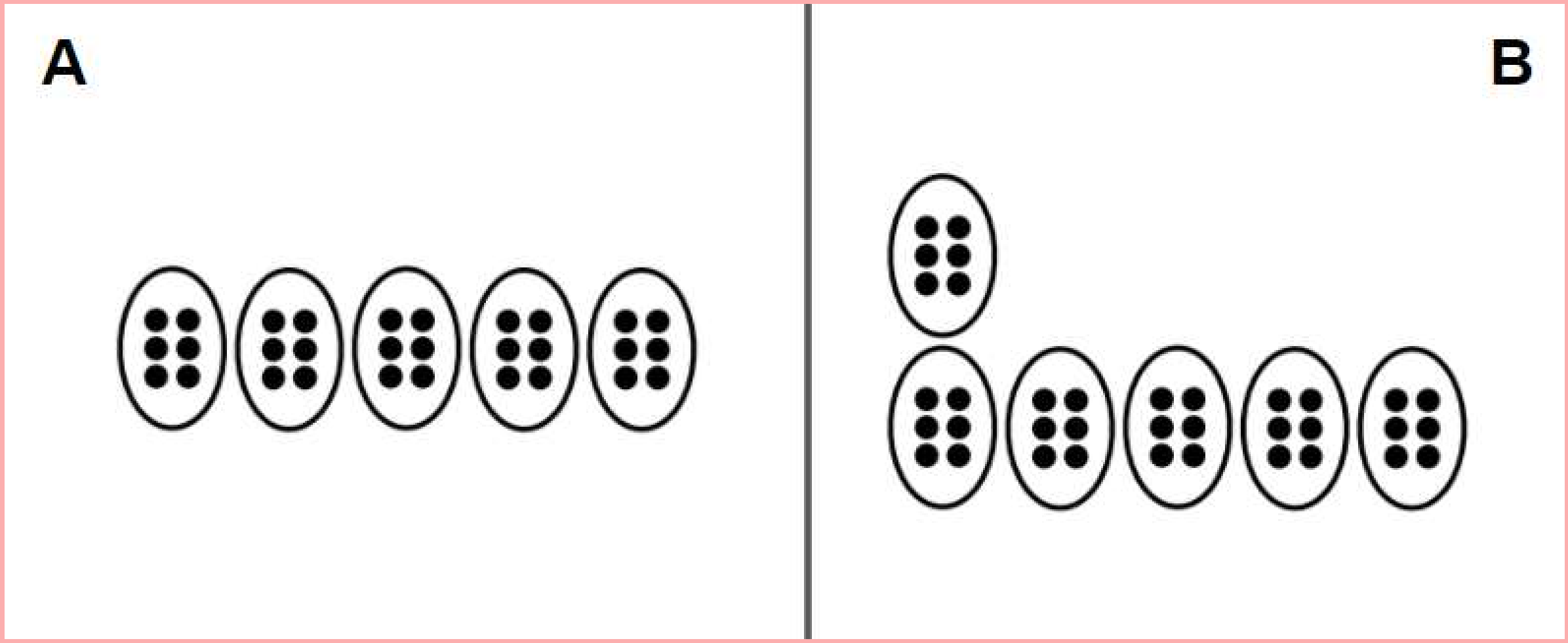

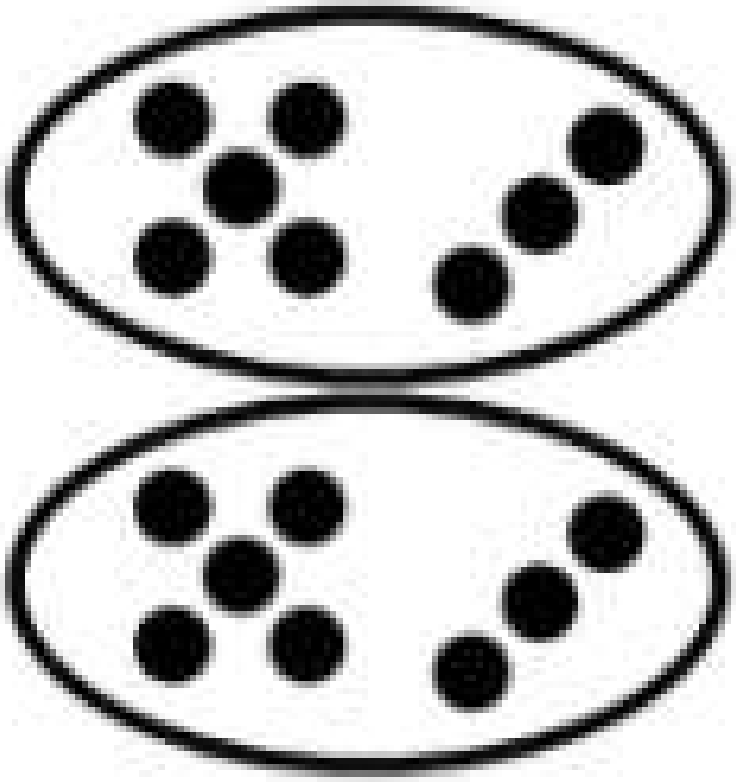

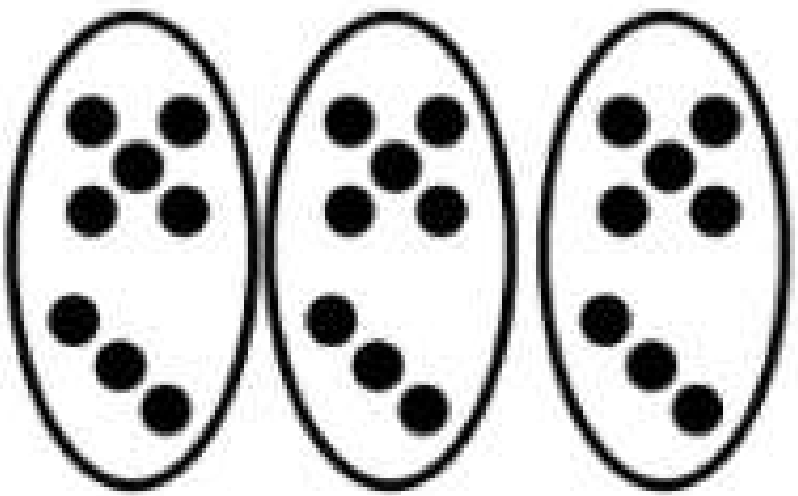

What is the connection between these two sets?

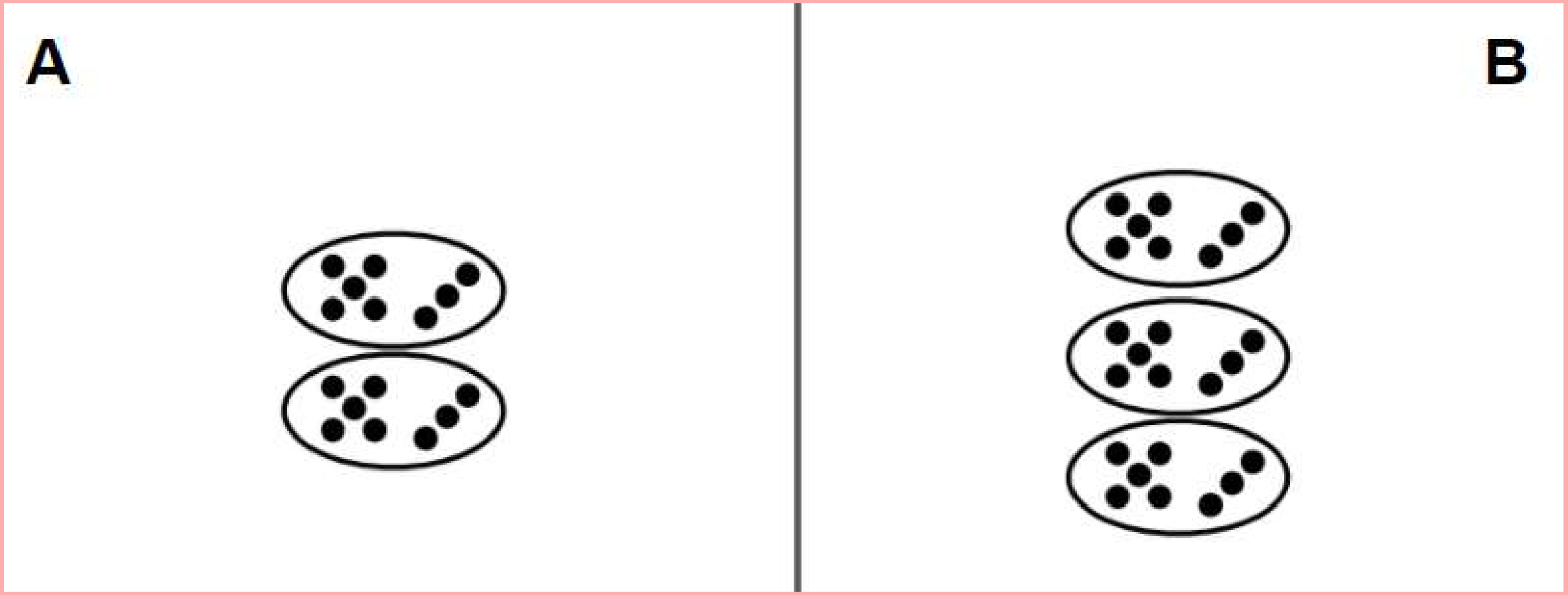

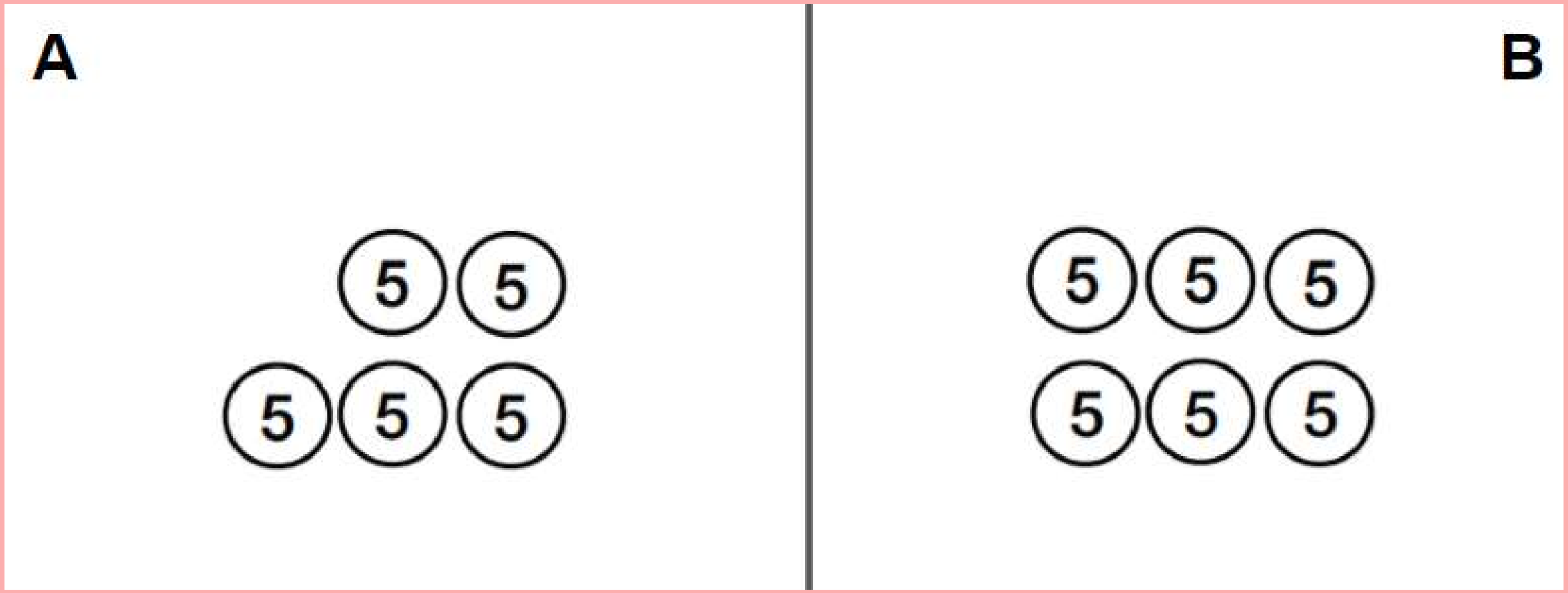

What is the connection between these two sets?

5 5

5 5 5

5 5 5

5 5 5

A
5 5
5 5 5
B
5 5 5
5 5 5

Tuesday

- Count by
- Guess My Rule

Start at 0. Count up by 10's

Finn Bao Tayah Lily Miranda Mila Axel

Jameson Owen Aichelle Gracie Greyson Skylar

Zander Amila Ambrose TeArio Sarah Hank

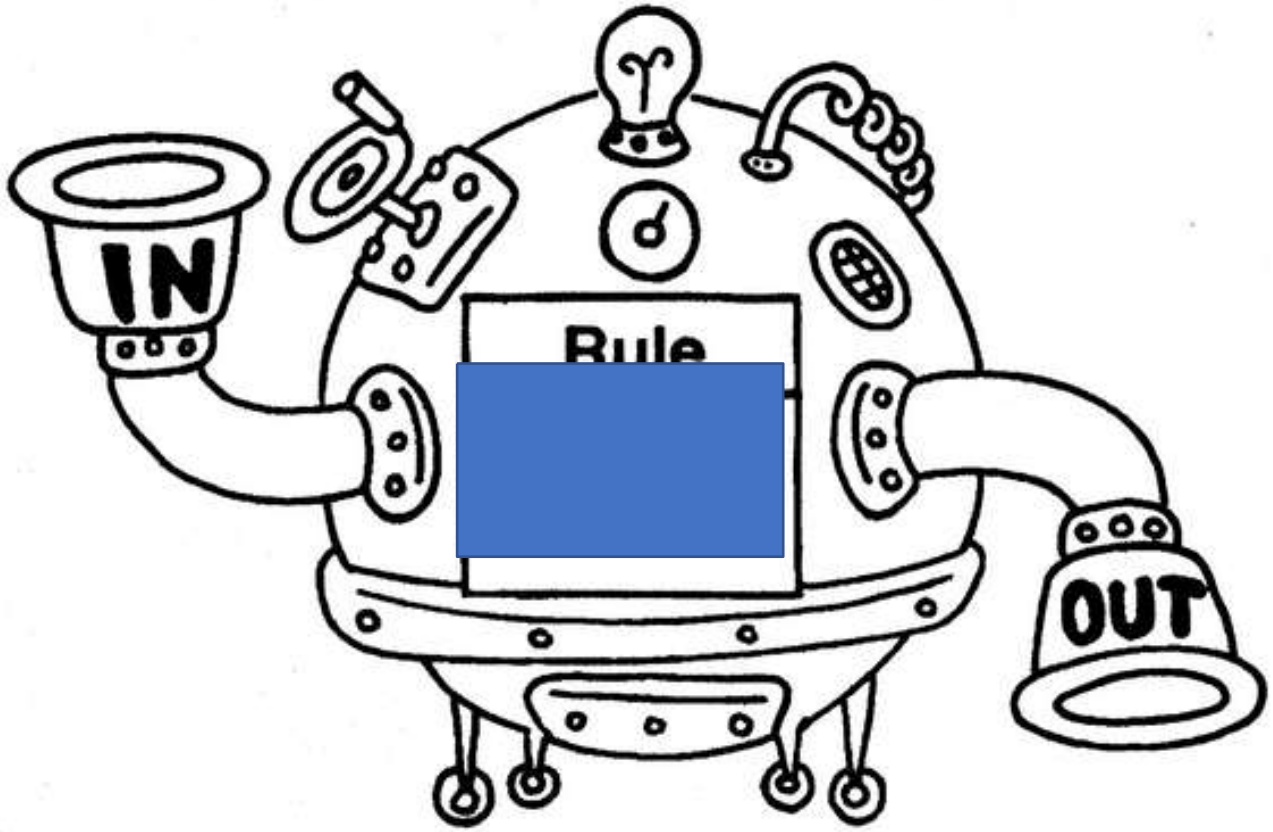

In	Out
17	27
52	62
81	91
48	
97	
197	
589	

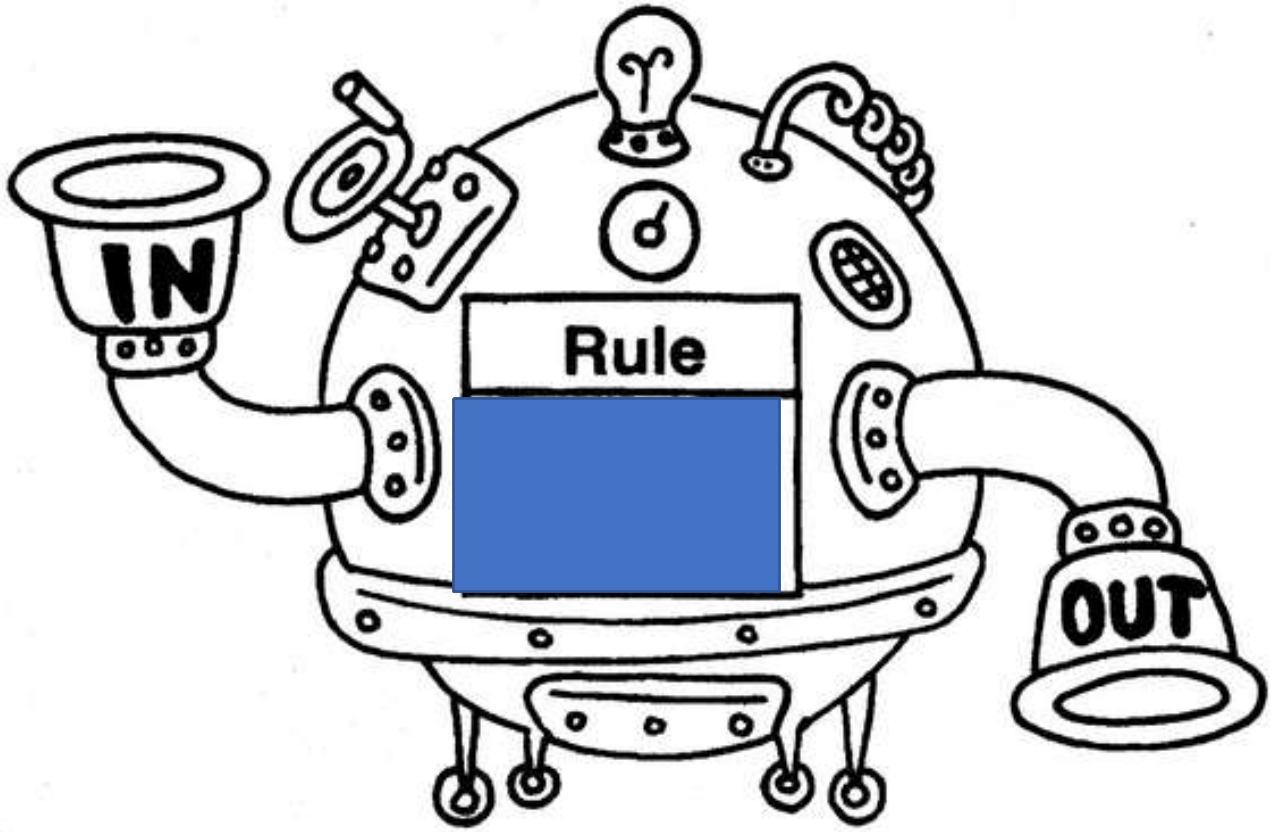

In	Out
9	18
22	44
50	100
41	
45	
121	
251	

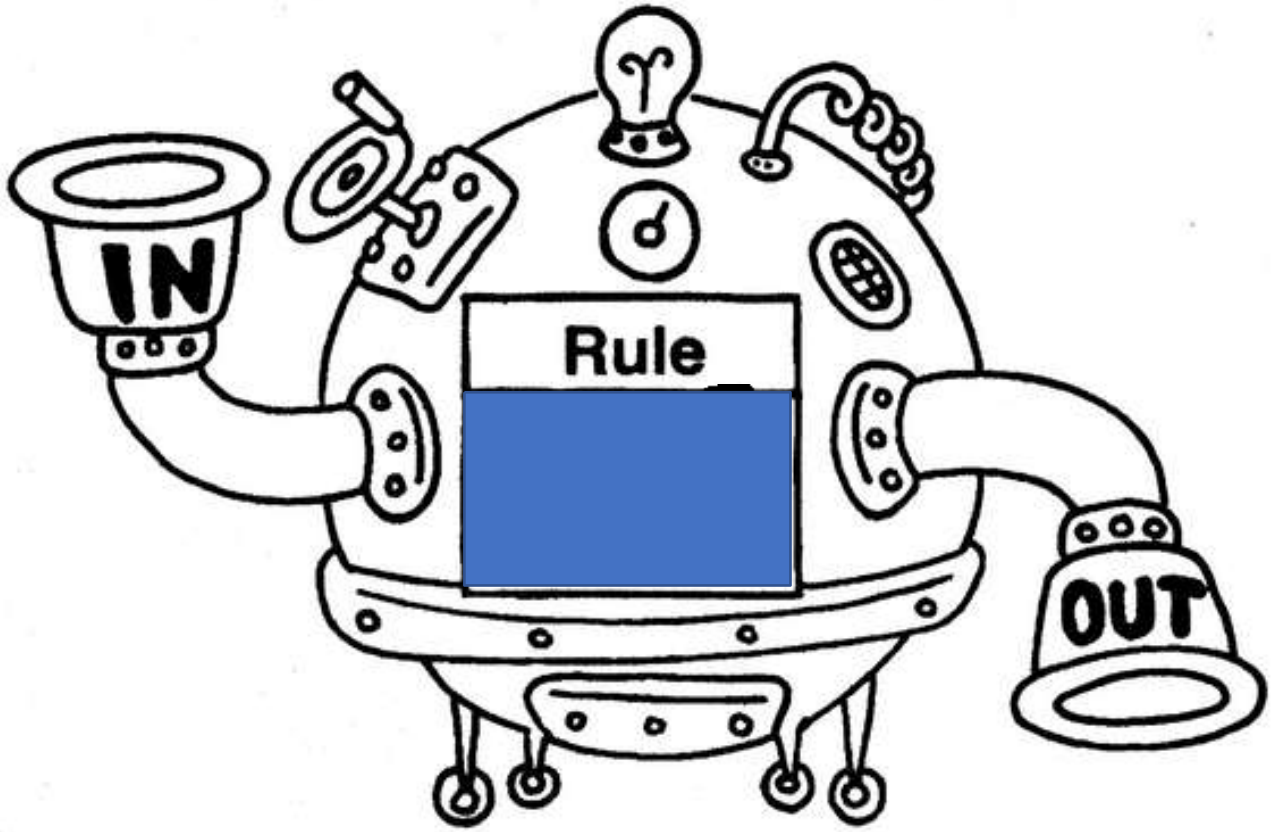

In	Out
14	8
26	20
23	17
18	
32	
51	
124	

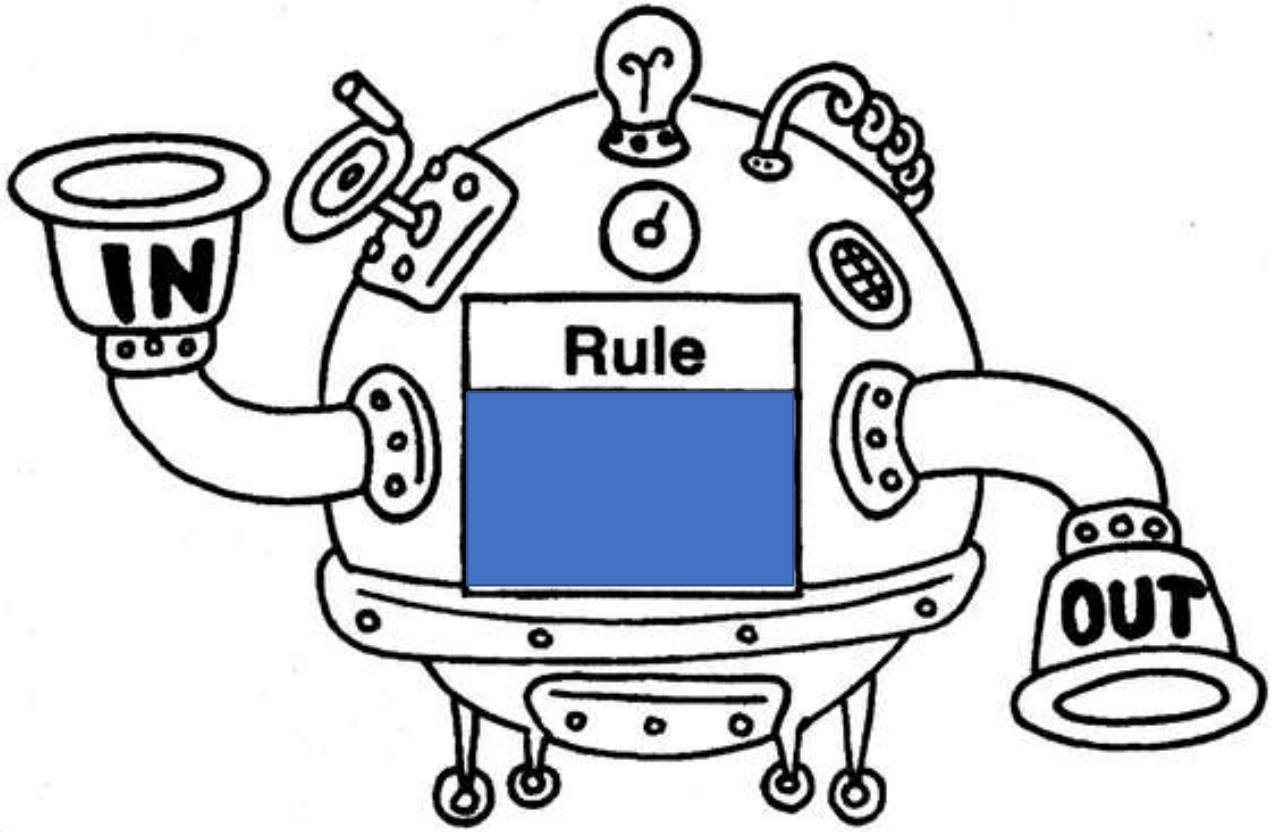

In	Out
15	9
25	19
45	39
65	
75	
95	
125	

Wednesday

- Count by
- Same or Different, WODB

Count by 10's- (write pattern vertically and look for patterns

A

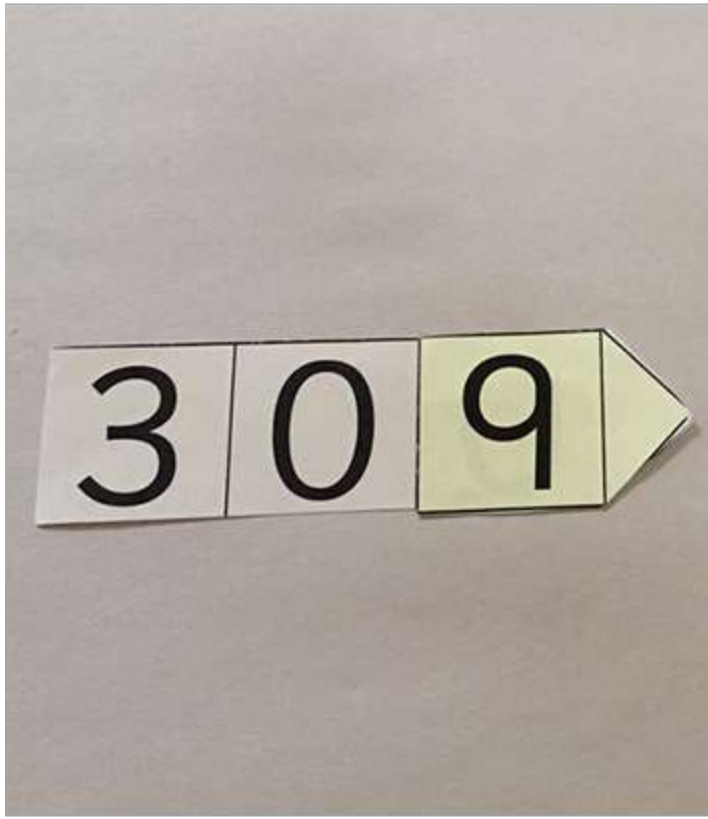

B

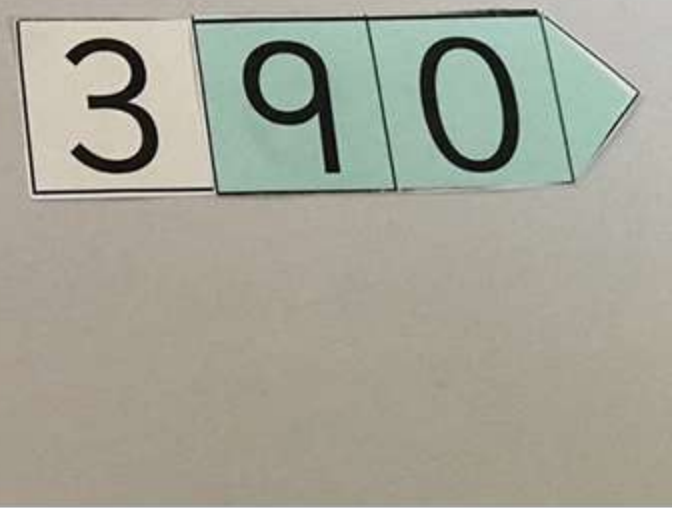

A

24 tens and 5 ones

ones

B

2 hundreds 4 tens and 5

A

23

B

$$\frac{2}{3}$$

A

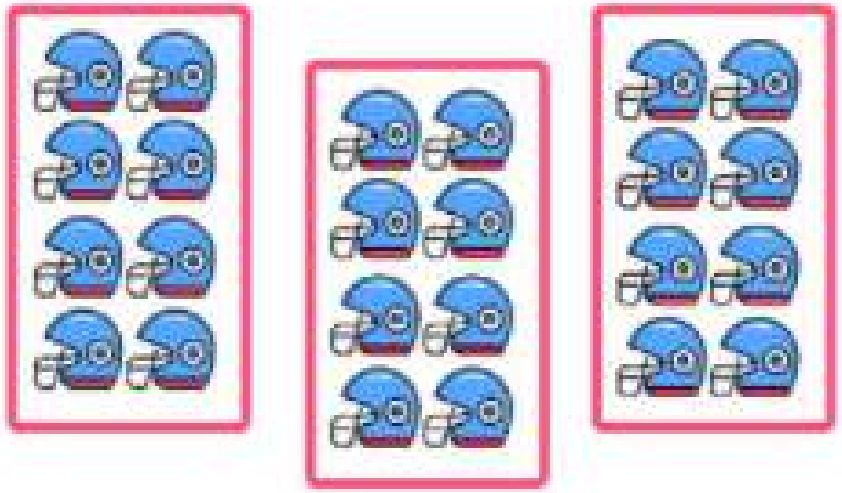

C

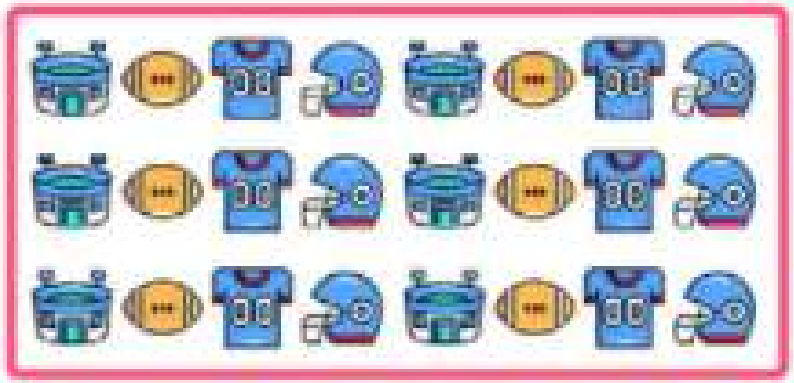

B

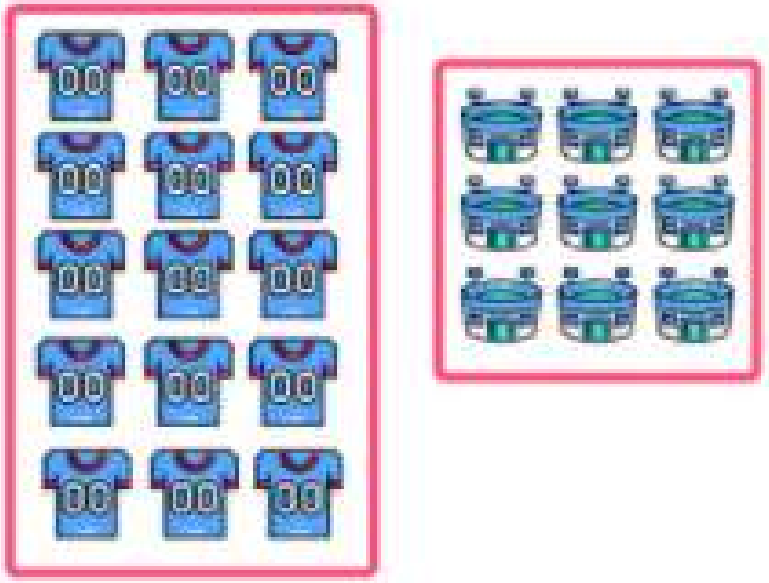

D

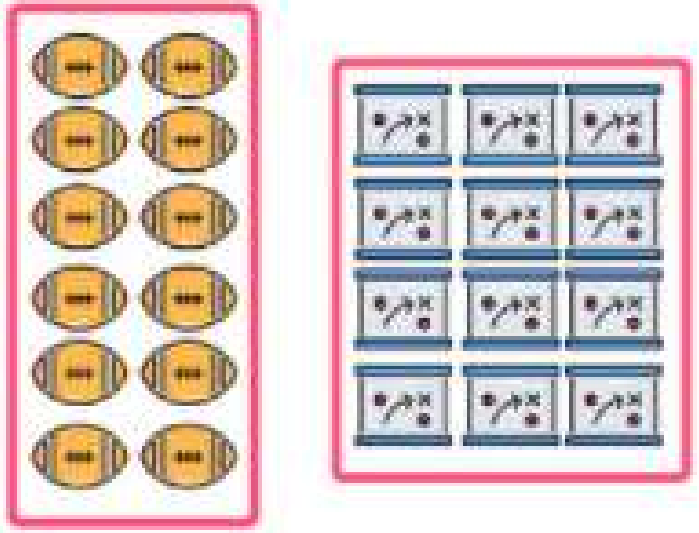

Thursday

- Count by
- Splat

Start at 135. Count up by 10's

Finn Bao Tayah Lily Miranda Mila Axel

Jameson Owen Aichelle Gracie Greyson Skylar

Zander Amila Ambrose TeArio Sarah Hank

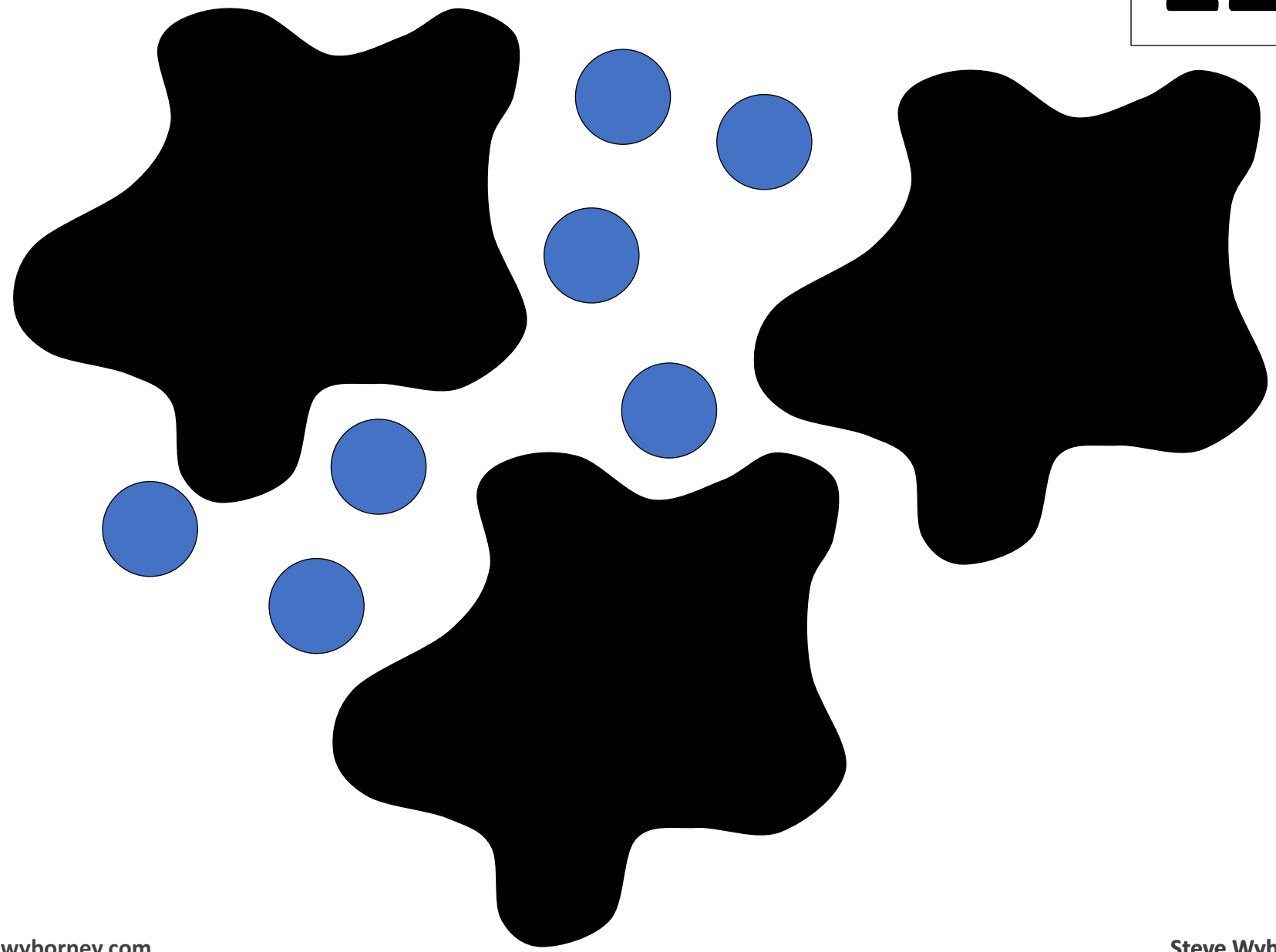

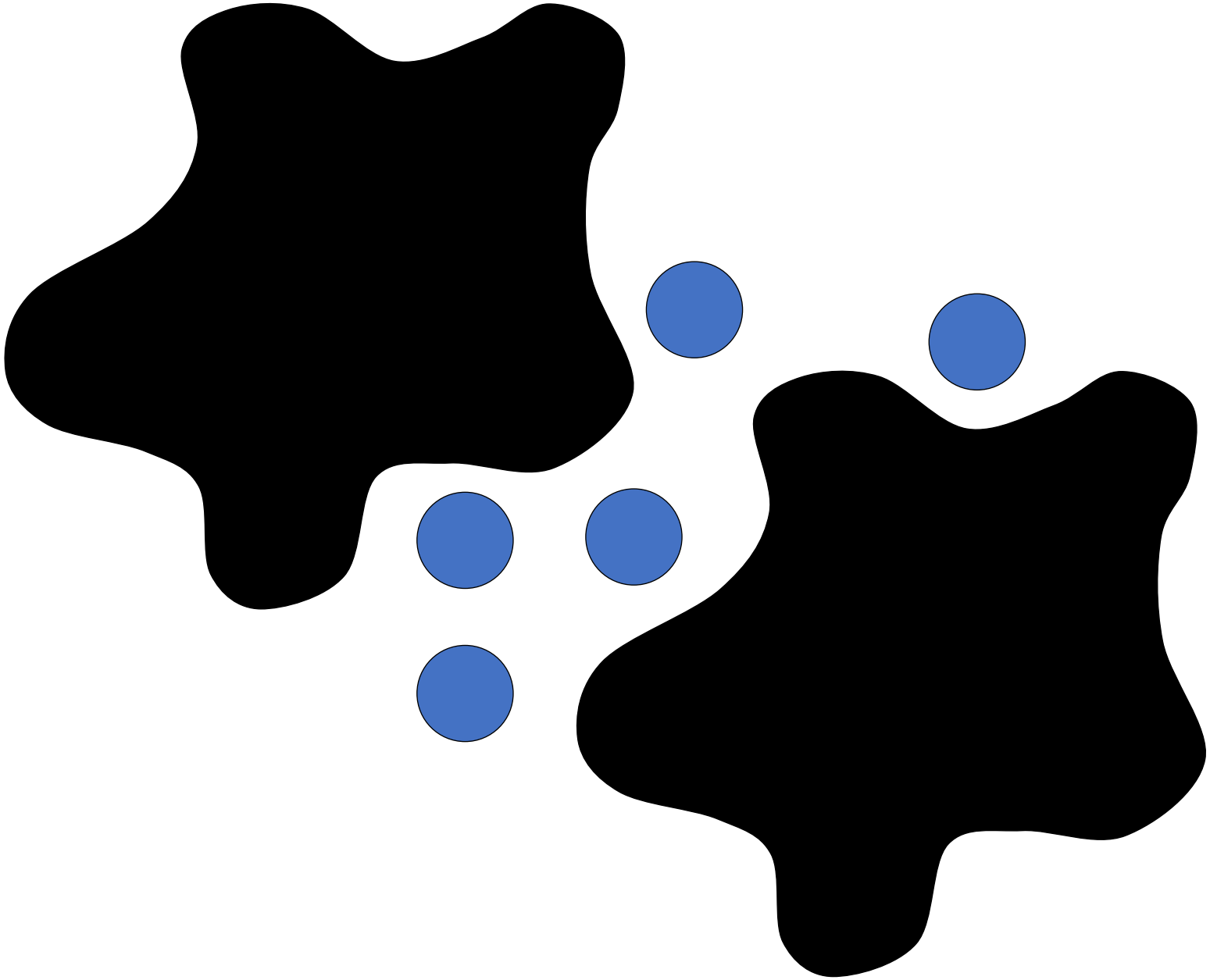

19

19

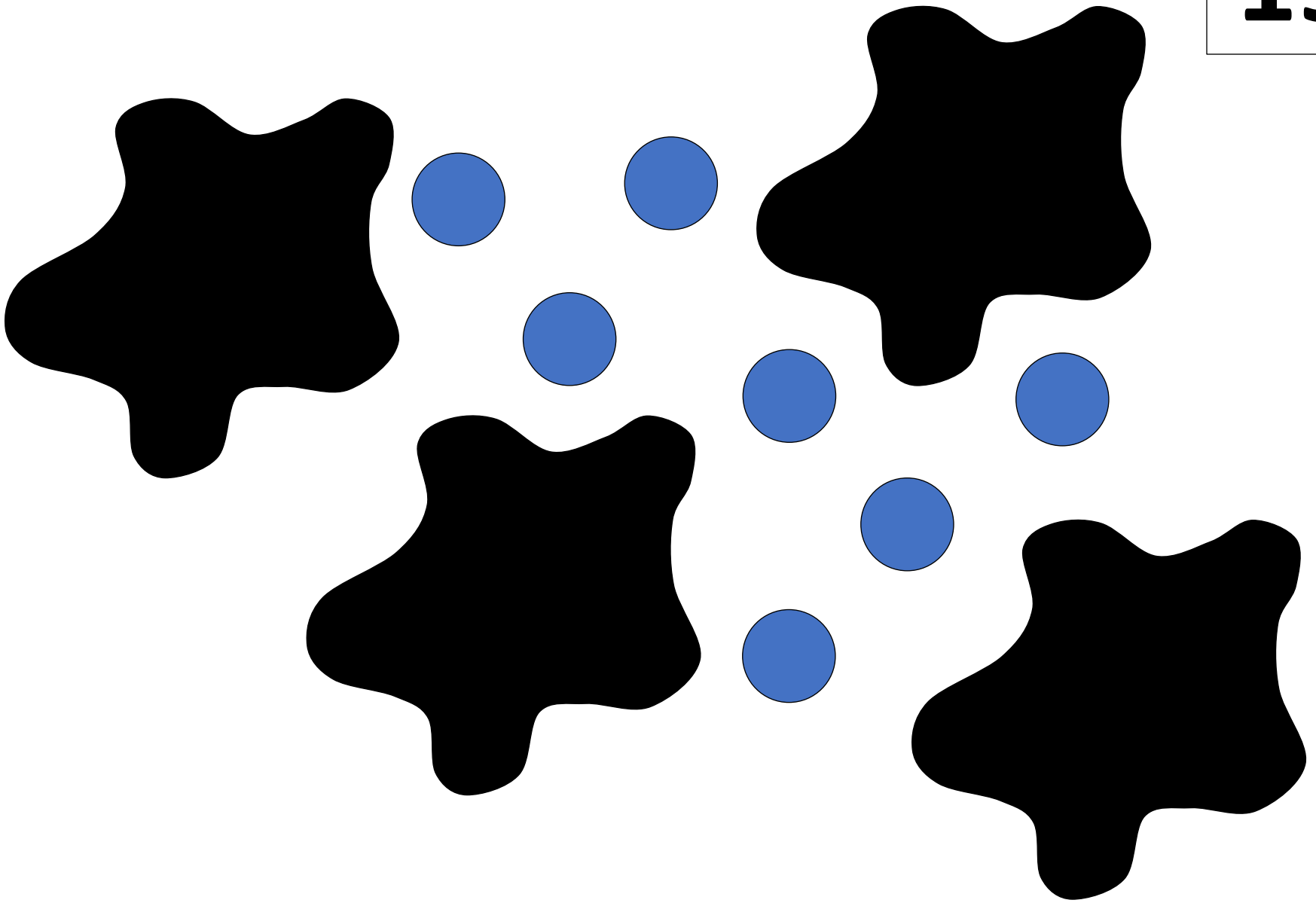

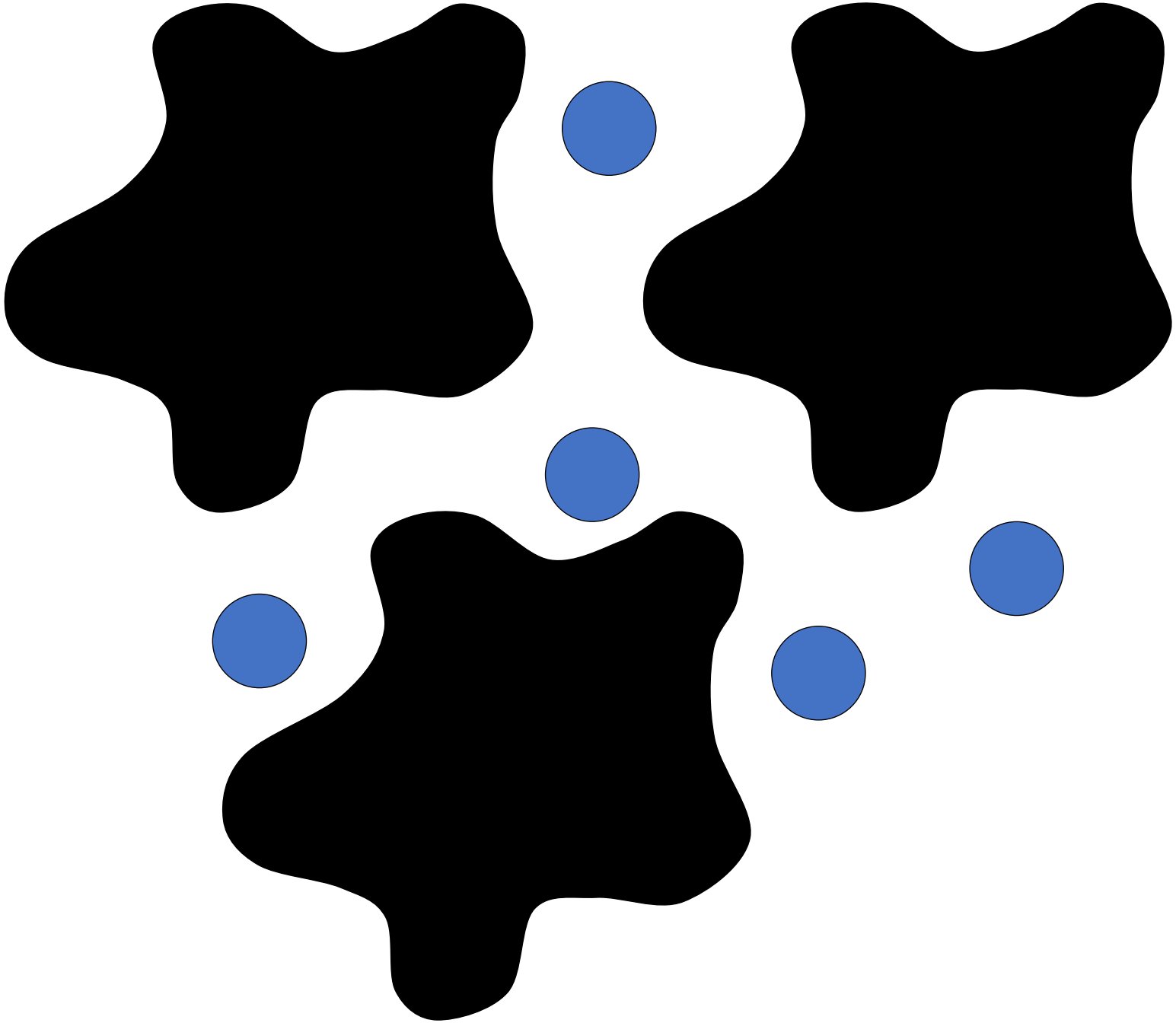

23

Steve Wyborney

Friday

- Count back by
- Esti-Mysteries

Start at 348. Count up by 10's

Jameson Owen Aichelle Gracie Greyson Skylar

Finn Bao Tayah Lily Miranda Mila Axel

Zander Amila Ambrose TeArio Sarah Hank

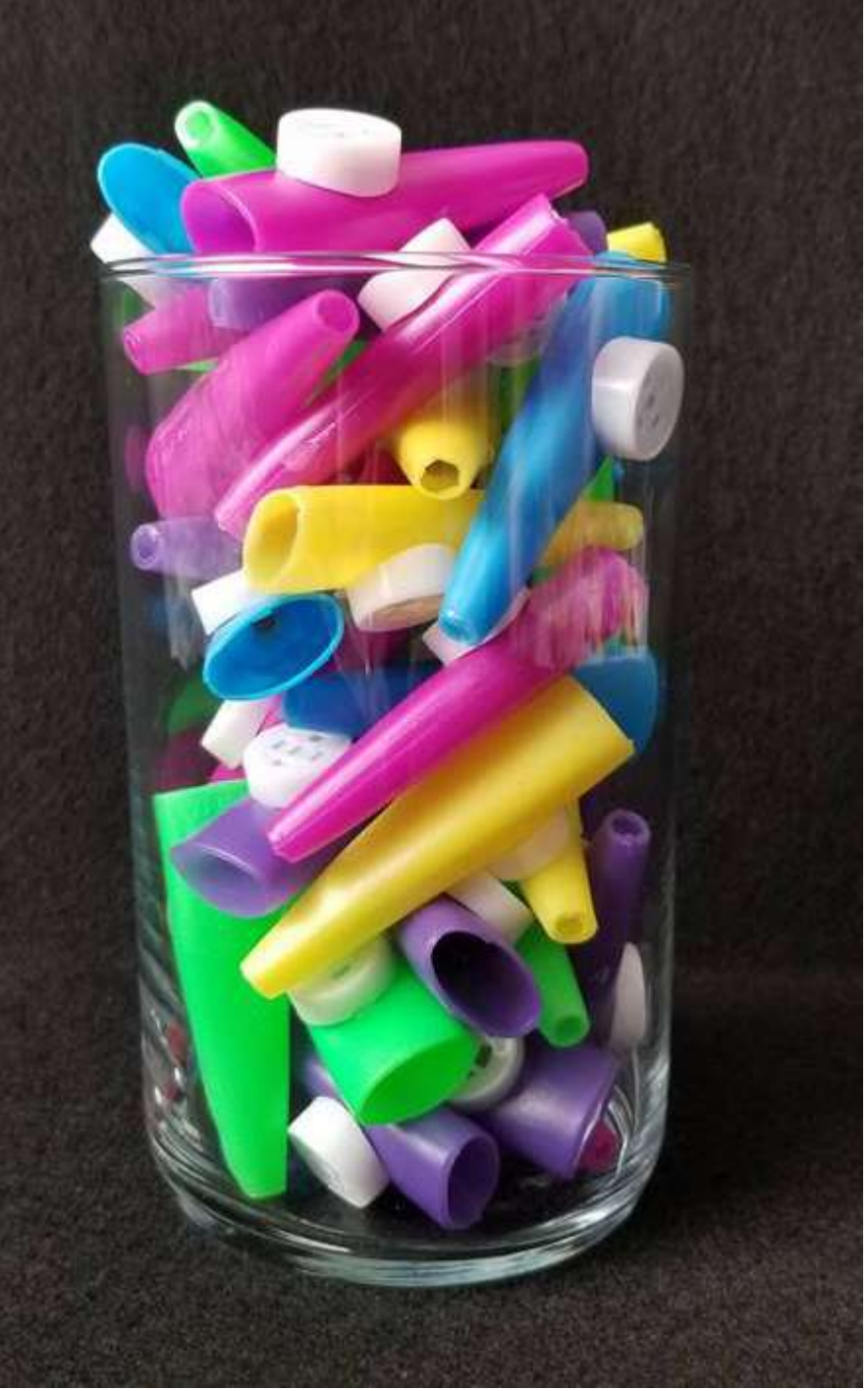

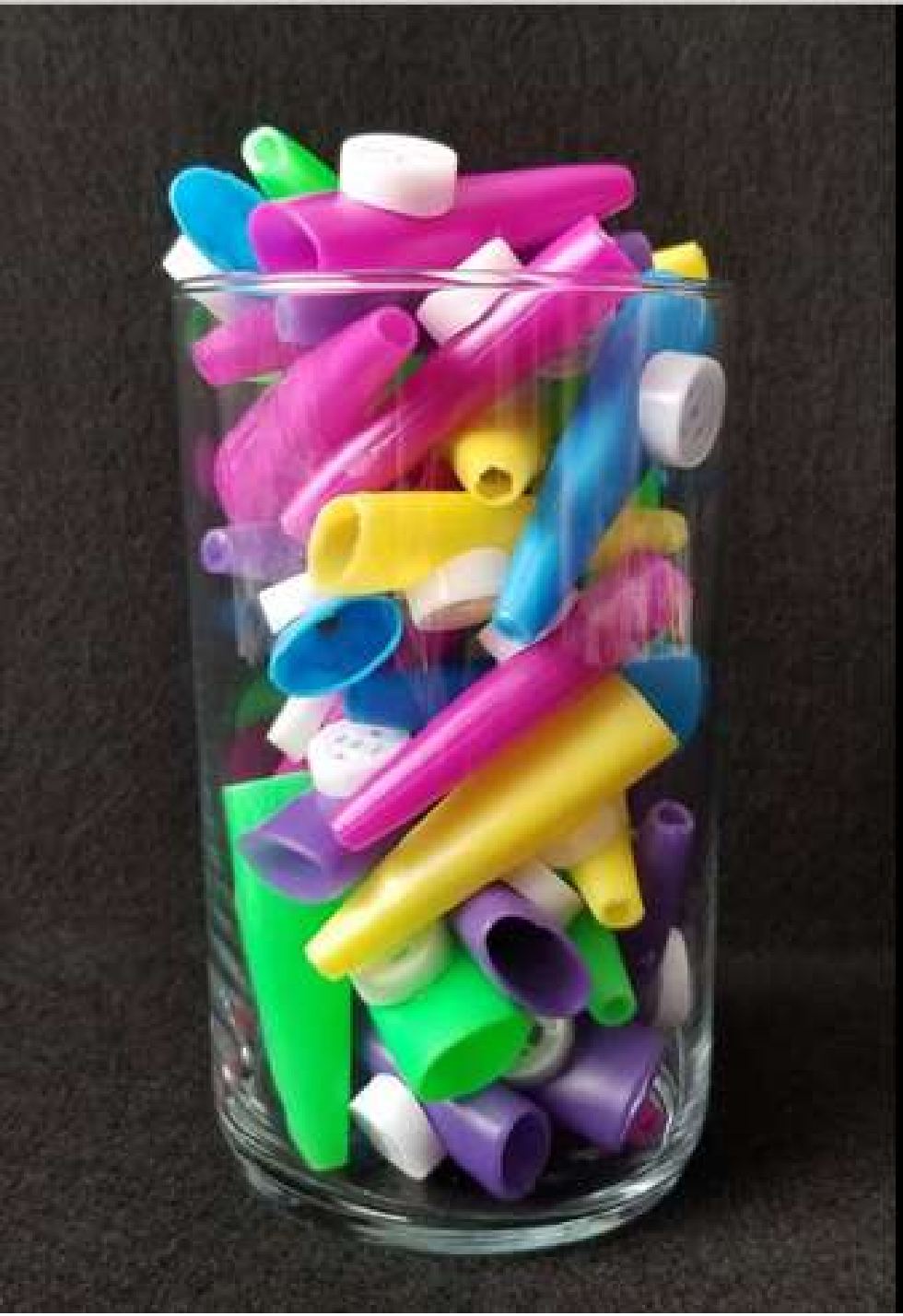

How many kazoos are in the vase?

As the clues appear, use the information to narrow the possibilities to a smaller set. After each clue, use estimation again to determine which of the remaining answers is the most reasonable.

Write down your first estimate. After each clue, you'll see if your estimate is still a possibility. After each clue, if it is no longer possible write down a new estimate – and be prepared to explain why you chose it.

1	2	3	4	5	6	7	8	9	10
11	12	13	14	15	16	17	18	19	20
21	22	23	24	25	26	27	28	29	30
31	32	33	34	35	36	37	38	39	40
41	42	43	44	45	46	47	48	49	50
51	52	53	54	55	56	57	58	59	60
61	62	63	64	65	66	67	68	69	70
71	72	73	74	75	76	77	78	79	80
81	82	83	84	85	86	87	88	89	90
91	92	93	94	95	96	97	98	99	100
101	102	103	104	105	106	107	108	109	110
111	112	113	114	115	116	117	118	119	120

Clue #1

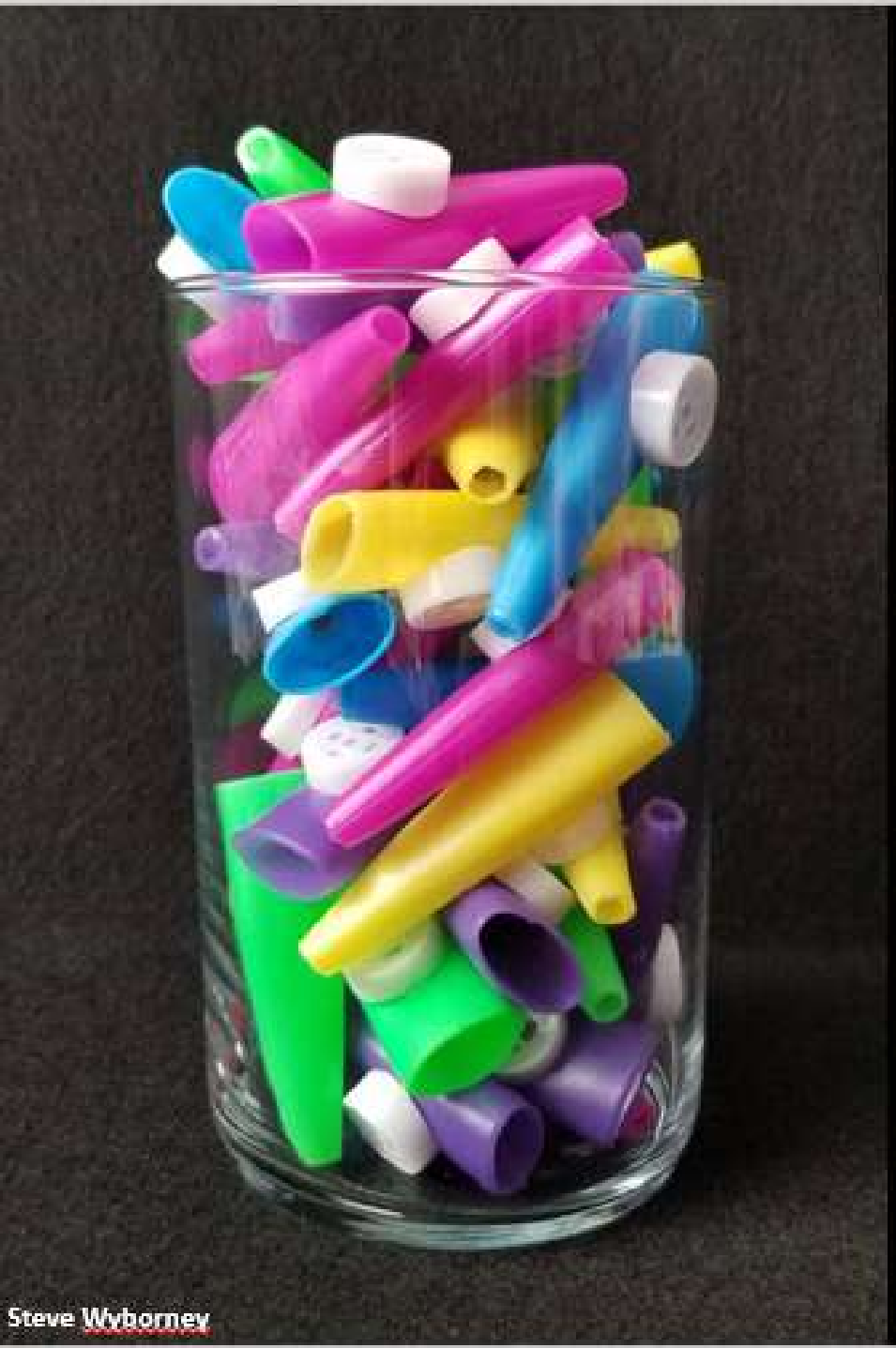

The answer is an even number that is less than 60.

1	2	3	4	5	6	7	8	9	10
11	12	13	14	15	16	17	18	19	20
21	22	23	24	25	26	27	28	29	30
31	32	33	34	35	36	37	38	39	40
41	42	43	44	45	46	47	48	49	50
51	52	53	54	55	56	57	58	59	60
61	62	63	64	65	66	67	68	69	70
71	72	73	74	75	76	77	78	79	80
81	82	83	84	85	86	87	88	89	90
91	92	93	94	95	96	97	98	99	100
101	102	103	104	105	106	107	108	109	110
111	112	113	114	115	116	117	118	119	120

Clue #1

The answer is an even number that is less than 60.

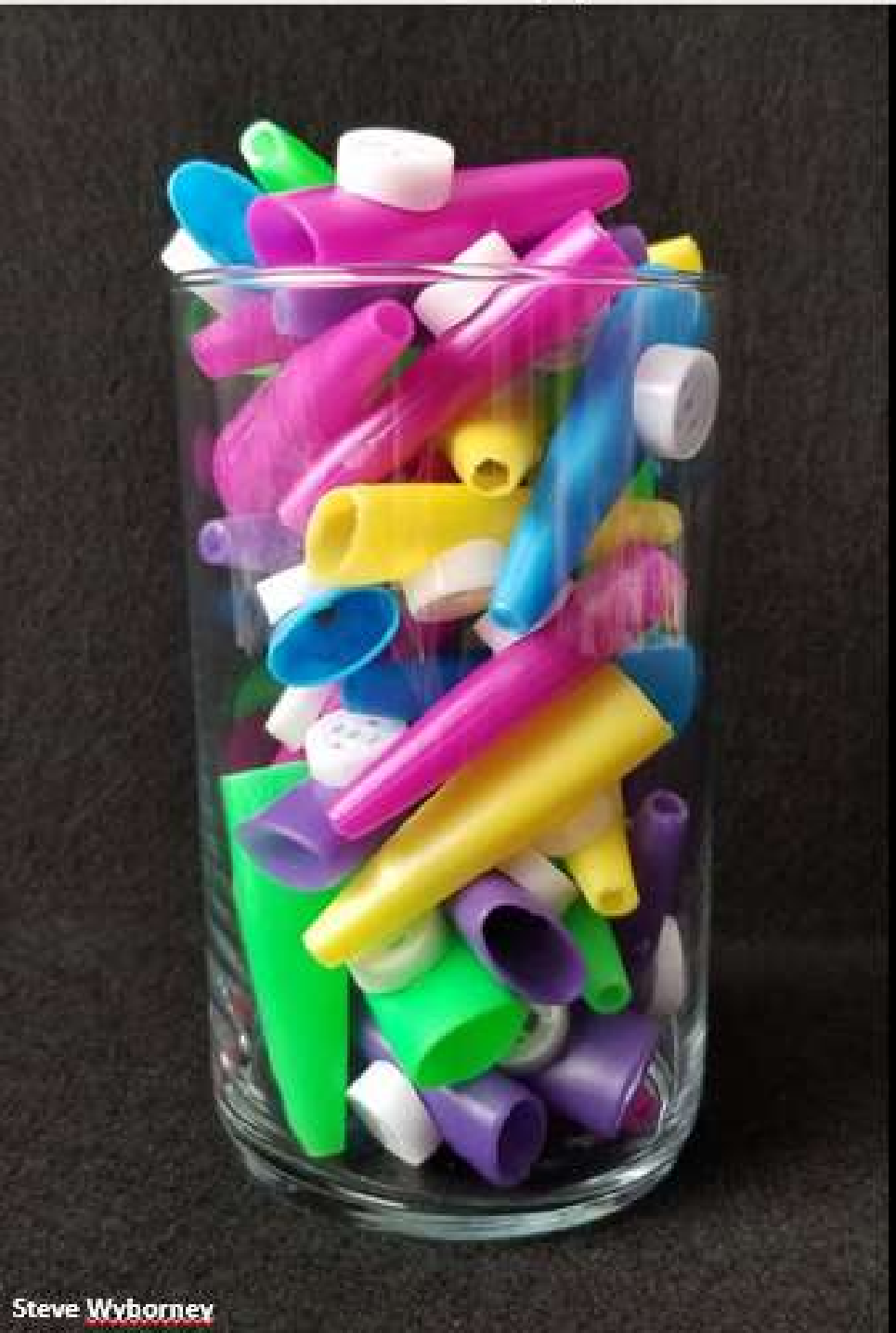

Clue #2

Count by tens to 50 and cross of all those numbers.

1	2	3	4	5	6	7	8	9	10
11	12	13	14	15	16	17	18	19	20
21	22	23	24	25	26	27	28	29	30
31	32	33	34	35	36	37	38	39	40
41	42	43	44	45	46	47	48	49	50
51	52	53	54	55	56	57	58	59	60
61	62	63	64	65	66	67	68	69	70
71	72	73	74	75	76	77	78	79	80
81	82	83	84	85	86	87	88	89	90
91	92	93	94	95	96	97	98	99	100
101	102	103	104	105	106	107	108	109	110
111	112	113	114	115	116	117	118	119	120

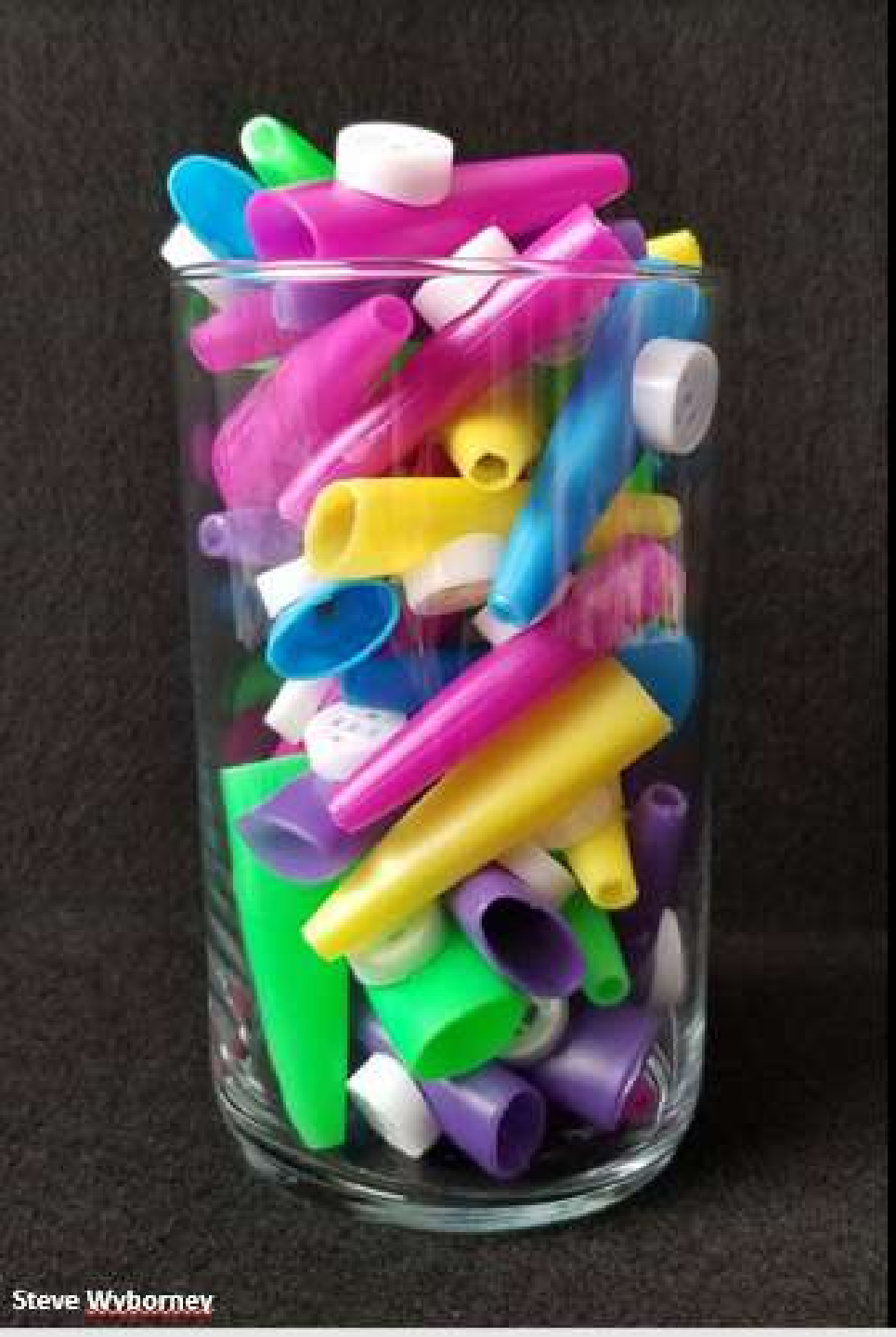

Clue #1

The answer is an even number that is less than 60.

Clue #2

Count by tens to 50 and cross of all those numbers.

Clue #3

"Kazoo" is spelled with 2 o's. However, the digit 2 is not in the answer.

1	2	3	4	5	6	7	8	9	10
11	12	13	14	15	16	17	18	19	20
21	22	23	24	25	26	27	28	29	30
31	32	33	34	35	36	37	38	39	40
41	42	43	44	45	46	47	48	49	50
51	52	53	54	55	56	57	58	59	60
61	62	63	64	65	66	67	68	69	70
71	72	73	74	75	76	77	78	79	80
81	82	83	84	85	86	87	88	89	90
91	92	93	94	95	96	97	98	99	100
101	102	103	104	105	106	107	108	109	110
111	112	113	114	115	116	117	118	119	120

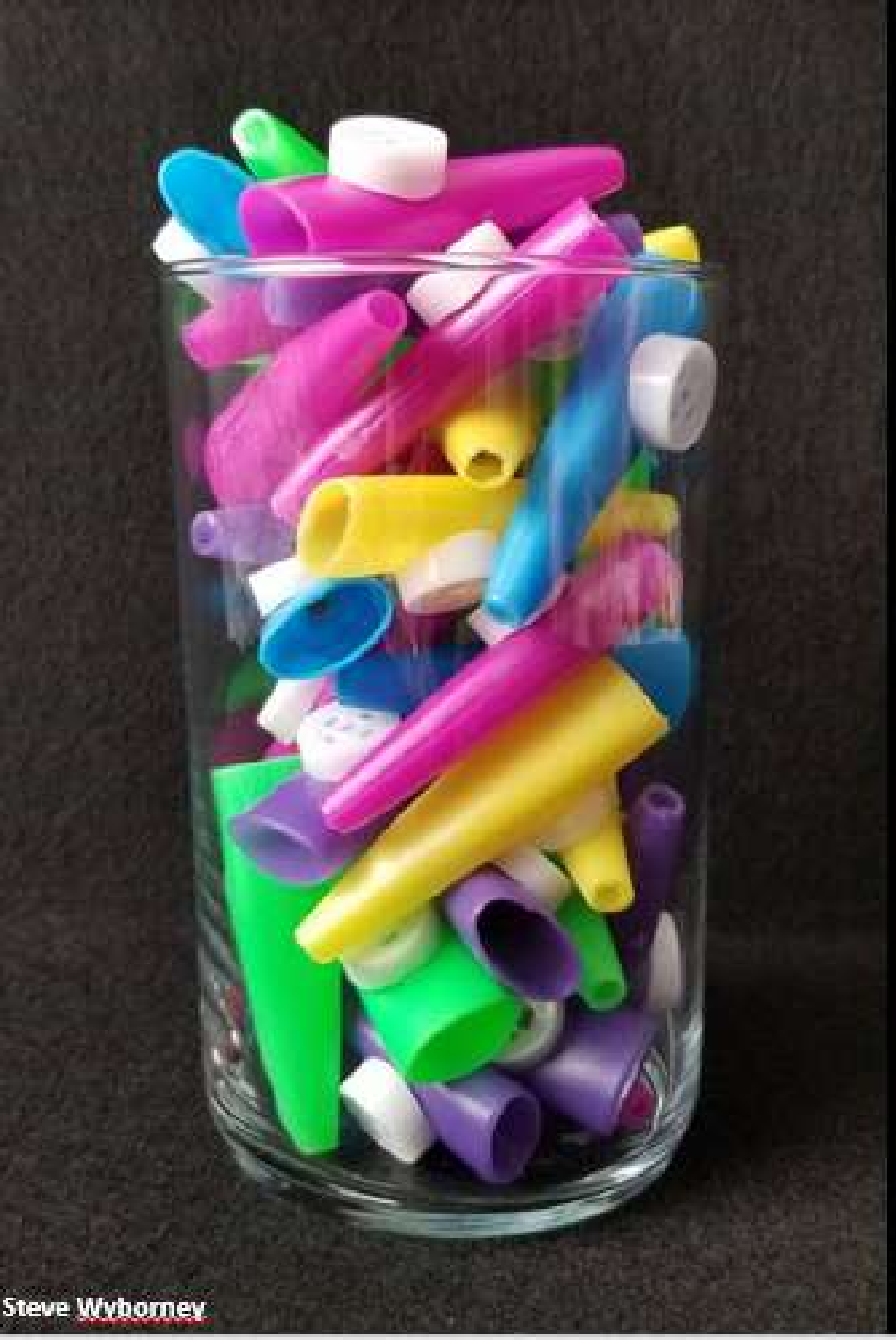

Clue #1

The answer is an even number that is less than 60.

Clue #2

Count by tens to 50 and cross of all those numbers.

Clue #3

"Kazoo" is spelled with 2 o's. However, the digit 2 is not in the answer.

Clue #4

The answer does not include the digit 8.

1	2	3	4	5	6	7	8	9	10
11	12	13	14	15	16	17	18	19	20
21	22	23	24	25	26	27	28	29	30
31	32	33	34	35	36	37	38	39	40
41	42	43	44	45	46	47	48	49	50
51	52	53	54	55	56	57	58	59	60
61	62	63	64	65	66	67	68	69	70
71	72	73	74	75	76	77	78	79	80
81	82	83	84	85	86	87	88	89	90
91	92	93	94	95	96	97	98	99	100
101	102	103	104	105	106	107	108	109	110
111	112	113	114	115	116	117	118	119	120

Clue #1

The answer is an even number that is less than 60.

Clue #2

Count by tens to 50 and cross of all those numbers.

Clue #3

"Kazoo" is spelled with 2 o's. However, the digit 2 is not in the answer.

Clue #4

The answer does not include the digit 8.

Clue #5

The answer does not include the digit 4.

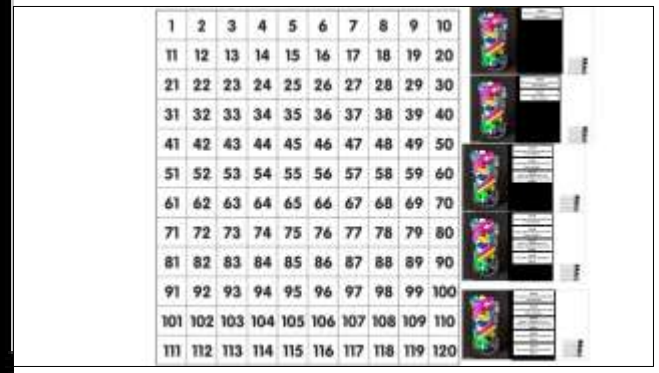

1	2	3	4	5	6	7	8	9	10
11	12	13	14	15	16	17	18	19	20
21	22	23	24	25	26	27	28	29	30
31	32	33	34	35	36	37	38	39	40
41	42	43	44	45	46	47	48	49	50
51	52	53	54	55	56	57	58	59	60
61	62	63	64	65	66	67	68	69	70
71	72	73	74	75	76	77	78	79	80
81	82	83	84	85	86	87	88	89	90
91	92	93	94	95	96	97	98	99	100
101	102	103	104	105	106	107	108	109	110
111	112	113	114	115	116	117	118	119	120

1	2	3	4	5	6	7	8	9	10
11	12	13	14	15	16	17	18	19	20
21	22	23	24	25	26	27	28	29	30
31	32	33	34	35	36	37	38	39	40
41	42	43	44	45	46	47	48	49	50
51	52	53	54	55	56	57	58	59	60
61	62	63	64	65	66	67	68	69	70
71	72	73	74	75	76	77	78	79	80
81	82	83	84	85	86	87	88	89	90
91	92	93	94	95	96	97	98	99	100
101	102	103	104	105	106	107	108	109	110
111	112	113	114	115	116	117	118	119	120

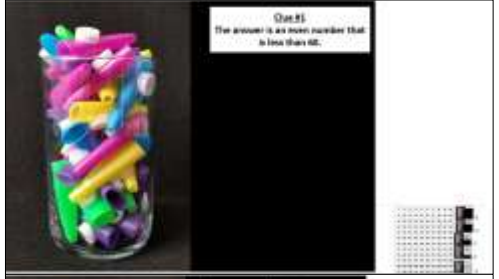

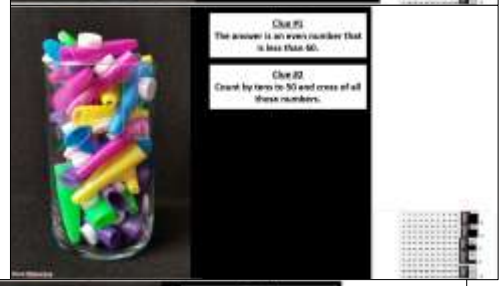

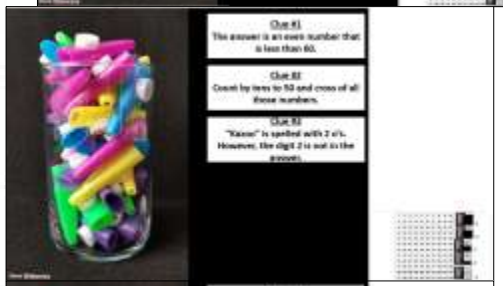

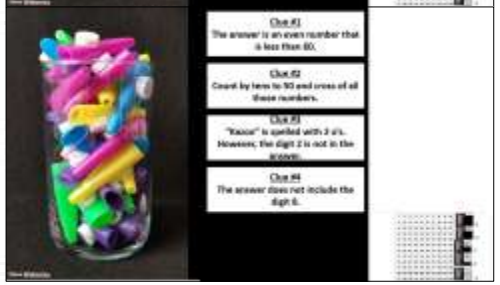

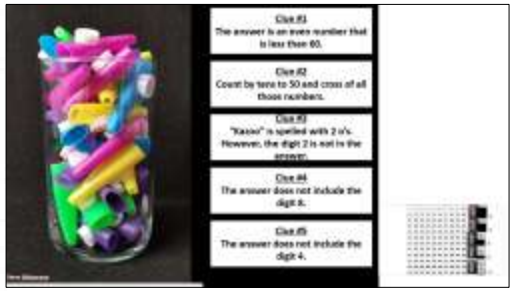