Monday

- Count by
- Quick Pictures

Count by 2's

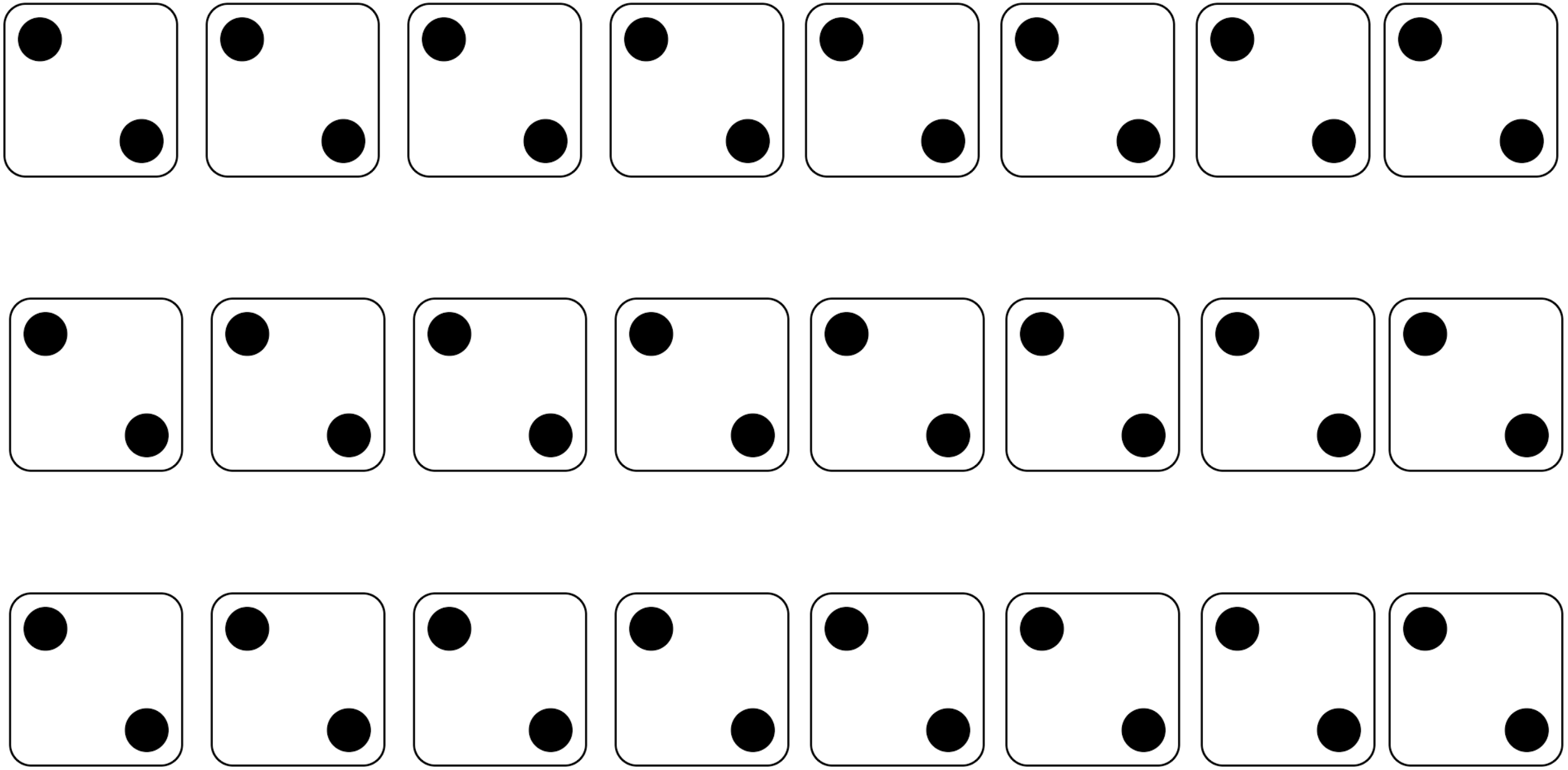

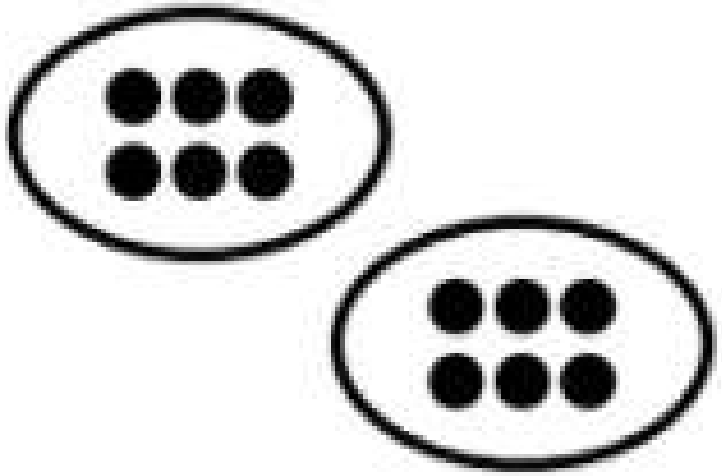

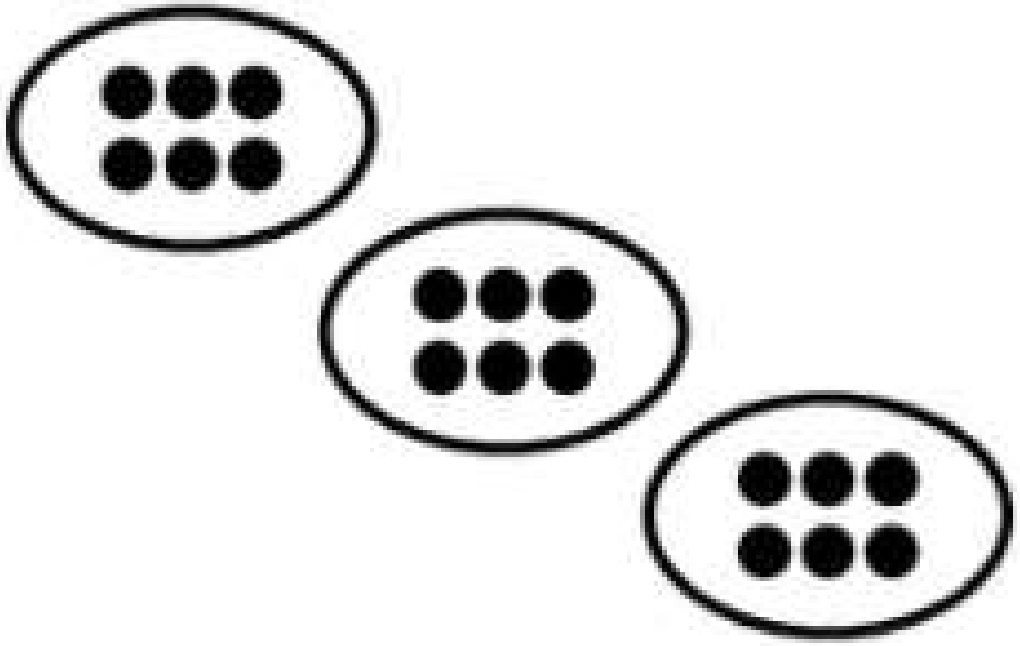

What is the connection between these two sets?

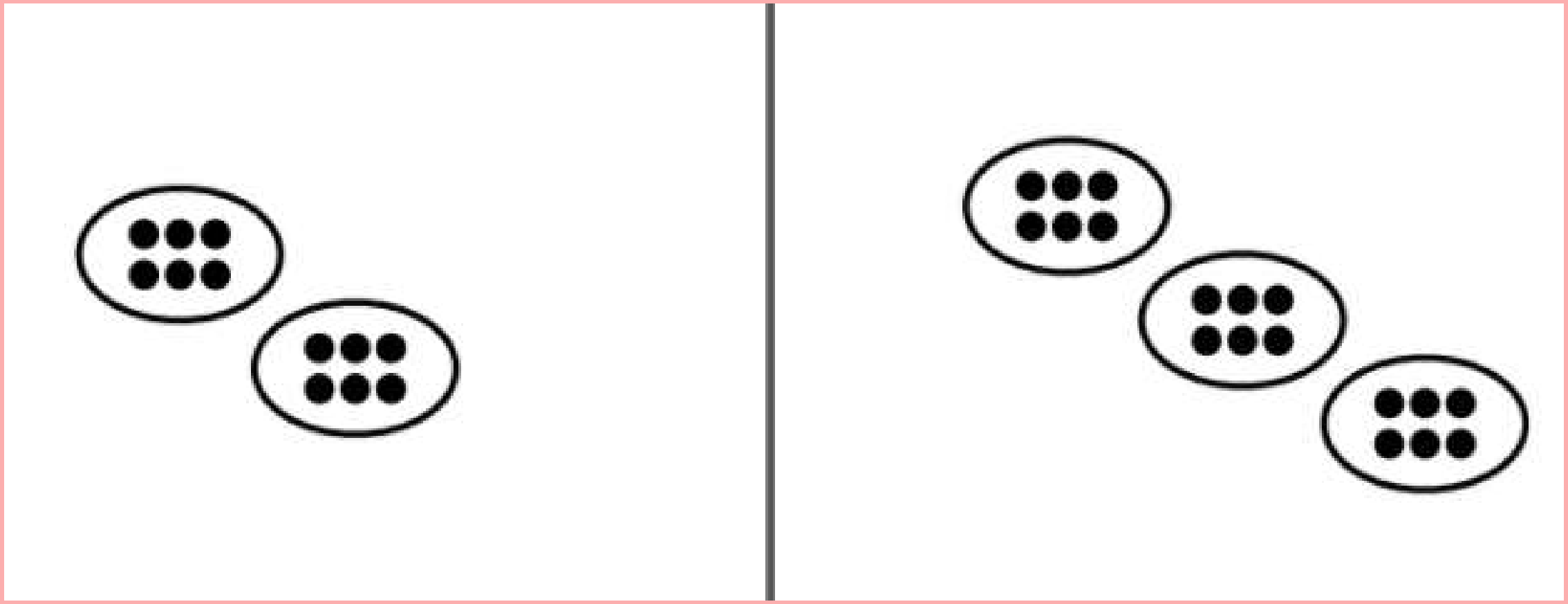

7

7

7 7

7

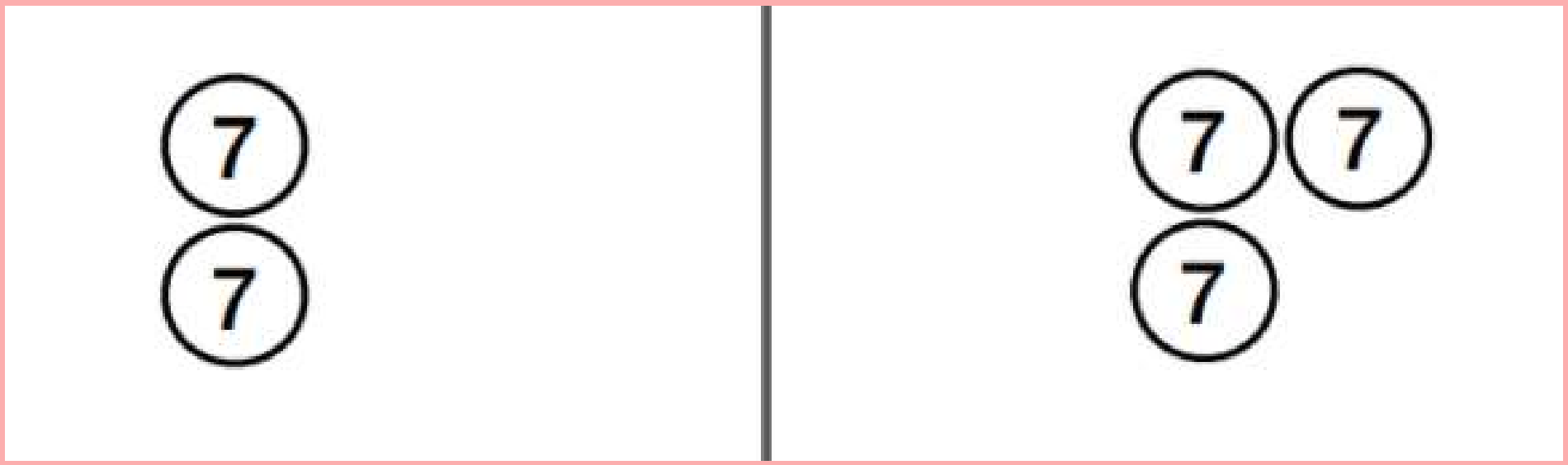

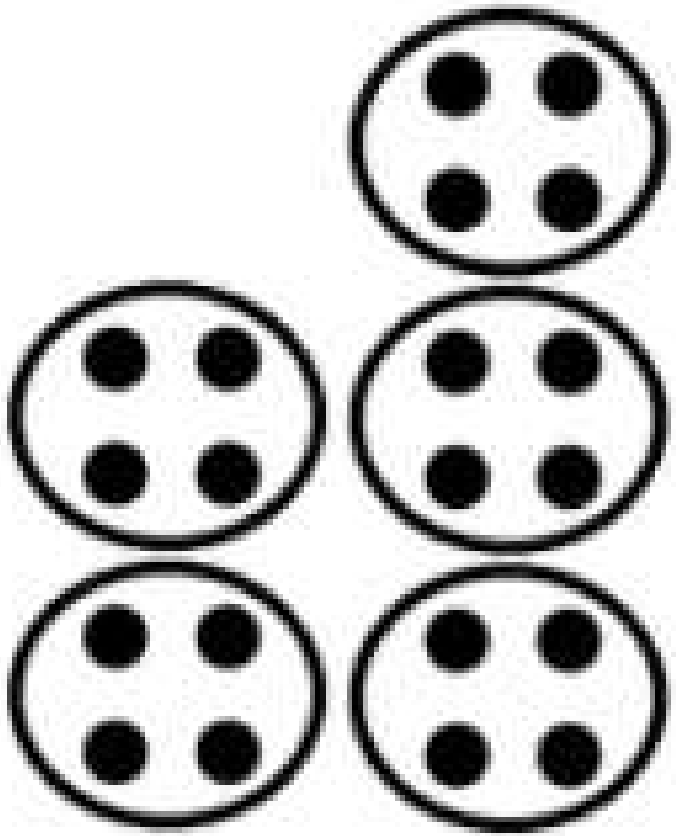

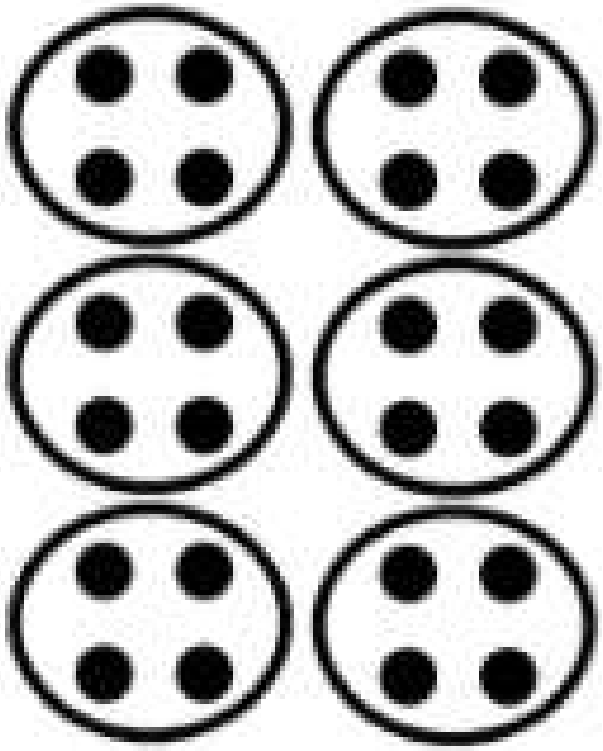

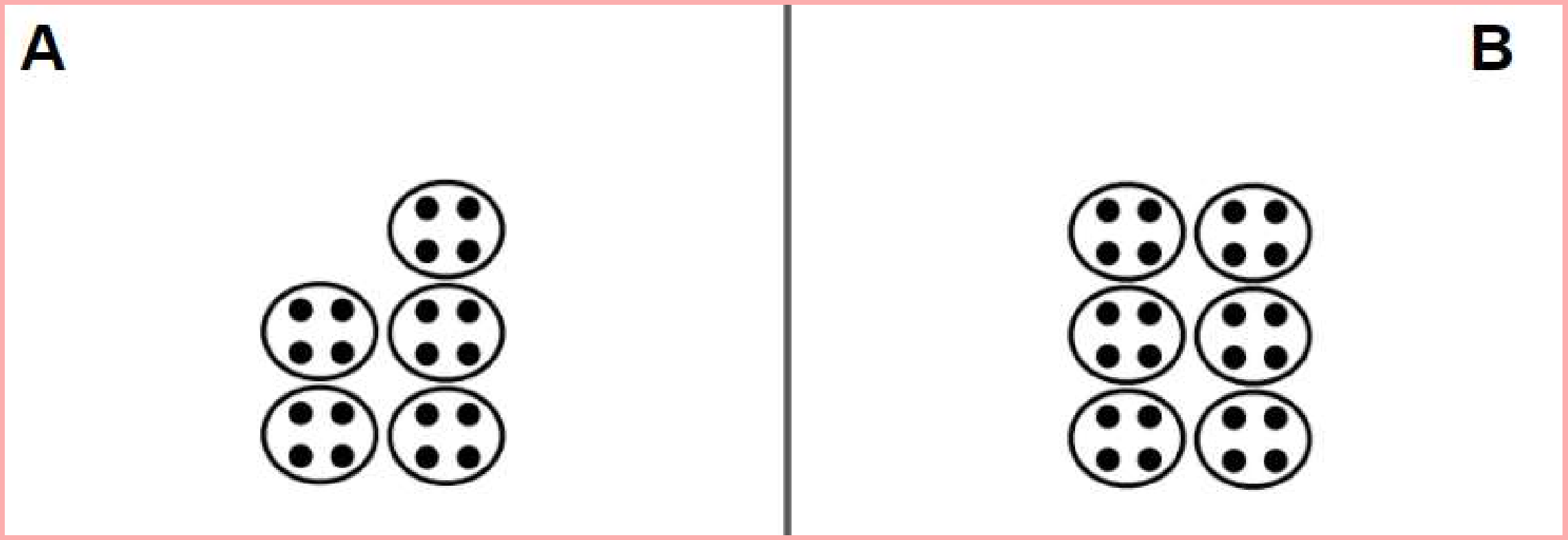

What is the connection between these two sets?

A
B

Tuesday

- Count by
- Guess My Rule

Start at 0. Count up by 2's

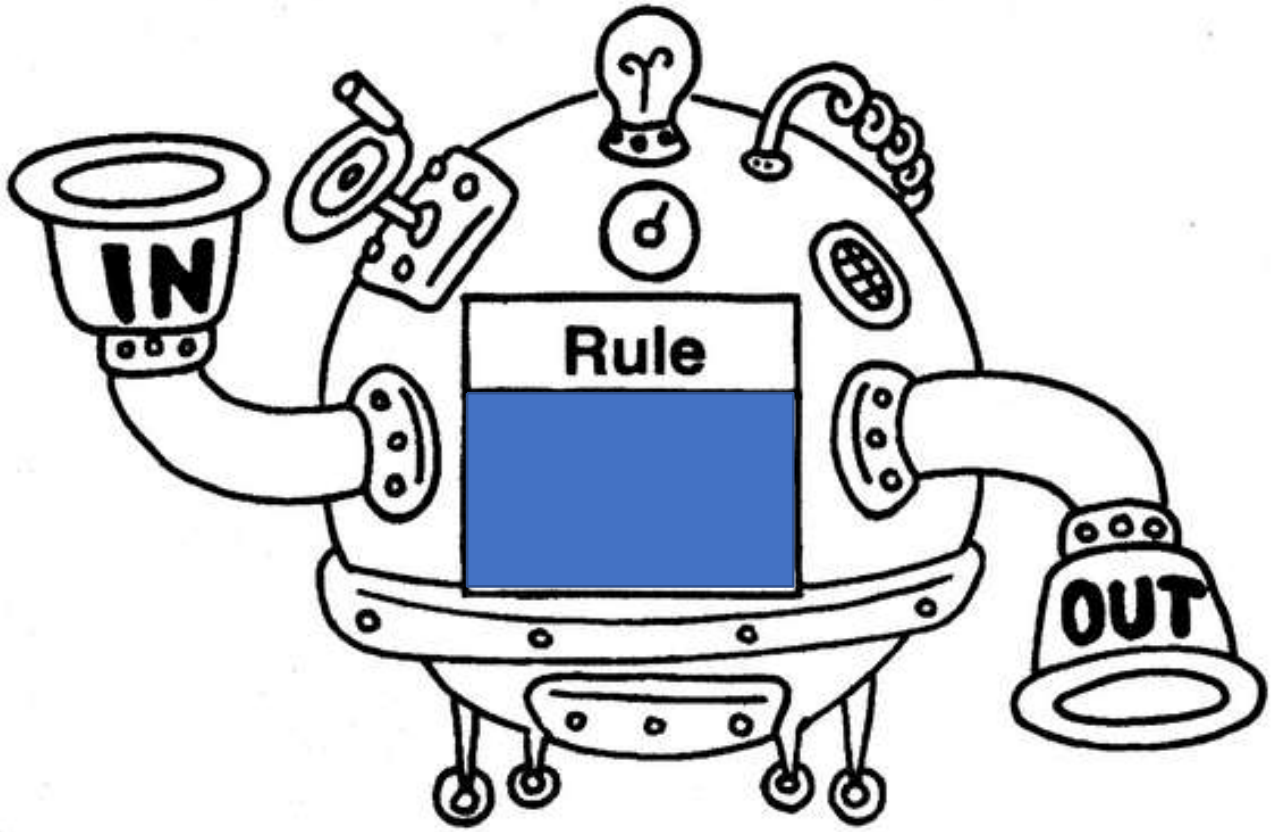

Finn Bao Tayah Lily Miranda Mila Axel

Jameson Owen Aichelle Gracie Greyson Skylar

Zander Amila Ambrose TeArio Sarah Hank

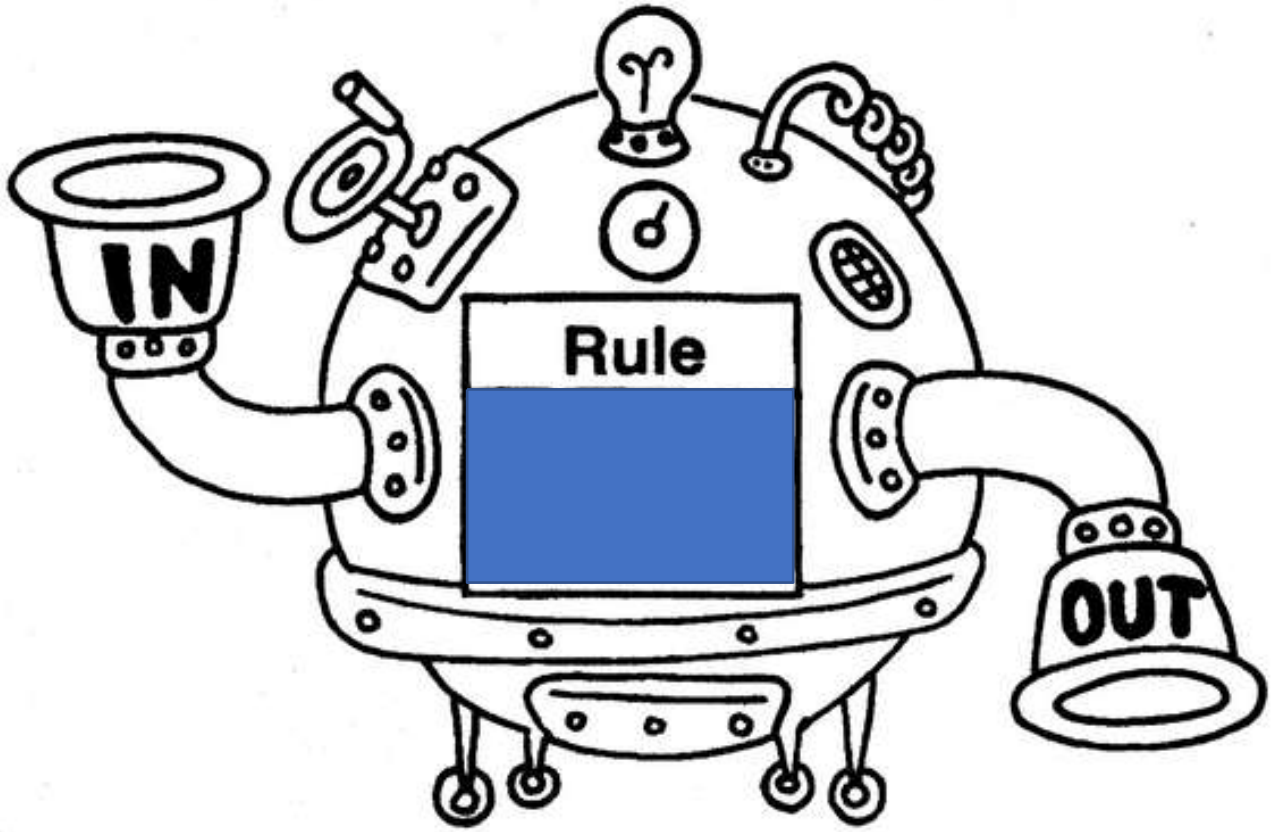

In	Out
12	14
19	21
36	38
136	
149	
598	
791	

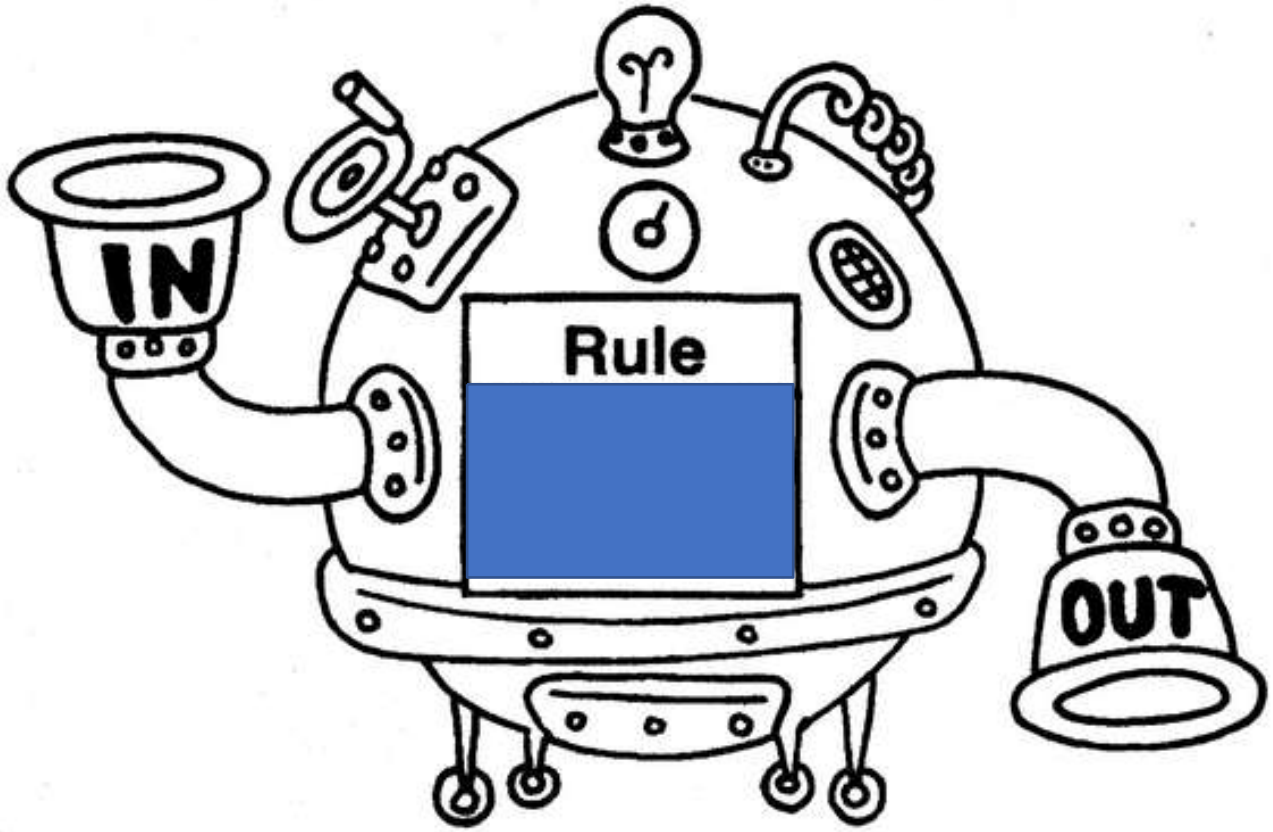

In	Out
30	28
56	54
81	79
100	
901	
875	
621	

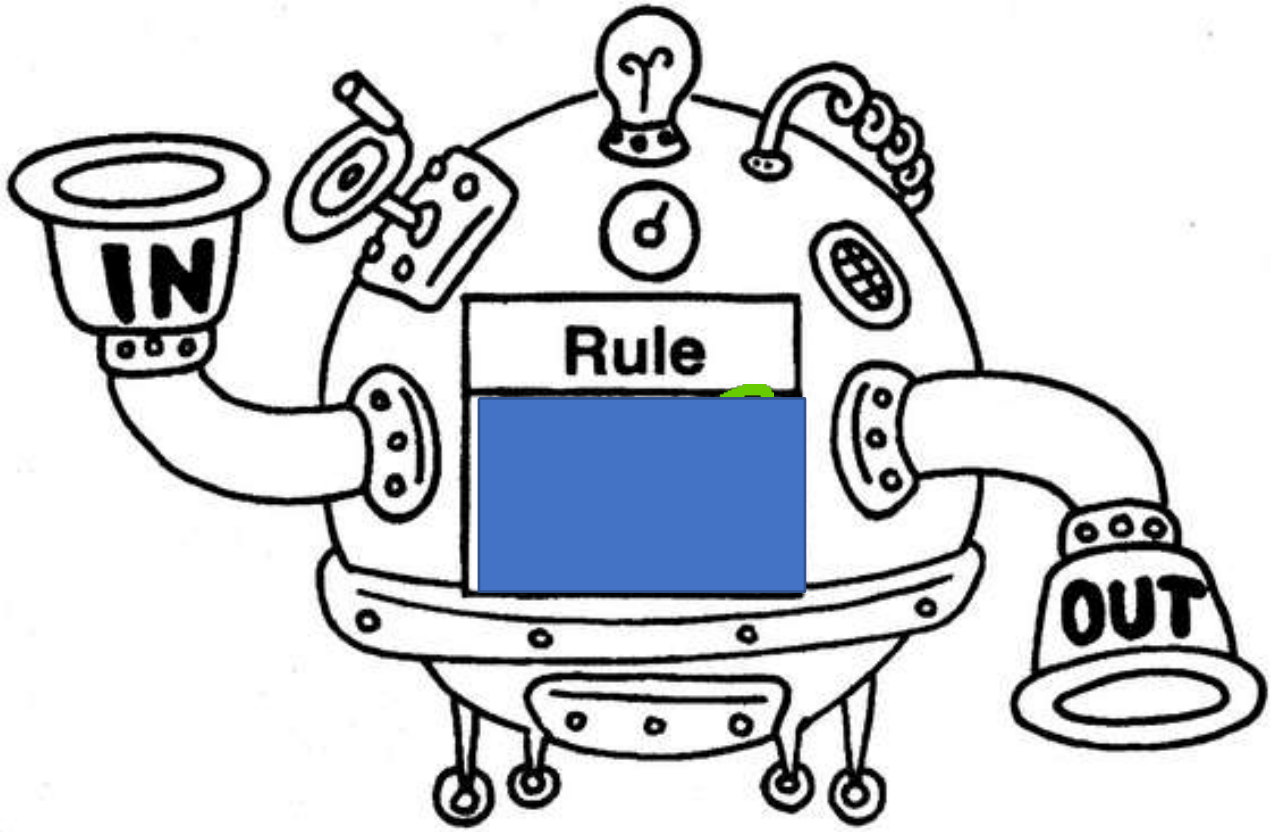

In	Out
11	22
34	45
71	82
65	
99	
110	
834	

In	Out
13	53
20	60
47	87
80	
91	
258	
293	

Wednesday

- Count by
- Same or Different, WODB

Count by 2's- (write pattern vertically and look for patterns

A

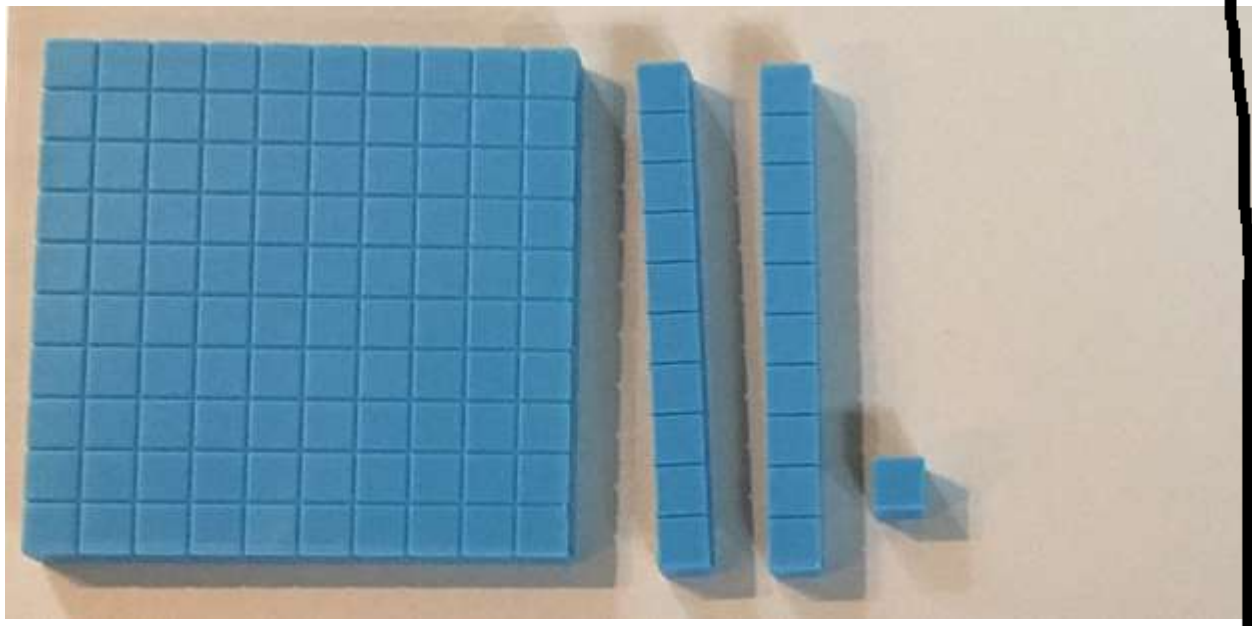

B

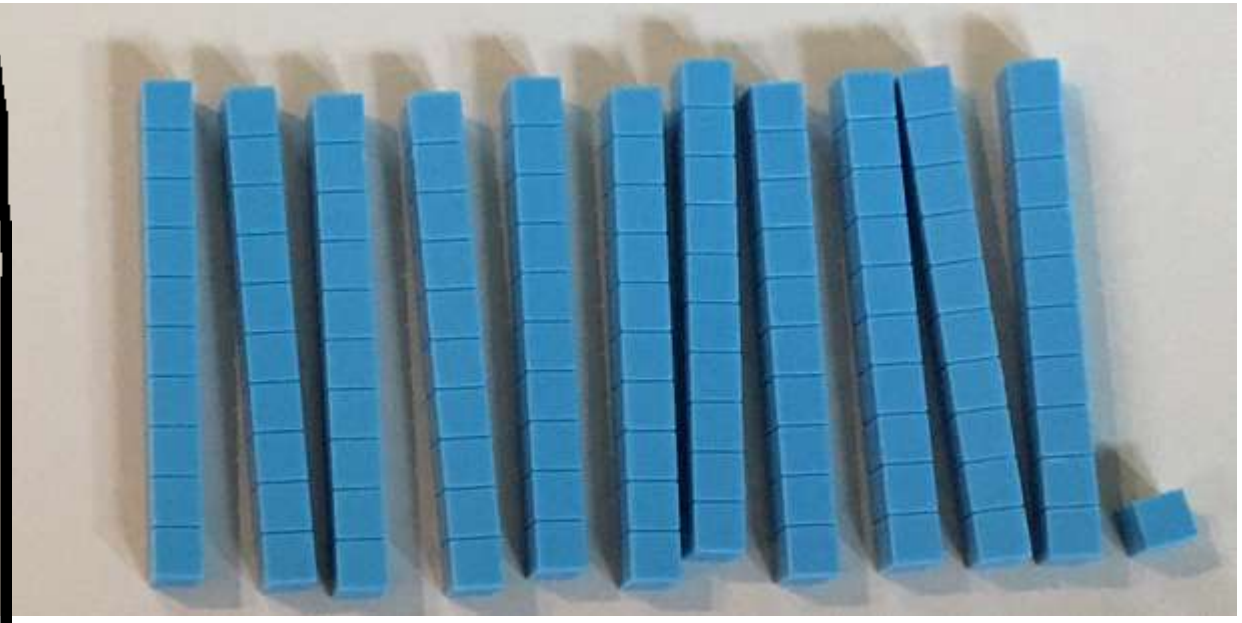

A	B
3, 6, 9, 12	3x4

A

9×5

B

$9 + 9 + 9 + 9 + 9$

A: 100	B: 25
C: 36	D: 30

Thursday

- Count by
- Splat

Start at 38. Count up by 2's

Finn Bao Tayah Lily Miranda Mila Axel

Jameson Owen Aichelle Gracie Greyson Skylar

Zander Amila Ambrose TeArio Sarah Hank

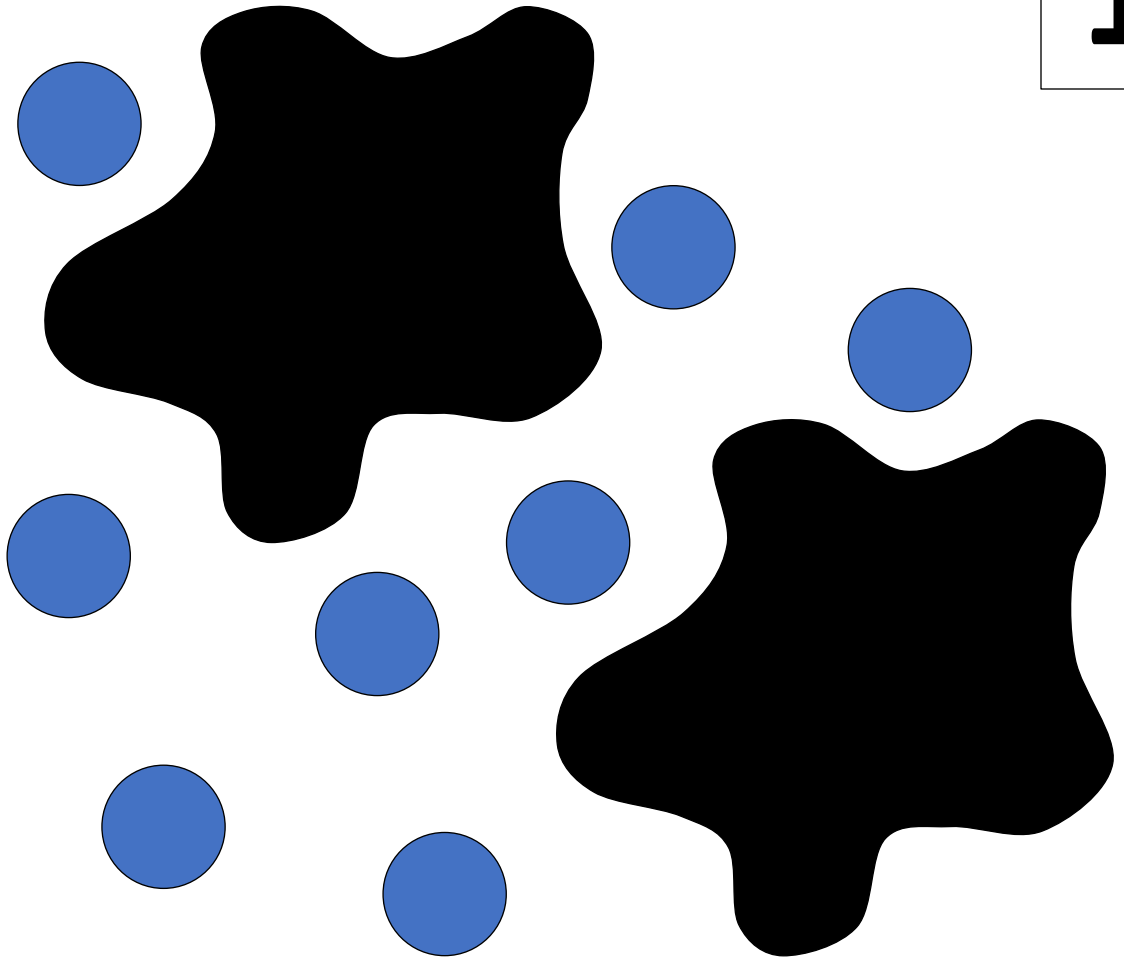

The total number of shapes is…

Splat!

nder each splat? How do you know?

else could you know?

plats to see w many shapes are there.

W can we learn rom this picture?

14

19

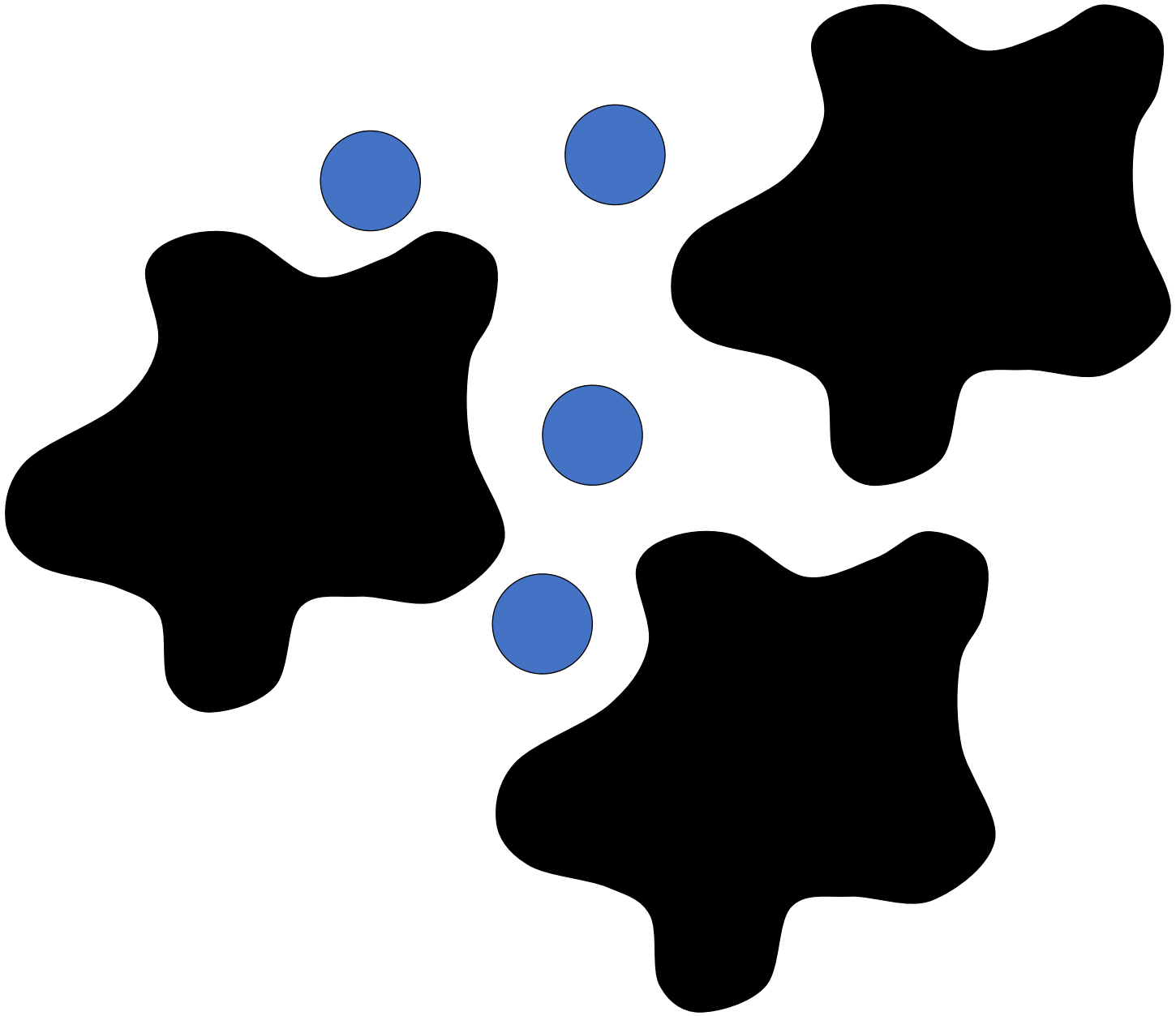

14

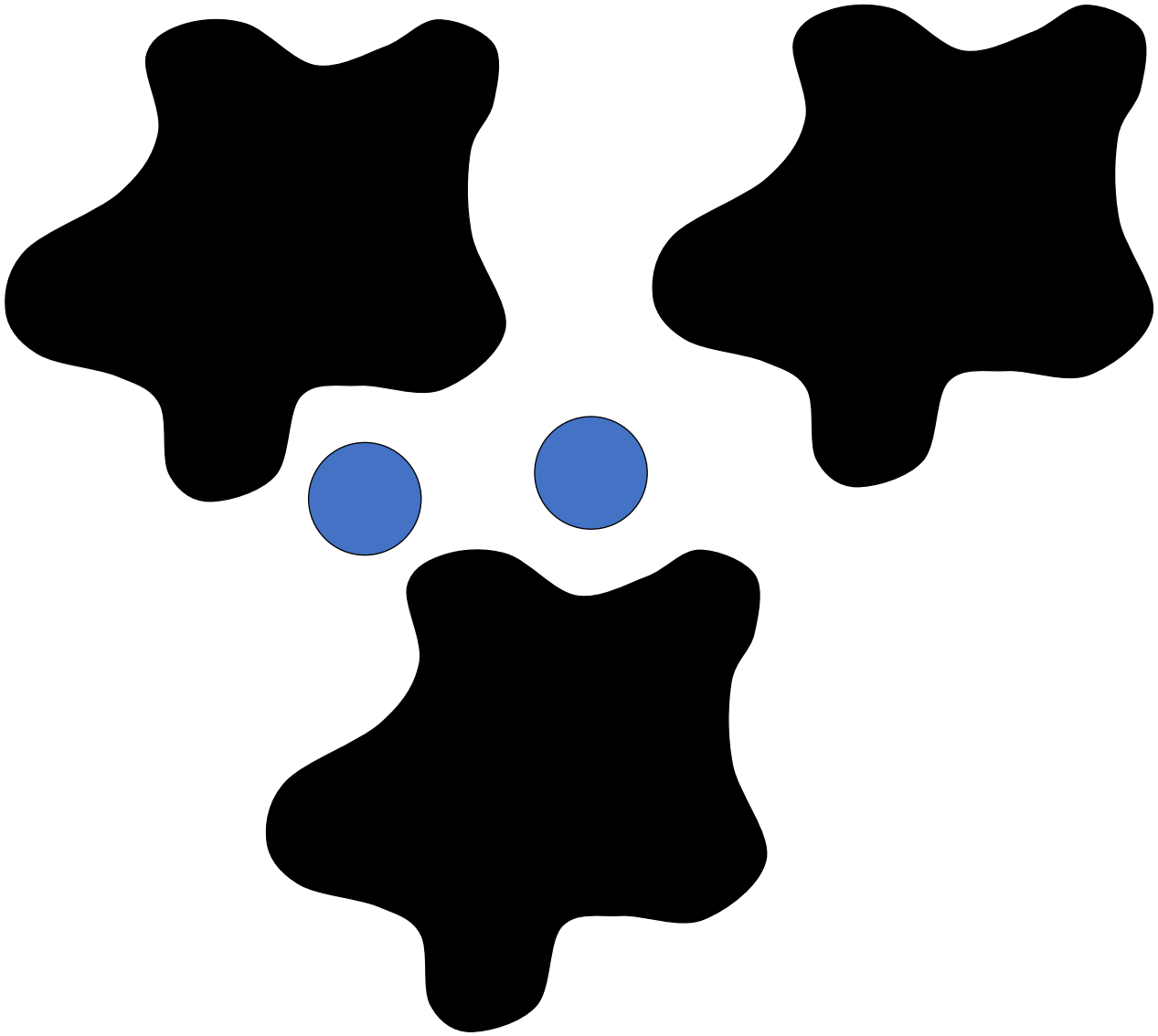

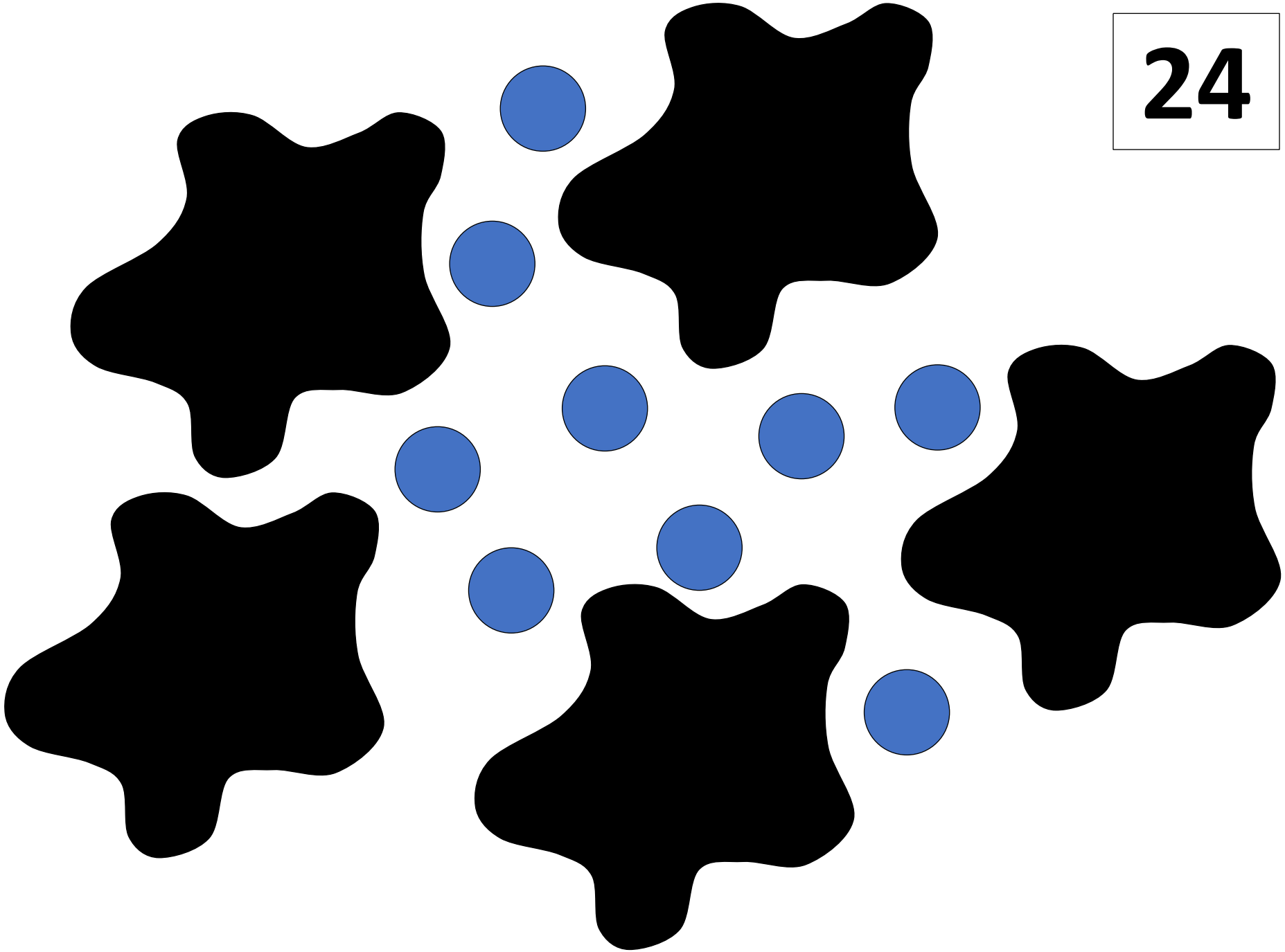

24

Steve Wyborney

Friday

- Count back by
- Esti-Mysteries

Start at 100, count back by 2

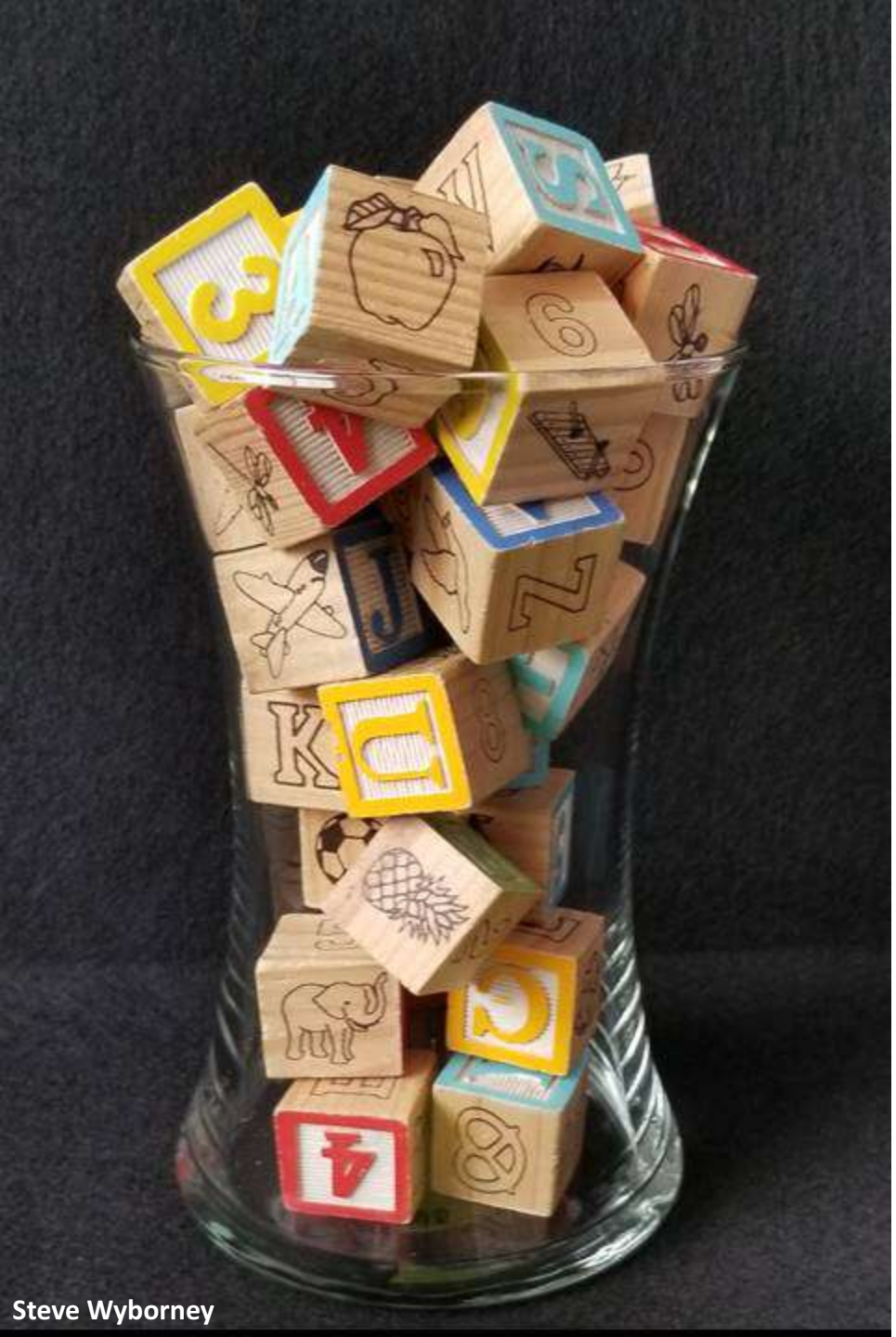

Jameson Owen Aichelle Gracie Greyson Skylar

Finn Bao Tayah Lily Miranda Mila Axel

Zander Amila Ambrose TeArio Sarah Hank

Steve Wyborney

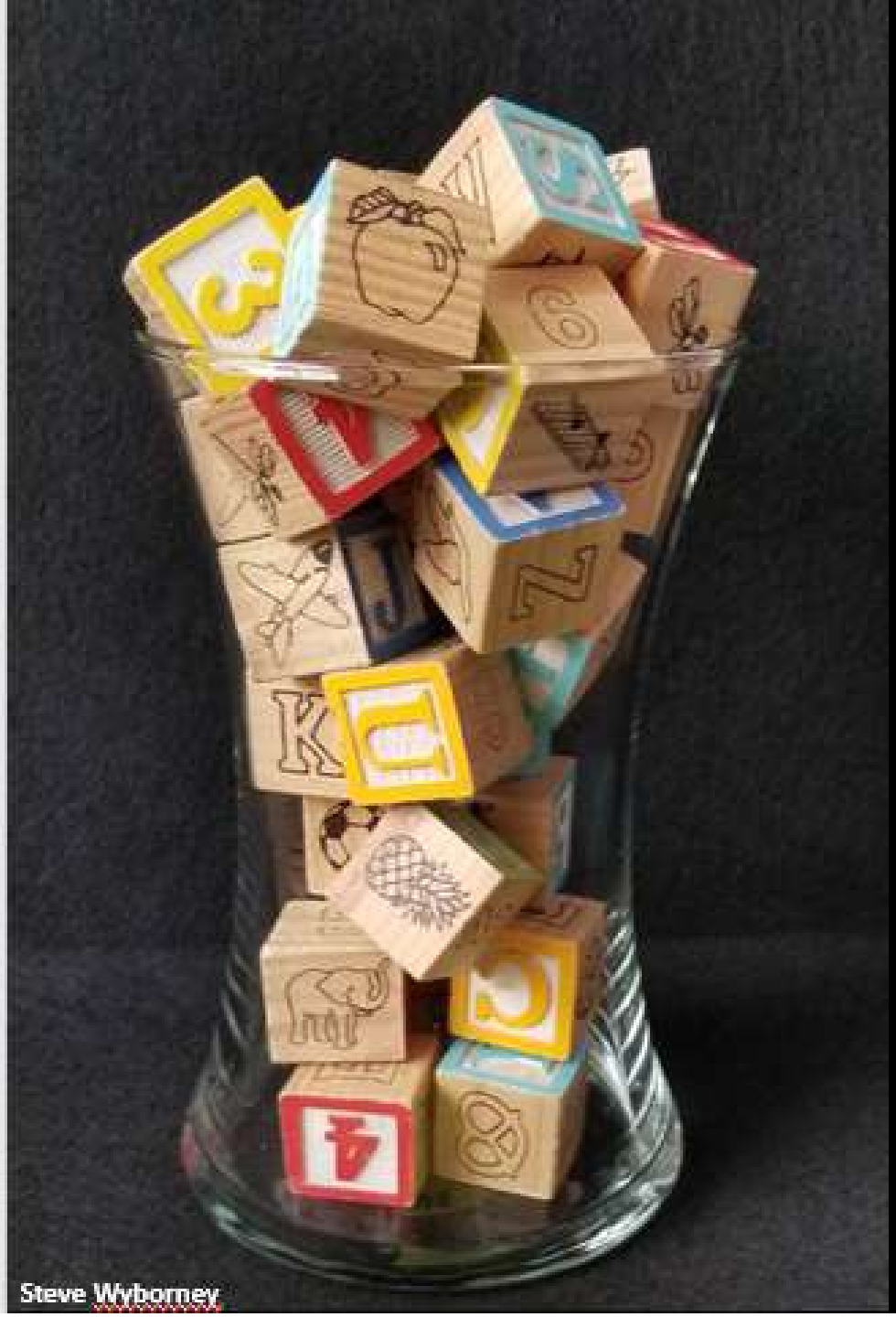

How many blocks are in the vase?

As the clues appear, use the information to narrow the possibilities to a smaller set. After each clue, use estimation again to determine which of the remaining answers is the most reasonable.

Write down your first estimate. After each clue, you'll see if your estimate is still a possibility. After each clue, if it is no longer possible write down a new estimate – and be prepared to explain why you chose it.

1	2	3	4	5	6	7	8	9	10
11	12	13	14	15	16	17	18	19	20
21	22	23	24	25	26	27	28	29	30
31	32	33	34	35	36	37	38	39	40
41	42	43	44	45	46	47	48	49	50
51	52	53	54	55	56	57	58	59	60
61	62	63	64	65	66	67	68	69	70
71	72	73	74	75	76	77	78	79	80
81	82	83	84	85	86	87	88	89	90
91	92	93	94	95	96	97	98	99	100
101	102	103	104	105	106	107	108	109	110
111	112	113	114	115	116	117	118	119	120

www.stevewyborney.com

Clue #1

The answer is an odd number that is less than 60.

You can cross off 2, 4, 6, 8, …

1	2	3	4	5	6	7	8	9	10
11	12	13	14	15	16	17	18	19	20
21	22	23	24	25	26	27	28	29	30
31	32	33	34	35	36	37	38	39	40
41	42	43	44	45	46	47	48	49	50
51	52	53	54	55	56	57	58	59	60
61	62	63	64	65	66	67	68	69	70
71	72	73	74	75	76	77	78	79	80
81	82	83	84	85	86	87	88	89	90
91	92	93	94	95	96	97	98	99	100
101	102	103	104	105	106	107	108	109	110
111	112	113	114	115	116	117	118	119	120

www.stevewyborney.com

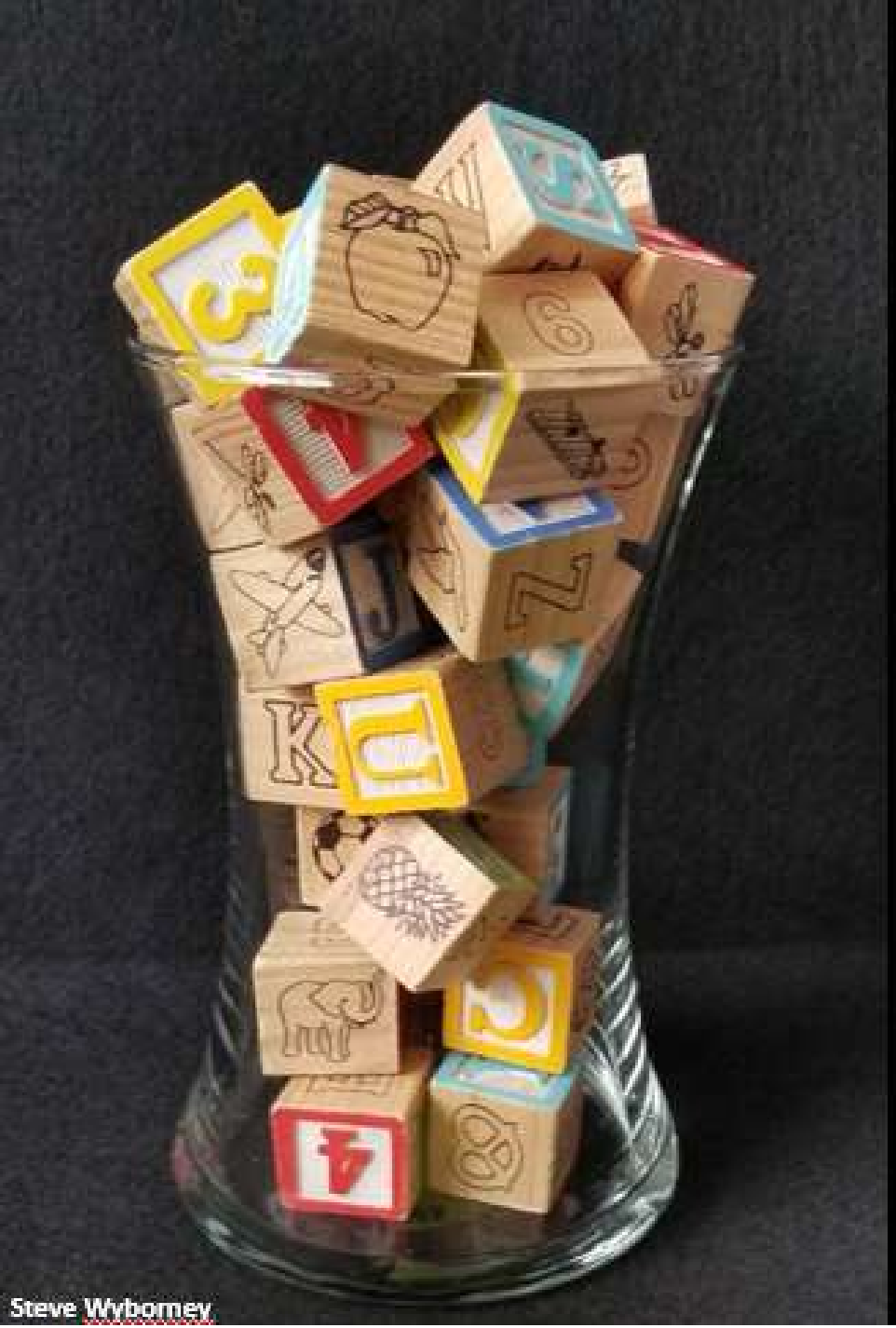

Clue #1

The answer is an odd number that is less than 60.

You can cross off 2, 4, 6, 8, …

Clue #2

If you look carefully you can see a yellow block with the number 3.

The answer includes the digit 3.

1	2	3	4	5	6	7	8	9	10
11	12	13	14	15	16	17	18	19	20
21	22	23	24	25	26	27	28	29	30
31	32	33	34	35	36	37	38	39	40
41	42	43	44	45	46	47	48	49	50
51	52	53	54	55	56	57	58	59	60
61	62	63	64	65	66	67	68	69	70
71	72	73	74	75	76	77	78	79	80
81	82	83	84	85	86	87	88	89	90
91	92	93	94	95	96	97	98	99	100
101	102	103	104	105	106	107	108	109	110
111	112	113	114	115	116	117	118	119	120

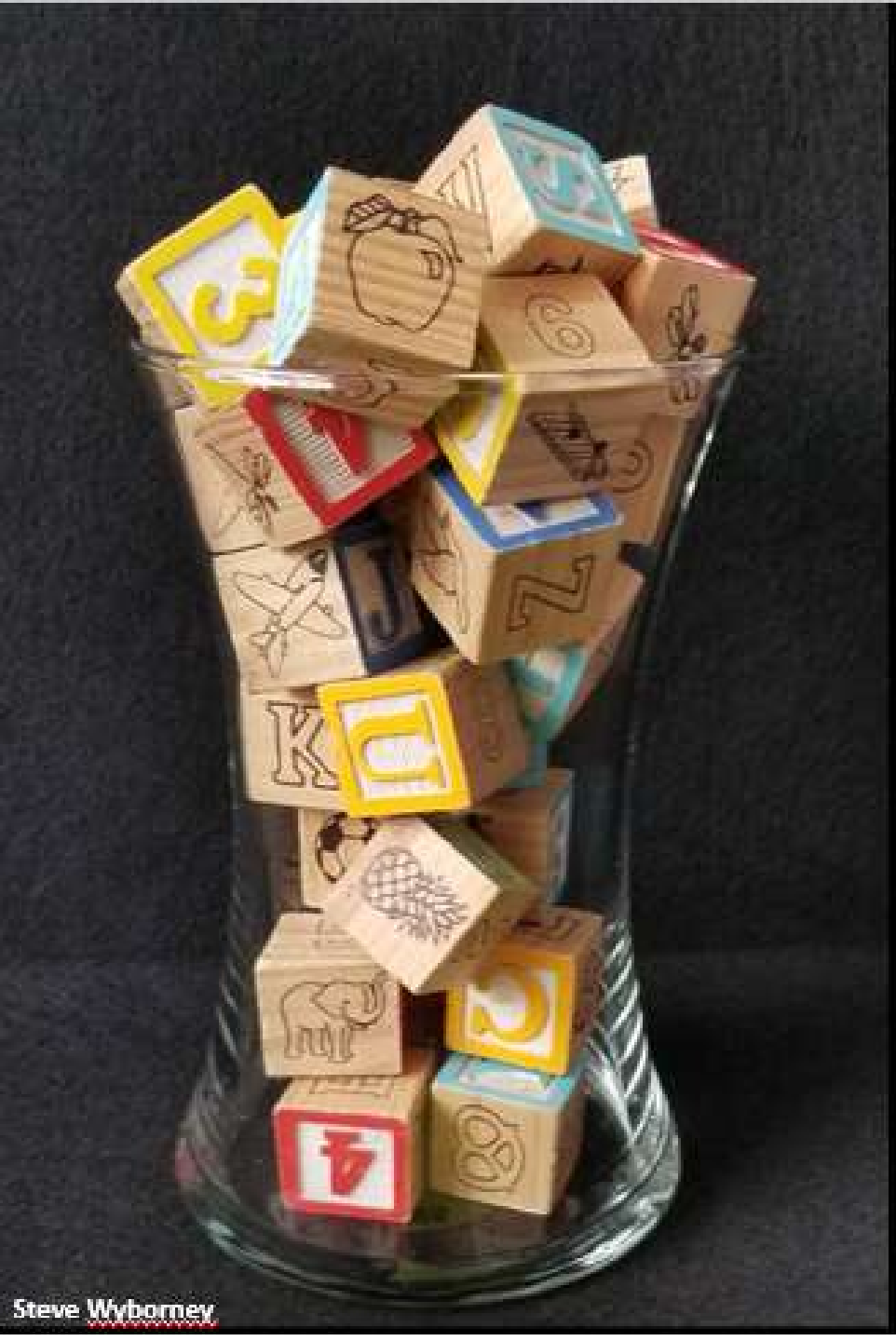

Clue #1

The answer is an odd number that is less than 60.

You can cross off 2, 4, 6, 8, …

Clue #2

If you look carefully you can see a yellow block with the number 3.

The answer includes the digit 3.

Clue #3

The answer does NOT have the same digit in the ones and the tens place.

1	2	3	4	5	6	7	8	9	10
11	12	13	14	15	16	17	18	19	20
21	22	23	24	25	26	27	28	29	30
31	32	33	34	35	36	37	38	39	40
41	42	43	44	45	46	47	48	49	50
51	52	53	54	55	56	57	58	59	60
61	62	63	64	65	66	67	68	69	70
71	72	73	74	75	76	77	78	79	80
81	82	83	84	85	86	87	88	89	90
91	92	93	94	95	96	97	98	99	100
101	102	103	104	105	106	107	108	109	110
111	112	113	114	115	116	117	118	119	120

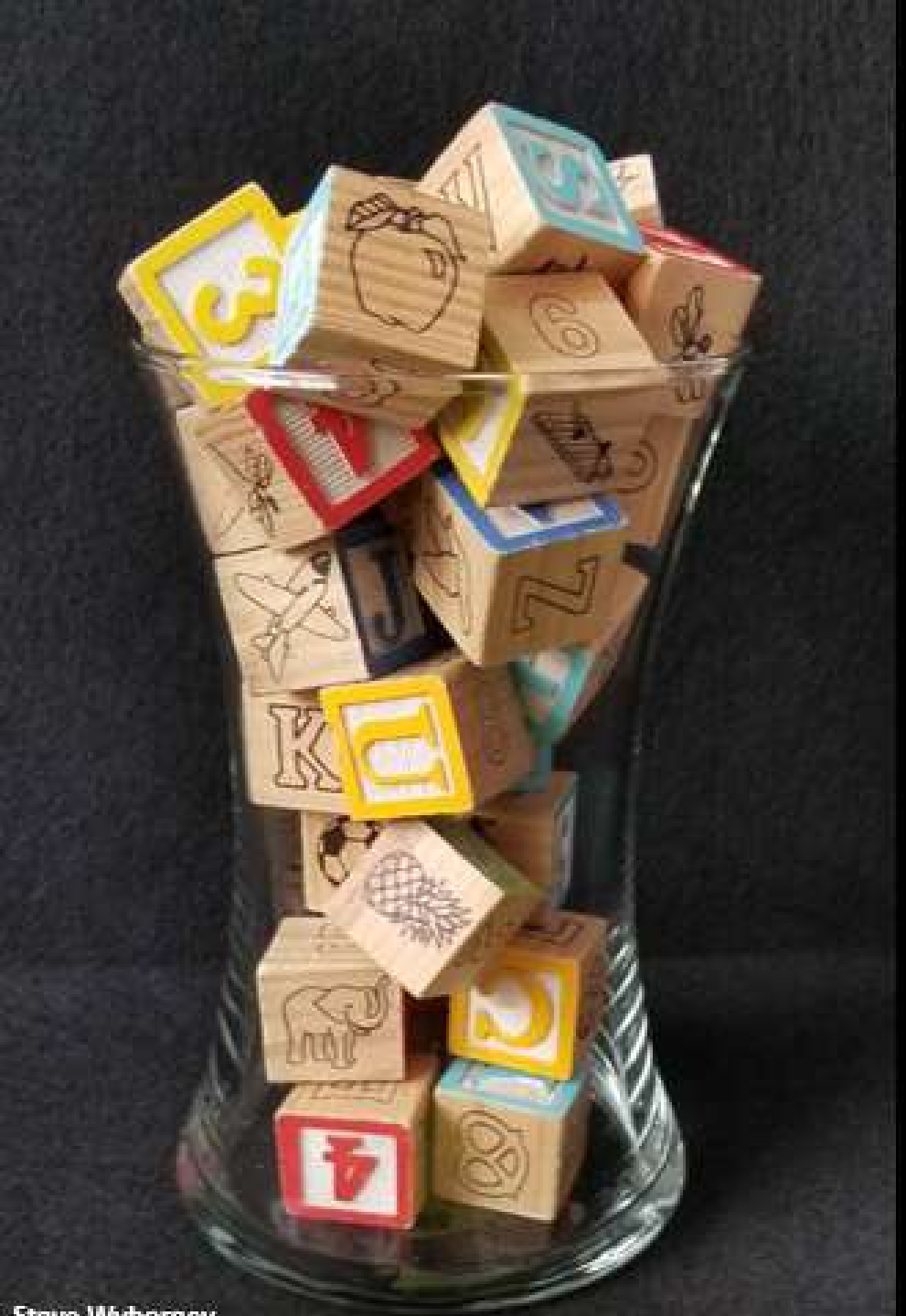

Steve Wyborney

Clue #1

The answer is an odd number that is less than 60.

You can cross off 2, 4, 6, 8, …

Clue #2

If you look carefully you can see a yellow block with the number 3.

The answer includes the digit 3.

Clue #3

The answer does NOT have the same digit in the ones and the tens place.

Clue #4

Look carefully for the red block.

You might even see 2 of them. The answer does not include the digit 4.

1	2	3	4	5	6	7	8	9	10
11	12	13	14	15	16	17	18	19	20
21	22	23	24	25	26	27	28	29	30
31	32	33	34	35	36	37	38	39	40
41	42	43	44	45	46	47	48	49	50
51	52	53	54	55	56	57	58	59	60
61	62	63	64	65	66	67	68	69	70
71	72	73	74	75	76	77	78	79	80
81	82	83	84	85	86	87	88	89	90
91	92	93	94	95	96	97	98	99	100
101	102	103	104	105	106	107	108	109	110
111	112	113	114	115	116	117	118	119	120

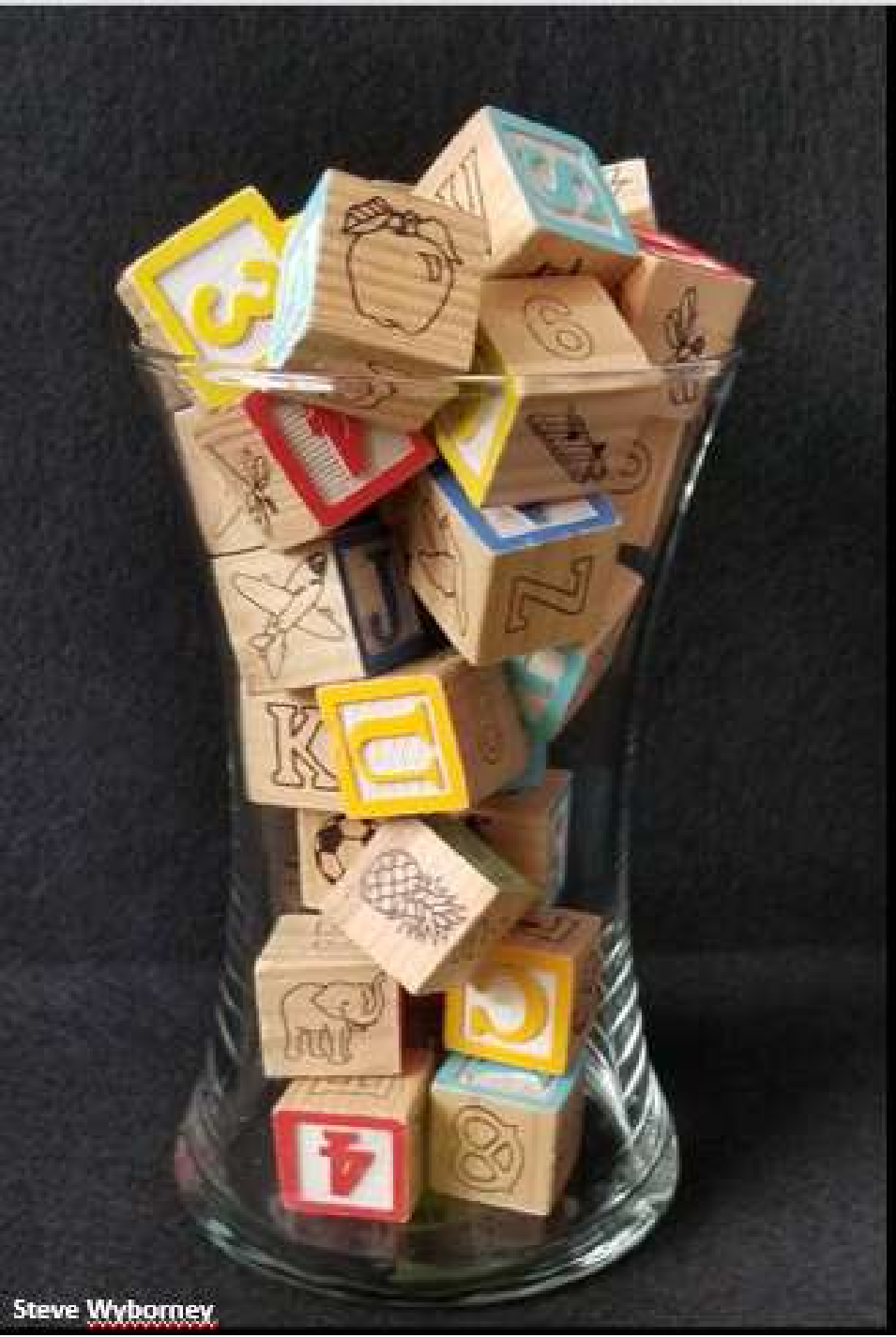

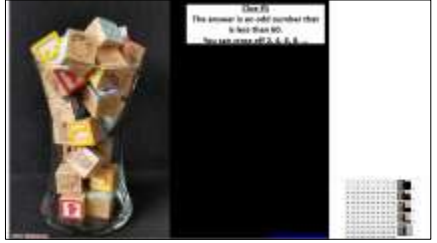

Clue #1

The answer is an odd number that is less than 60.

You can cross off 2, 4, 6, 8, …

Clue #2

If you look carefully you can see a yellow block with the number 3. The answer includes the digit 3.

Clue #3

The answer does NOT have the same digit in the ones and the tens place.

Clue #4

Look carefully for the red block. You might even see 2 of them. The answer does not include the digit 4.

Clue #5

The answer is not 35, 37, or 39.

1	2	3	4	5	6	7	8	9	10
11	12	13	14	15	16	17	18	19	20
21	22	23	24	25	26	27	28	29	30
31	32	33	34	35	36	37	38	39	40
41	42	43	44	45	46	47	48	49	50
51	52	53	54	55	56	57	58	59	60
61	62	63	64	65	66	67	68	69	70
71	72	73	74	75	76	77	78	79	80
81	82	83	84	85	86	87	88	89	90
91	92	93	94	95	96	97	98	99	100
101	102	103	104	105	106	107	108	109	110
111	112	113	114	115	116	117	118	119	120

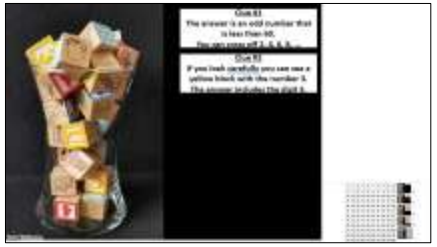

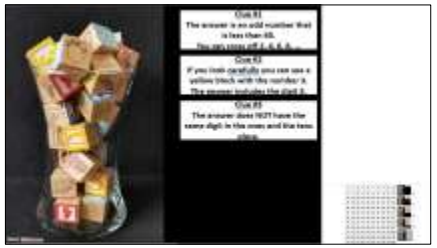

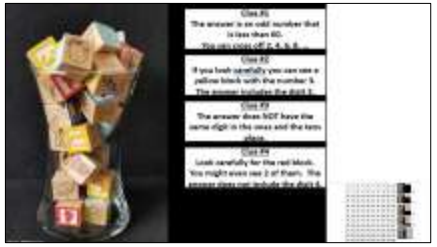

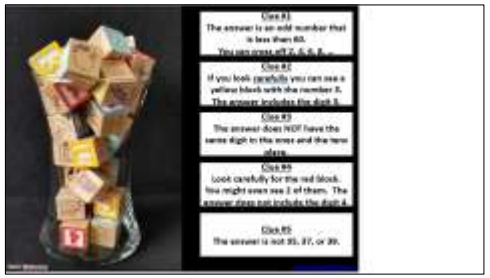