Monday

- Count by
- Quick Pictures

Count by 4's

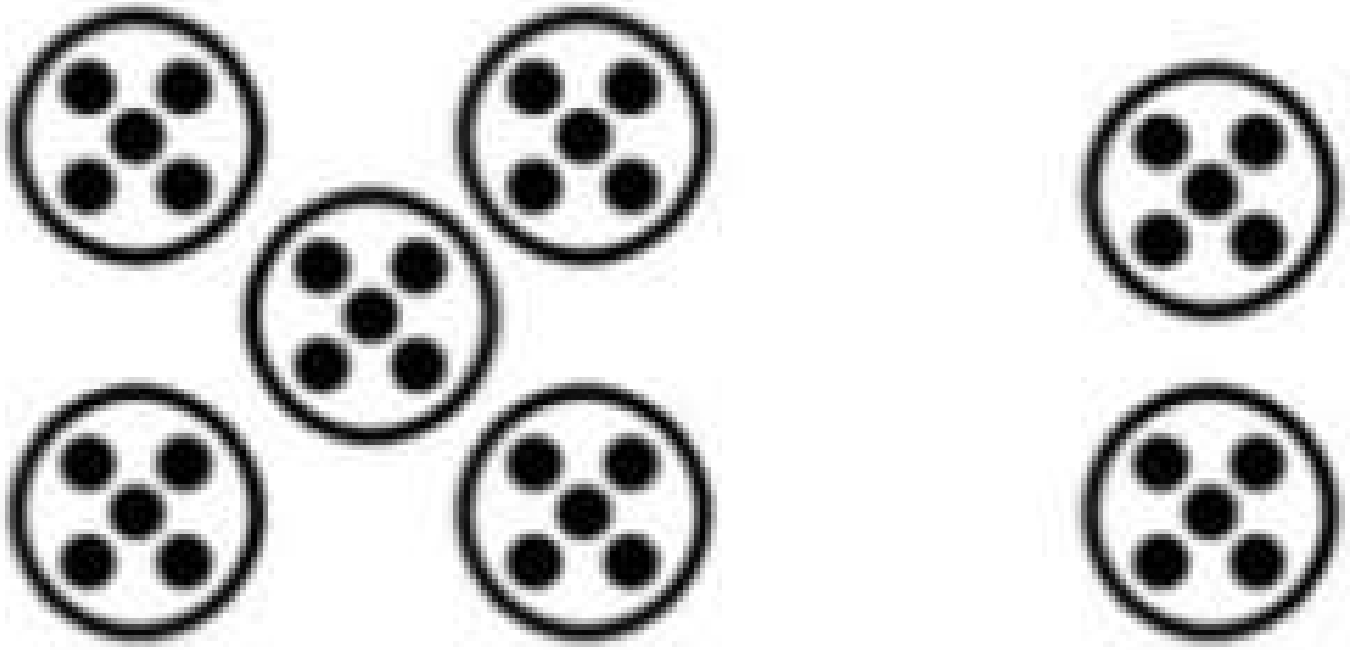

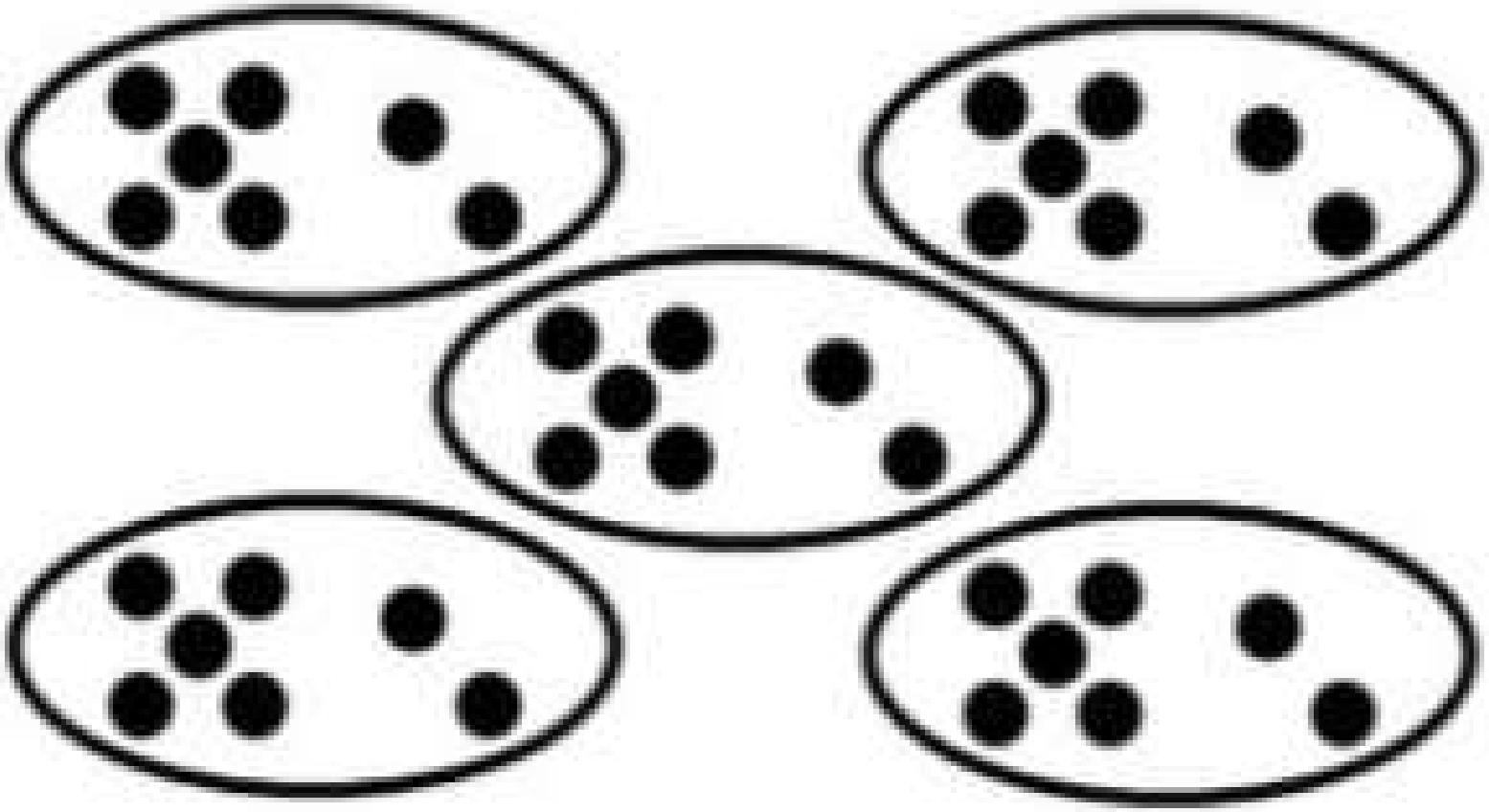

What is the connection between these two sets?

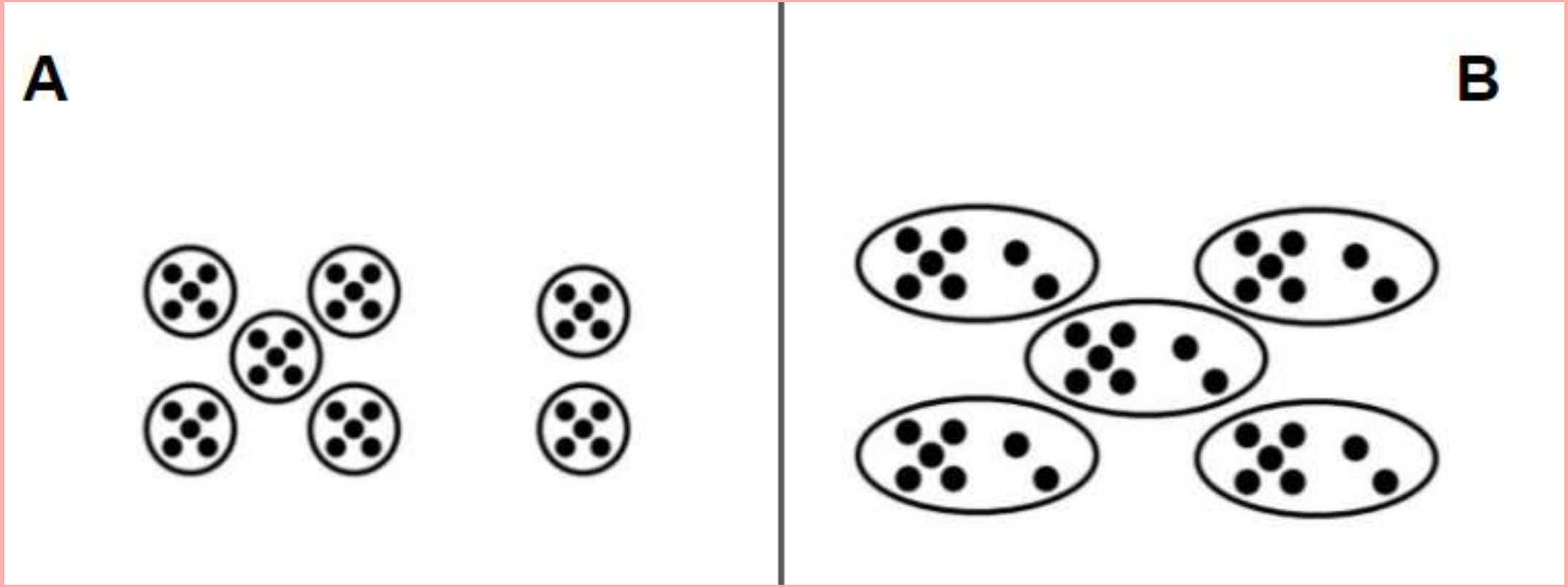

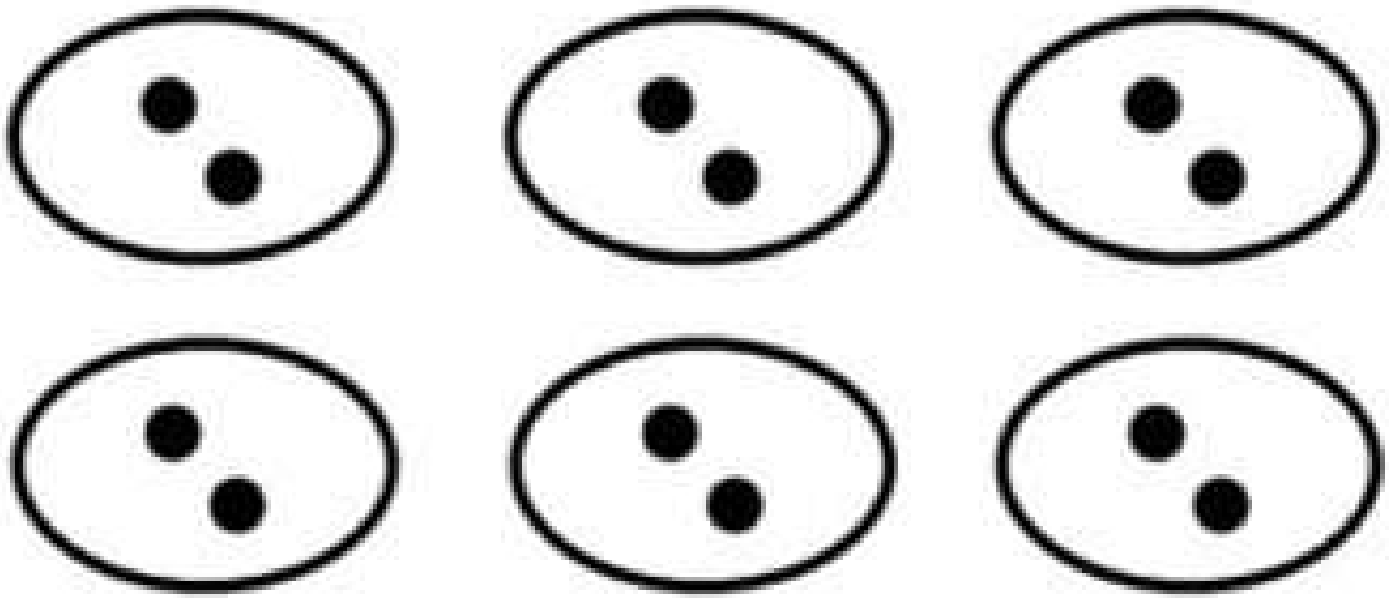

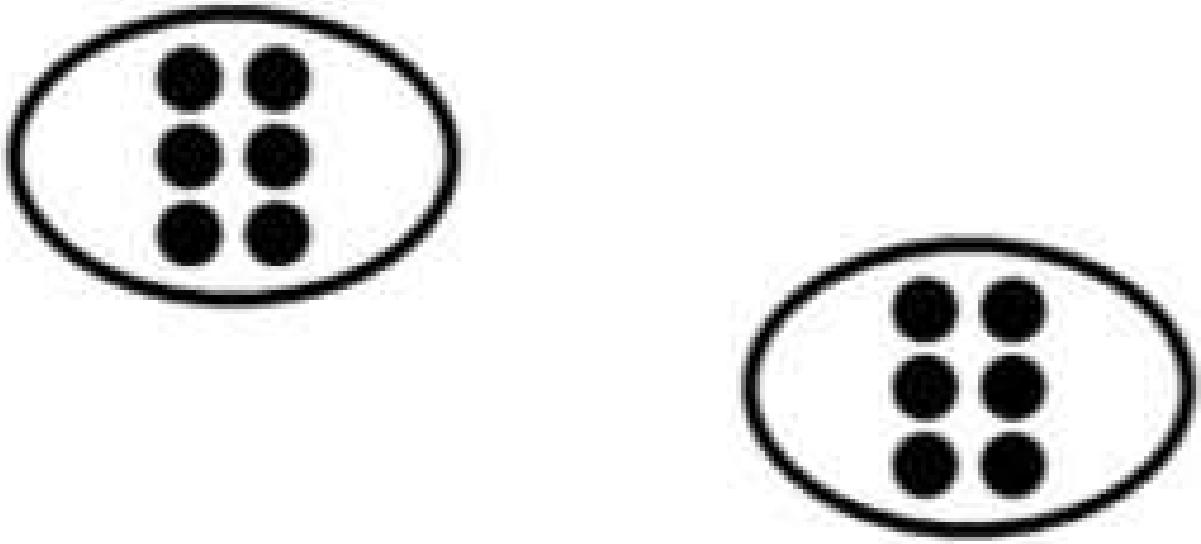

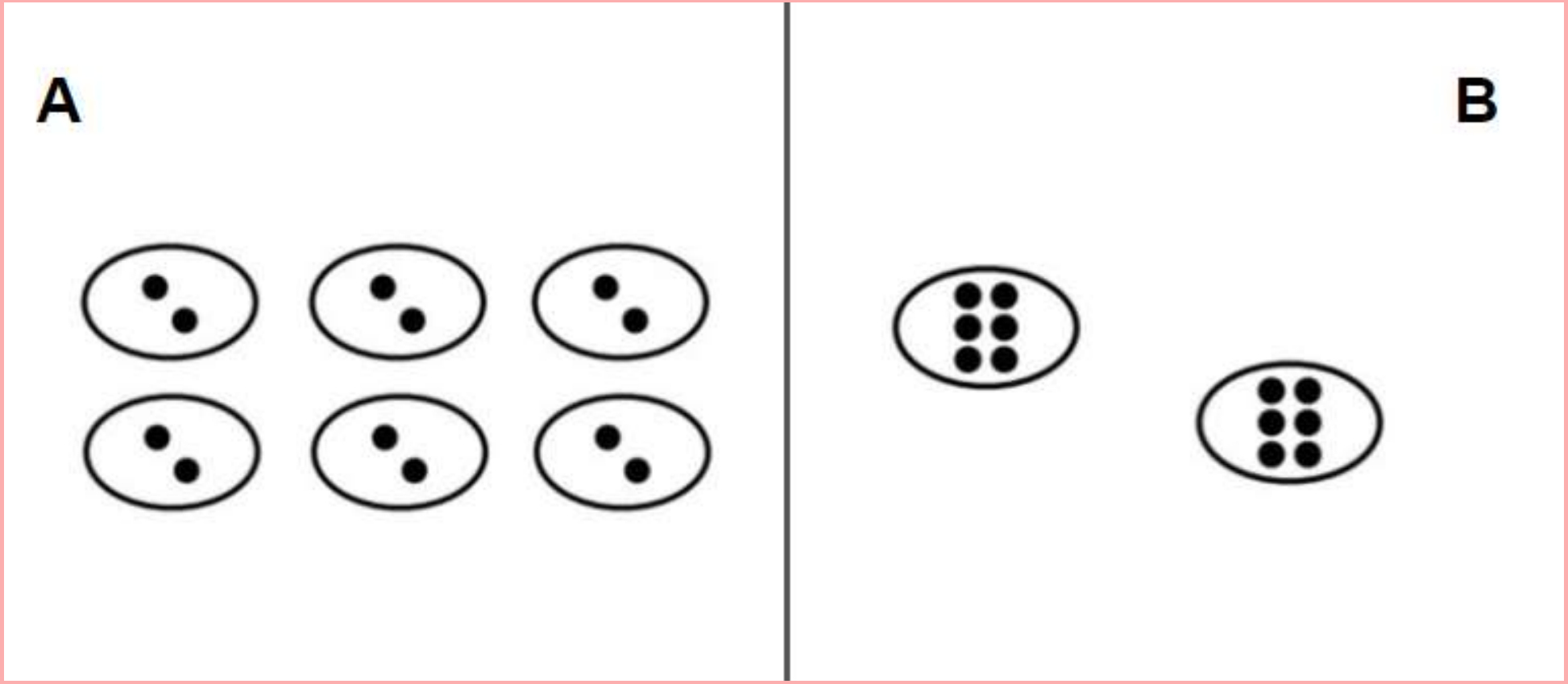

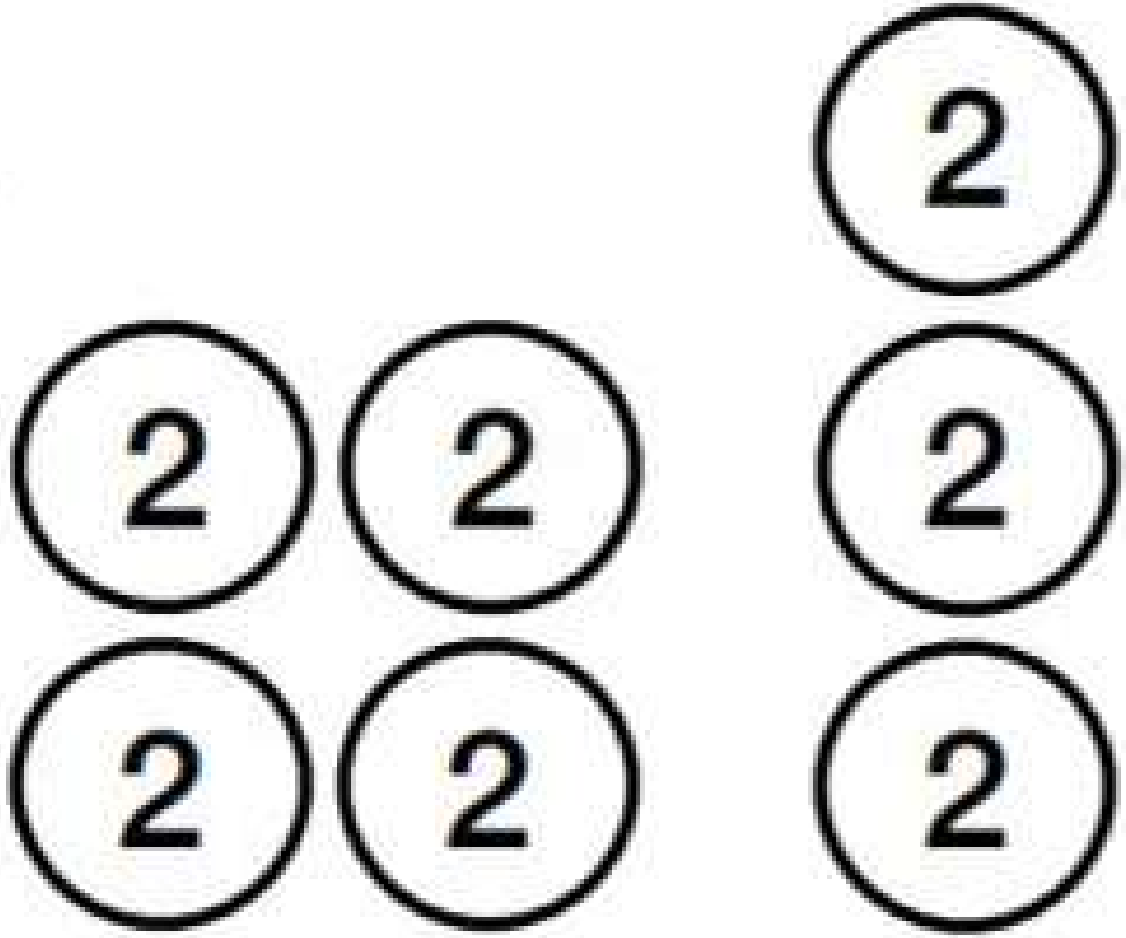

What is the connection between these two sets?

2
2
2
2
2
2
2

7

7

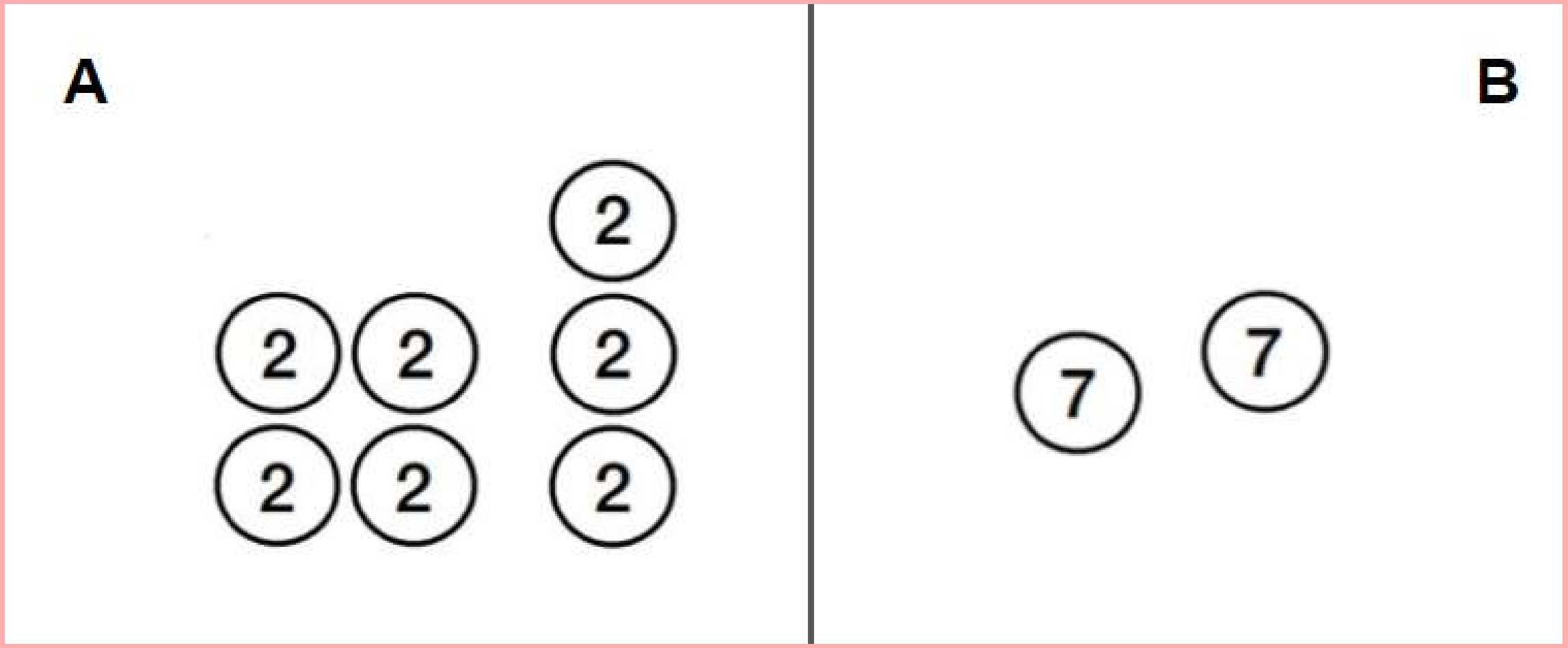

What is the connection between these two sets?

Tuesday

- Count by
- Guess My Rule

Start at 0. Count up by 2's

Zander Amila Ambrose TeArio Sarah Hank

Finn Bao Tayah Lily Miranda Mila Axel

Jameson Owen Aichelle Gracie Greyson Skylar

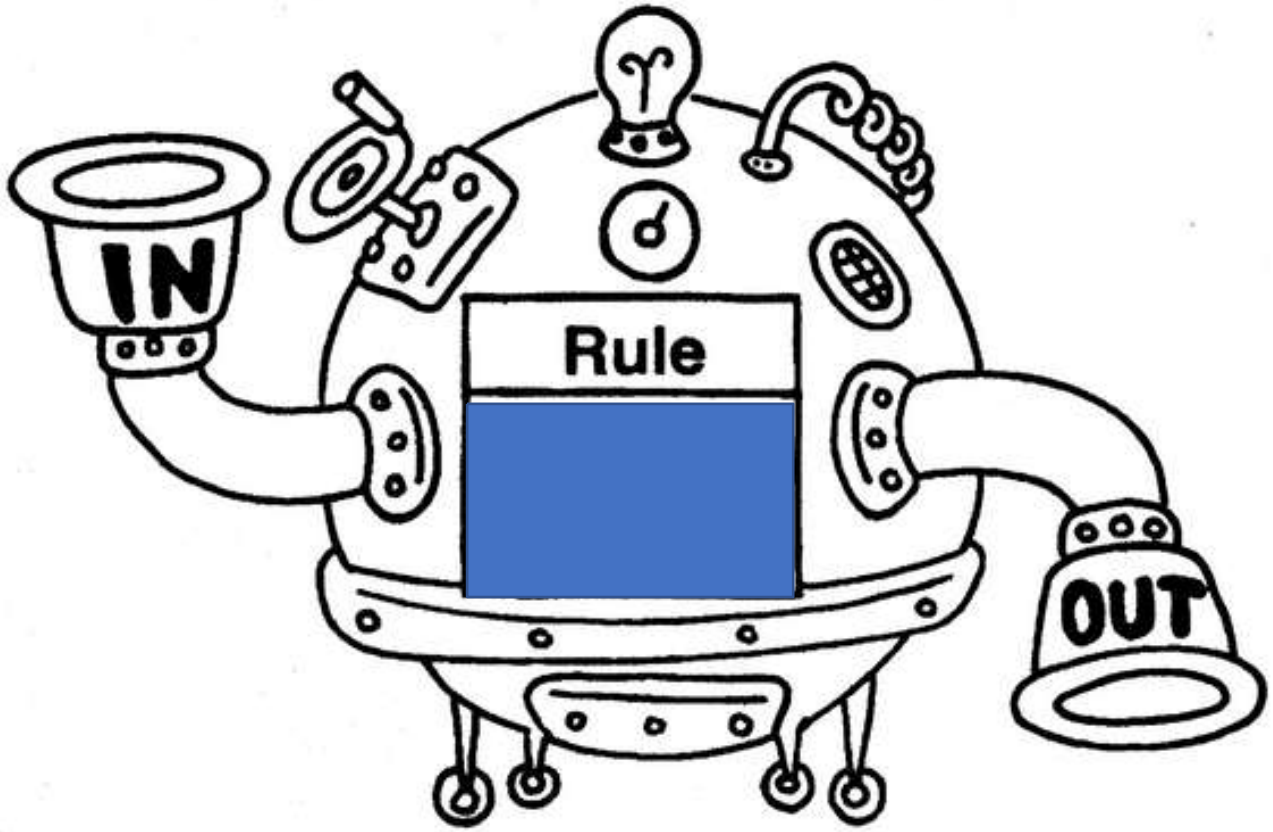

In	Out
4	8
5	10
6	12
7	
8	
9	
12	

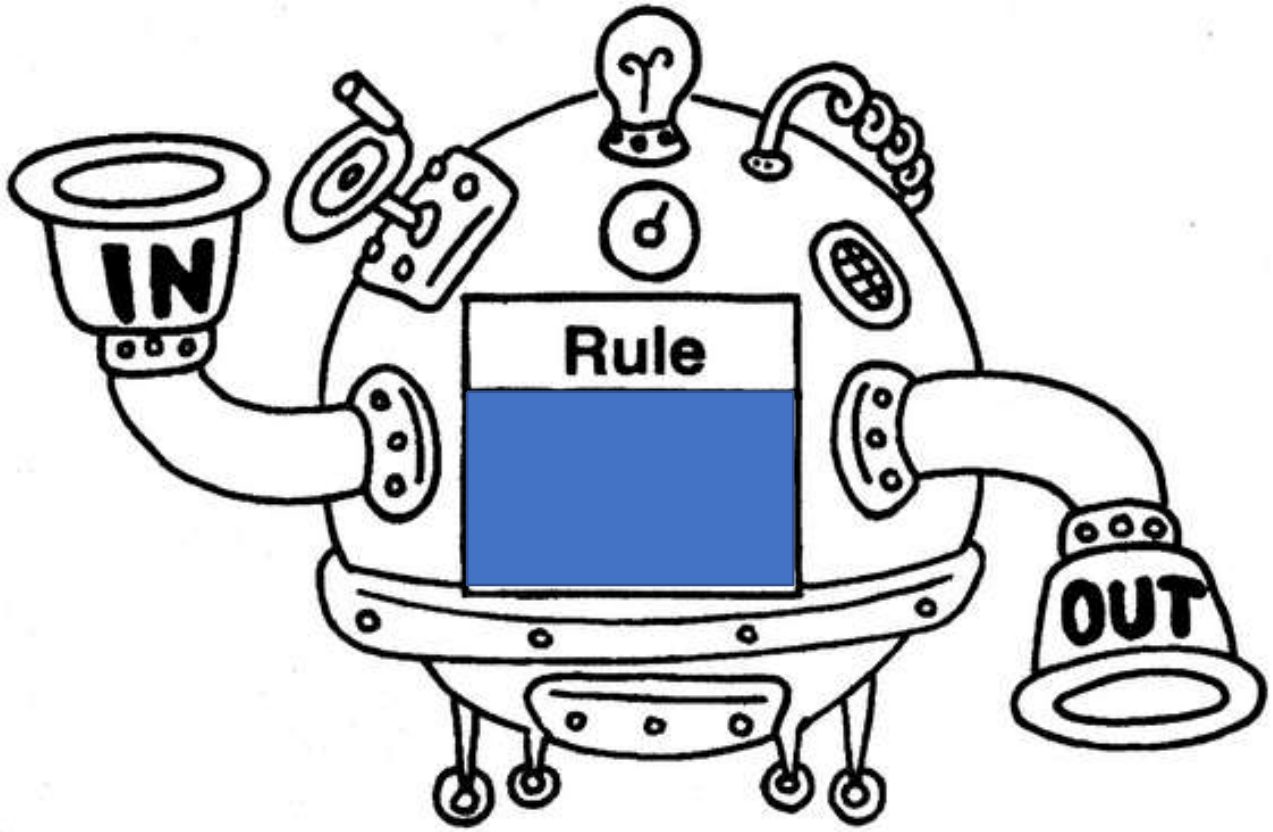

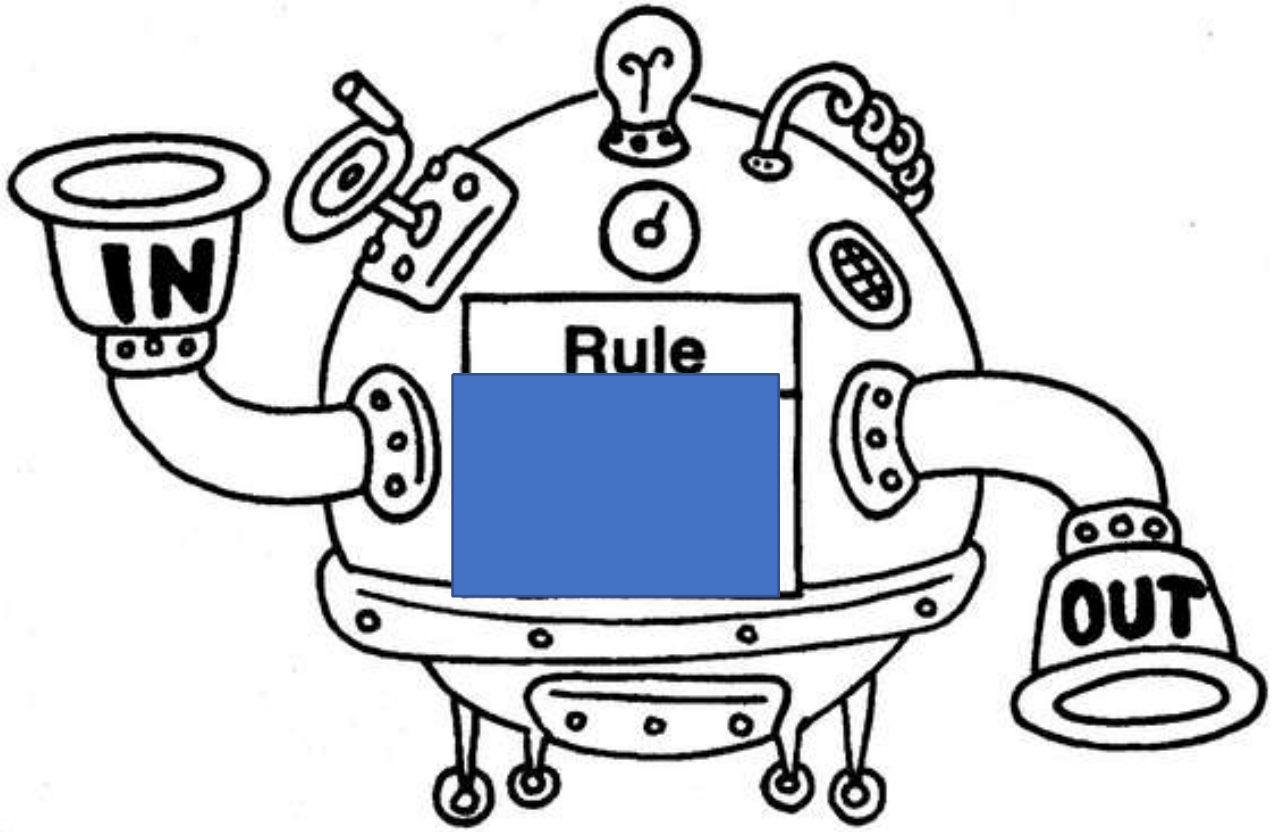

In	Out
10	5
25	20
17	12
36	
42	
82	
140	

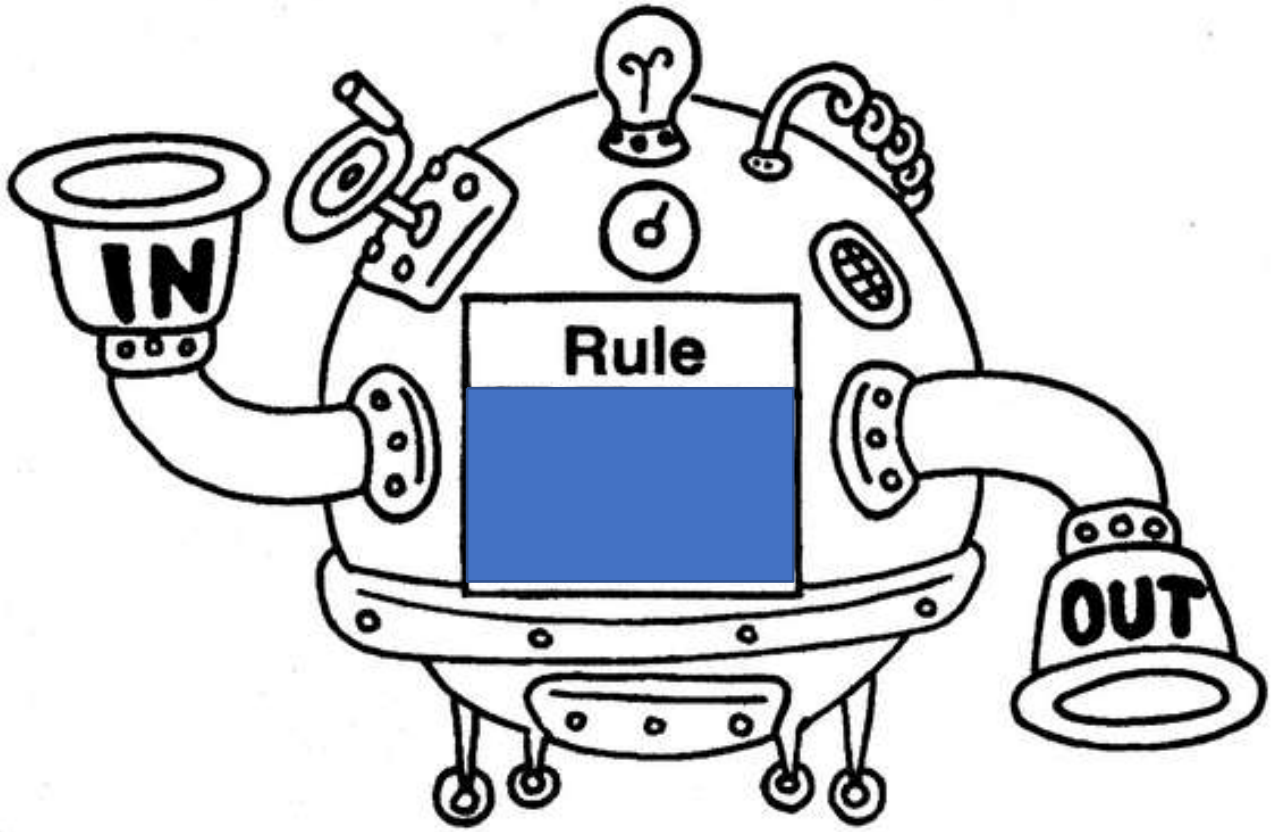

In	Out
17	7
22	12
45	35
81	
94	
108	
279	

In	Out
29	9
31	11
56	36
81	
92	
105	
112	

Wednesday

- Count by
- Same or Different, WODB

Count by 2's- (write pattern vertically, make a new column for each group of ten, and look for patterns

A

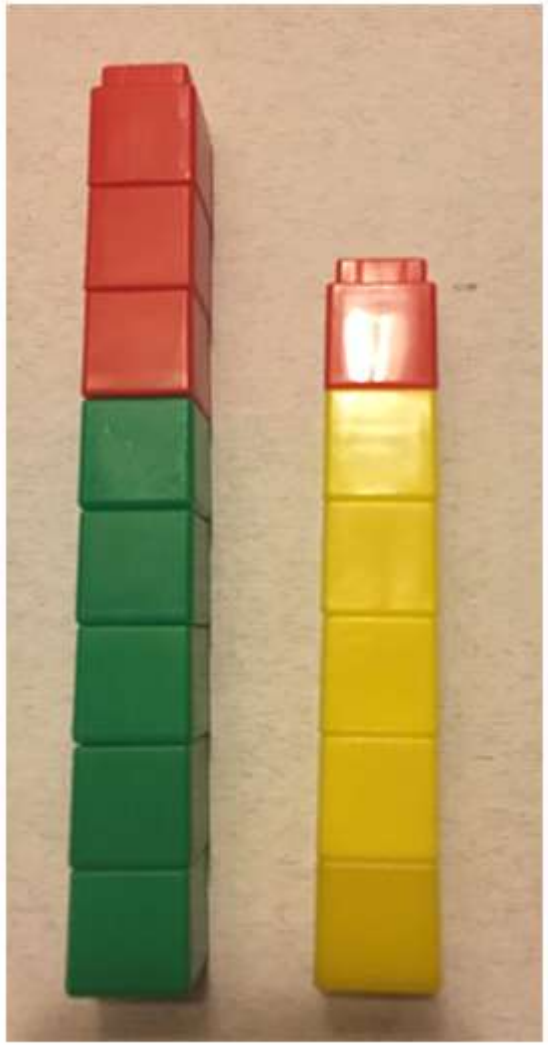

B

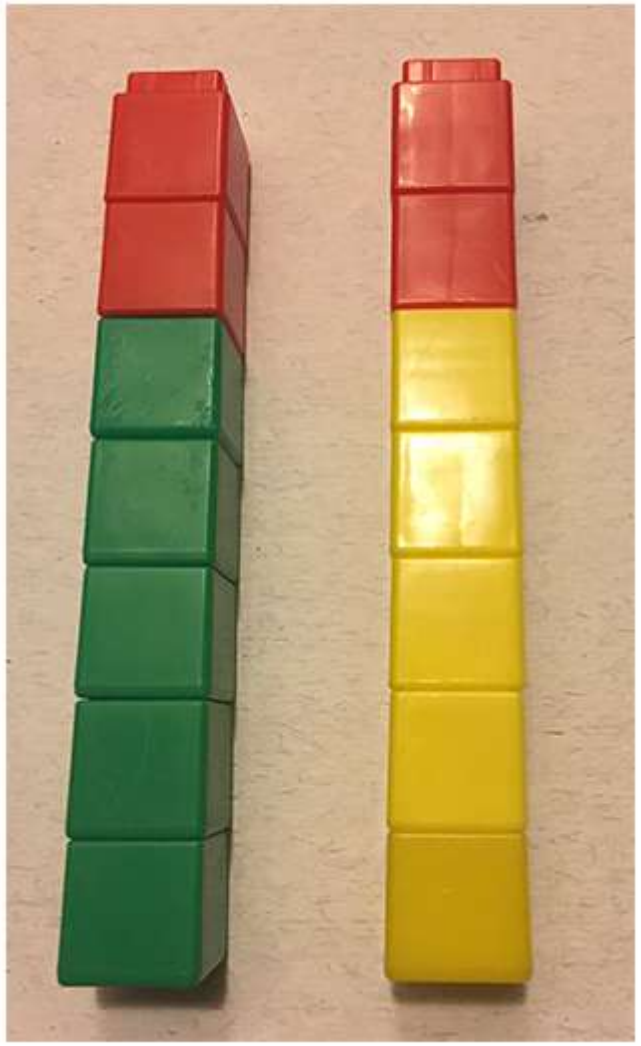

A

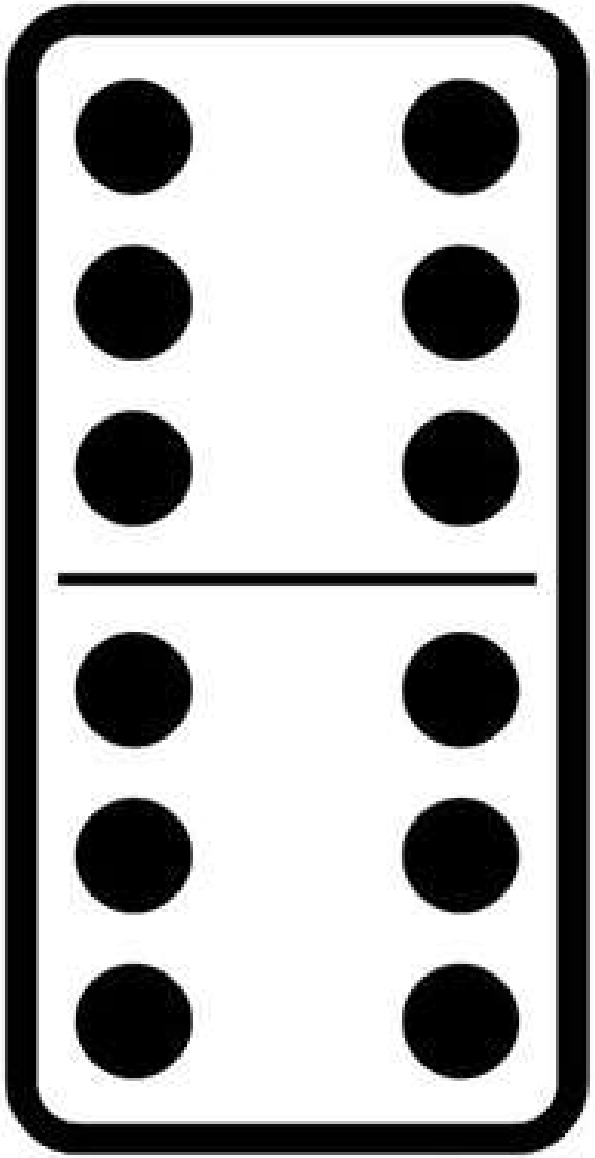

B

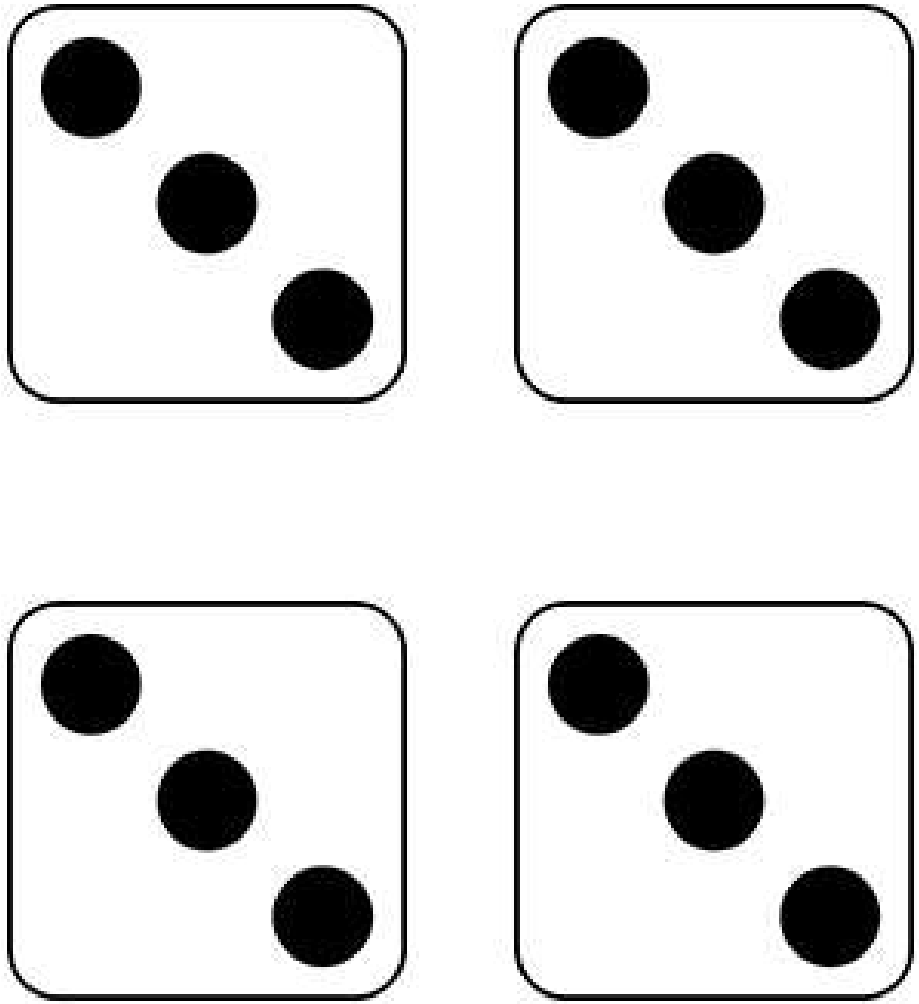

A

$18 \div 3$

B

$24 \div 4$

2×8

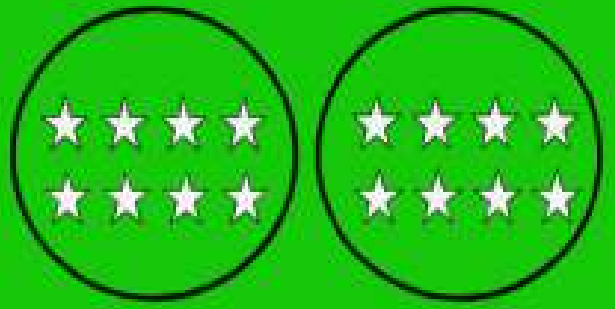

$8 + 8$

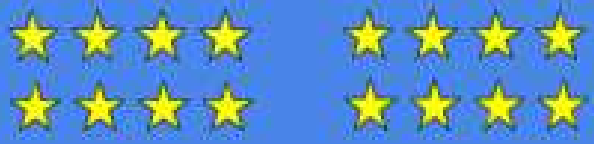

4×4

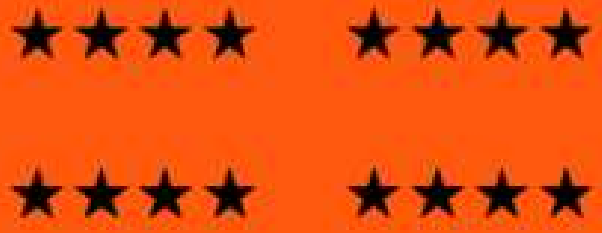

8×2

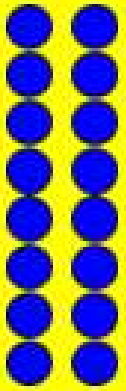

Thursday

- Count by
- Splat

Start at 32. Count up by 2's

Finn Bao Tayah Lily Miranda Mila Axel

Jameson Owen Aichelle Gracie Greyson Skylar

Zander Amila Ambrose TeArio Sarah Hank

13

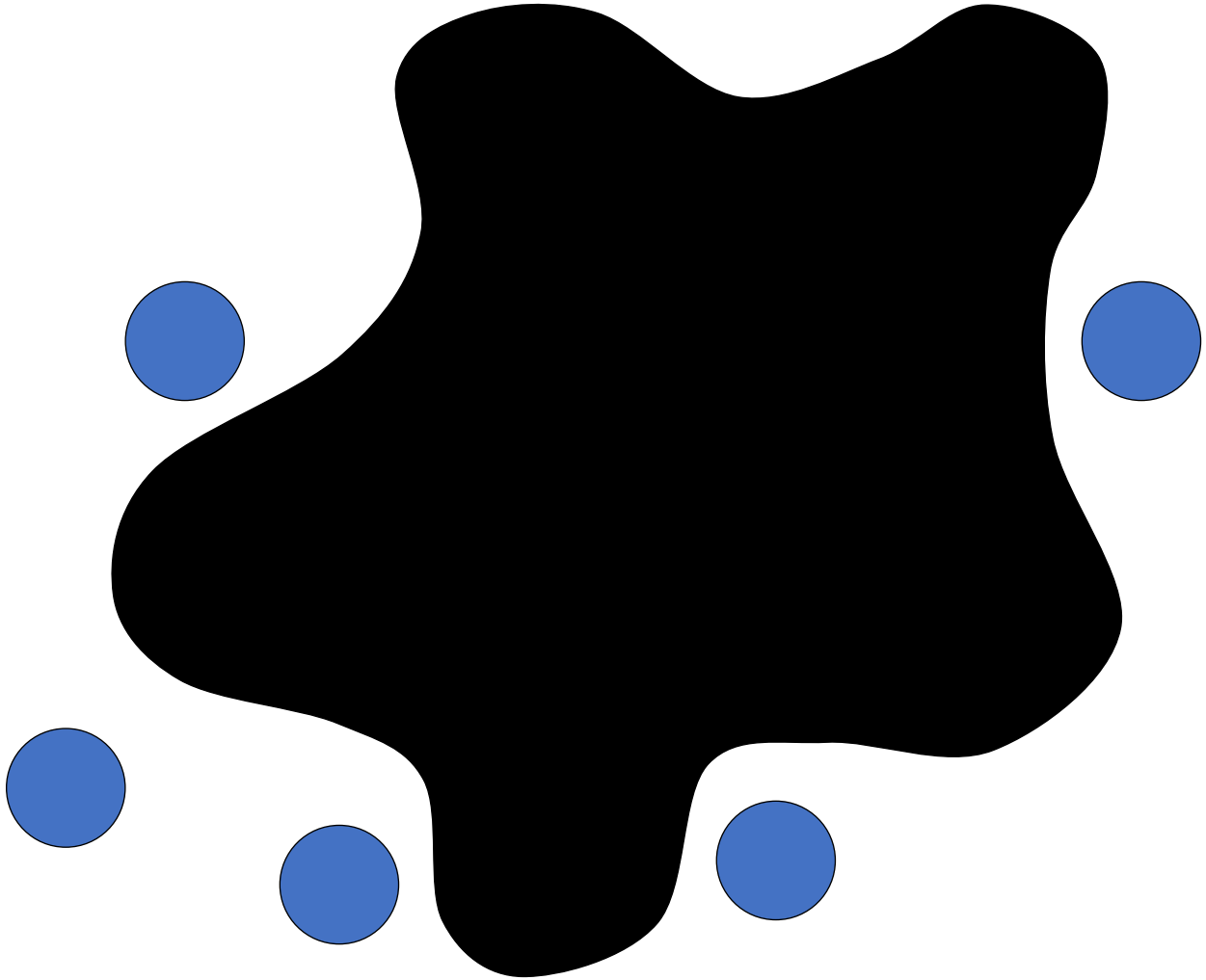

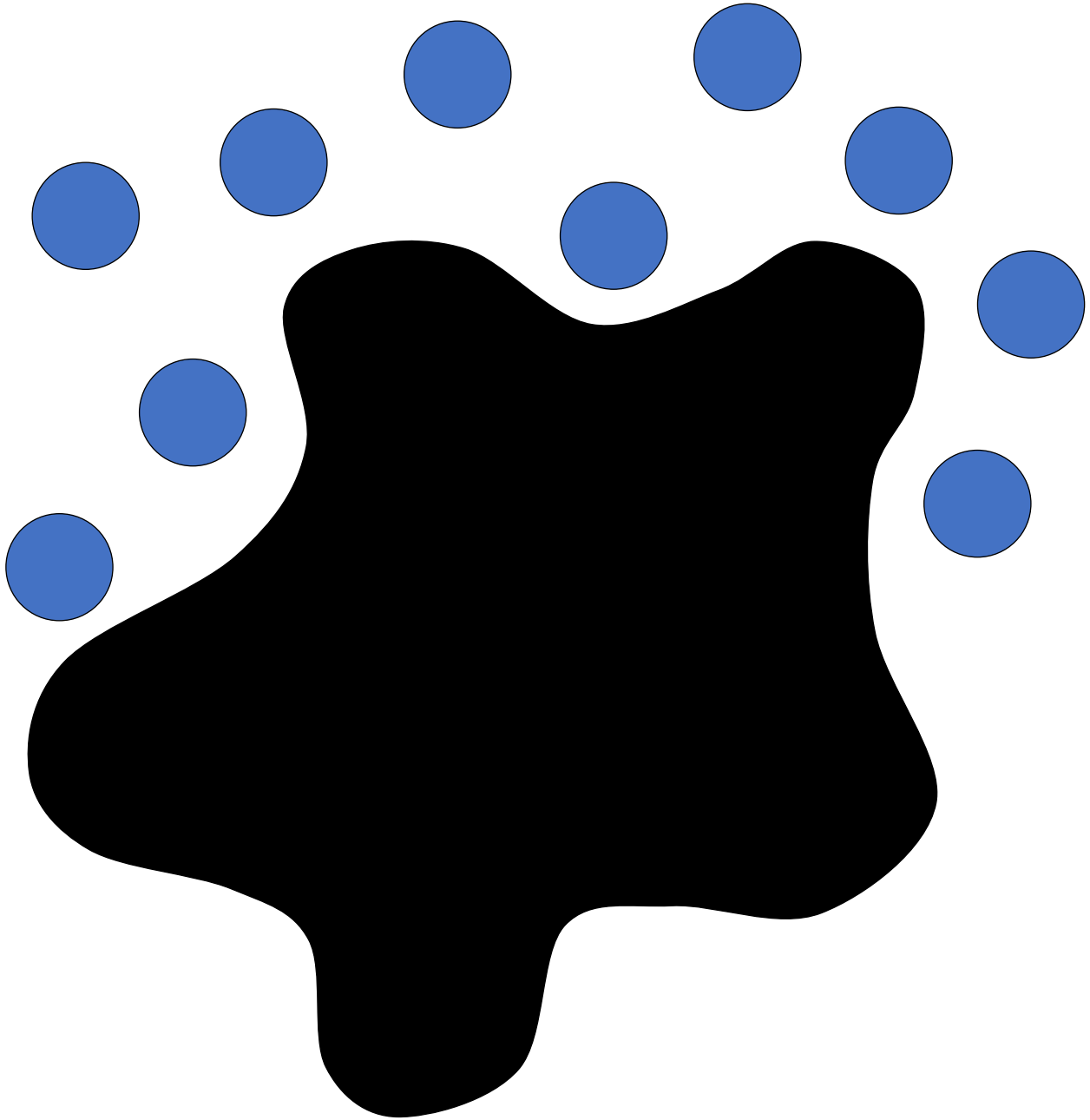

18

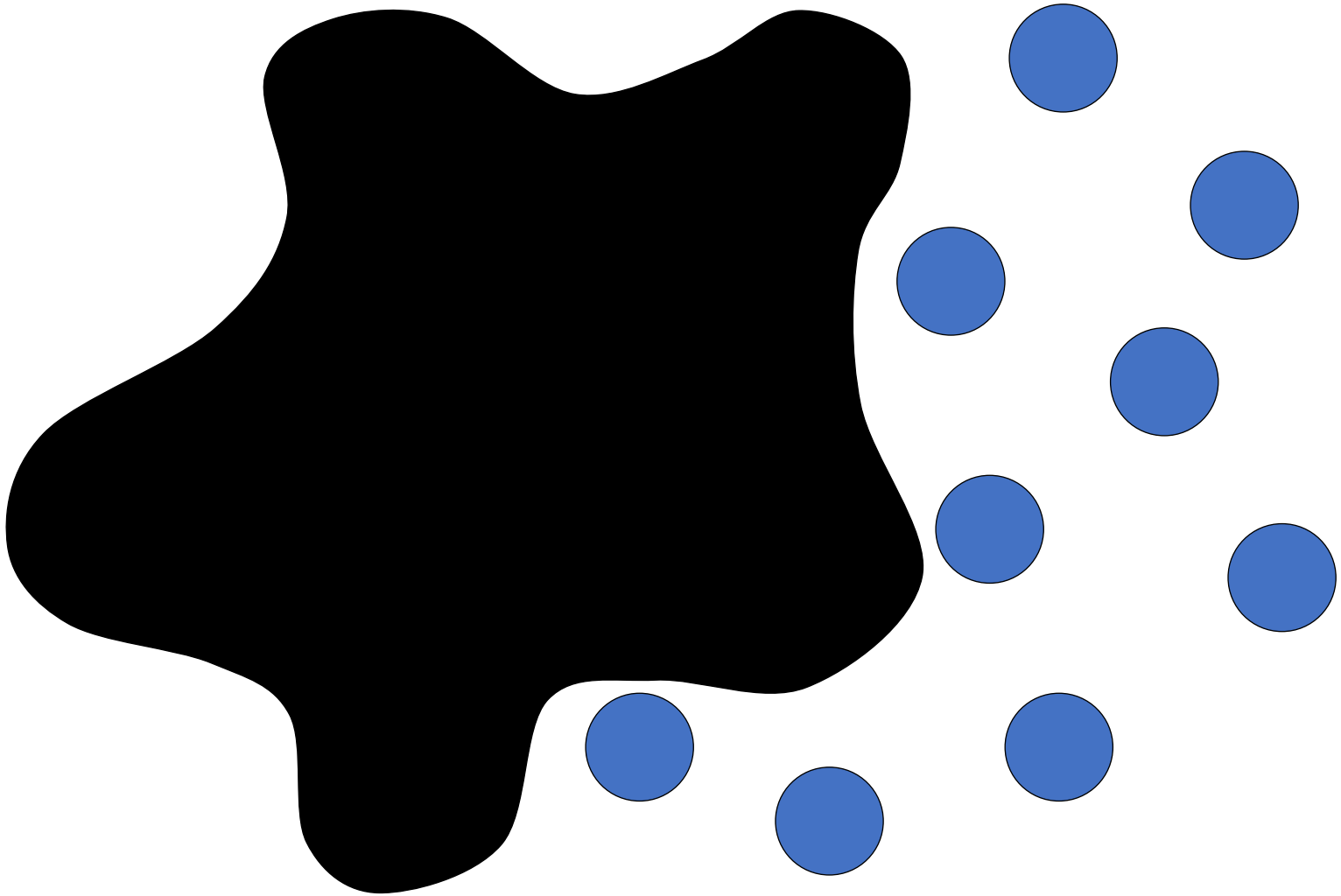

15

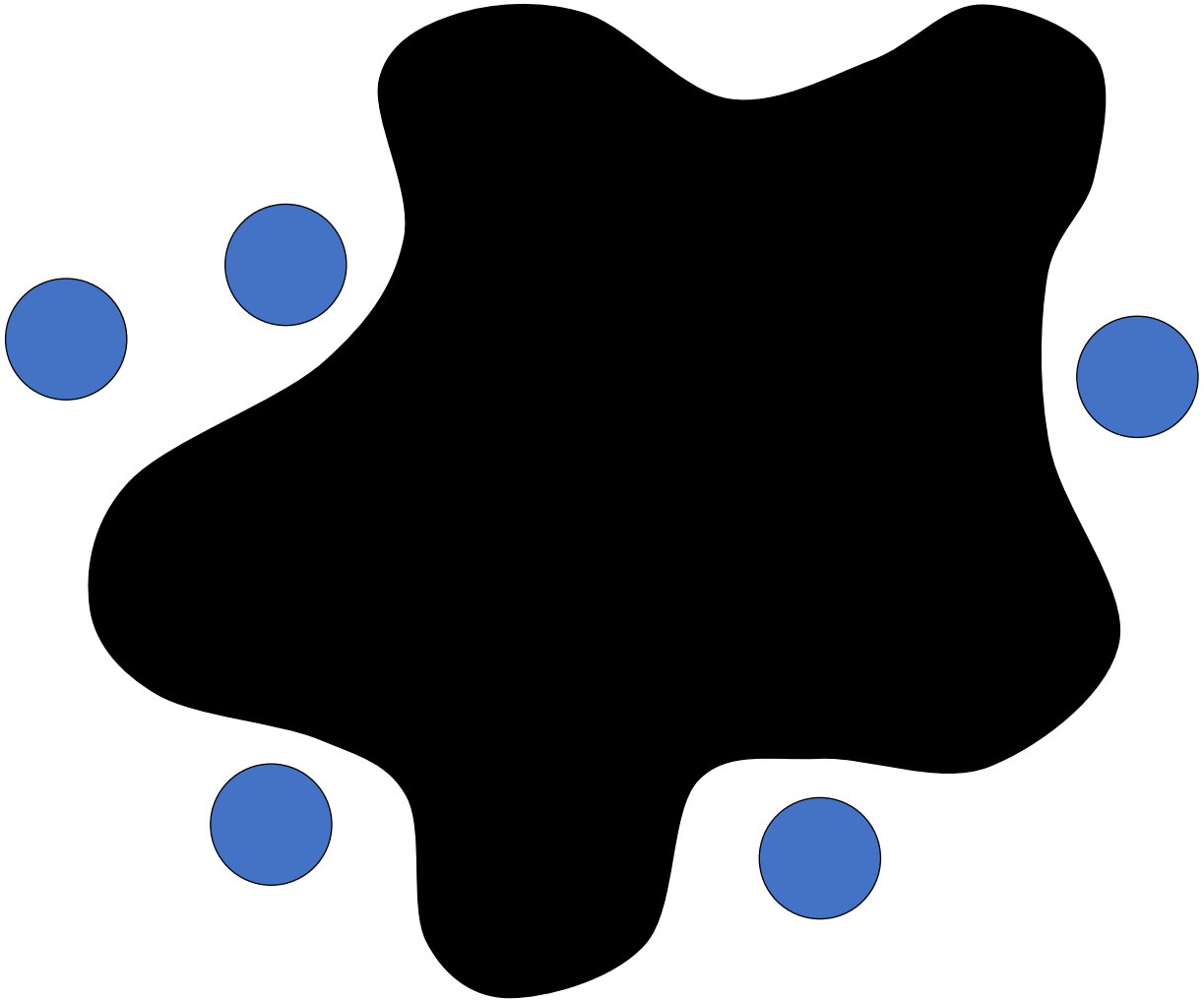

Friday

- Count back by
- Esti-Mysteries

Start at 42. Count back by 2's

Jameson Owen Aichelle Gracie Greyson Skylar

Finn Bao Tayah Lily Miranda Mila Axel

Zander Amila Ambrose TeArio Sarah Hank

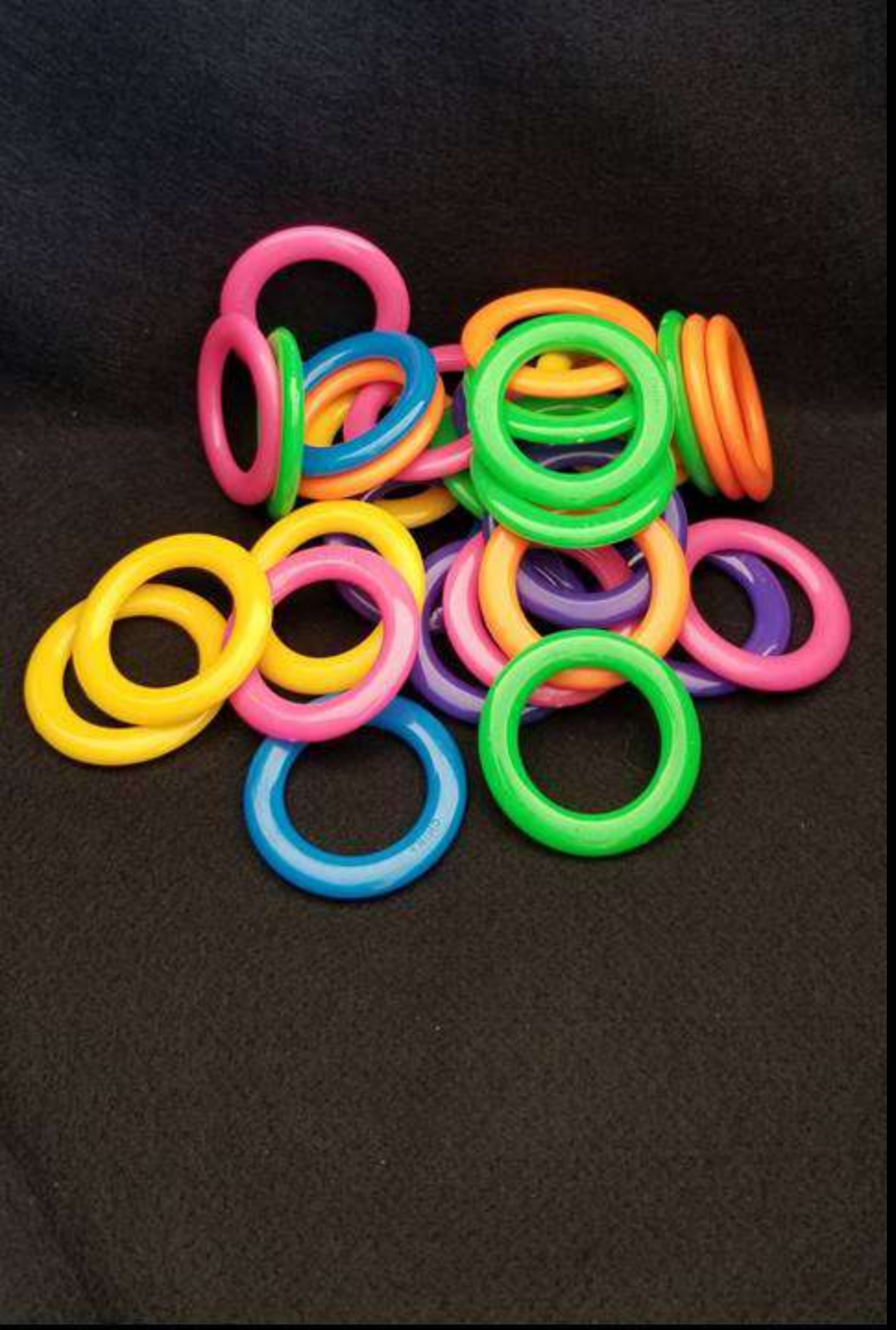

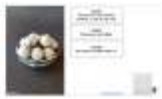

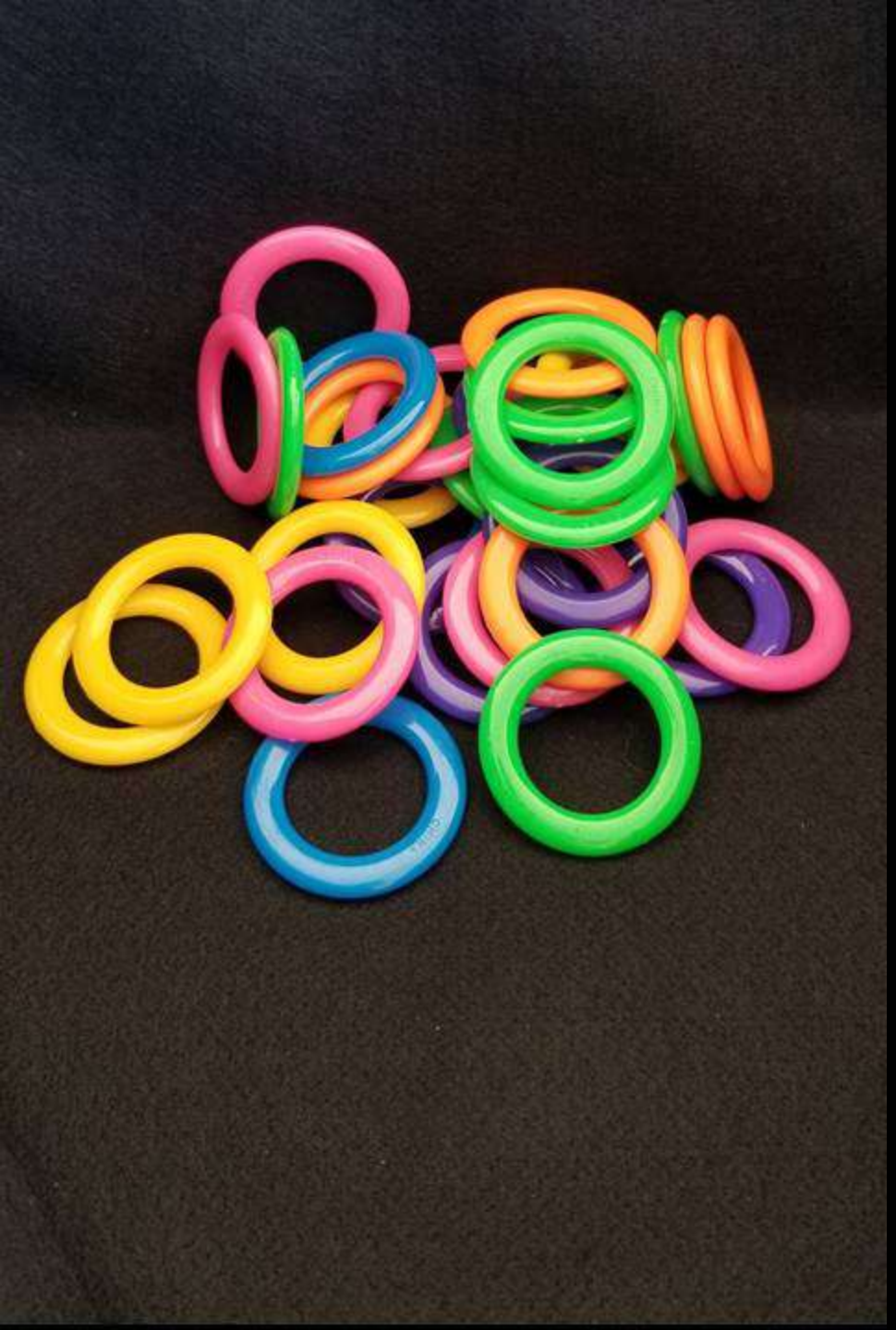

How many colored rings are in the pile?

As the clues appear, use the information to narrow the possibilities to a smaller set. After each clue, use estimation again to determine which of the remaining answers is the most reasonable.

Write down your first estimate. After each clue, you'll see if your estimate is still a possibility. After each clue, if it is no longer possible write down a new estimate – and be prepared to explain why you chose it.

1	2	3	4	5	6	7	8	9	10
11	12	13	14	15	16	17	18	19	20
21	22	23	24	25	26	27	28	29	30
31	32	33	34	35	36	37	38	39	40
41	42	43	44	45	46	47	48	49	50
51	52	53	54	55	56	57	58	59	60
61	62	63	64	65	66	67	68	69	70
71	72	73	74	75	76	77	78	79	80
81	82	83	84	85	86	87	88	89	90
91	92	93	94	95	96	97	98	99	100
101	102	103	104	105	106	107	108	109	110
111	112	113	114	115	116	117	118	119	120

Clue #1

The answer is less than 50.

Clue #2

The answer is an odd number, like 1, 3, 5, 7 …

Circle all of the odd numbers.

Clue #3

The answer does not include the digit 1.

Clue #4

The answer does not include The digit 5.

Clue #5

The value of the digit in the ones place is less than 4.

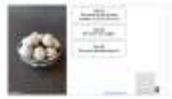

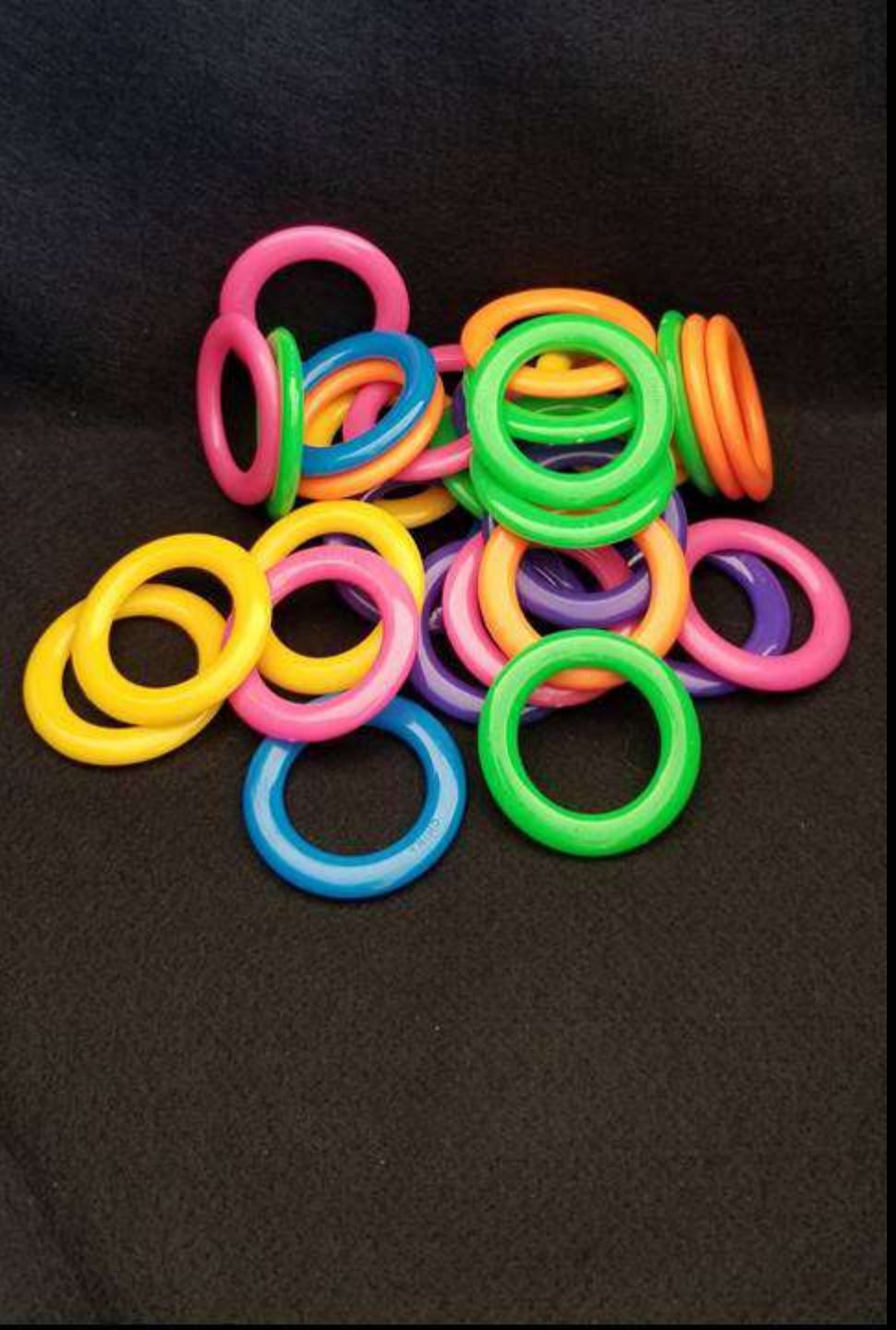

1	2	3	4	5	6	7	8	9	10
11	12	13	14	15	16	17	18	19	20
21	22	23	24	25	26	27	28	29	30
31	32	33	34	35	36	37	38	39	40
41	42	43	44	45	46	47	48	49	50
51	52	53	54	55	56	57	58	59	60
61	62	63	64	65	66	67	68	69	70
71	72	73	74	75	76	77	78	79	80
81	82	83	84	85	86	87	88	89	90
91	92	93	94	95	96	97	98	99	100
101	102	103	104	105	106	107	108	109	110
111	112	113	114	115	116	117	118	119	120

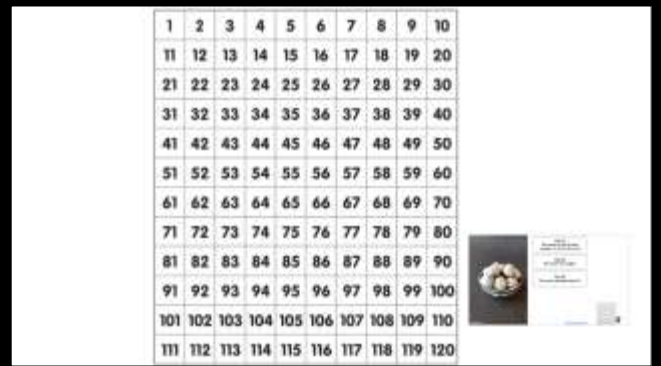

After seeing the clues, you have narrowed the possibilities to a small set of numbers. Before you see the answer, select your final estimate. Write it down, and explain to someone why you chose that number.

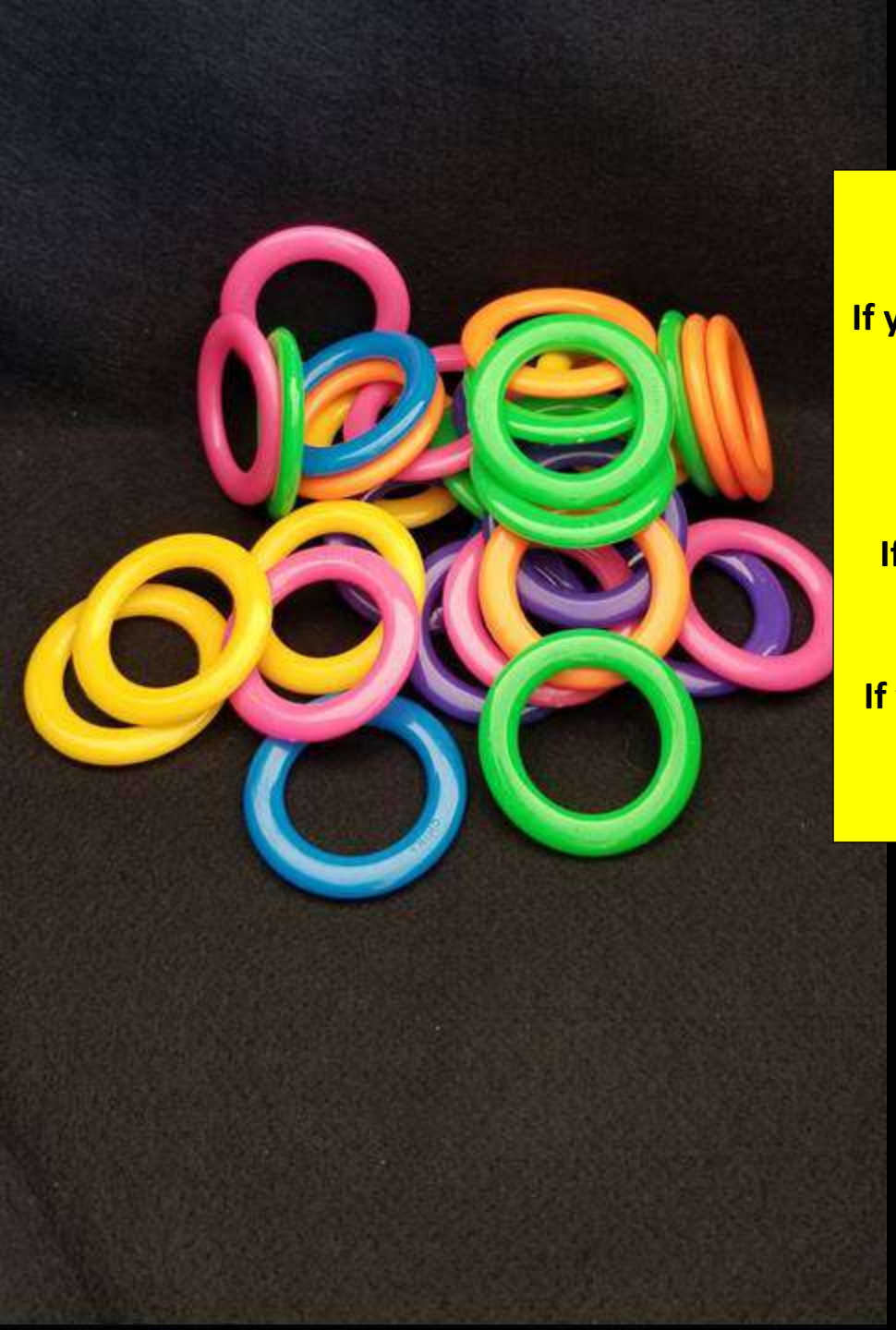

1	2	3	4	5	6	7	8	9	10
11	12	13	14	15	16	17	18	19	20
21	22	23	24	25	26	27	28	29	30
31	32	33	34	35	36	37	38	39	40
41	42	43	44	45	46	47	48	49	50
51	52	53	54	55	56	57	58	59	60
61	62	63	64	65	66	67	68	69	70
71	72	73	74	75	76	77	78	79	80
81	82	83	84	85	86	87	88	89	90
91	92	93	94	95	96	97	98	99	100
101	102	103	104	105	106	107	108	109	110
111	112	113	114	115	116	117	118	119	120

The Reveal

Click to see the answer.

Important Note:
If you can see this box, then the slide show is not playing and the reveal won't work.

Here is the solution:

If you are using PowerPoint, click on Slide Show, then click on From Current Slide.

If you are using Google Slides, click on View then Present.

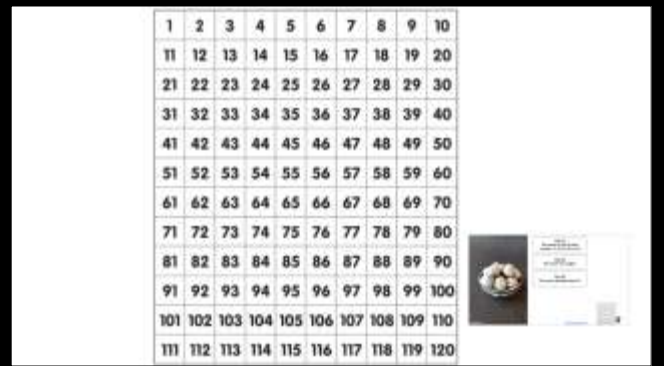

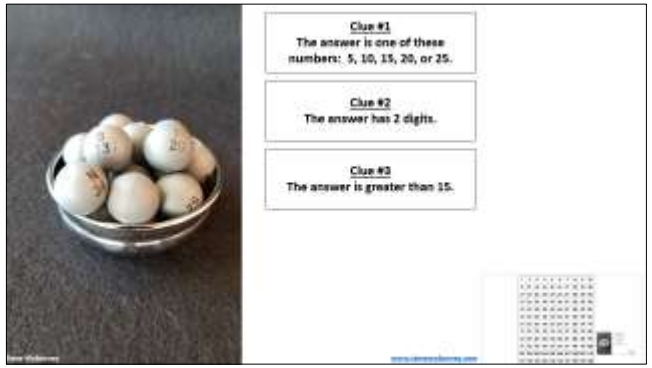

1	2	3	4	5	6	7	8	9	10
11	12	13	14	15	16	17	18	19	20
21	22	23	24	25	26	27	28	29	30
31	32	33	34	35	36	37	38	39	40
41	42	43	44	45	46	47	48	49	50
51	52	53	54	55	56	57	58	59	60
61	62	63	64	65	66	67	68	69	70
71	72	73	74	75	76	77	78	79	80
81	82	83	84	85	86	87	88	89	90
91	92	93	94	95	96	97	98	99	100
101	102	103	104	105	106	107	108	109	110
111	112	113	114	115	116	117	118	119	120

1	2	3	4	5	6	7	8	9	10
11	12	13	14	15	16	17	18	19	20
21	22	23	24	25	26	27	28	29	30
31	32	33	34	35	36	37	38	39	40
41	42	43	44	45	46	47	48	49	50
51	52	53	54	55	56	57	58	59	60
61	62	63	64	65	66	67	68	69	70
71	72	73	74	75	76	77	78	79	80
81	82	83	84	85	86	87	88	89	90
91	92	93	94	95	96	97	98	99	100
101	102	103	104	105	106	107	108	109	110
111	112	113	114	115	116	117	118	119	120