Monday

- Count by
- Quick Pictures

Count by 5's

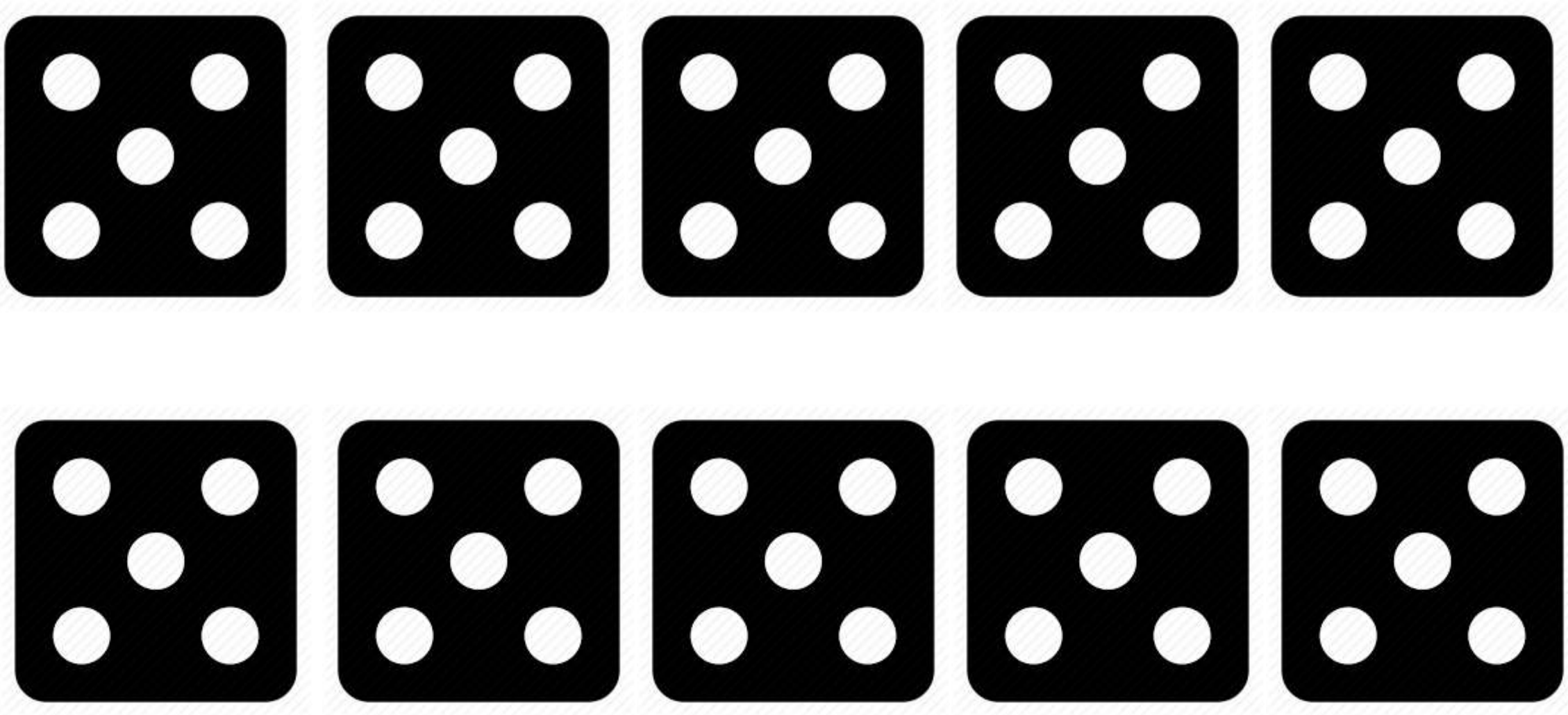

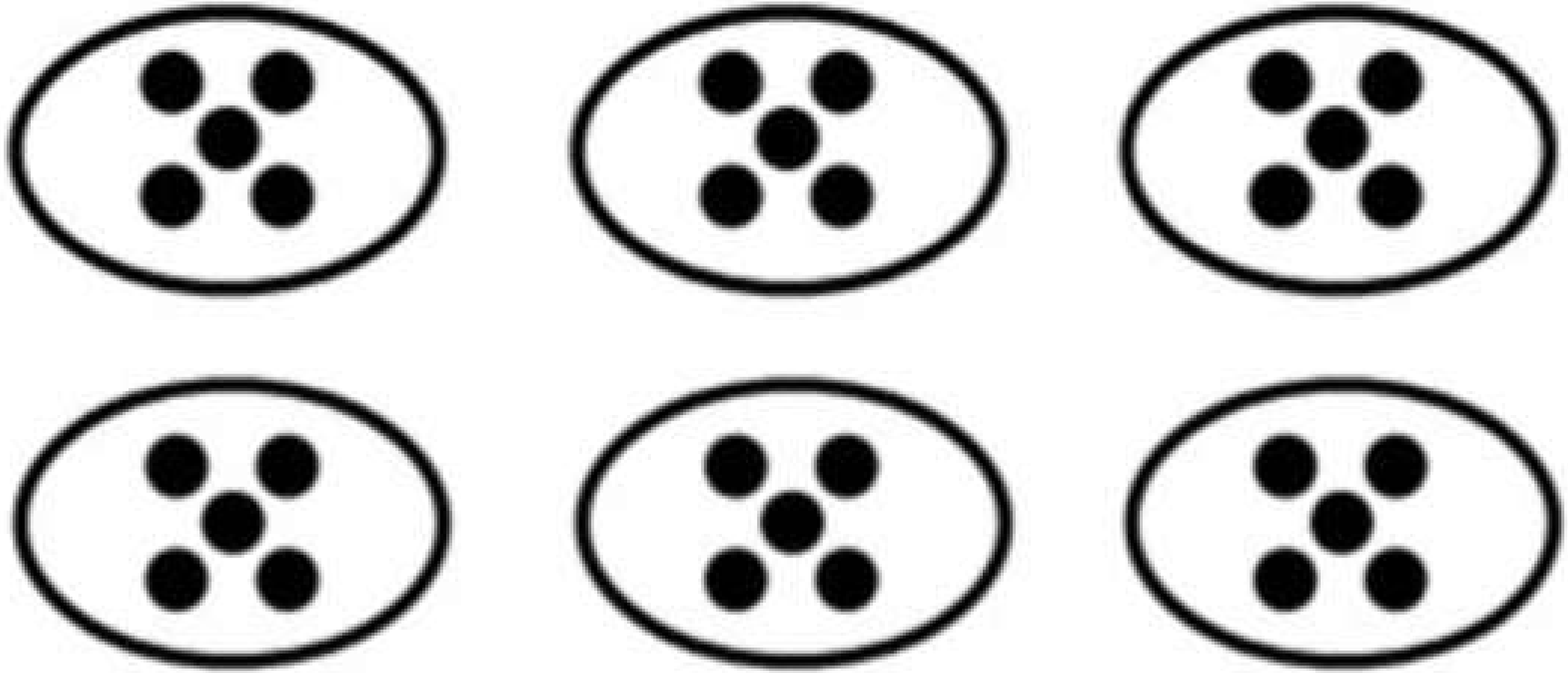

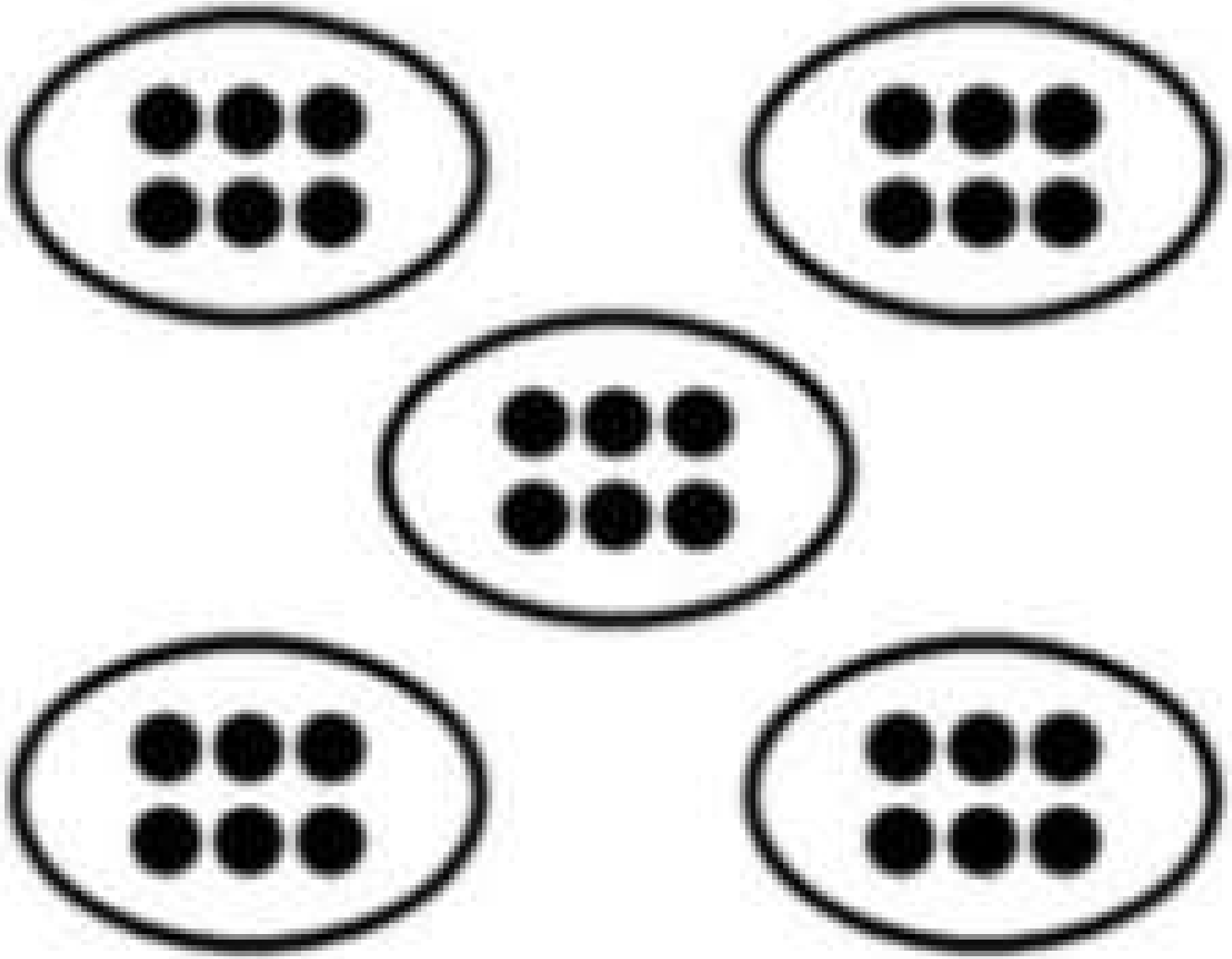

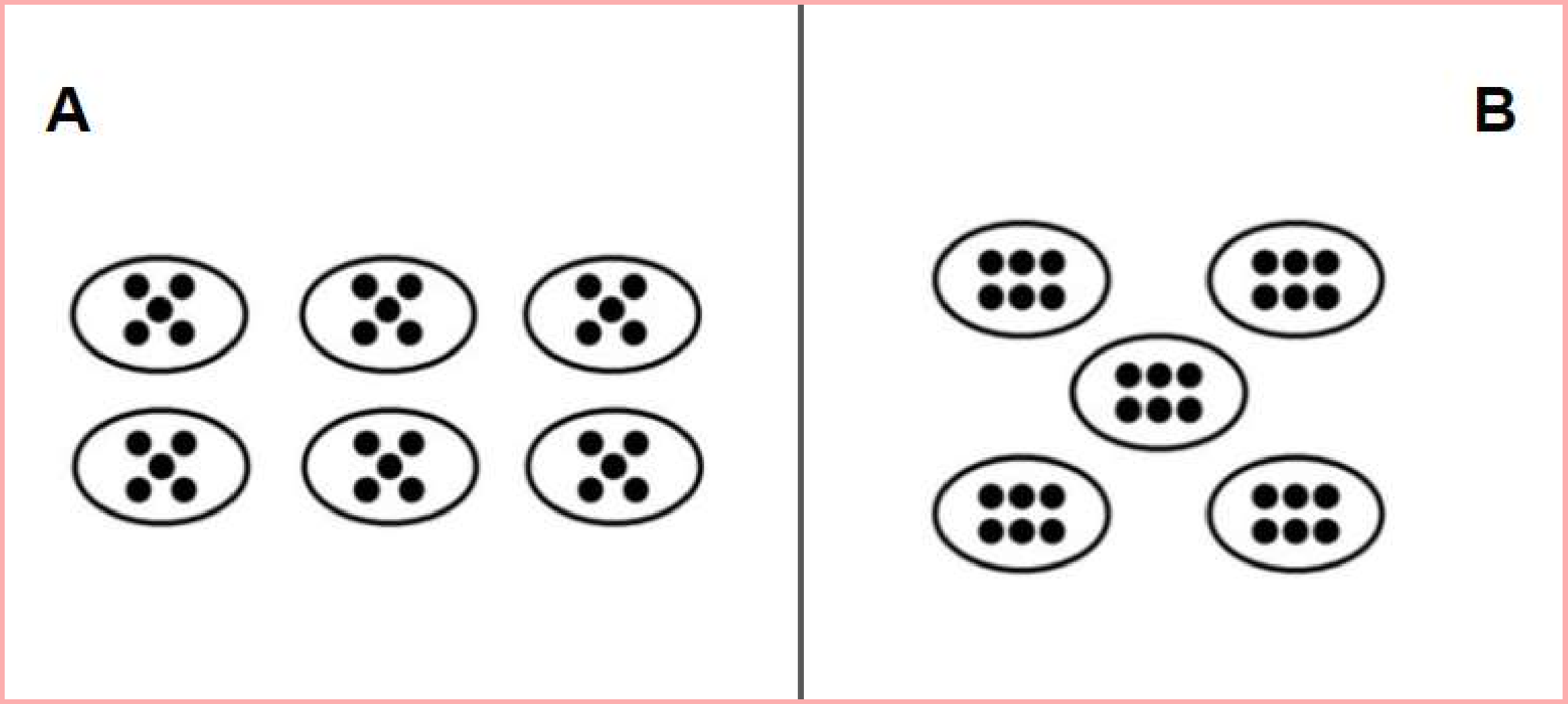

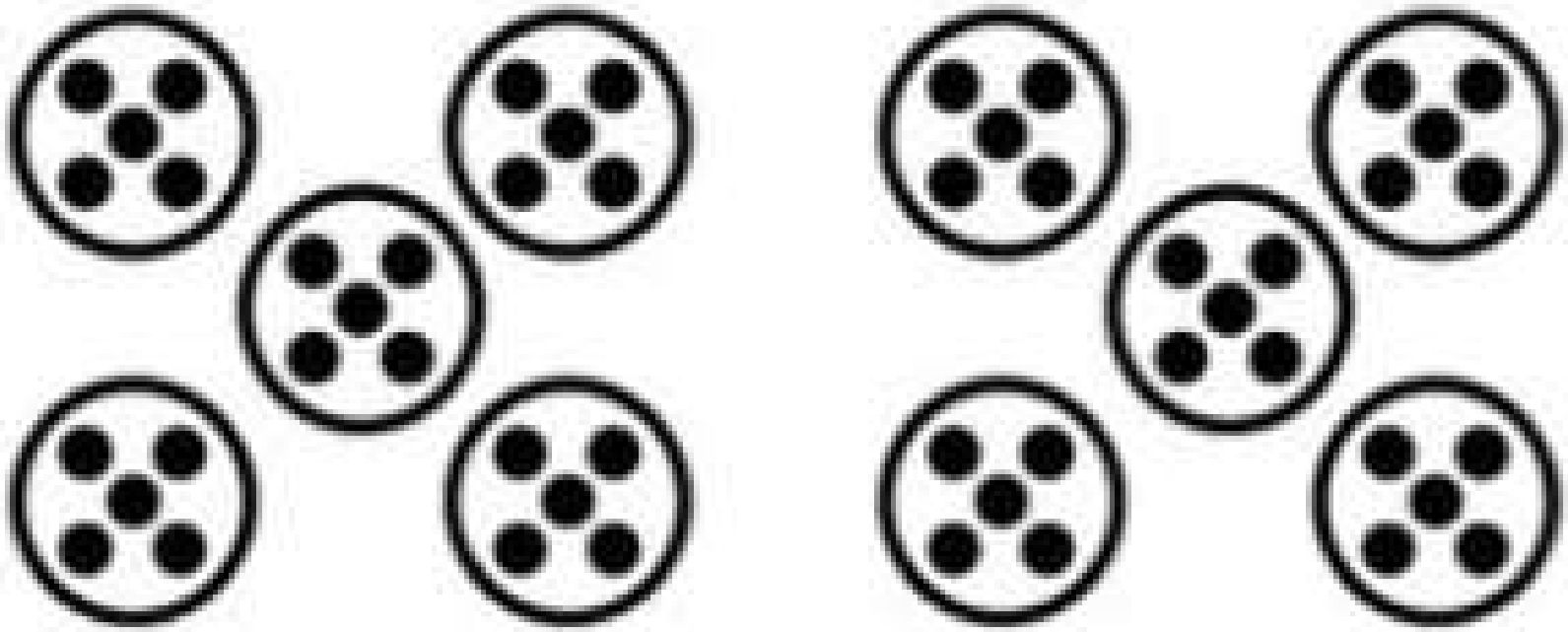

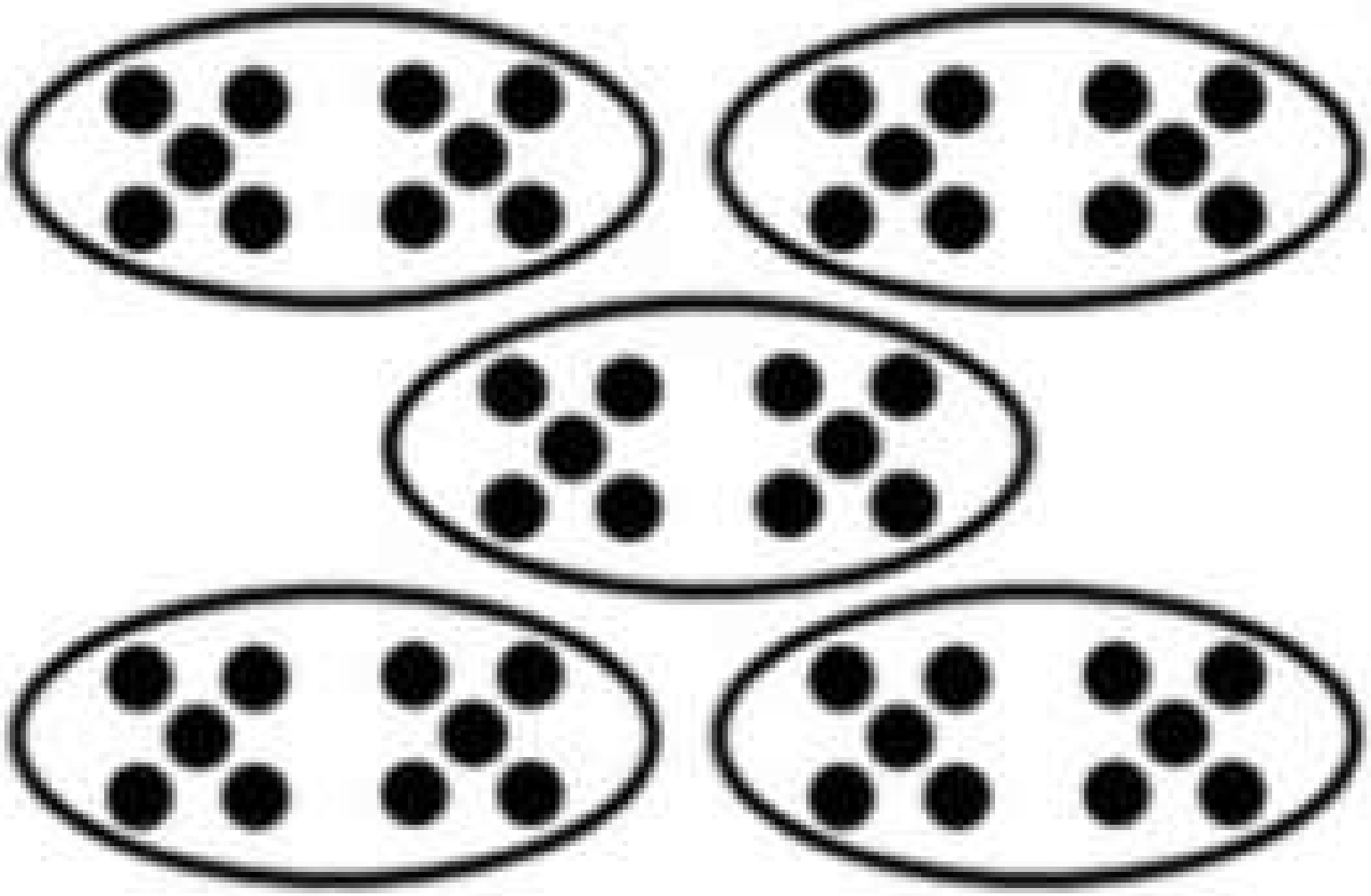

What is the connection between these two sets?

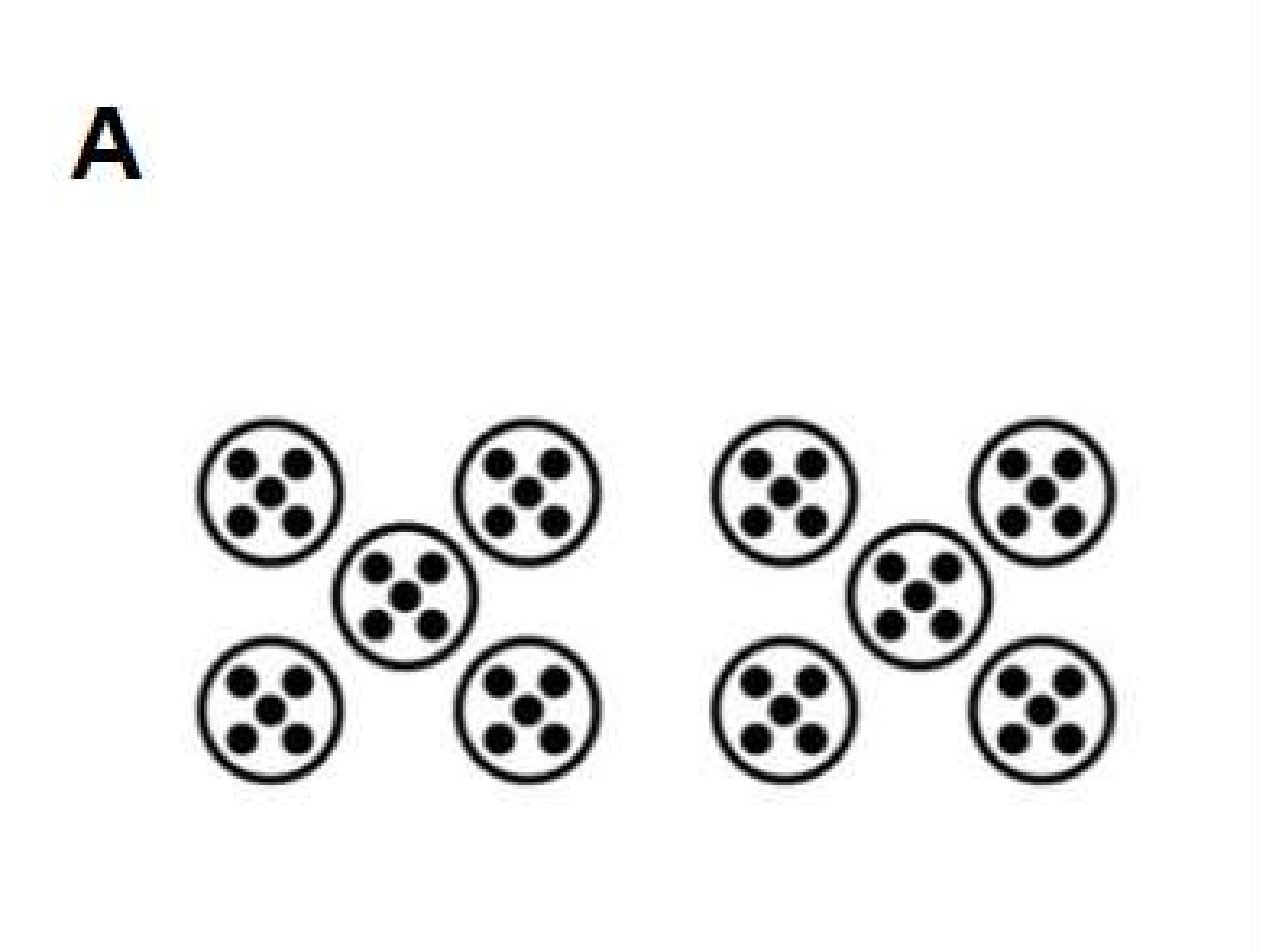

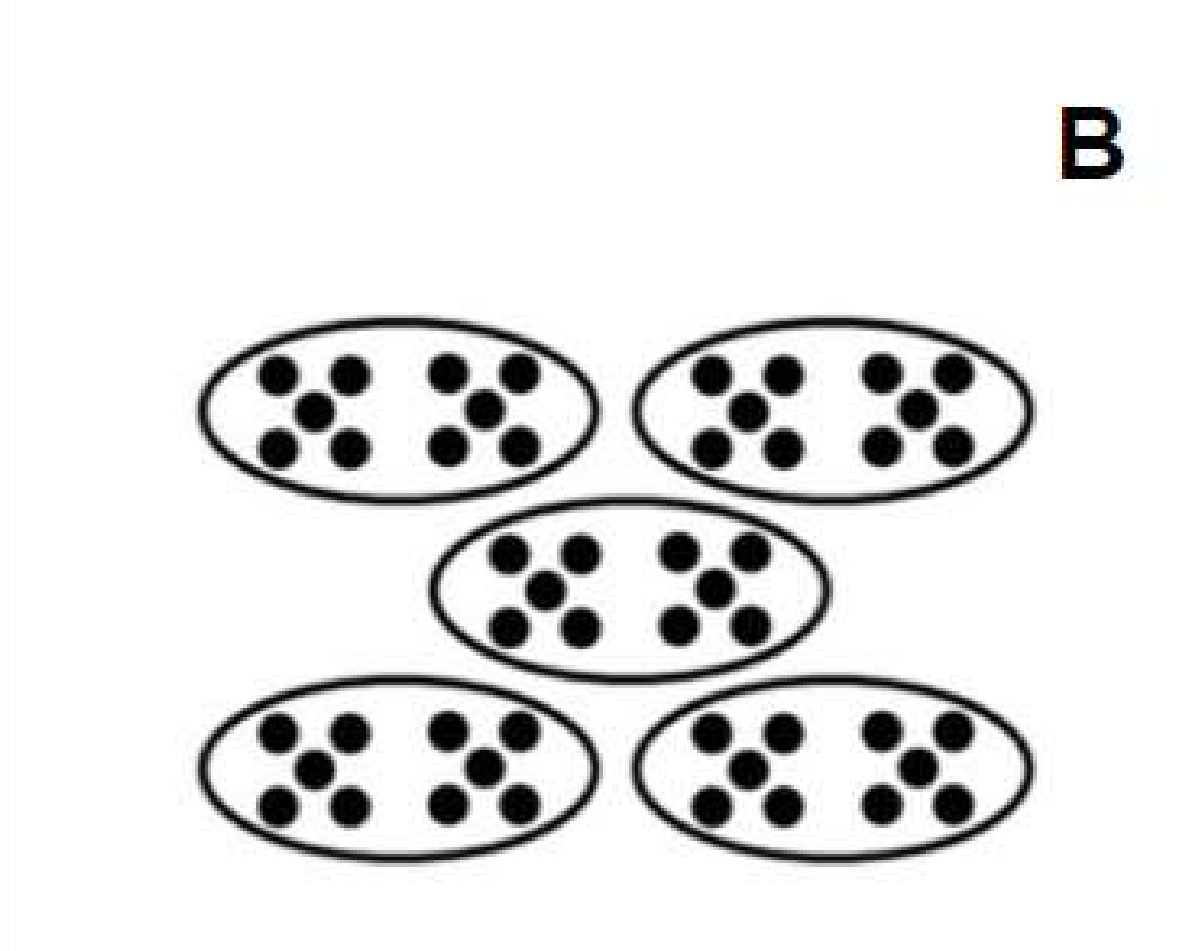

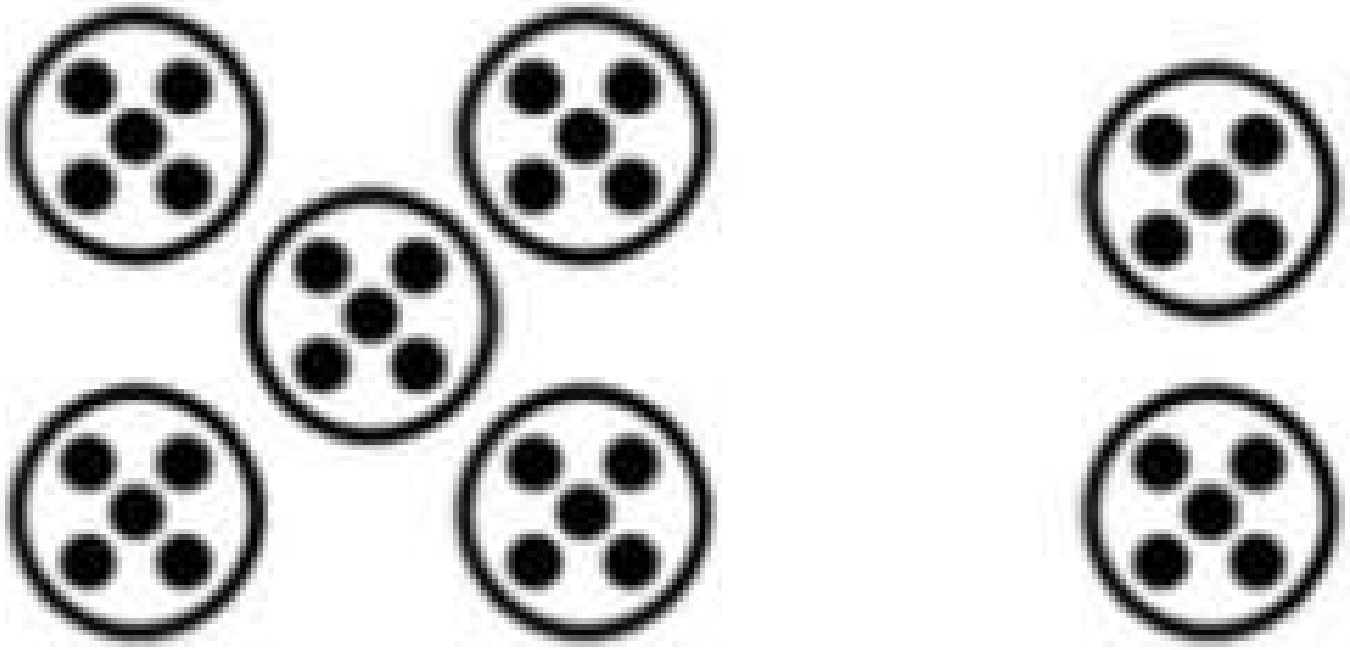

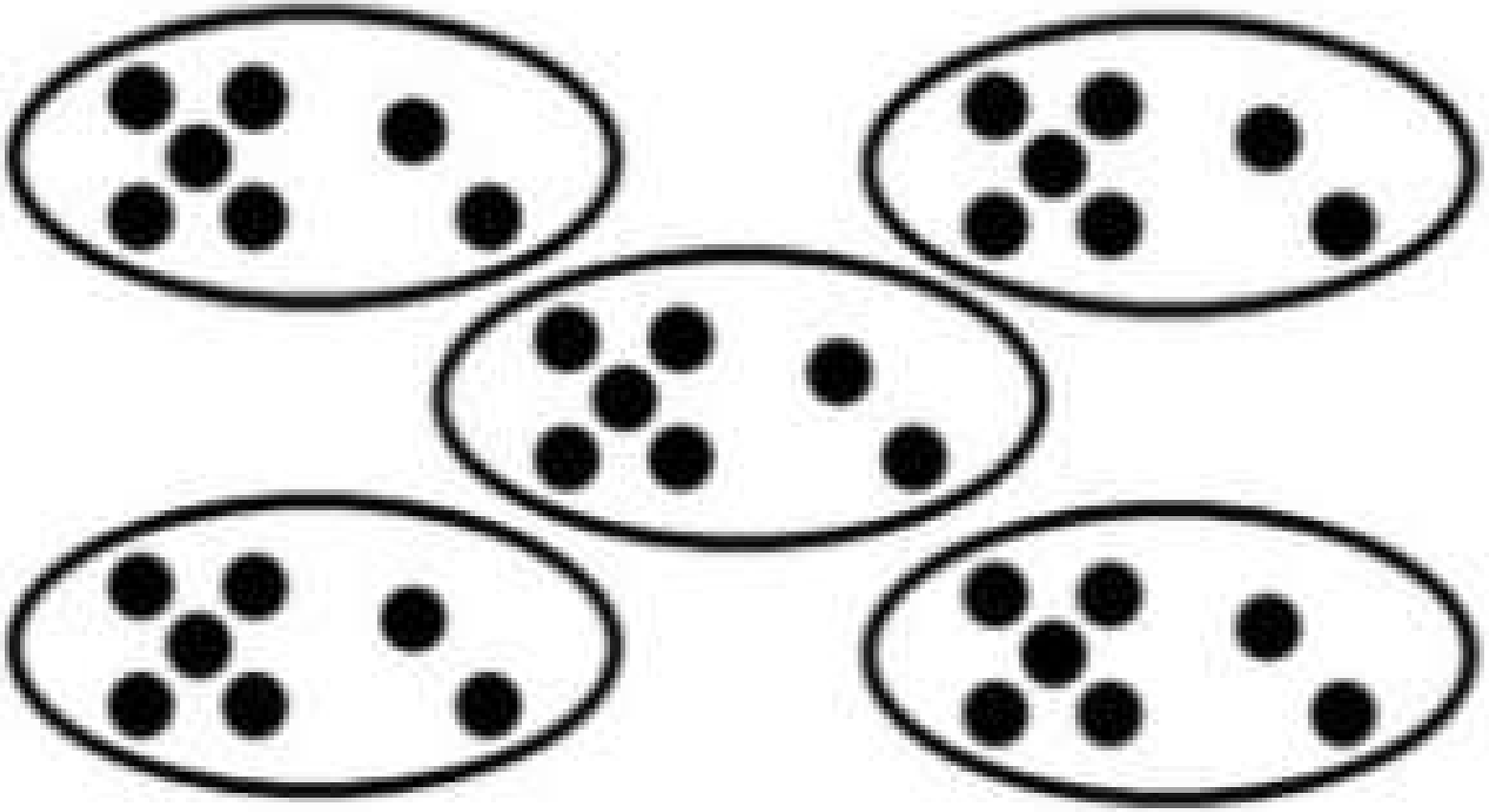

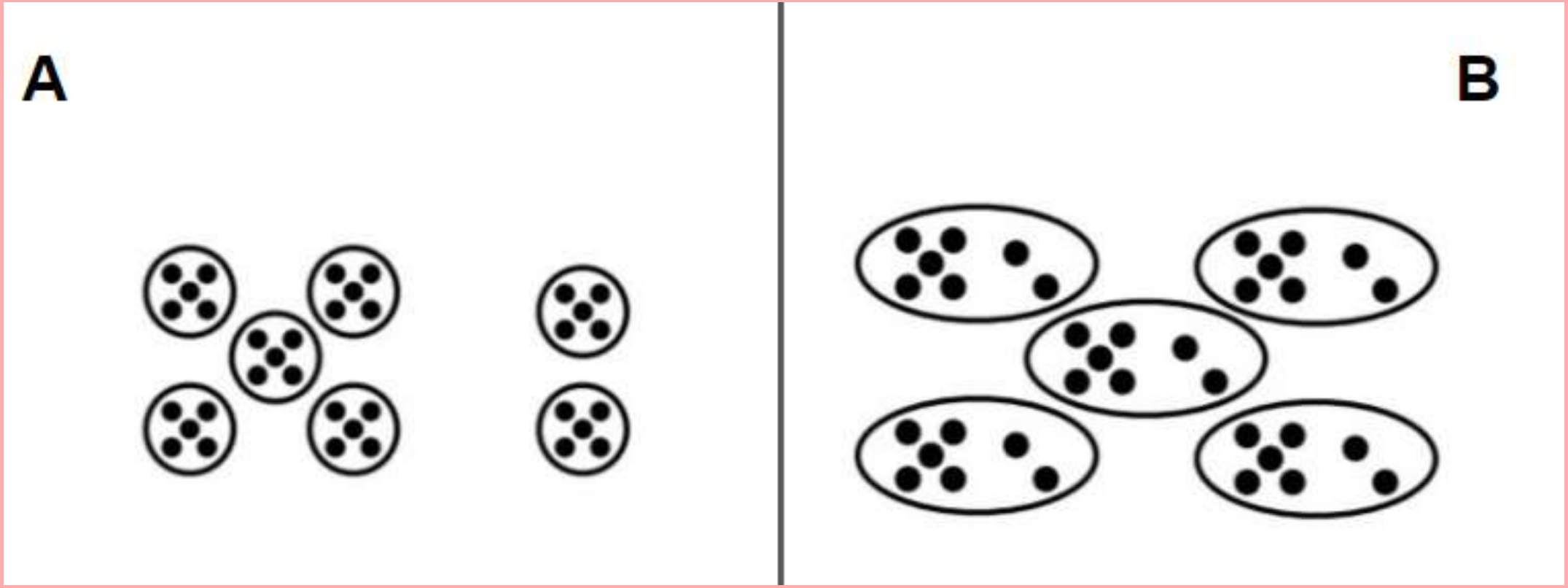

What is the connection between these two sets?

A
B

Tuesday

- Count by
- Guess My Rule

Start at 0. Count up by 5's

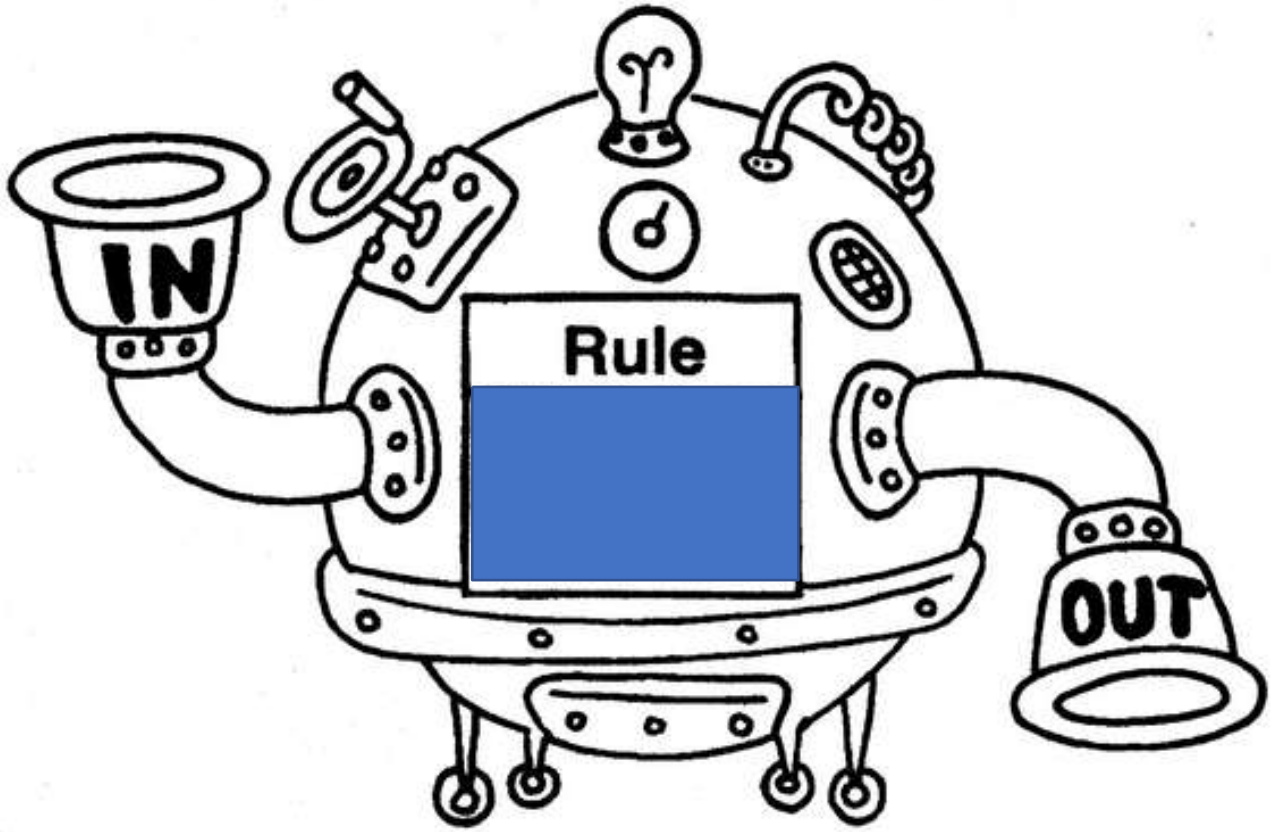

Finn Bao Tayah Lily Miranda Mila Axel

Jameson Owen Aichelle Gracie Greyson Skylar

Zander Amila Ambrose TeArio Sarah Hank

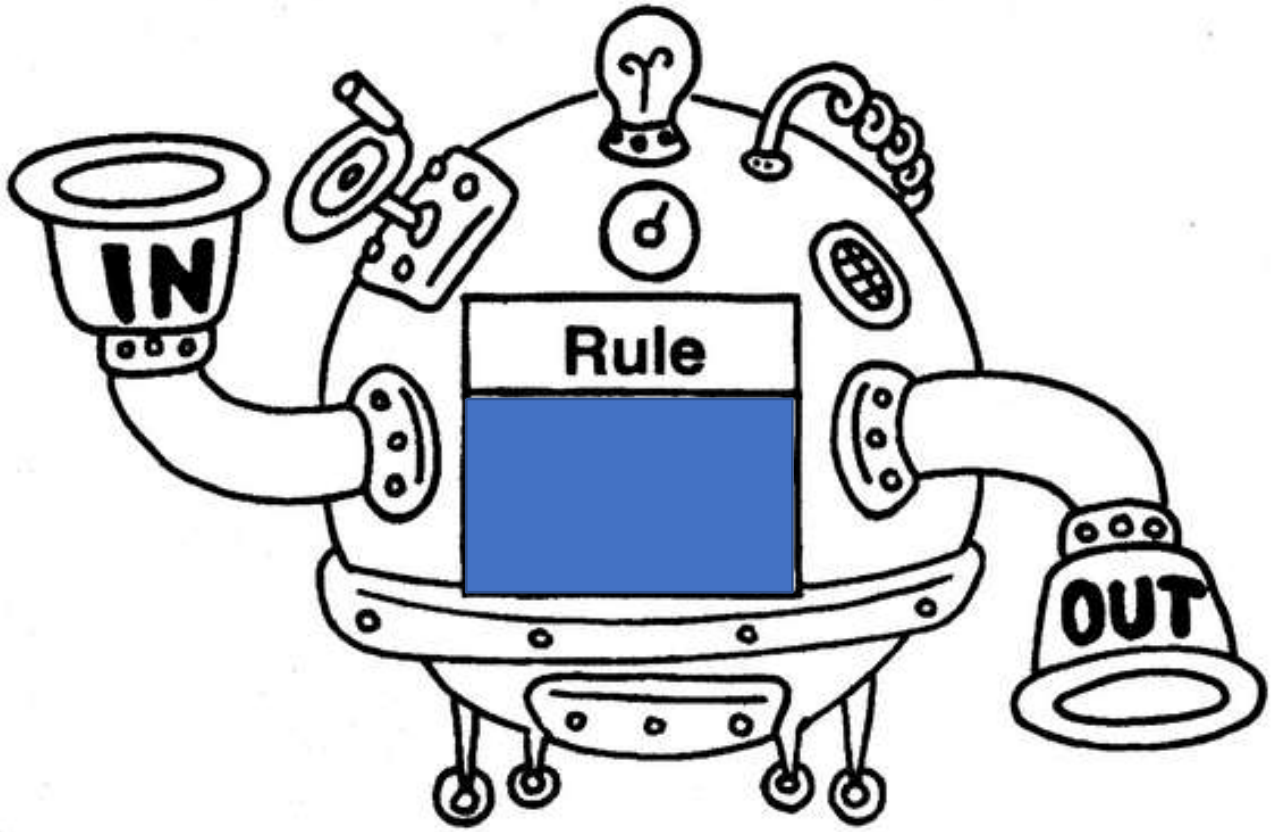

In	Out
2	4
13	15
24	26
38	
89	
145	
299	

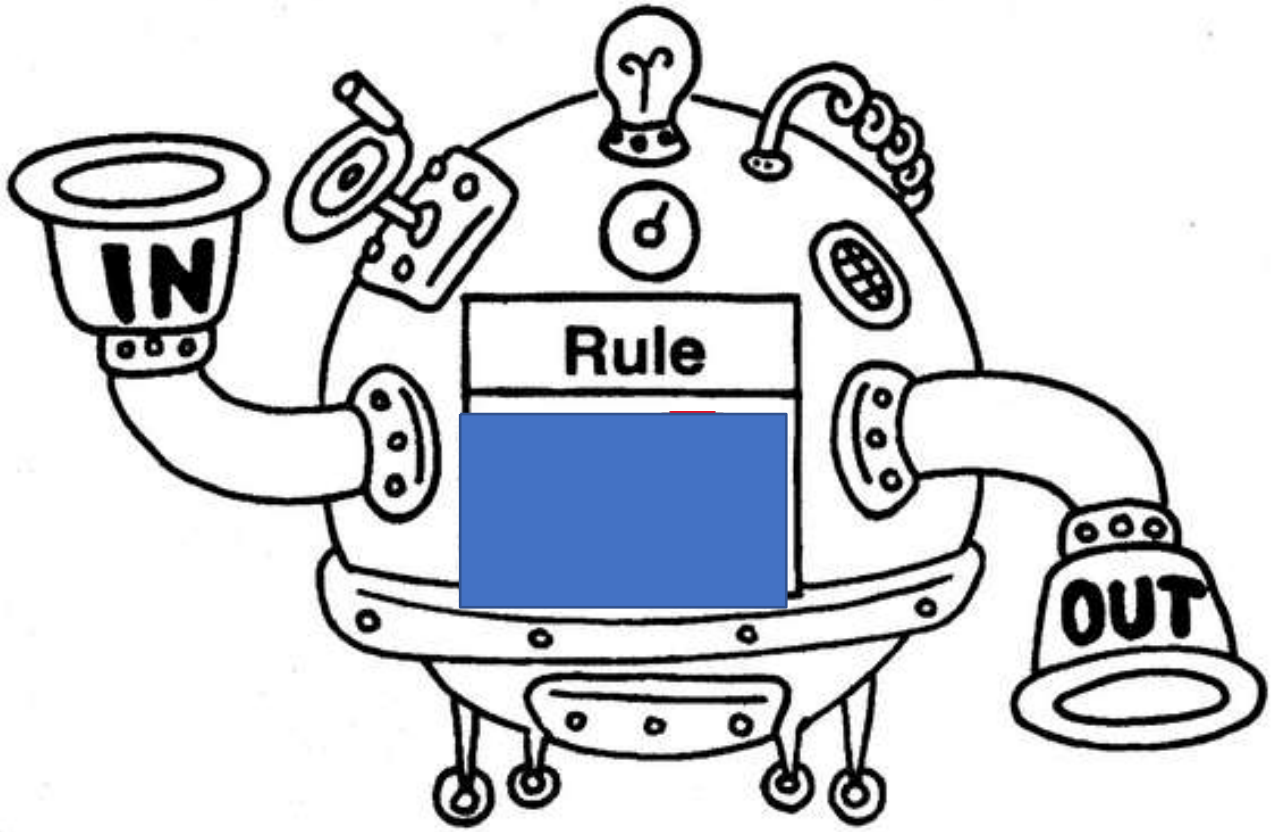

In	Out
2	7
10	15
25	30
38	
90	
145	
299	

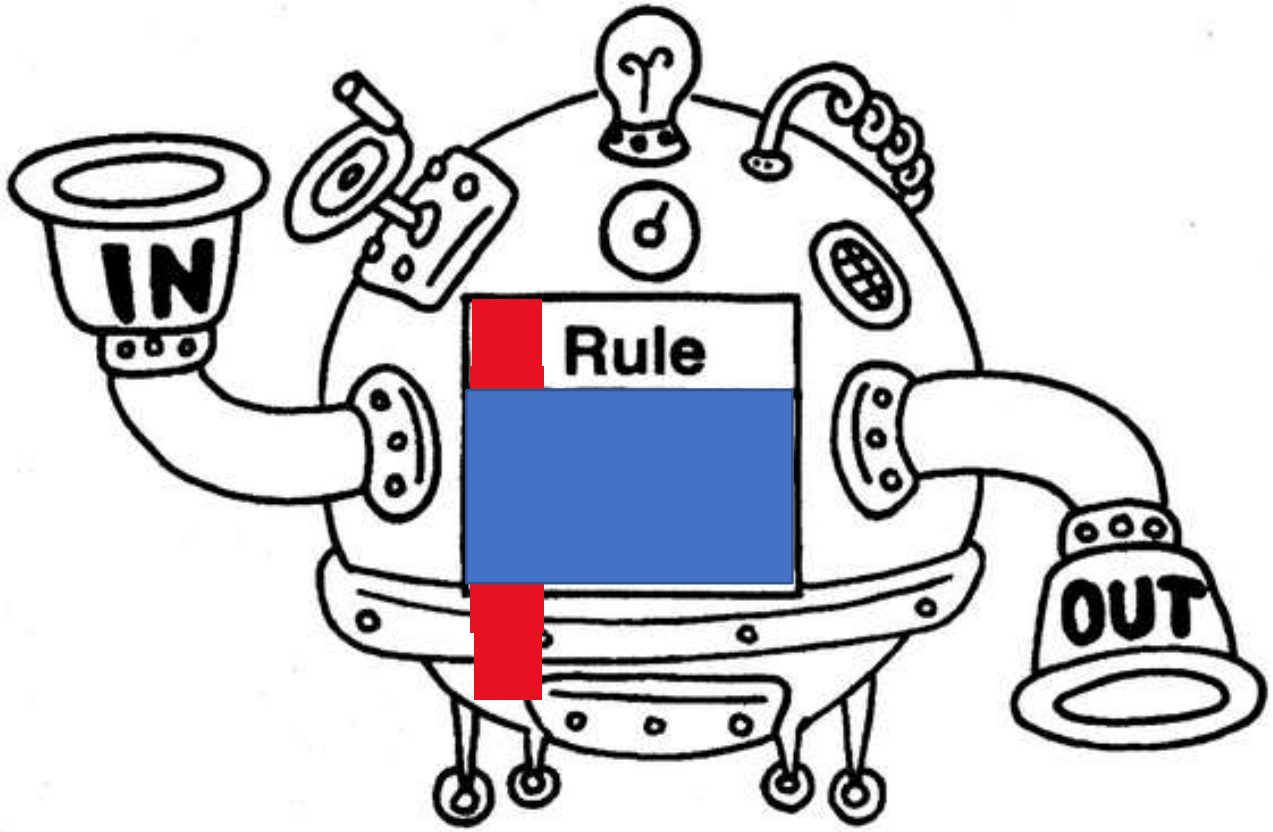

In	Out
2	12
13	23
25	35
38	
90	
145	
299	

In	Out
2	12
13	23
25	35
38	
90	
145	
299	

Wednesday

- Count by
- Same or Different, WODB

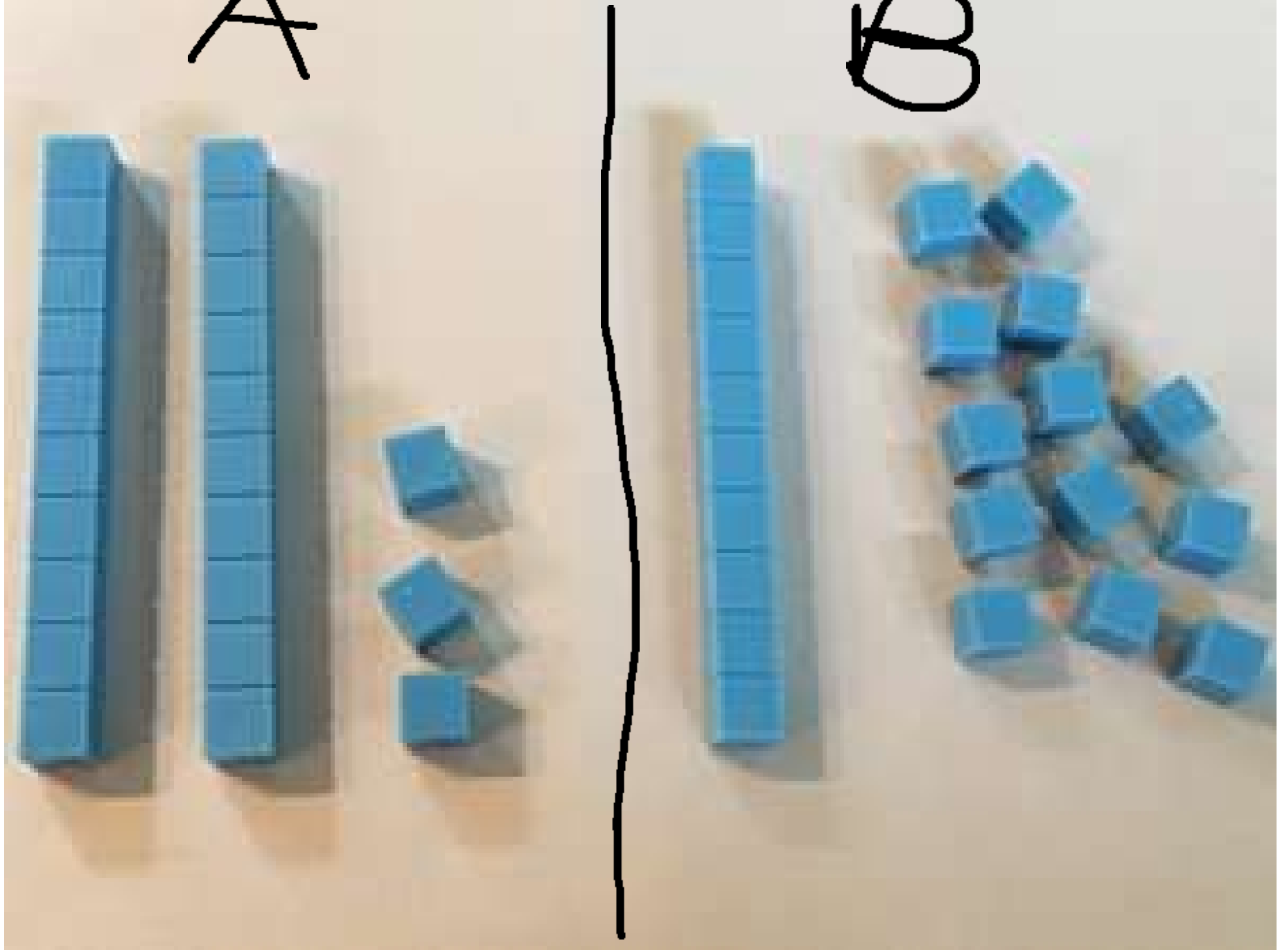

Count by 5's- (write pattern vertically and look for patterns

A
B

A

5 tens and 5 ones

B

3 tens and 25 ones

A

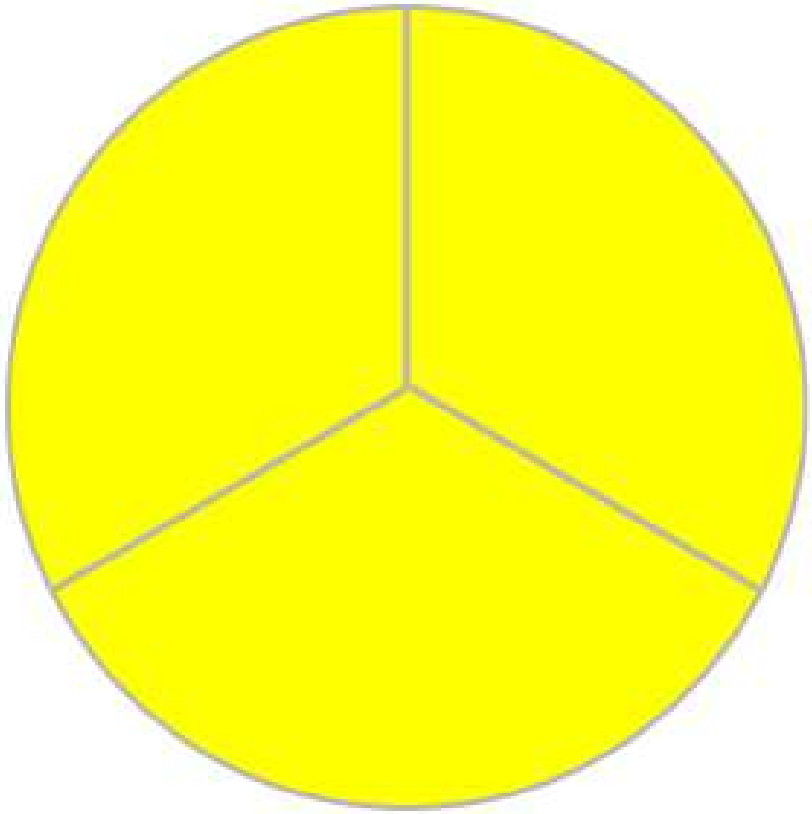

B

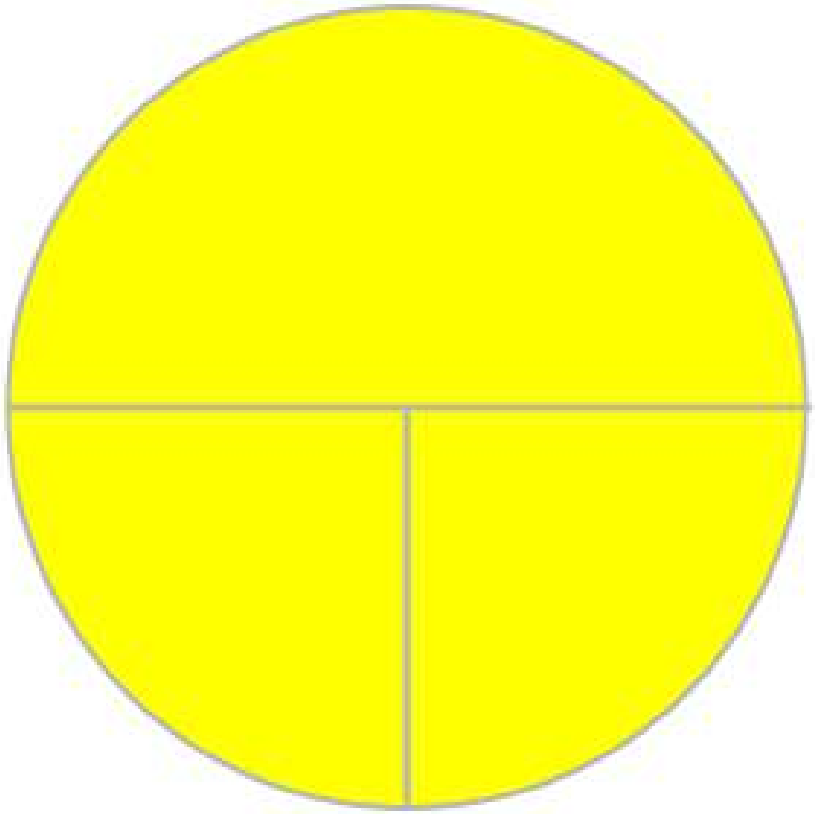

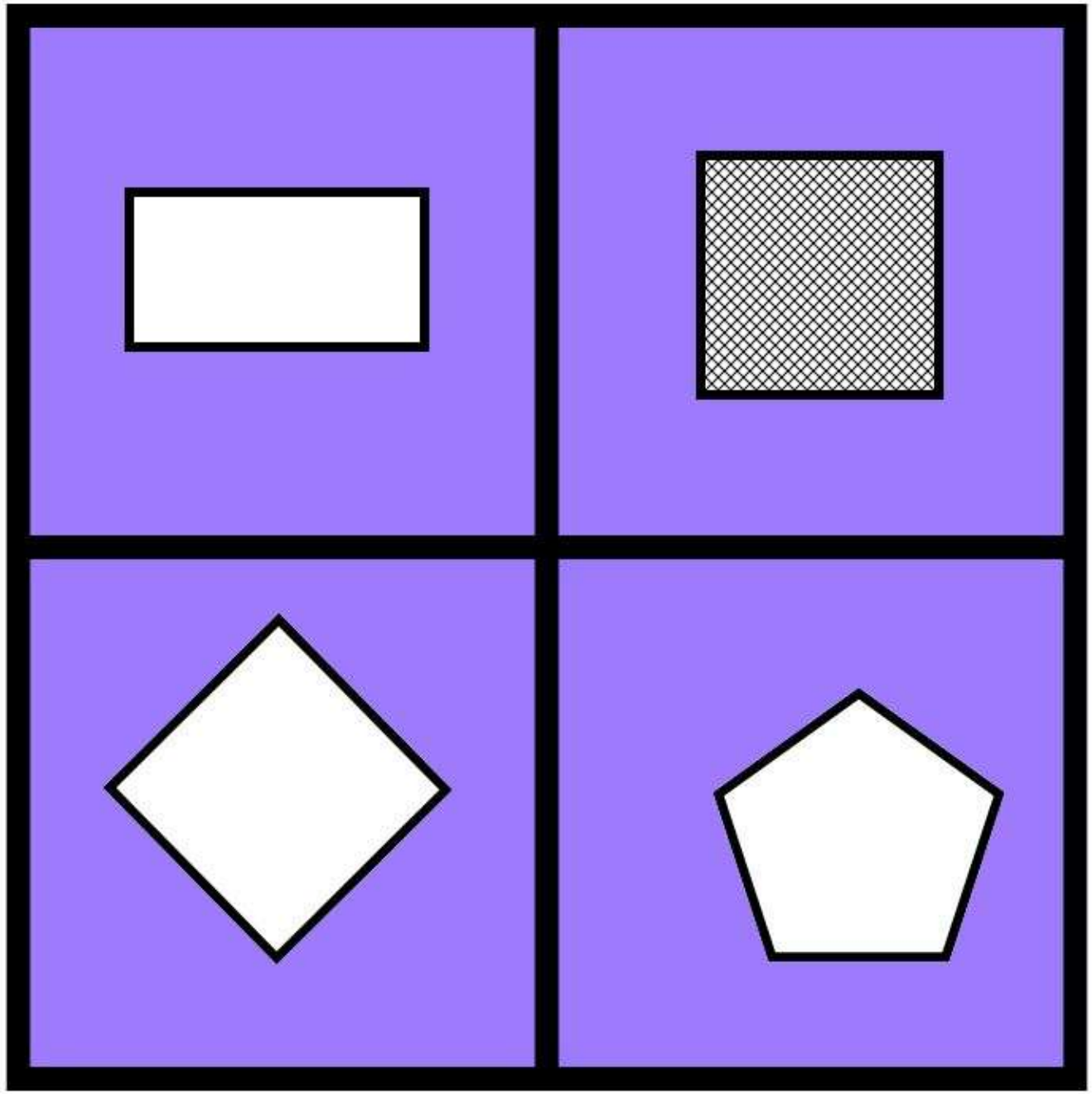

Thursday

- Count by
- Splat

Start at 35. Count up by 5's

Finn Bao Tayah Lily Miranda Mila Axel

Jameson Owen Aichelle Gracie Greyson Skylar

Zander Amila Ambrose TeArio Sarah Hank

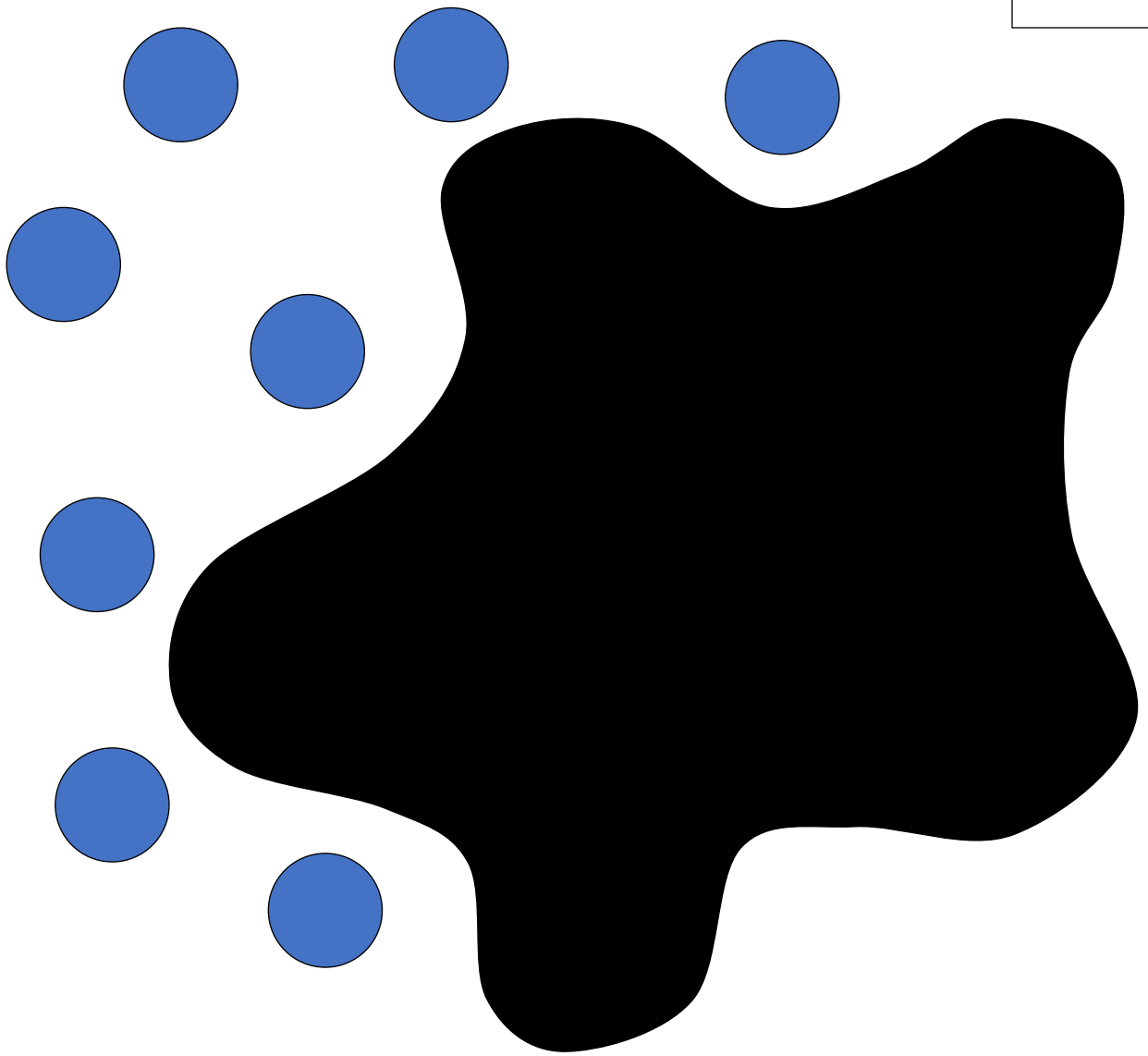

How many blue shapes do you

Splat!

How many shapes are under the splat? How do

How else could you know?

Let's look under the splat to see how many shapes

What can we learn from this picture?

17

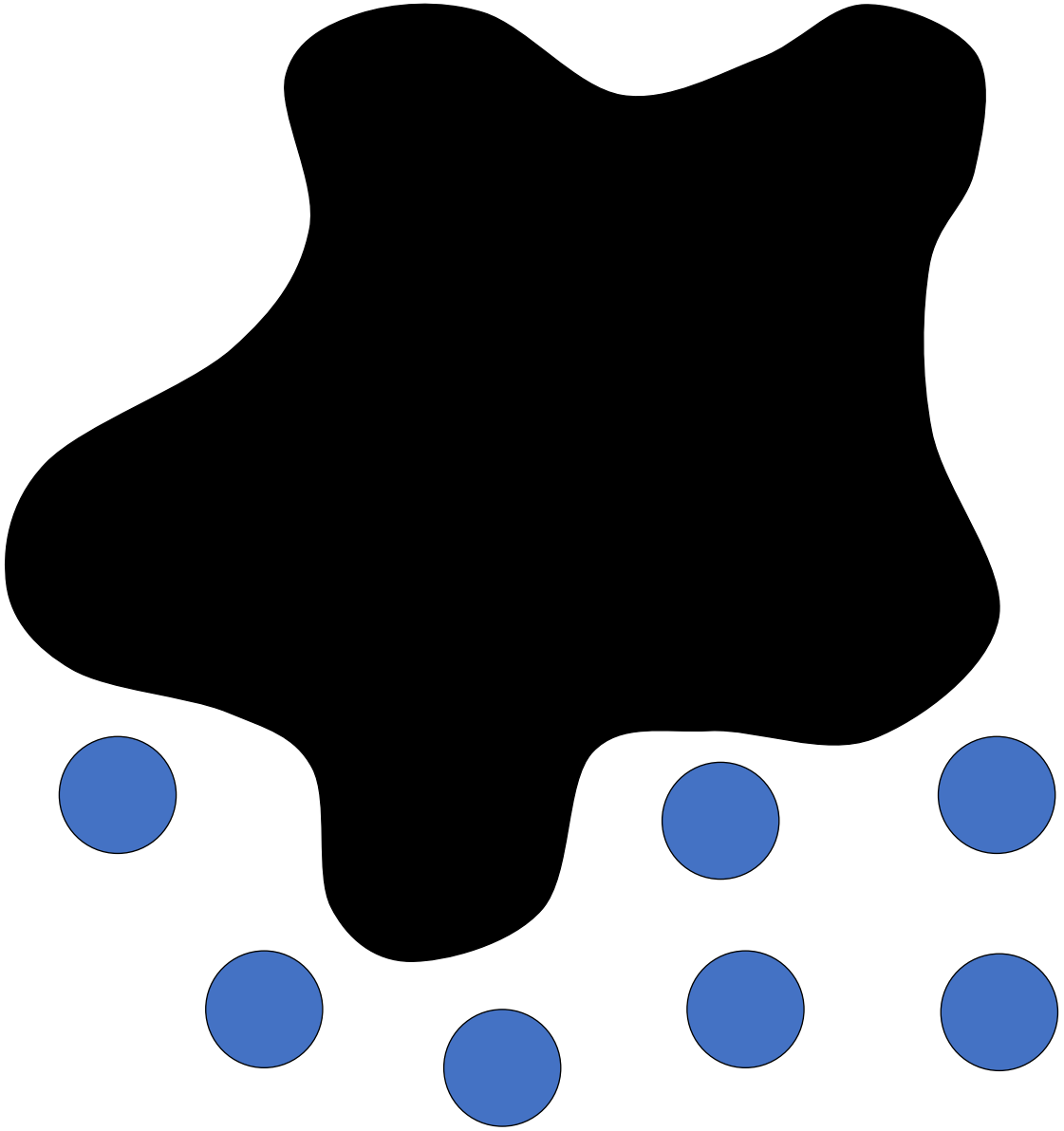

How many blue shapes do you

Splat!

How many shapes are under the splat? How do

How else could you know?

Let's look under the splat to see how many shapes

What can we learn from this picture?

15

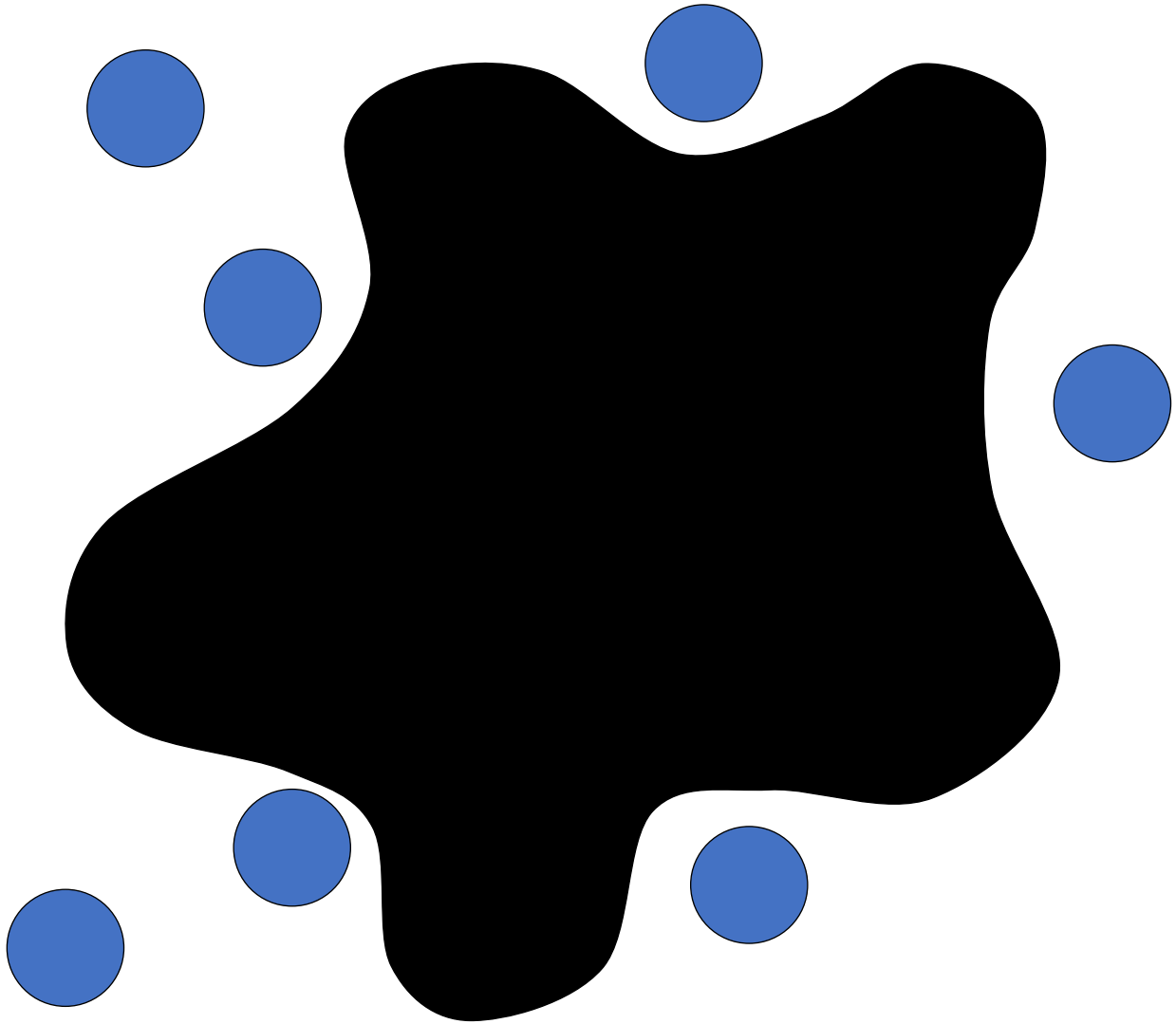

How many blue shapes do you

Splat!

How many shapes are under the splat? How do

How else could you know?

Let's look under the splat to see how many shapes

What can we learn from this picture?

16

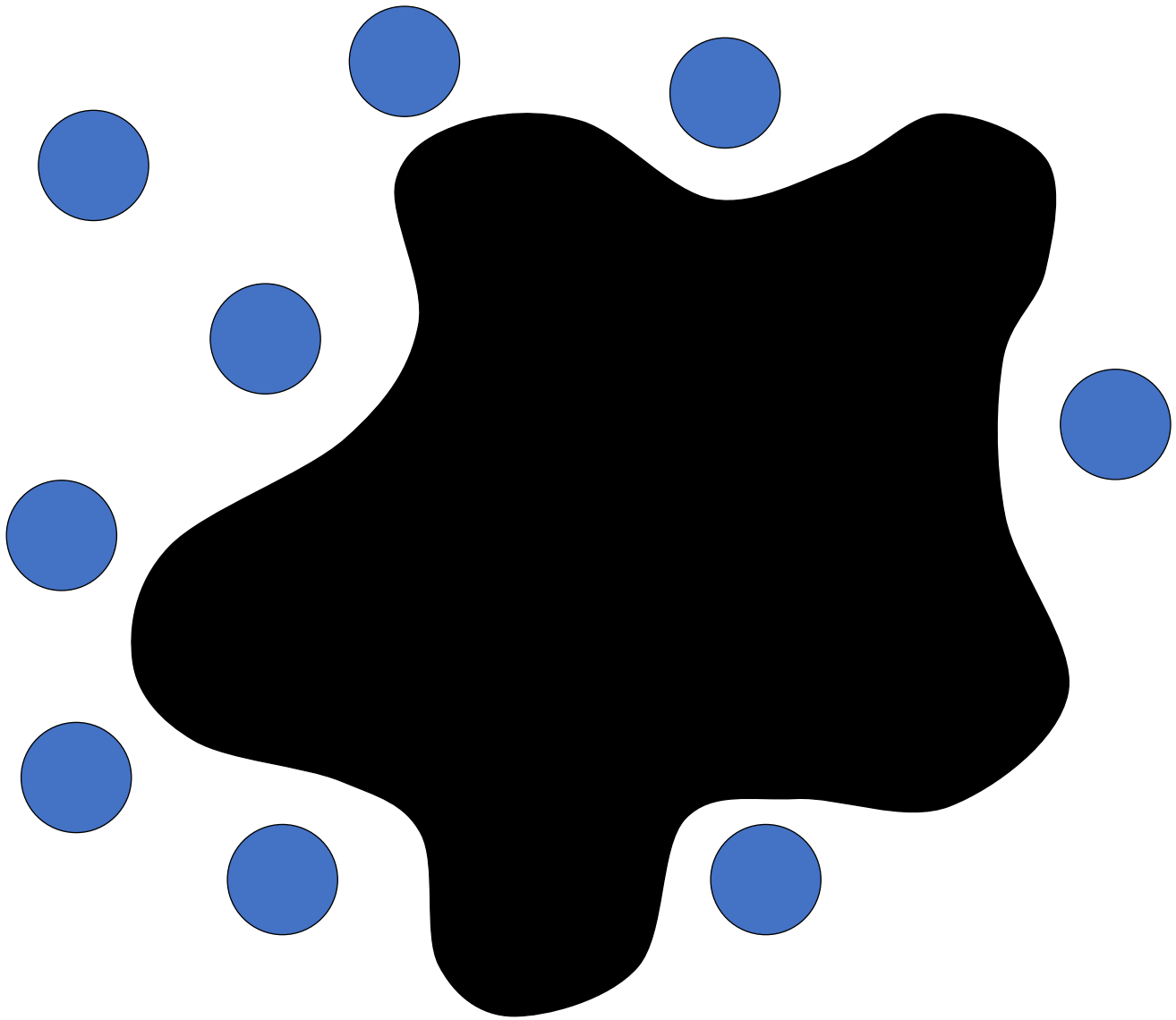

How many blue shapes do you

Splat!

How many shapes are under the splat? How do

How else could you know?

Let's look under the splat to see how many shapes

What can we learn from this picture?

19

Friday

- Count back by
- Esti-Mysteries

Start at 35. Count up by 5's

Jameson Owen Aichelle Gracie Greyson Skylar

Finn Bao Tayah Lily Miranda Mila Axel

Zander Amila Ambrose TeArio Sarah Hank

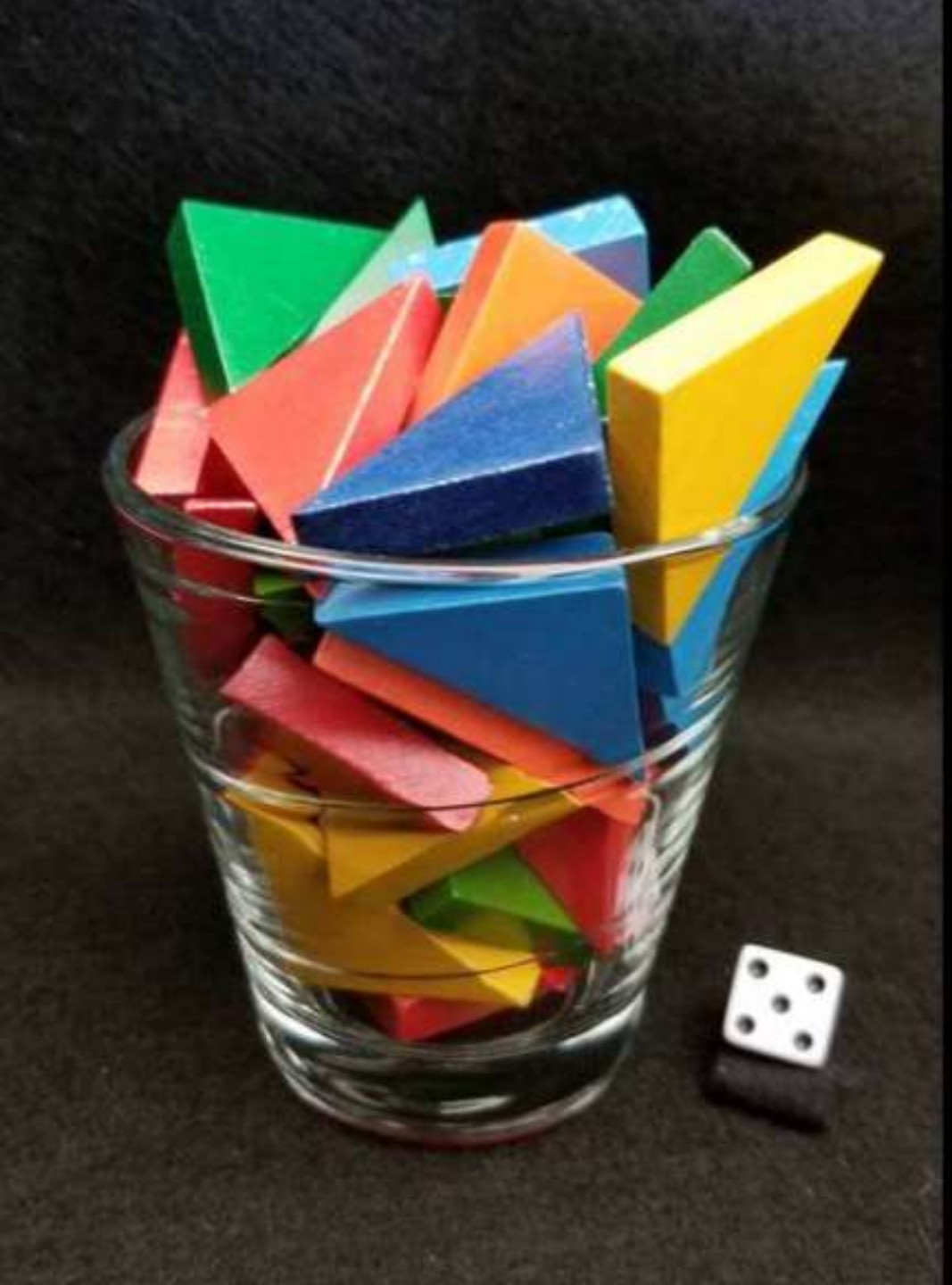

Clue #1

Clue #2

Clue #3

Clue #4

1	2	3	4	5	6	7	8	9	10
11	12	13	14	15	16	17	18	19	20
21	22	23	24	25	26	27	28	29	30
31	32	33	34	35	36	37	38	39	40
41	42	43	44	45	46	47	48	49	50
51	52	53	54	55	56	57	58	59	60
61	62	63	64	65	66	67	68	69	70
71	72	73	74	75	76	77	78	79	80
81	82	83	84	85	86	87	88	89	90
91	92	93	94	95	96	97	98	99	100
101	102	103	104	105	106	107	108	109	110
111	112	113	114	115	116	117	118	119	120

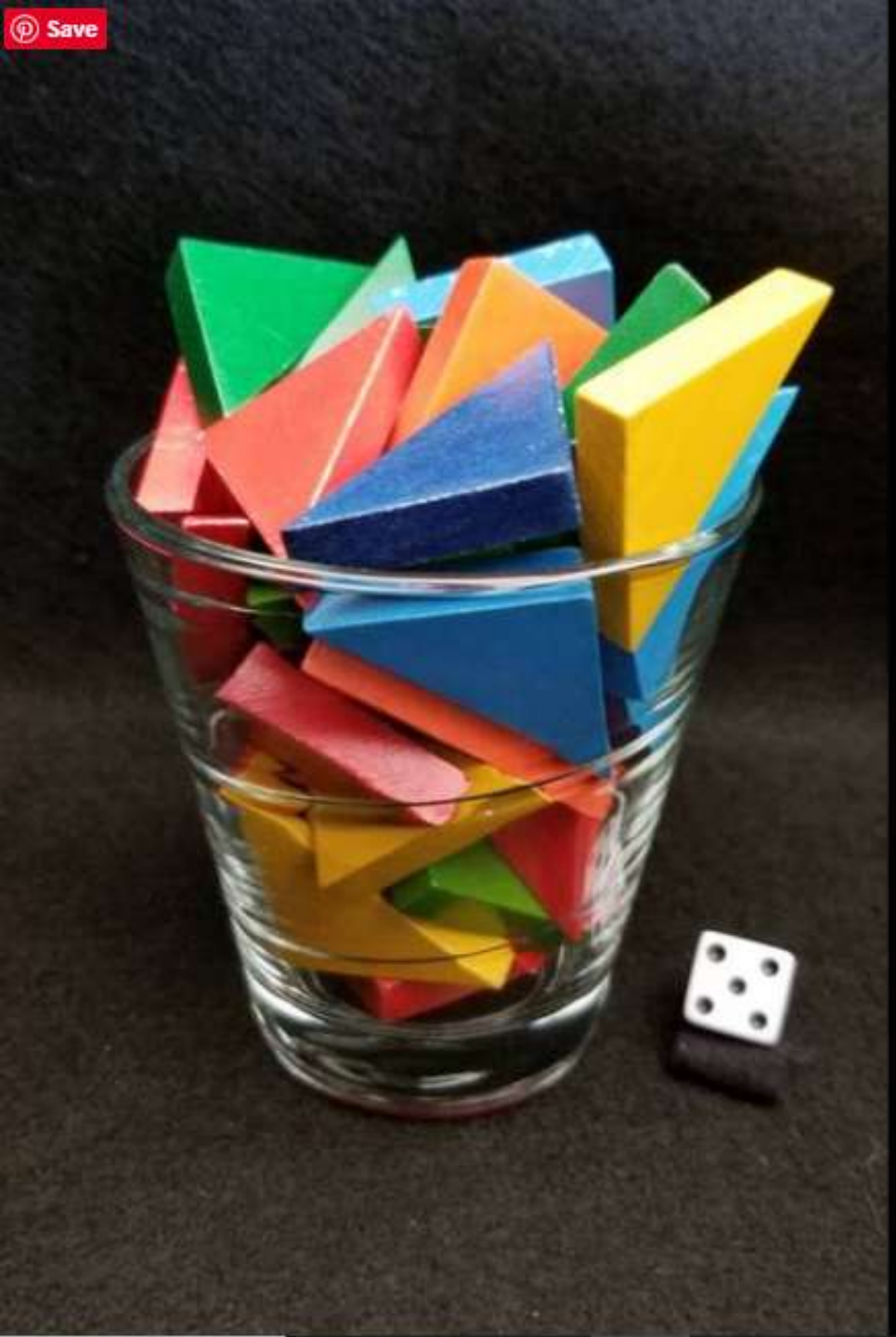

Clue #1

The number is less than 70.

Clue #2

Clue #3

Clue #4

1	2	3	4	5	6	7	8	9	10
11	12	13	14	15	16	17	18	19	20
21	22	23	24	25	26	27	28	29	30
31	32	33	34	35	36	37	38	39	40
41	42	43	44	45	46	47	48	49	50
51	52	53	54	55	56	57	58	59	60
61	62	63	64	65	66	67	68	69	70
71	72	73	74	75	76	77	78	79	80
81	82	83	84	85	86	87	88	89	90
91	92	93	94	95	96	97	98	99	100
101	102	103	104	105	106	107	108	109	110
111	112	113	114	115	116	117	118	119	120

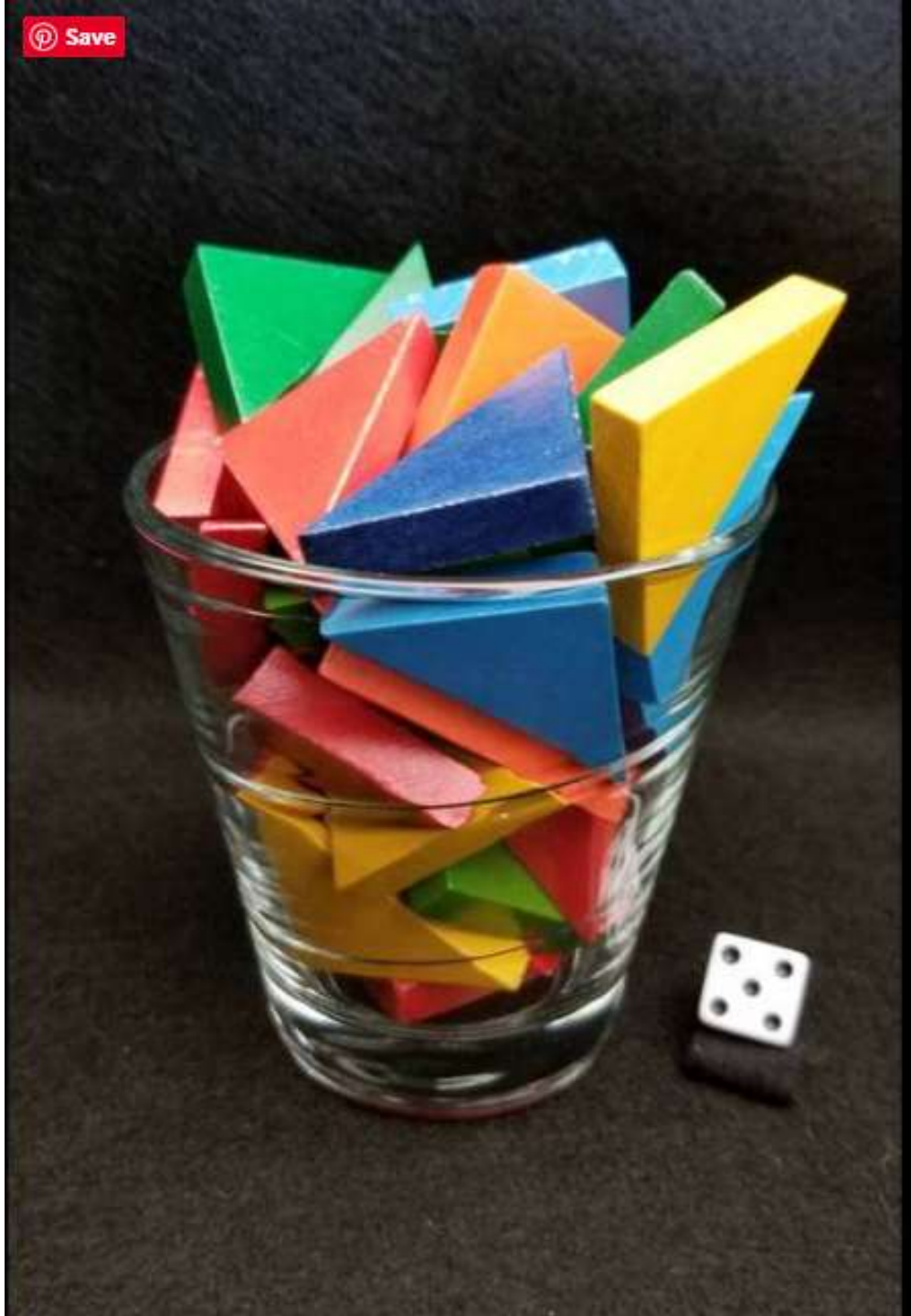

Clue #1

The number is less than 70.

Clue #2

The answer does not include the digits 1, 3, or 5.

Clue #3

Clue #4

1	2	3	4	5	6	7	8	9	10
11	12	13	14	15	16	17	18	19	20
21	22	23	24	25	26	27	28	29	30
31	32	33	34	35	36	37	38	39	40
41	42	43	44	45	46	47	48	49	50
51	52	53	54	55	56	57	58	59	60
61	62	63	64	65	66	67	68	69	70
71	72	73	74	75	76	77	78	79	80
81	82	83	84	85	86	87	88	89	90
91	92	93	94	95	96	97	98	99	100
101	102	103	104	105	106	107	108	109	110
111	112	113	114	115	116	117	118	119	120

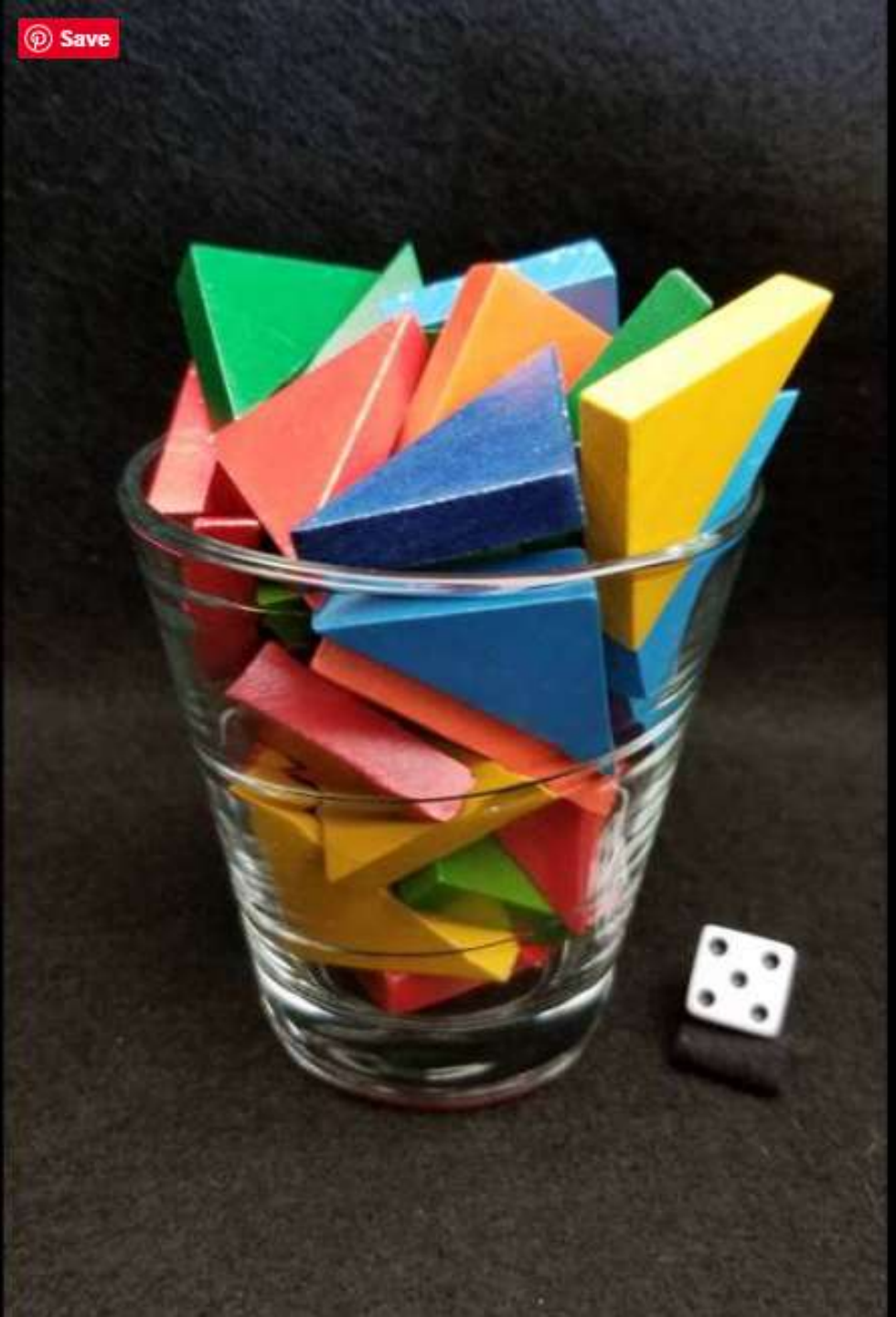

Clue #1

The number is less than 70.

Clue #2

The answer does not include the digits 1, 3, or 5.

Clue #3

The answer is an odd number.

Clue #4

1	2	3	4	5	6	7	8	9	10
11	12	13	14	15	16	17	18	19	20
21	22	23	24	25	26	27	28	29	30
31	32	33	34	35	36	37	38	39	40
41	42	43	44	45	46	47	48	49	50
51	52	53	54	55	56	57	58	59	60
61	62	63	64	65	66	67	68	69	70
71	72	73	74	75	76	77	78	79	80
81	82	83	84	85	86	87	88	89	90
91	92	93	94	95	96	97	98	99	100
101	102	103	104	105	106	107	108	109	110
111	112	113	114	115	116	117	118	119	120

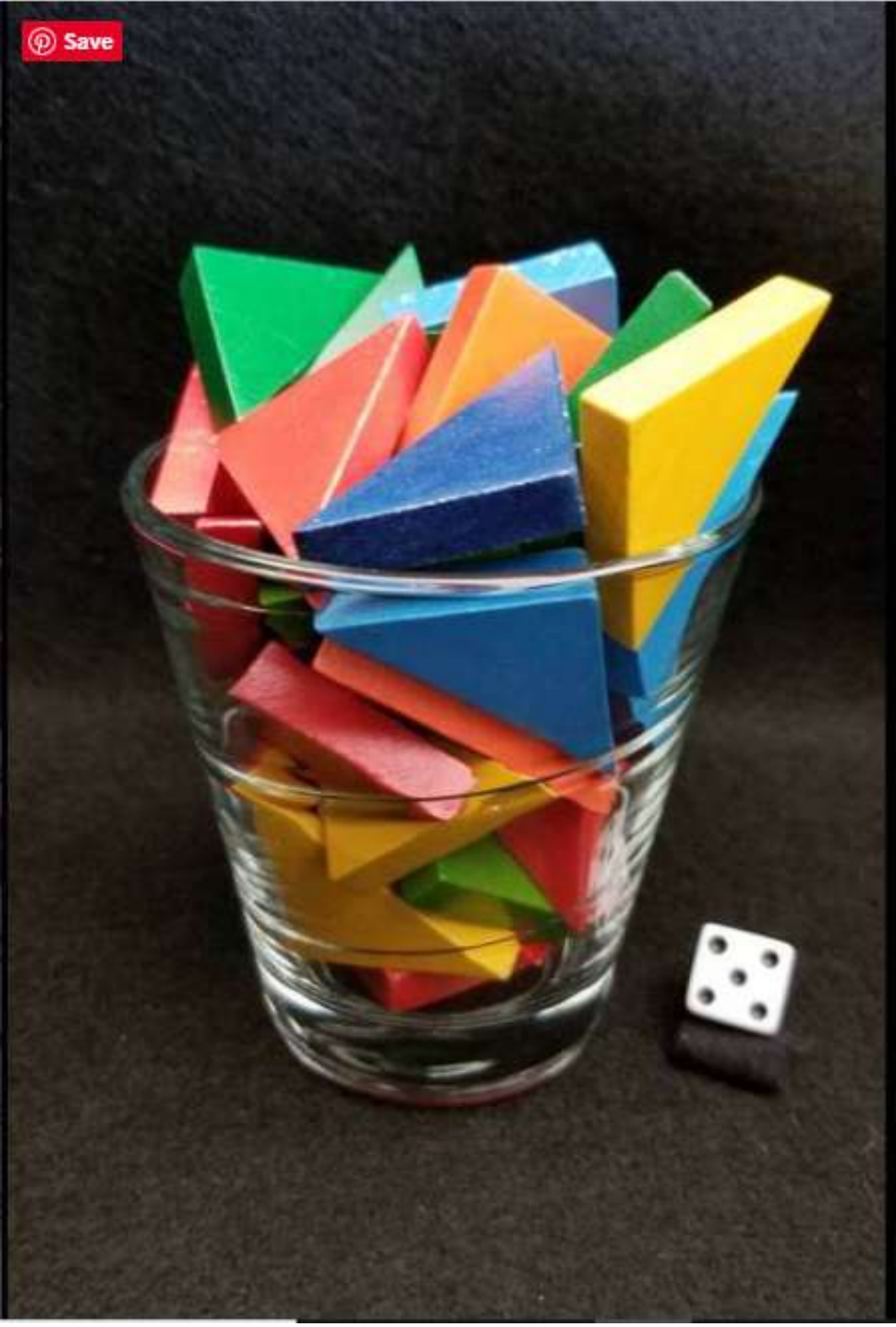

Clue #1

The number is less than 70.

Clue #2

The answer does not include the digits 1, 3, or 5.

Clue #3

The answer is an odd number.

Clue #4

The answer is a prime number.

1	2	3	4	5	6	7	8	9	10
11	12	13	14	15	16	17	18	19	20
21	22	23	24	25	26	27	28	29	30
31	32	33	34	35	36	37	38	39	40
41	42	43	44	45	46	47	48	49	50
51	52	53	54	55	56	57	58	59	60
61	62	63	64	65	66	67	68	69	70
71	72	73	74	75	76	77	78	79	80
81	82	83	84	85	86	87	88	89	90
91	92	93	94	95	96	97	98	99	100
101	102	103	104	105	106	107	108	109	110
111	112	113	114	115	116	117	118	119	120

1	2	3	4	5	6	7	8	9	10
11	12	13	14	15	16	17	18	19	20
21	22	23	24	25	26	27	28	29	30
31	32	33	34	35	36	37	38	39	40
41	42	43	44	45	46	47	48	49	50
51	52	53	54	55	56	57	58	59	60
61	62	63	64	65	66	67	68	69	70
71	72	73	74	75	76	77	78	79	80
81	82	83	84	85	86	87	88	89	90
91	92	93	94	95	96	97	98	99	100
101	102	103	104	105	106	107	108	109	110
111	112	113	114	115	116	117	118	119	120

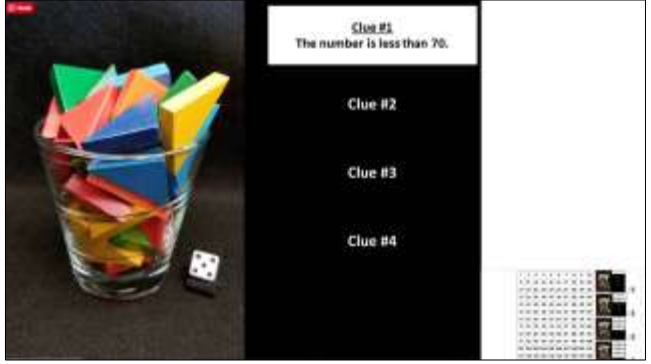

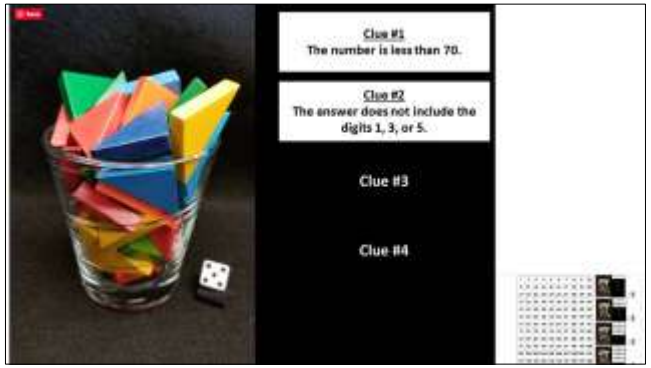

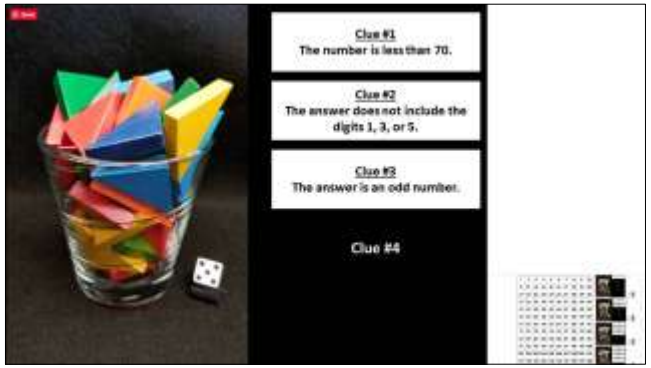

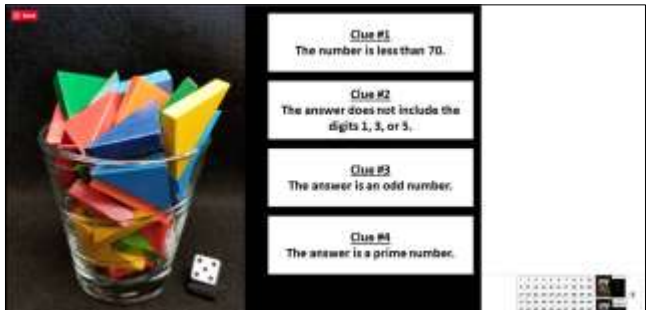