Eureka Math

1st Grade
Module 6
Lesson 24

At the request of elementary teachers, a team of Bethel & Sumner educators met as a committee to create Eureka slideshow presentations. These presentations are not meant as a script, nor are they required to be used. Please customize as needed. Thank you to the many educators who contributed to this project!

Directions for customizing presentations are available on the next slide.

This work by Bethel School District (www.bethelsd.org) is licensed under the Creative Commons Attribution Non-Commercial Share-Alike 4.0 International License. To view a copy of this license, visit http://creativecommons.org/licenses/by/4.0/. Bethel School District Based this work on Eureka Math by Common Core (http://greatminds.net/maps/math/copyright) Eureka Math is licensed under a Creative Commons Attribution Non-Commercial-ShareAlike 4.0 License.

Customize this Slideshow

Reflecting your Teaching Style and Learning Needs of Your Students

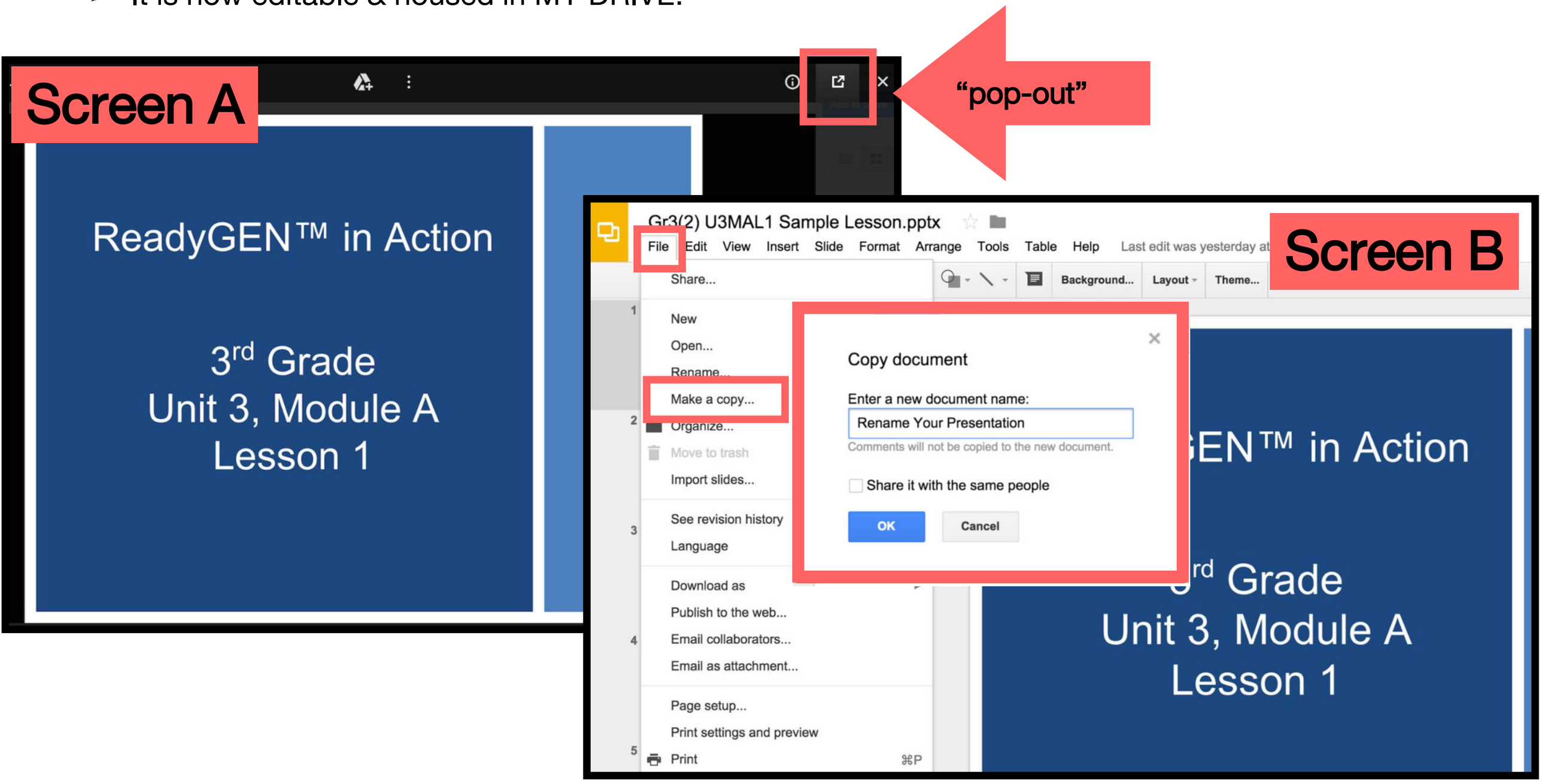

- When the Google Slides presentation is opened, it will look like Screen A.
- Click on the “pop-out” button in the upper right hand corner to change the view.
- The view now looks like Screen B.
- Within Google Slides (not Chrome), choose FILE.
- Choose MAKE A COPY and rename your presentation.
- Google Slides will open your renamed presentation.
- It is now editable & housed in MY DRIVE.

Icons

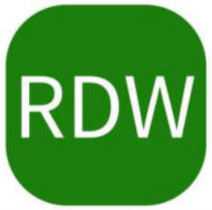

Read, Draw, Write

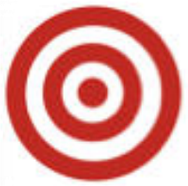

Learning Target

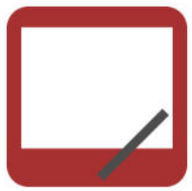

Personal White Board

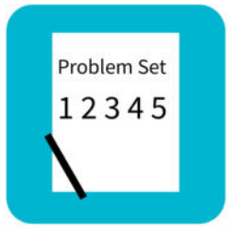

Problem Set

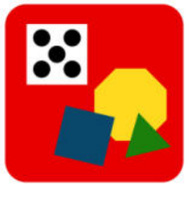

Manipulatives Needed

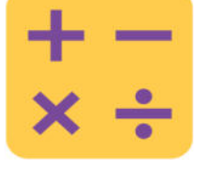

Fluency

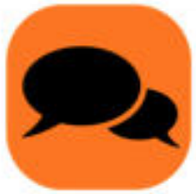

Think Pair Share

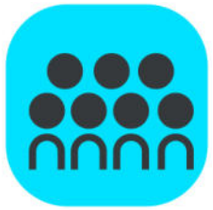

Whole Class

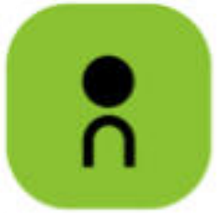

Individual

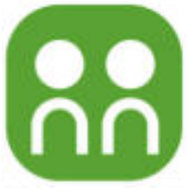

Partner

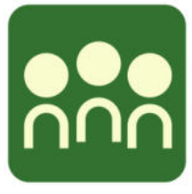

Small Group

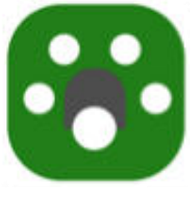

Small Group Time

Lesson 24

Objective: Use dimes and pennies as representations of numbers to 120.

Suggested Lesson Structure

Fluency Practice	(13 minutes)
Application Problem	(5 minutes)
Concept Development	(32 minutes)
Student Debrief	(10 minutes)
Total Time	**(60 minutes)**

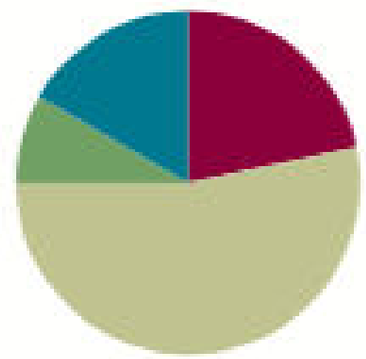

Materials Needed

Teacher

- 12 dimes
- 10 pennies (plastic or real)

Student

- (S) Core Fluency Sprints (Lesson 3)
- 12 dimes
- 10 pennies (plastic or real)
- personal white board

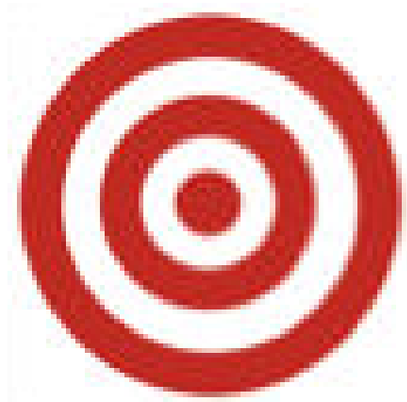

I can count on using pennies from any single coin.

Core Fluency Differentiated Practice Sets

Let’s do a core fluency sprint!

Standards Check: Place Value

Let’s practice our place value!

Application Problem

There are 8 eggs in the carton.

Application Problem

There are 8 eggs in the carton. The carton can hold 12 eggs.

Application Problem

There are 8 eggs in the carton. The carton can hold 12 eggs. How many more eggs will fit in the carton?

Concept Development

80

Use your coins to represent this number. Draw a matching place value chart on your personal white board.

Concept Development

80

If I used only dimes to represent 80, how many dimes would I need?

Concept Development

80

If I used only dimes to represent 80, how many dimes would I need?

Concept Development

80

8 dimes!

Concept Development

80

8 tens!

Concept Development

50

Use your coins to represent this number. Draw a matching place value chart on your personal white board.

Concept Development

50

If I used only dimes to represent 50, how many dimes would I need?

Concept Development

50

If I used only dimes to represent 50, how many dimes would I need?

Concept Development

50

5 dimes!

Concept Development

50

5 tens!

Concept Development

68

Use your coins to represent this number. Draw a matching place value chart on your personal white board.

Concept Development

82

Use your coins to represent this number. Draw a matching place value chart on your personal white board.

Concept Development

90

Use your coins to represent this number. Draw a matching place value chart on your personal board.

Concept Development

90

If I used only dimes to represent 90, how many dimes would I need?

Concept Development

90

9 dimes!

Concept Development

90

How many tens are in 90?

Concept Development

90

9 tens!

Concept Development

92

Use your coins to represent this number. Draw a matching place value chart on your personal white board.

Concept Development

92

How many dimes would I need?

Concept Development

92

9 dimes!

Concept Development

92

How many pennies?

Concept Development

92

2 pennies!

Concept Development

92

How many tens and how many ones is this?

Concept Development

92

9 tens and 2 ones!

Concept Development

100

How many tens are in 100?

Use your dimes to show 100 cents.

Concept Development

100

How many dimes did we use to make 100 cents?

Concept Development

100

10 dimes!

Concept Development

100

10 dimes!

Concept Development

100

How many tens do you have?

Concept Development

100

10 tens!

Concept Development

100

tens	ones
10	

We have 10 tens. Do we need any additional pennies?

Concept Development

100

10 tens 0 ones is...?

tens	ones
10	0

Concept Development

100

100!

tens	ones
10	0

Concept Development

tens	ones

Let’s add 1 more dime.

Concept Development

tens	ones

How many dimes do you have now?

Concept Development

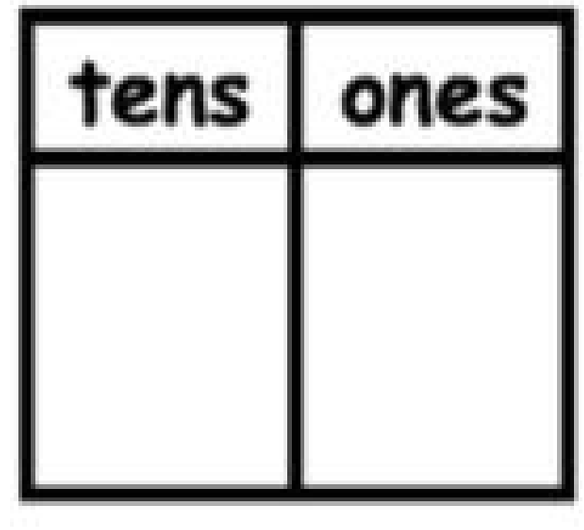

11 dimes!

Concept Development

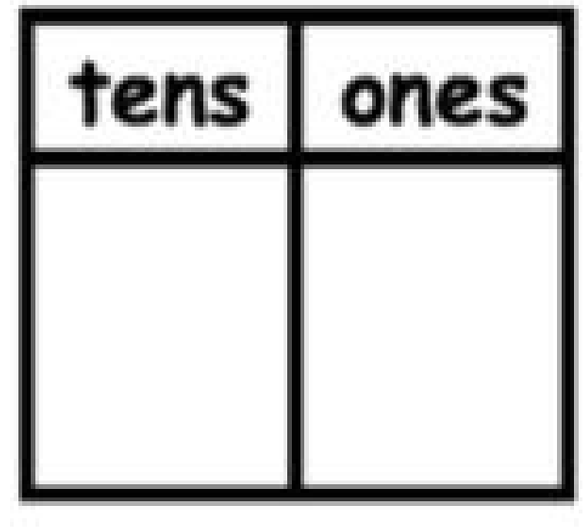

Draw a place value chart on your personal white board to show 11 tens 0 ones.

Concept Development

tens	ones
11	0

100 + 10

We added ten cents to one hundred cents. How many cents do we have now?

Concept Development

tens	ones
11	0

100 + 10

110 cents.

Concept Development

tens	ones
11	0

100 + 10

How many tens are in 110 cents?

Concept Development

tens	ones
11	0

100 + 10

How many tens are in 110 cents?

Concept Development

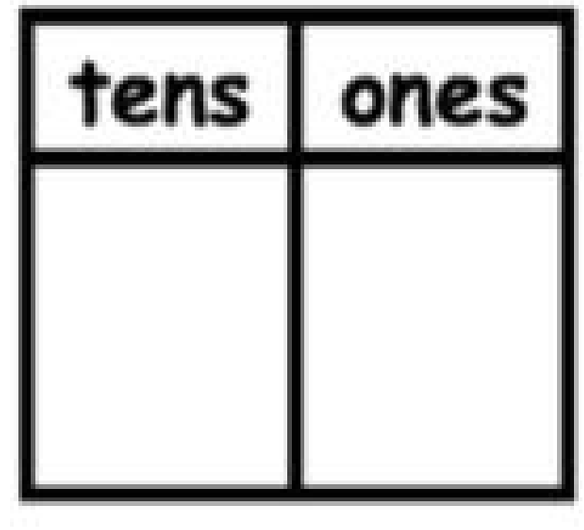

tens	ones
11	0

100 + 10

11 tens!

Concept Development

Let’s add 1 more dime!

Concept Development

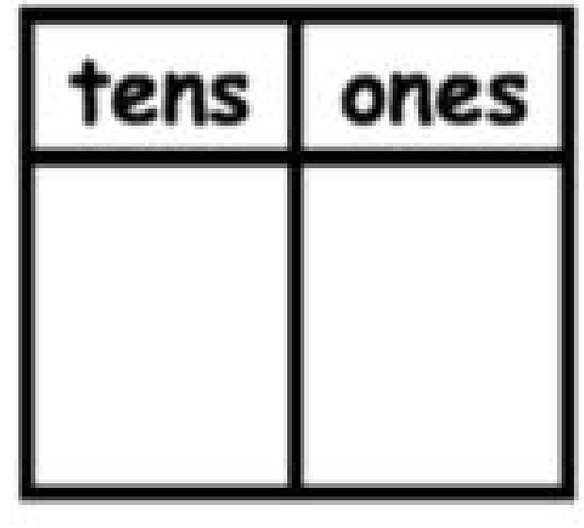

How many dimes do you have now?

Concept Development

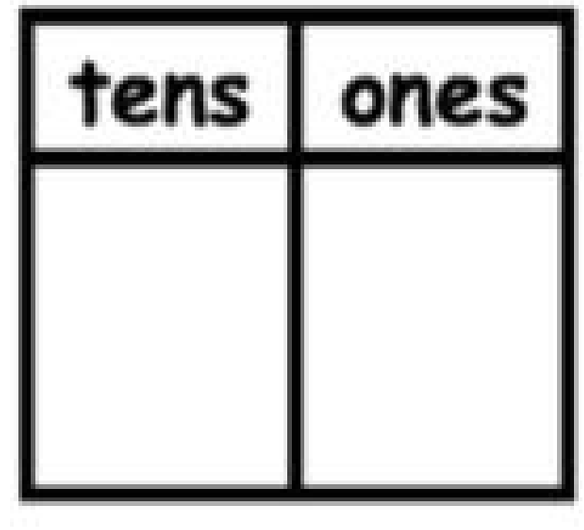

12 dimes!

Concept Development

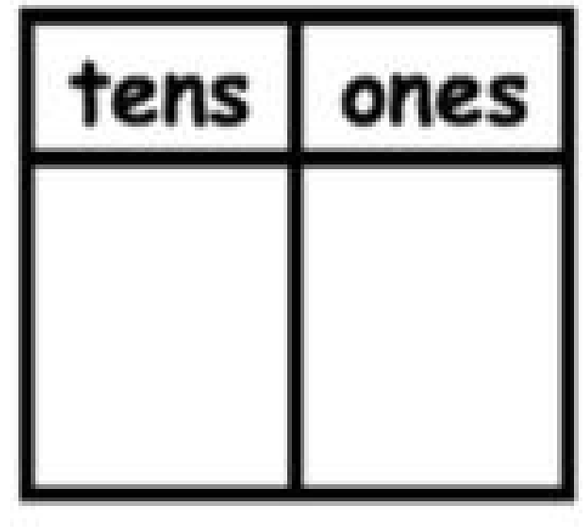

Draw a place value chart on your personal white board to show 12 tens 0 ones.

Concept Development

tens	ones
12	0

100 + 20

We had 100 cents. Then, we added 2 more dimes for 20 more cents. How many cents do we have now?

Concept Development

tens	ones
12	0

100 + 20

120 cents!

Concept Development

tens	ones
12	0

100 + 20

Look at your dimes. How many tens are in 120 cents?

Concept Development

tens	ones
12	0

100 + 20

12 tens!

Concept Development

tens	ones

Let’s now determine the value of more coins and put it in our place value chart!

Concept Development

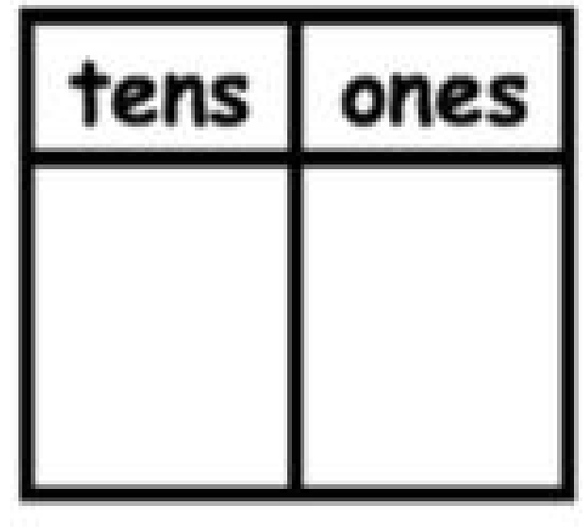

What is the value of these coins?

Concept Development

tens	ones
4	8

48 cents!

Concept Development

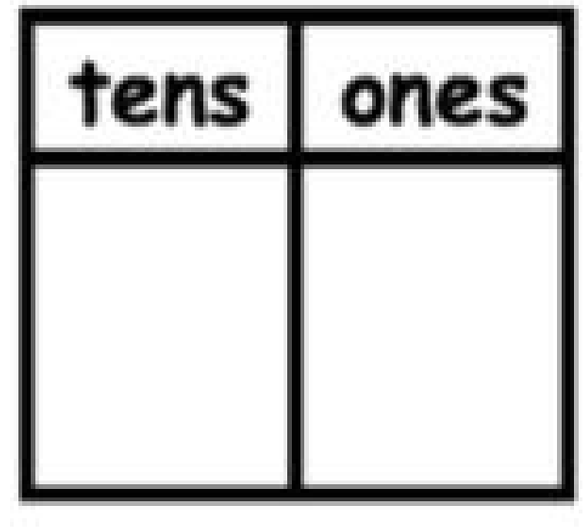

What is the value of these coins?

Concept Development

tens	ones
5	0

50 cents!

Concept Development

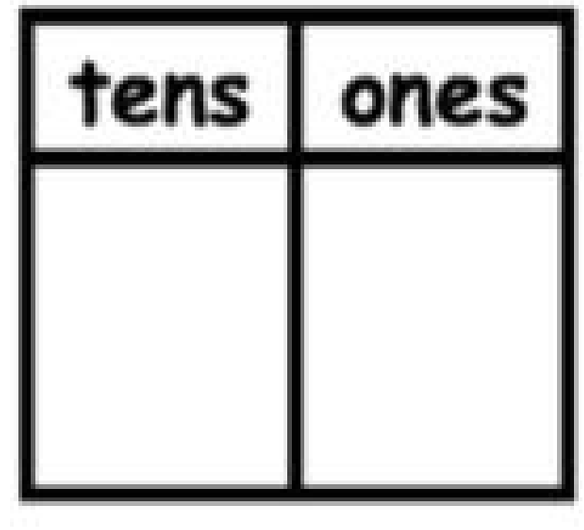

What is the value of these coins?

Concept Development

tens	ones
6	2

62 cents!

Concept Development

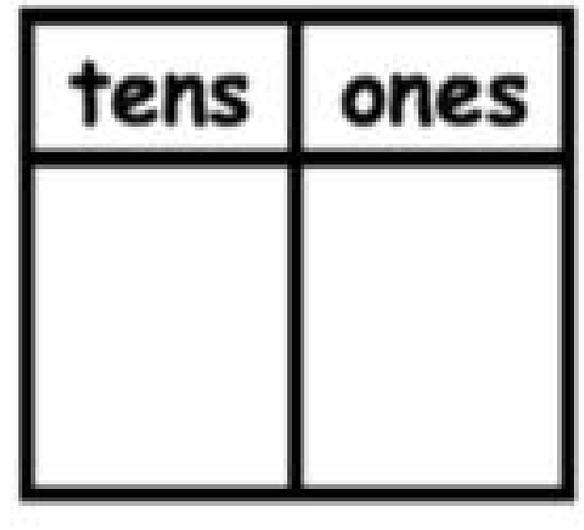

What is the value of these coins?

Concept Development

tens	ones
6	5

65 cents!

Concept Development

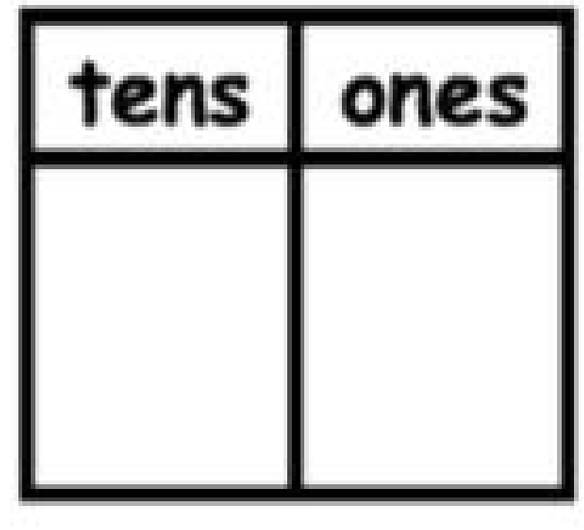

What is the value of these coins?

Concept Development

tens	ones
7	5

75 cents!

Concept Development

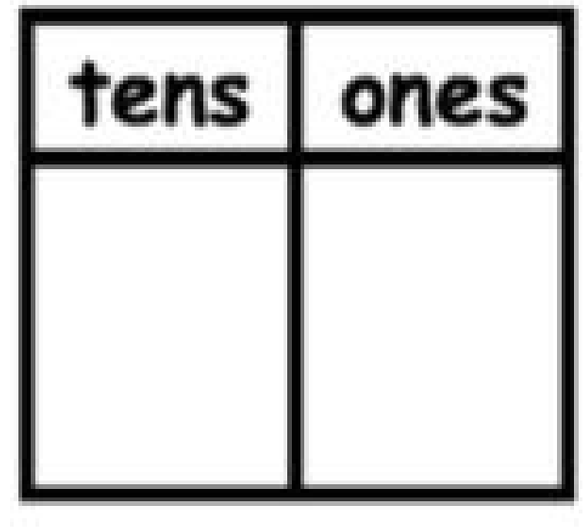

What is the value of these coins?

Concept Development

100 cents!

tens	ones
10	0

Concept Development

52

Partner A, use your coins to represent this number using as many dimes as you can.

Concept Development

52

Partner A, use your coins to represent this number using as many dimes as you can.

20

Partner B, use your coins to represent this number using as many dimes as you can.

Concept Development

52 + 20

Add your coins together. How much do you have?

Concept Development

52 + 20

72 cents!

Concept Development

52 + 20

On your personal board, solve 52 + 20

Concept Development

52 + 20

How did you solve this problem?

Concept Development

52 + 20

How did you solve this problem?

Concept Development

52 + 20

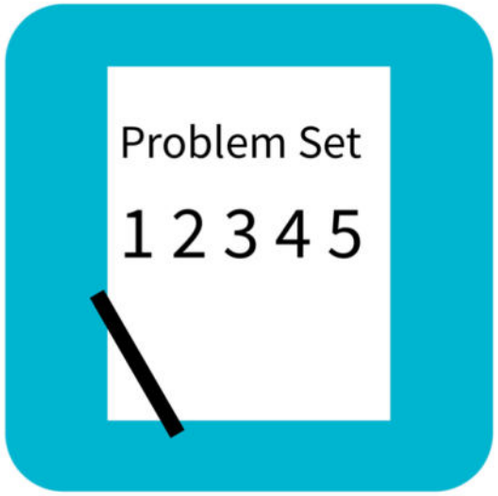

I lined up my numbers and added the ones with ones and the tens with tens. There were only 2 ones. 5 tens + 2 tens is 7 tens. The total is 72. I did the same thing. It’s just like adding the dimes with the dimes. There were 2 pennies. Then, 5 dimes plus 2 dimes was 7 dimes. That makes 72 cents!I added 2 tens. 52, 62, 72. That’s like counting on the dimes.

Problem Set

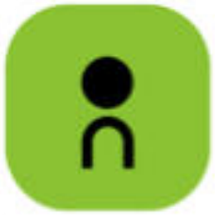

Name _____ Date _____

1. Add pennies to show the written amount.

a.	8 cents	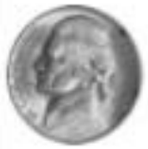
b.	30 cents	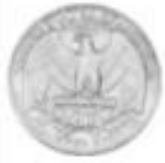
c.	10 cents	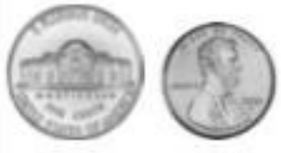
d.	18 cents	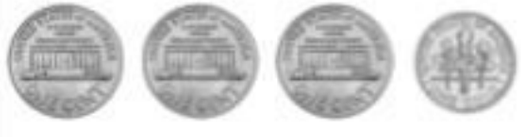

2. Write the value of each group of coins.

a. 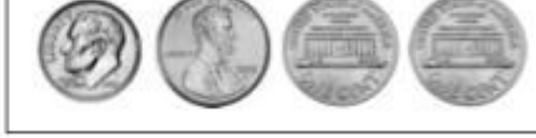 _____ cents

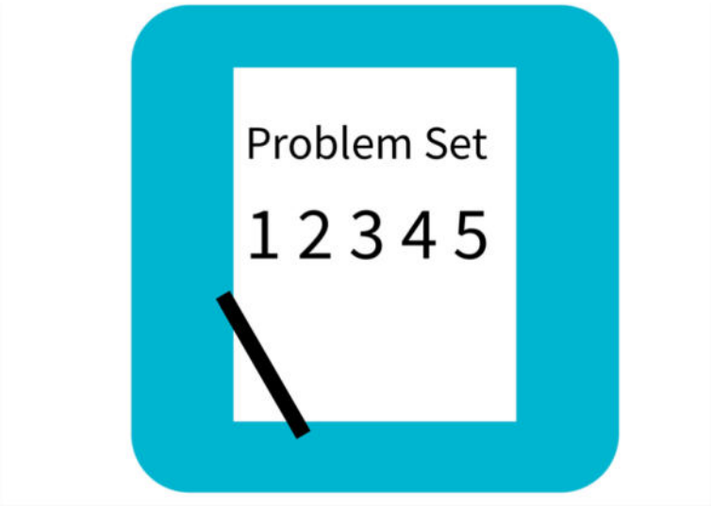

Problem Set

b.

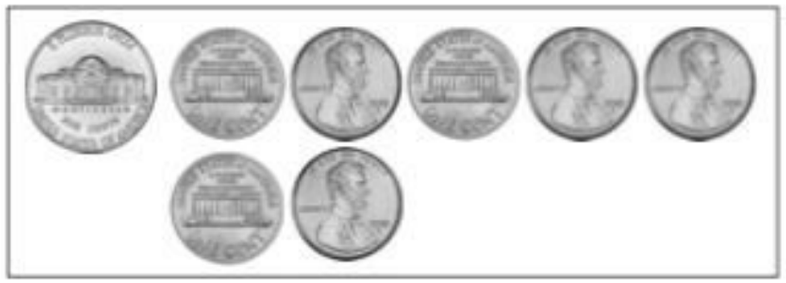

_____ cents

c.

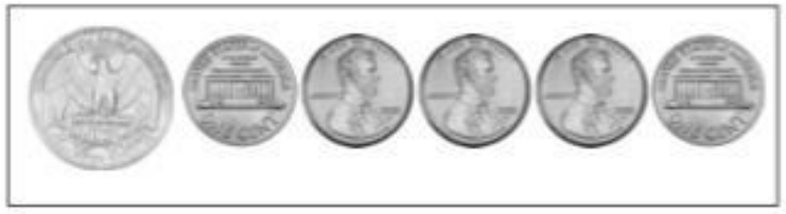

_____ cents

d.

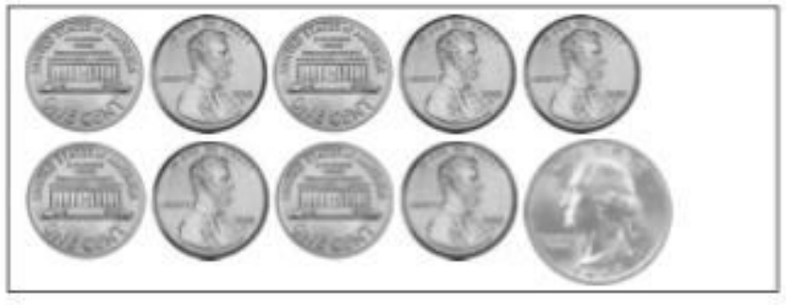

_____ cents

e.

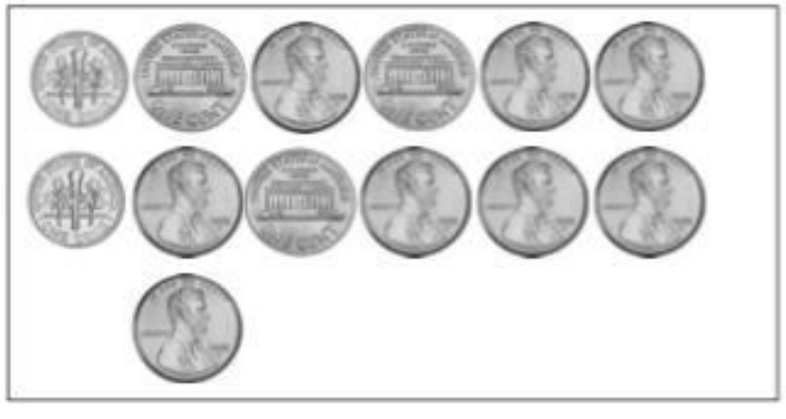

_____ cents

Debrief

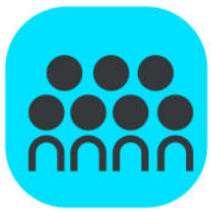

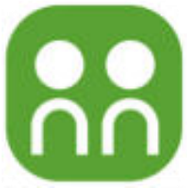

Look at Problem 2(a). How did you determine which set of 8 would make 80 cents? What is the value of the other set? How would a place value chart for 8 pennies look compared to the place value chart for 8 dimes?

Debrief

Look at Problem 2(b). What is the value of the set that does not equal 100 cents? How would you show this value in a place value chart?

Debrief

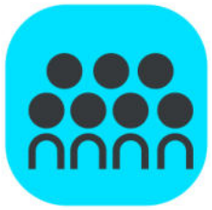

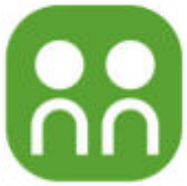

Look at Problem 3. What is another way to show 58 cents?

Exit Ticket

Name _____ Date _____

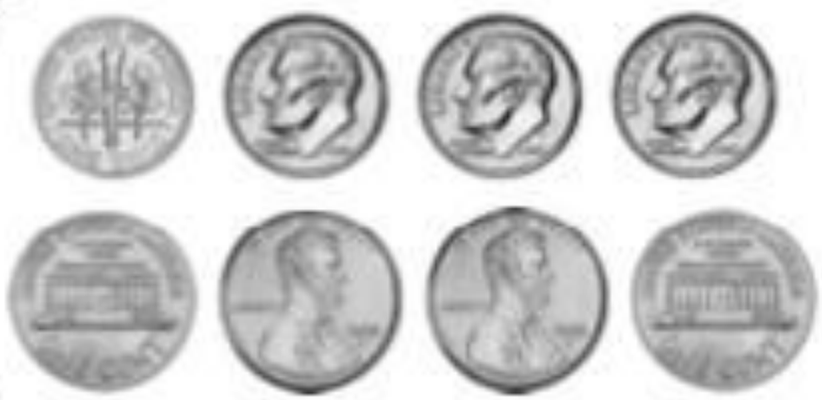

Find the value of the set of coins. Complete the place value chart to match.
Write an addition sentence to add the value of the dimes and the value of the pennies.

tens	ones

_____