Lesson 4: Sort Quadrilaterals

Cool Down: Choose Two

1.

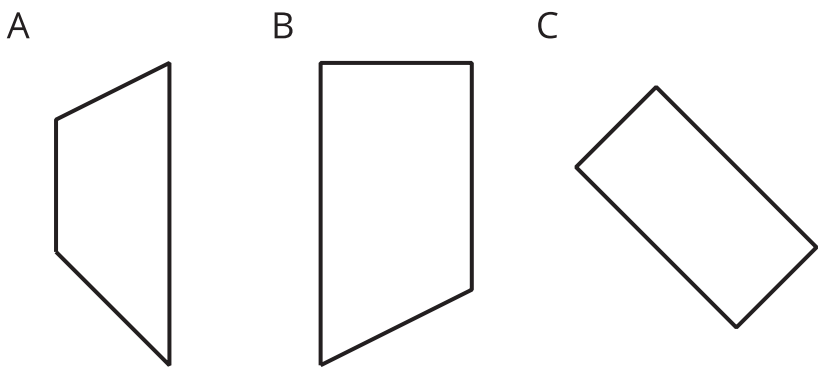

Choose two of the quadrilaterals. What are they called?

2. Name an attribute the two quadrilaterals share.

What is one way the two shapes are different?

CC BY 2021 Illustrative Mathematics®