Finding Volume: Section A Checkpoint

1. Which figure has greater volume? Explain your reasoning.

A

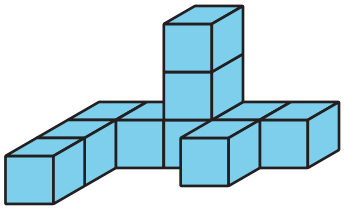

B

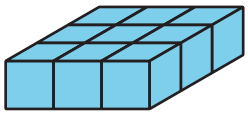

2. Find the volume of each prism. Explain or show your reasoning.

a.

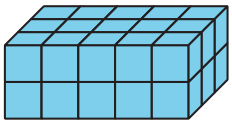

CC BY 2021 Illustrative Mathematics®

b.

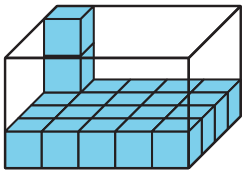

3.

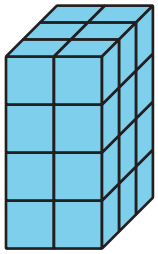

Explain or show how the expression 4×6 represents the volume of the rectangular prism in cubes.

CC BY 2021 Illustrative Mathematics®