Assessment : Section A Checkpoint

Problem 1

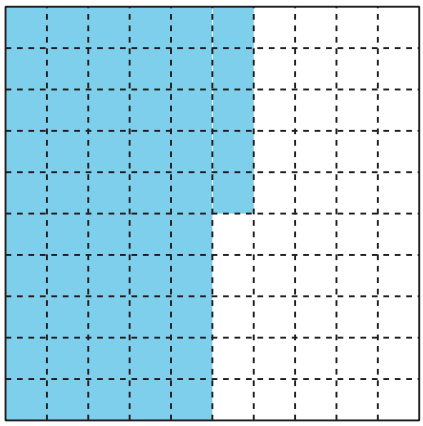

Goals Assessed

- Write tenths and hundredths in decimal notation.

Statement

The large square represents 1.

What number is represented by the shaded parts?

Write your answer both as a fraction and as a decimal.

Solution

$\frac{55}{100}$ or 0.55

Problem 2

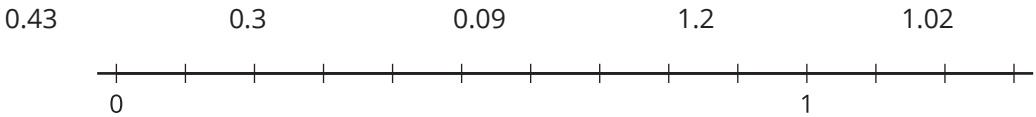

Goals Assessed

- Represent, compare, and order decimals to the hundredths by reasoning about their size.

Statement

Estimate the location of the following numbers on the number line:

Solution

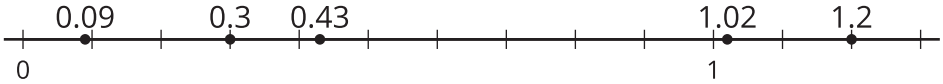

Problem 3

Goals Assessed

- Represent, compare, and order decimals to the hundredths by reasoning about their size.

Statement

Order the following numbers from least to greatest:

6.52 6.4 6.39 6.53 6.6

Solution

6.39, 6.4, 6.52, 6.53, 6.6