Lesson 7: Answer Questions about Scaled Bar Graphs

- Let's solve problems based on data represented in bar graphs.

Warm-up: How Many Do You See: Groups of Dots

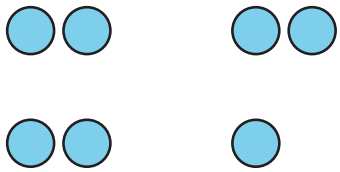

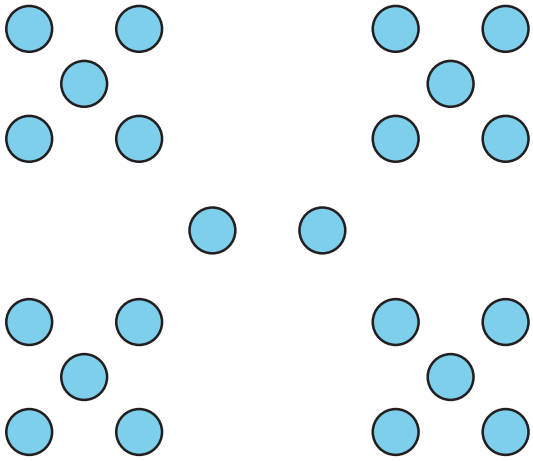

How many do you see? How do you see them?

CC BY 2021 Illustrative Mathematics®

7.1: Questions about Favorite Time of the Year

Use your Favorite Time of the Year graph to answer the questions. Show your thinking using expressions or equations.

1. How many students are represented in the graph?

2. How many students chose spring or fall as their favorite season?

3. How many more students chose summer than winter?

4. How many fewer students chose spring than fall?

CC BY 2021 Illustrative Mathematics®

7.2: Questions About Bugs in the Garden

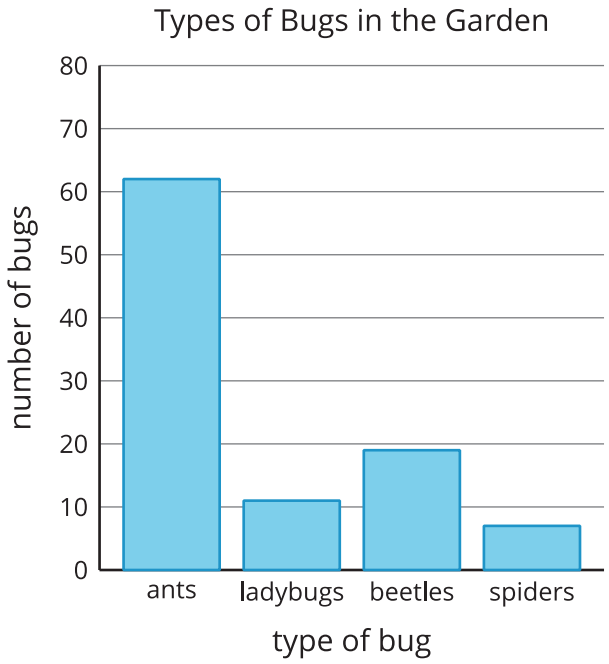

Data was collected to see how many of each type of bug were in a garden. The data is shown in this bar graph:

Use the bar graph to answer the questions. Show your thinking using expressions or equations.

1. How many bugs were in the garden?

2. How many more ants were in the garden than spiders?

3. How many fewer ladybugs were there than ants?

CC BY 2021 Illustrative Mathematics®

4. Work with your partner to write 2 questions that could be asked about the bugs in the garden.

_____

_____

_____

_____

5.

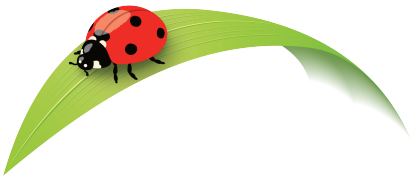

Trade with another group and answer each others' questions.

CC BY 2021 Illustrative Mathematics®