Lesson 4: Solid Shapes

Cool Down: What Shape is This?

1. Circle **all** the images that are composed of 6 shapes of equal size.

A

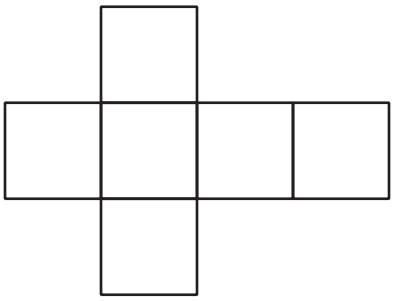

B

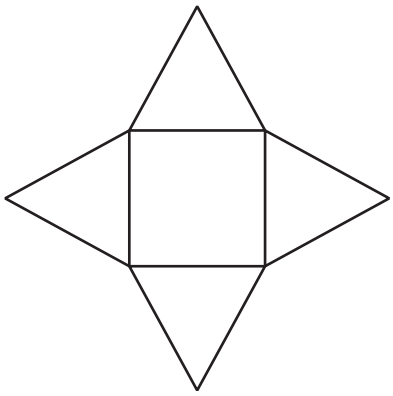

C

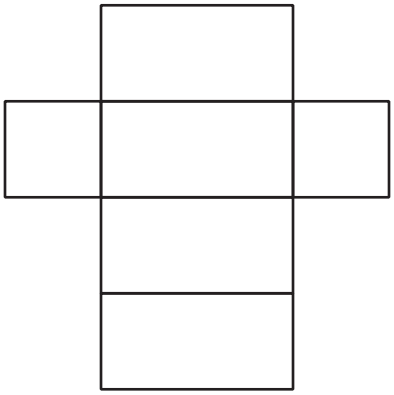

D

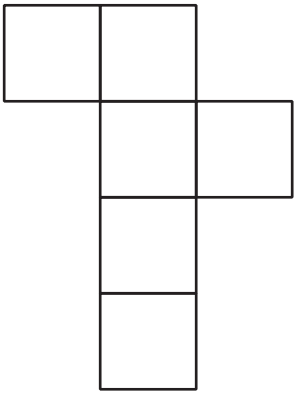

2. What is the name for a solid shape with 6 square faces?

_____

CC BY 2021 Illustrative Mathematics®