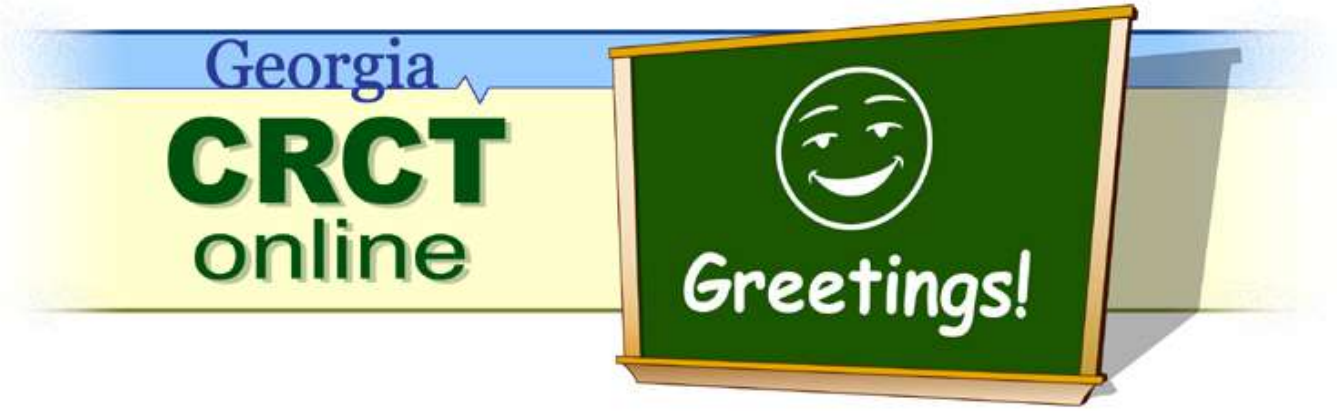

Social Studies Practice test

Third Grade Social Studies
Test

Suzy Skelton

Name: _____ Date: _____

Instructions:

Bubble in the correct answer. Read all choices before marking your answer.

Copyright ©2000-2002 Measured Progress, All Rights Reserved

Name: _____ **Test:** Social Studies Practice tes

Date: _____ **Teacher:** Suzy Skelton

---

1. One year there was very little rain in a large farming area. When people went to the grocery store, they would MOST LIKELY see

   A. higher prices and fewer products.
   B. few frozen foods in the freezer section.
   C. very low prices on all food.
   D. most shelves full of many kinds of fruit and vegetables.

---

2. All of the following are paid for by taxes EXCEPT

   A. beauty shops.
   B. the police force.
   C. the fire department.
   D. parks and recreation.

---

3. Eric lives in a community where people like to boat, fish, and swim for fun. Which landform would LEAST LIKELY be found in his community?

   A. bay
   B. lake
   C. plain
   D. river

Name: _____ Test: Social Studies Practice tes

Date: _____ Teacher: Suzy Skelton

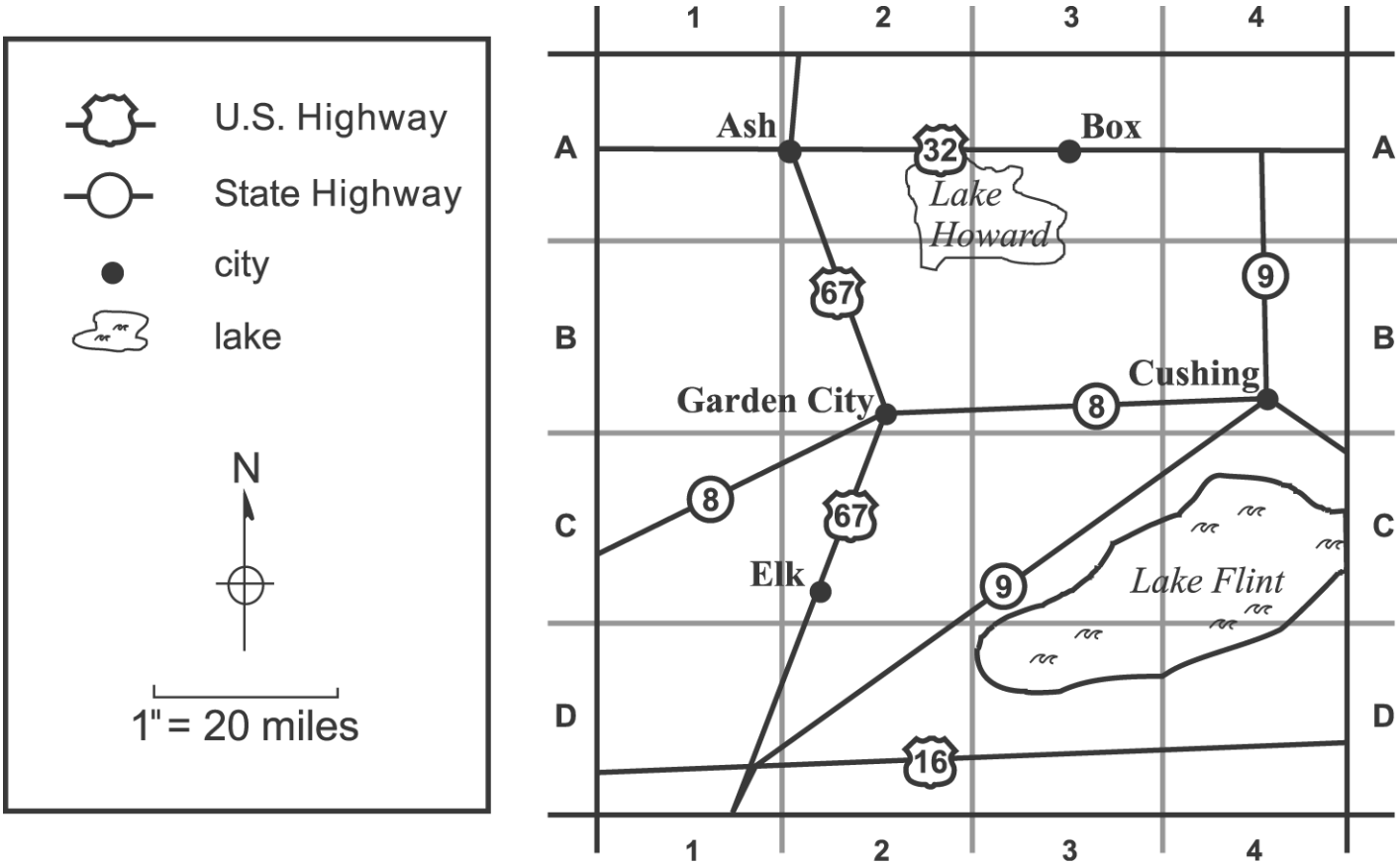

Use the map below to answer questions 4 through 6.

4. Which city is located in square B-4?

   A. Elk
   B. Box
   C. Garden City
   D. Cushing

5. Which grid square does NOT contain part of a lake?

   A. C-3
   B. C-4
   C. A-2
   D. A-4

6. About how far is Cushing from Garden City?

   A. 10 miles
   B. 20 miles
   C. 40 miles
   D. 80 miles

7. Which of the following was an important resource to the Creeks and Cherokees of Georgia?

   A. sand to make glass
   B. ice to make shelters
   C. cotton to make clothing
   D. wood to make canoes

8. Why did the Creek people settle near water sources?

   A. because it was important in their religion
   B. because they were famous for their ability to swim
   C. because they needed to have water to farm and fish
   D. because they were called “Creek,” which is a small river

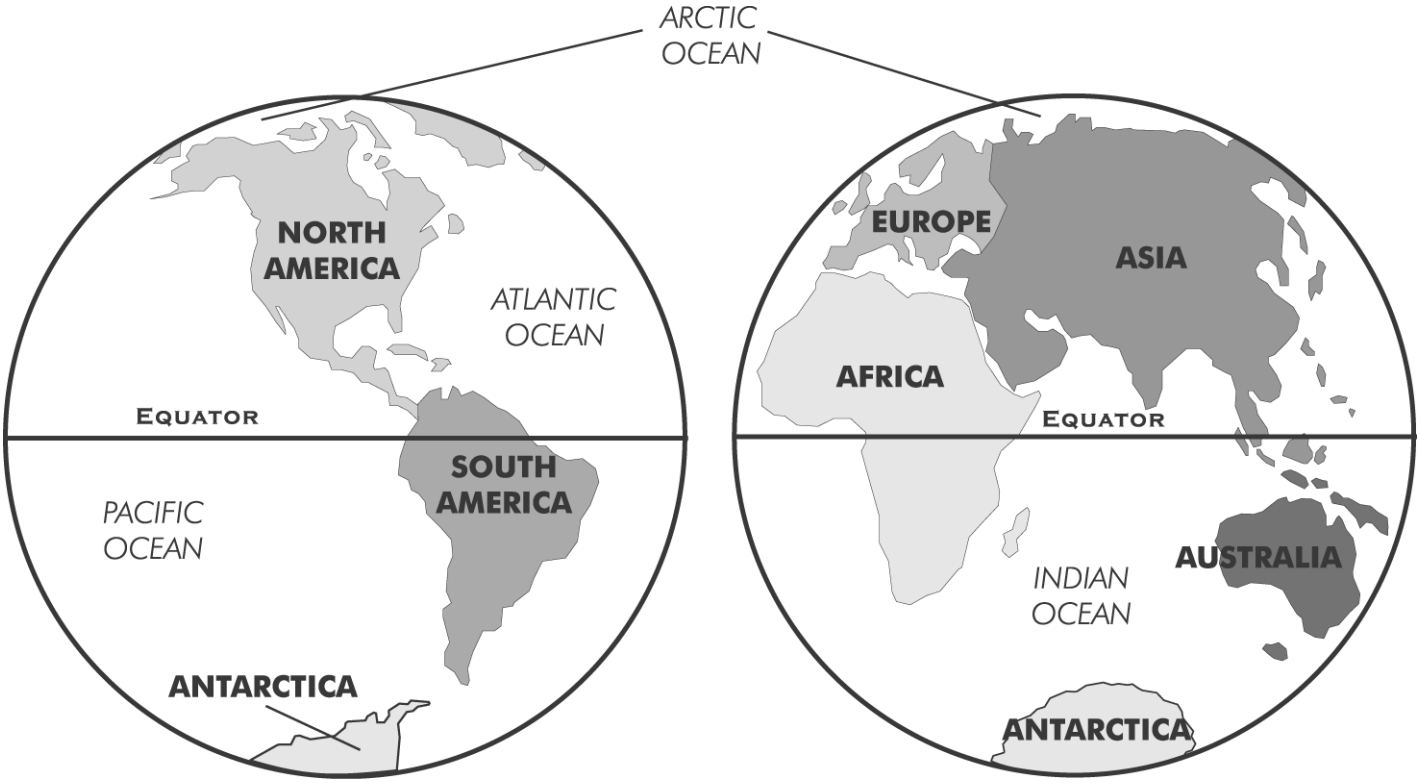

Use the maps below to answer questions 9 through 11.

9. Which continent is located the farthest south?

   A. Africa
   B. Antarctica
   C. Europe
   D. North America

10. Which ocean is NOT close to the equator?

    A. Atlantic Ocean
    B. Pacific Ocean
    C. Arctic Ocean
    D. Indian Ocean

11. Which two continents are located completely north of the equator?

    A. Africa and Asia
    B. North America and South America
    C. Europe and Africa
    D. Europe and North America

12. Which kind of map is drawn to show the location of forests and mines?

    A. road map
    B. political map
    C. physical map
    D. natural resource map

13. Denver, Colorado, is located in the Rocky Mountains. Which natural resource do the mountains provide for the people in Denver?

    A. corn
    B. forests
    C. cotton crops
    D. saltwater fish

Name: _____ Test: Social Studies Practice tes

Date: _____ Teacher: Suzy Skelton

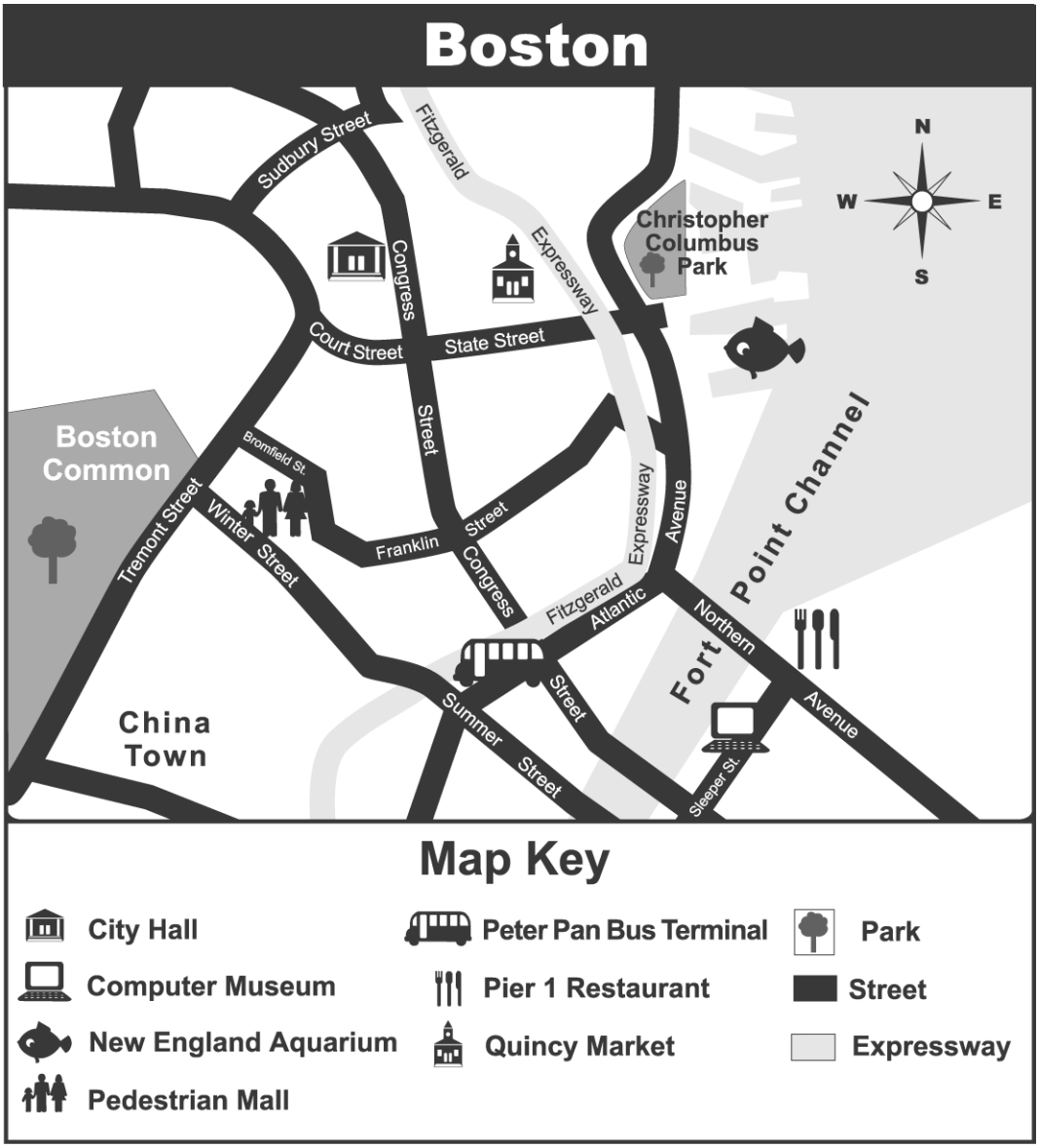

Use the map below to answer questions 14 through 16.

14. Which part of the map is China Town located in?

    A. west
    B. southwest
    C. east
    D. southeast

15. If you were looking for a restaurant, which street should you go to?

    A. Fitzgerald Expressway
    B. Tremont Street
    C. Atlantic Avenue
    D. Northern Avenue

16. Which of the following is MOST LIKELY to be a natural feature?

    A. City Hall
    B. Columbus Park
    C. Computer Museum
    D. Quincy Market

17. One of the 13 original colonies banned slavery when it was first started. Which of the following colonies was it?

    A. New Hampshire
    B. Massachusetts
    C. Georgia
    D. Virginia

18. Which of the following is NOT an example of good citizenship in the classroom?

    A. talking when the teacher is giving directions
    B. treating classmates with respect
    C. helping others when they need help
    D. always doing your best

19. What is one thing a good citizen might do for the community?

    A. run a stop sign
    B. throw trash on the ground
    C. keep the streets free of litter
    D. paint on the stop signs

20. In a courtroom, whose job is it to be certain that a trail is run fairly?

    A. a judge
    B. a lawyer
    C. a jury
    D. a defendant

21. What happens when many people want to buy a product but there is not enough of it?

    A. The price goes up.
    B. More people buy the product.
    C. The price goes down.
    D. Fewer people want the product.