Geography of Latin America

SS6G1ab

The student will locate selected features of Latin America and the Caribbean.

a.

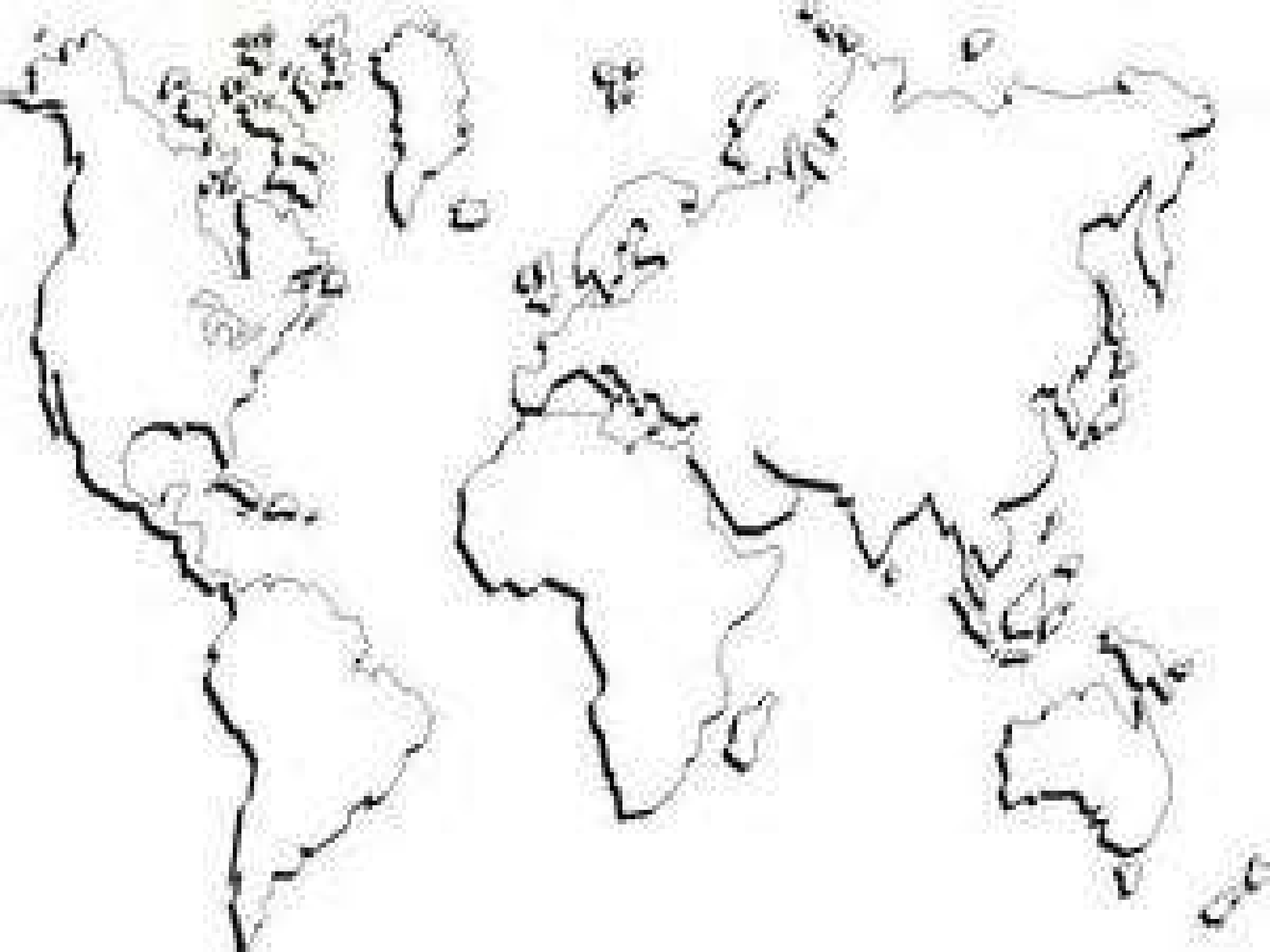

Locate on a world and regional political-physical map:

Amazon River, **Caribbean Sea, Gulf of Mexico, Pacific Ocean, Panama Canal, Andes Mountains, Sierra Madre Mountains,** and **Atacama Desert.**

b. Locate on a world and regional political-physical map the countries of **Bolivia, Brazil, Colombia, Cuba, Haiti, Mexico, Panama,** and **Venezuela.**

Latin

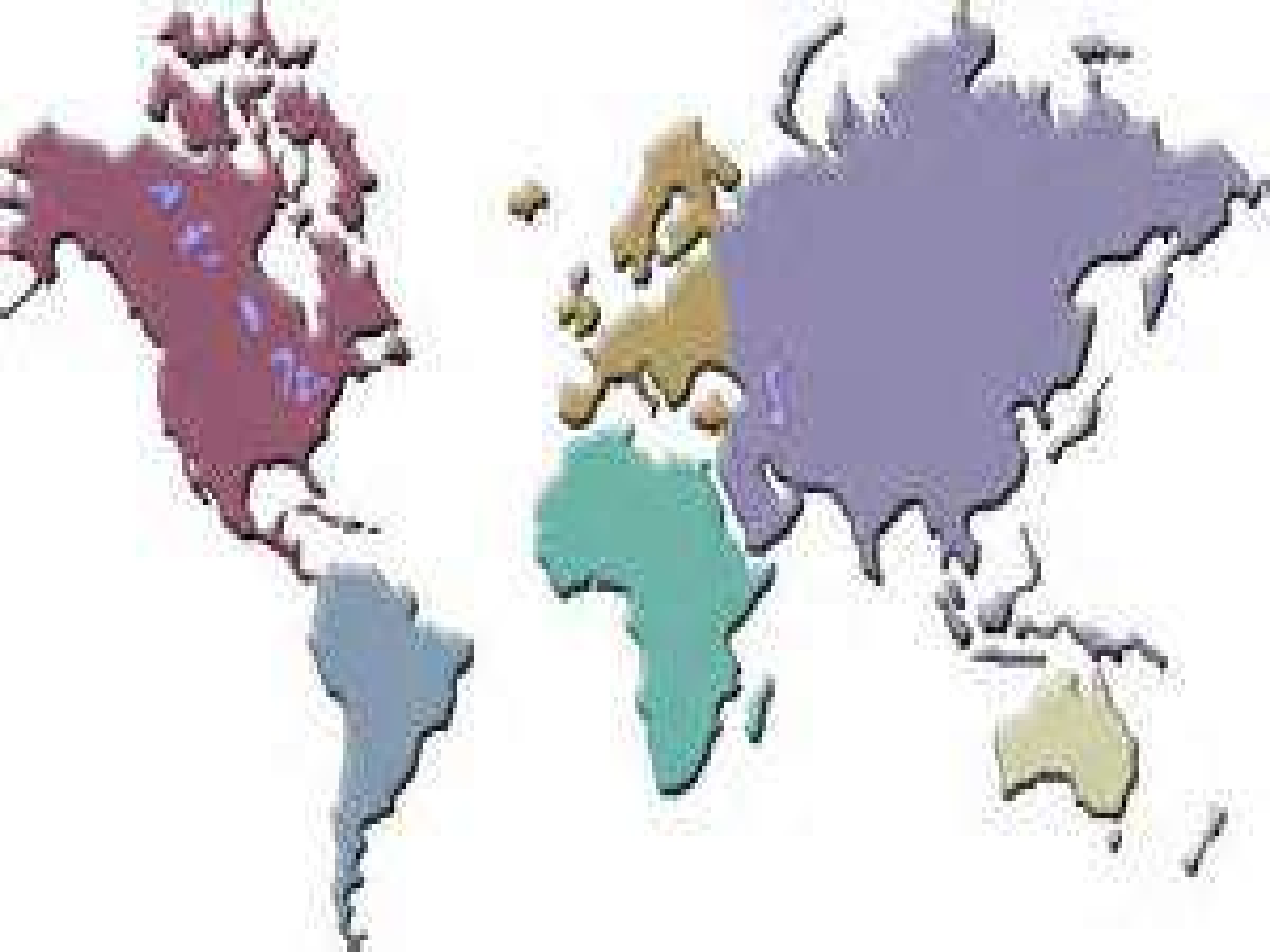

Languages of Law
& medicine

European =
- Spain, portugal,
& Italy

Colorful / artistic

Romance & love

fast-paced Societies

educated (↑literacy)

Solid Christian Religion
- Catholic

Celebrations

Organized govt. & Econ.

America

Wheat

Fruits & Veggies

Military

Colonies

Africans, Indians,
& Europeans

Cash Crops ($)

Agriculture

Work the land

Nature

Ceremonies

Columbian Exchange!

Kahoot Review Games

- Continents & Oceans
  - solomon.s.rose
- Physical Geography of Latin America
  - jarrodjones
- Latin America- Geography
  - deborahthomas
- Physiography of Latin America
  - vgamwell
- Latin American Geography *(*Good for review for both unit tests!)*
  - holly.sprayberry

Opening 1/18:

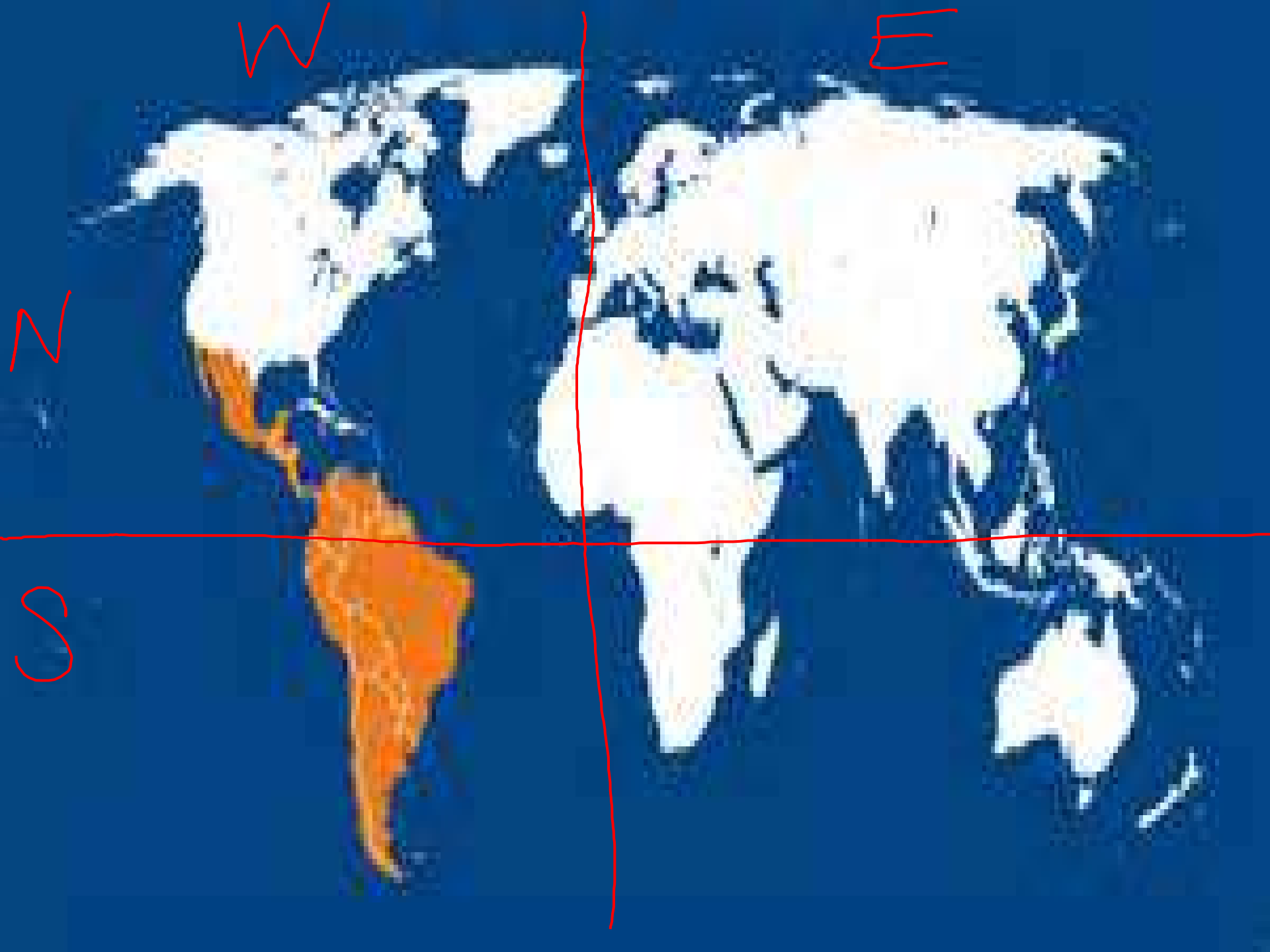

1.) What areas of the world are included in the term “Latin America?”

2.) Do you think this is a suitable name? Why or Why not?

3.) What would be a better name? or possibility for another name that would make sense?

4.) Describe where in the world Latin America is without using any other country names?

W
E
N
S

Latin America Includes:

- Caribbean
- Mexico
- Central America
- South America

Intro Video:
https://www.youtube.com/watch?v=CFFp6rZa3C0

Map Song

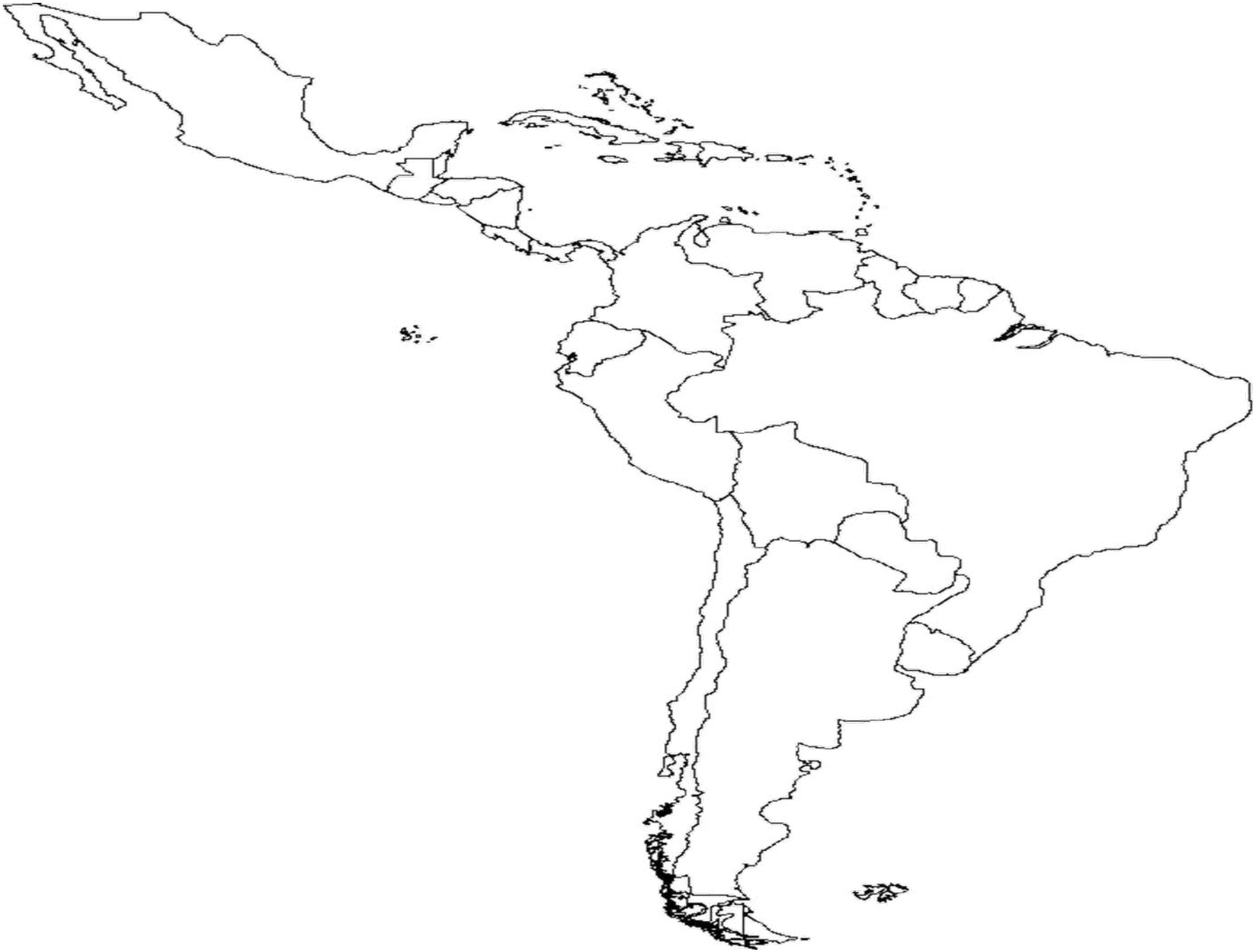

http://www.youtube.com/watch?v=keGRszDVyDk

(Sung to the tune of a song from Robin Hood—Disney version)

Latin America

Pacific Ocean, Mexico, Sierra Madre Mountains,
the Gulf of Mexico is where the hurricanes blow!

Panama has the canal, Colombia, Venezuela,
Cuba, Haiti, share the Caribbean Sea.

The Atacama desert, Andes Mountains, and Bolivia,
the Amazon River runs across northern Brazil.

And if you're ever on a boat and floating down the river,
you'll go to the Atlantic where the Amazon ends!

ON YOUR MAP…
Locate & Label the COUNTRIES below and color them lightly in RED/ PIN/ YELLOW colored pencil:

1) Bolivia
2) Brazil
3) Colombia
4) Cuba
5) Haiti
6) Mexico
7) Panama
8) Venezuela
9) Peru
10) Chile

ON YOUR MAP…
Locate & Label the following PHYSICAL FEATURES (draw them on your map with the symbols and colors here):

11) **Equator line** *(bold black line)*
12) **Amazon River** *(trace in dark blue)*
13) **Caribbean Sea** *(lightly in blue)*
14) **Gulf of Mexico** *(lightly in blue)*
15) **Pacific Ocean** *(lightly in blue)*
16) **Atlantic Ocean** *(lightly in blue)*
17) **Panama Canal** *(bold purple line)*
18) **Sierra Madre Mtns**. *(brown*
19) **Andes Mtns.** *(brown*
20) **Atacama Desert** *(dark orange)*
21) **Northern Chilean Range** *(brown*
22) **Amazon Rainforest** *(shaded green)*

Latin America is located completely within the _____ hemisphere; and its lands spread through the _____ & _____ hemispheres as well. "Latin America" includes the areas of _____ (directly south of the _____), Central _____ (isthmus), _____ Islands, and _____ America. This area is known for its deep cultural values and traditions. It is also known for being the most diverse area in its physical geography, such as _____ _____ _____ _____ _____.

I am the largest country in Latin America.
I was colonized by the Portuguese.
I am located in eastern South America and west of the Atlantic Ocean.

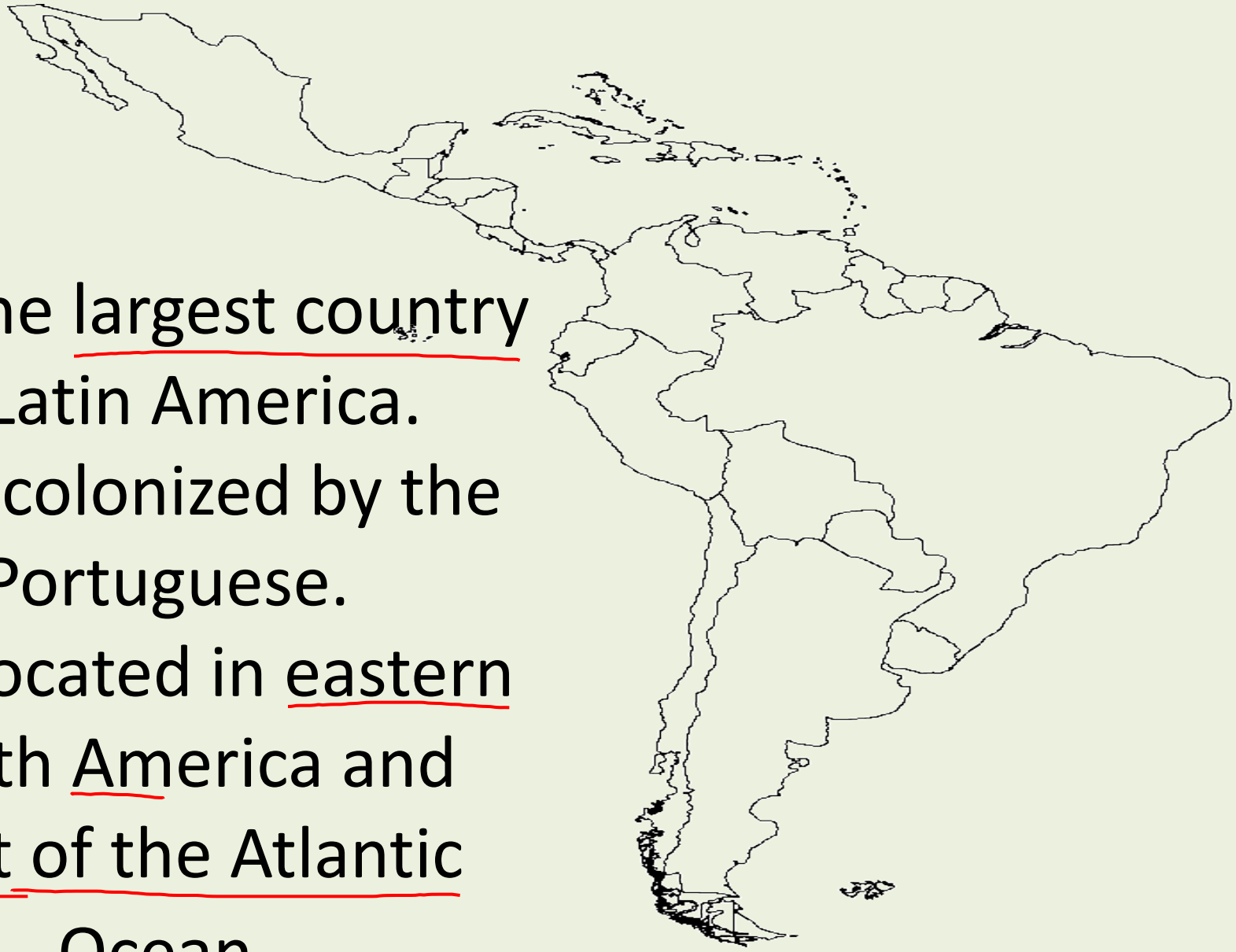

Brazil

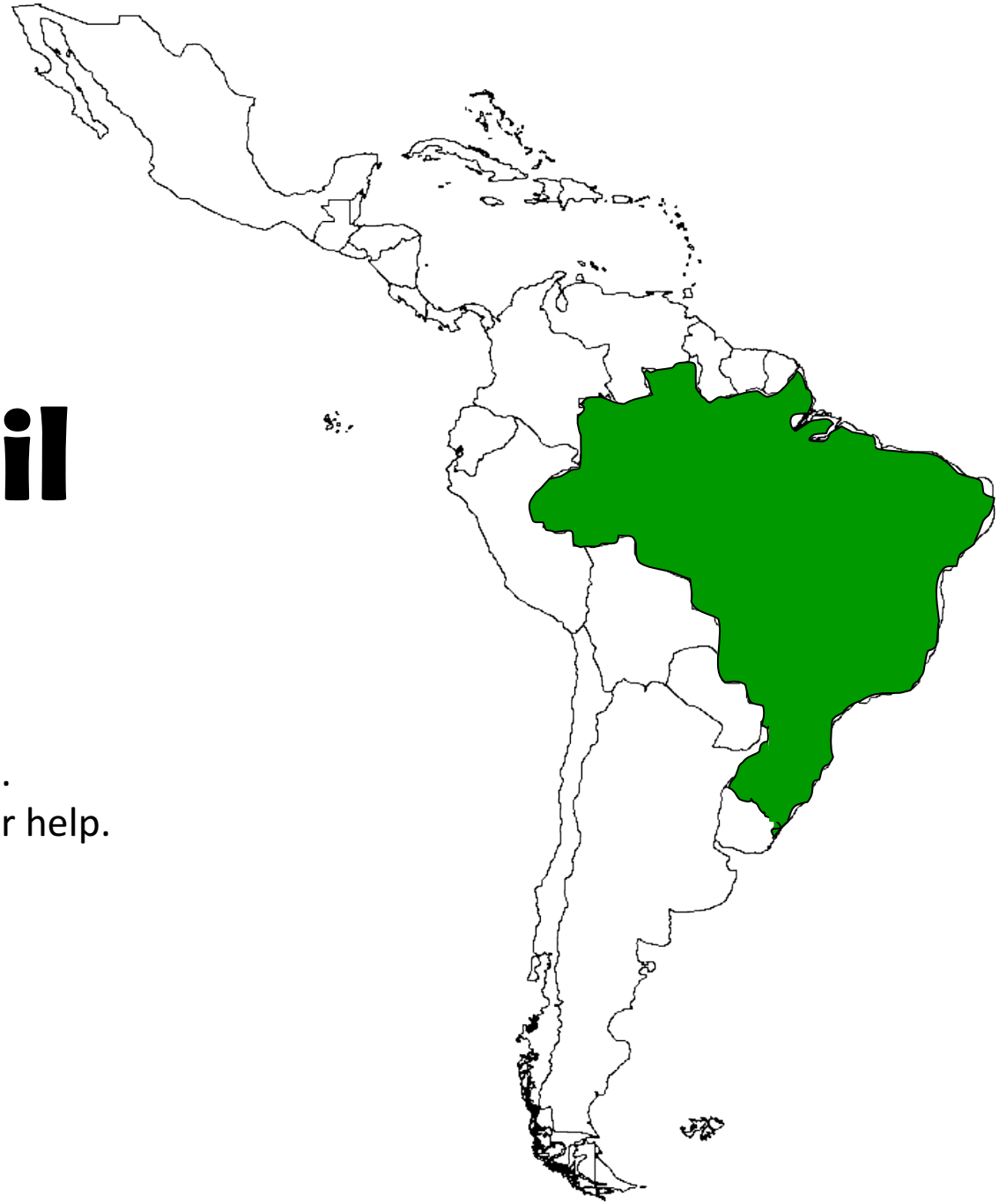

Label the area red.
See atlas pg. 78 for help.

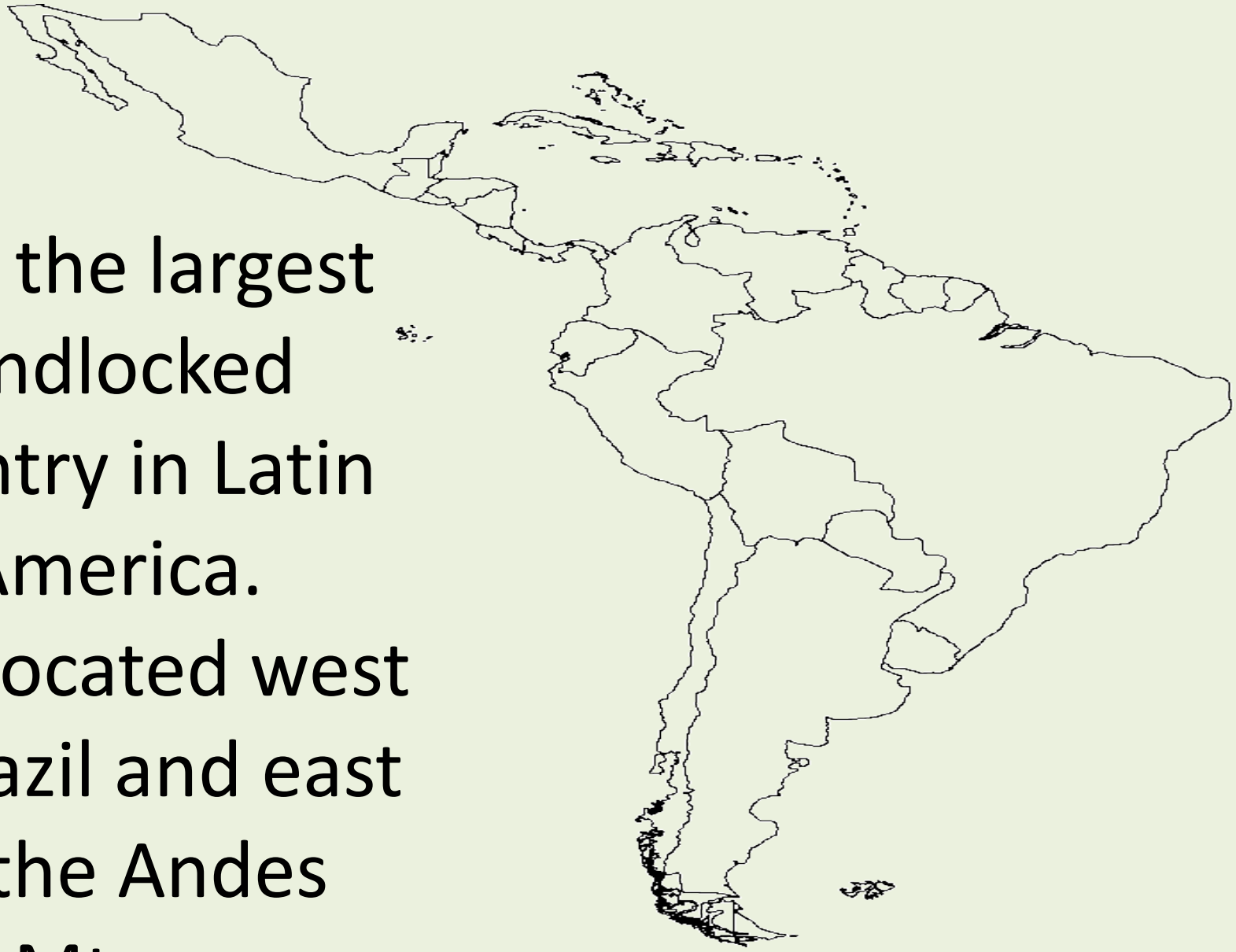

I am the largest landlocked country in Latin America.
I am located west of Brazil and east of the Andes Mtns.

Bolivia

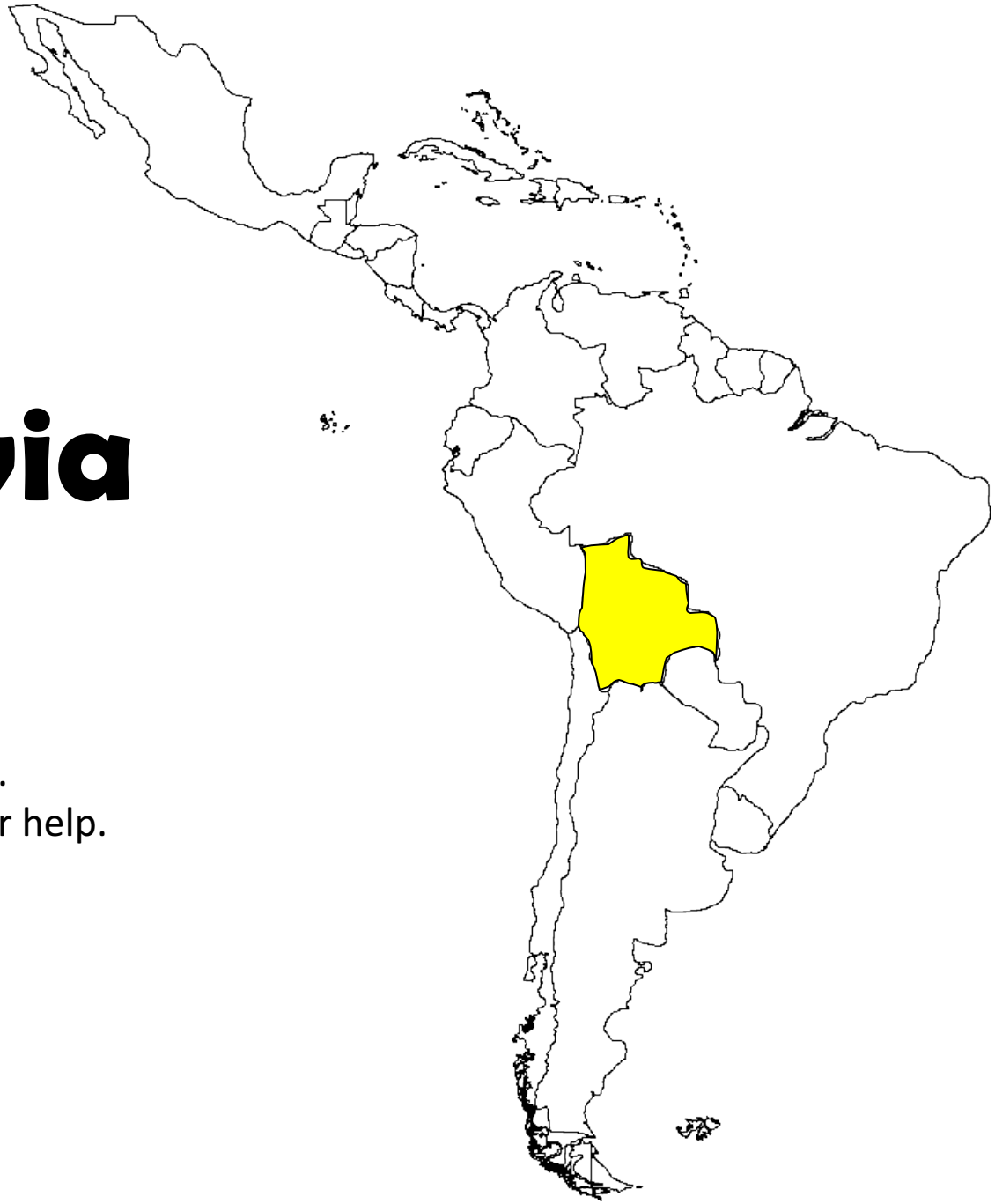

Label the area red.
See atlas pg. 78 for help.

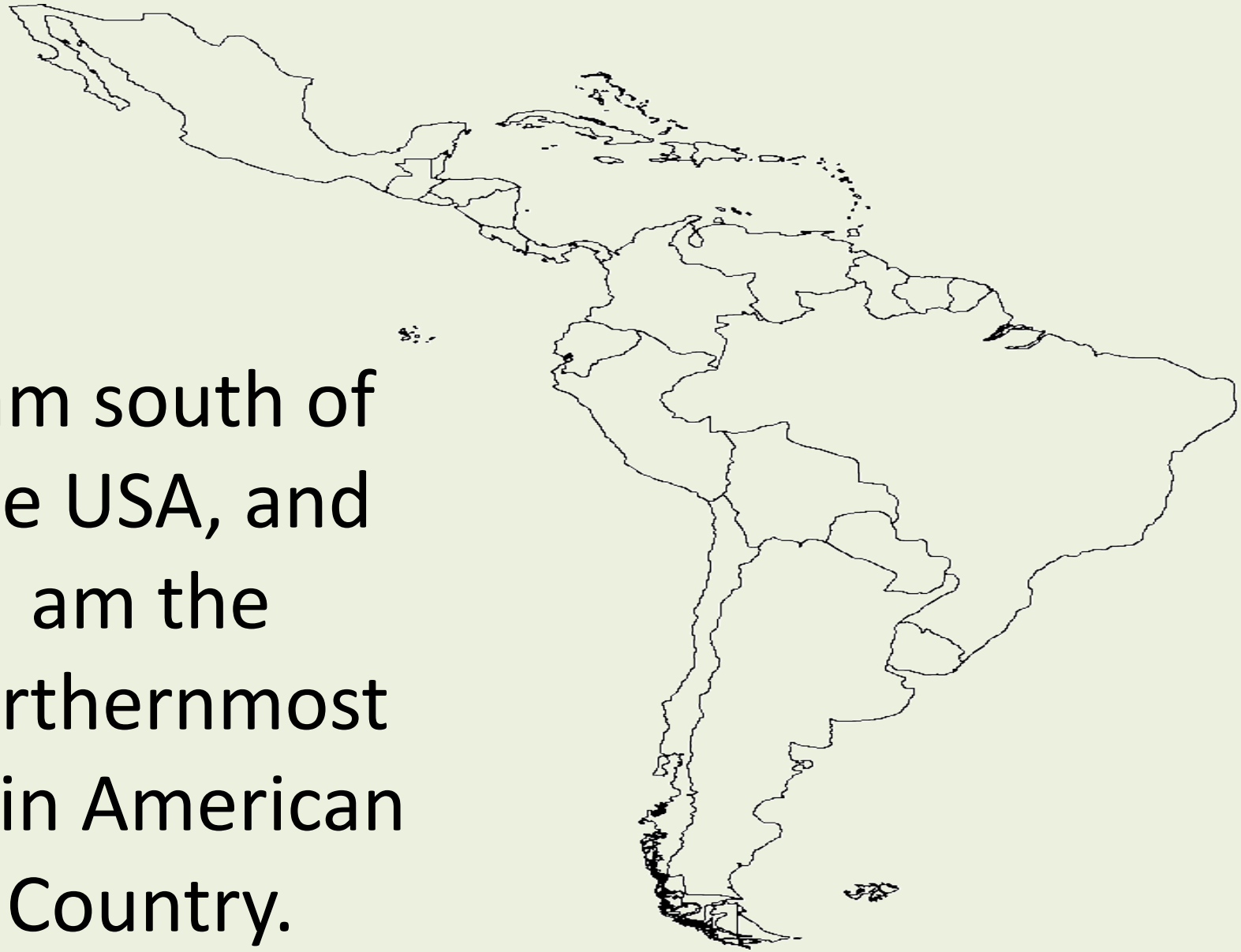

I am south of the USA, and am the northernmost Latin American Country.

Mexico

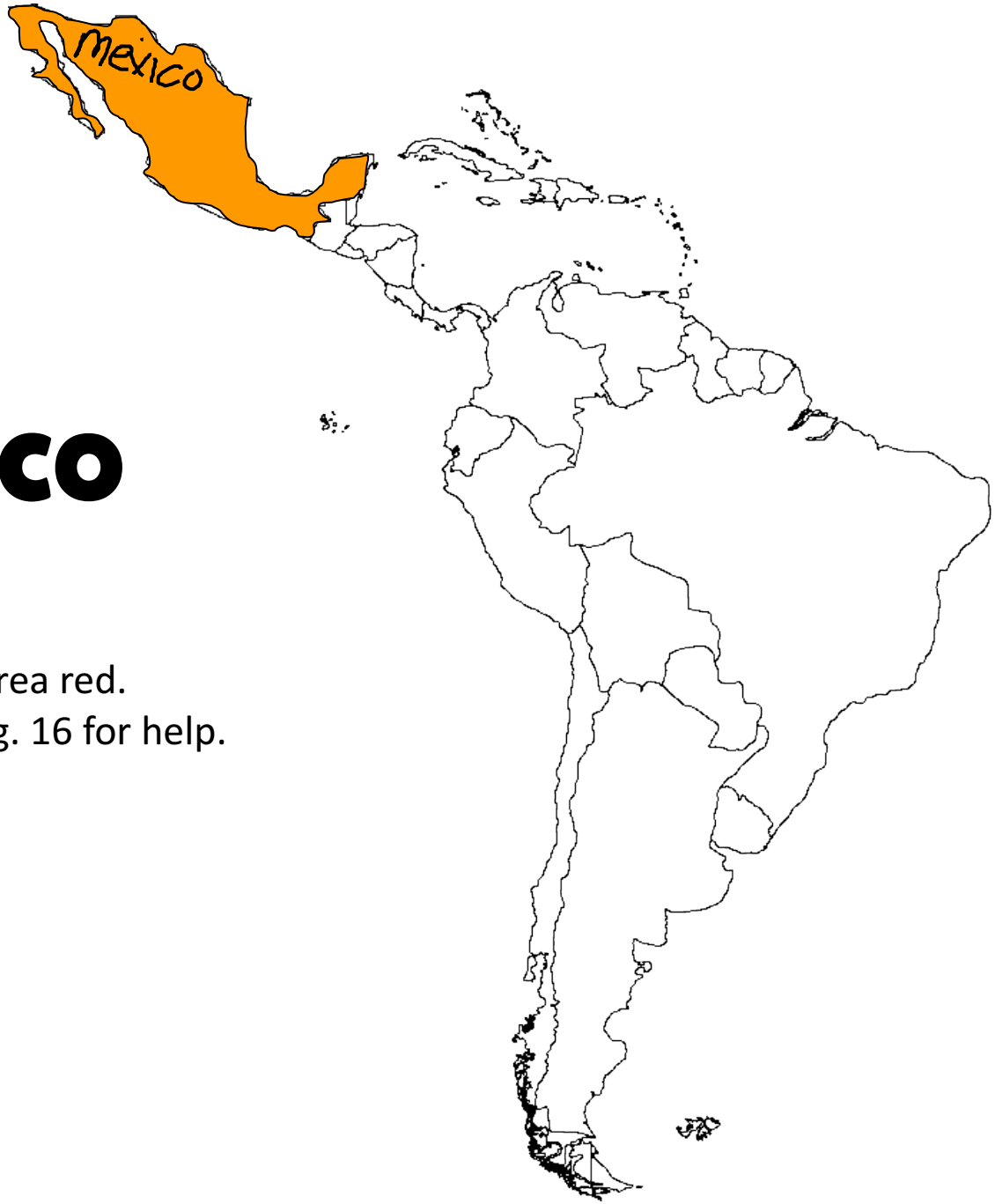

Label the area red.
See atlas pg. 16 for help.

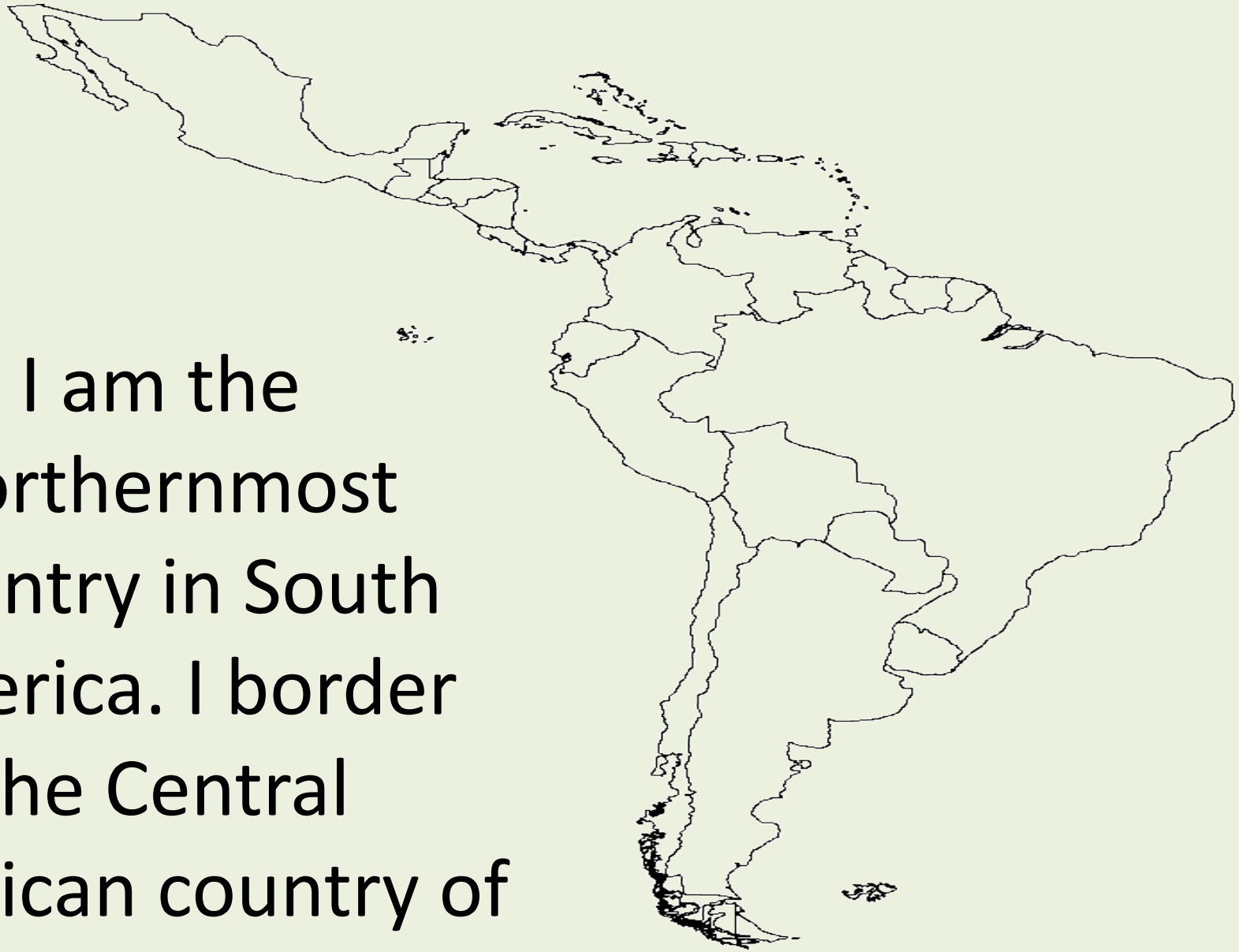

I am the northernmost country in South America. I border the Central American country of Panama.

Colombia

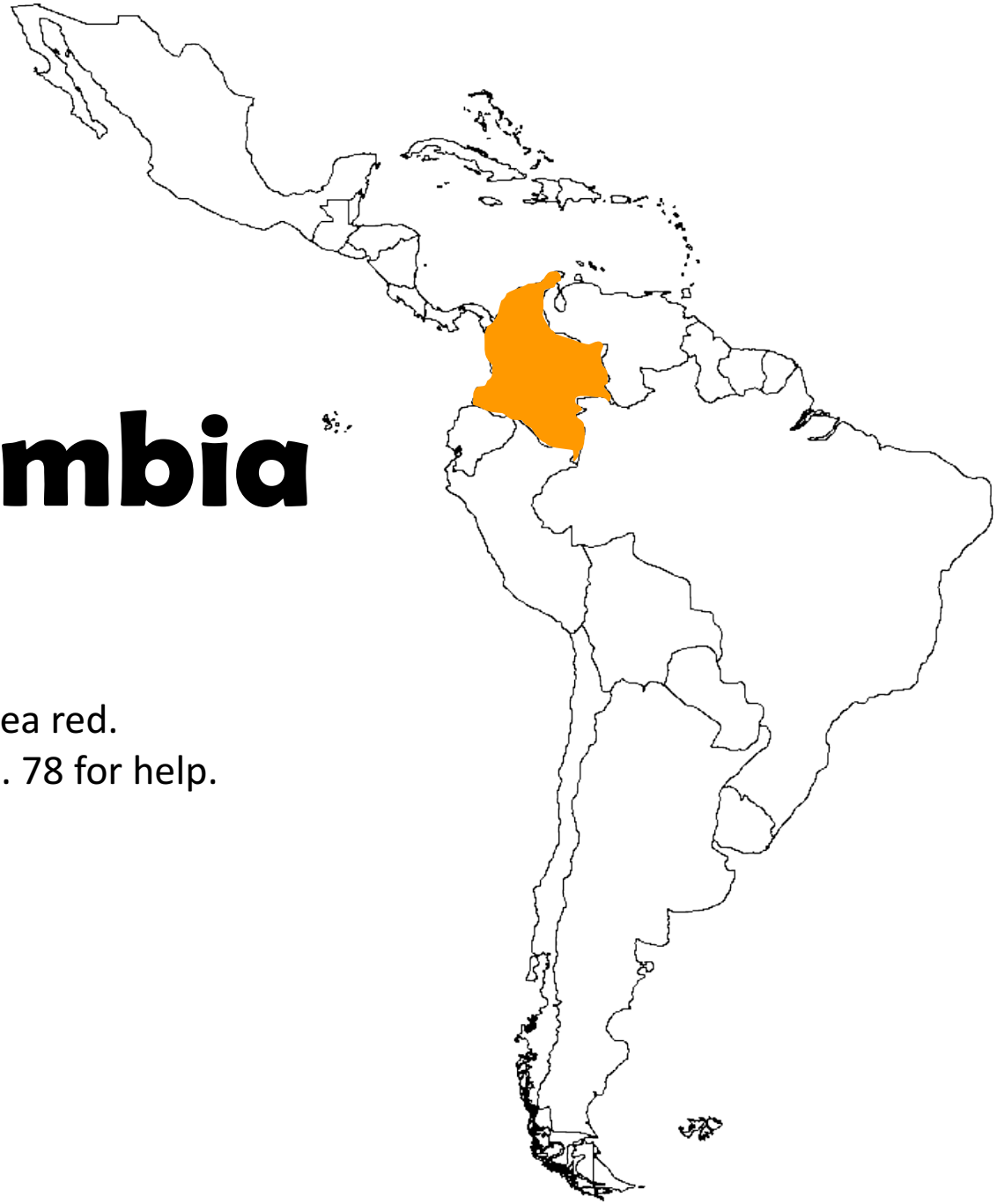

Label the area red.
See atlas pg. 78 for help.

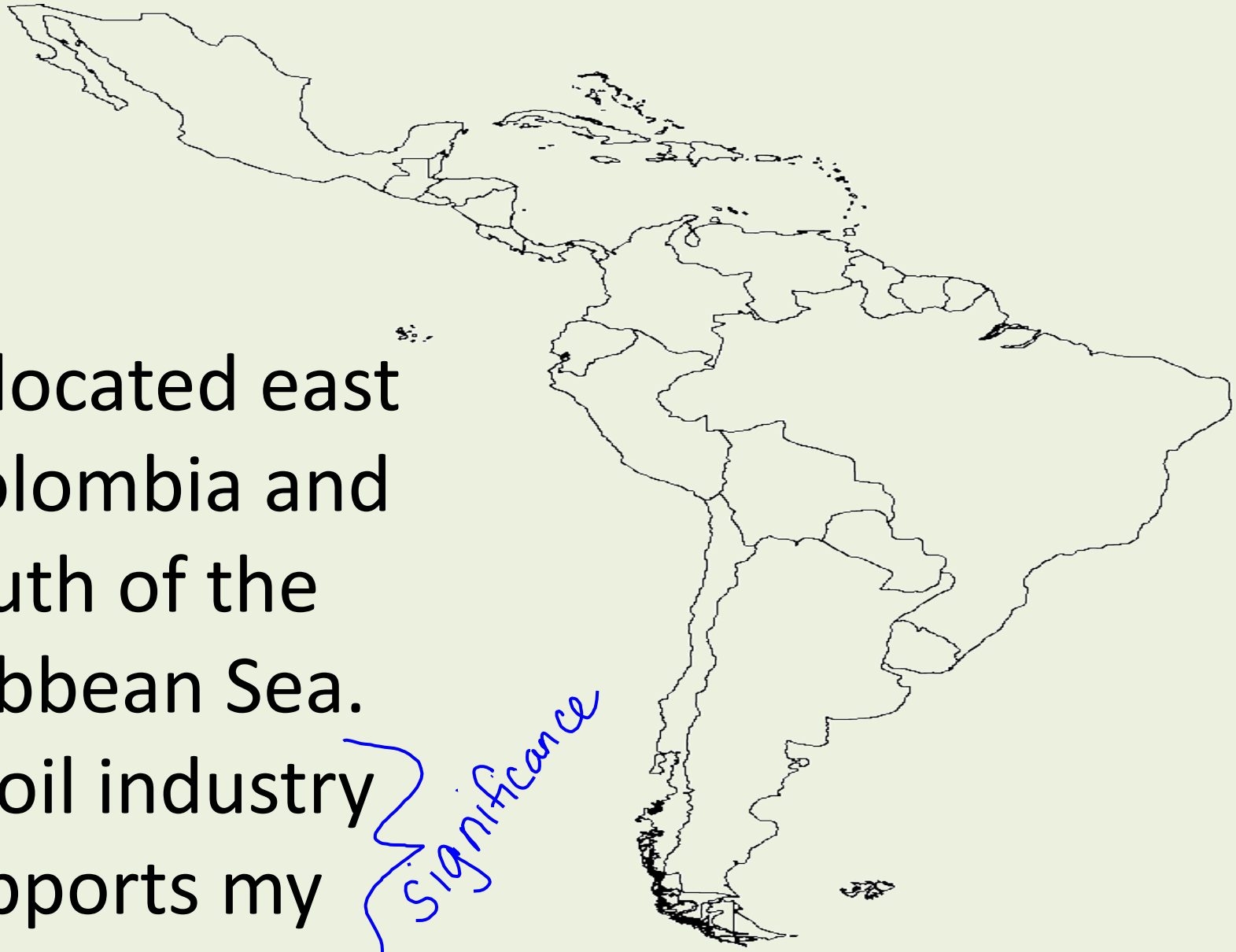

I am located east of Colombia and south of the Caribbean Sea. The oil industry supports my economy.

significance

Venezuela

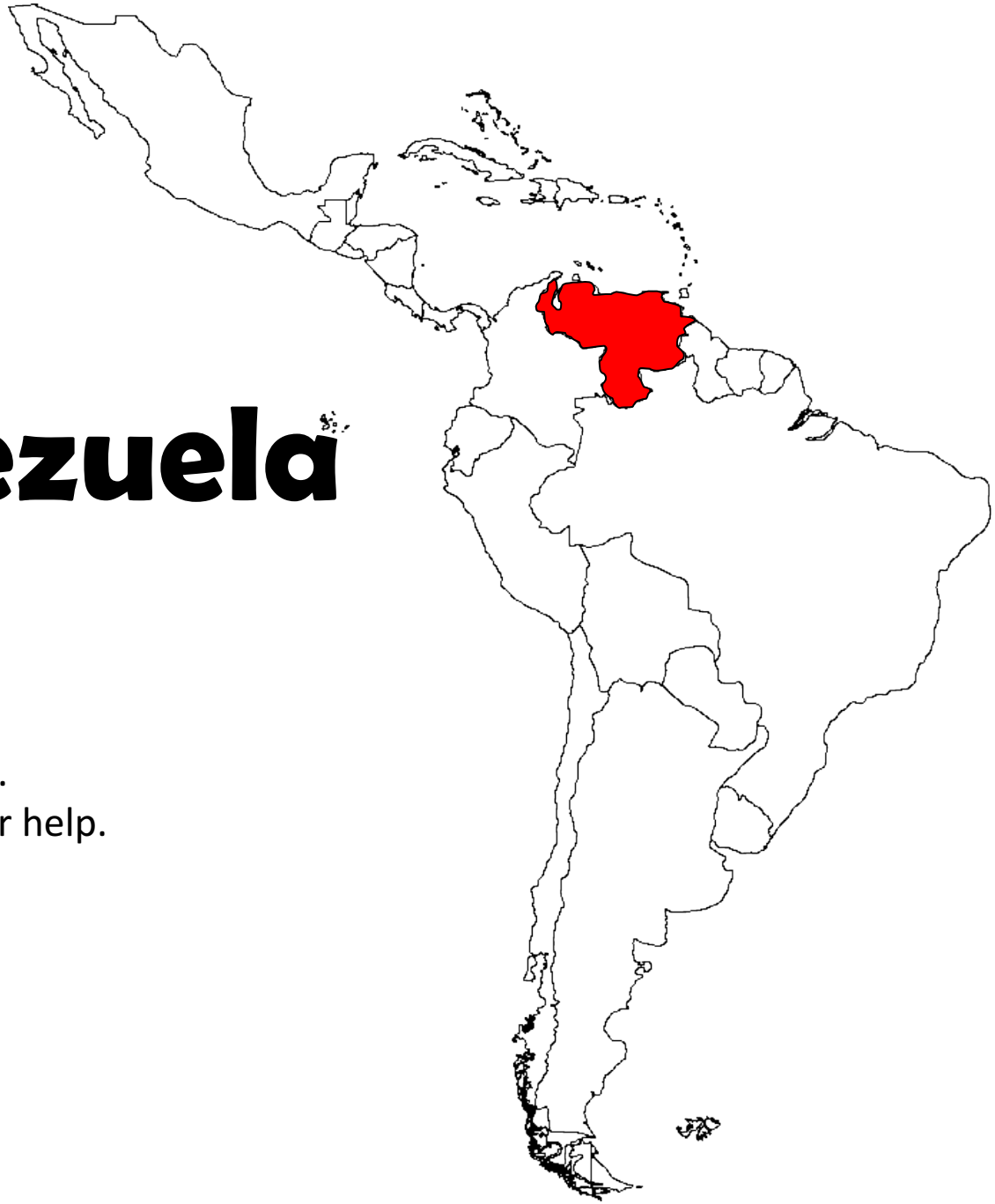

Label the area red.
See atlas pg. 78 for help.

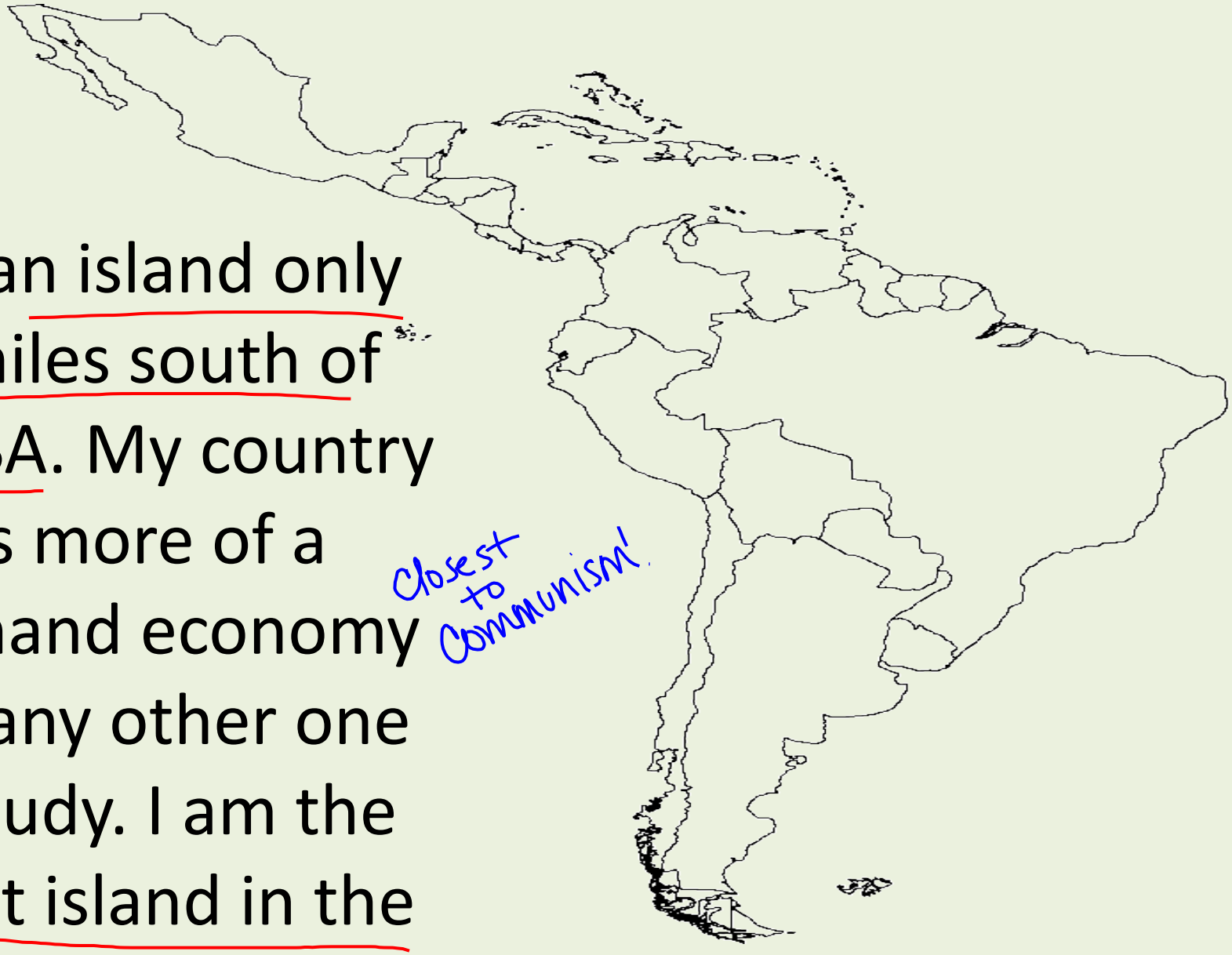

I am an island only 90 miles south of the USA. My country has more of a command economy than any other one we study. I am the largest island in the Caribbean Sea.

Closest to Communism!

Cuba

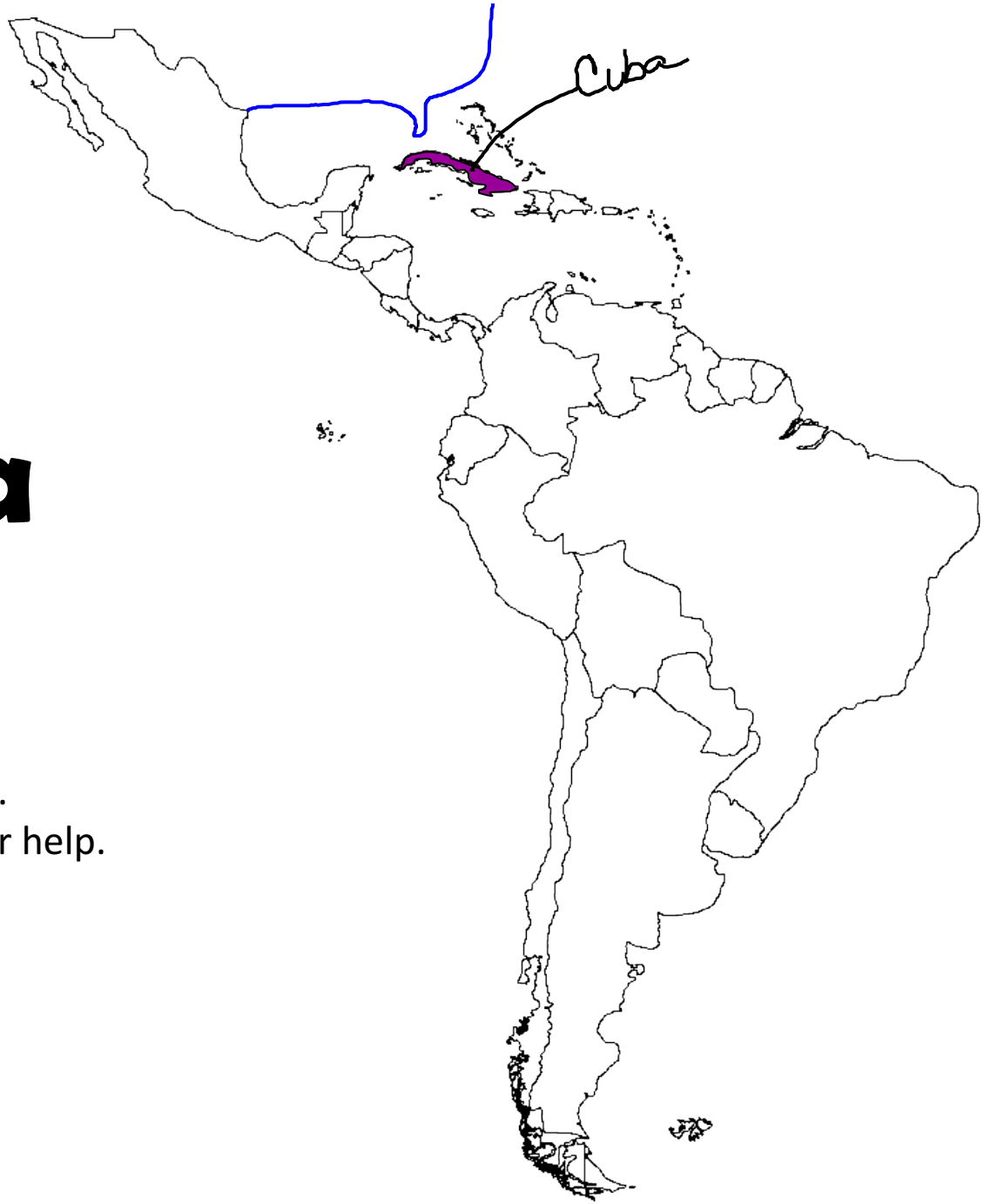

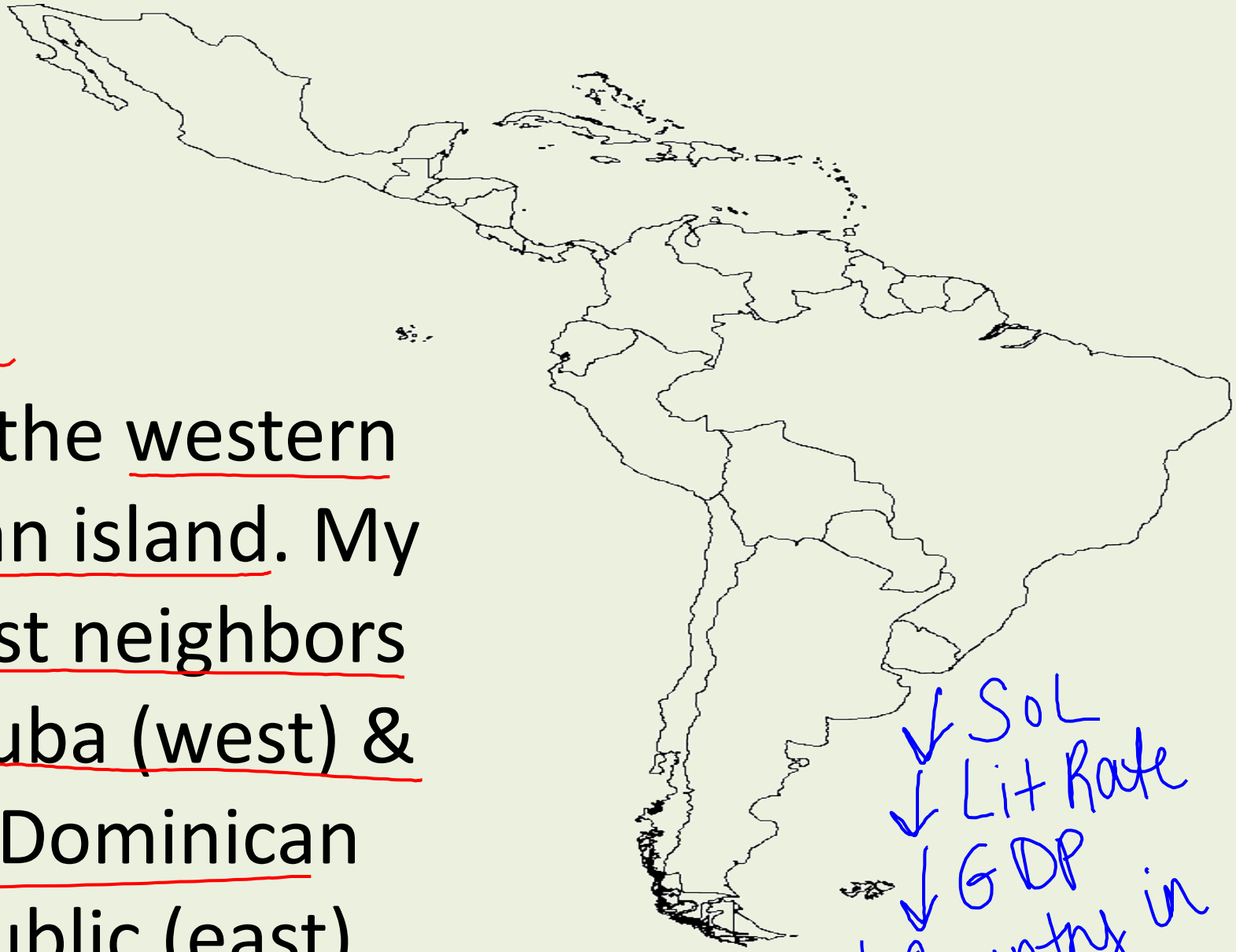

Label the area red.
See atlas pg. 16 for help.

location

I am the western ½ of an island. My closest neighbors are Cuba (west) & the Dominican Republic (east).

↓ SoL
↓ Lit Rate
↓ GDP
Poorest Country in L. Am.

Haiti

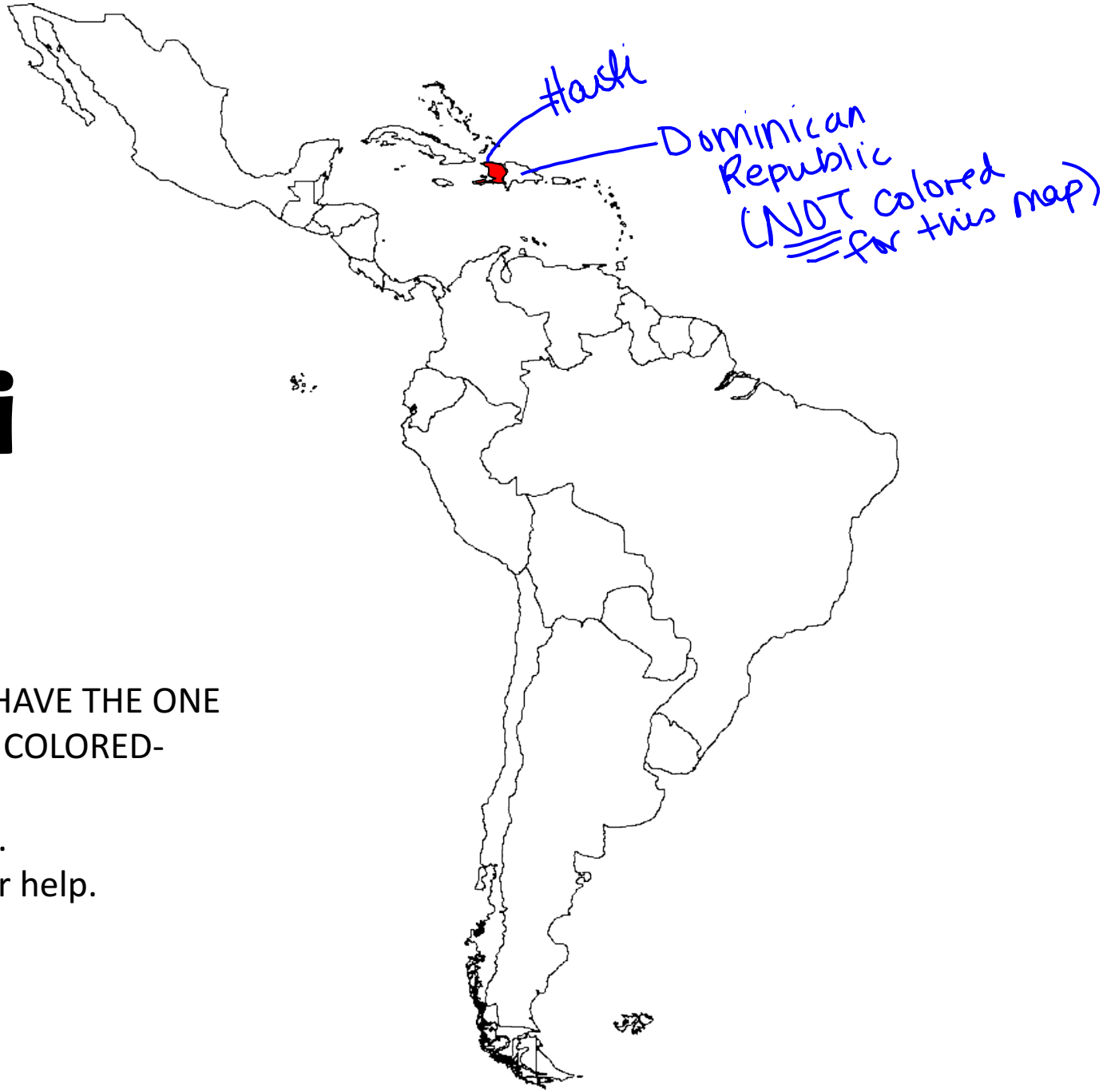

***BE SURE YOU HAVE THE ONE ON THE LEFT SIDE COLORED- NOT BOTH!
Label the area red.
See atlas pg. 16 for help.

I am the skinniest country in South America. I am between the Pacific Ocean & Argentina.

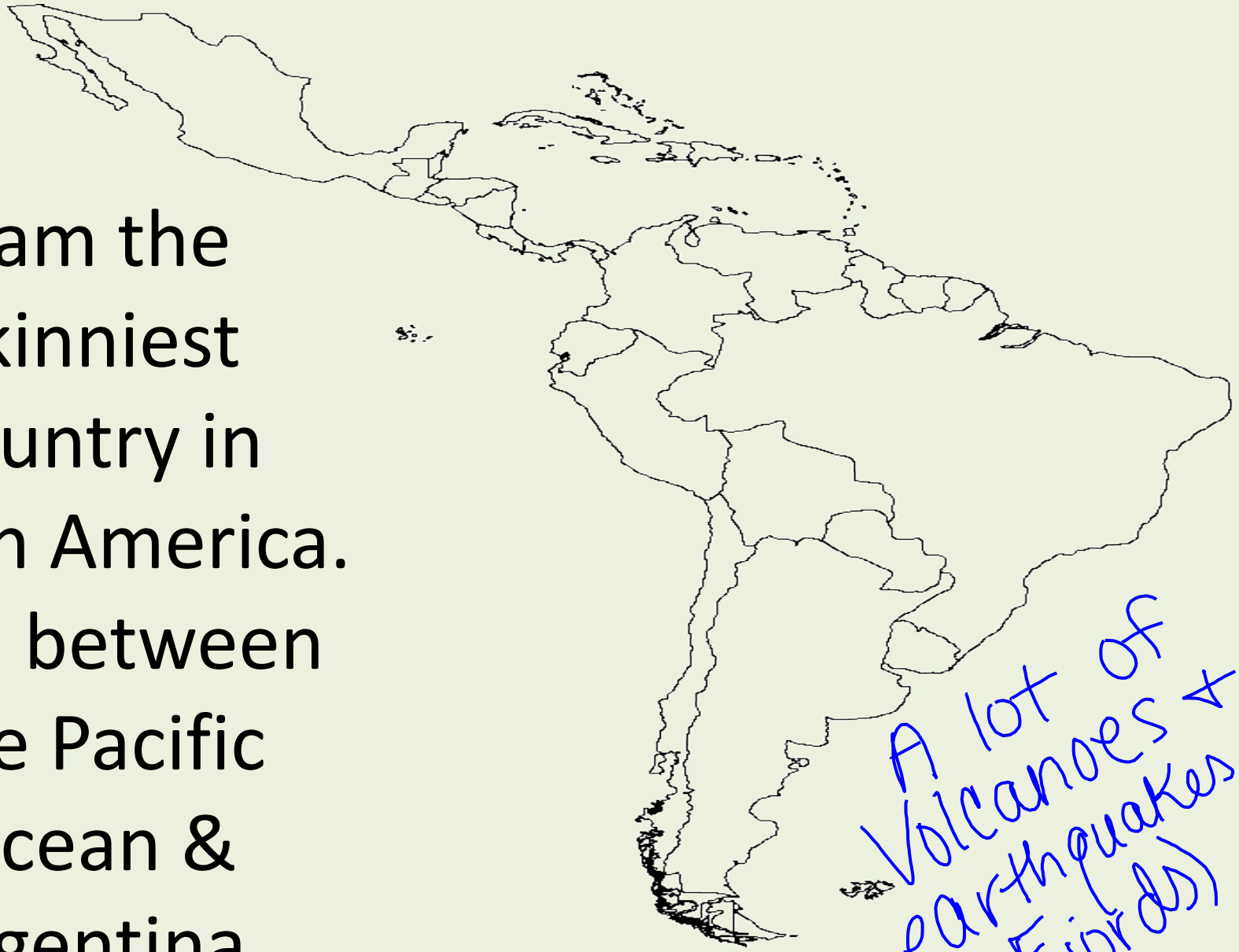

A lot of Volcanoes + earthquakes (+ Fjords)

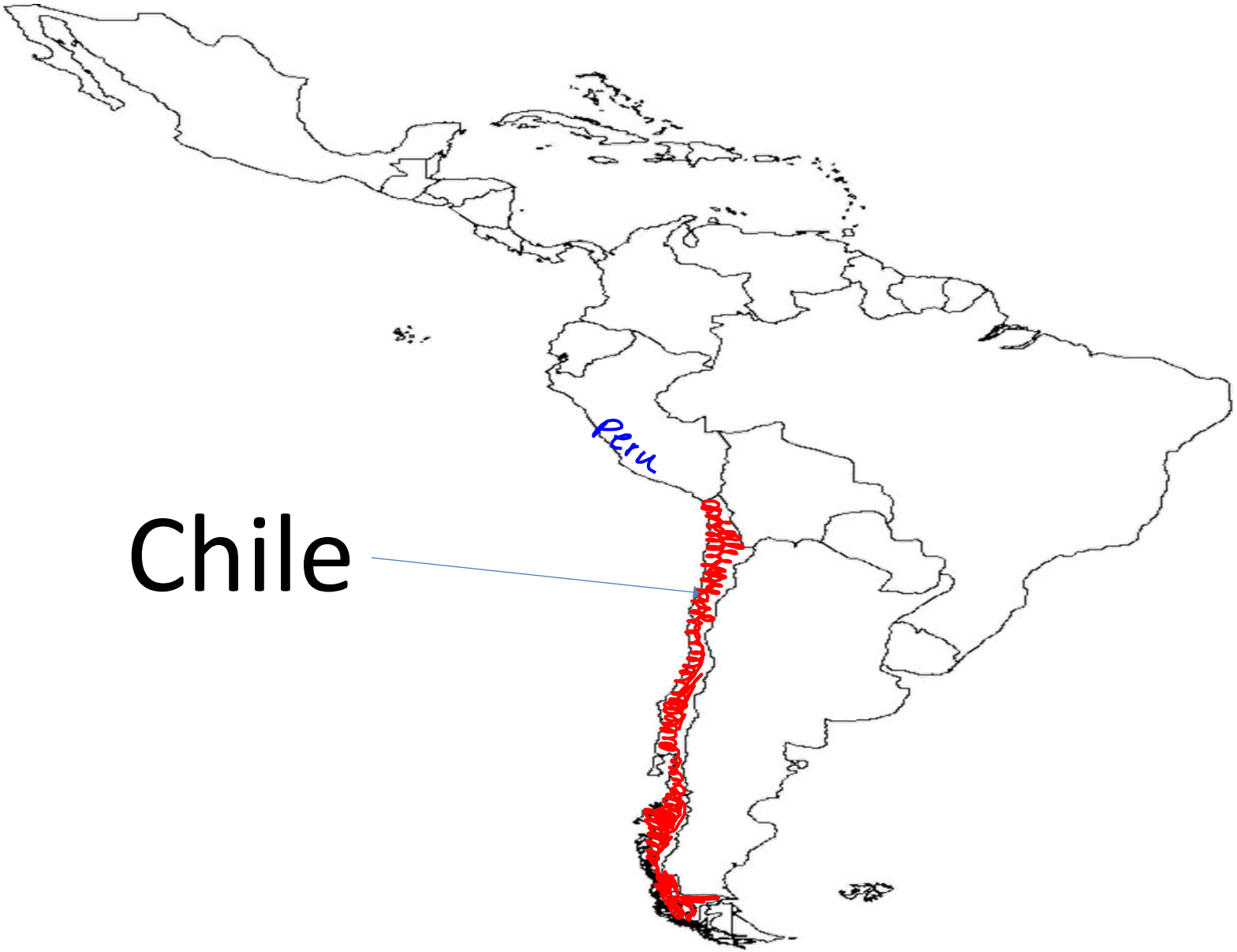

Chile

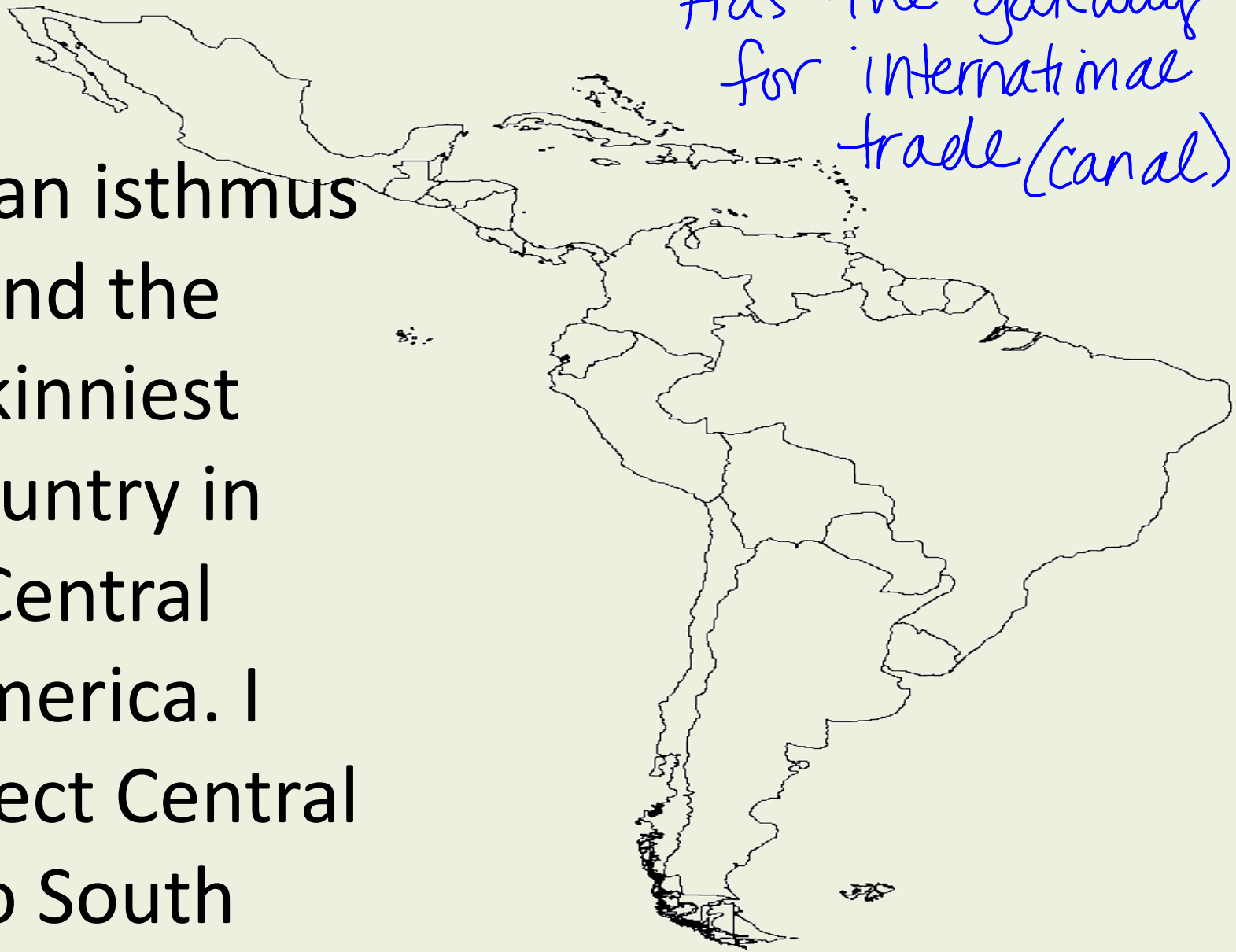

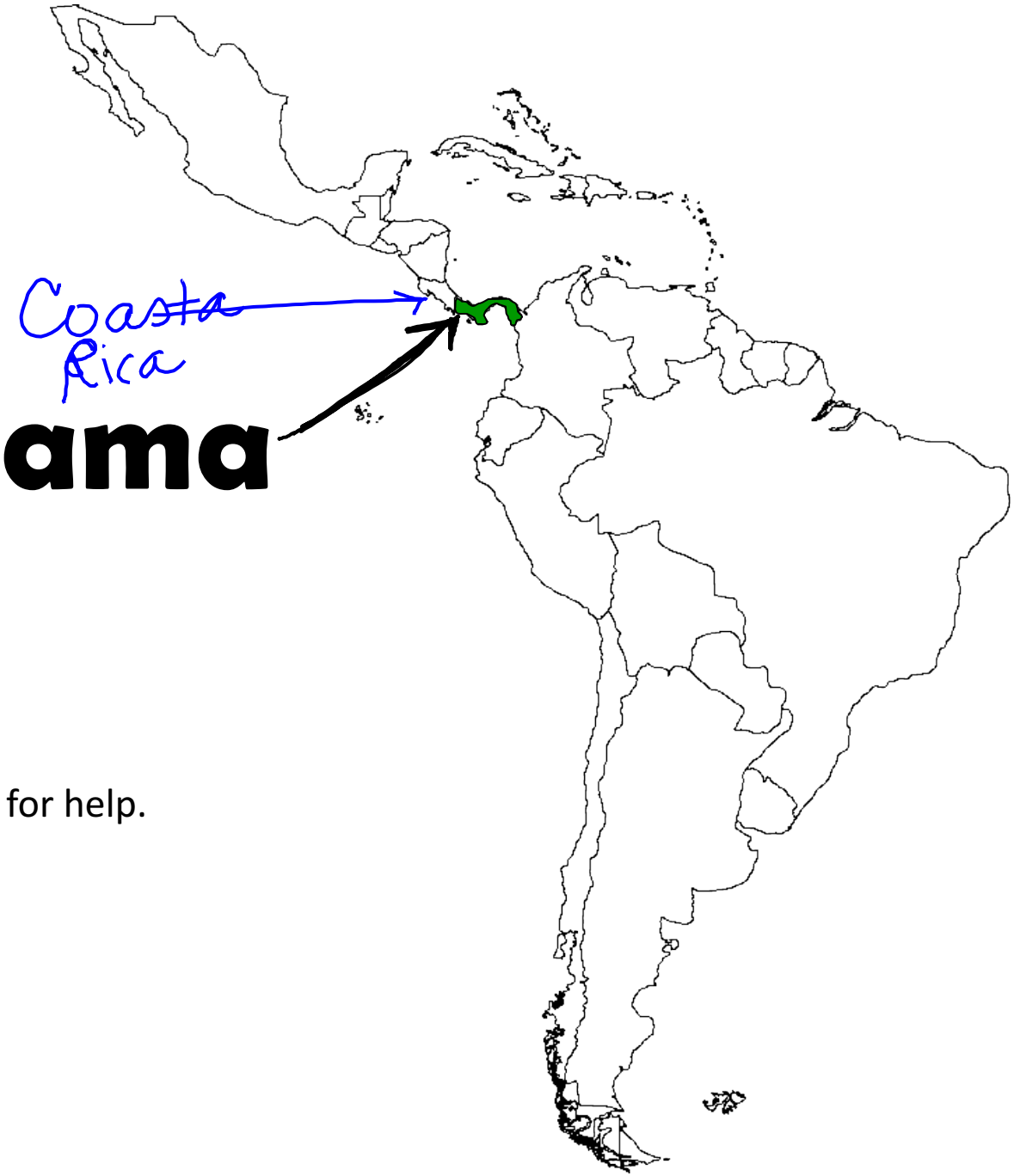

I am an isthmus and the skinniest country in Central America. I connect Central to South America.

Has the gateway for international trade (canal).

Panama

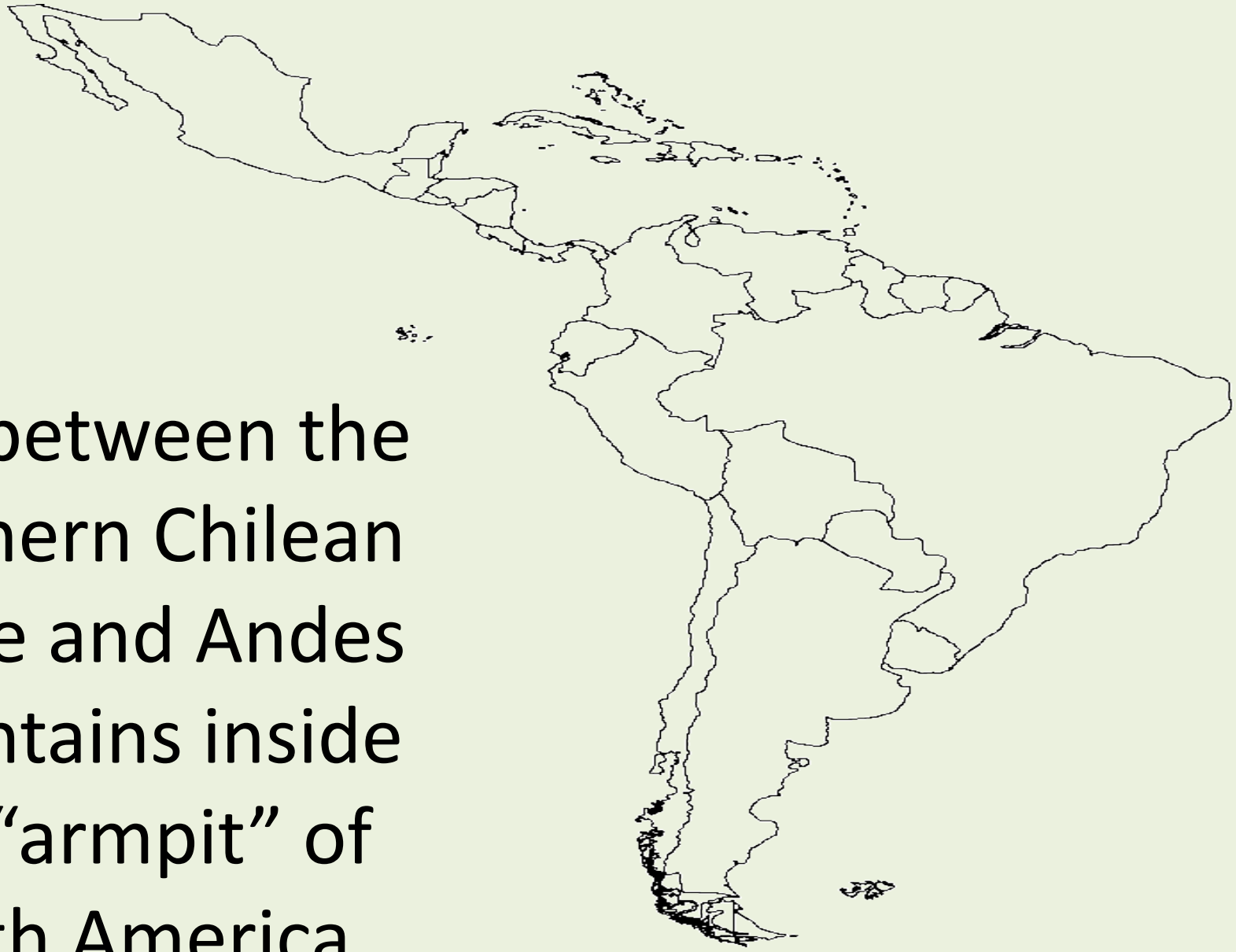

Color in red.
See atlas pg. 16 for help.

I am between the Northern Chilean Range and Andes mountains inside the “armpit” of South America.

Atacama Desert

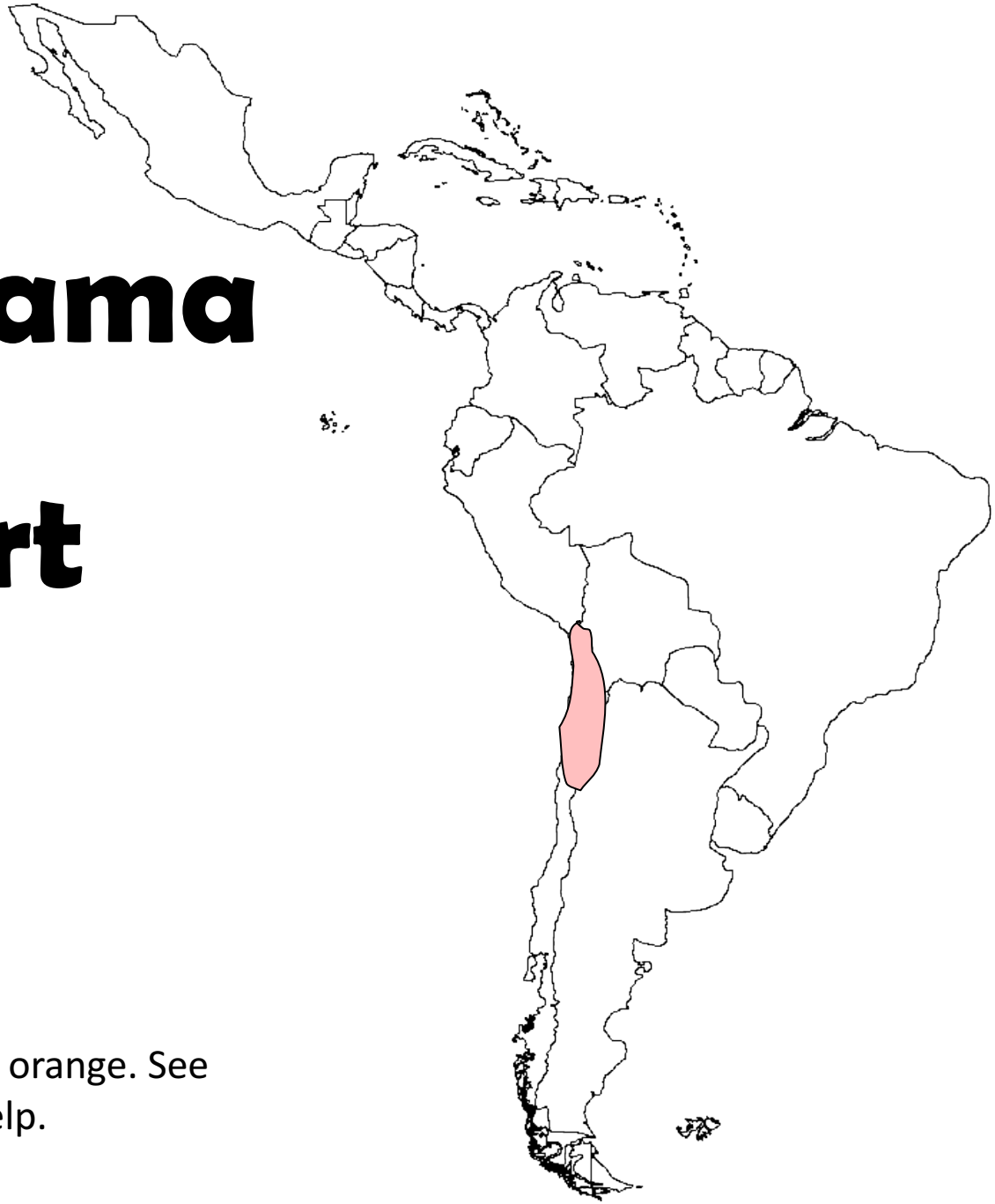

Color in yellow or orange. See atlas pg. 79 for help.

Atacama Desert

- Located between the Pacific Ocean and the Andes Mountains in northern Chile.
- It is the driest place on earth! (Has never rained in some places!) Largest supply of nitrates on earth. (the sand mummifies/ concrete-like.) = 2nd largest salt flats area in world.
- https://www.youtube.com/watch?v=CDnvqZyx0Wc ***
- http://www.youtube.com/watch?v=WLN5uz42oos

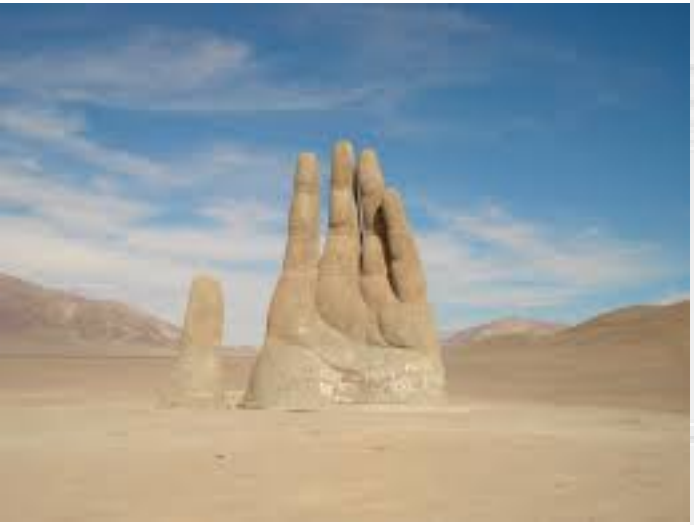

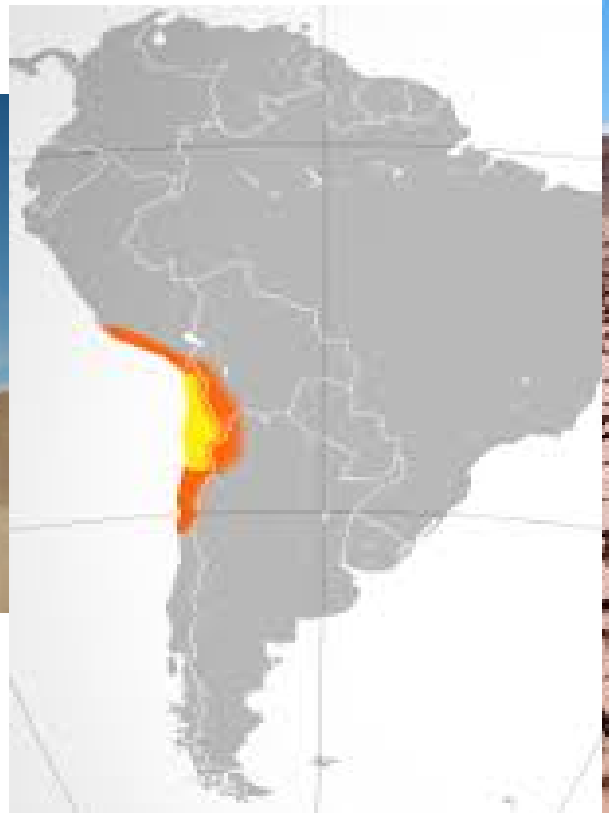

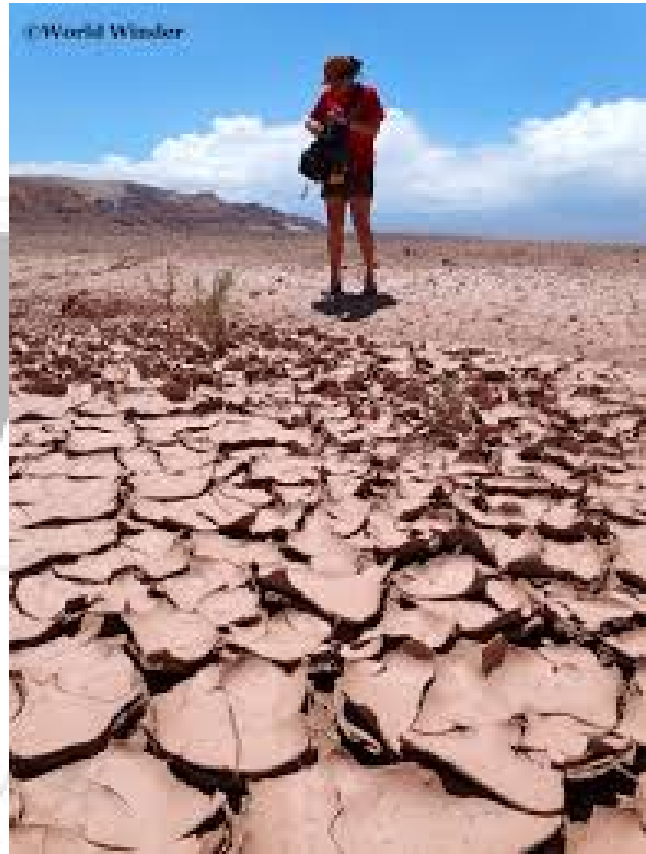

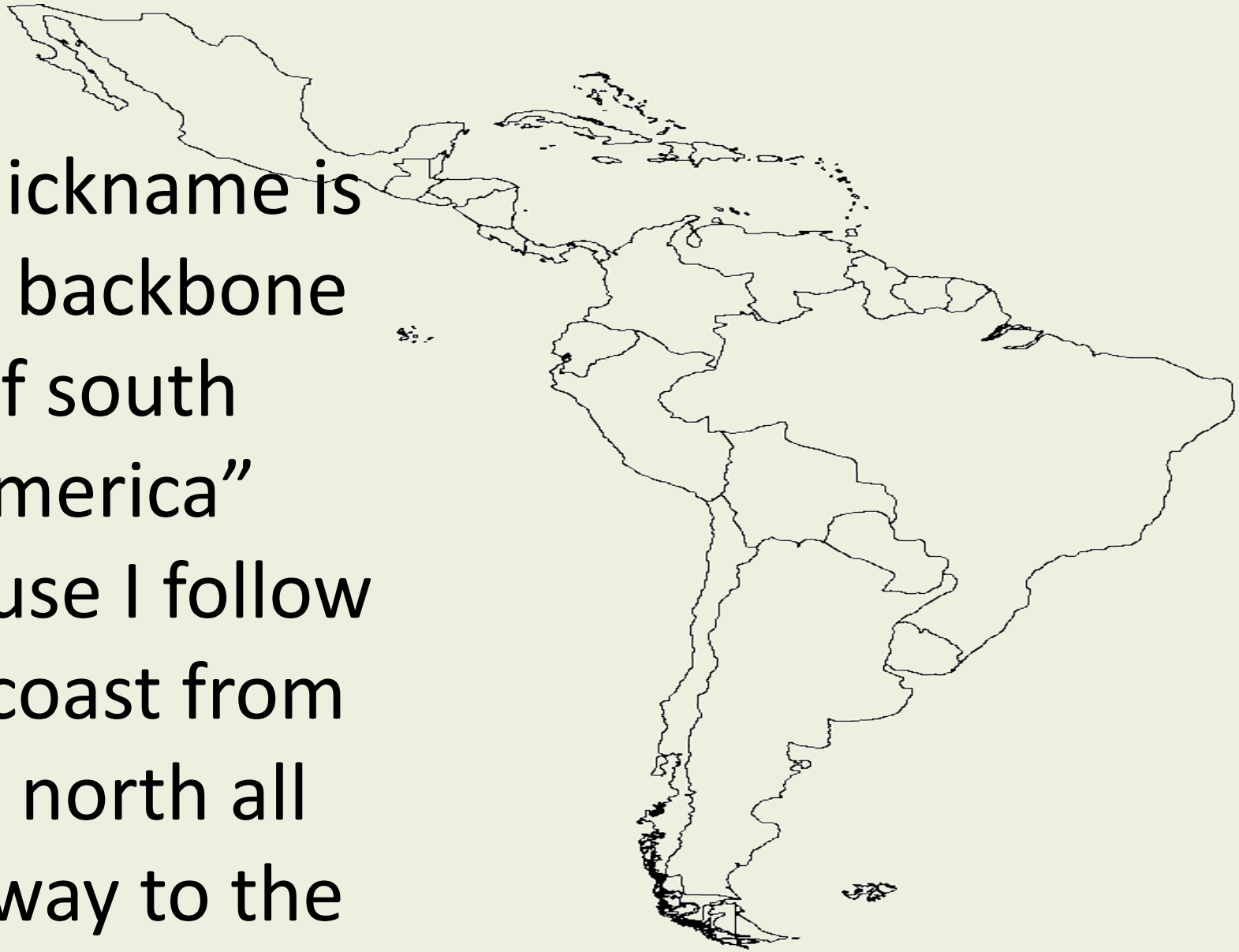

My nickname is “the backbone of south America” because I follow the coast from the north all the way to the southern tip.

Andes Mountains

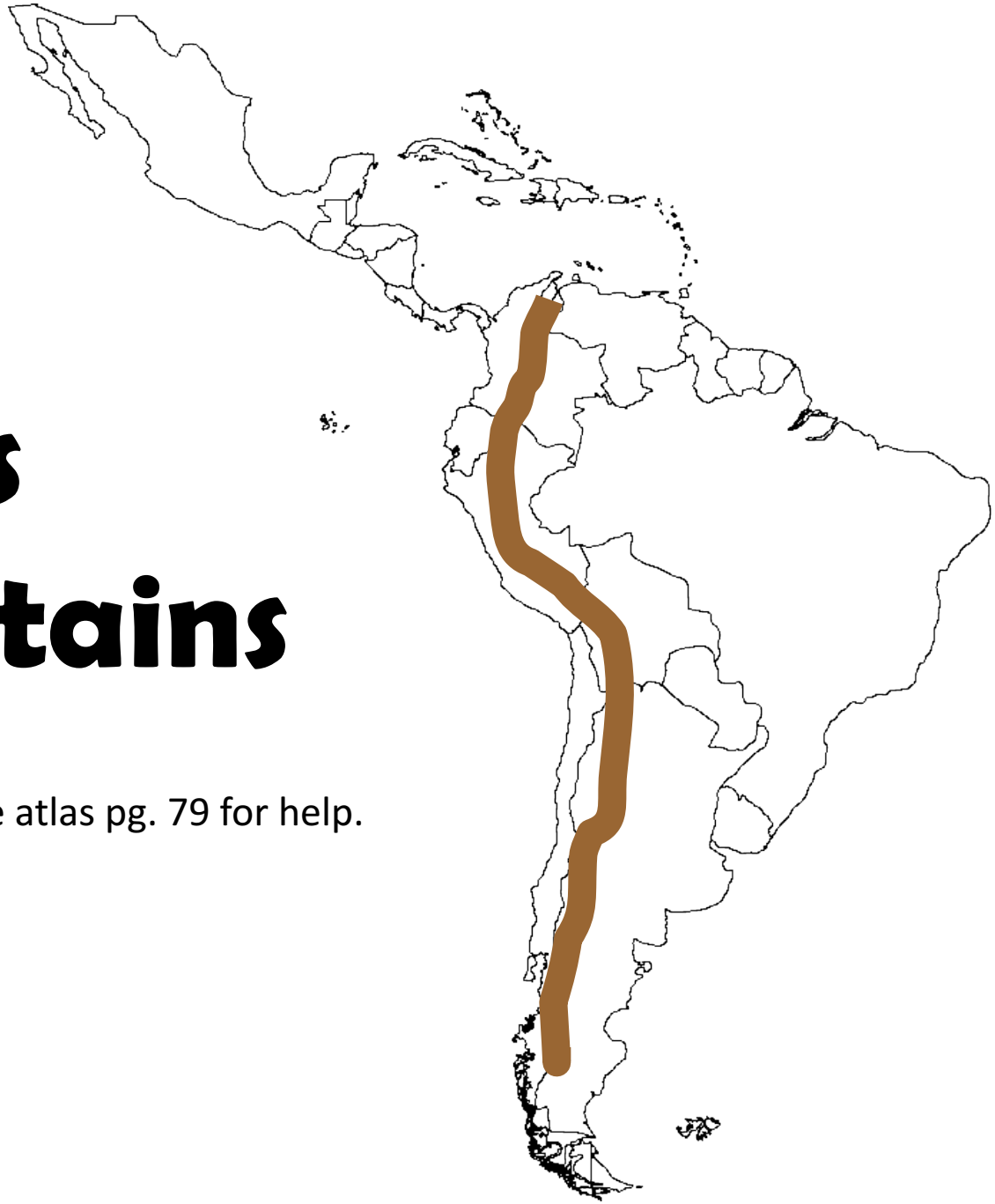

Color in brown. See atlas pg. 79 for help.

Andes Mountains

world

- The longest mountain range in South America. "Backbone".2nd driest place on earth. Shields S. Am. From weather. Amazon River begins from glaciers here.
- Located in the western part of the continent, the mountains extend through the countries of Colombia, Venezuela, Ecuador, Peru, Bolivia, Chile, and Argentina.
- https://www.youtube.com/watch?

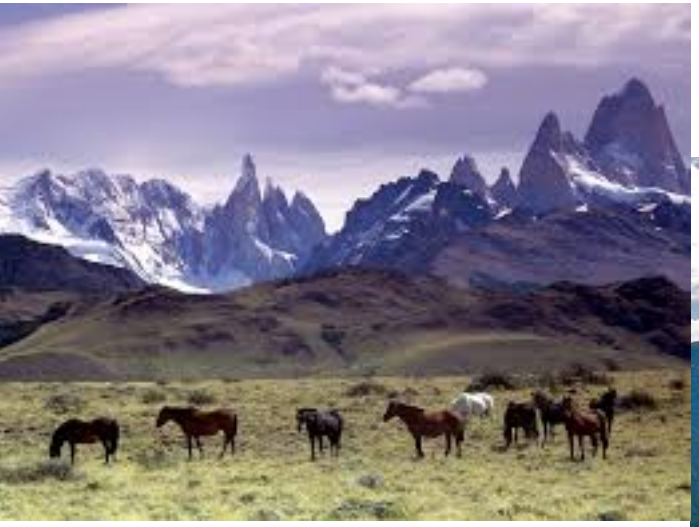

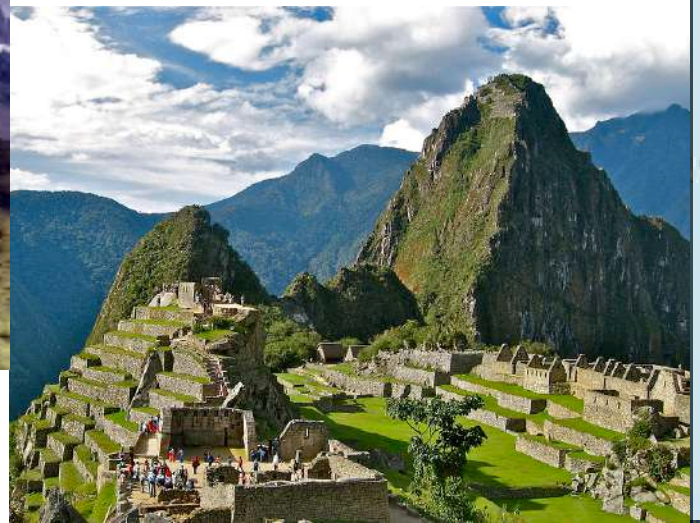

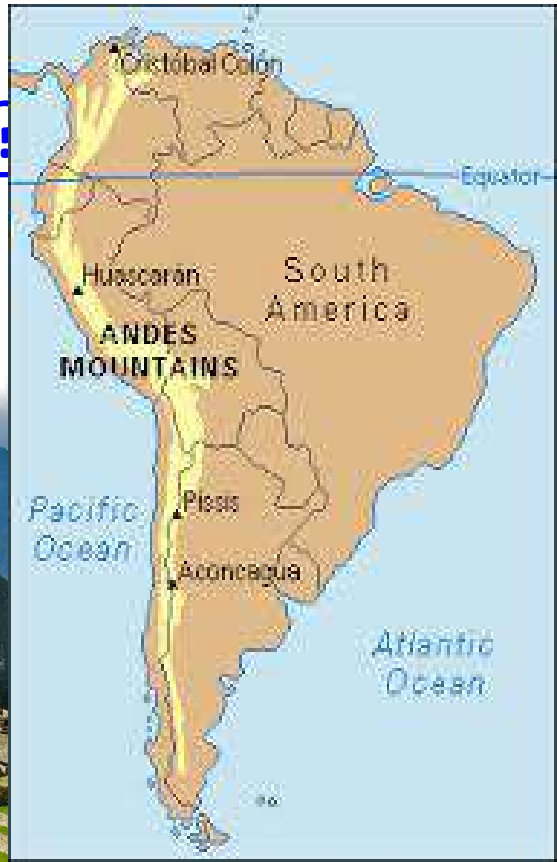

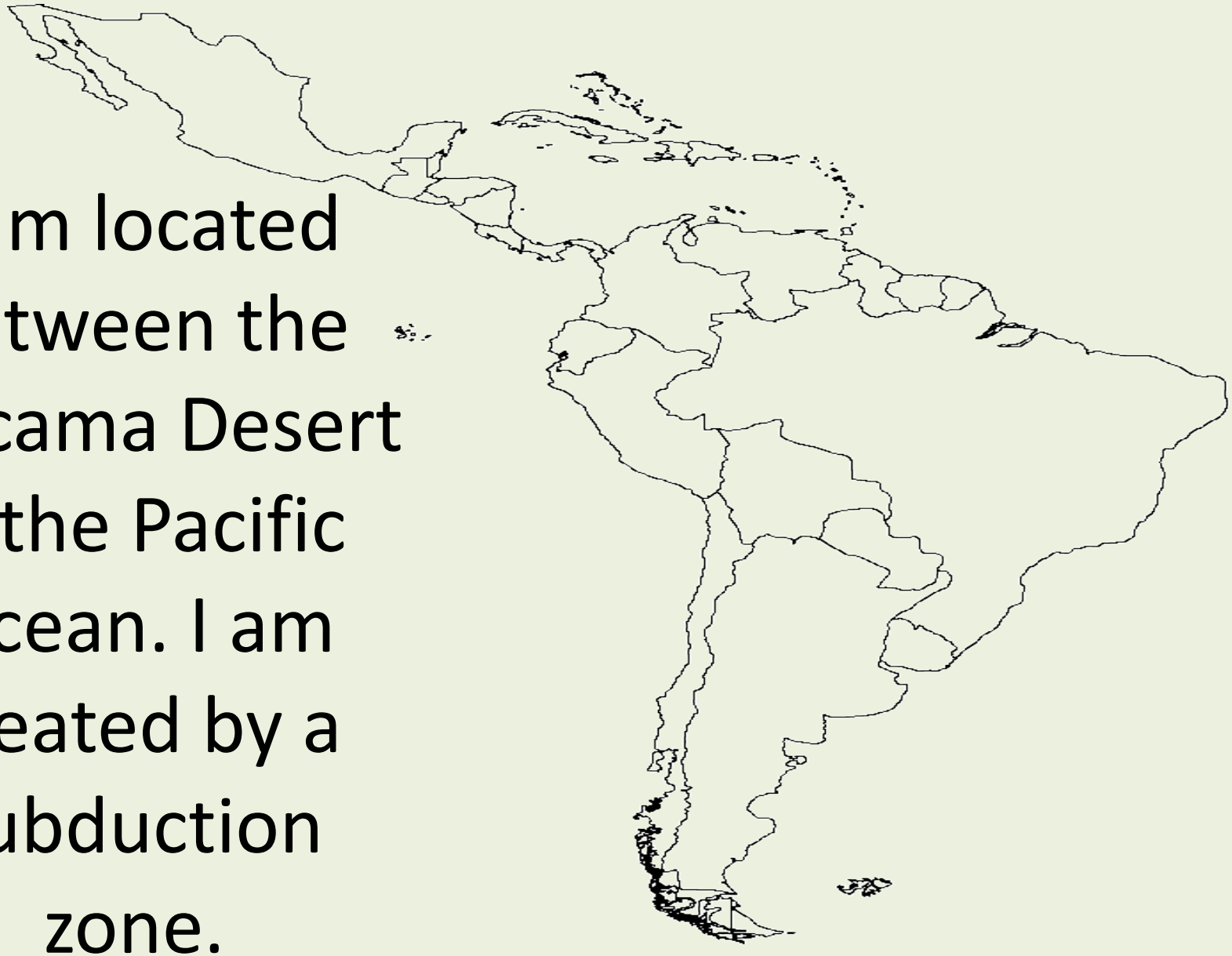

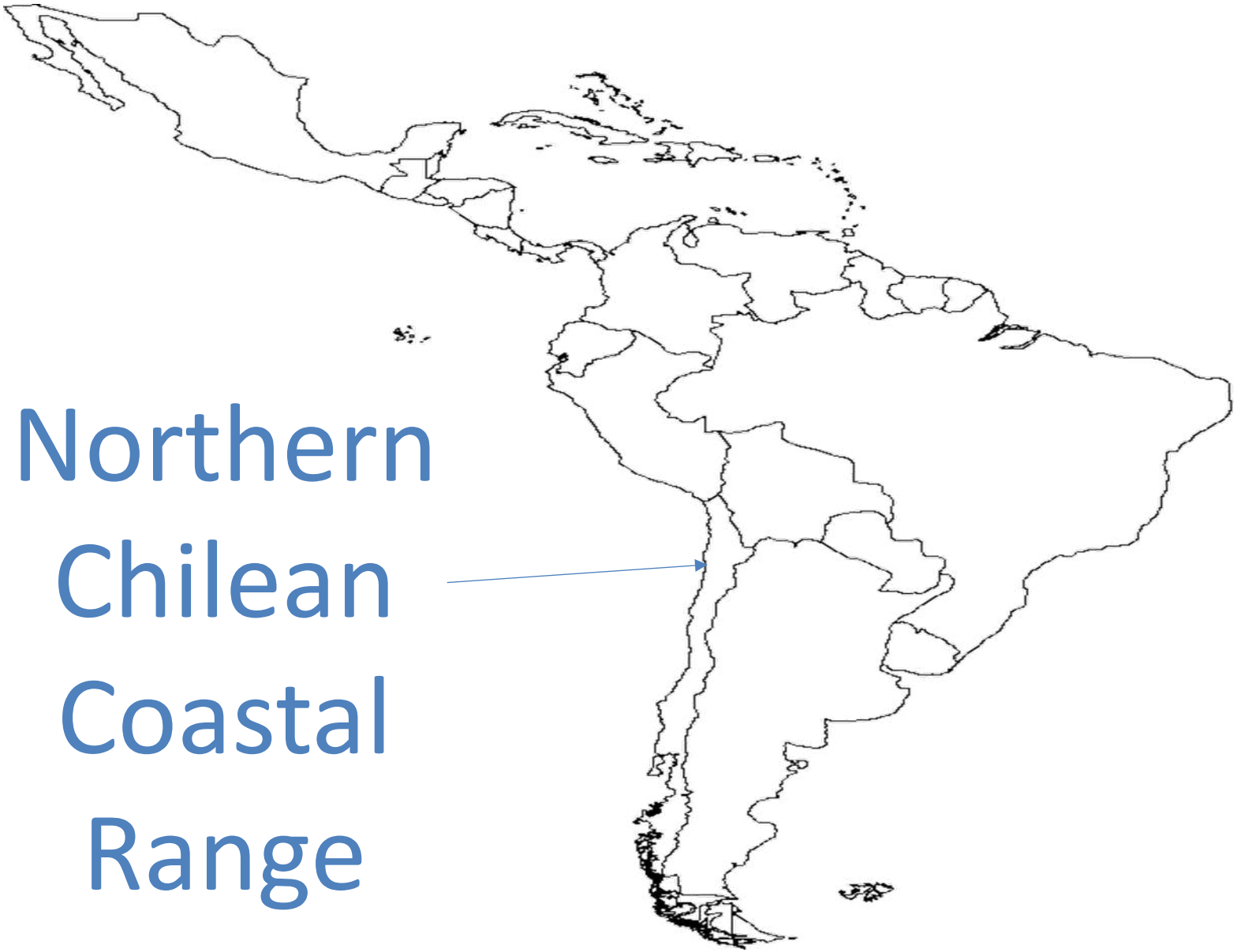

I am located between the Atacama Desert & the Pacific Ocean. I am created by a subduction zone.

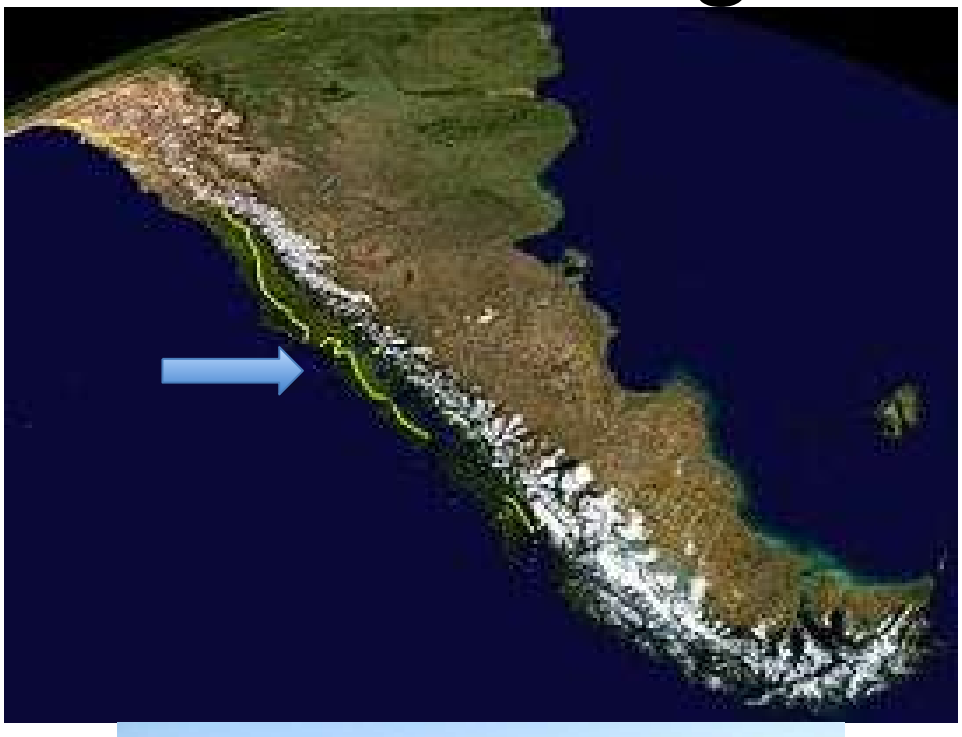

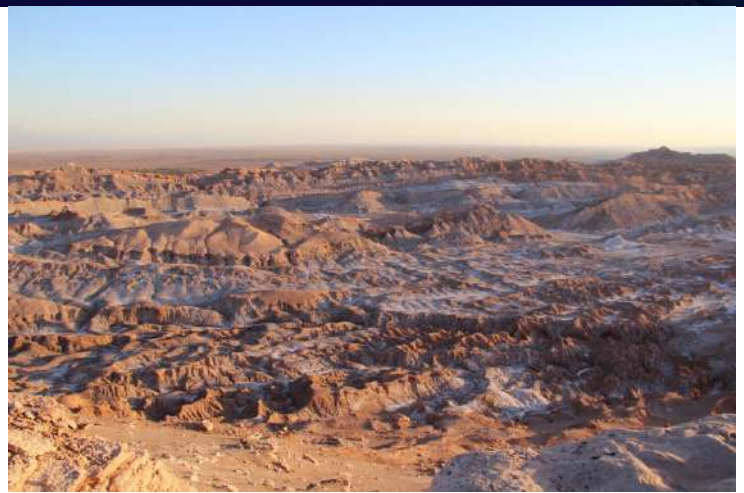

Northern Chilean Coastal Range

Northern Chilean Coastal Range

- Created by the Nazca and Antarctic plates subducting under the South American plates.
- Marked by many active volcanos and earthquakes.
- Barren (very little life)

Warm-Up 1/20/2017

- Write in your agenda.
- Give directions from one location to the other in complete sentences. You must use cardinal and intermediate directions AND give the name of at least one other country or physical feature that will be crossed on your journey.
  - Northern Chilean Range to Andes Mountains
  - Atacama Desert to Panama
  - Haiti to Chile
- Please get out your maps, colored pencils, and notes from the last 2 days.

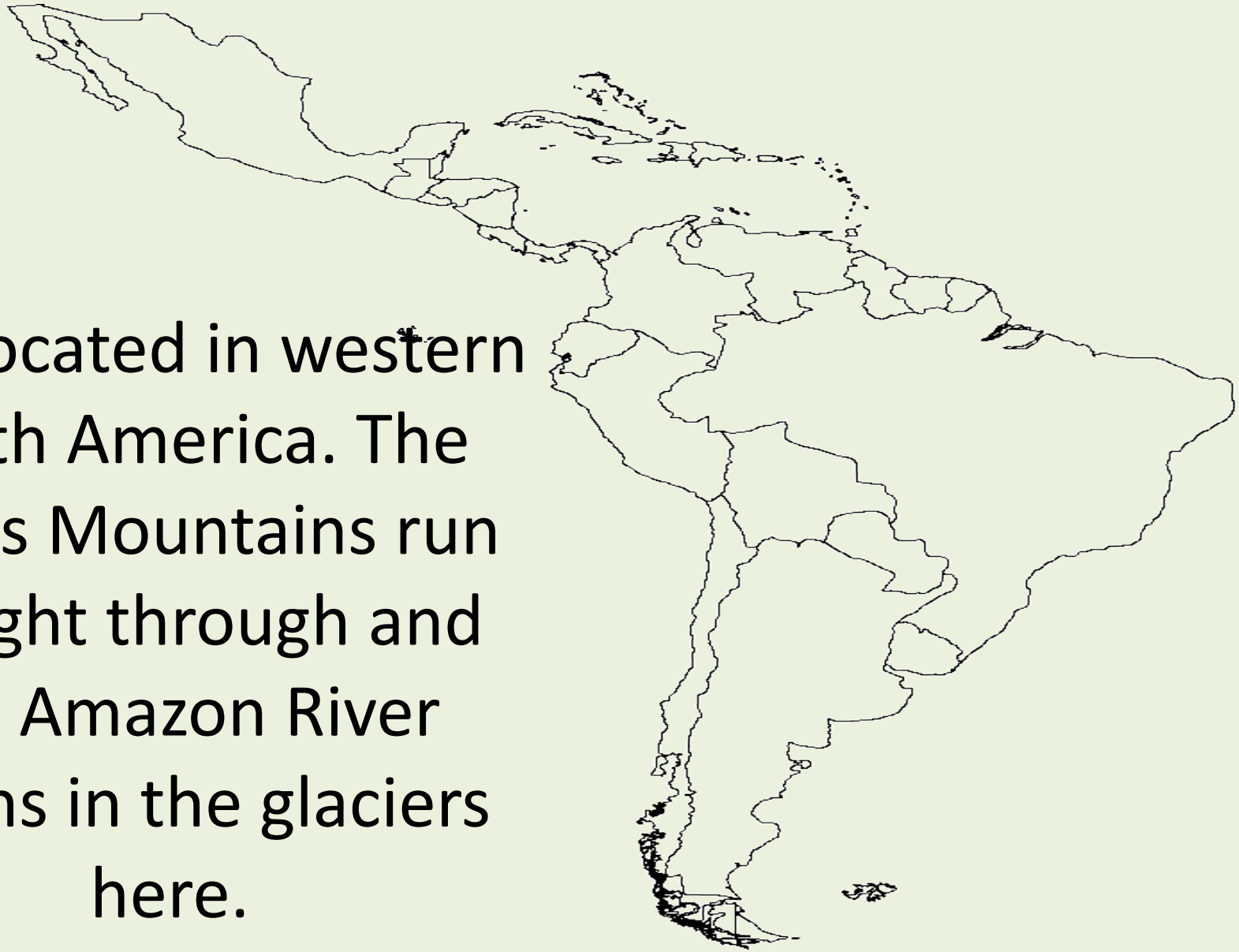

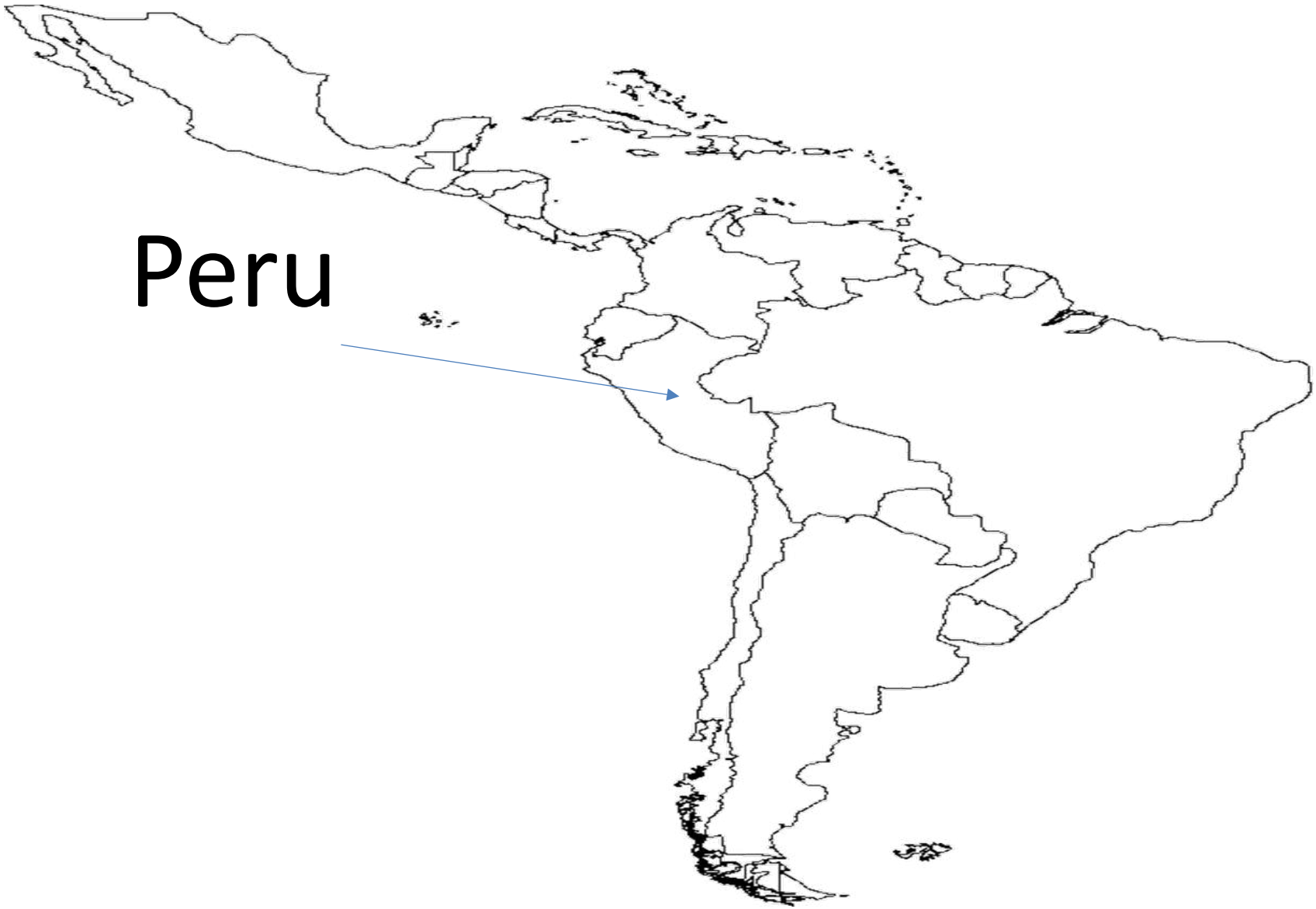

I am located in western South America. The Andes Mountains run straight through and the Amazon River begins in the glaciers here.

Peru

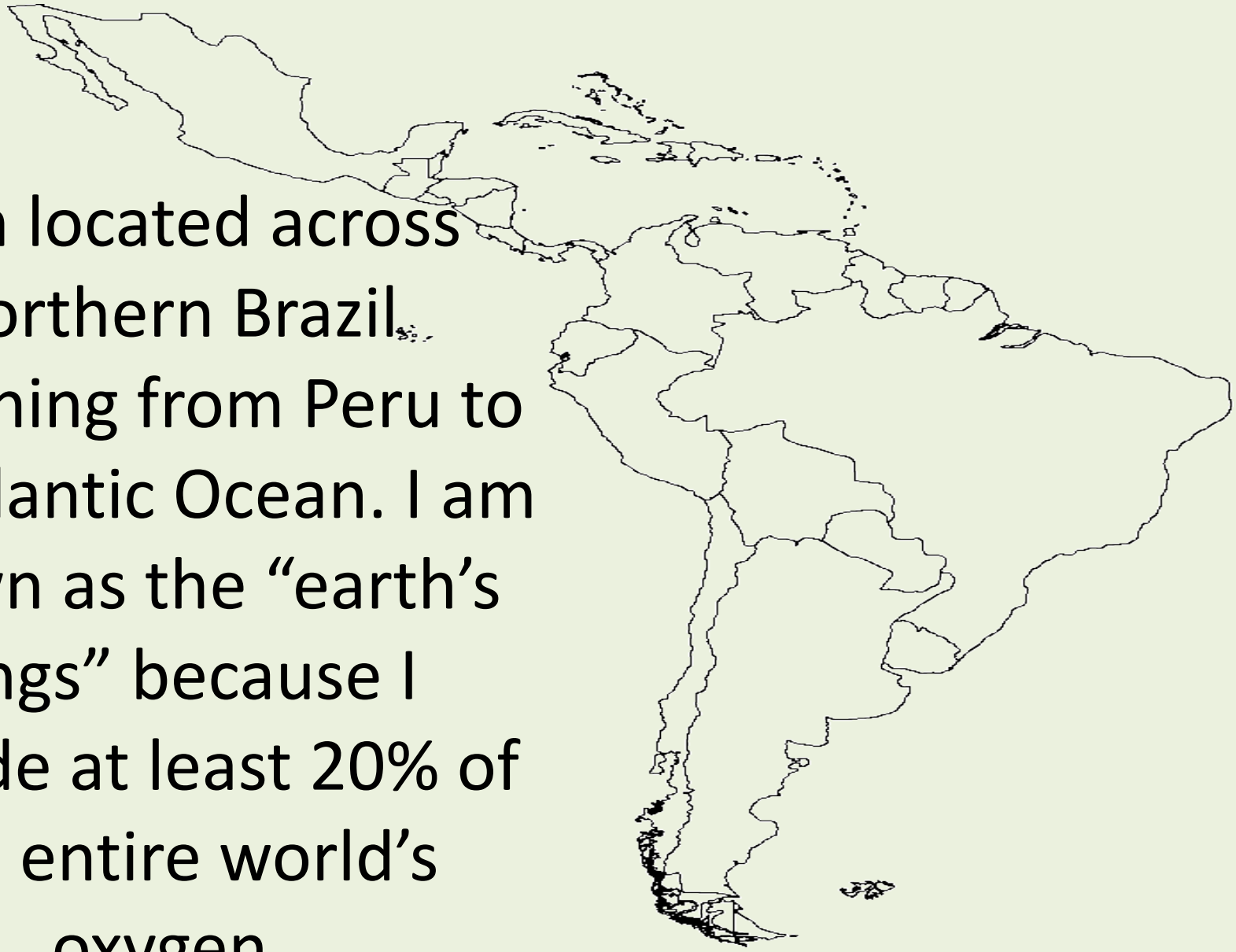

I am located across northern Brazil, stretching from Peru to the Atlantic Ocean. I am known as the “earth’s lungs” because I provide at least 20% of the entire world’s oxygen.

Amazon River

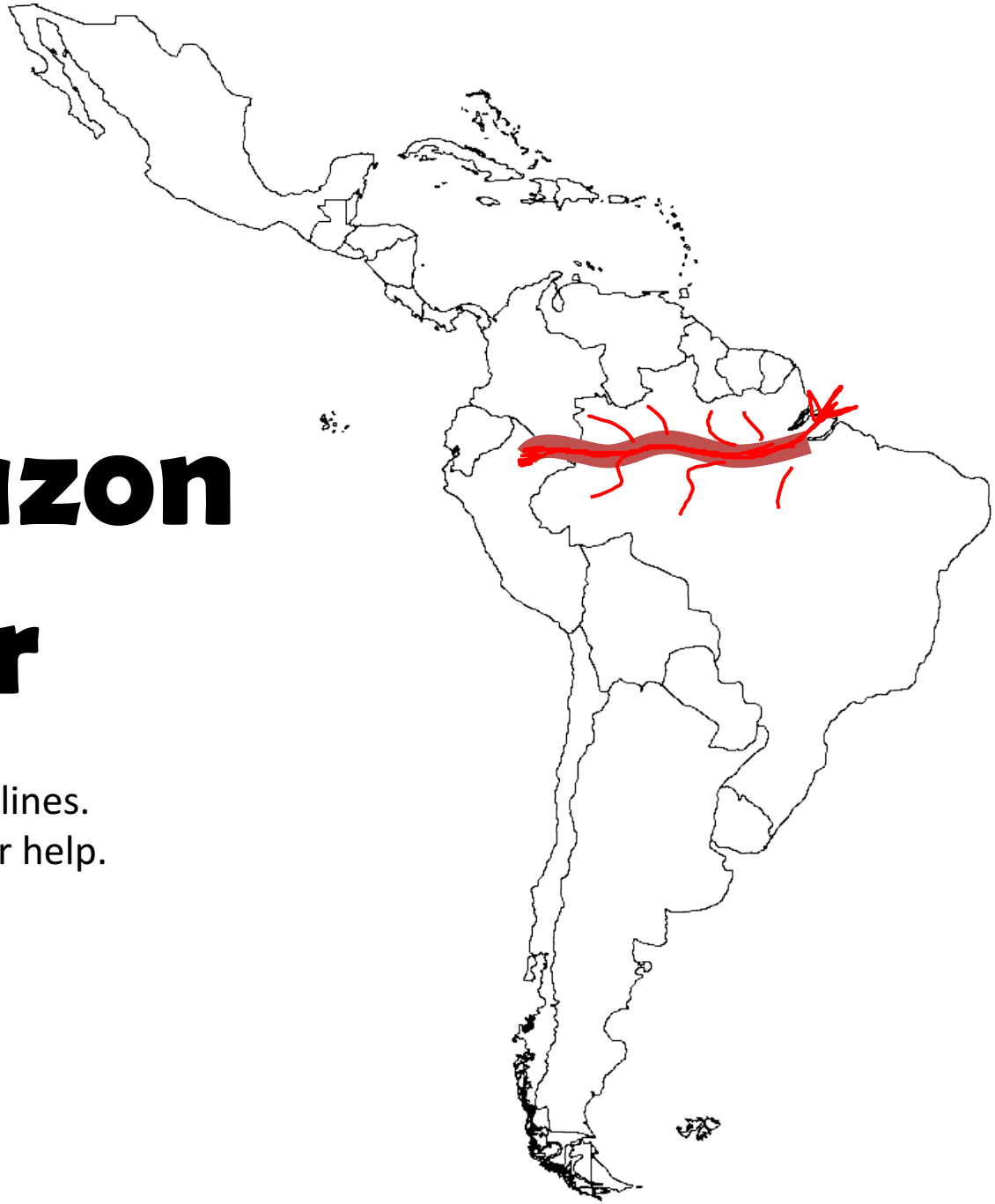

Color in bold blue lines.
See atlas pg. 79 for help.

Amazon Rainforest

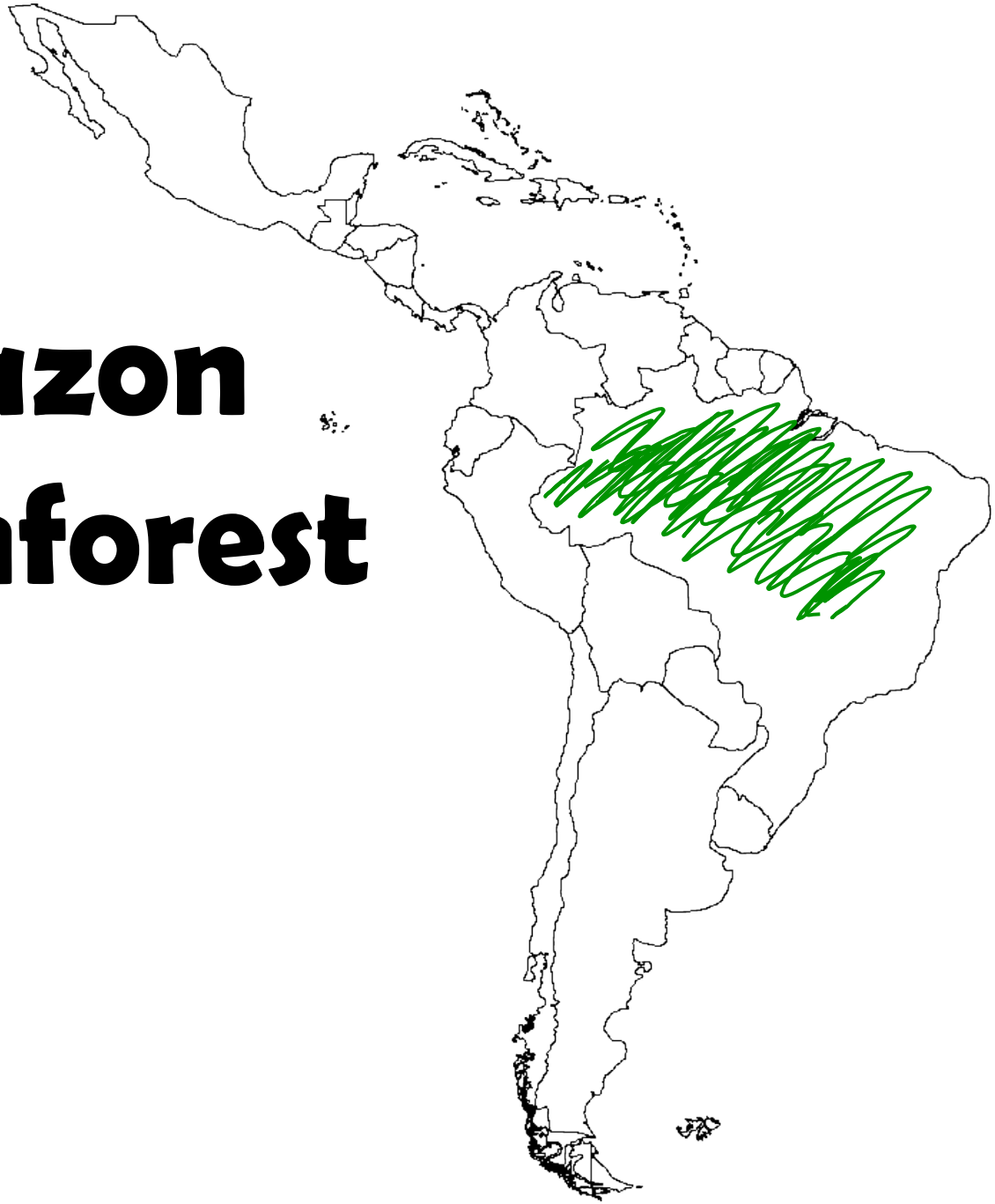

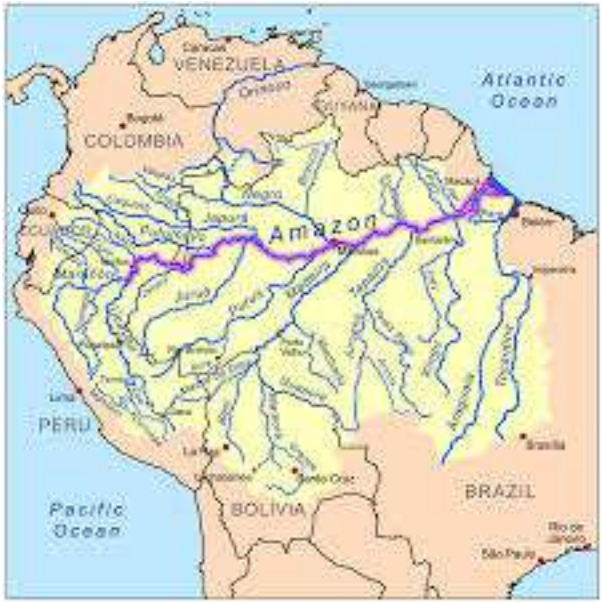

Amazon River & Rainforest

http://www.youtube.com/watch?v=pNJSWlMsQ58

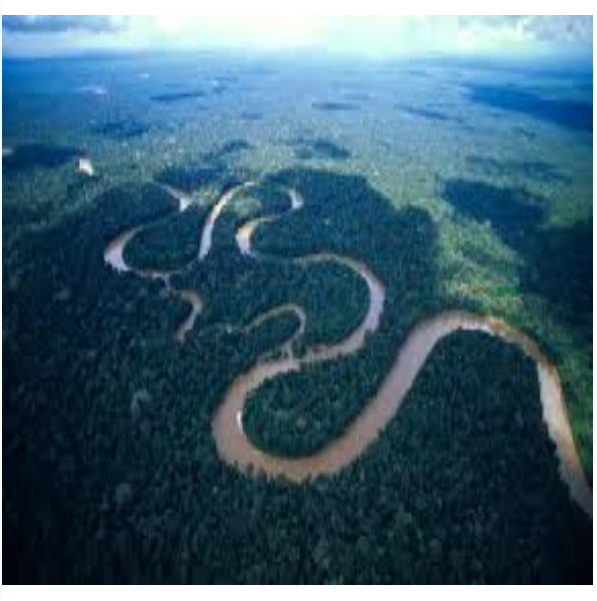

- Starting in the Andes Mountains in Peru, the Amazon River flows east across South America through Brazil to the Atlantic Ocean. ***2nd Longest River in World.

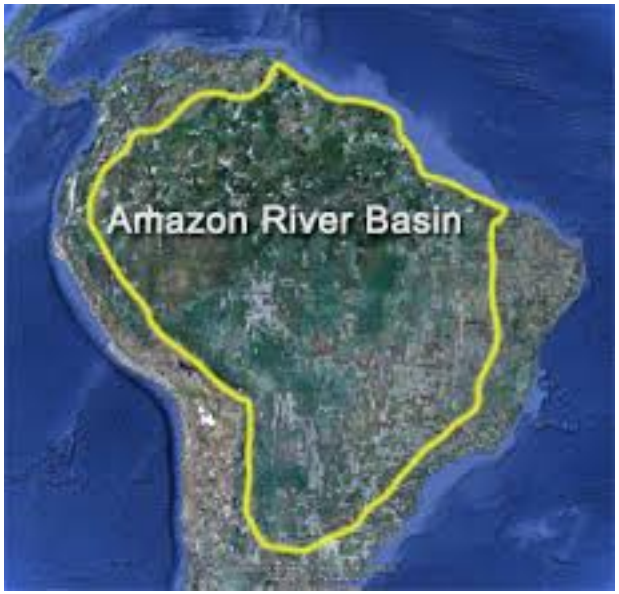

- The world's largest tropical rain forest & 20+% of world's oxygen source.
- is home to the most isolated indigenous tribes in the world. (pure traditional econ.) There are at least 77 un-contacted groups in the region.

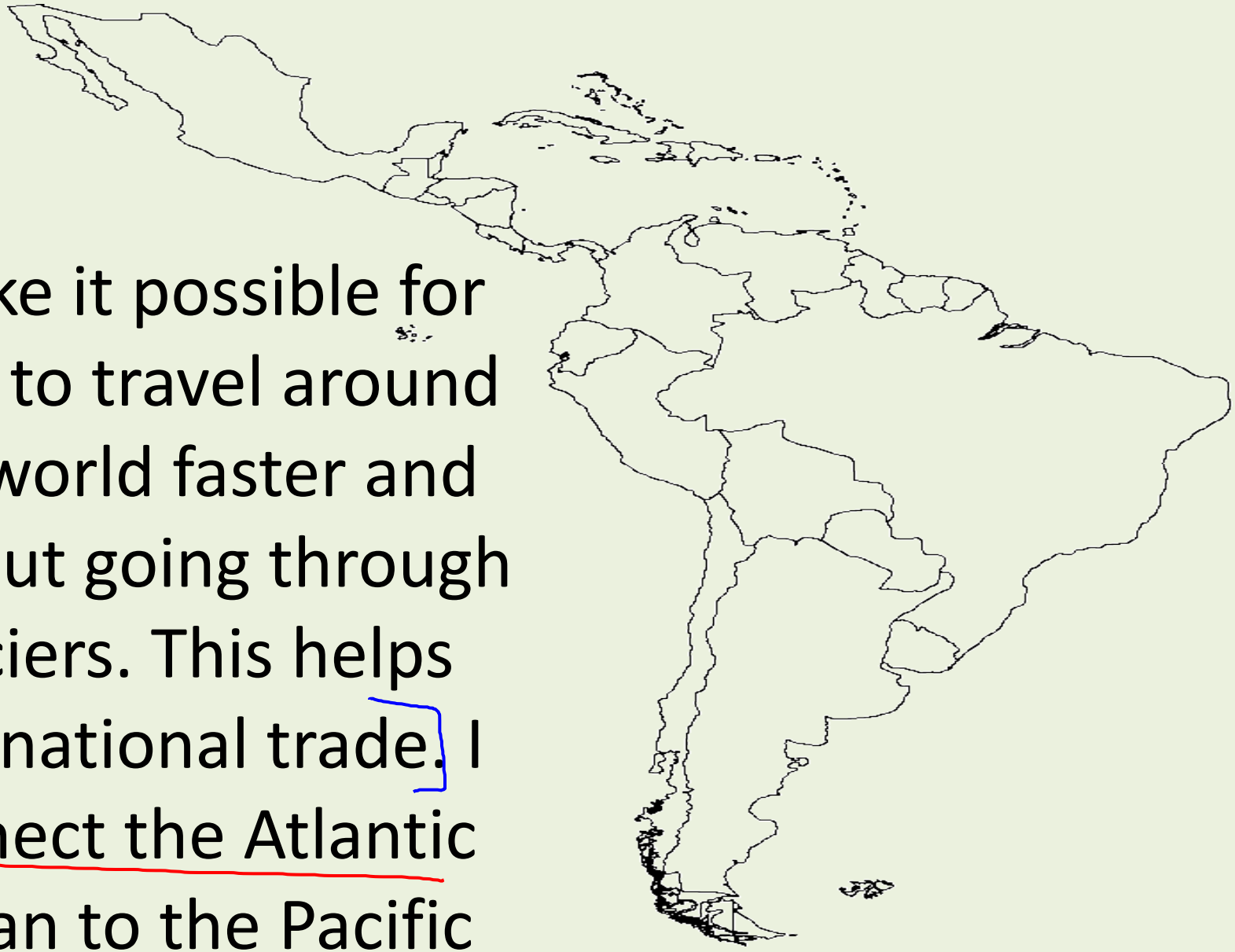

I make it possible for ships to travel around the world faster and without going through glaciers. This helps international trade. I connect the Atlantic Ocean to the Pacific Ocean.

Panama Canal

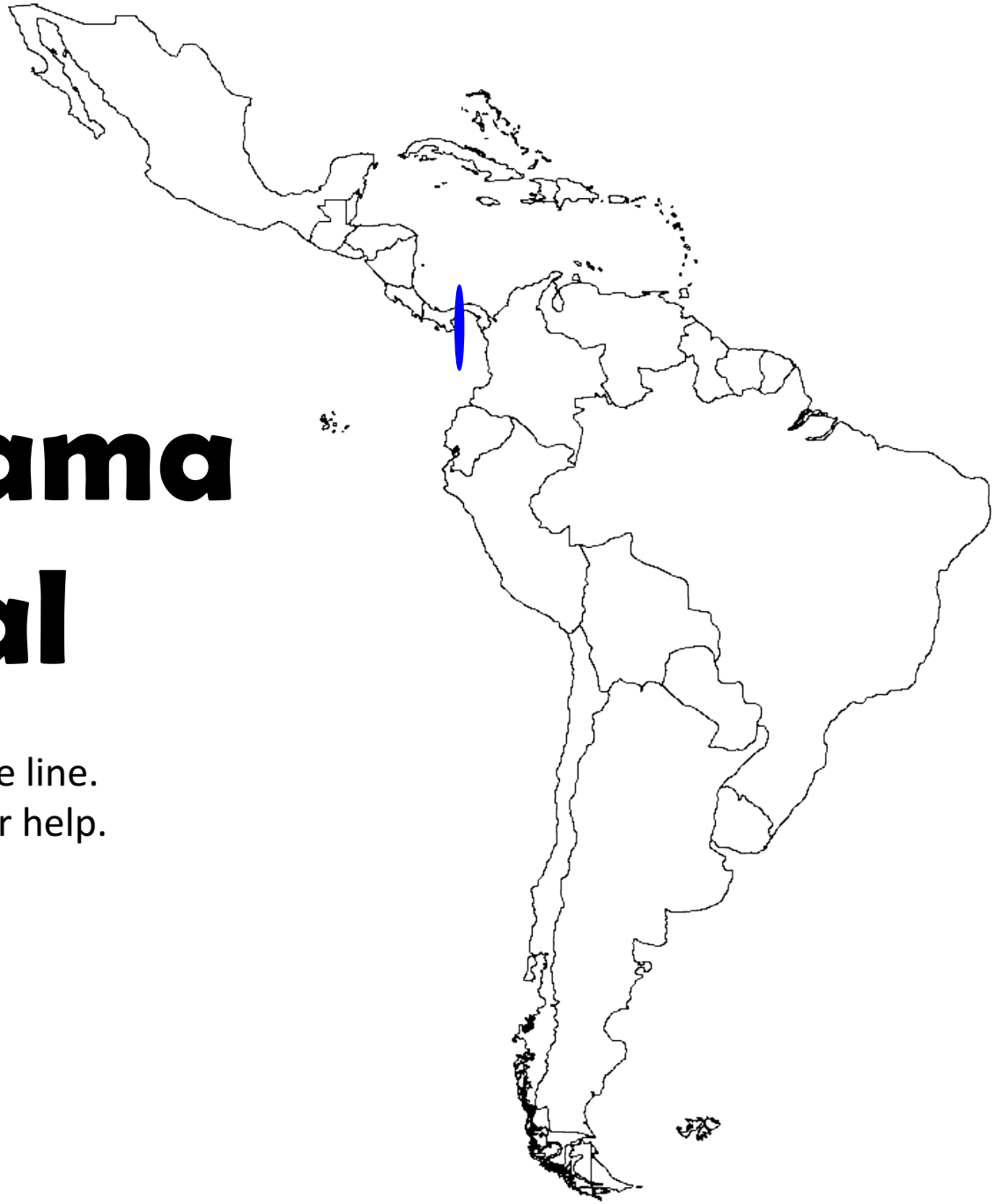

Color a bold purple line.
See atlas pg. 16 for help.

Panama Canal

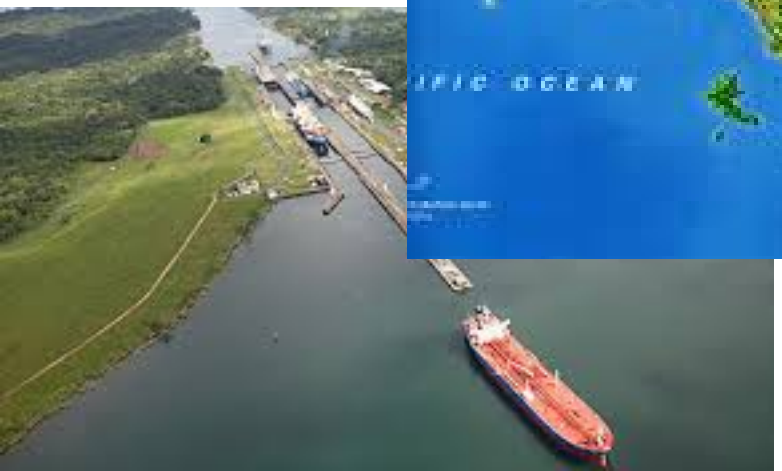

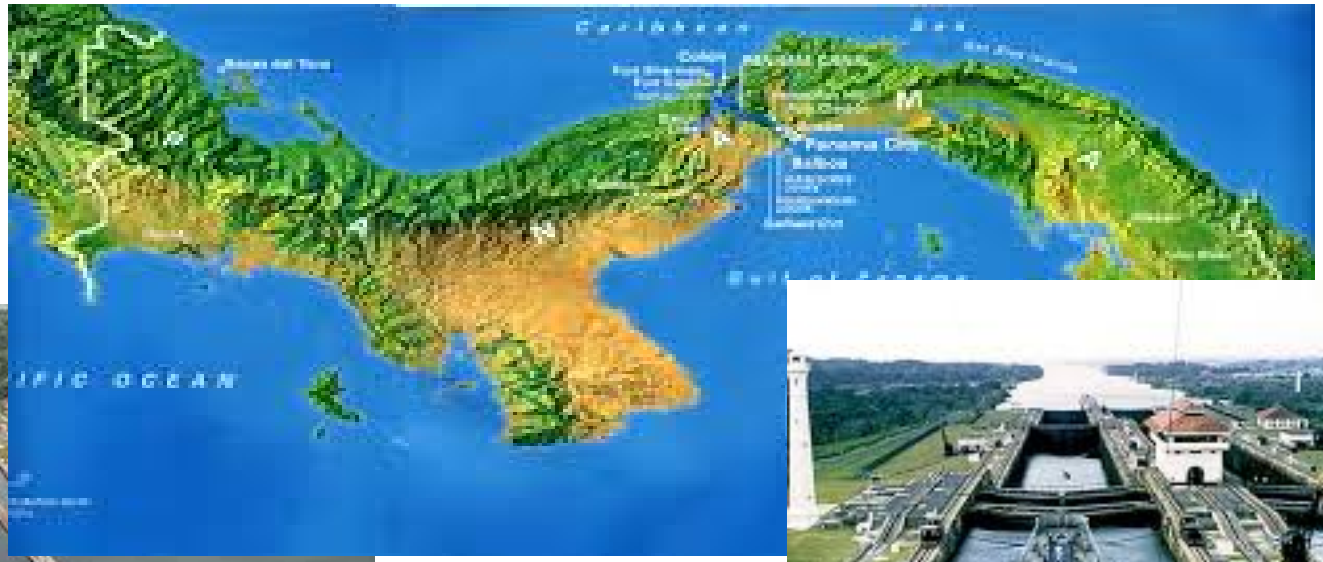

- Located on the Isthmus of Panama, the Panama Canal links the Atlantic and Pacific Oceans.

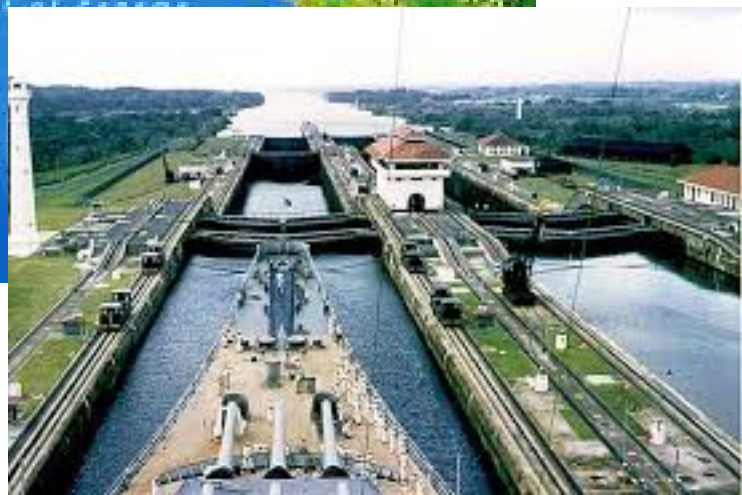

- French started it, USA finished it. Shorter & safer trade route to travel/ circumnavigate (remind yourself of that vocab. word meaning).
- http://www.youtube.com/watch?v=Pv0upmpPw3c brief docum.
- http://www.youtube.com/watch?v=OQQ3EuGL3QI time laspe
- http://www.youtube.com/watch?v=lzJZ6U5kkbo Full Documentary

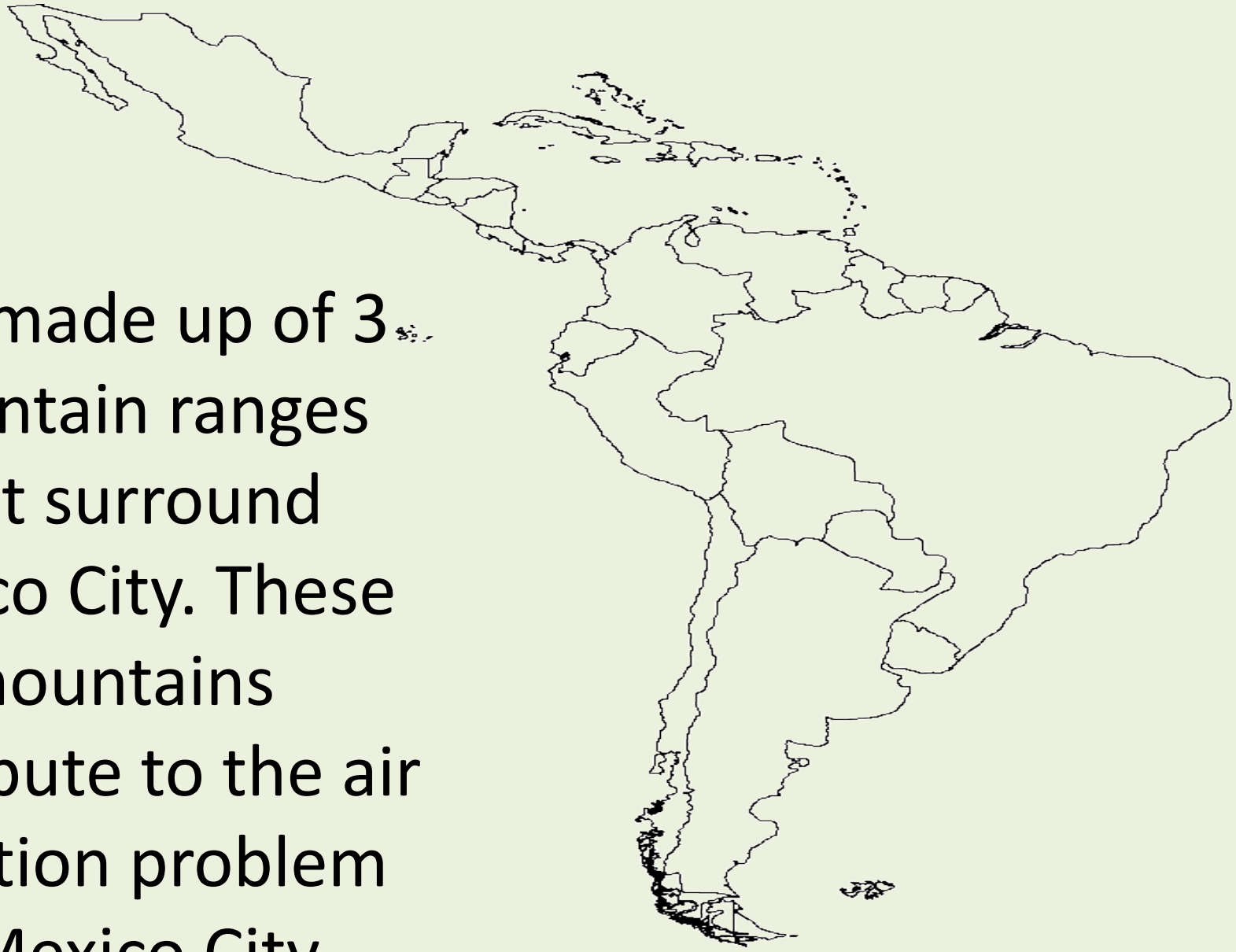

I am made up of 3 mountain ranges that surround Mexico City. These mountains contribute to the air pollution problem in Mexico City.

Sierra Madre Mountains

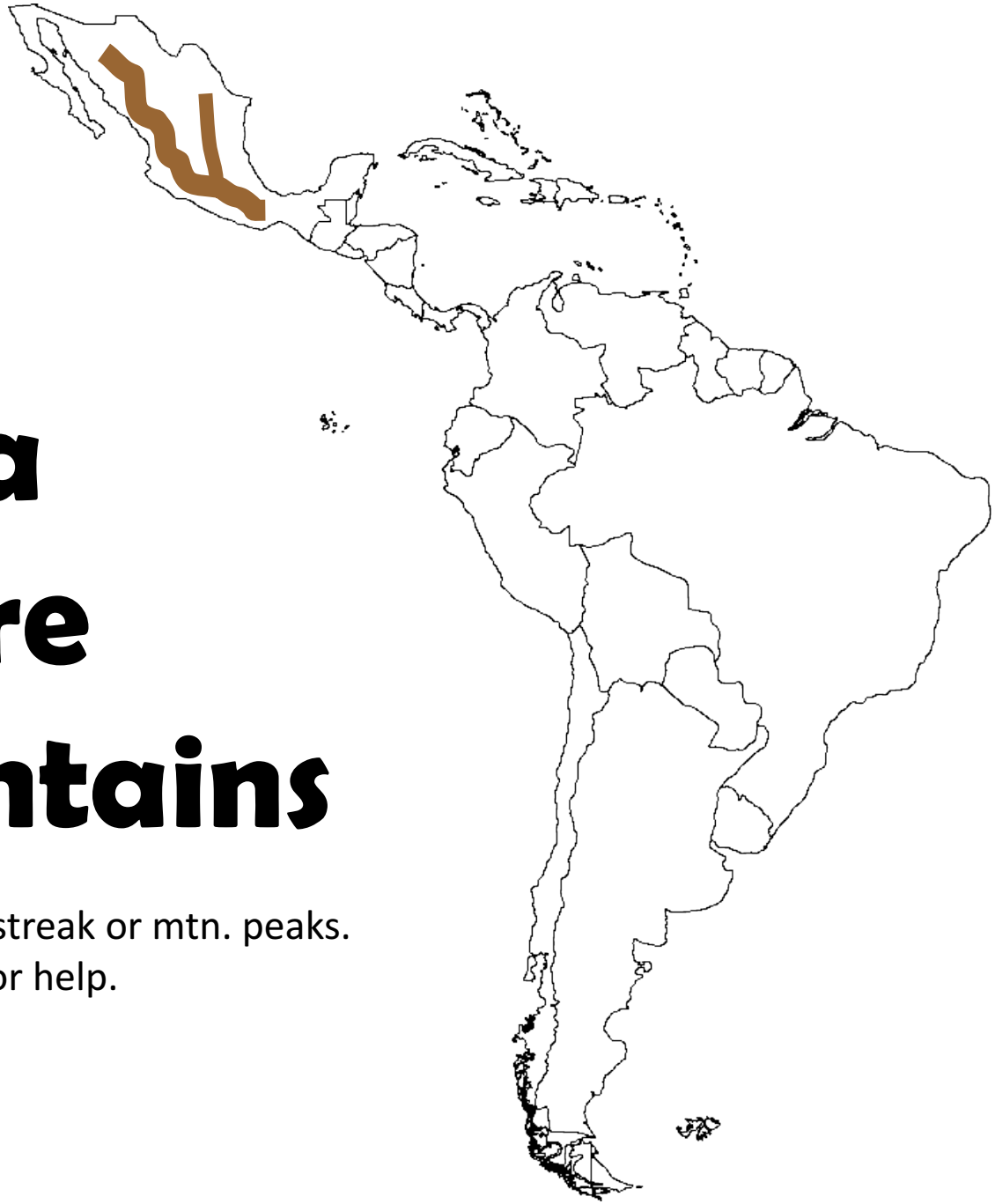

Color in a brown streak or mtn. peaks.
See atlas pg. 77 for help.

Sierra Madre Mountains

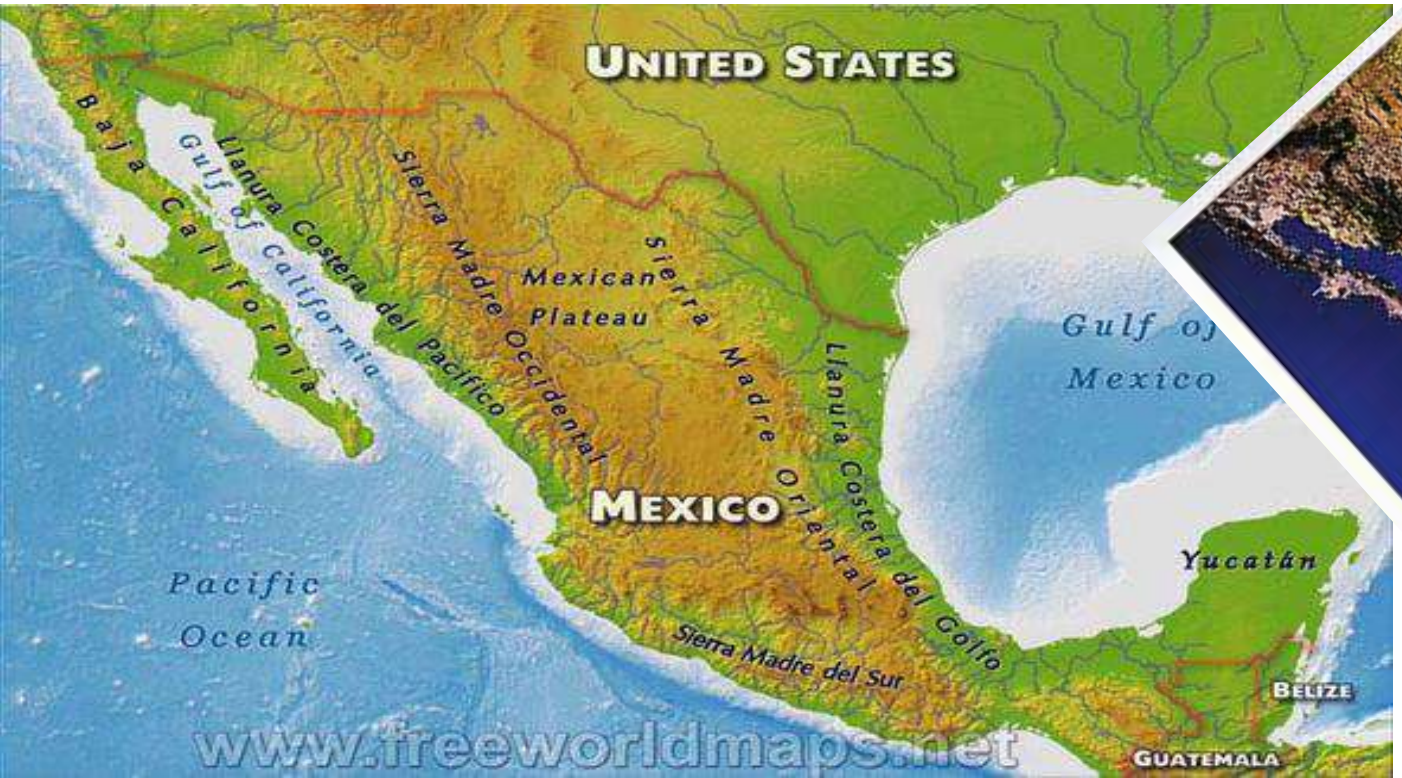

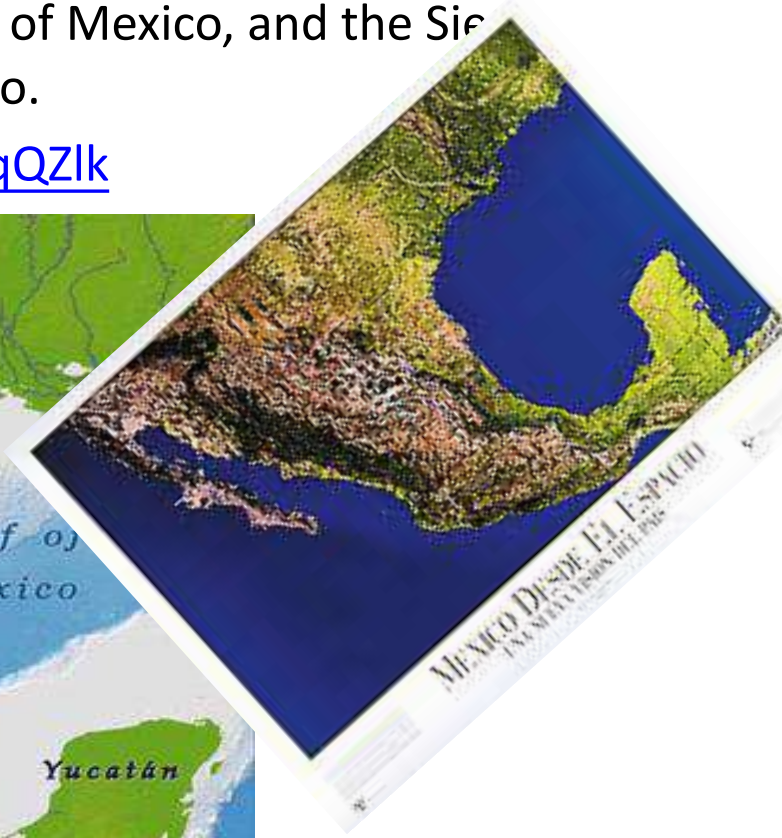

- The Sierra Madre Mountains is the name given to three mountain ranges in Mexico.
- Volcanoes. Mexico city is in the center of all 3.
- They include the Sierra Madre Oriental in the eastern part of Mexico, the Sierra Madre Occidental in the western part of Mexico, and the Sie Madre del Sur in the southern part of Mexico.
- http://www.youtube.com/watch?v=8RbaysqQZlk

Warm-Up 1/23/2017

- Write in your agenda.
- Choose 6 countries or physical features. Write directions from one to another (3 total sets of directions). Write in complete sentences. You must use cardinal and/or intermediate directions and your path must cross at least one other country or physical feature.
- Get your map and notes out and wait quietly for directions.

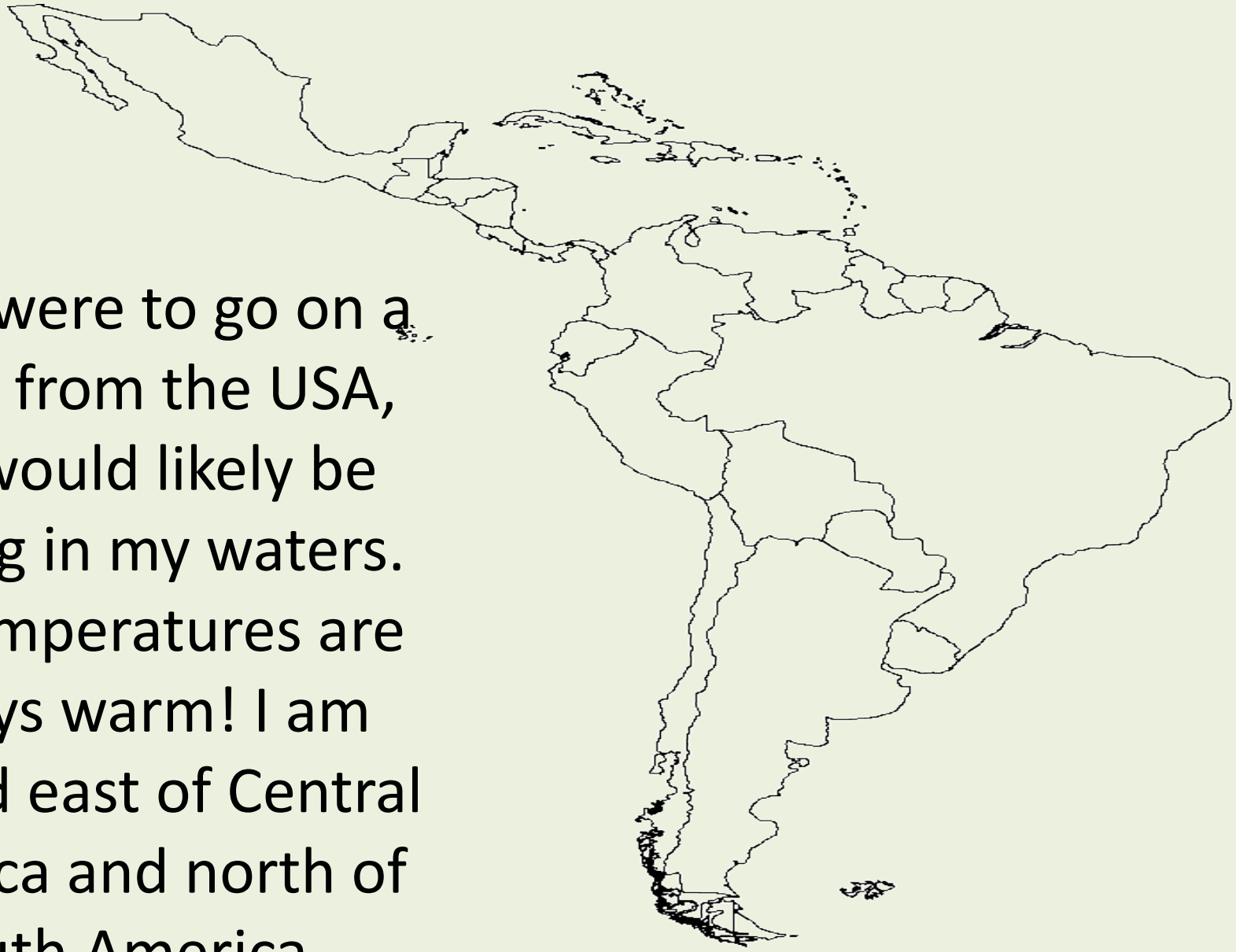

If you were to go on a cruise from the USA, you would likely be touring in my waters. My temperatures are always warm! I am located east of Central America and north of South America.

Caribbean Sea

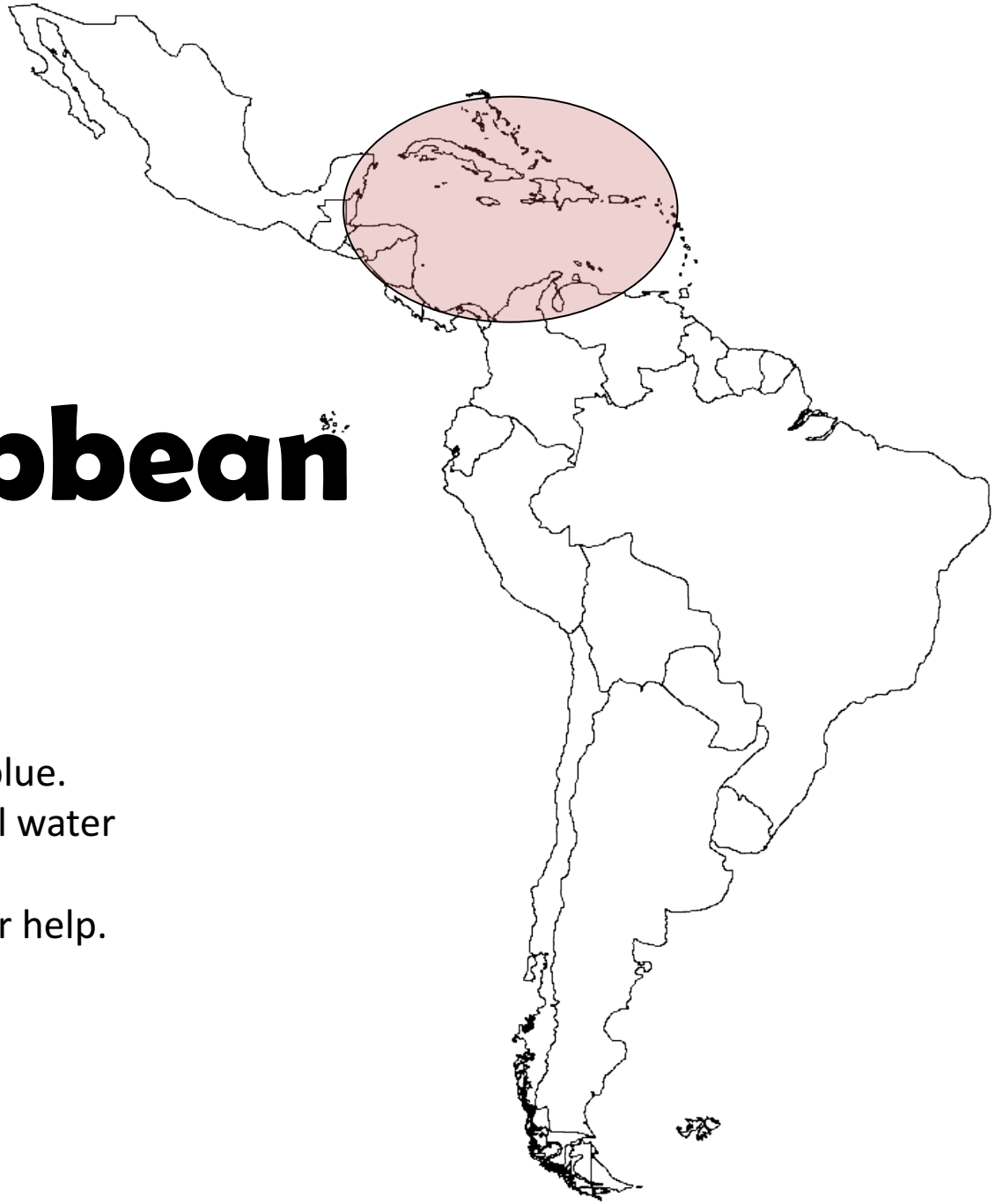

Label the area in blue.
Then later color all water blue.
See atlas pg. 16 for help.

Caribbean Sea

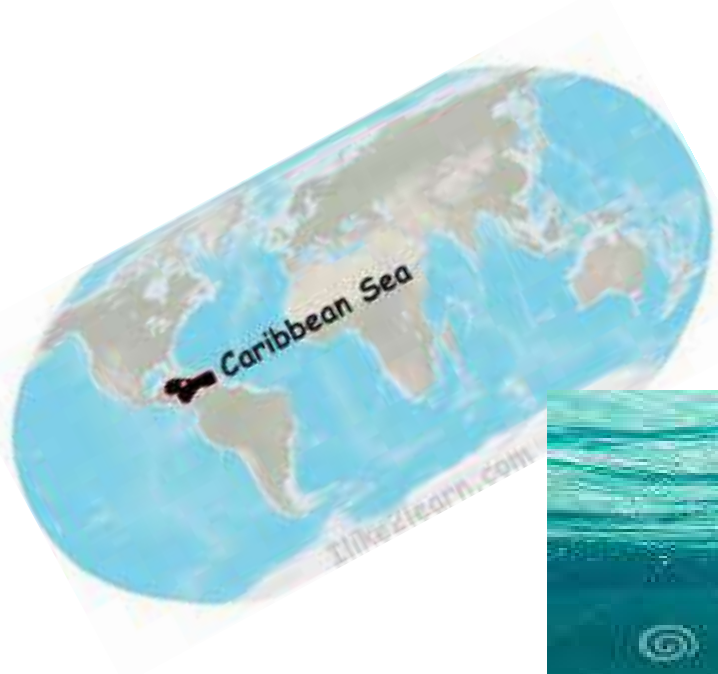

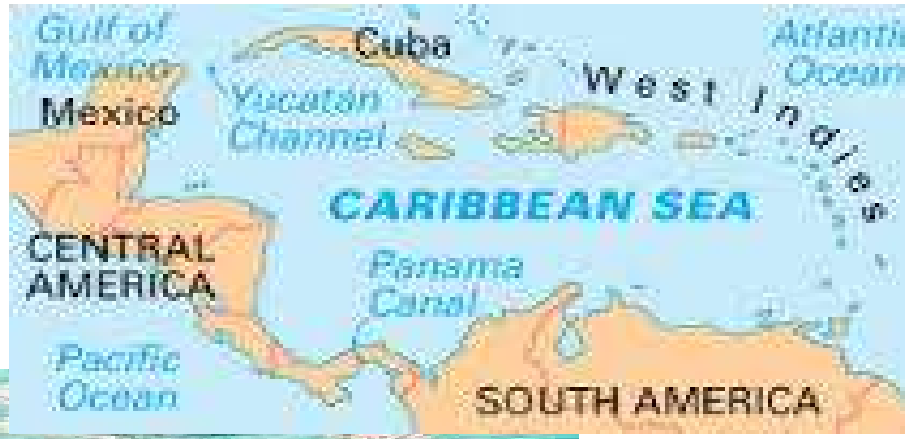

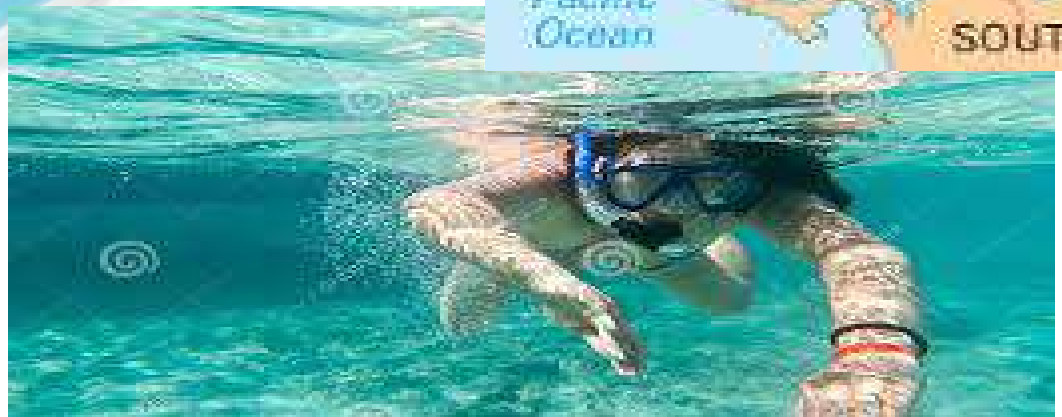

- Located to the north of South America and to the east of Central America, the Caribbean Sea is part of the Atlantic Ocean and contains the islands of the West Indies.
- Tourism& seafood industries. Warm & clear water year round. (Comparable to Mediterranean Sea.) Volcanoes. Hurricanes.
- http://www.youtube.com/watch?v=5XijzS1-seg

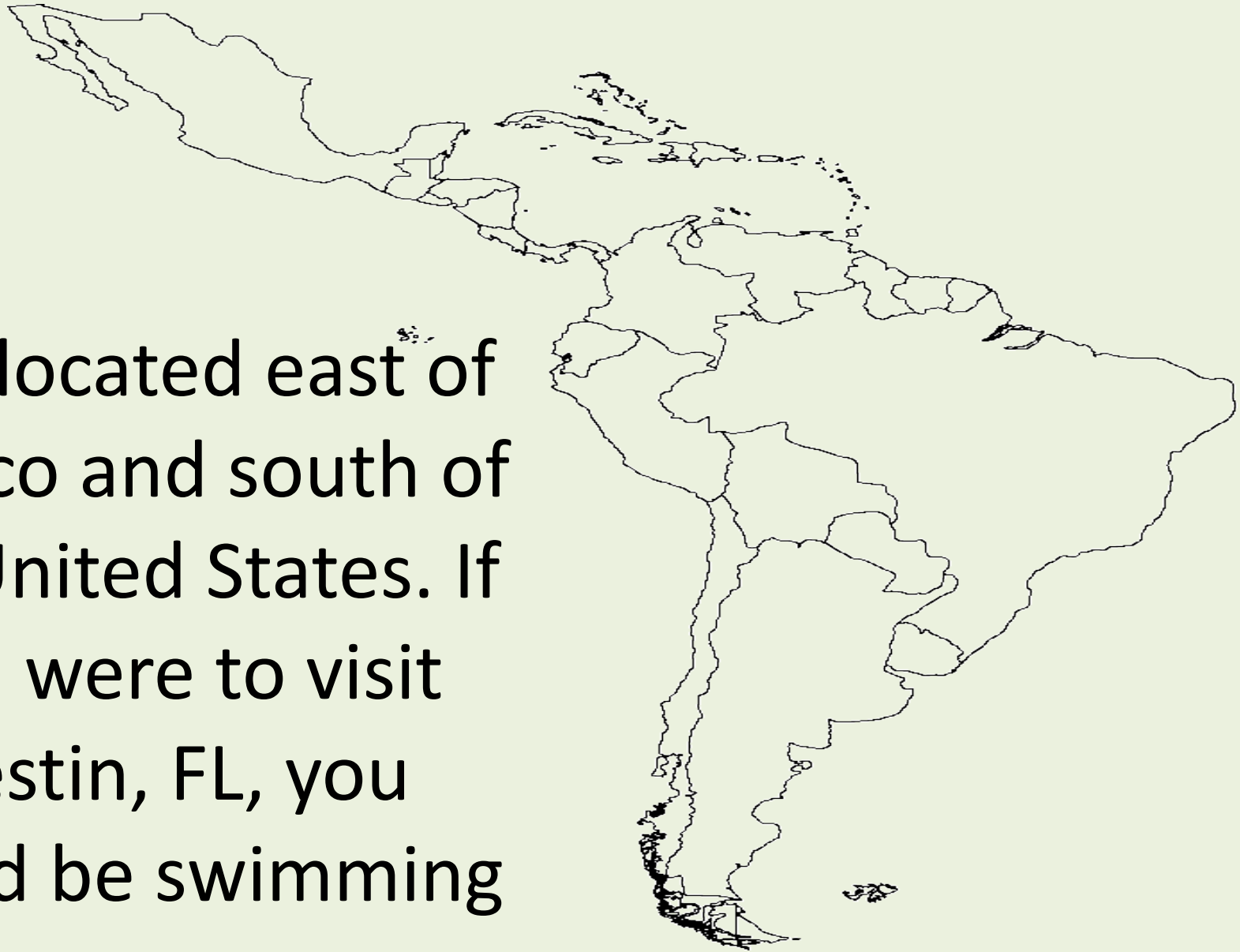

I am located east of Mexico and south of the United States. If you were to visit Destin, FL, you would be swimming in my waters.

Gulf of Mexico

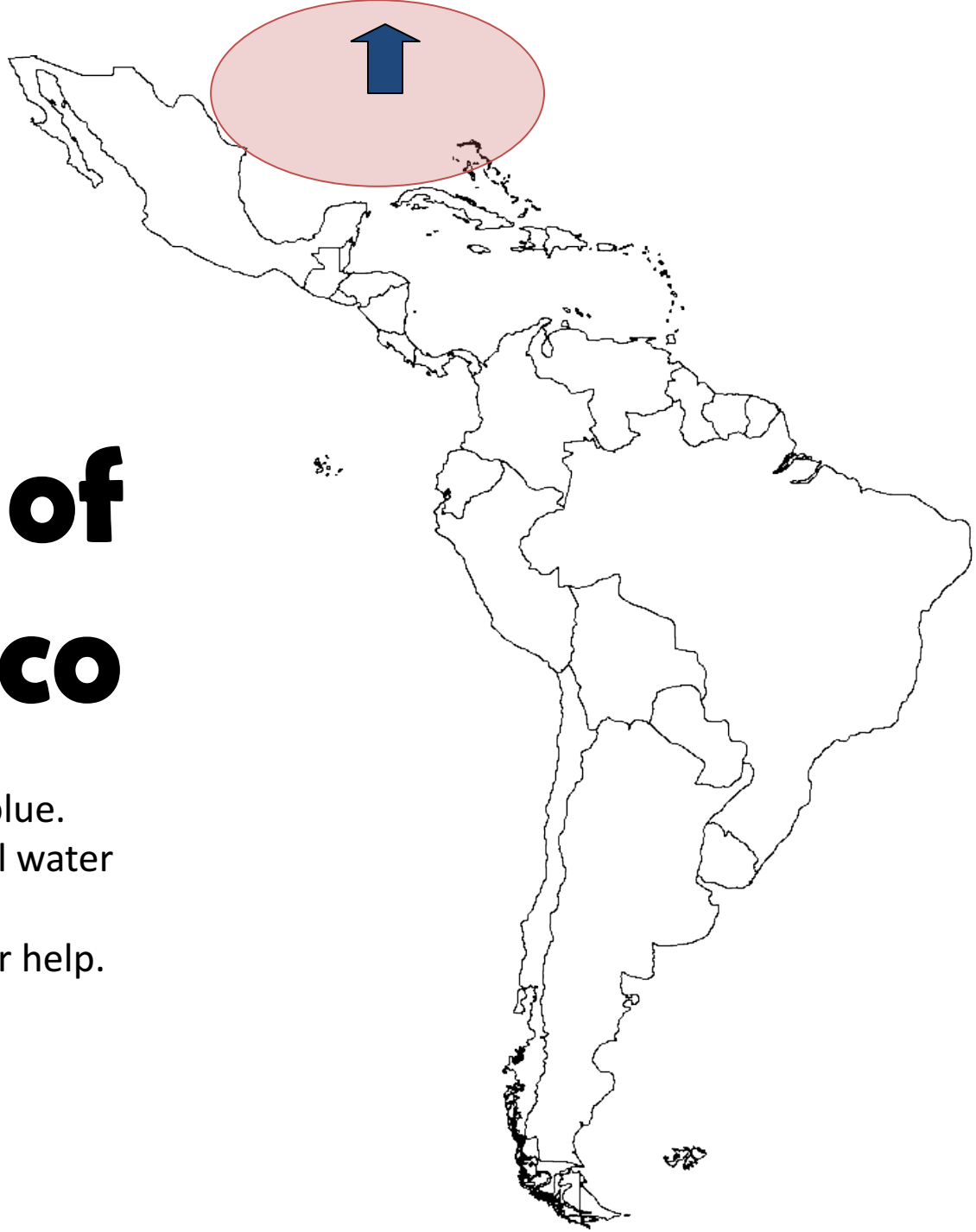

Label the area in blue.
Then later color all water blue.
See atlas pg. 16 for help.

Gulf of Mexico

- Part of the Atlantic Ocean, the Gulf of Mexico is bordered by the United States, Mexico, and Cuba
- Hurricanes. Oil & tourism industries. 1 way in/ out.
- http://www.youtube.com/watch?v=ttC7o3JxsxE

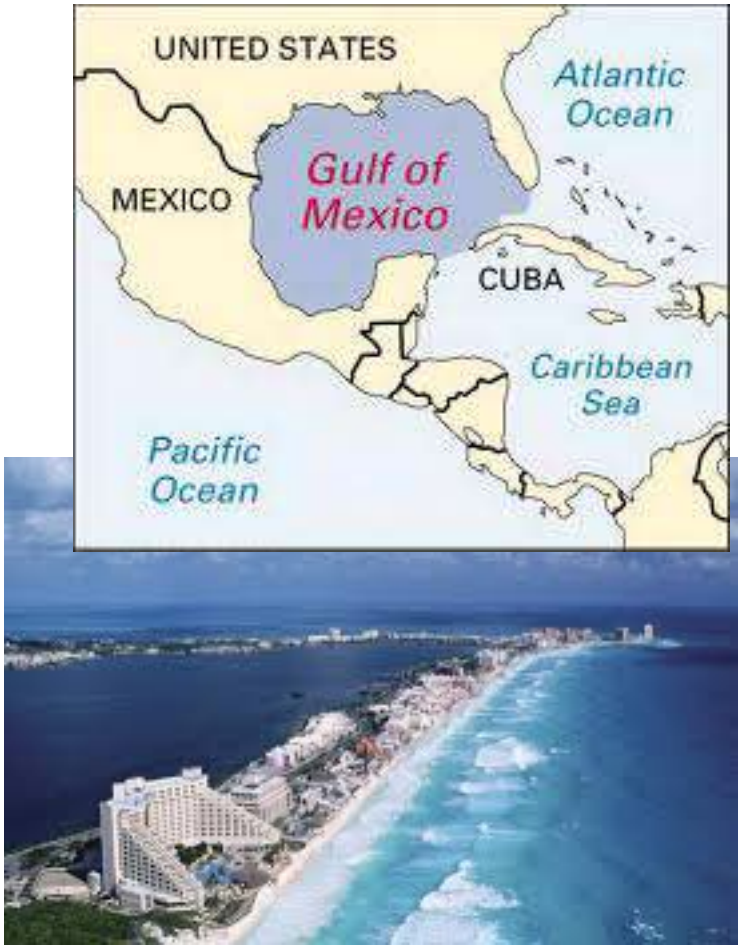

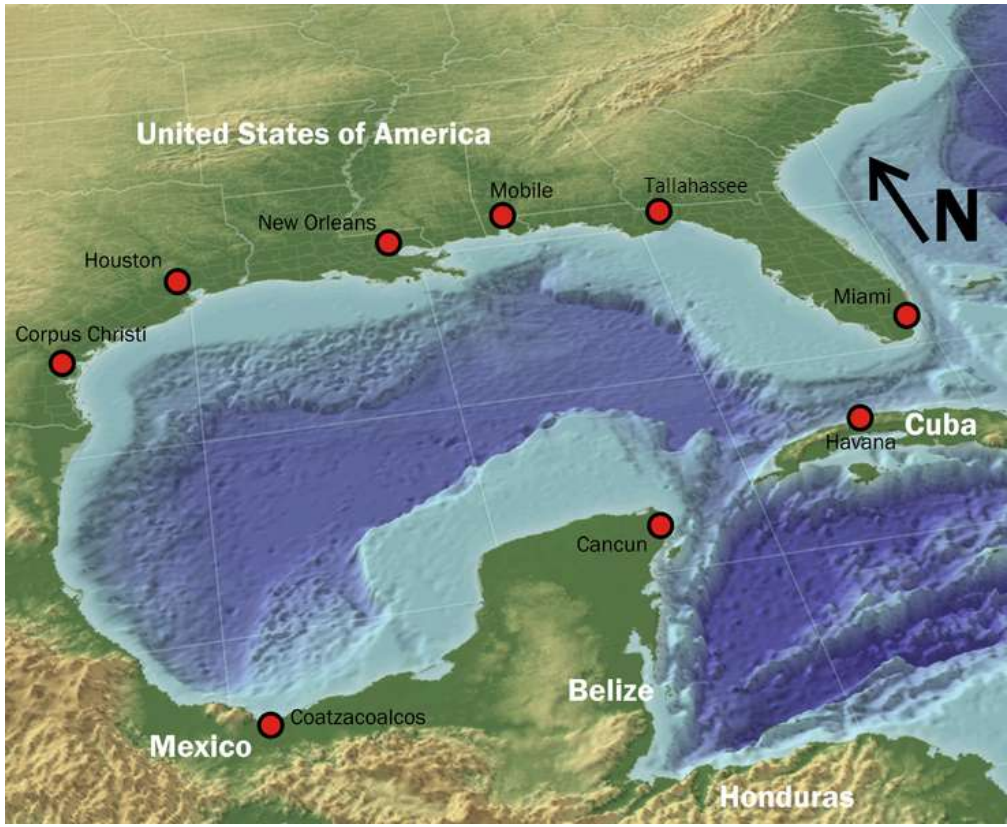

Georgia, in the eastern USA, touches this large ocean.

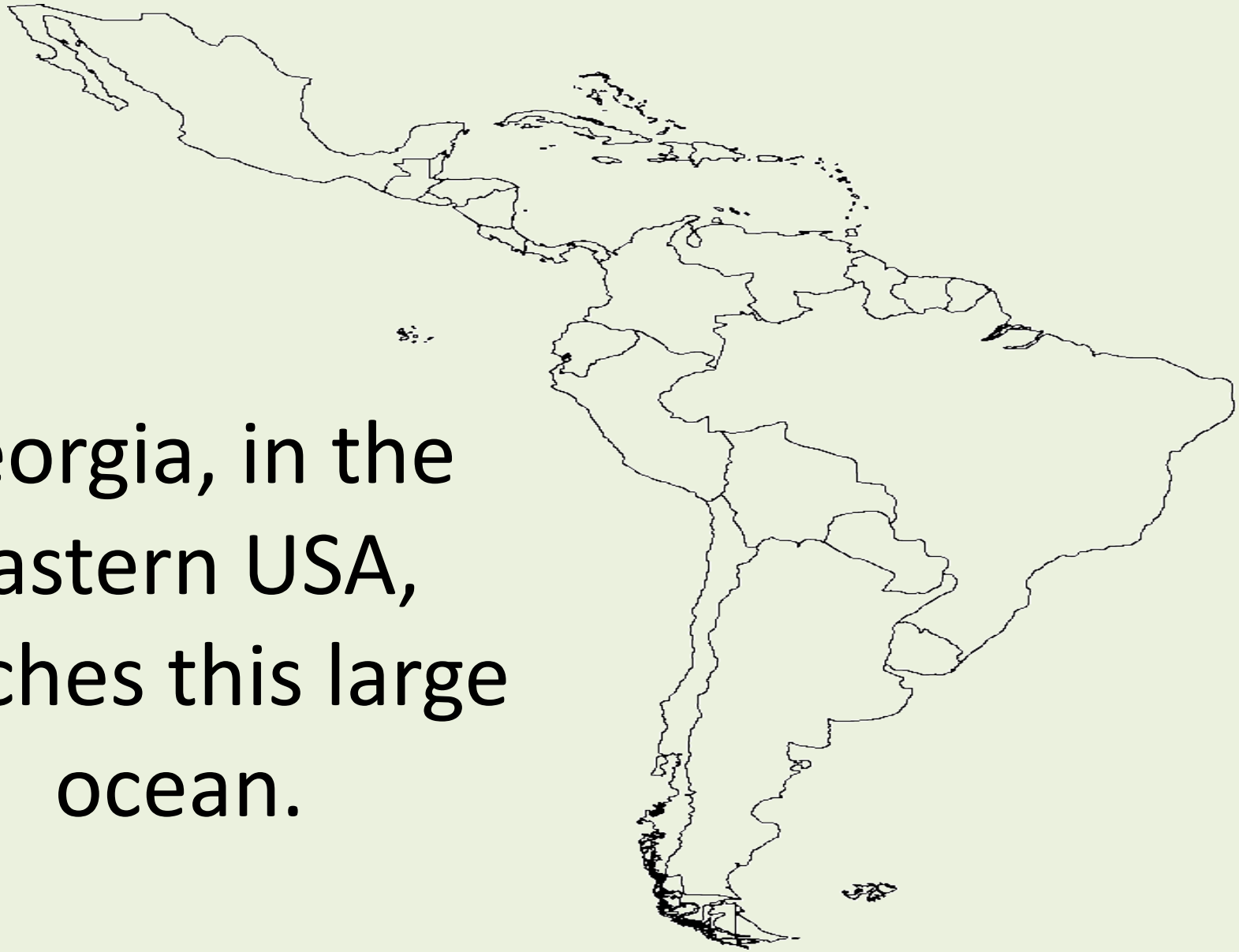

Atlantic Ocean

Label the area in blue.
Then later color all water blue.
See atlas pg. 16 for help.

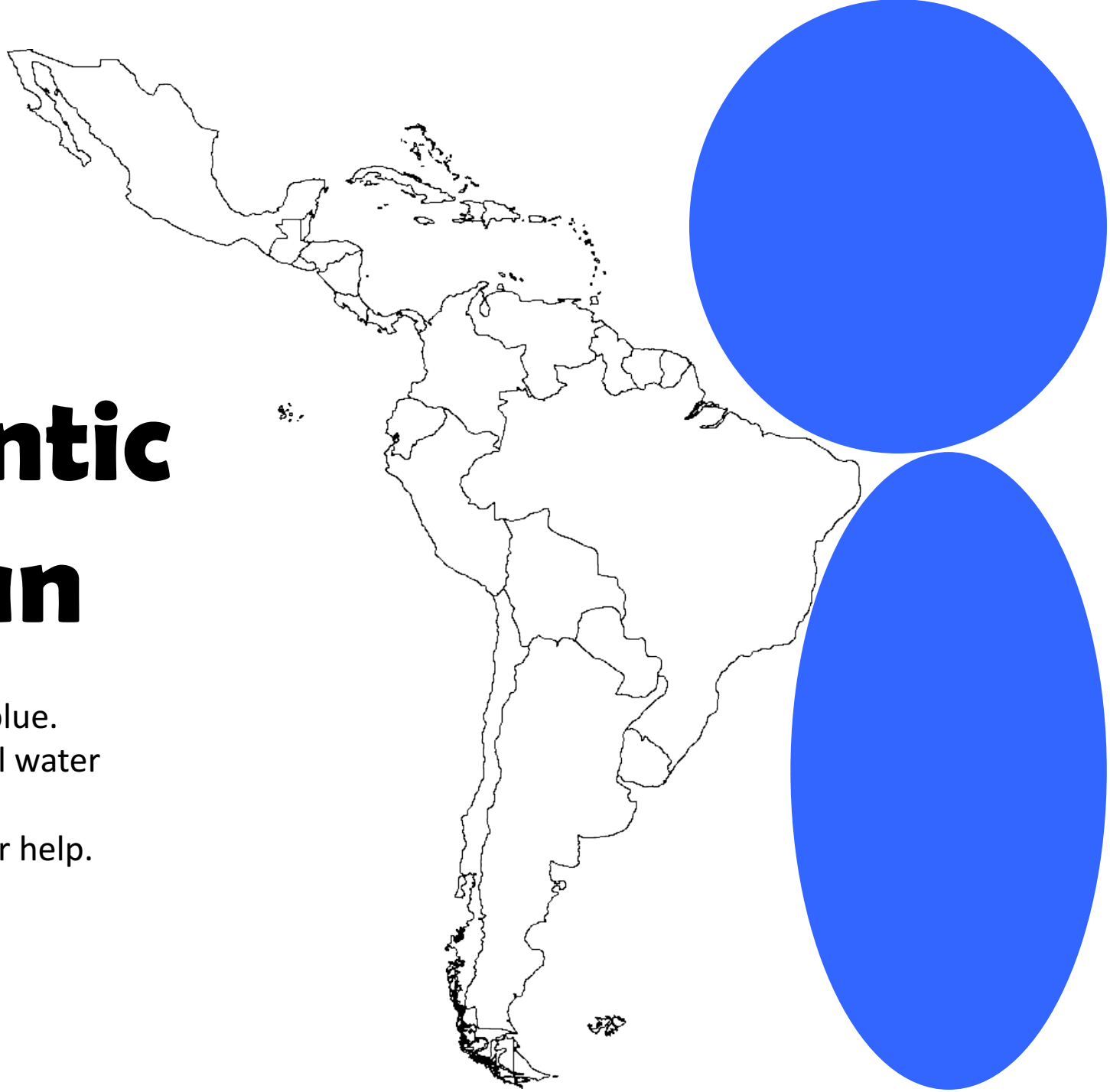

Surfers in California, in the western USA, would surf in this.

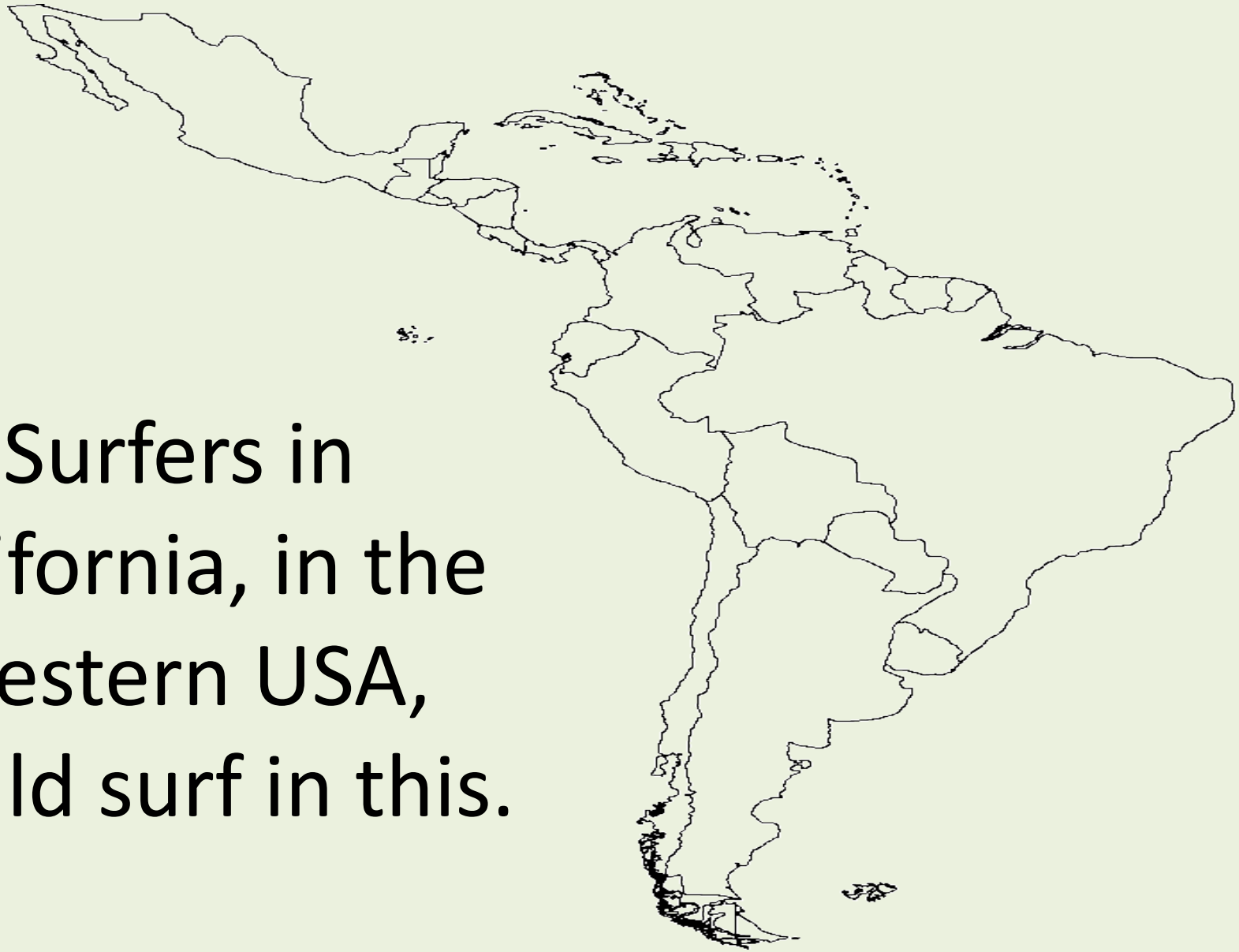

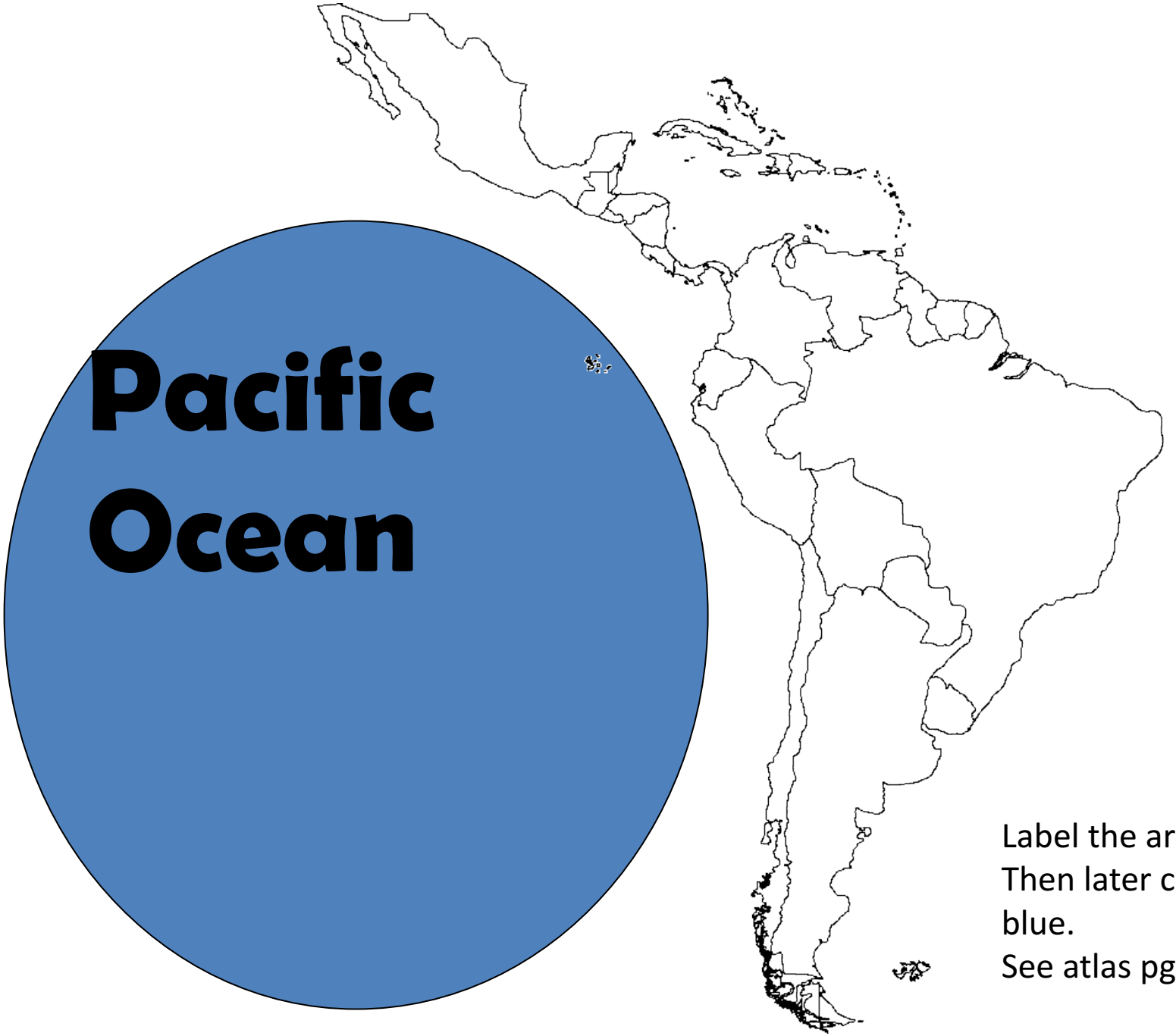

Label the area in blue.
Then later color all water blue.
See atlas pg. 16 for help.

Pacific Ocean

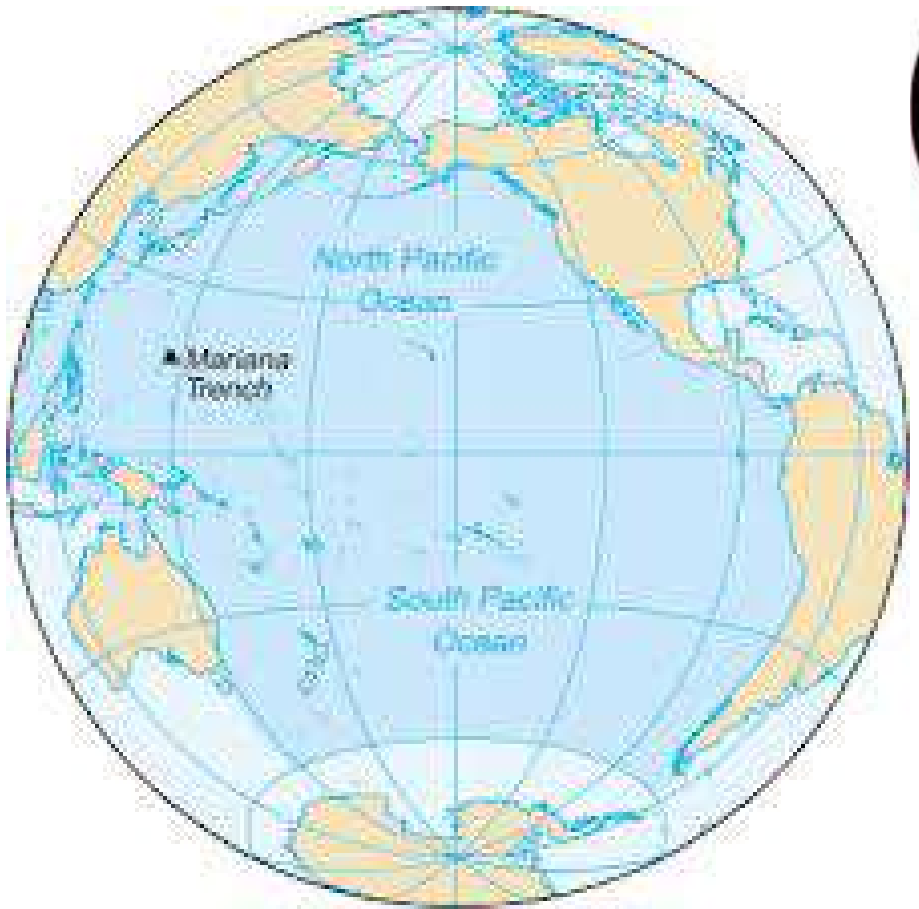

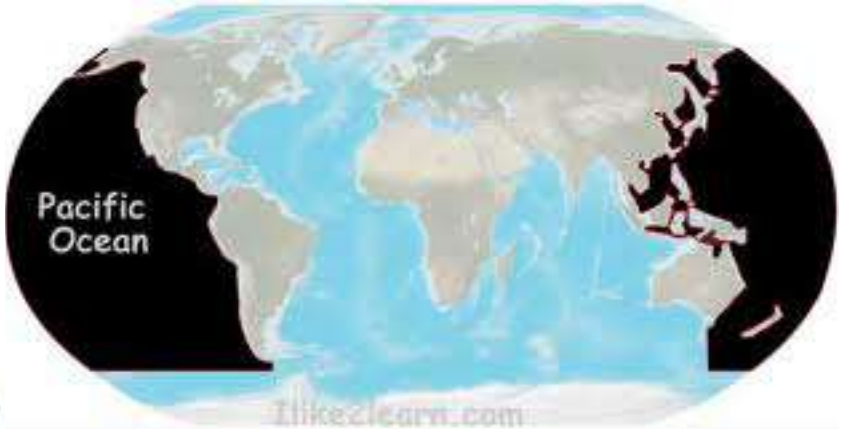

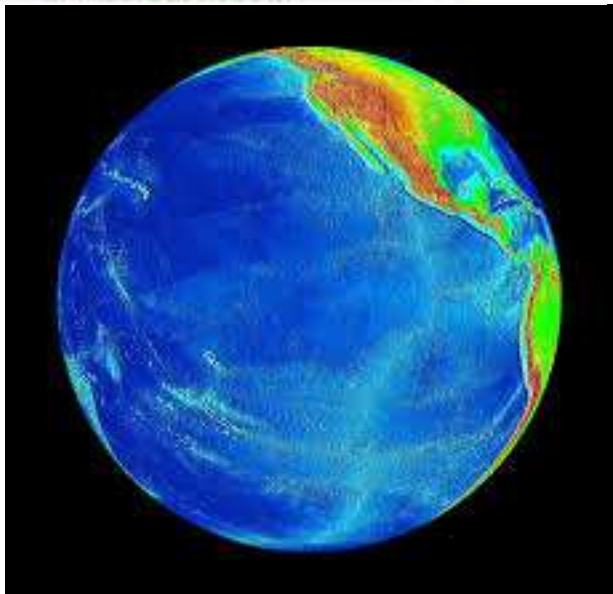

- The world's largest ocean, the Pacific Ocean is located to the west of North and South America.

Media Resources to study Latin America's Land & Resources

- Discovery Education/ United Streaming 24min
  - On Youtube instead of DES above:
    - World Geog. (15min)
- Overview of LA's Geography 17min
- NatGeo Extreme SA
- NatGeo Wild Wealth (natural resources)
- Memorize locations of countries ~4min (*Extras included)