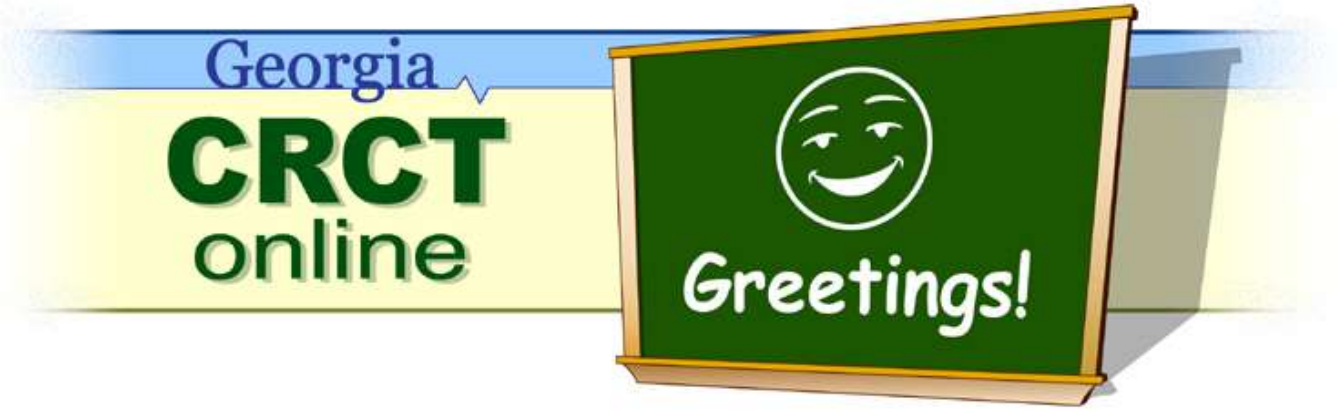

First Grade Math Quiz 3

First Grade Mathematics
Quiz

Gloria Phelps

Name: _____ Date: _____

Instructions:

Copyright ©2000-2002 Measured Progress, All Rights Reserved

Name: _____ **Quiz:** **First Grade Math Quiz 3**

Date: _____ **Teacher:** **Gloria Phelps**

1.

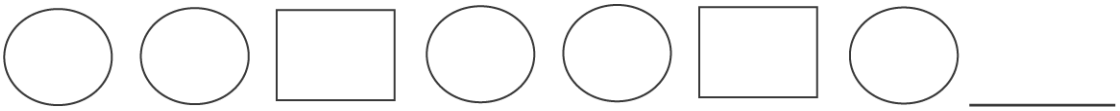

What comes next in this pattern?

A. 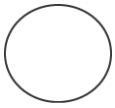

B. 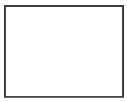

C. 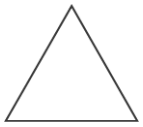

2.

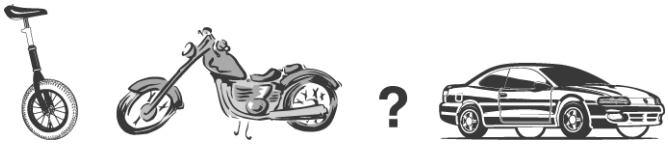

Look at the pattern below.

Which belongs in the pattern?

A. 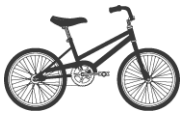

B. 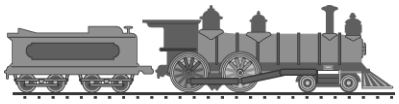

C. 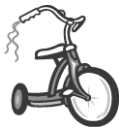

Name: _____ **Quiz:** **First Grade Math Quiz 3**

Date: _____ **Teacher:** **Gloria Phelps**

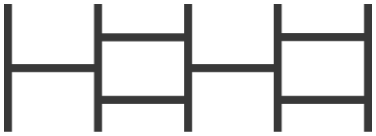

Ryan is making a fence like the one shown below.

3. What should the next part of the fence look like?

A. 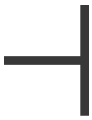

B. 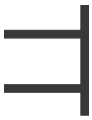

C. 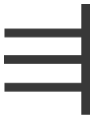

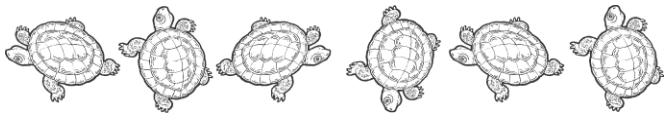

Look at the pattern of turtles below.

4. Which turtle comes next?

A. 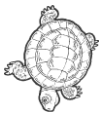

B. 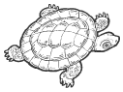

C. 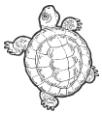

Name: _____ **Quiz:** **First Grade Math Quiz 3**

Date: _____ **Teacher:** **Gloria Phelps**

---

5. Look at the pattern below. **A BB CCC** What comes next?

   A. DDD
   B. EEEE
   C. DDDD

6.

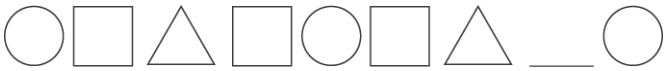

Which shape belongs in the space?

   A. circle
   B. triangle
   C. square

Look at the pattern below.

1,22,333,4444, _____,

7. Which is the next number?

   A. 5555
   B. 44444
   C. 55555

---

8. Which numbers belong in the blanks?

18,16,14,___,___,8,6,4,2

   A. 10, 9
   B. 12, 10
   C. 13,12

Name: _____ **Quiz:** First Grade Math Quiz 3

Date: _____ **Teacher:** Gloria Phelps

---

9. What is the next color in the pattern below?

Red•Red•Green•Blue•Red•Red•____

A. Red
B. Green
C. Blue

---

10. Look at the numbers in the boxes. When counting by ones, what number belongs in the empty box?

4		6	7

A. 1
B. 3
C. 5

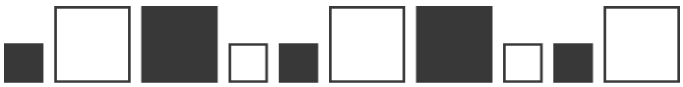

Look at the pattern below.

11. What are the next three shapes in the pattern?

A. 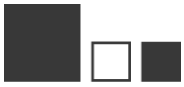

B. 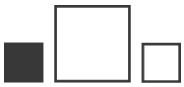

C. 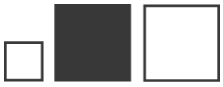

Name: _____ **Quiz:** **First Grade Math Quiz 3**

Date: _____ **Teacher:** **Gloria Phelps**

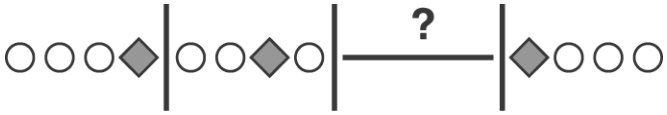

Look at the pattern below.

12. Which picture belongs in the pattern?

A. 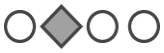

B. 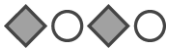

C. 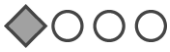

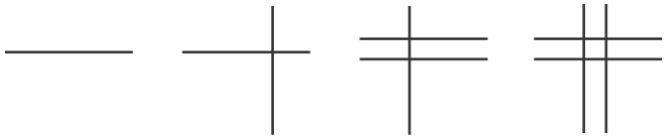

Look at the pattern below.

13. Which figure comes next in the pattern?

A. 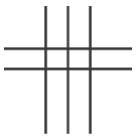

B. 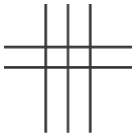

C. 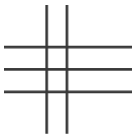

Name: _____ **Quiz:** **First Grade Math Quiz 3**

Date: _____ **Teacher:** **Gloria Phelps**

---

14. Look at the numbers below.

67	68		70	

Which numbers belong in the empty boxes?

A. 69, 71
B. 71, 72
C. 66, 69

---

15. Which set of numbers can you put in the △ to make the number pattern correct? 10, △, 12, 13, △, 15, 16, 17, △, 19, 20

A. 12, 14, 19
B. 13, 15, 17
C. 11, 14, 18
