Math Numbers Operations and Algebra 4_4

Student Name:_____ Date:_____

1.

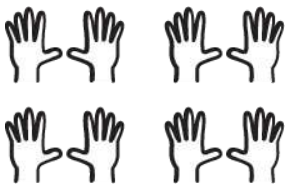

10 fingers × 4 = ___

A. 40 fingers

B. 80 fingers

C. 100 fingers

2.

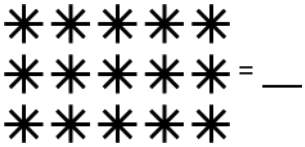

= ___

A. 5 × 4

B. 5 × 3

C. 5 × 5

3.

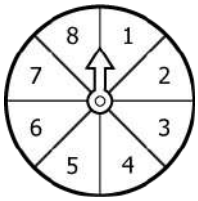

Lin spins 5 times.

Each time, she gets 7 points.

How many points in all?

A. 35

B. 2

C. 12

4.

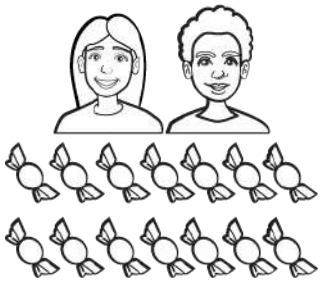

Two kids ate 7 candies each.

How many did they eat in all?

A. 2

B. 14

C. 7

5.

There are 6 buckets.

Each bucket has 0.94 gallons of water.

About how much water in all?

A. 6 gallons

B. 5 gallons

C. 7 gallons

6.

$$\begin{array}{r} 26 \\ \times\ \ 3 \\ \hline \end{array}$$

What do you do first?

A. 3 × 2

B. 6 + 3

C. 3 × 6

7.

$$\begin{array}{r} 143 \\ \times\ \ \ \ 9 \\ \hline \end{array}$$

What do you do first?

A. 9 × 1

B. 9 × 4

C. 9 × 3

8.

32 × 12 is closest to ___

A. 30 × 10

B. 30 × 3

C. 35 × 15

9.

2 × ___ = 6 × 2

A. 6

B. 8

C. 2

10.

101 *about* equals ___

A. 10 × 11

B. 10 × 10

C. 10 × 12

11.

$$\begin{array}{r} 721 \\ \times \quad 8 \\ \hline \end{array}$$

A. 5768

B. 5087

C. 4987

12.

There are 6 classes.

Each class has 16 students.

How many students in all?

A. 22

B. 96

C. 56

13.

There are 84 plums in 7 equal groups.

How many plums in each group?

A. 11

B. 12

C. 10

14.

$$\begin{array}{r} 87 \\ \times\ \ 8 \\ \hline \end{array}$$

A. 655

B. 696

C. 647

15.

$$\begin{array}{r} 62 \\ \times\ \ 8 \\ \hline \end{array}$$

A. 496

B. 486

C. 70

16.

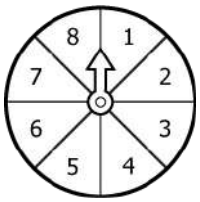

Nan spins 5 times.

Each time, she gets 6 points.

How many points in all?

A. 1

B. 30

C. 11

© 2013 University of Oregon