Math Numbers Operations and Algebra 4_10

Student Name:_____ Date:_____

1.

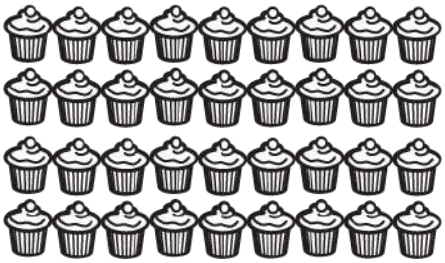

How many cupcakes in all?

A. 27

B. 32

C. 36

2.

840

The 4 is in what place?

A. 100's

B. 10's

C. 1's

3.

30
40
?
60

? = ___

A. 10 × 5

B. 10 × 7

C. 10 × 2

4.

10 × 10 = ___

A. 50

B. 20

C. 100

5.

There are 8 glasses.

Each glass has 4.1 ounces of water.

About how much water in all?

A. 33 ounces

B. 30 ounces

C. 32 ounces

6.

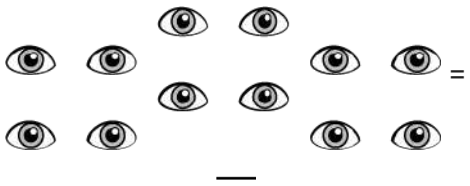

A. 2 + 6

B. 2 × 6

C. 4 × 4

7.

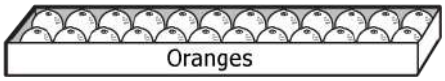

1 box = 24 oranges

There are 3 kids.

Each buys 1 box of oranges.

How many oranges in all?

A. 58

B. 72

C. 64

8.

There are 4 classes.

Each class has 16 students.

How many students in all?

A. 60

B. 64

C. 40

9.

50 × (3 + 0) =

A. 50 × 3

B. 50 × 0

C. 3 × 0

10.

$$\begin{array}{r} 112 \\ \times \quad 4 \\ \hline \end{array}$$

A. 444

B. 448

C. 116

11.

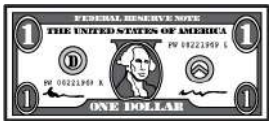

= ___

A. $1.00 × 1

B. $0.10 + 1

C. $1.00 + 1

12.

58 is closest to ___

A. 50 × 2

B. 30 × 2

C. 30 × 3

13.

There are 6 cartons of milk.

Each carton has 2.1 liters of milk.

About how much milk is there in all?

A. 16 liters

B. 12 liters

C. 8 liters

14.

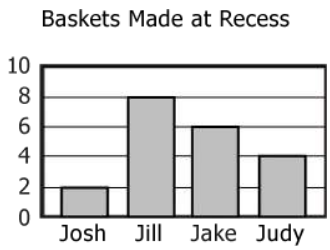

Who made 2 times more than Josh?

A. Jill

B. Judy

C. Jake

15.

There are 3 cups.

Each cup has 1.8 liters of milk.

About how much milk is there in all?

A. 6 liters

B. 8 liters

C. 4 liters

16.

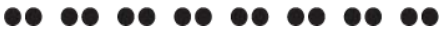

Tim steps over 2 dots at a time.

How many dots will he move in 8 steps?

A. 10

B. 16

C. 12

© 2013 University of Oregon