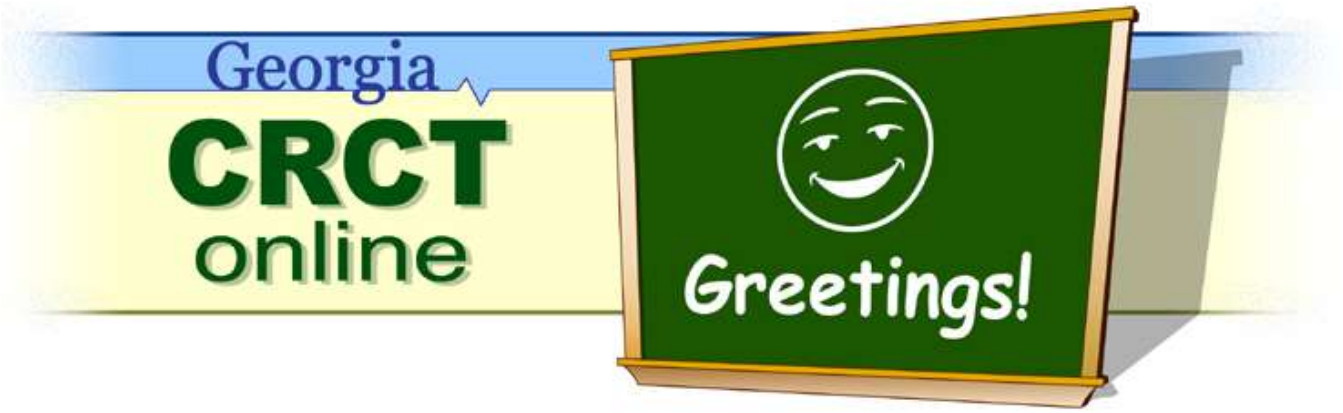

Math Quiz 1.2

First Grade Mathematics
Quiz

Gloria Phelps

Name: _____ Date: _____

Instructions:

Copyright ©2000-2002 Measured Progress, All Rights Reserved

Name: _____ **Quiz:** Math Quiz 1.2

Date: _____ **Teacher:** Gloria Phelps

---

1. Which number tells how many tens are in 83?

   A. 3
   B. 8
   C. 80

---

2. Which does NOT belong with the others?

   A. 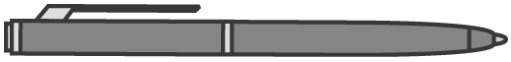
   B. 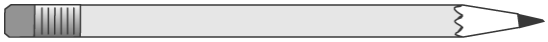
   C. 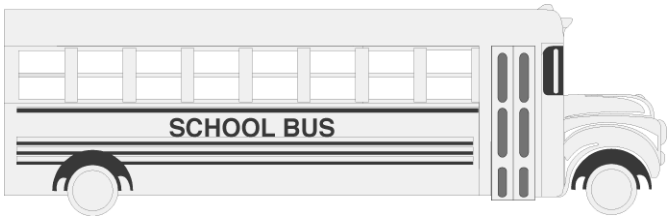

Name: _____ **Quiz:** Math Quiz 1.2

Date: _____ **Teacher:** Gloria Phelps

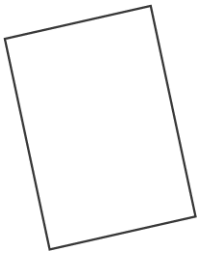

Look at the shape below.

3. Which group of shapes does this shape belong to?

Group 1

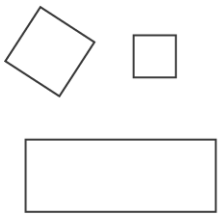

Group 2

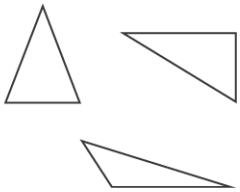

The shape belongs in Group _____.

Name: _____ **Quiz:** Math Quiz 1.2

Date: _____ **Teacher:** Gloria Phelps

4.

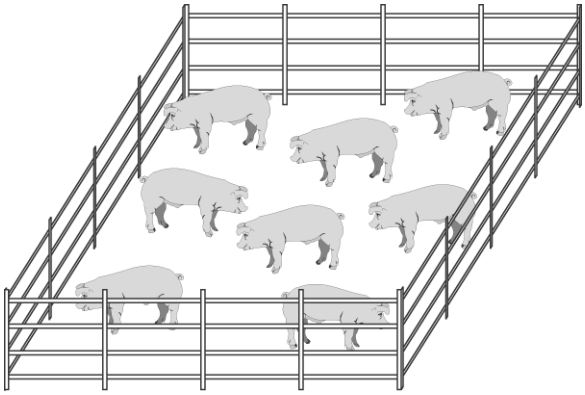

Look at the pigs in their pen shown below.

How many pigs are in the pen?

A. 7
B. 8
C. 9

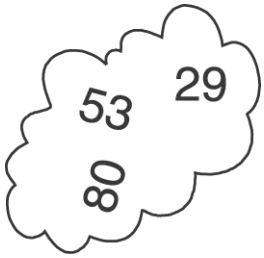

Use the numbers below to answer question 5.

5. Write the numbers above from least to greatest.

Name: _____ **Quiz:** Math Quiz 1.2

Date: _____ **Teacher:** Gloria Phelps

---

6. Look at the number below.

   32

   Which number is in the one's place?

   A. 2
   B. 3
   C. 5

---

7. Which of these equals 4?

   A. 6 – 3 =
   B. 9 – 5 =
   C. 8 – 2 =
