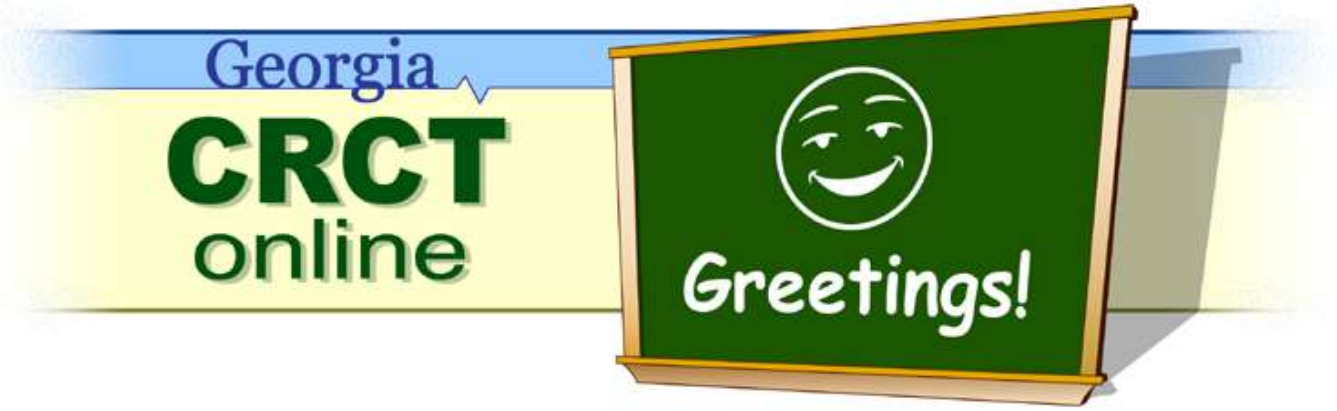

Math Quiz 1.1

First Grade Mathematics
Quiz

Gloria Phelps

Name: _____ Date: _____

Instructions:

Copyright ©2000-2002 Measured Progress, All Rights Reserved

Name: _____ **Quiz:** Math Quiz 1.1

Date: _____ **Teacher:** Gloria Phelps

---

1. Which of these does NOT equal 7?

   A. 2 + 4
   B. 4 + 3
   C. 1 + 6

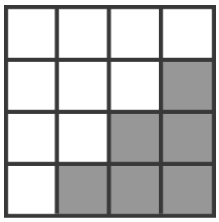

Look at the grid below.

2. How many of the squares are shaded?

   A. 5
   B. 6
   C. 7

---

3. How many tens are there in the number 36?

   A. 3
   B. 6
   C. 30

Name: _____ **Quiz:** Math Quiz 1.1

Date: _____ **Teacher:** Gloria Phelps

4.

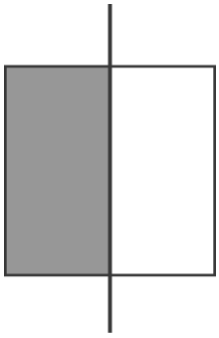

What fraction of the square is black?

A. $\frac{1}{2}$
B. $\frac{1}{4}$
C. $\frac{3}{4}$

---

5. What number comes next?

18, 17, 16, ____

A. 14
B. 15
C. 19

---

6. Which number belongs in the space? **8, 10, 12, ___, 16, 18**

A. 11
B. 13
C. 14

Name: _____ **Quiz:** Math Quiz 1.1

Date: _____ **Teacher:** Gloria Phelps

---

7. Trent is counting out loud by fives. Which number should he say?

   A. 10
   B. 12
   C. 14

---

8. Which of these equals 5?

   A. 4 + 1 =
   B. 4 – 1 =
   C. 4 + 2 =

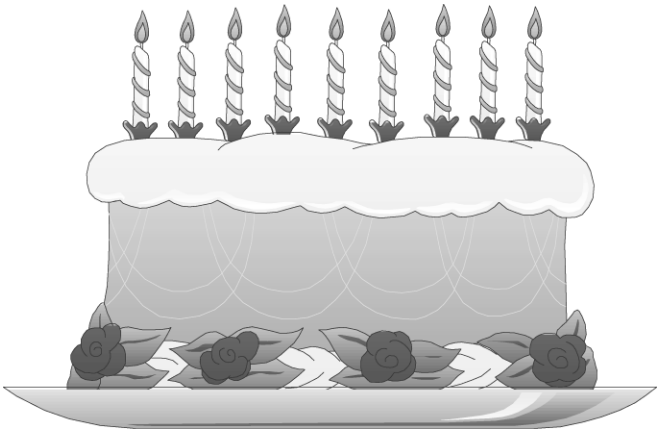

Look at the candles on the cake shown below.

9. How many candles are on the cake?

   A. 9
   B. 10
   C. 11

---

10. What is the name of this number?

16

A. sixteen
B. six
C. sixty-one

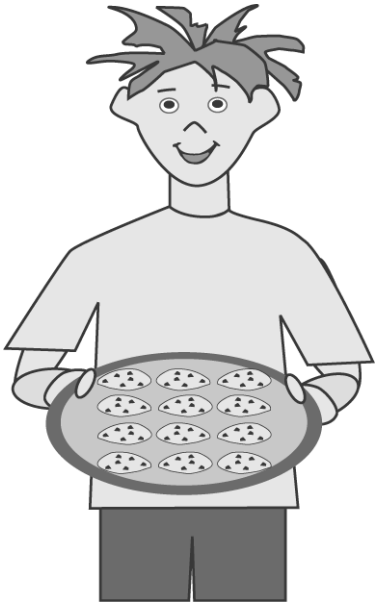

Jessie made the number of cookies shown below.

11. How many cookies did Jessie make?

A. 10
B. 12
C. 15

Name: _____ **Quiz:** Math Quiz 1.1

Date: _____ **Teacher:** Gloria Phelps

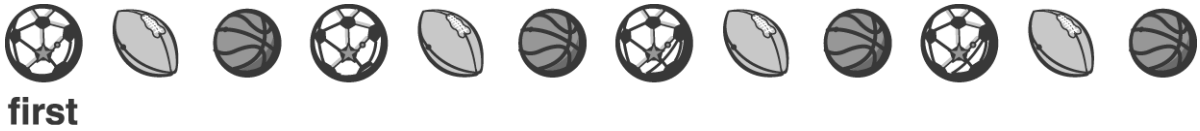

Look at the balls below.

12. What is the 10th ball?

A. 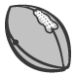

B. 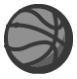

C. 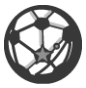

13.

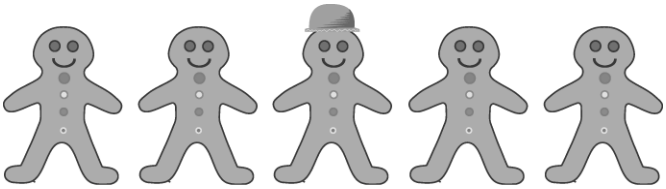

Look at the gingerbread men shown below. Which man has on a hat?

A. the 2nd
B. the 3rd
C. the 4th

Name: _____ **Quiz:** Math Quiz 1.1

Date: _____ **Teacher:** Gloria Phelps

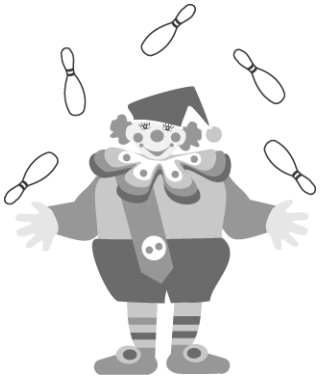

Look at the clown shown below.

14. How many 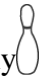 are there in all?

A. 4
B. 5
C. 6

---

15. Which of these shows twenty-eight?

A. 18
B. 82
C. 28
