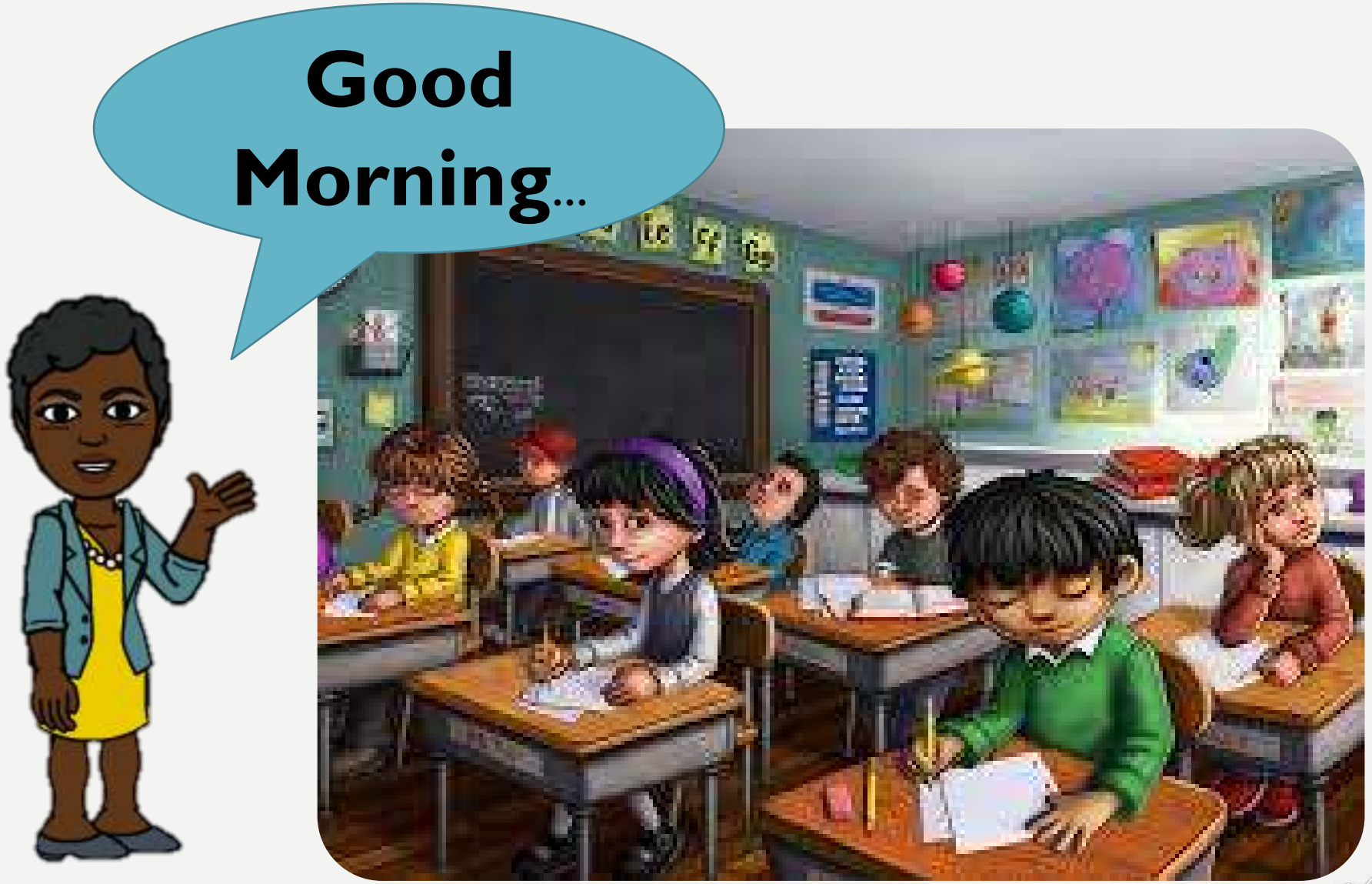
Good Morning…

November 5, 2015

1. Morning Video
2. Journaling
3. Bridge to Terabithia
4. Writing
4. PBIS (media is not open)
5. Math Practice
6. Social Studies

1. Show respect
2. Be polite
3. Stay on task
4. Be accountable for your actions
5. Place finished work in the bins for grading

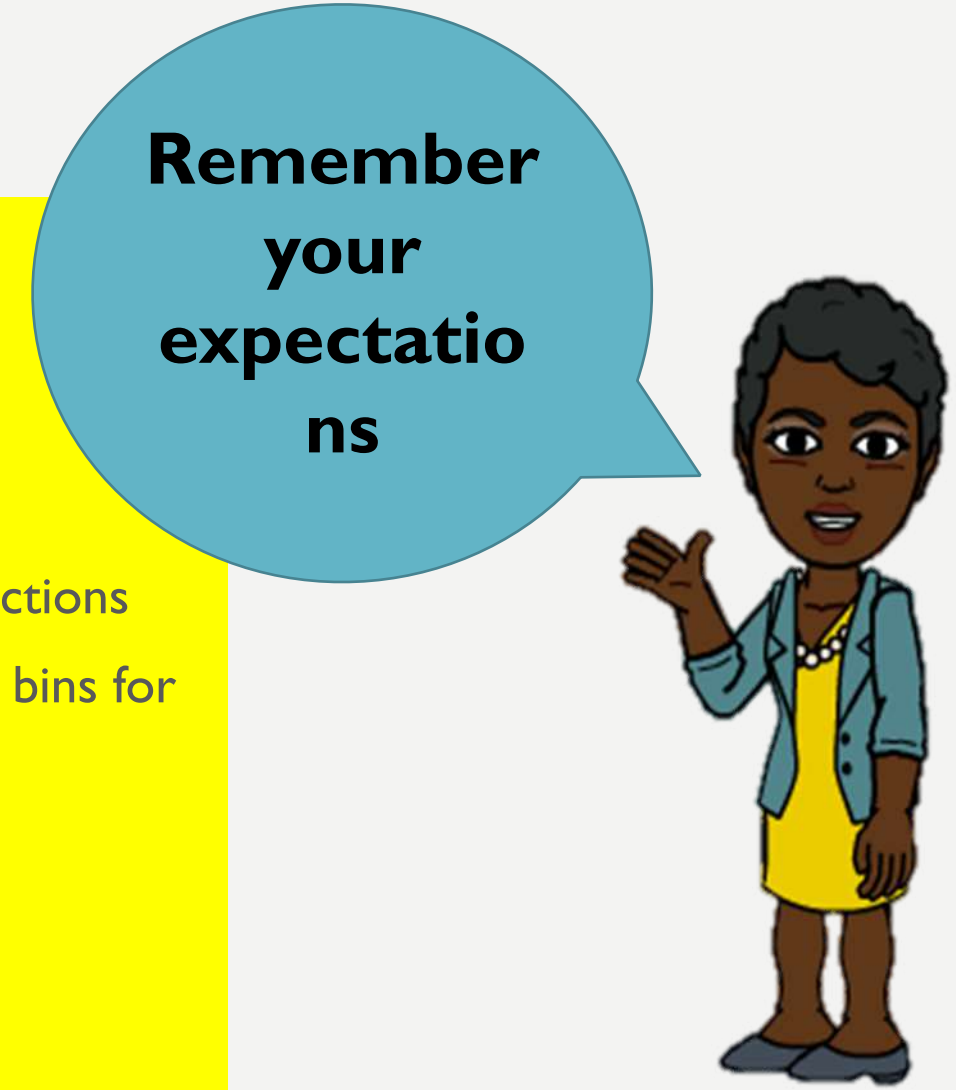

WHEN YOU ARE DONE WITH ITEMS ON THE SLIDE, READ AN

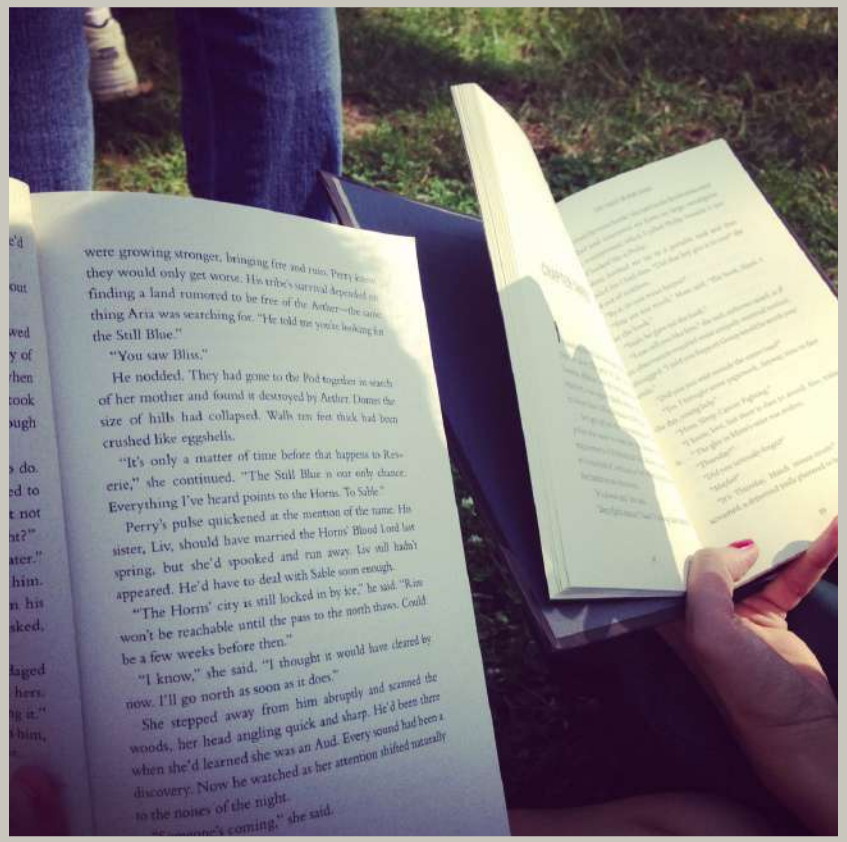

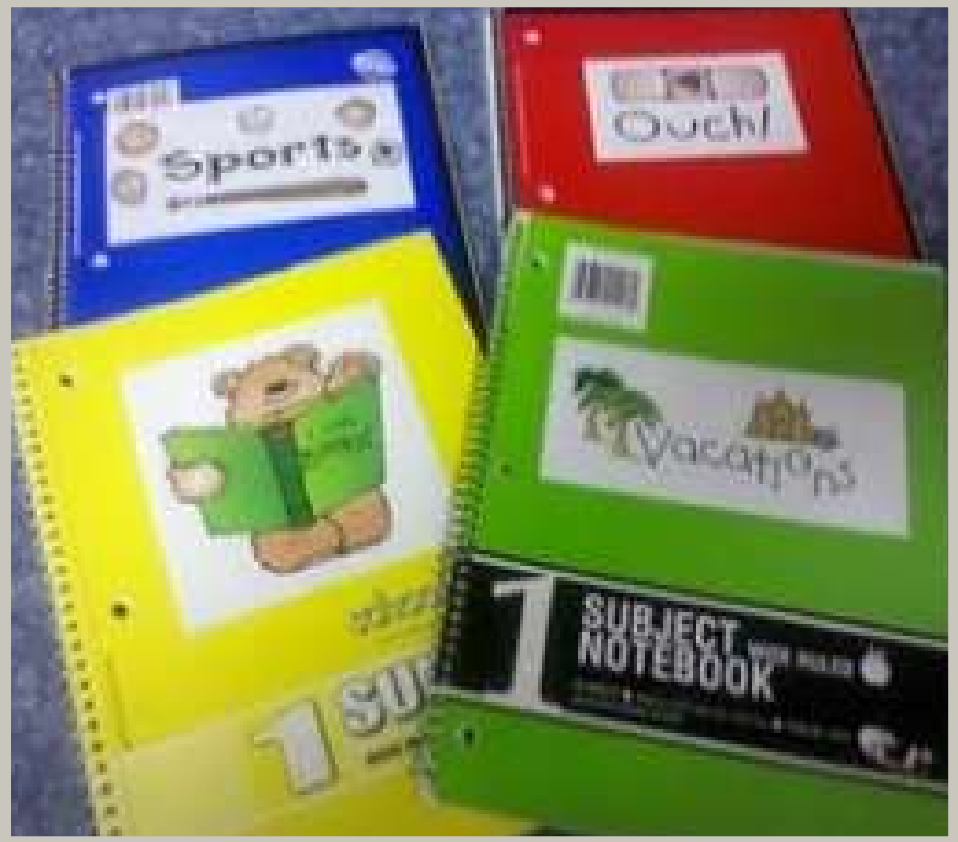

IT IS NOT TIME TO WALK OR ASK PERMISSION TO LEAVE FOR RESTROOM, WATER, ETC.

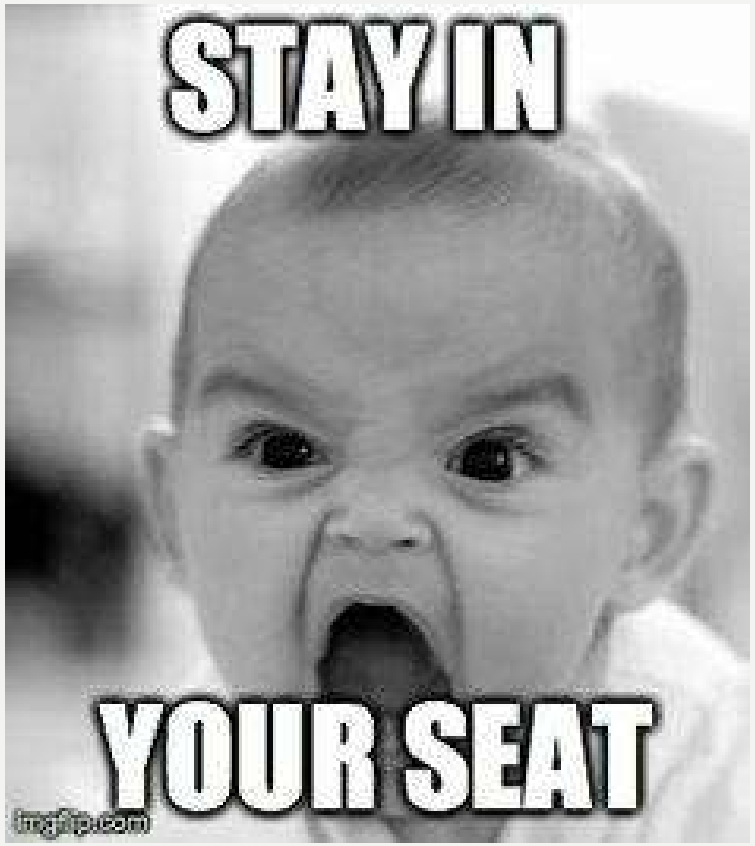

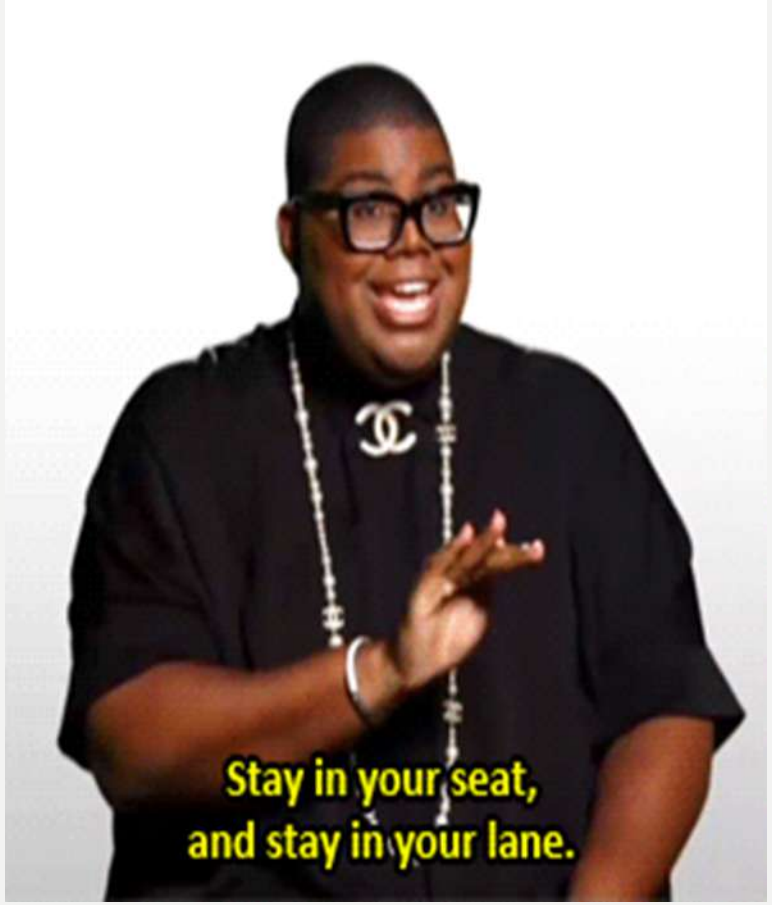

KEEP VOICES TO A MINIMUM. YOU HAVE WORK TO DO. DO IT!!!!

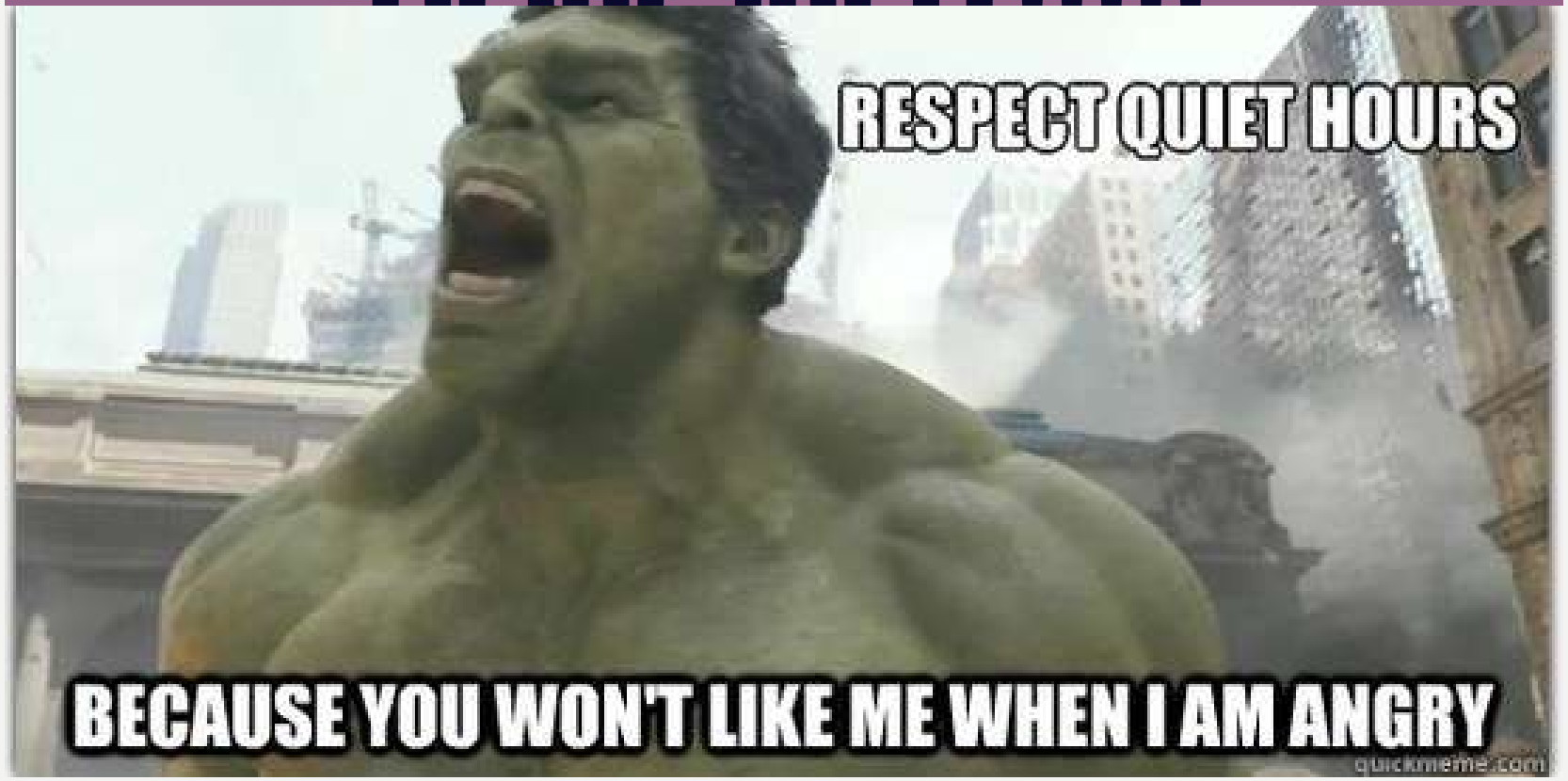

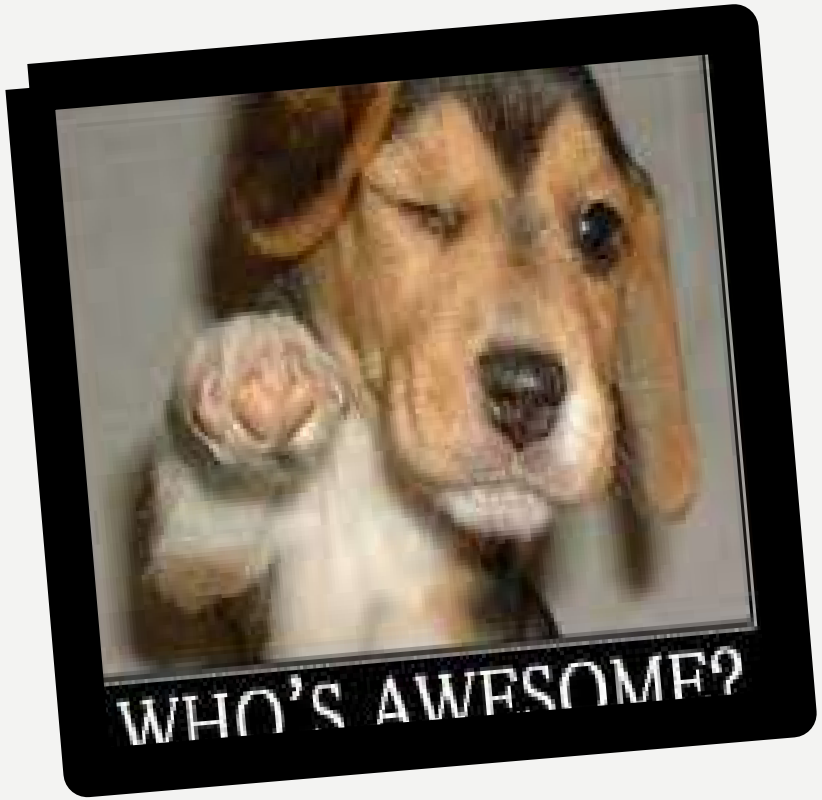

now...

MAKE ME PROUD.

NEVER GIVE UP!

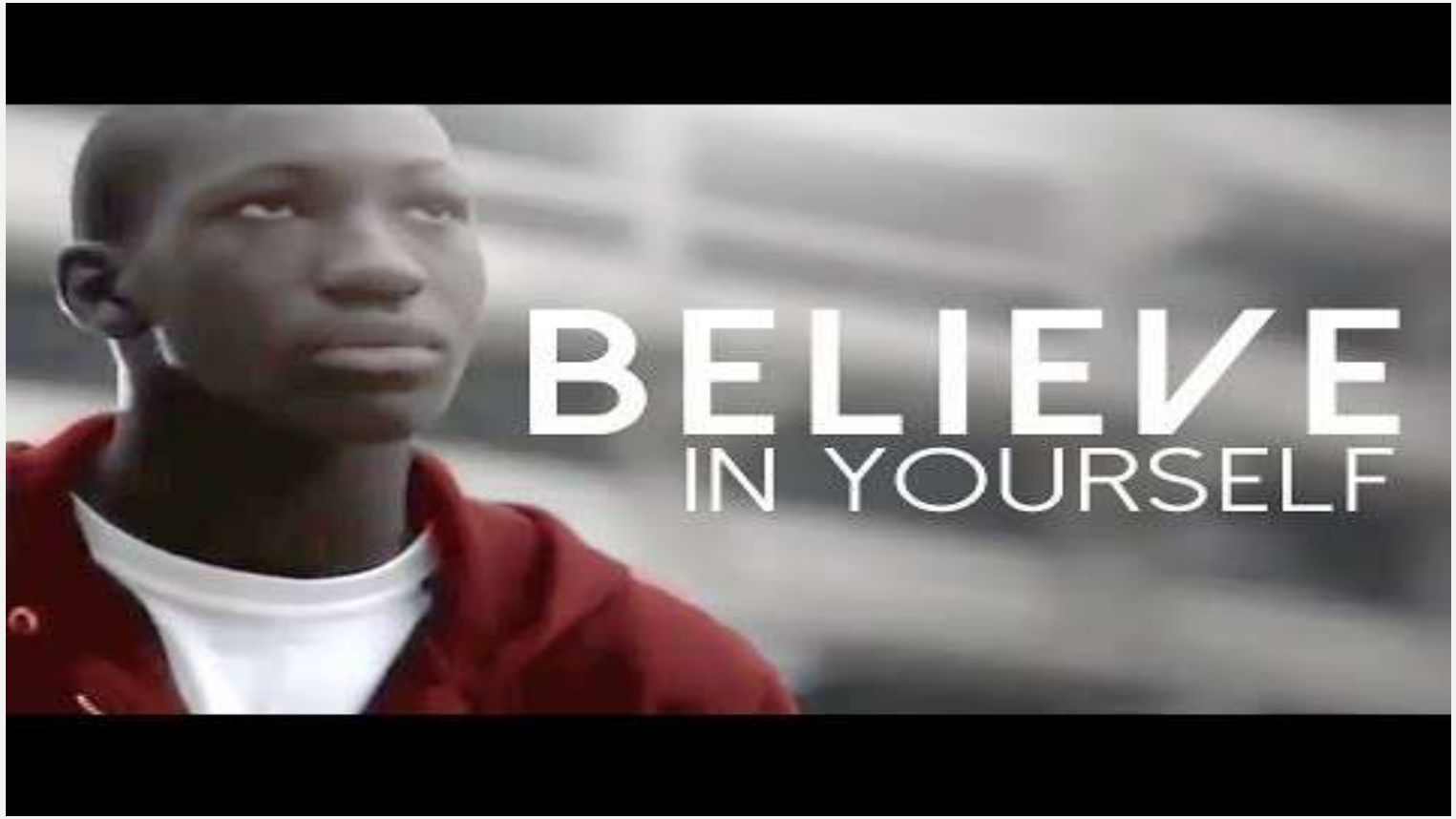

JOURNALING…ANSWER THE QUESTIONS

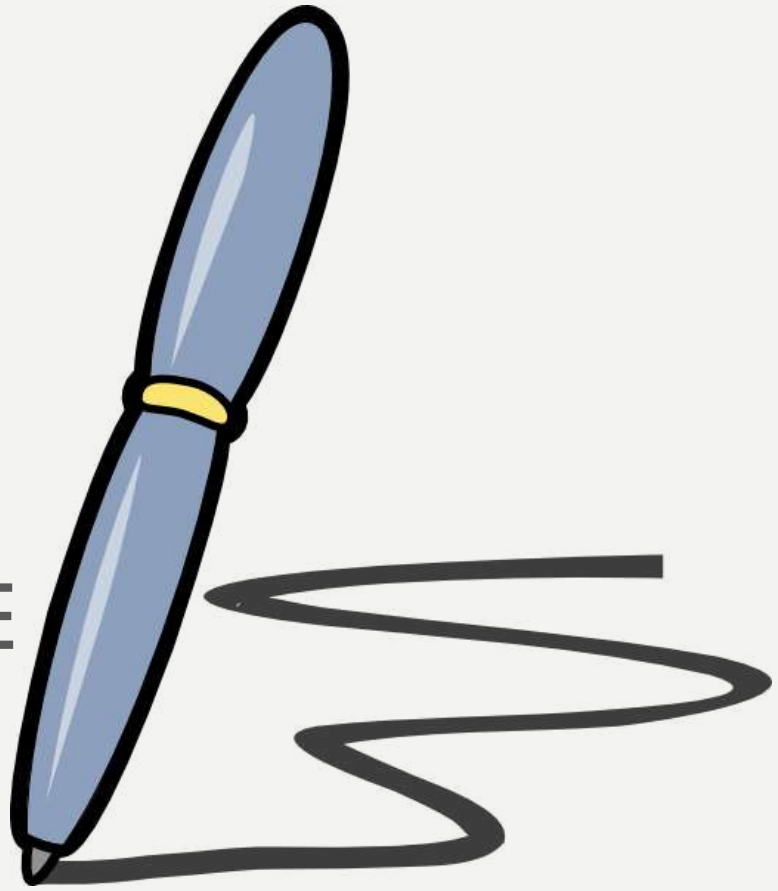

1. What did the video make you think about yourself?
2. What POSITIVE message can you take from this video?
3. What are YOU going to BELIEVE about yourself???

YOU MAY SHARE WITH YOUR TABLE ONLY *IF* YOU WANT TO.

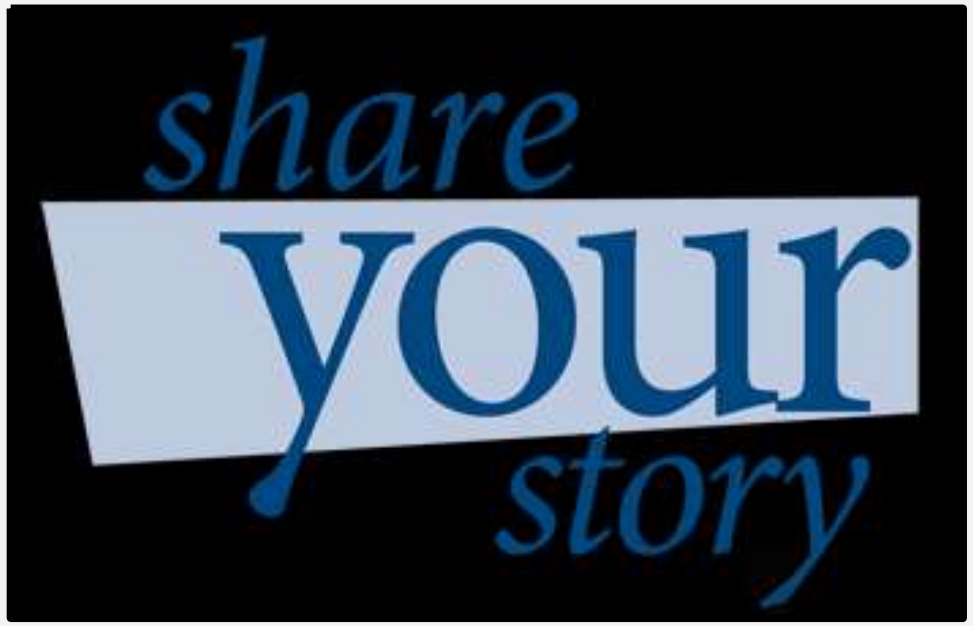

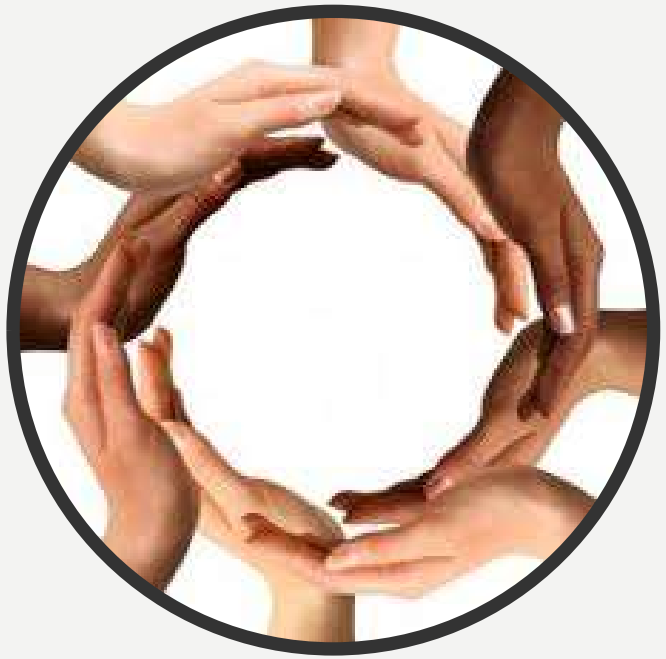

SHHHHHHHHH

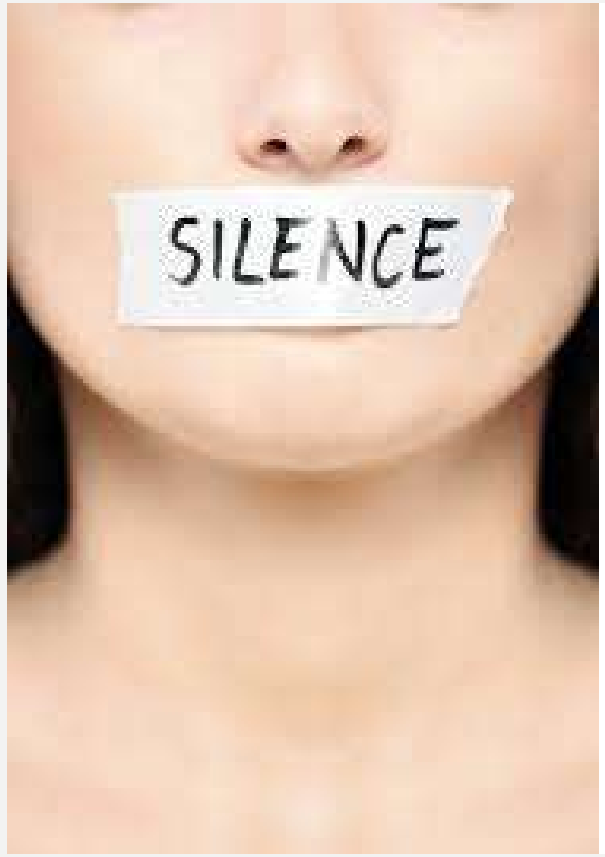

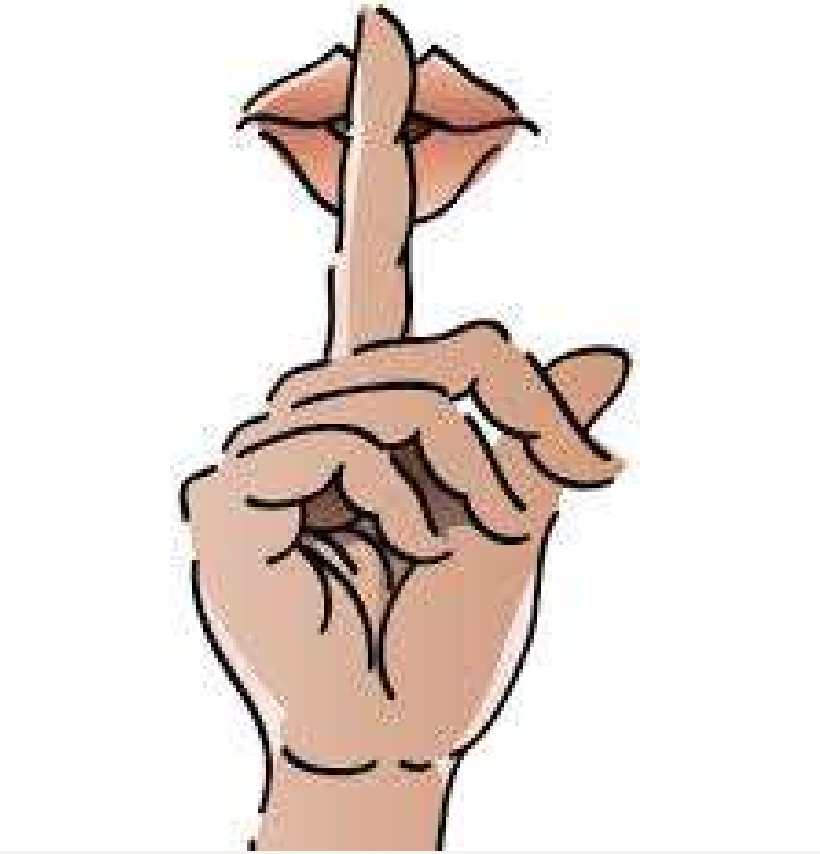

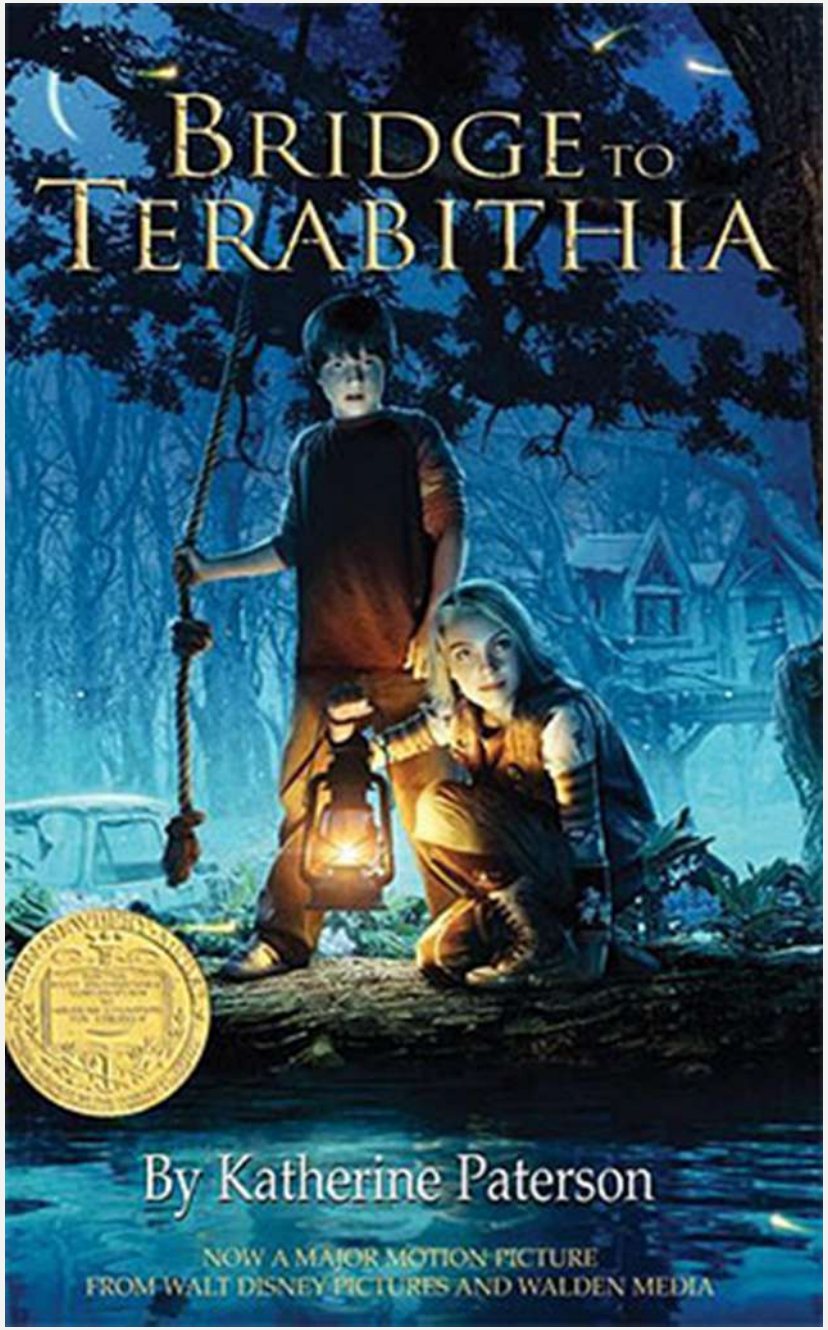

YOU NEED YOUR ELA NOTEBOOK

LABEL IT: THE BRIDGE TO TERABITHIA

COPY THE FOLLOWING QUESTIONS IN YOUR ELA NOTEBOOK

1)

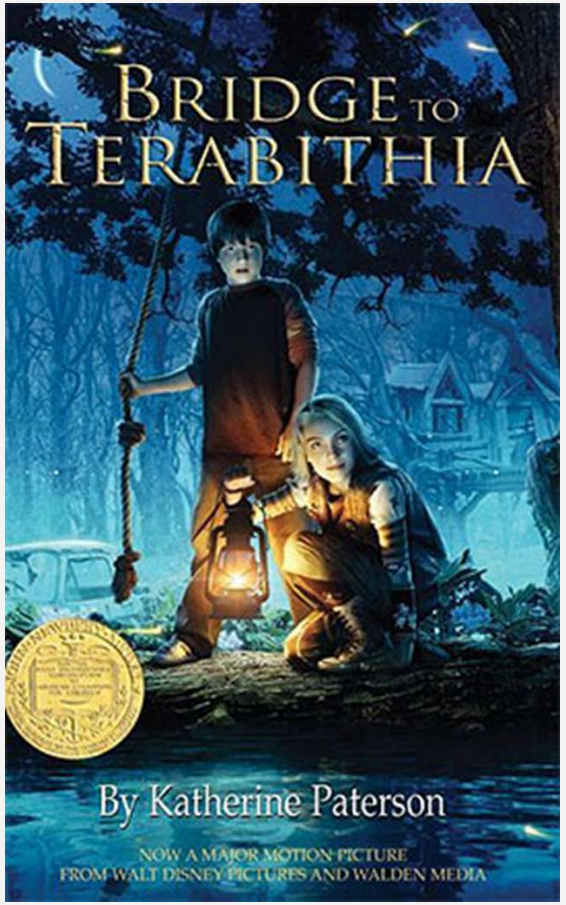

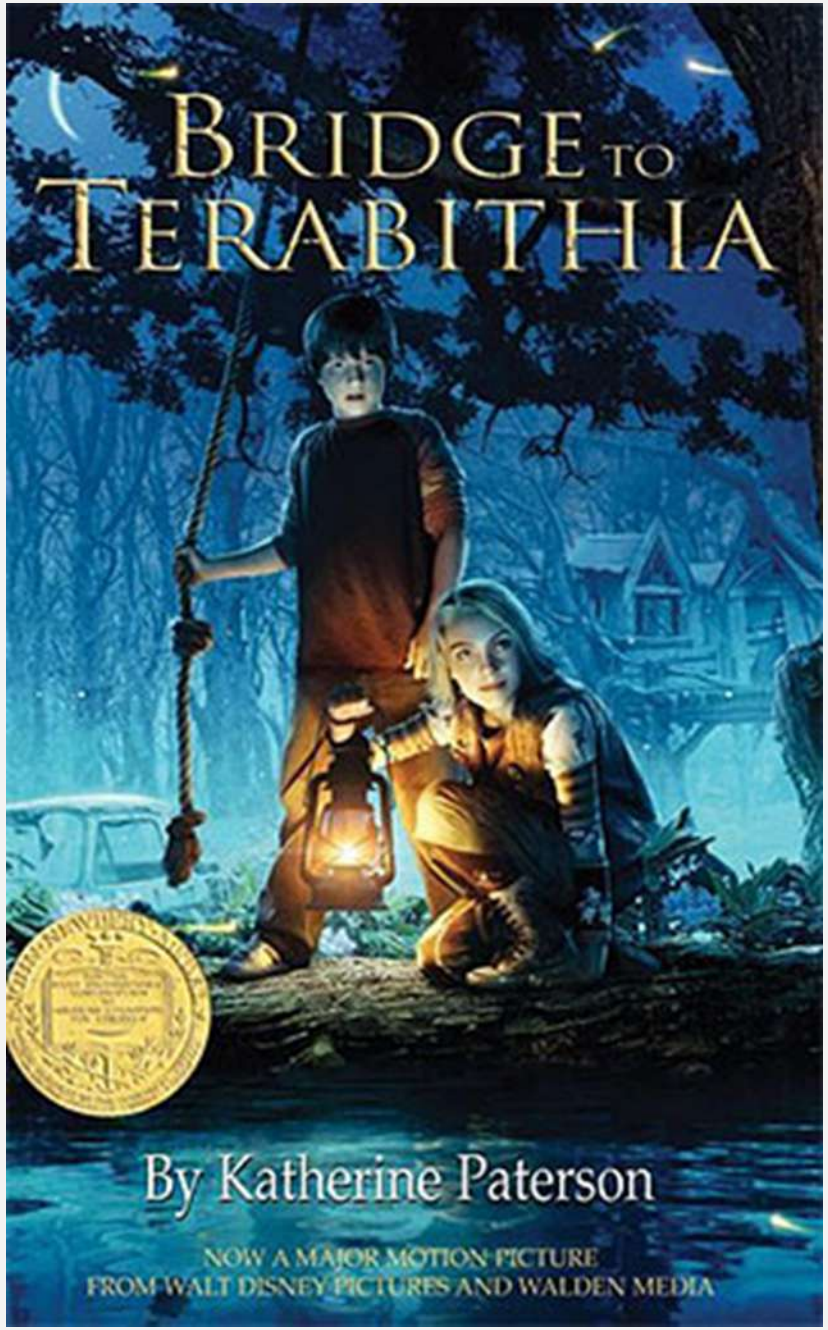

Why did Jess go running every day?

COPY THE FOLLOWING QUESTION

- 2) How did Ellie react when he came back from his run?

OPY THE FOLLOWING UESTION

- 3)

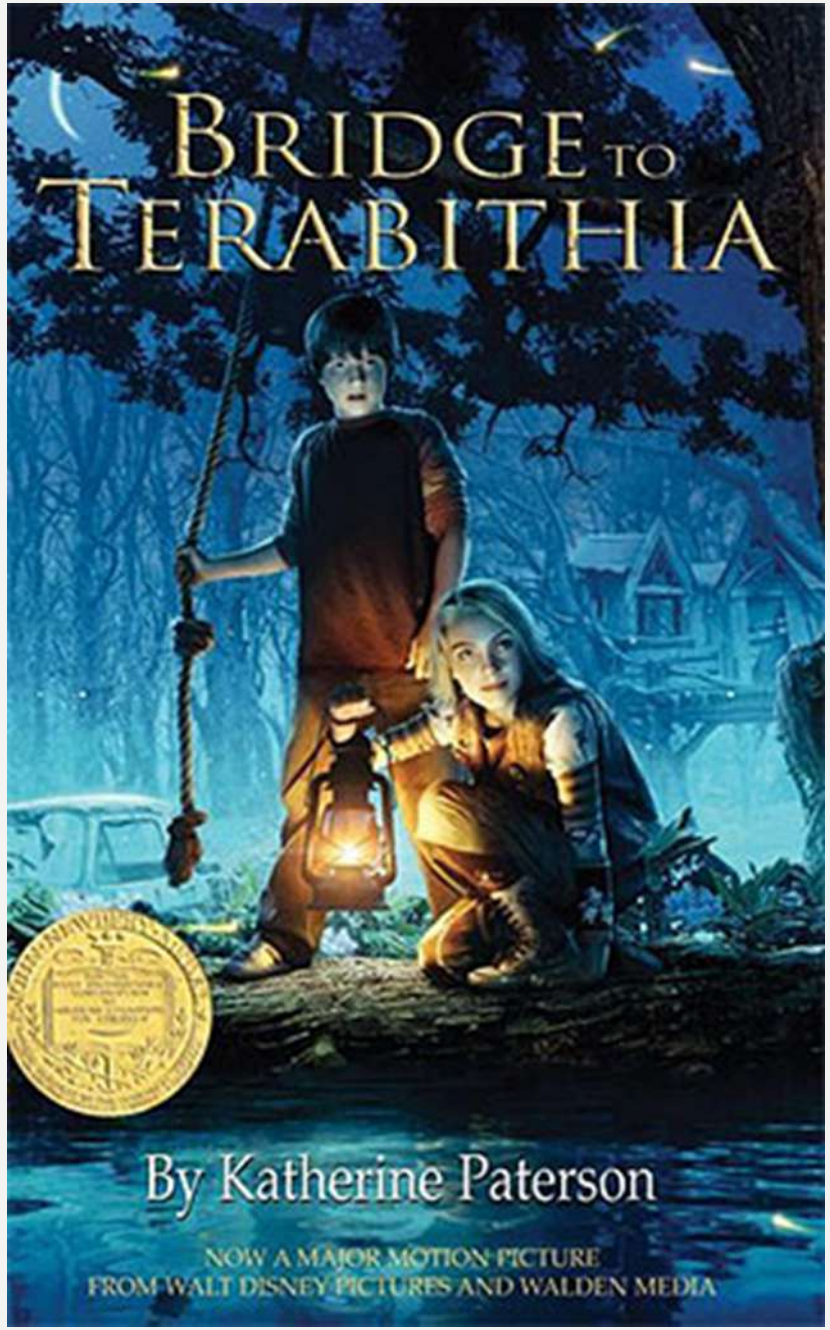

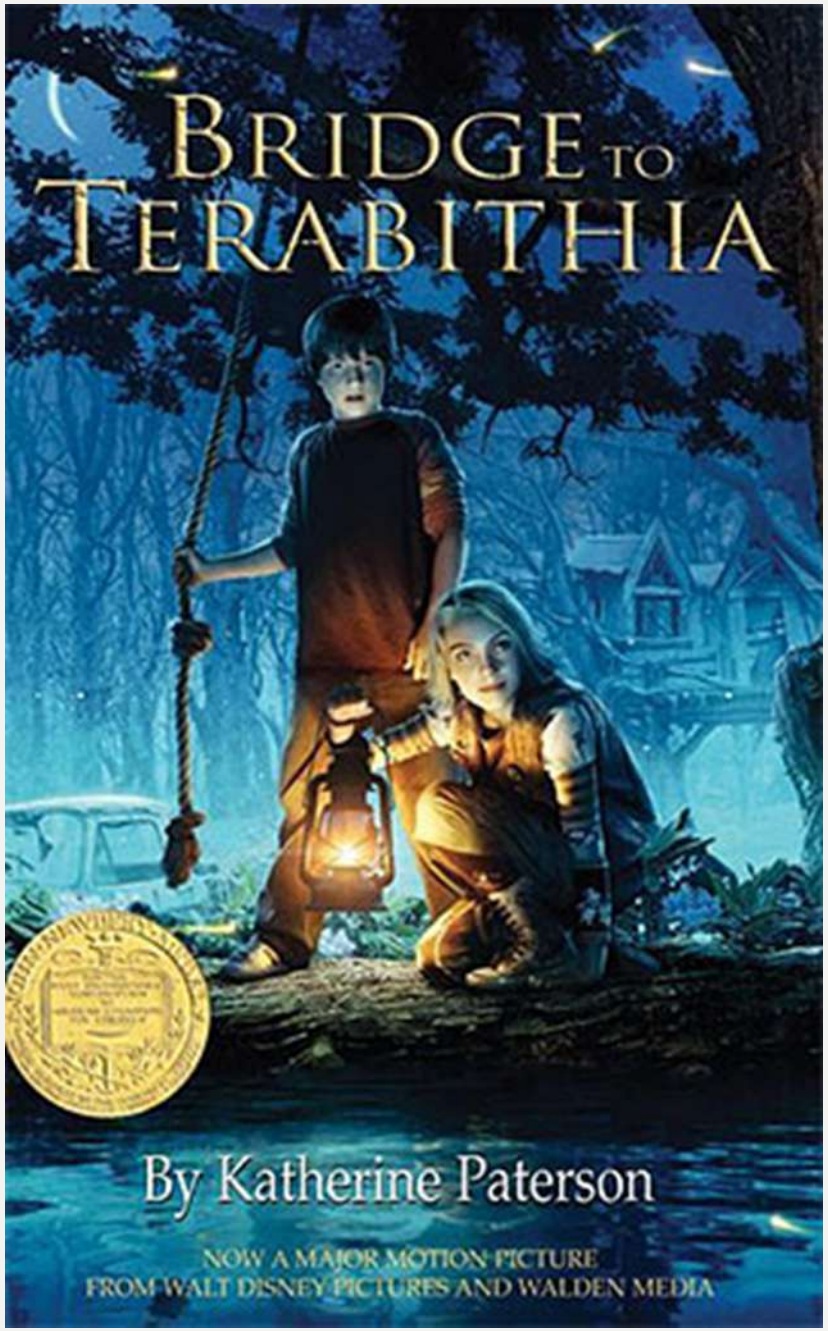

How did Ellie and Brenda get out of doing the chores?

COPY THE FOLLOWING QUESTION

- 4) How did Jess's mother describe him?

OPY THE FOLLOWING UESTION

- 5)

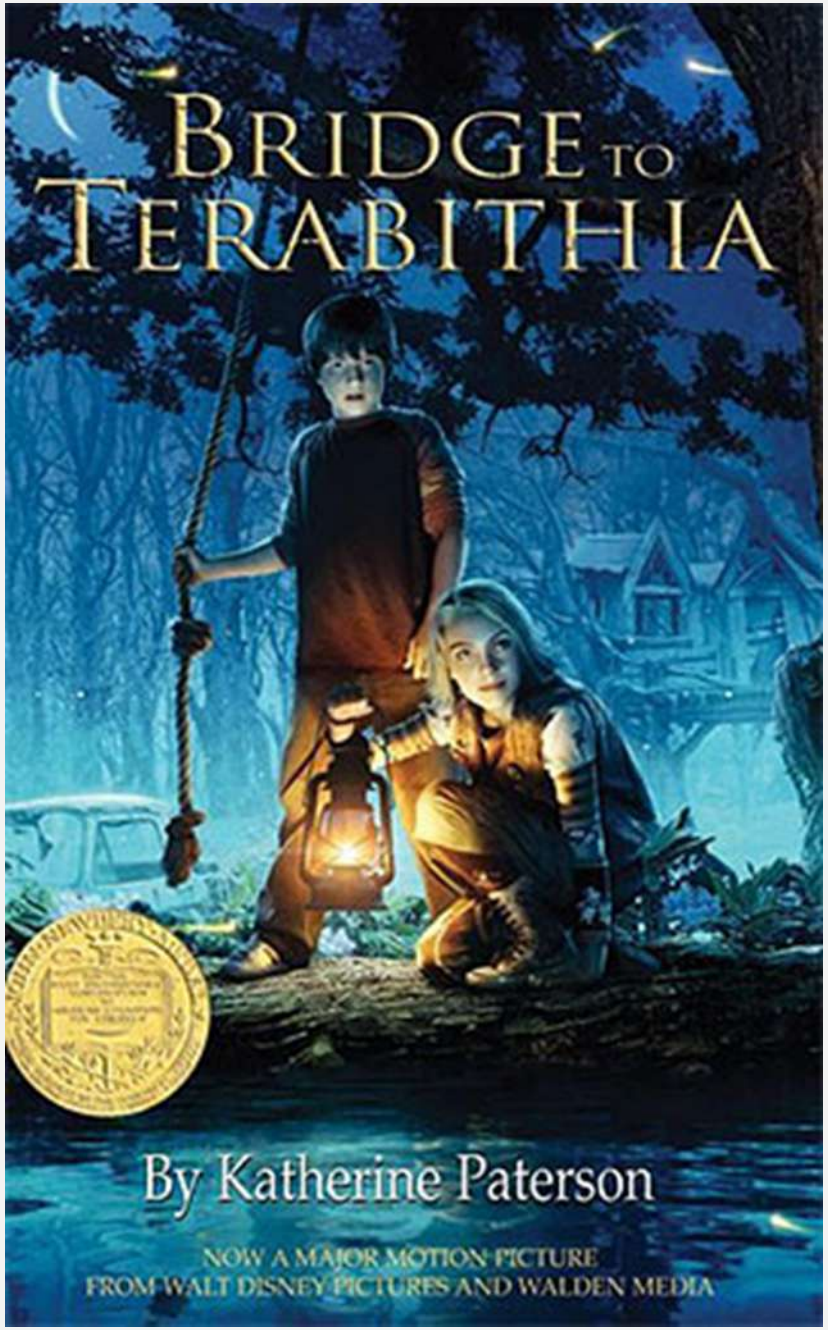

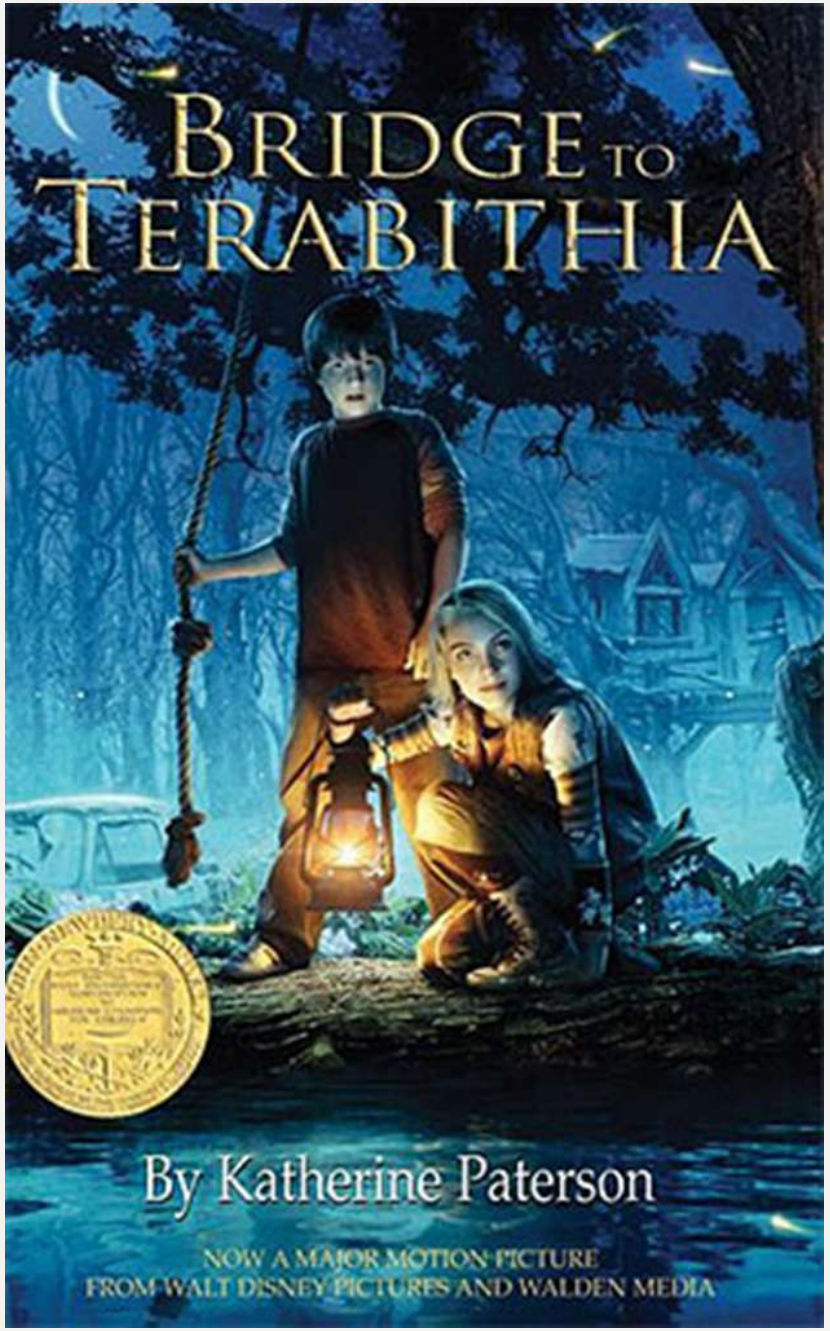

Why did Jess think those moving into the old Perkins place wouldn't last there?

Jess probed his damp hair out of his face and plunked down on the wooden bench. He dumped two spoonfuls of sugar into his cup and slurped to keep the hot coffee from scalding his mouth.

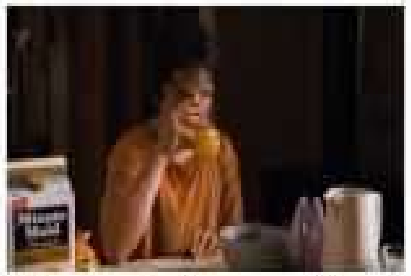

"Oooo, Momma, he stinks." Brenda pinched her nose with her pinky crooked delicately. "Make him wash."

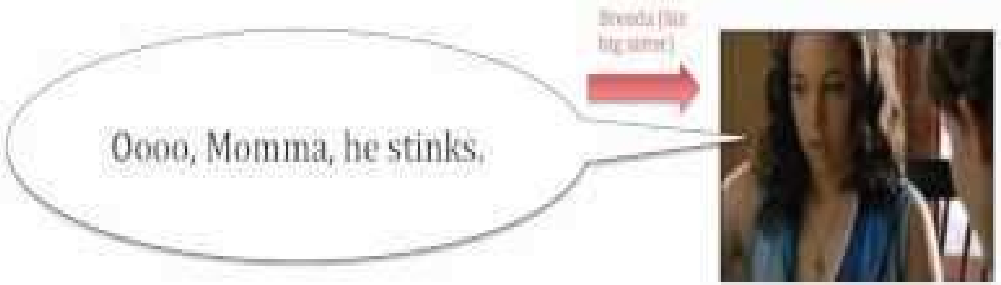

Activity: Point of view

We get to understand characters and other people by looking at things from different points of view. Write an account of events that morning from May Belle's viewpoint.

Now write an account from May Belle's mother's point of view.

PLACE ELA NOTEBOOKS IN THE BIN GROUP 1-2

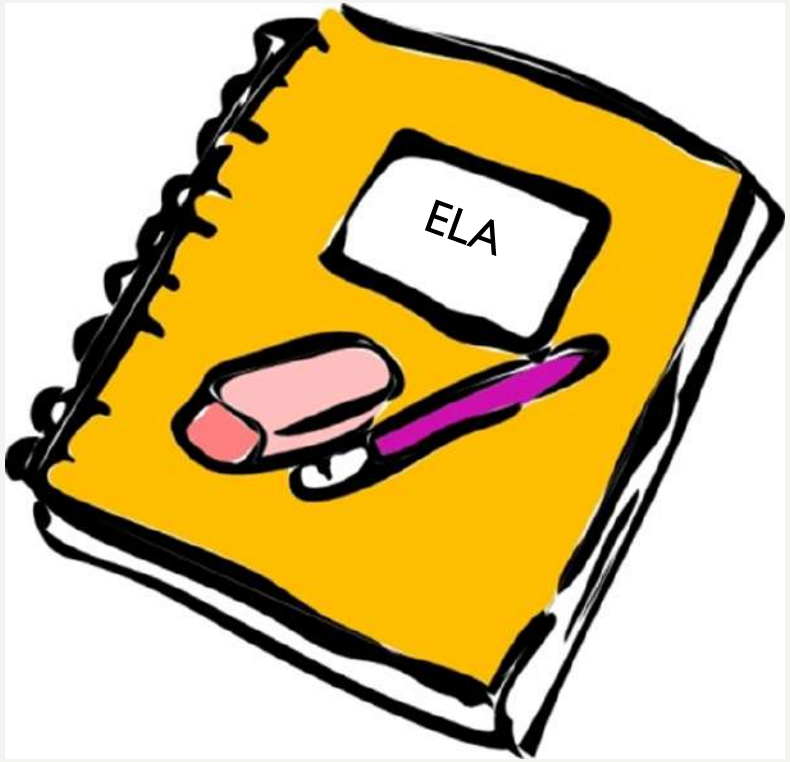

PLACE ELA NOTEBOOKS IN THE BIN GROUP 3-4

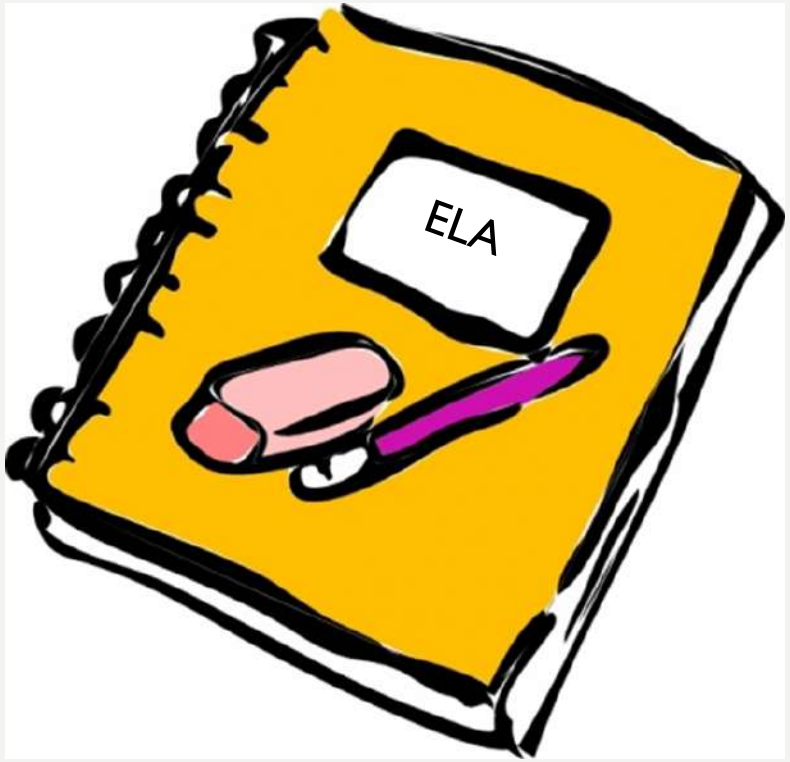

PLACE ELA NOTEBOOKS IN THE BIN GROUP 5-6

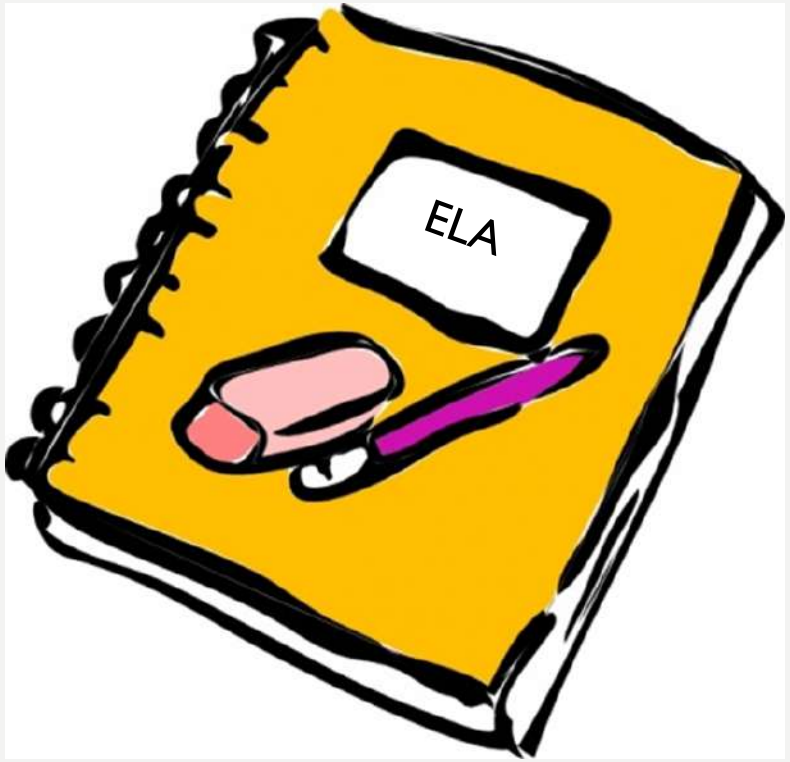

PLACE ELA NOTEBOOKS IN THE BIN GROUP 7-8

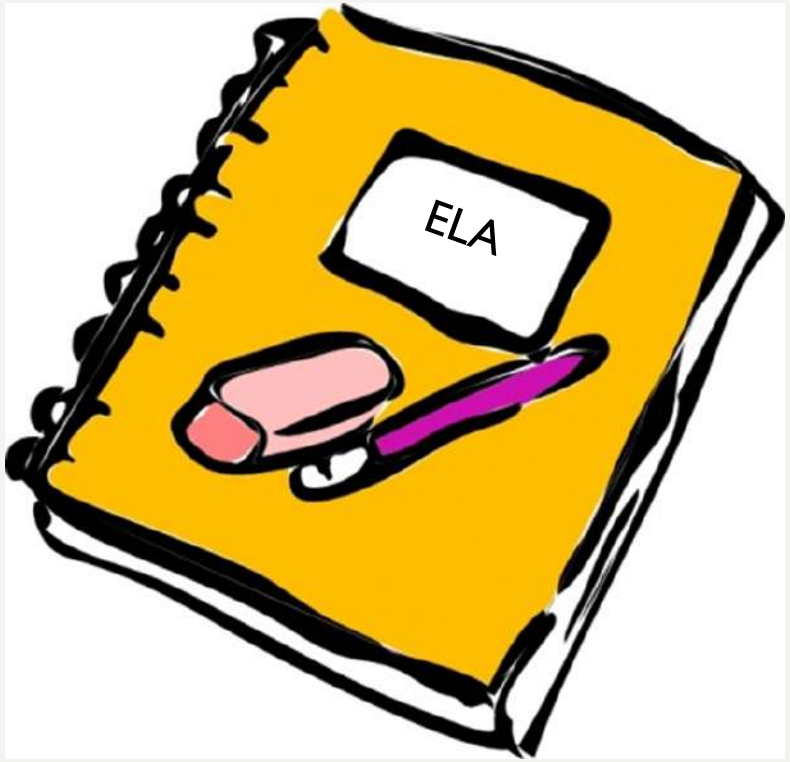

WHOLE CLASS RESTROOM BREAK AND SNACK. READ AR WHILE YOU WAIT.

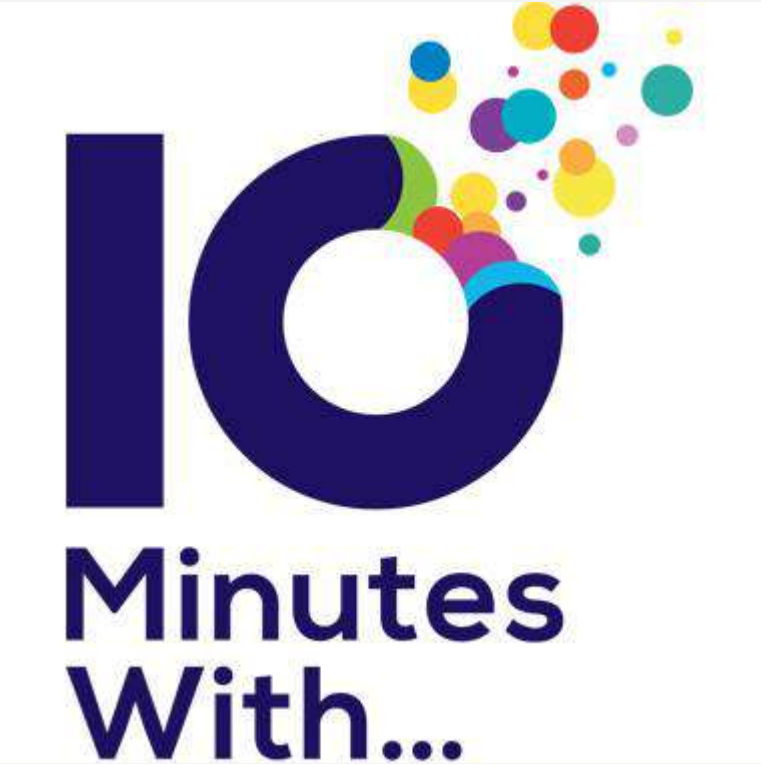

MATH NOTEBOOKS. CHOOSE THE QUESTIONS IN SECTION A, B, OR C

A

292	344	427	549
x 8	x 5	x 6	x 9

B

1. 5	2. 20	3. 8	4. 16
× 9	× 9	× 9	× 9

C

616	0.817	90.0	0.203
× 23	× 1.5	× 0.55	× 12

PATTERNS

1. FILL IN THE NUMBER FOR THE SEQUENCE BELOW.

0.5, 1.8, 3.1, 4.4, __

2. FILL IN THE NUMBER AND WRITE THE RULE FOR THE SEQUENCE.

65.9 , 65.3, _, 64.1, 63.5, 62.9

3. FILL IN THE NUMBER AND WRITE THE RULE FOR THE SEQUENCE.

31.5, 25.2, 18.9, _, 6.3

4. FILL IN THE NUMBER AND WRITE THE RULE FOR THE SEQUENCE.

23.2, 22.1, 21, 19.9, _

5. WHAT IS THE RULE OF THE PATTERN BELOW?

100 , 81 , 62 , 43 , 24, _

A. SUBTRACT 17
B. SUBTRACT 19
C. SUBTRACT 22
D. ADD 20

6. ORDER THE DECIMALS GREATEST TO LEAST.

0.52, 2.36, 2.63, 2.6325, 2 1/5

7. DETERMINE THE VALUE OF THE MISSING NUMBER IN THE TABLE BELOW.

Input	11	21	26	44	48
Output	7	17		40	44

8. WHAT IS THE RULE OF THE PATTERN BELOW?

17 , 25 , 33 , 41 , 49, _____

A. MULTIPLY BY 7 C. ADD 8
B. MULTIPLY BY 5 D. ADD 6

9. DETERMINE THE VALUE OF THE MISSING NUMBER IN THE TABLE BELOW.

Input	29	30	54	61	67
Output	10		35	42	48

10. WRITE THE NUMBER WORD FOR 13.24

- Some students are making tote bags to sell at a fundraiser. The patterns below show the total number of decorative buttons and tassels needed for five tote bags.
- Buttons: 3, 6, 9, 12, 15 Tassels: 4, 8, 12, 16, 20

11. HOW MANY BUTTONS AND TASSELS ARE NEEDED FOR SIX TOTE BAGS?

11. THE PATTERNS BELOW SHOW THE TOTAL NUMBER OF DECORATIVE BUTTONS AND TASSELS NEEDED FOR FIVE TOTE BAGS.

BUTTONS: 3, 6, 9, 12, 15

TASSELS: 4, 8, 12, 16, 20

B. Explain how you can find the number of buttons needed for 25 tote bags.

11. THE PATTERNS BELOW SHOW THE TOTAL NUMBER OF DECORATIVE BUTTONS AND TASSELS NEEDED FOR FIVE TOTE BAGS.

C. The students have 38 buttons and 120 tassels. They say they can make 30 tote bags. Are the students correct? Why or why not? Use what you know about numerical patterns to support your answer.

PLACE MATH NOTEBOOKS IN THE BIN GROUP 1-2

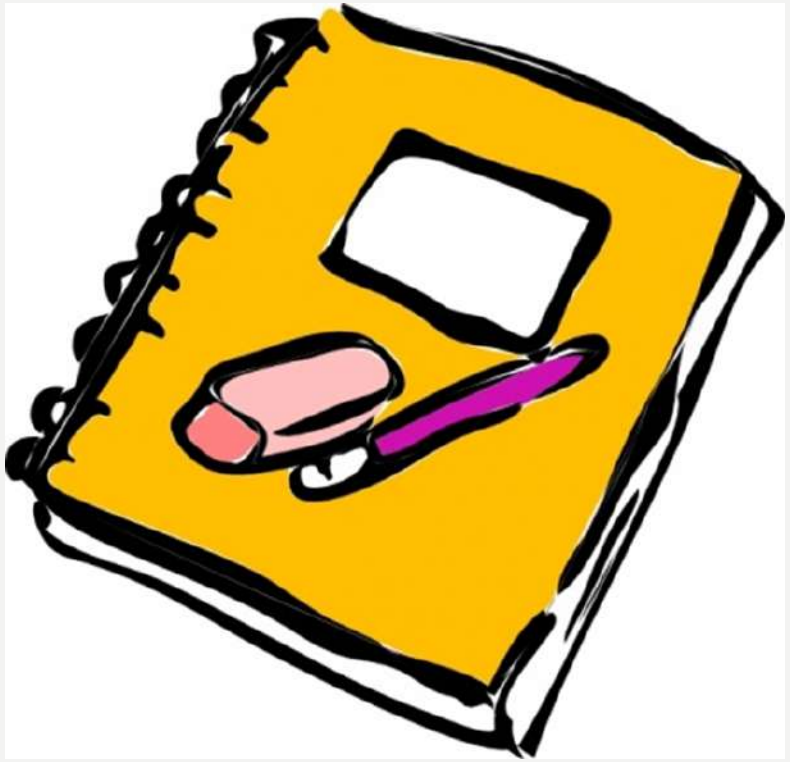

PLACE MATH NOTEBOOKS IN THE BIN GROUP 3-4

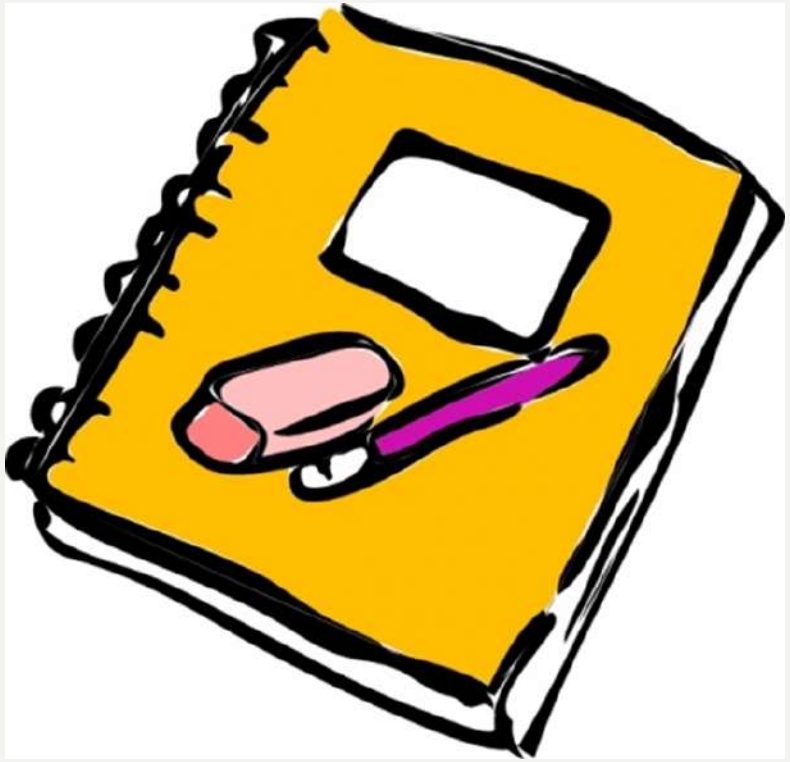

PLACE MATH NOTEBOOKS IN THE BIN GROUP 5-6

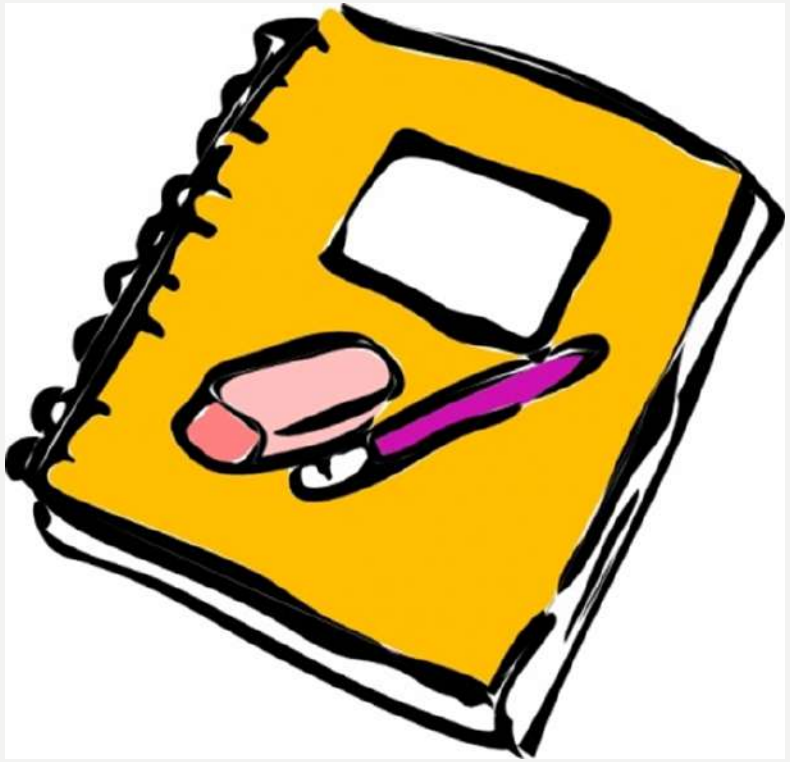

PLACE MATH NOTEBOOKS IN THE BIN GROUP 7-8

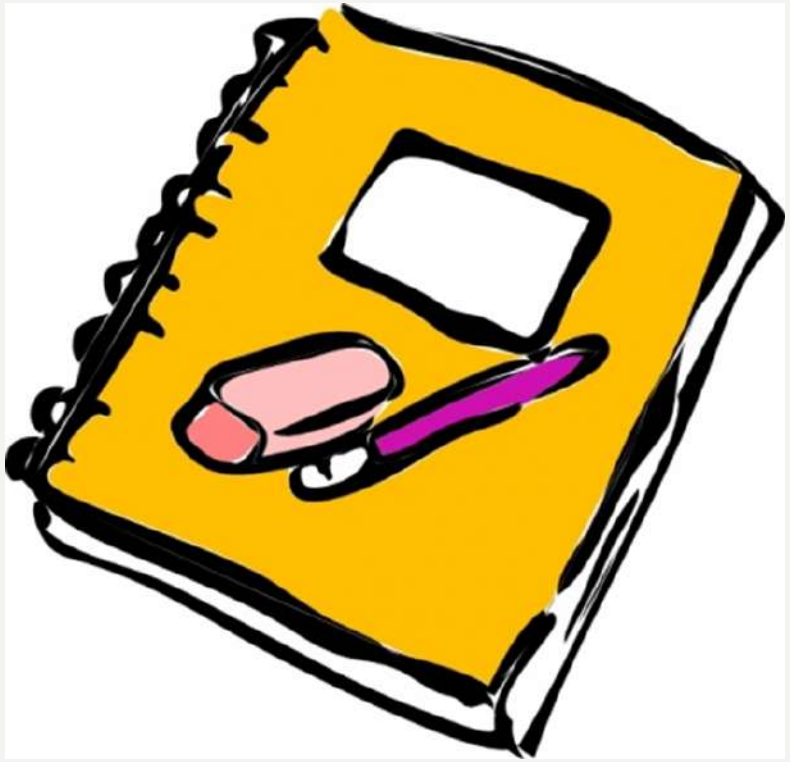

WHAT WERE THE CONTRIBUTIONS OF WOMEN DURING THE CIVIL WAR? MAKE A LIST

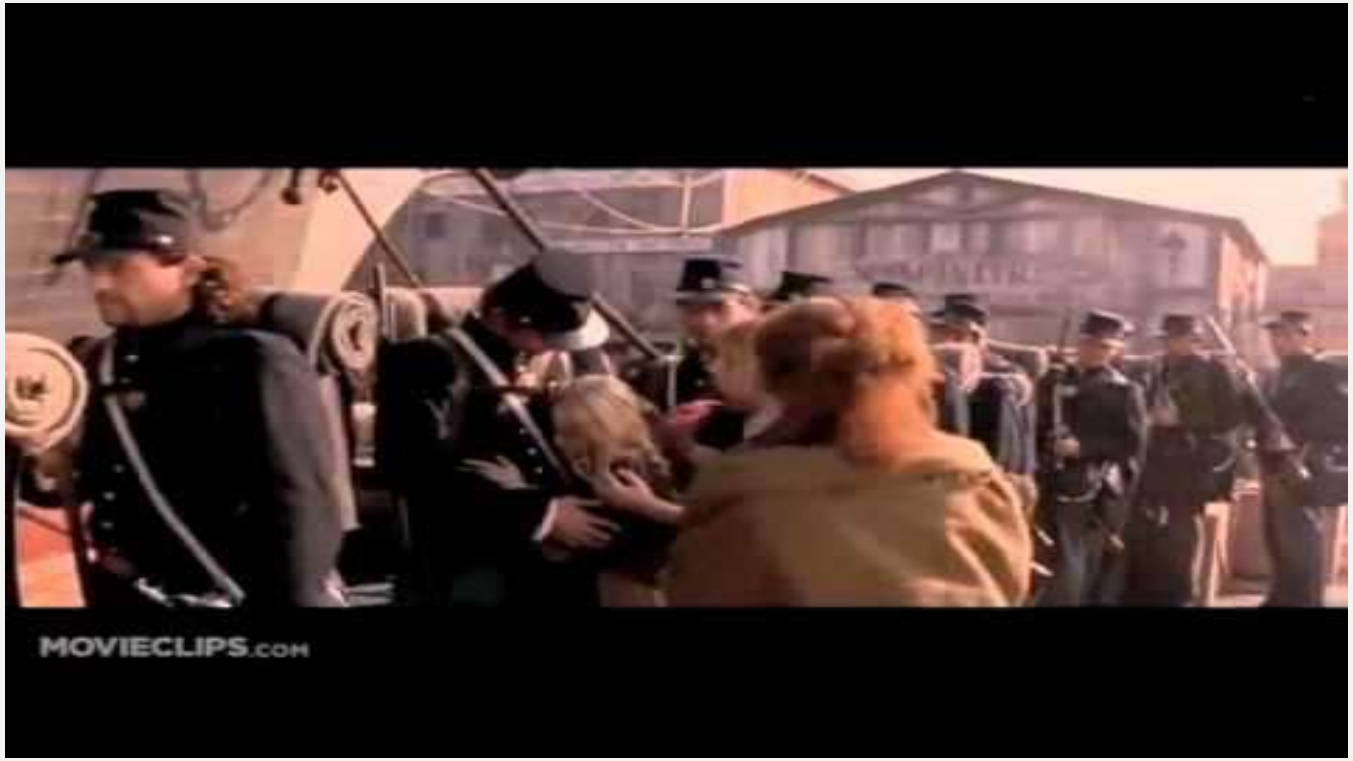

WHAT WERE THE CONTRIBUTIONS OF AFRICAN AMERICANS DURING THE CIVIL WAR? MAKE A LIST

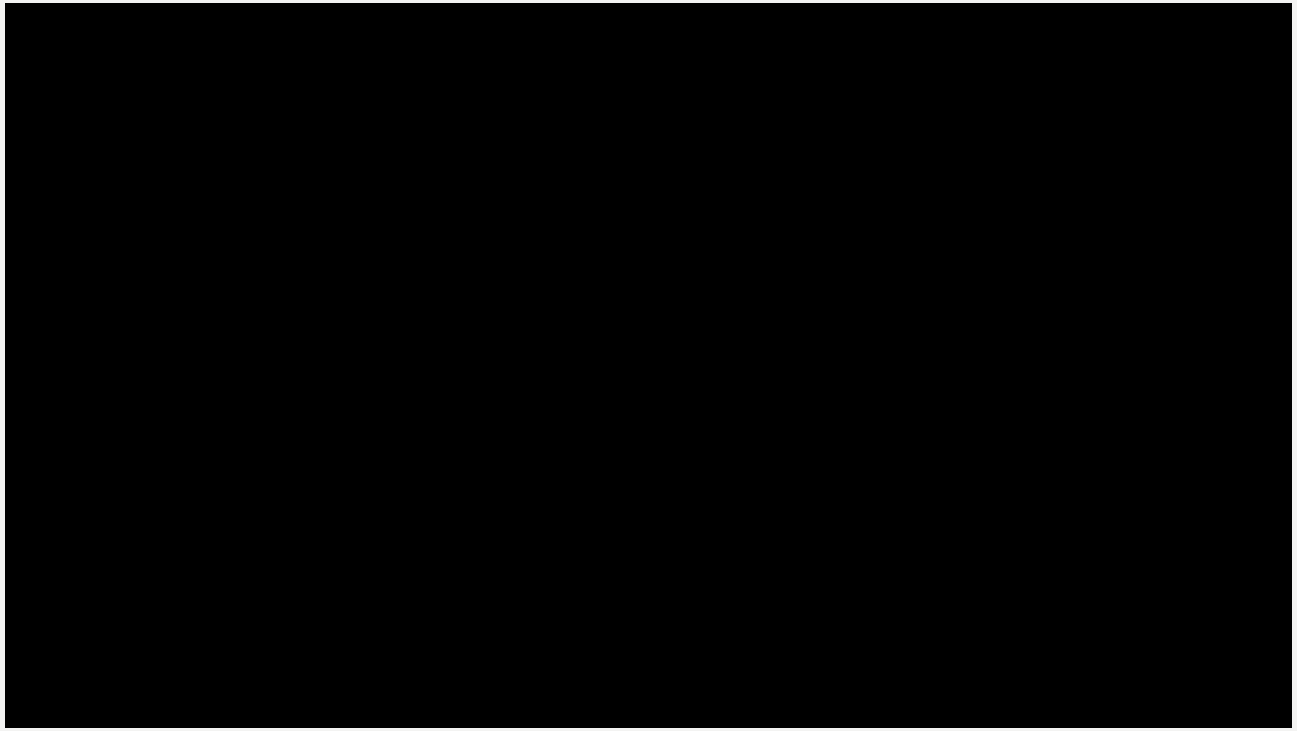

Choose one to complete!!

Brochure	Timeline	Create
Create a brochure to Explain the contributions of African Americans, Abolitionists, and women during the civil war! state. 10 points	Create and illustrate a Time line of the civil war and reconstruction least 10 events with descriptions and pictures. 10 points	Create an original play, poem, or song about a person or event from The civil war and reconstruction 10 points

Choose one to complete!!

Postcards/Letters	Judge	Teach
Create a set of postcards or letters exchanged by two people during a A specific time during the Civil War and Reconstruction Virginia. Include at least 2 exchanges (4 letters total). 20 points	Use a t-chart to explore the two different viewpoints about slavery. Which group would you side with and why? 5 points	Choose your favorite topic from this year. Create a lesson plan for teaching this to new 4th graders. Include any foldables or worksheets you plan on using with your class. 20 points

STUDY FOR SOCIAL STUDIES AND SCIENCE BENCHMARK

WORK ON CIVIL WAR PROJECT AND SPEECHES FOR 4H