Multiplication Review

3 x 4

12

6 x 8

48

$$3 \times 7$$

21

2 x 4

8

3 x 9

27

2 x 4

8

2 x 11

22

3 x 3

9

5 x 5

25

3 x 6

18

4 x 4

16

3 x 9

27

4 x 8

32

4 x 6

24

3 x 2

6

5 x 4

20

3 x 5

15

4 x 7

28

2 x 5

10

4 x 9

36

For the next group of slides, identify the multiplication fact and then the answer.

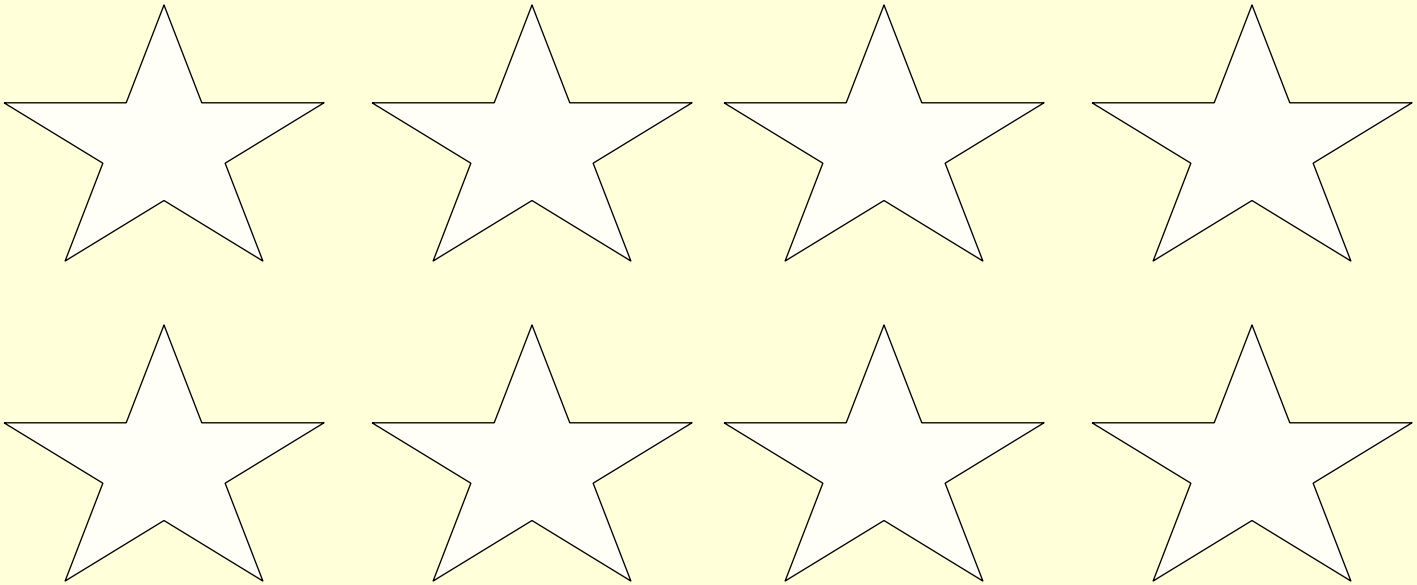

2 x 4

8

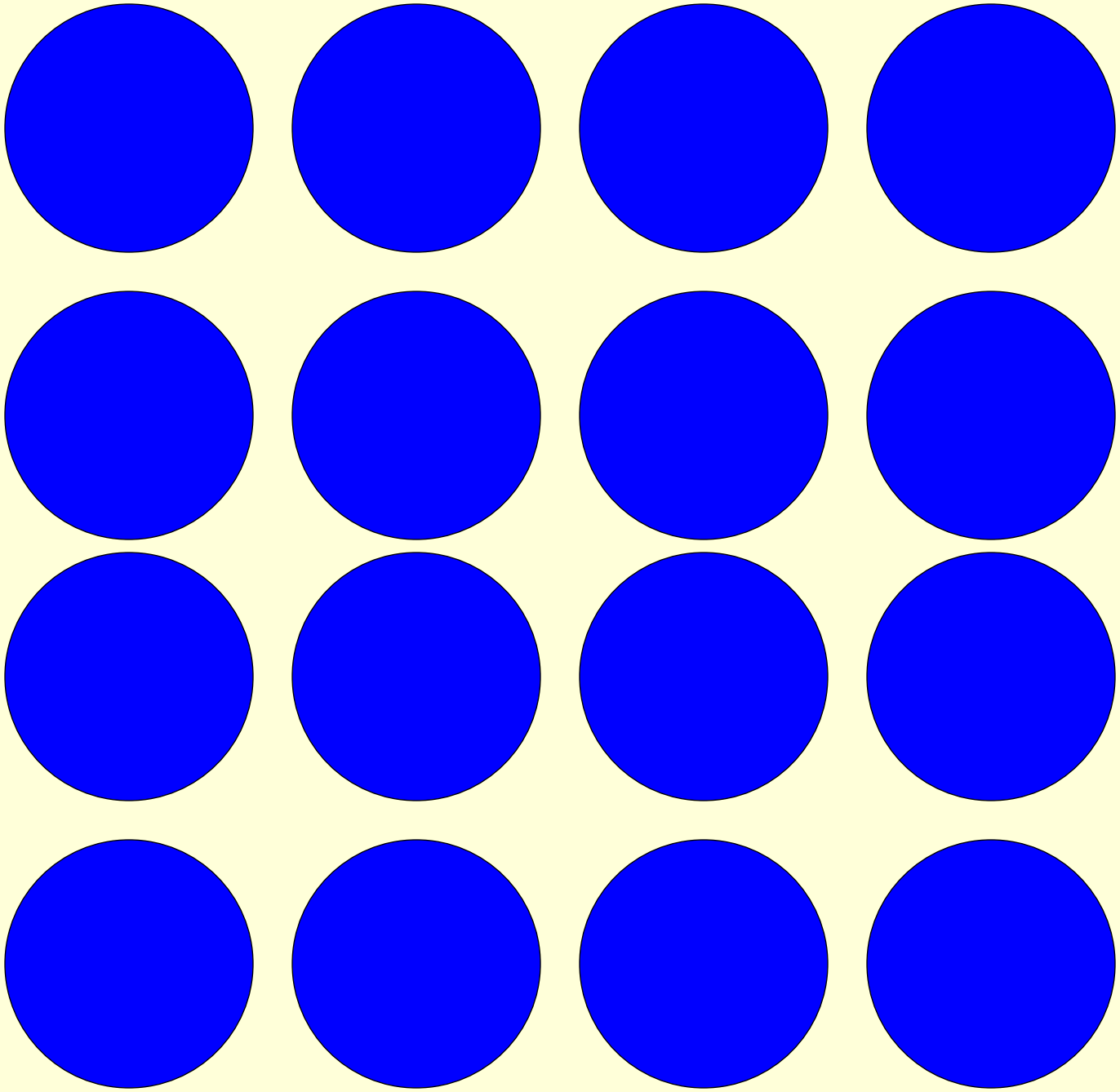

4 x 4

16

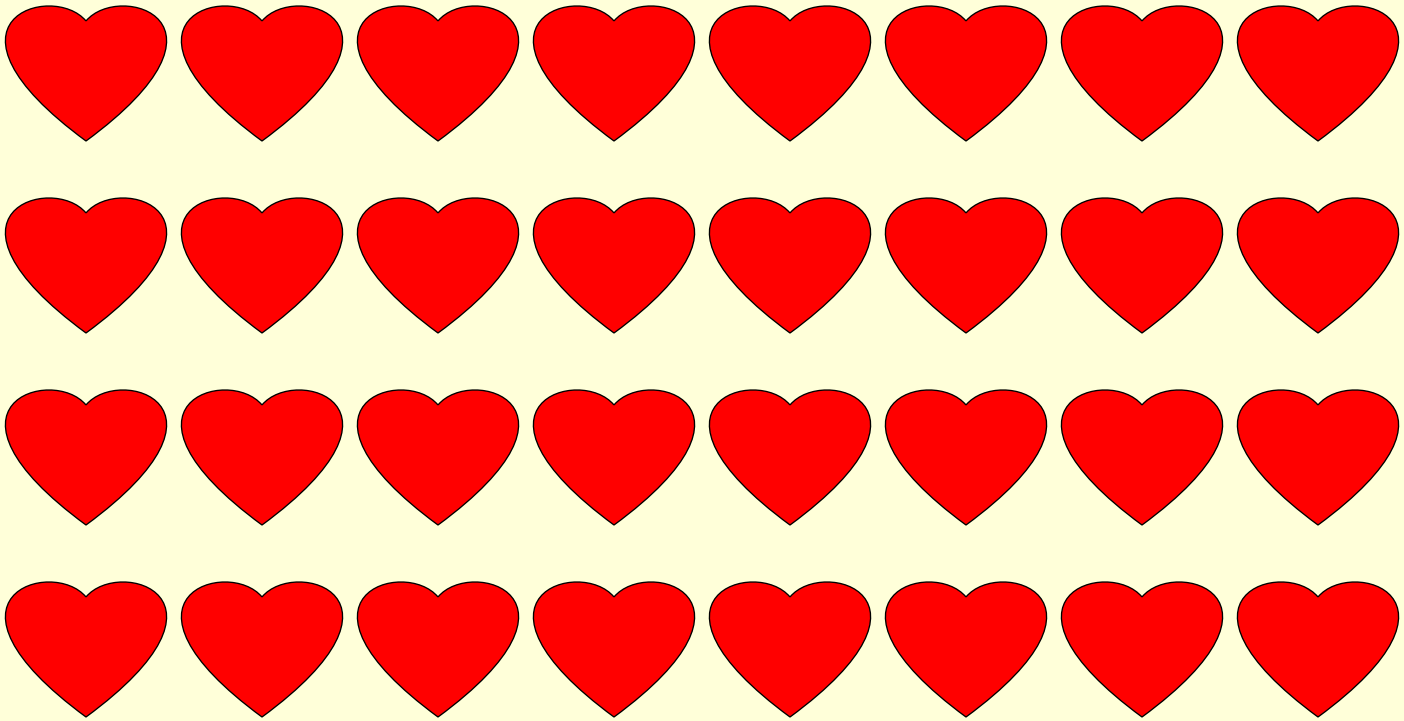

4 x 8

32

4 x 6

24

3 x 2

6

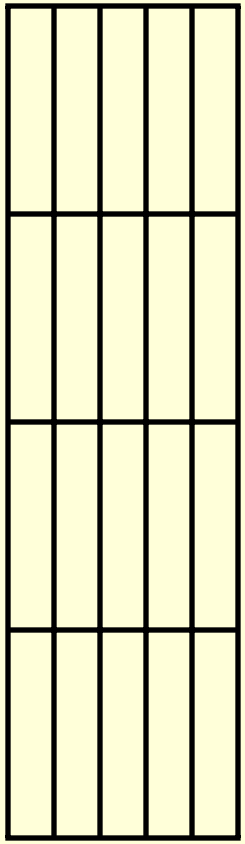

5 x 4

20