Name _____ Date _____

Use number bonds to show your thinking. Write the 10+ fact.

1. 8 + 3 = _____ 10 + _____ = _____

2. 6 + 8 = _____ _____ + 10 = _____

3. _____ = 8 + 8 _____ = 10 + _____

4. _____ = 5 + 8 _____ = 10 + _____

Complete the addition sentences and the number bonds.

5. a.

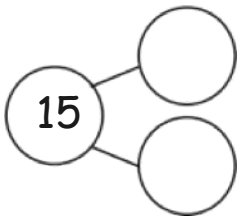

7 + 8 = ____

b.

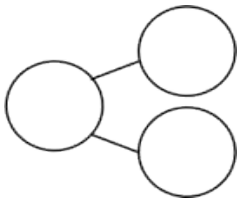

10 + 5 = ____

6. a.

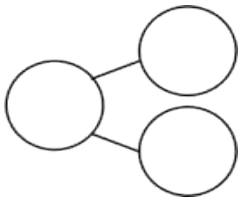

16 = ____ + 8

b.

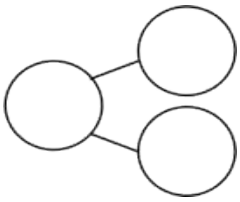

10 + 6 = ____

This work is derived from Eureka Math ™ and licensed by Great Minds. ©2015 Great Minds. eureka-math.org
G1-M2-SE-1.3.0-05.2015

7. a.

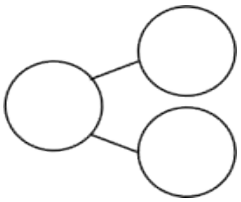

____ = 9 + 8

b.

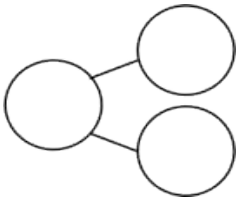

10 + 7 = ____

Draw a line to the matching number sentence. You may use a number bond or 5-group drawing to help you.

8. 11 = 8 + 3

8 + 6 = 14
10 + 1 = 11
13 = 10 + 3

9. Lisa had 5 red rocks and 8 white rocks. How many rocks did she have?

10.

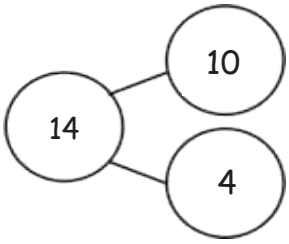

This work is derived from Eureka Math ™ and licensed by Great Minds. ©2015 Great Minds. eureka-math.org
G1-M2-SE-1.3.0-05.2015