Name _____

Model and Count 1 and 2

1

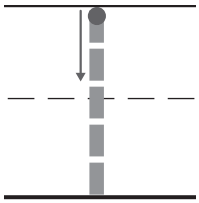

one

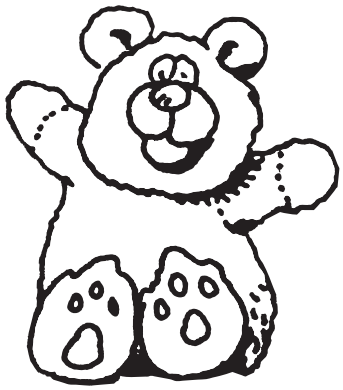

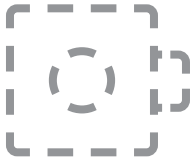

2

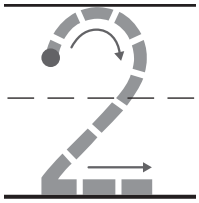

two

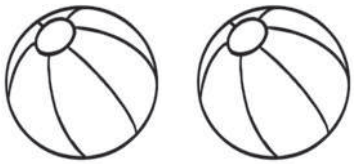

3

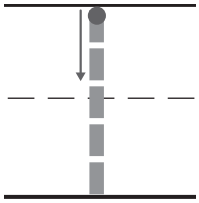

one

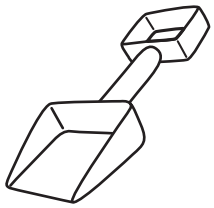

DIRECTIONS Draw a dot on each toy as you count. Use cubes to show the number of objects. **1.** Say the number. Trace the number and the cube. **2–3.** Say the number. Trace the number. Draw the cubes.

© Houghton Mifflin Harcourt Publishing Company

Name _____

Read and Write 1 and 2

1

2

3

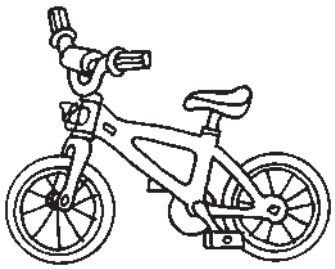

4

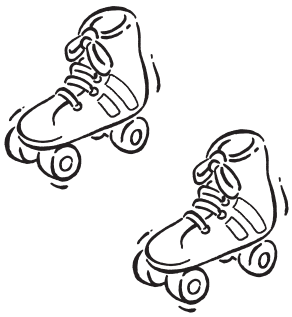

5

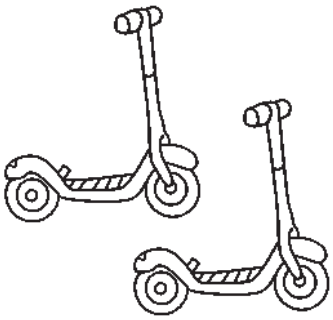

6

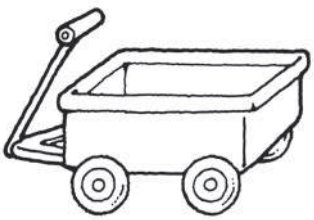

DIRECTIONS **1–2.** Say the number. Trace the numbers. **3.** Draw a dot on each object as you count. Tell how many. Trace the number. **4–6.** Draw a dot on each object as you count. Write the number.

© Houghton Mifflin Harcourt Publishing Company

Name _____

Model and Count 3 and 4

1

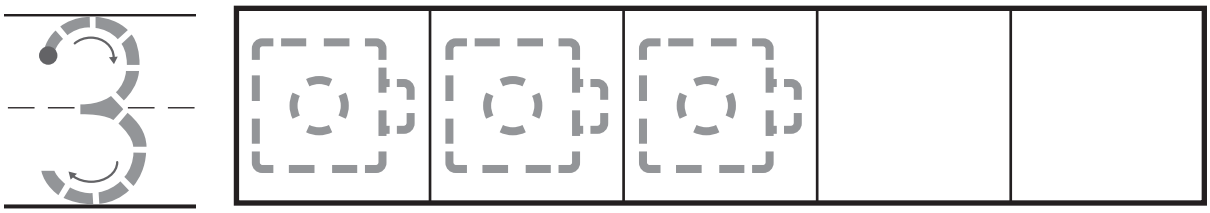

three

2

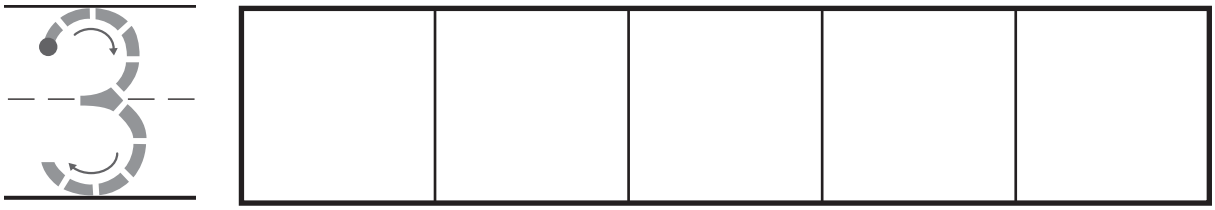

three

3

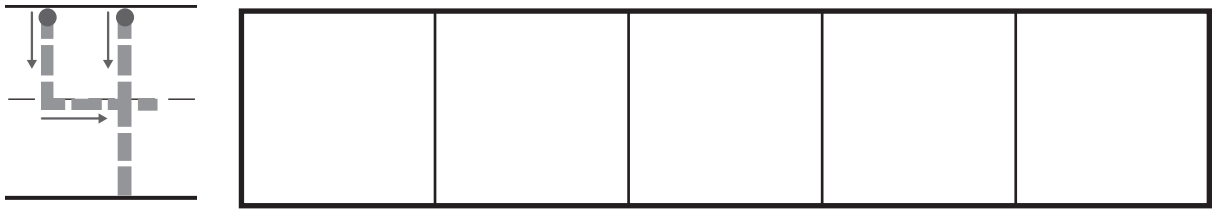

four

4

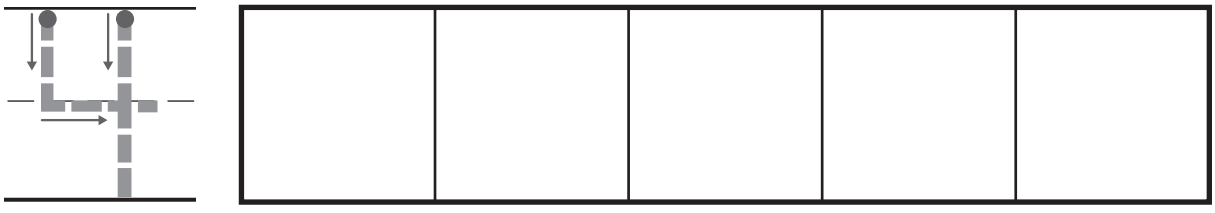

four

DIRECTIONS **1.** Say the number as you trace it. Count out that many cubes in the five frame. Trace the cubes. **2–4.** Say the number as you trace it. Count that many cubes in the five frame. Draw the cubes.

© Houghton Mifflin Harcourt Publishing Company

Name _____

Read and Write 3 and 4

1

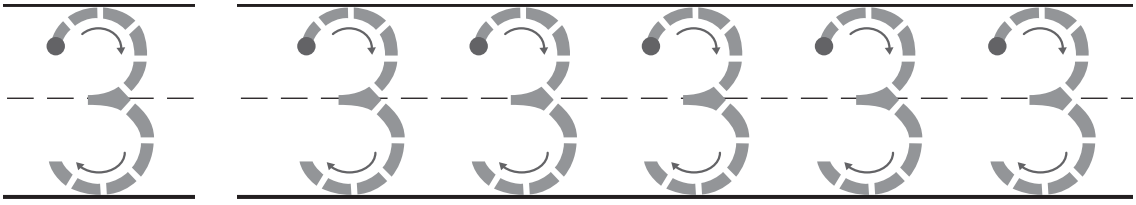

2

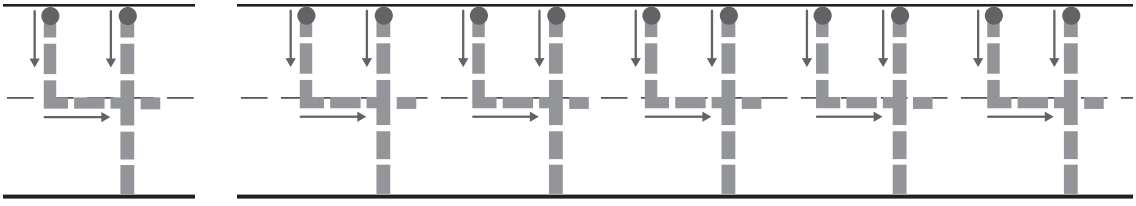

3

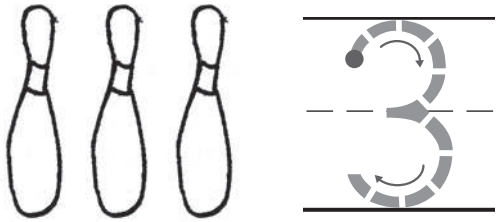

4

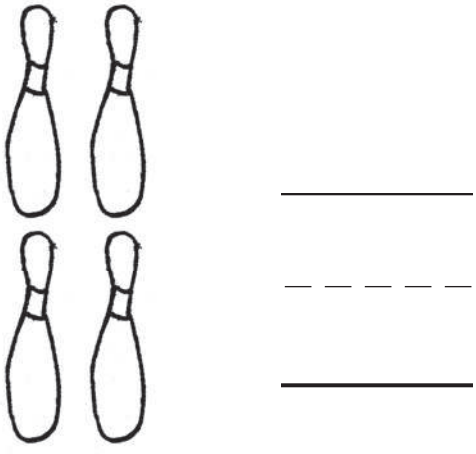

5

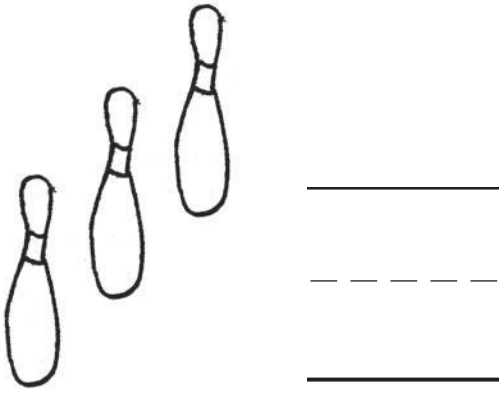

6

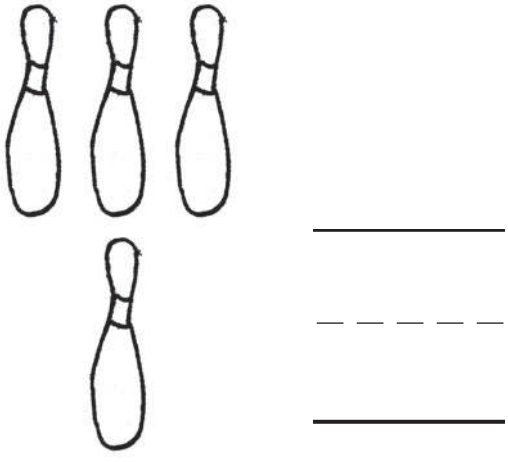

DIRECTIONS **1–2.** Say the number. Trace the numbers. **3.** Draw a dot on each object as you count. Tell how many. Trace the number. **4–6.** Draw a dot on each object as you count. Write the number.

© Houghton Mifflin Harcourt Publishing Company

Name _____

Model and Count 5

1

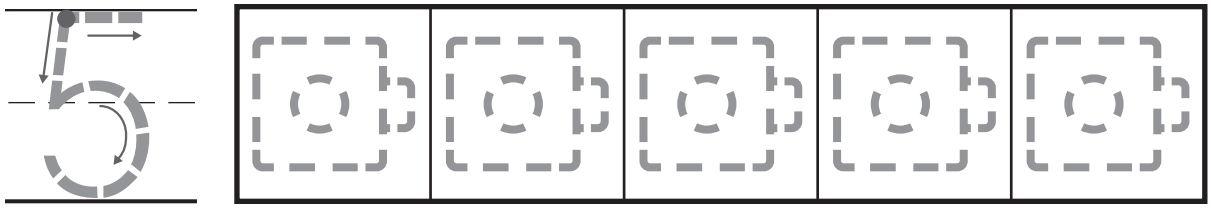

five

2

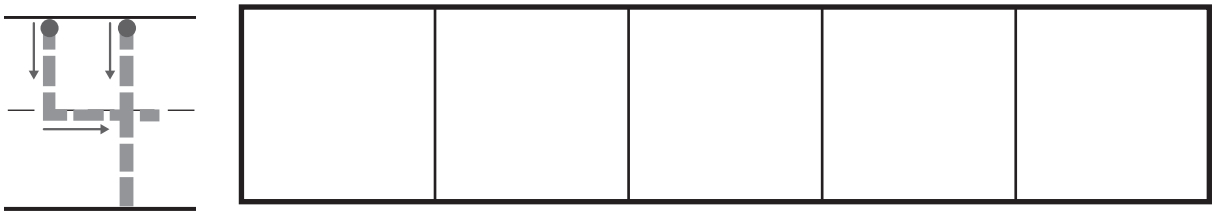

four

3

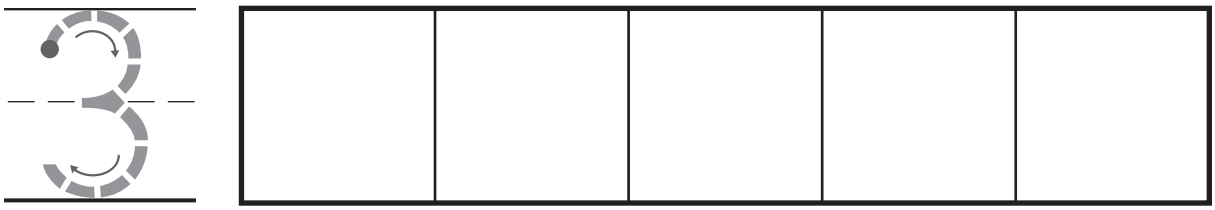

three

4

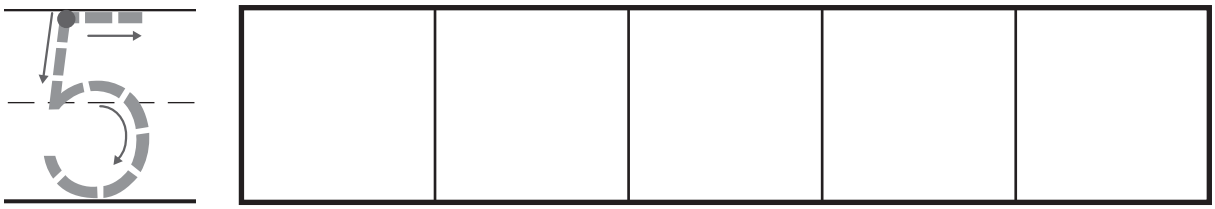

five

DIRECTIONS **1.** Say the number as you trace it. Place cubes to show the number. Trace the cubes. **2–4.** Say the number as you trace it. Place cubes to show the number. Draw the cubes.

© Houghton Mifflin Harcourt Publishing Company

Name _____

Read and Write to 5

1

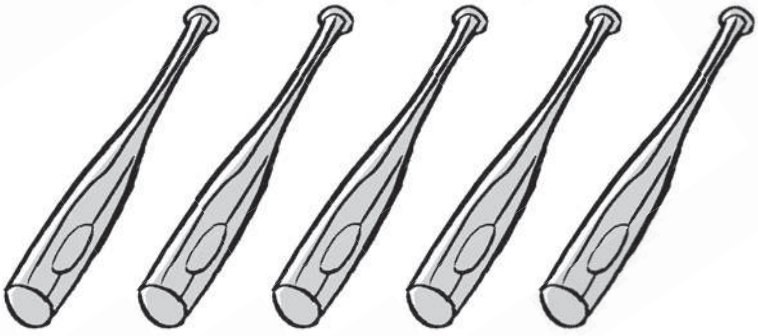

5

five

2

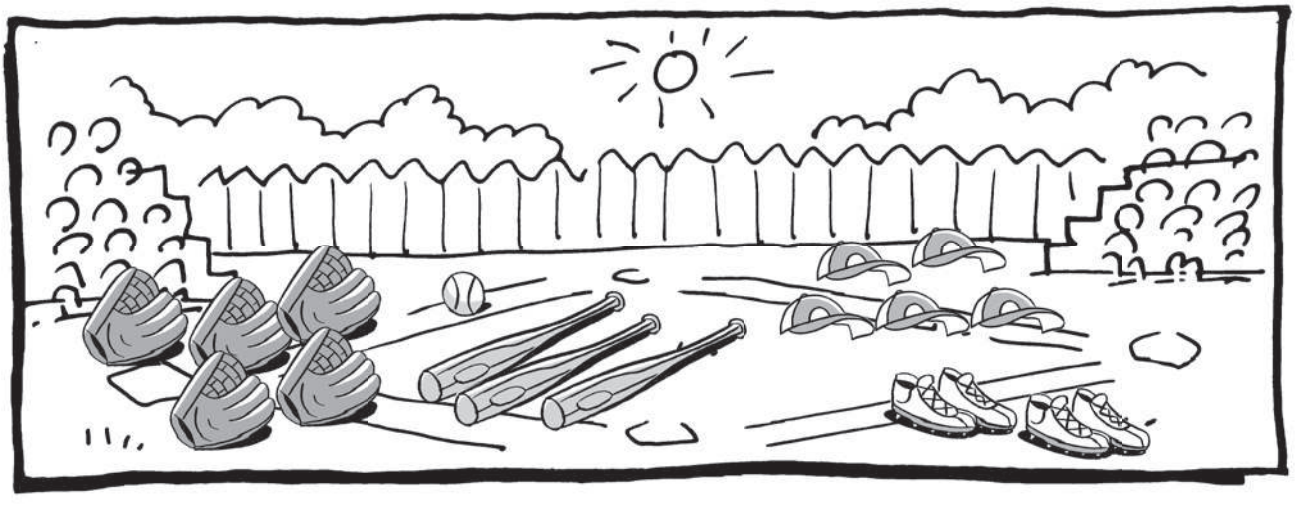

DIRECTIONS **1.** Draw a dot on each baseball bat as you count. Tell how many. Trace the number. Draw one baseball above each bat to show a set of five baseballs. **2.** Circle the sets of five objects.

© Houghton Mifflin Harcourt Publishing Company

Name _____

Algebra • Ways to Make 5

1

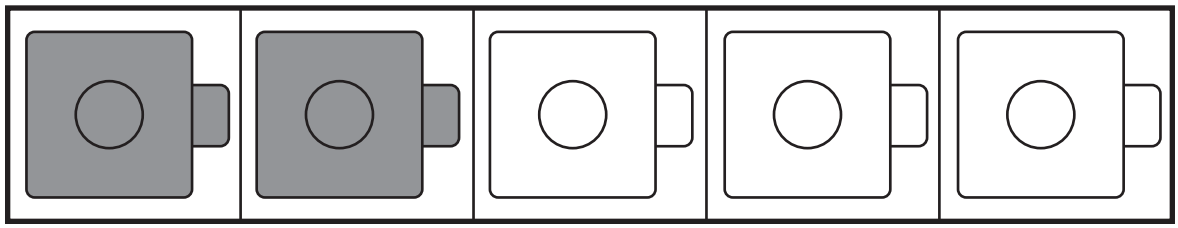

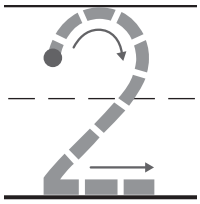

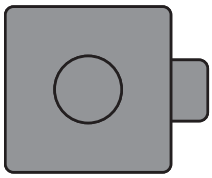

and

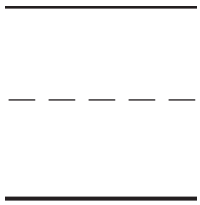

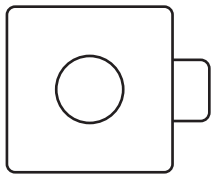

2

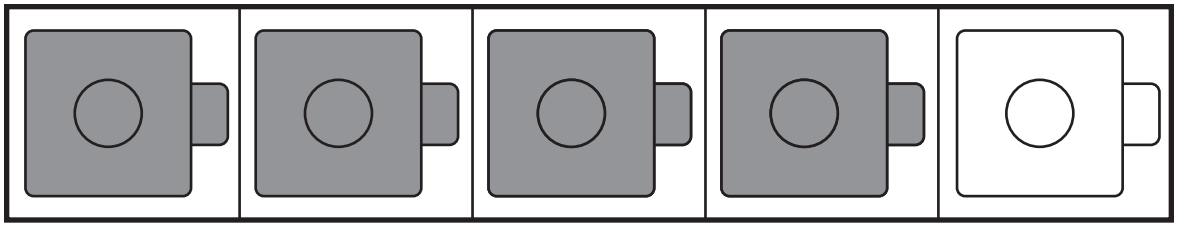

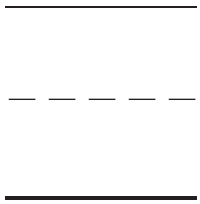

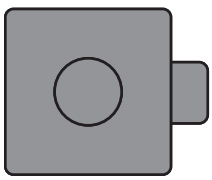

and

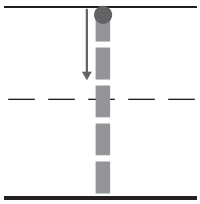

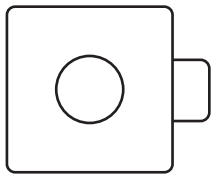

DIRECTIONS **1.** Count the gray cubes in the five frame. Trace the number. Count the white cubes in the five frame. Write the number to show a way to make 5. **2.** Count the gray cubes in the five frame. Write the number. Count the white cubes in the five frame. Trace the number to show a way to make 5.

© Houghton Mifflin Harcourt Publishing Company

Name _____

Count and Order to 5

1

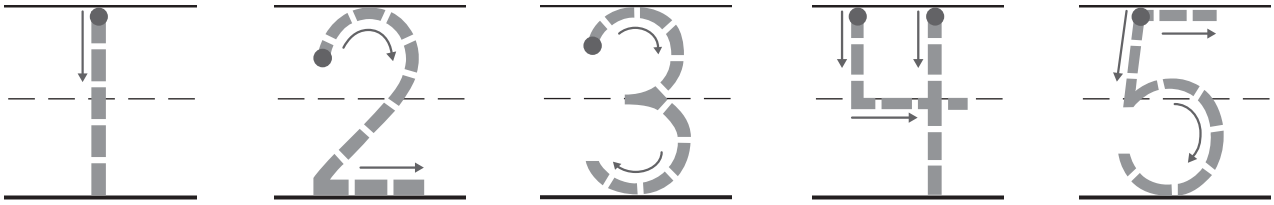

2

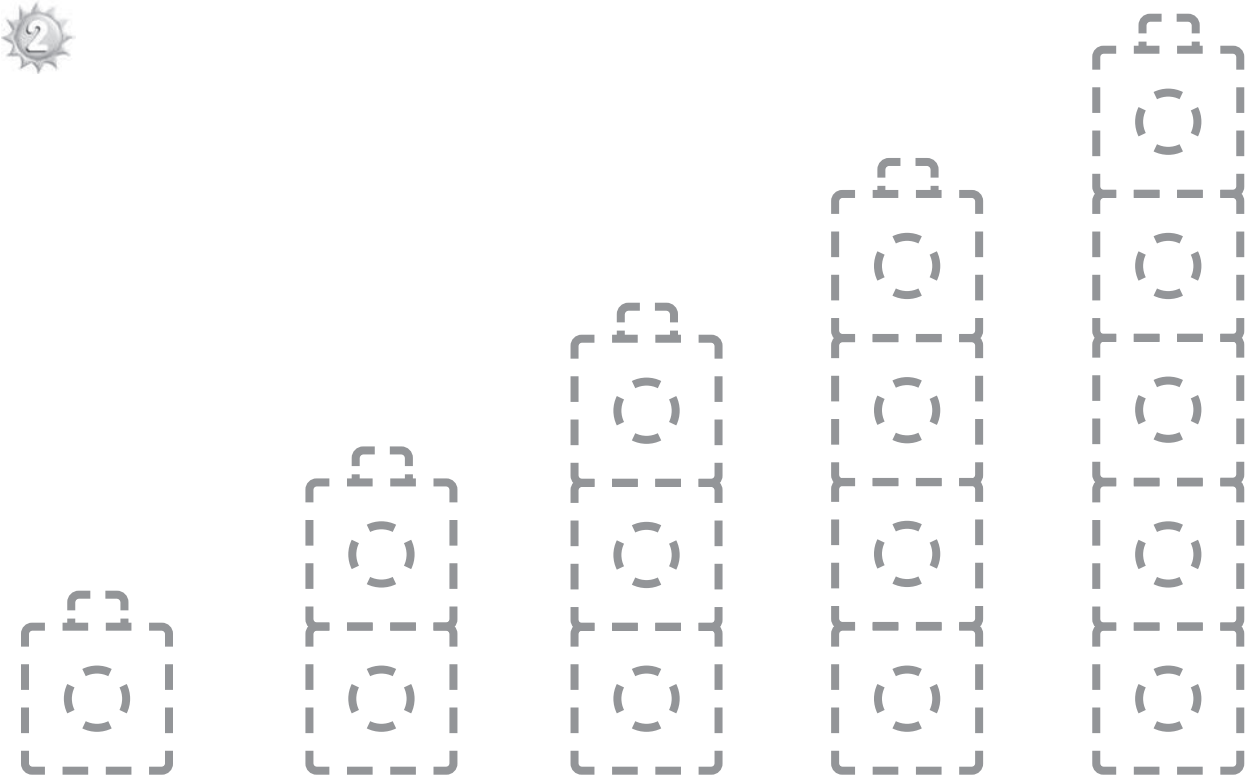

_____ _____ _____ _____ _____

_____ _____ _____ _____ _____

DIRECTIONS **1.** Trace the numbers. Make a cube tower to show each number. **2.** Place the cube towers in order. Trace the cube towers. Write the number of cubes for each tower.

© Houghton Mifflin Harcourt Publishing Company

Name _____

Problem Solving • Understand 0

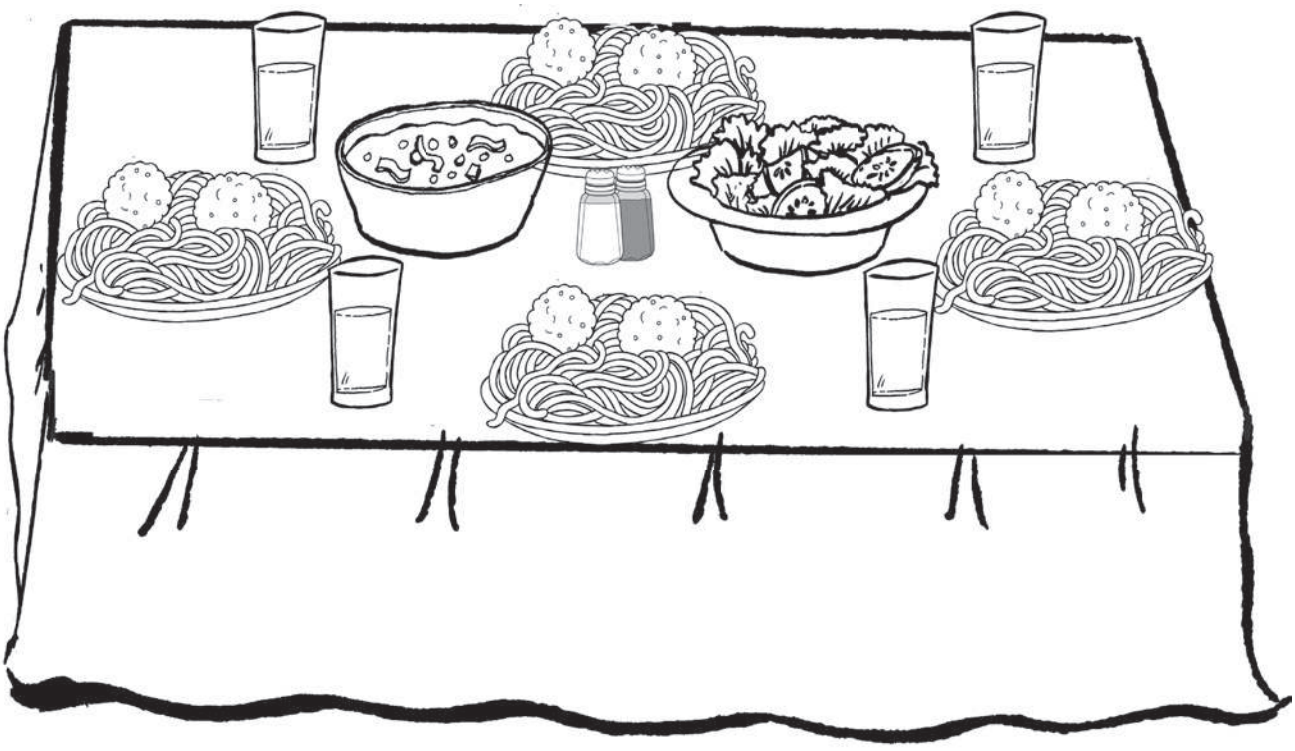

1

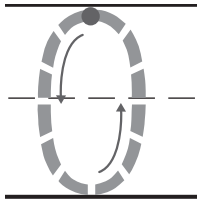

2

_____

3

_____

DIRECTIONS **1.** Place a cube on the dinner table. Take the cube off the dinner table. How many cubes are on the dinner table now? Trace the number. **2.** Place a cube on each plate. Take the cubes off the plates. How many cubes are on the plates now? Write the number. **3.** Place a cube on each bowl. Take the cubes off the bowls. How many cubes are on the bowls now? Write the number.

© Houghton Mifflin Harcourt Publishing Company

Name _____

Identify and Write 0

1

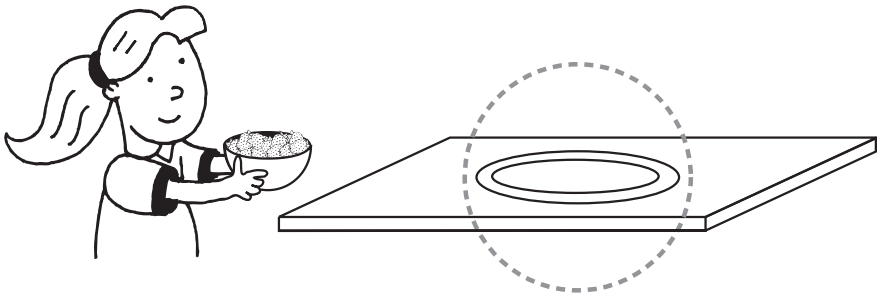

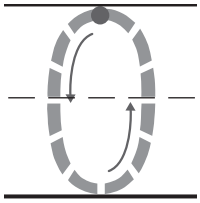

2

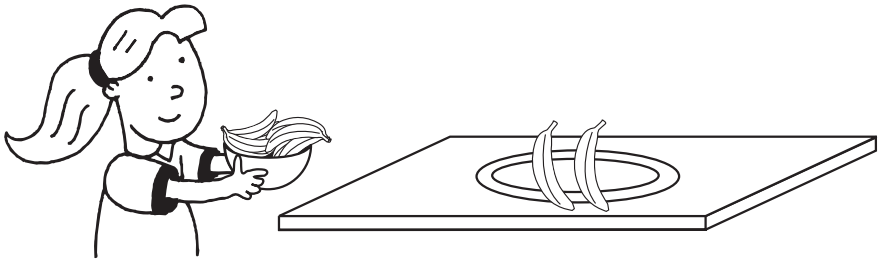

_____

_ _ _ _ _

_____

3

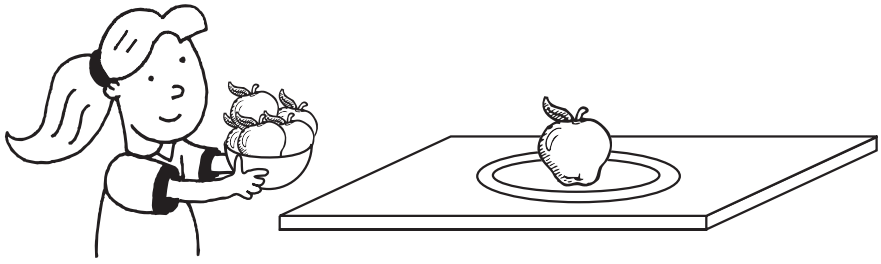

_____

_ _ _ _ _

_____

4

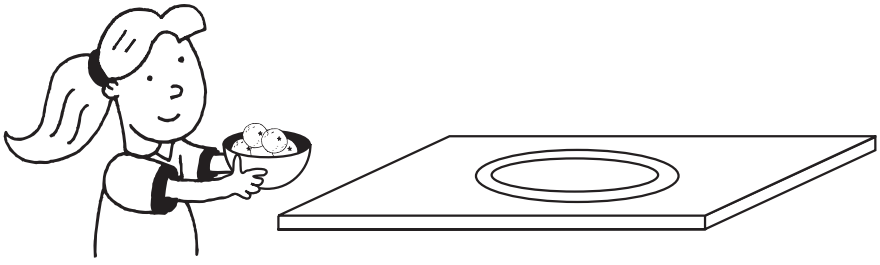

_____

_ _ _ _ _

_____

DIRECTIONS **1.** Touch each piece of fruit on the plate. How many did you touch? Trace the number. Circle the plate if it has 0 pieces of fruit. **2–4.** Which plates have 0 pieces of fruit? Circle the plates. Write how many pieces of fruit.

© Houghton Mifflin Harcourt Publishing Company