NAME DATE PERIOD

U7: Solid Shapes All Around Us: End-of-Unit Assessment

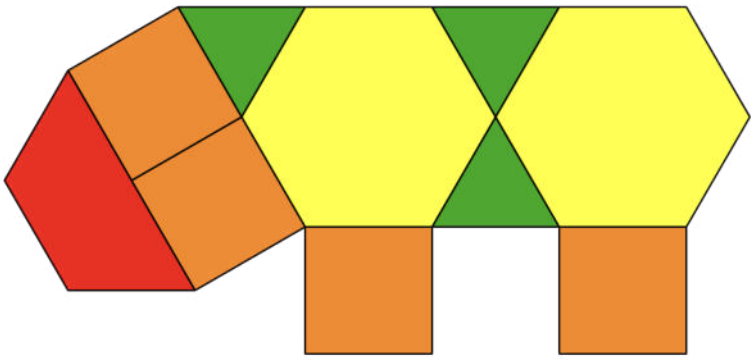

1.	
How many squares are in the puzzle?	_____

Assessment questions derived from IM K-5 Math™ by Kendall Hunt Publishing. Licensed under the Creative Commons Attribution 4.0 license. Formatting enhanced by Tomé Education LLC - Gotzee! and Great Prairie AEA.

NAME DATE PERIOD

How many triangles are in the puzzle?	
How many pattern blocks are in the puzzle?	

2a.

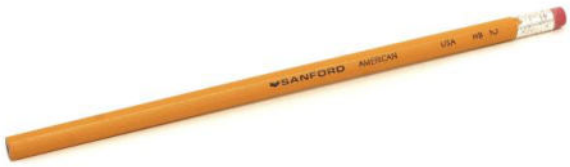

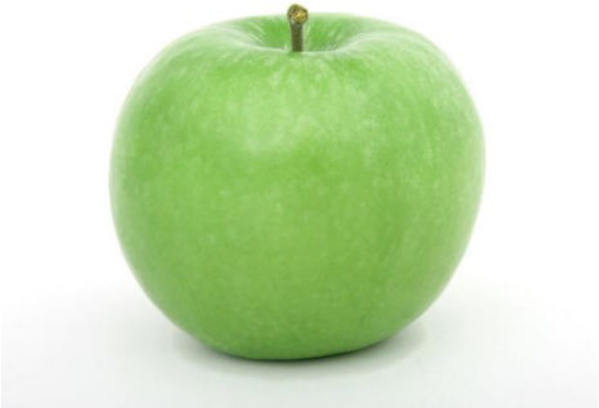

Circle the object that is **heavier.**

2b. Circle the object that is **lighter.**

Assessment questions derived from IM K-5 Math™ by Kendall Hunt Publishing. Licensed under the Creative Commons Attribution 4.0 license. Formatting enhanced by Tomé Education LLC - Gotzee! and Great Prairie AEA.

NAME DATE PERIOD

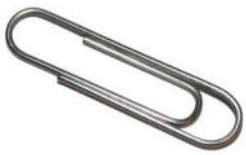	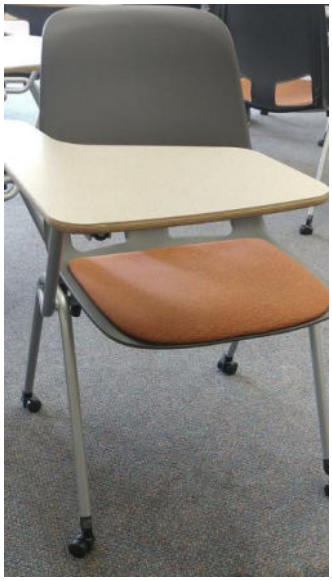

3. Consider the ball and box your teacher has displayed.	
How are the shapes the **same**?	How are the shapes **different**?

Assessment questions derived from IM K-5 Math™ by Kendall Hunt Publishing. Licensed under the Creative Commons Attribution 4.0 license. Formatting enhanced by Tomé Education LLC - Gotzee! and Great Prairie AEA.

NAME DATE PERIOD

Show your thinking with drawings or words.	*Show your thinking with drawings or words.*

Assessment questions derived from IM K-5 Math™ by Kendall Hunt Publishing. Licensed under the Creative Commons Attribution 4.0 license. Formatting enhanced by Tomé Education LLC - Gotzee! and Great Prairie AEA.