NAME DATE PERIOD

U2: Numbers 1 - 10: End-of-Unit Assessment

1.

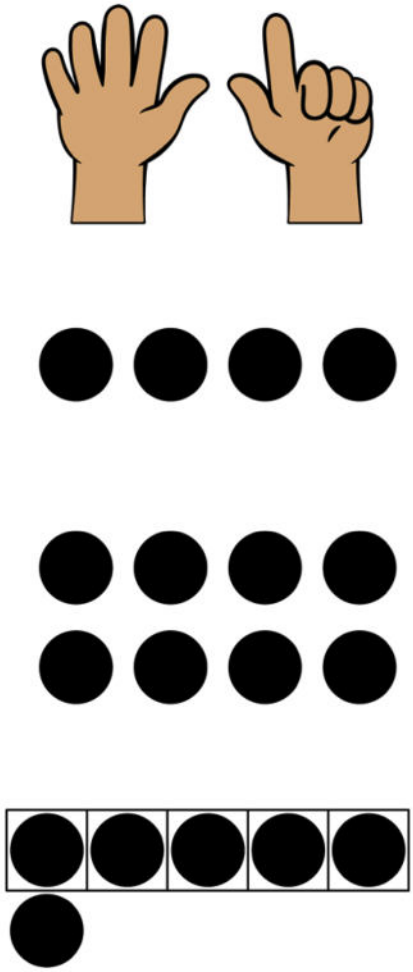

Draw a line to **match** each picture with the number it shows.

8

7

6

4

Assessment questions derived from IM K-5 Math™ by Kendall Hunt Publishing. Licensed under the Creative Commons Attribution 4.0 license. Formatting enhanced by Tomé Education LLC - Gotzee! and Great Prairie AEA.

NAME DATE PERIOD

2.

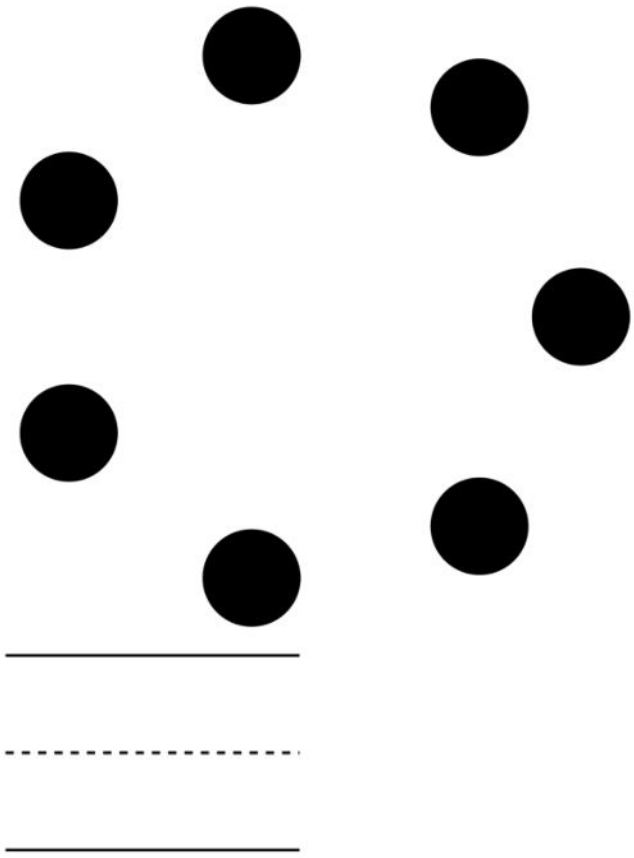

How many dots are there?

Write a **number** to show how many dots there are.

Assessment questions derived from IM K-5 Math™ by Kendall Hunt Publishing. Licensed under the Creative Commons Attribution 4.0 license. Formatting enhanced by Tomé Education LLC - Gotzee! and Great Prairie AEA.

NAME DATE PERIOD

3a.

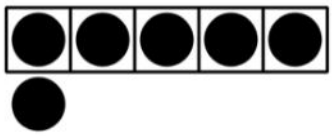

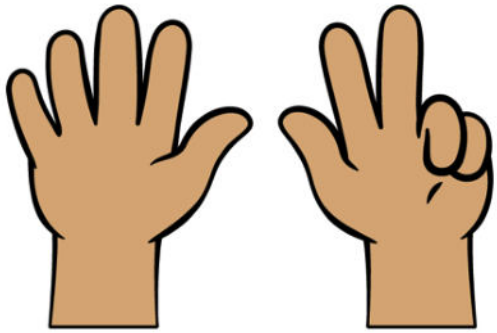

Circle the group that has **more** things.

3b. Circle the group that has **fewer** things.

Assessment questions derived from IM K-5 Math™ by Kendall Hunt Publishing. Licensed under the Creative Commons Attribution 4.0 license. Formatting enhanced by Tomé Education LLC - Gotzee! and Great Prairie AEA.

NAME DATE PERIOD

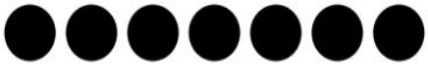	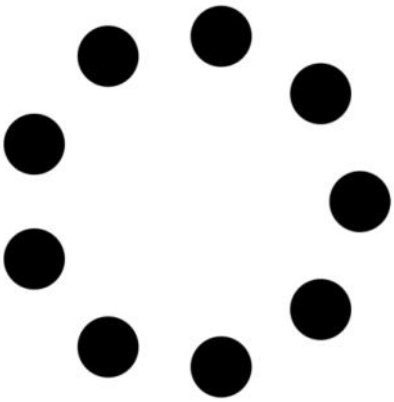

4a. Circle the number that is **more.**	
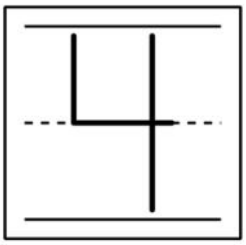	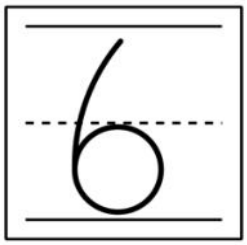
4b. Circle the number that is **less.**	

Assessment questions derived from IM K-5 Math™ by Kendall Hunt Publishing. Licensed under the Creative Commons Attribution 4.0 license. Formatting enhanced by Tomé Education LLC - Gotzee! and Great Prairie AEA.

NAME DATE PERIOD

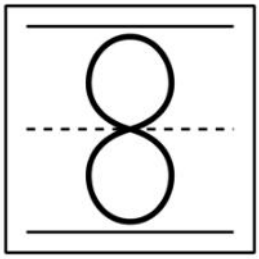	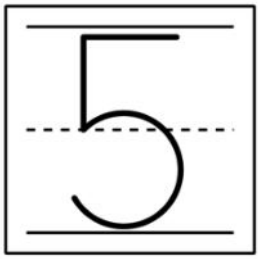

5.

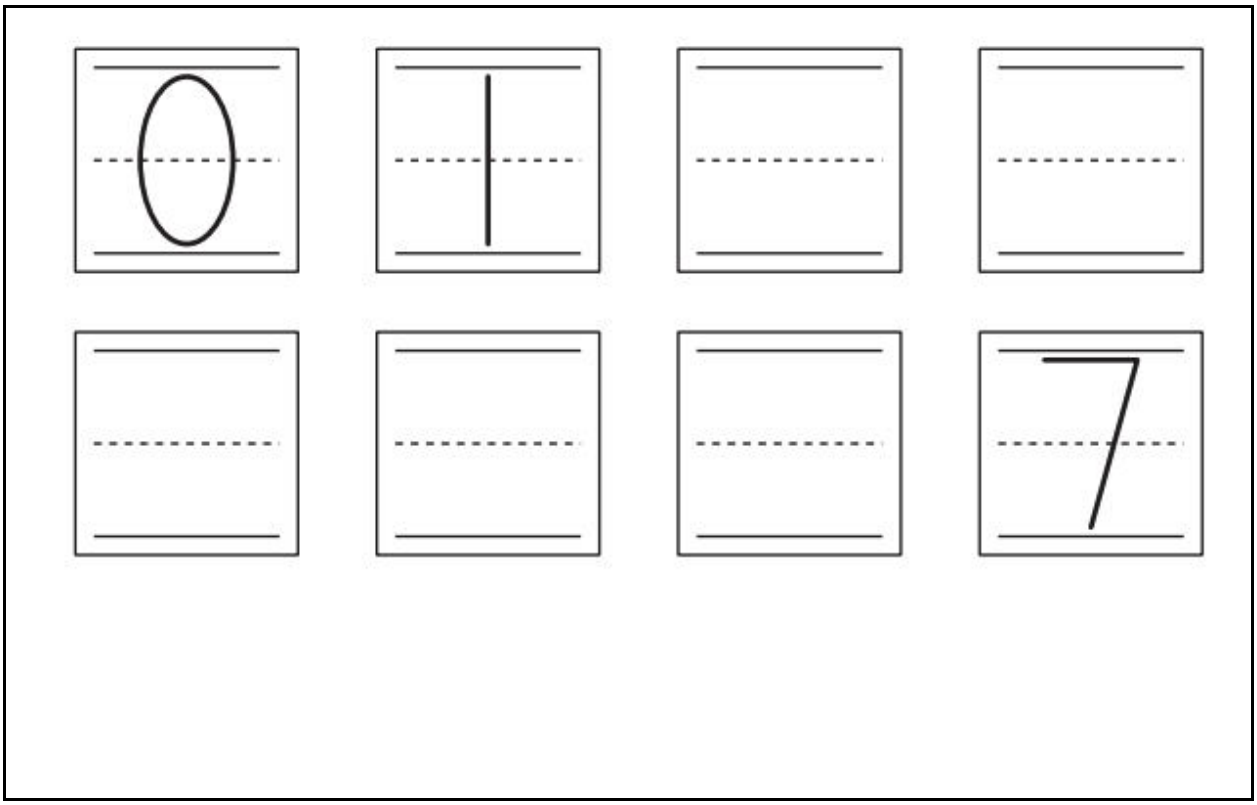

Write the missing **numbers**.

Assessment questions derived from IM K-5 Math™ by Kendall Hunt Publishing. Licensed under the Creative Commons Attribution 4.0 license. Formatting enhanced by Tomé Education LLC - Gotzee! and Great Prairie AEA.

NAME DATE PERIOD

Assessment questions derived from IM K-5 Math™ by Kendall Hunt Publishing. Licensed under the Creative Commons Attribution 4.0 license. Formatting enhanced by Tomé Education LLC - Gotzee! and Great Prairie AEA.