NAME DATE PERIOD

U7: Geometry and Time: End-of-Unit Assessment

1.

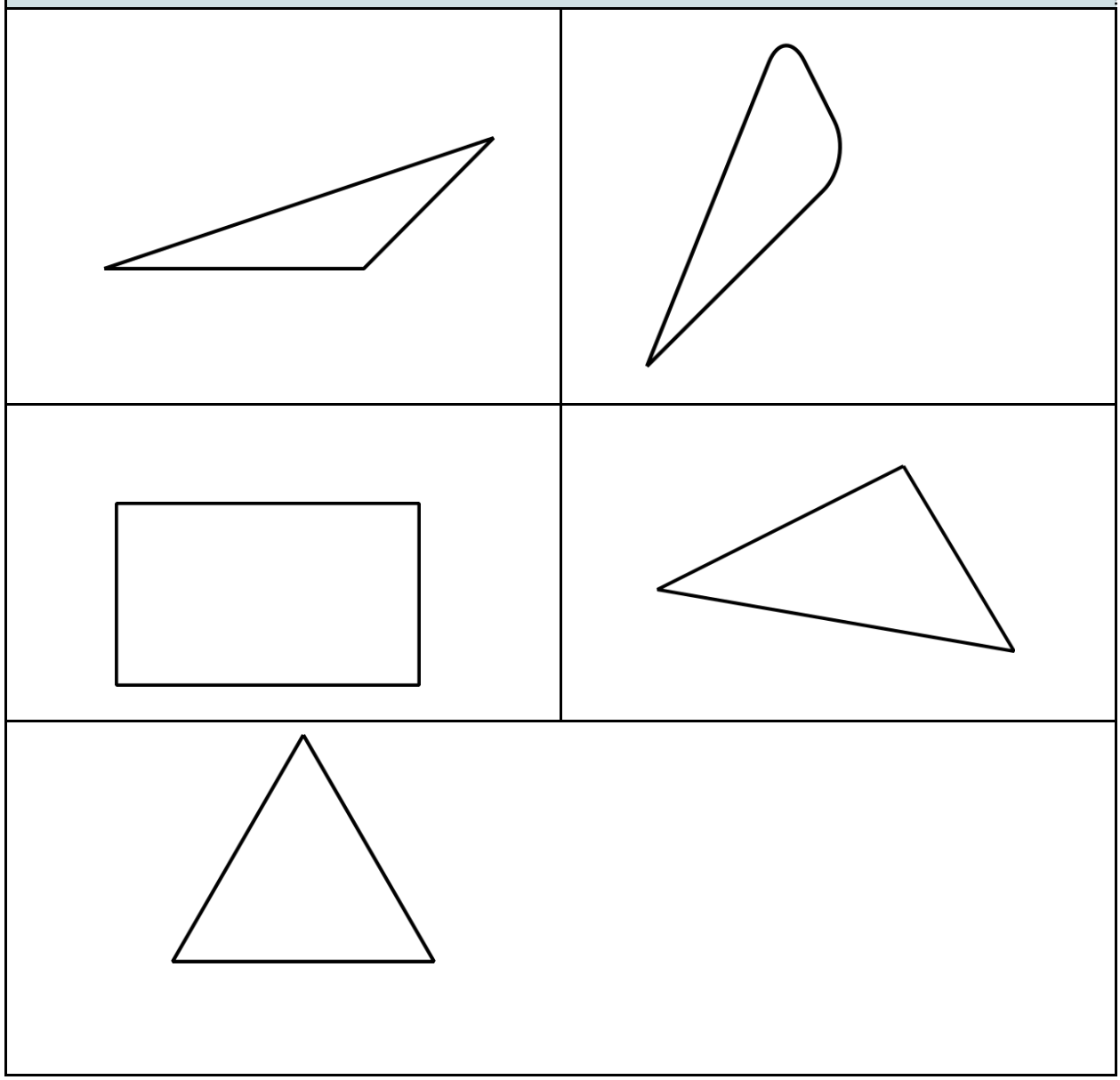

Circle the 3 shapes that are triangles.

Assessment questions derived from IM K-5 Math™ by Kendall Hunt Publishing. Licensed under the Creative Commons Attribution 4.0 license. Formatting enhanced by Tomé Education LLC - Gotzee! and Great Prairie AEA.

NAME DATE PERIOD

2.

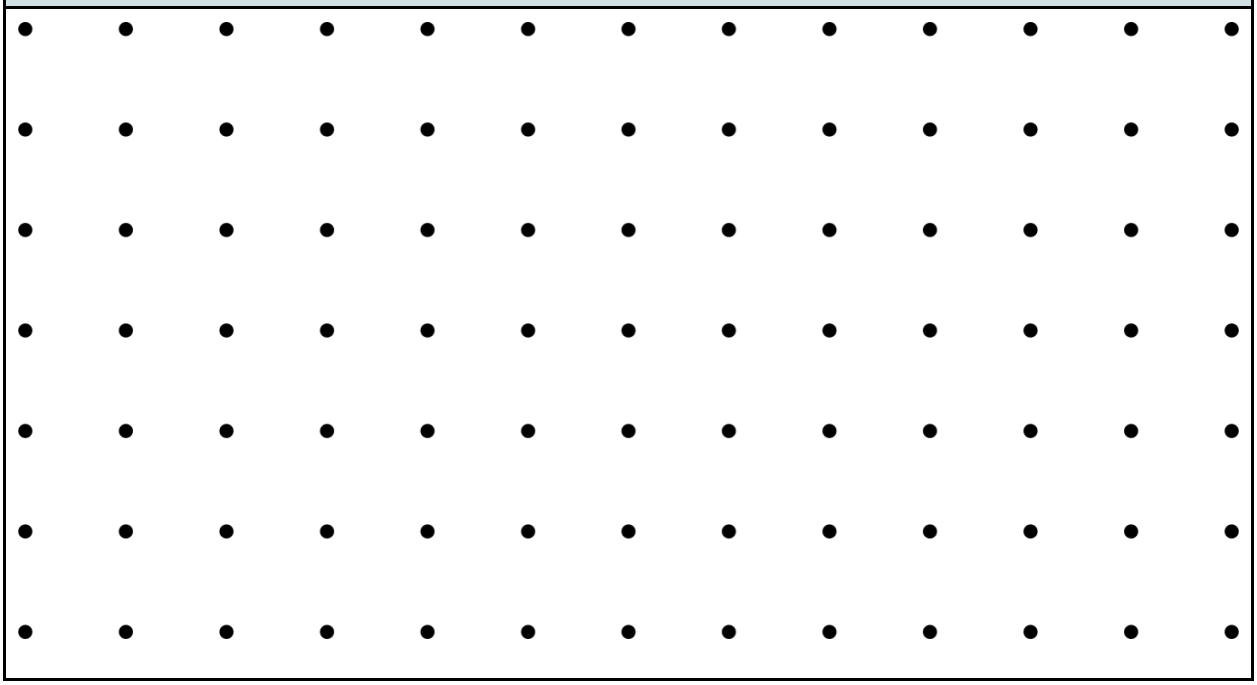

Draw a square. Label it with an **S**.

Draw a rectangle. Label it with an **R**.

Draw a triangle. Label it with a **T**.

Assessment questions derived from IM K-5 Math™ by Kendall Hunt Publishing. Licensed under the Creative Commons Attribution 4.0 license. Formatting enhanced by Tomé Education LLC - Gotzee! and Great Prairie AEA.

NAME DATE PERIOD

3a.

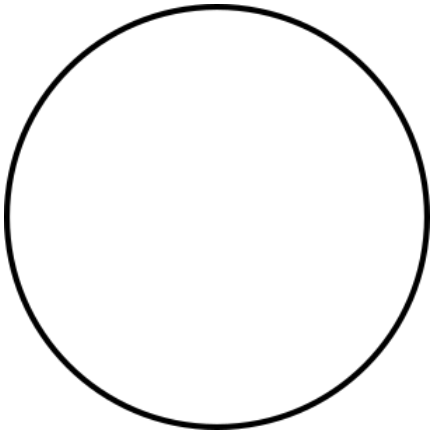

Shade half of the circle.

3b.

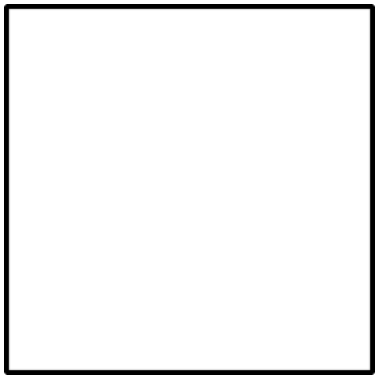

Shade a quarter of the square.

Assessment questions derived from IM K-5 Math™ by Kendall Hunt Publishing. Licensed under the Creative Commons Attribution 4.0 license. Formatting enhanced by Tomé Education LLC - Gotzee! and Great Prairie AEA.

NAME DATE PERIOD

4.

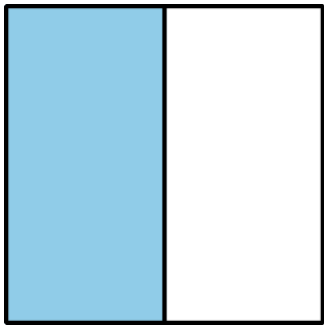

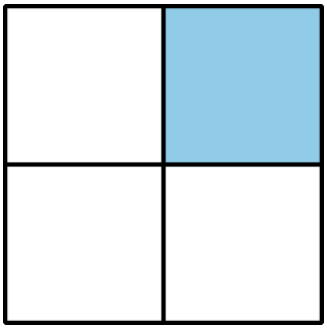

Diego says that the **same amount** of each square is shaded because **one piece** of each square is shaded.

Do you agree with Diego?

Show your thinking using drawings, numbers, or words.

Assessment questions derived from IM K-5 Math™ by Kendall Hunt Publishing. Licensed under the Creative Commons Attribution 4.0 license. Formatting enhanced by Tomé Education LLC - Gotzee! and Great Prairie AEA.

NAME DATE PERIOD

5. **Circle the 2** clocks that show 5 o'clock**.**

5:55	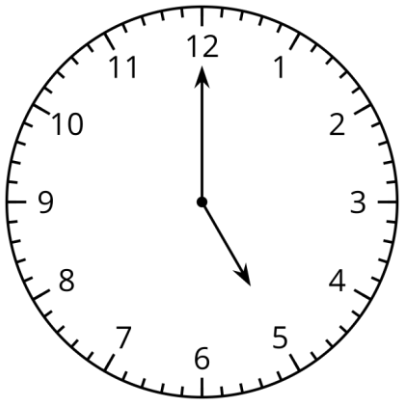
5:00	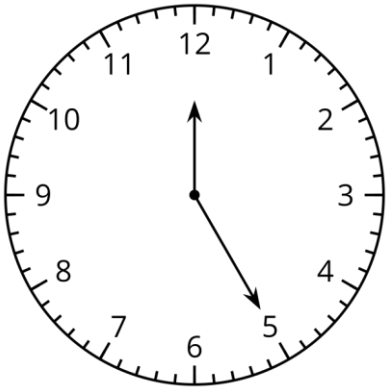

Assessment questions derived from IM K-5 Math™ by Kendall Hunt Publishing. Licensed under the Creative Commons Attribution 4.0 license. Formatting enhanced by Tomé Education LLC - Gotzee! and Great Prairie AEA.

NAME DATE PERIOD

6.

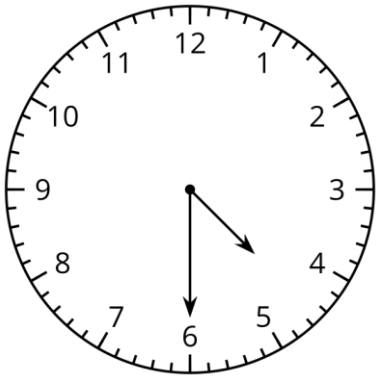

What **time** is shown on the clock?

:

Draw the **clock hands** to show the time.

8:00

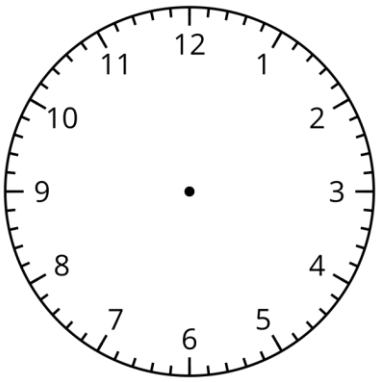

Assessment questions derived from IM K-5 Math™ by Kendall Hunt Publishing. Licensed under the Creative Commons Attribution 4.0 license. Formatting enhanced by Tomé Education LLC - Gotzee! and Great Prairie AEA.