Name _____ Date _____

1.

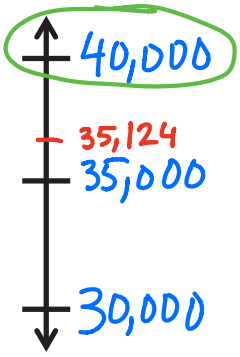

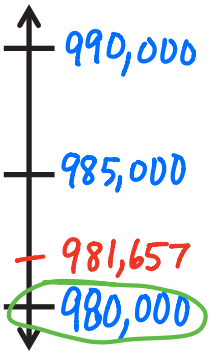

Round to the nearest ten thousand. Use the number line to model your thinking.

a. 35,124 ≈ 40,000

b. 981,657 ≈ 980,000

2.

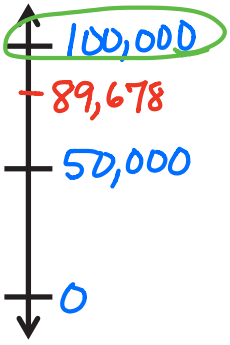

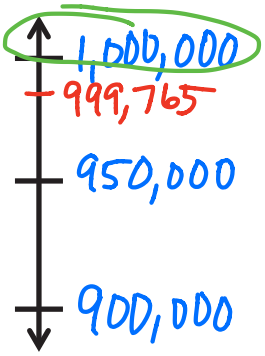

Round to the nearest hundred thousand. Use the number line to model your thinking.

a. 89,678 ≈ 100,000

b. 999,765 ≈ 1,000,000

3. Estimate the sum by rounding each number to the nearest hundred thousand.

257,098 + 548,765 ≈ 800,000

300,000 + 500,000 = 800,000

This work is derived from Eureka Math ™ and licensed by Great Minds. ©2015 Great Minds. eureka-math.org
G4-M1-TE-1.3.0-05.2015